Counting Candy Hearts (D)

Name: _____ Date: _____

Count how many candy hearts there are in each group.

1.

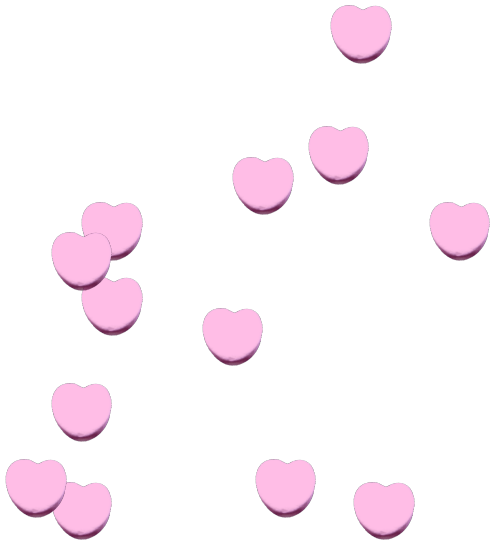

There are _____ pink hearts in the group below.

2.

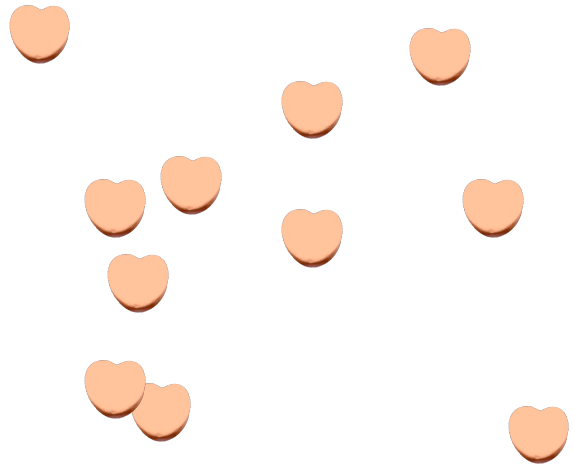

There are _____ orange hearts in the group below.

3.

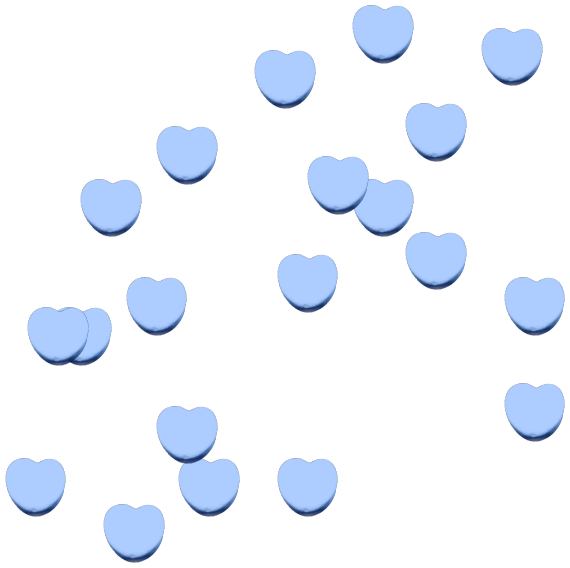

There are _____ blue hearts in the group below.

4.

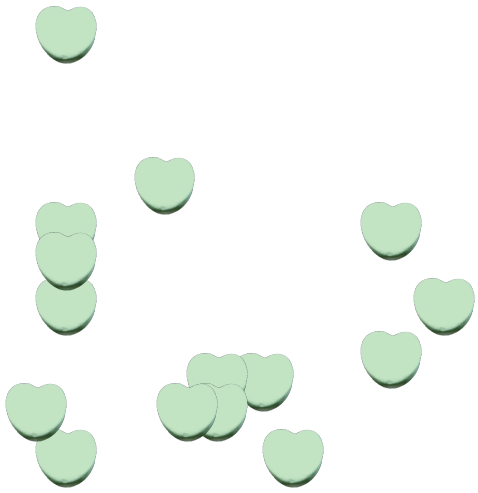

There are _____ green hearts in the group below.

Counting Candy Hearts (D) Answers

Name: _____ Date: _____

Count how many candy hearts there are in each group.

1.

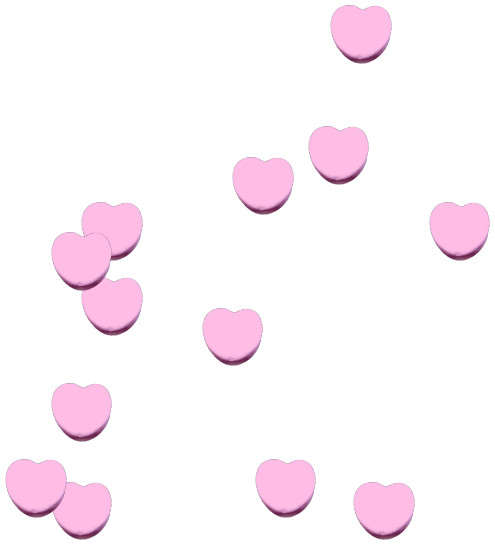

There are __13__ pink hearts in the group below.

2.

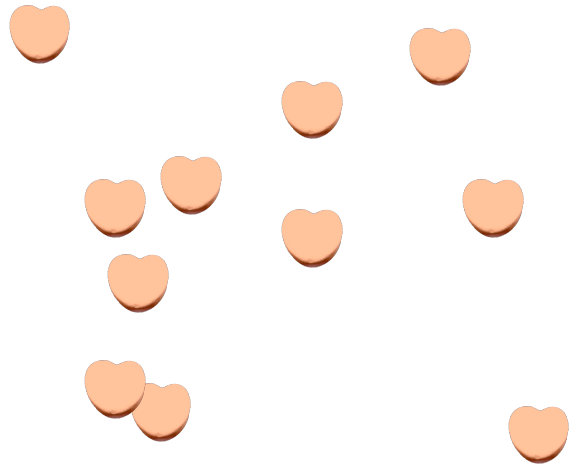

There are __11__ orange hearts in the group below.

3.

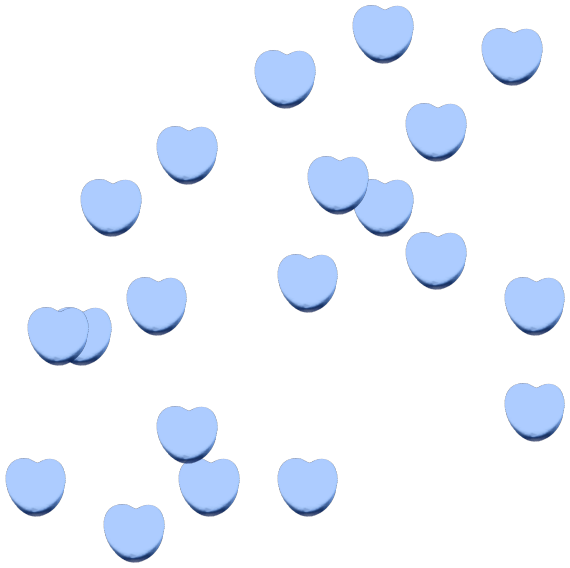

There are __20__ blue hearts in the group below.

4.

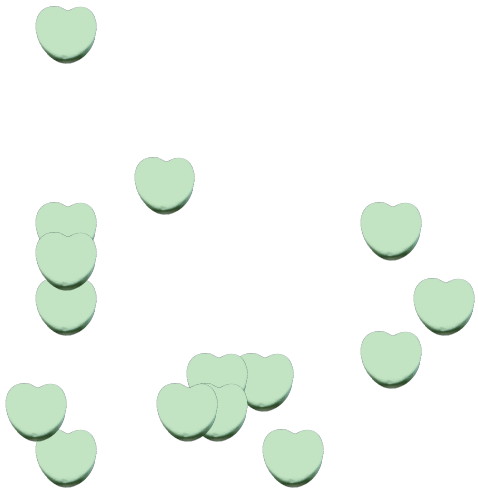

There are __15__ green hearts in the group below.