Valentine's Day Super Scatter (A)

Name: _____ Date: _____

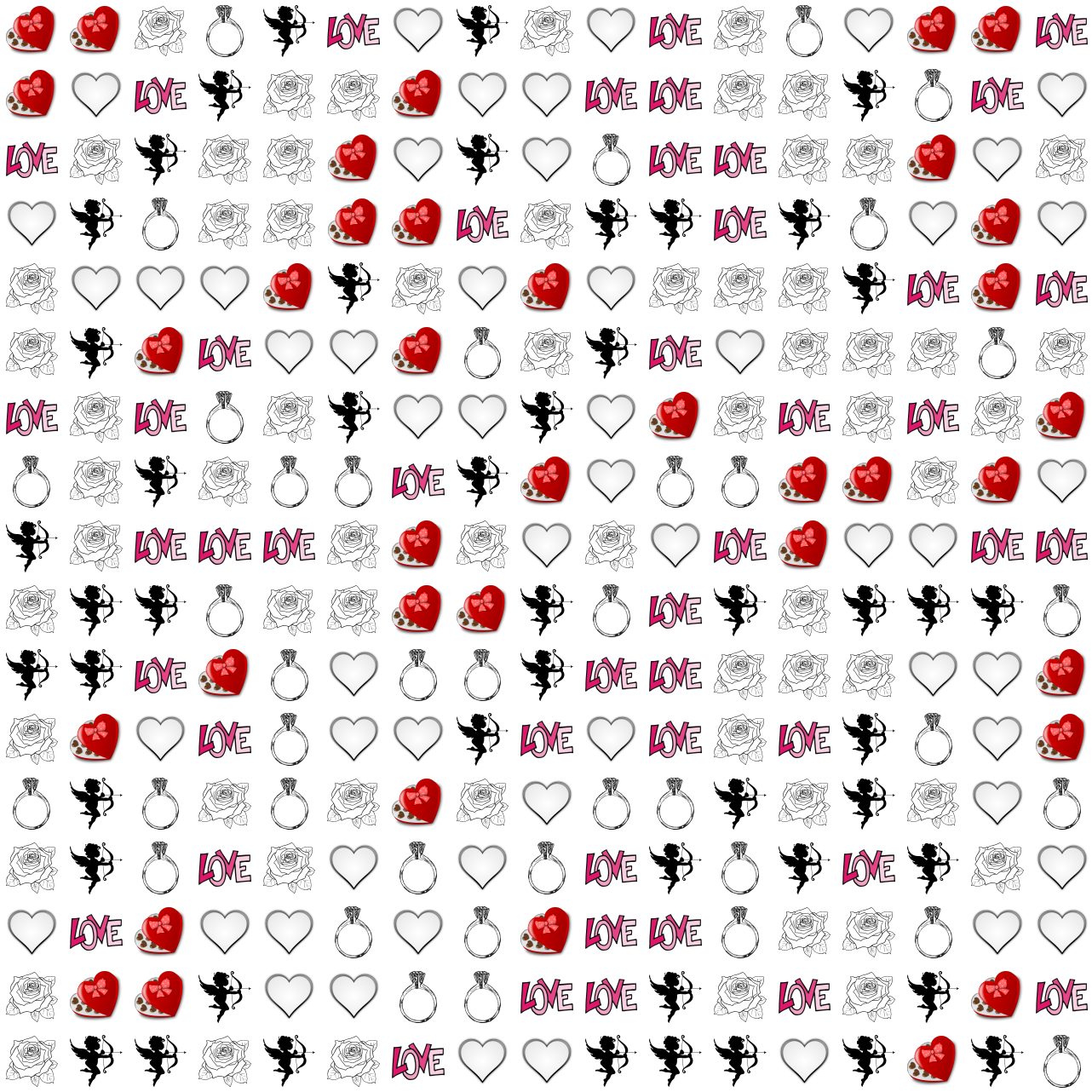

Count how many of each Valentine's Day item.

	Roses		Words of Love
	Cupids		Boxes of Chocolates
	Hearts		
	Diamond Rings		

Valentine's Day Super Scatter (A) Answers

Name: _____ Date: _____

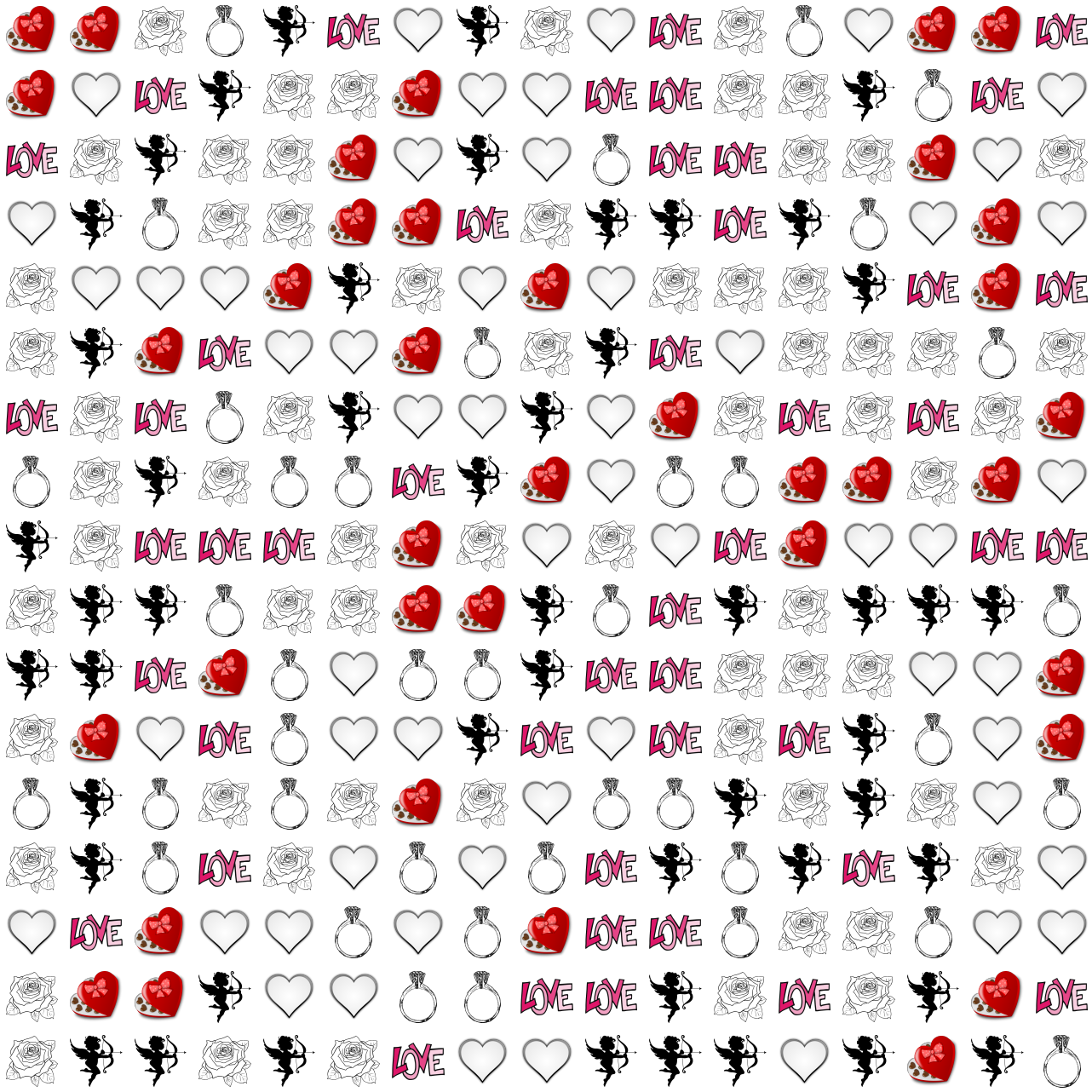

Count how many of each Valentine's Day item.

64	Roses	46	Words of Love
49	Cupids	37	Boxes of Chocolates
54	Hearts		
39	Diamond Rings		

Valentine's Day Super Scatter (B)

Name: _____ Date: _____

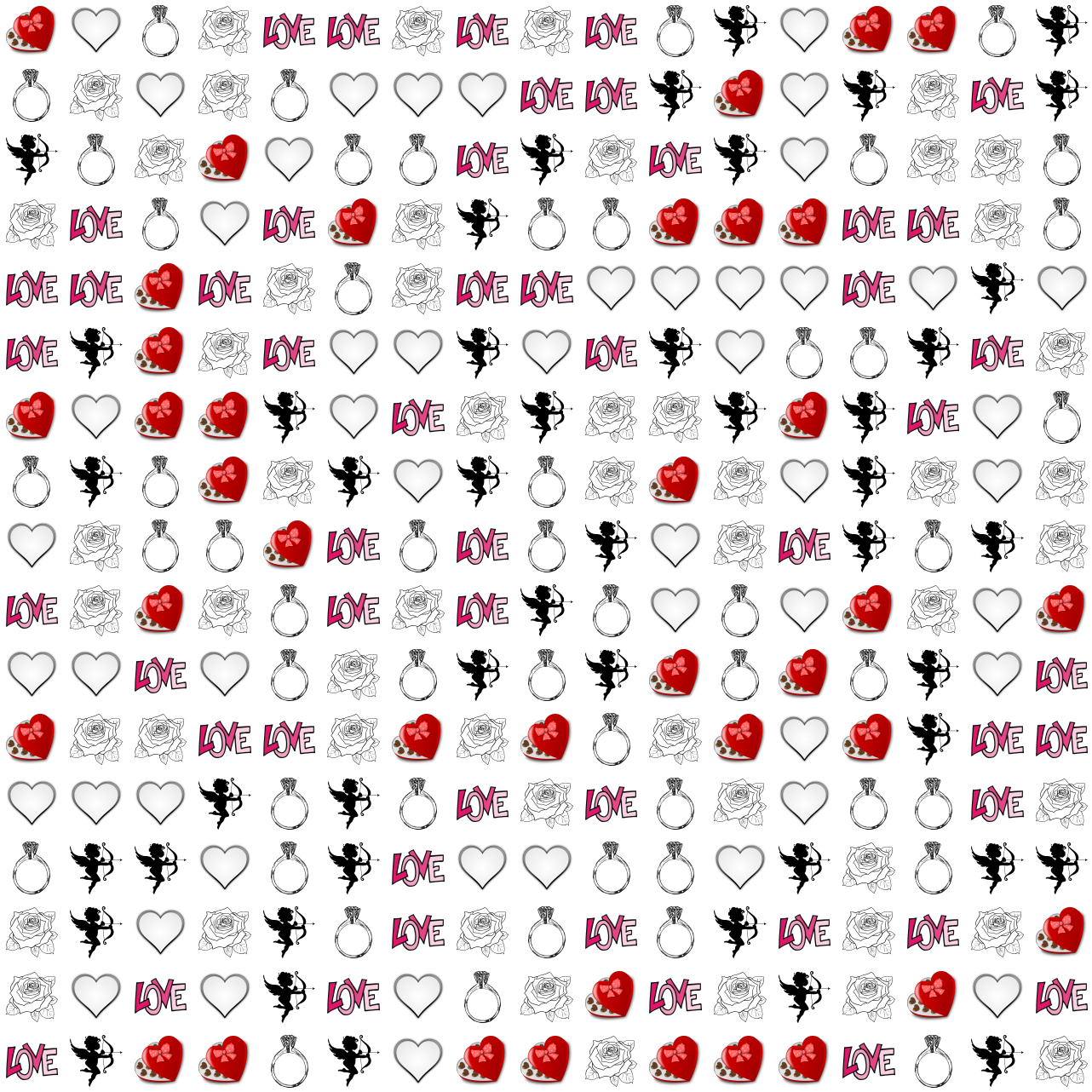

Count how many of each Valentine's Day item.

	Roses		Words of Love
	Cupids		Boxes of Chocolates
	Hearts		
	Diamond Rings		

Valentine's Day Super Scatter (B) Answers

Name: _____ Date: _____

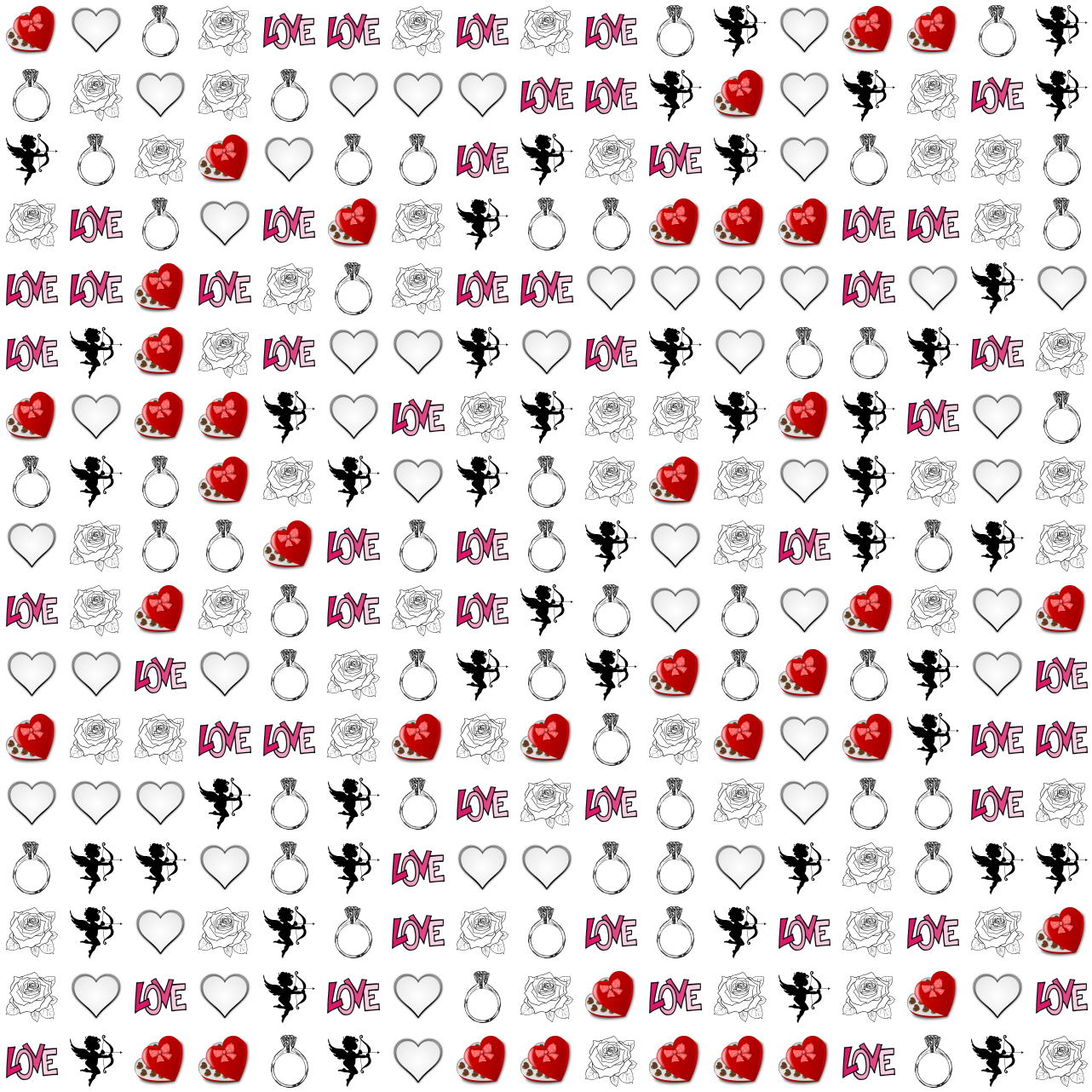

Count how many of each Valentine's Day item.

53	Roses	51	Words of Love
46	Cupids	38	Boxes of Chocolates
50	Hearts		
51	Diamond Rings		

Valentine's Day Super Scatter (C)

Name: _____ Date: _____

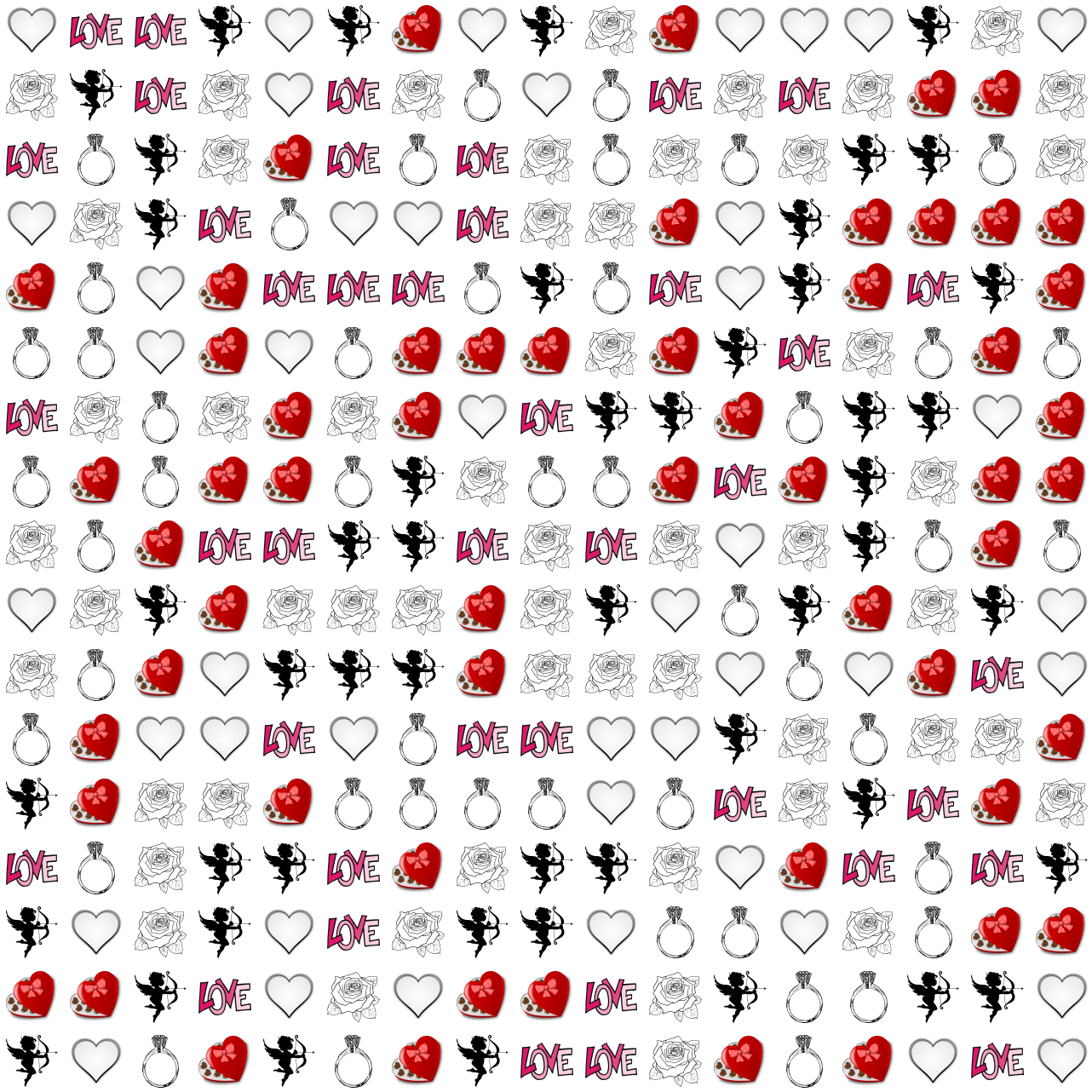

Count how many of each Valentine's Day item.

	Roses		Words of Love
	Cupids		Boxes of Chocolates
	Hearts		
	Diamond Rings		

Valentine's Day Super Scatter (C) Answers

Name: _____ Date: _____

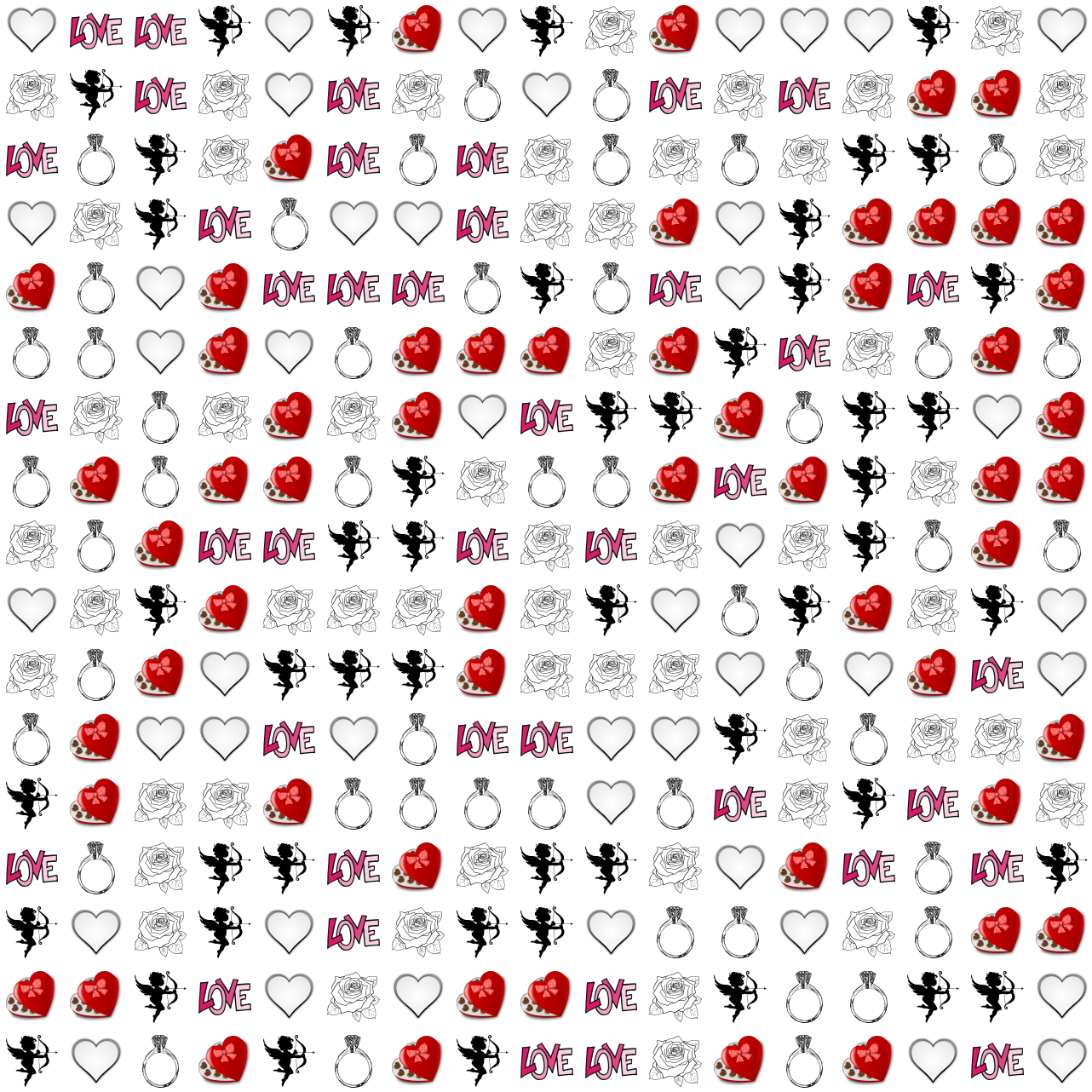

Count how many of each Valentine's Day item.

53	Roses	40	Words of Love
49	Cupids	56	Boxes of Chocolates
44	Hearts		
47	Diamond Rings		

Valentine's Day Super Scatter (D)

Name: _____ Date: _____

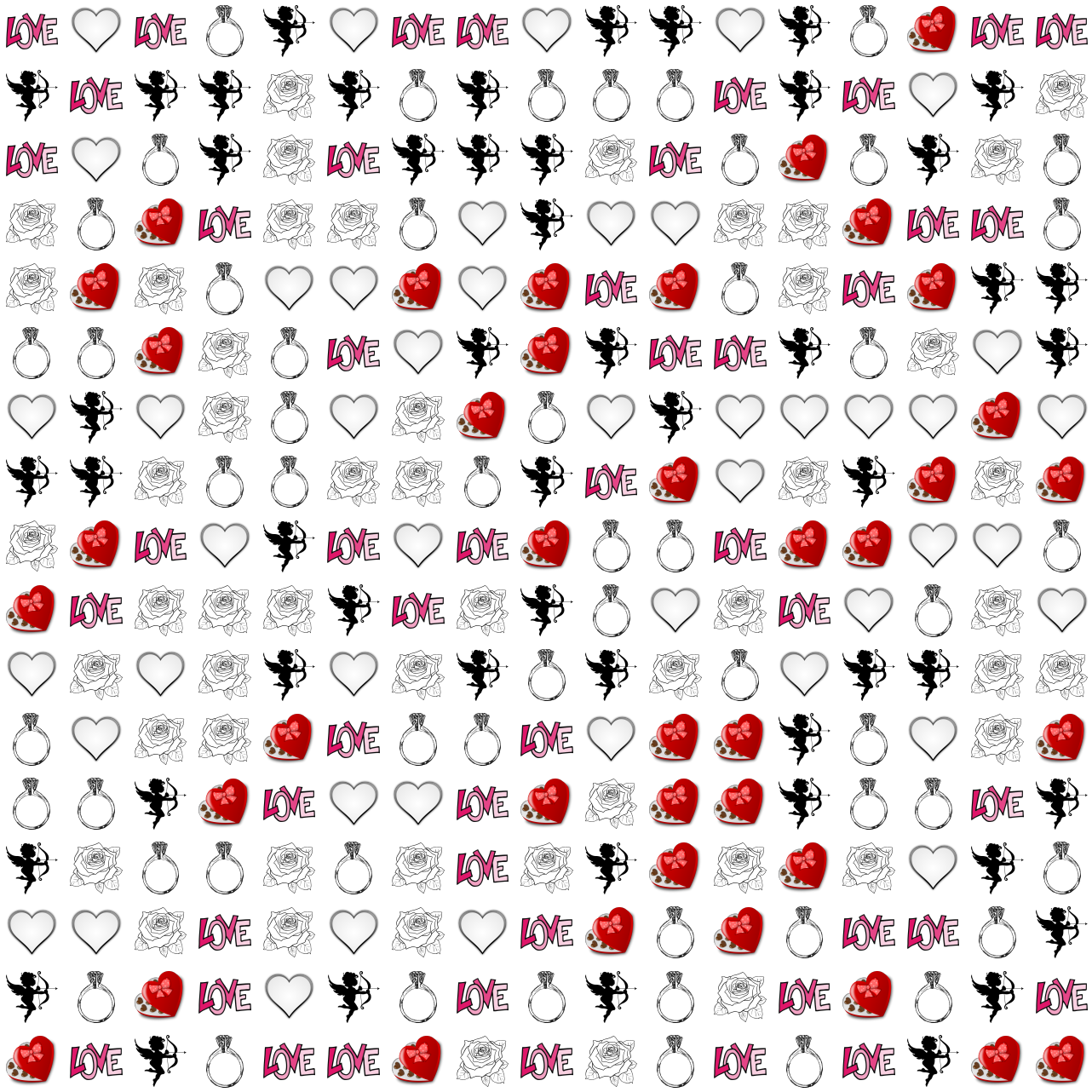

Count how many of each Valentine's Day item.

	Roses		Words of Love
	Cupids		Boxes of Chocolates
	Hearts		
	Diamond Rings		

Valentine's Day Super Scatter (D) Answers

Name: _____ Date: _____

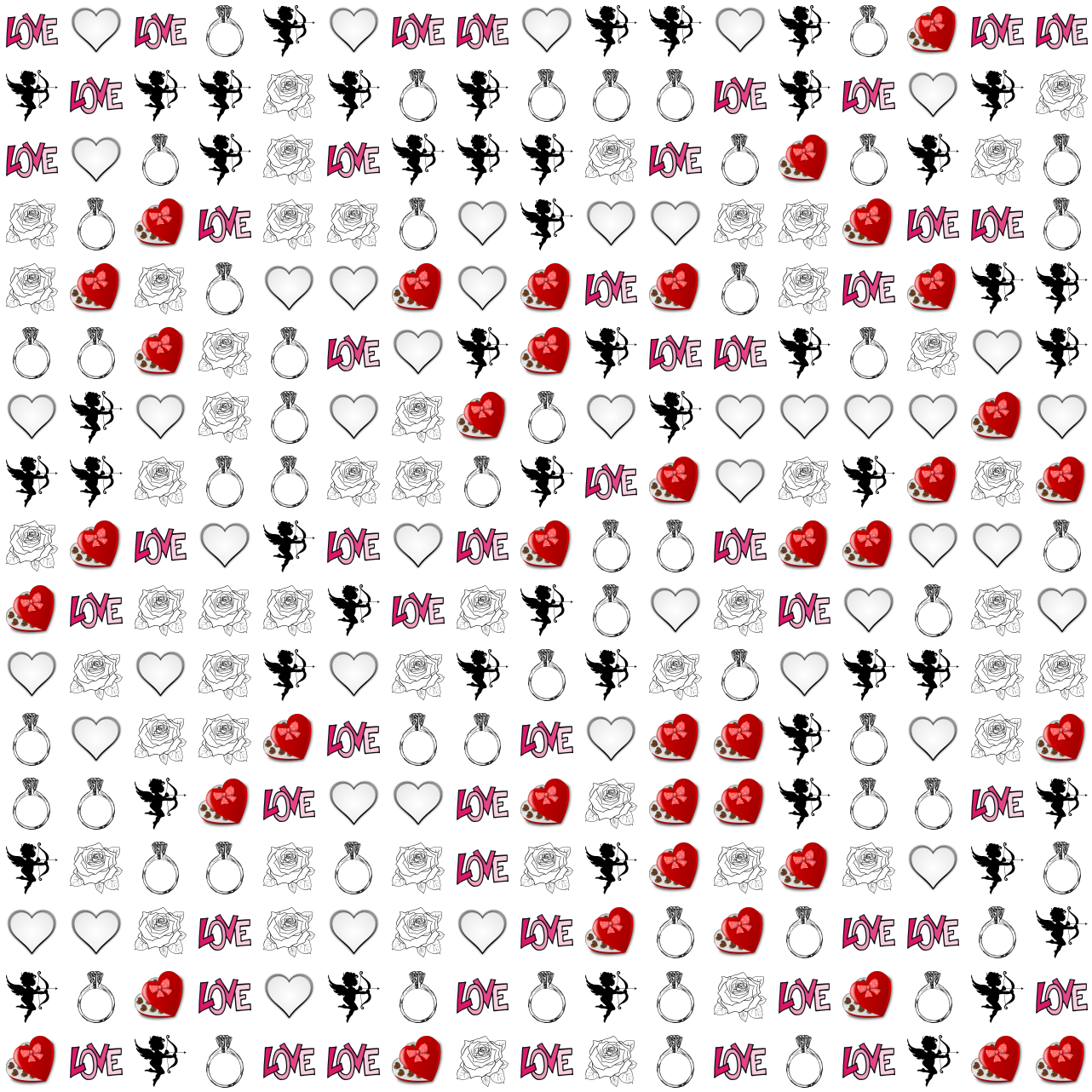

Count how many of each Valentine's Day item.

51	Roses	48	Words of Love
51	Cupids	39	Boxes of Chocolates
46	Hearts		
54	Diamond Rings		

Valentine's Day Super Scatter (E)

Name: _____ Date: _____

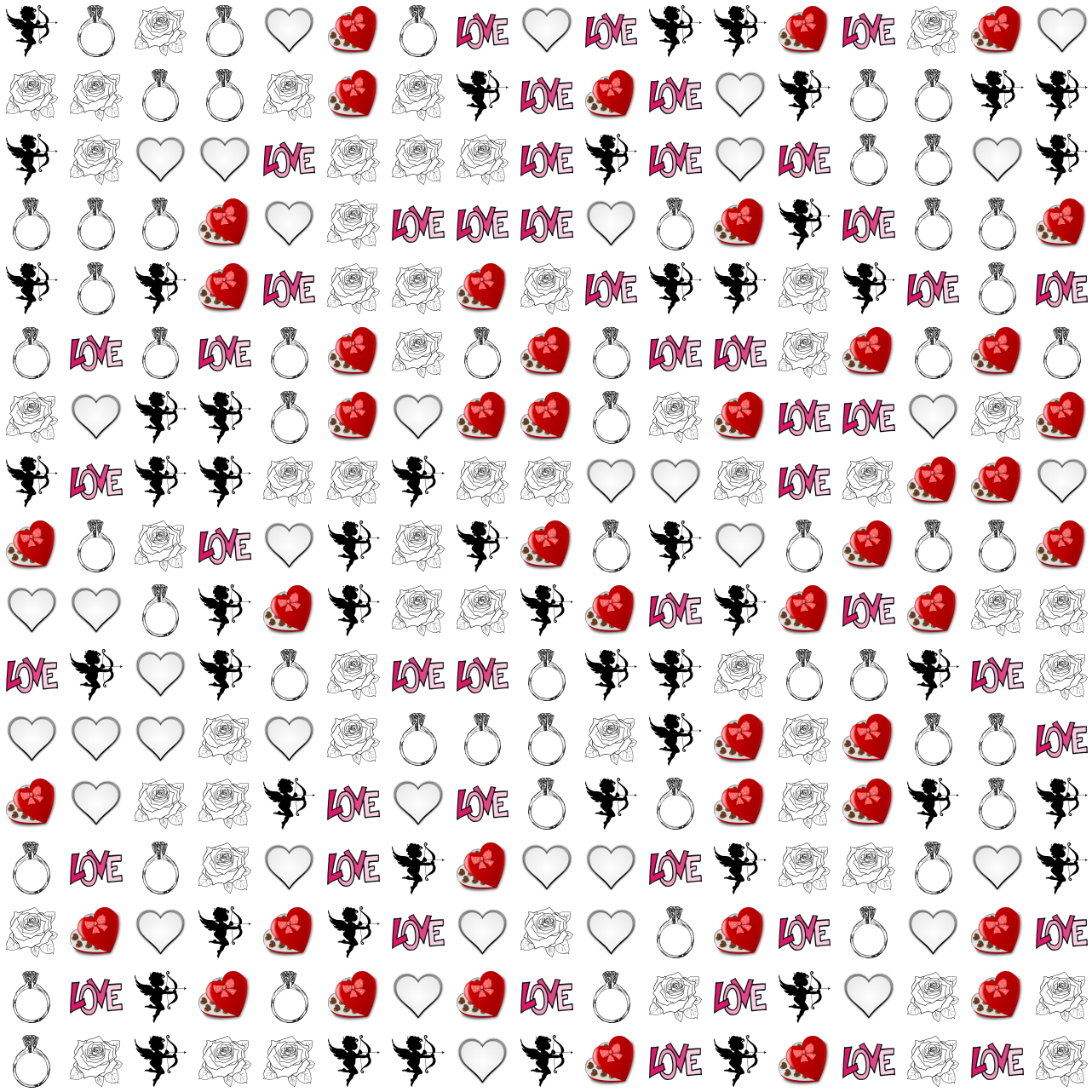

Count how many of each Valentine's Day item.

	Roses		Words of Love
	Cupids		Boxes of Chocolates
	Hearts		
	Diamond Rings		

Valentine's Day Super Scatter (E) Answers

Name: _____ Date: _____

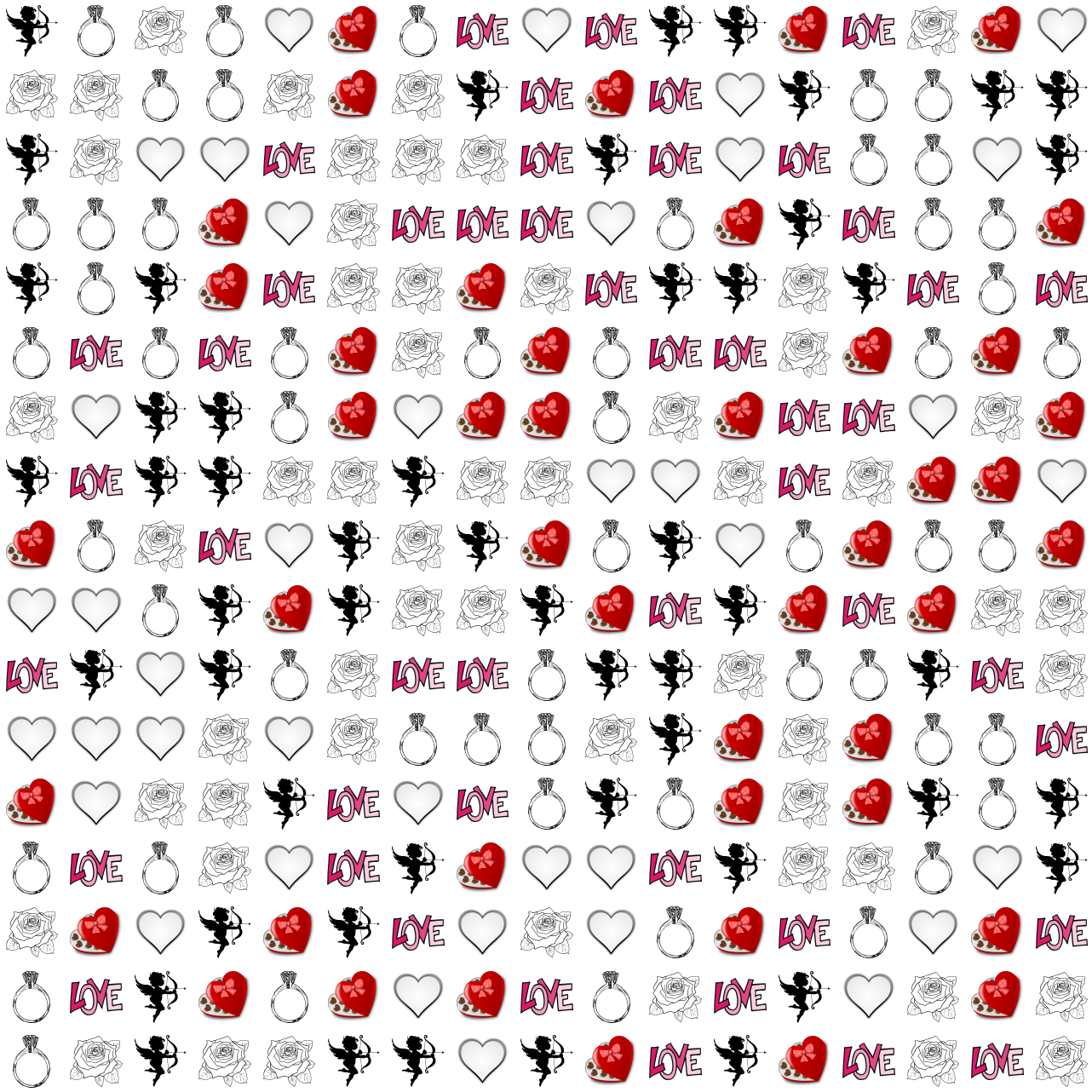

Count how many of each Valentine's Day item.

55	Roses	47	Words of Love
51	Cupids	45	Boxes of Chocolates
38	Hearts		
53	Diamond Rings		

Valentine's Day Super Scatter (F)

Name: _____ Date: _____

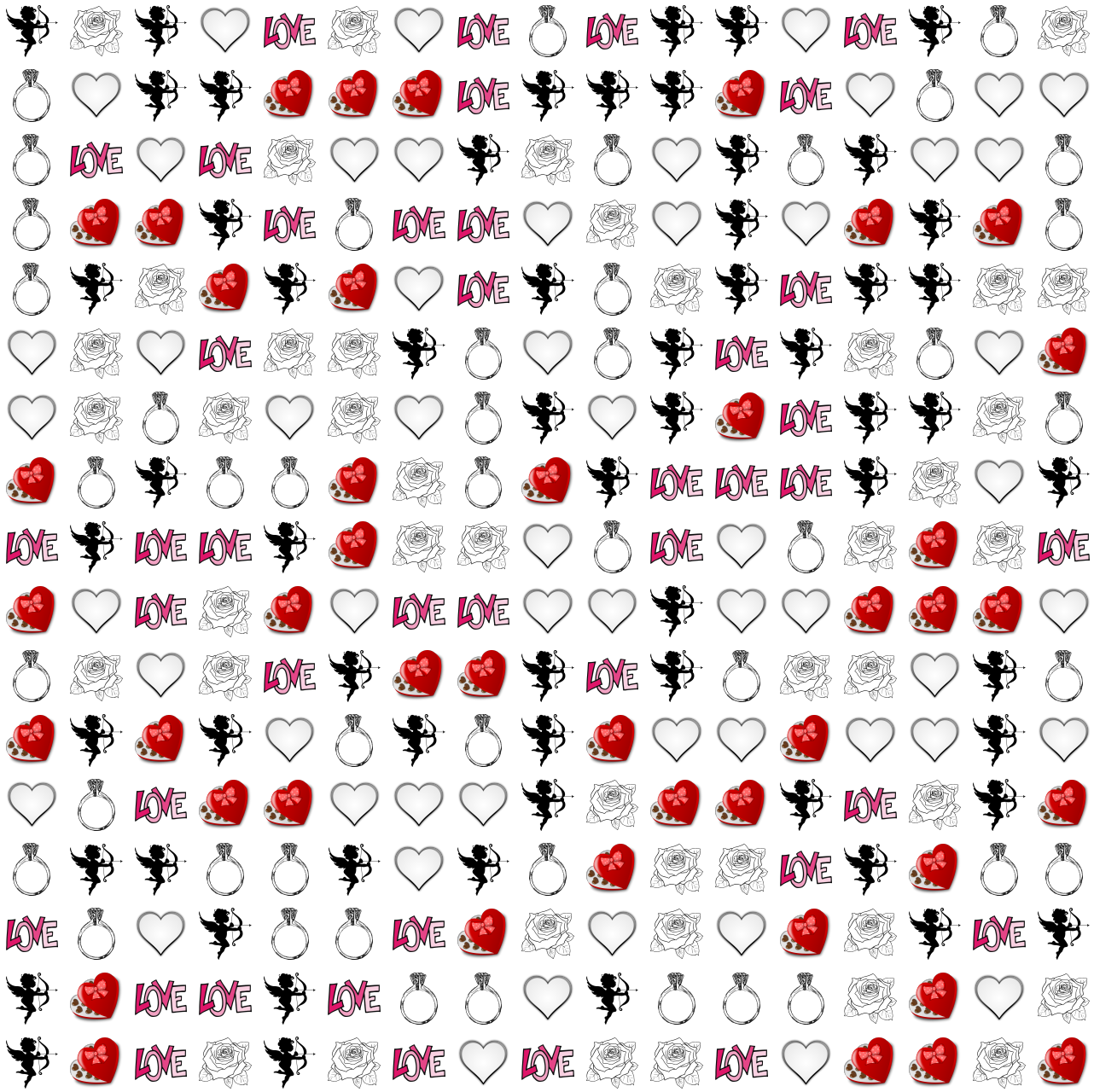

Count how many of each Valentine's Day item.

	Roses		Words of Love
	Cupids		Boxes of Chocolates
	Hearts		
	Diamond Rings		

Valentine's Day Super Scatter (F) Answers

Name: _____ Date: _____

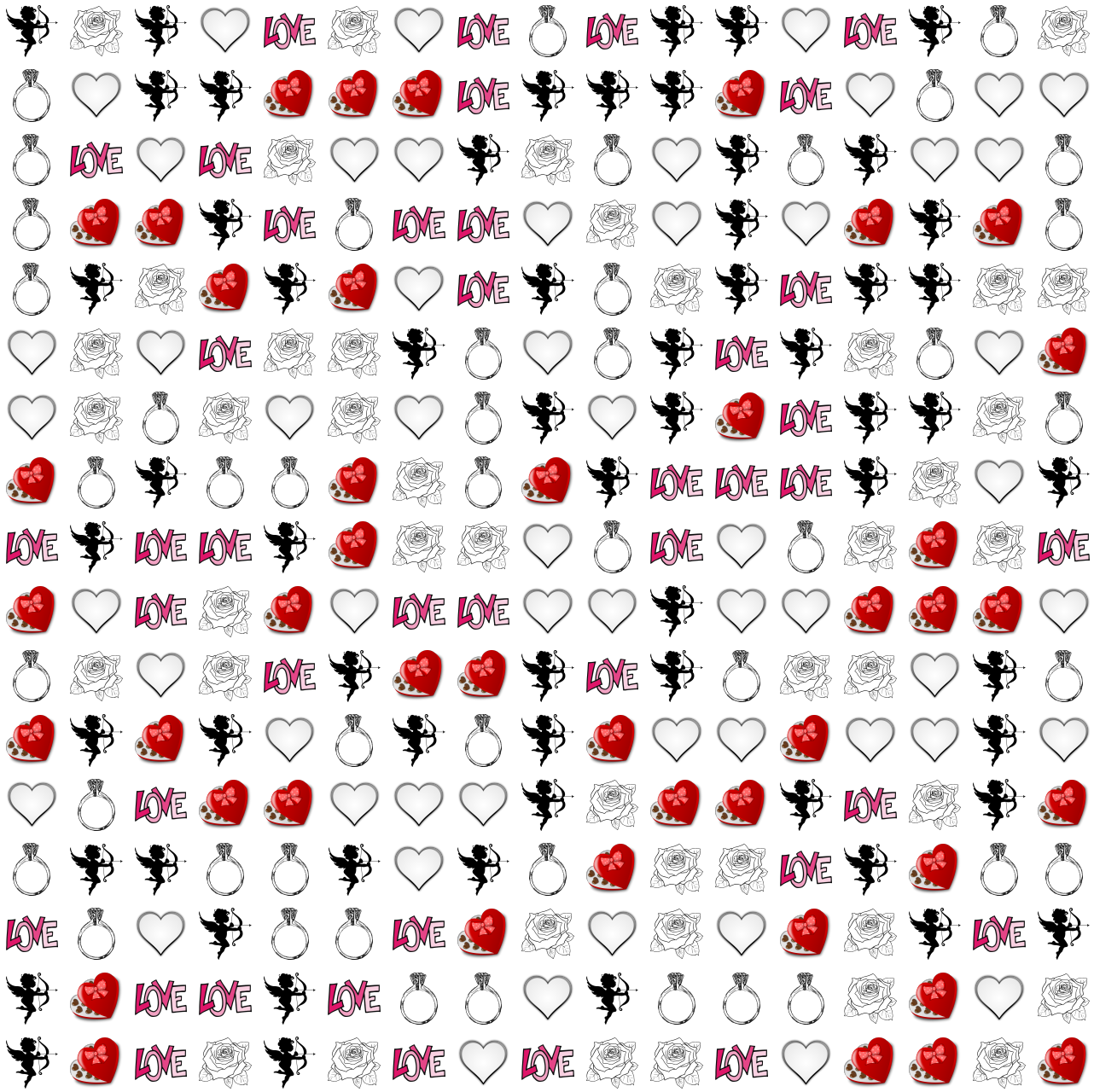

Count how many of each Valentine's Day item.

43	Roses	42	Words of Love
61	Cupids	43	Boxes of Chocolates
55	Hearts		
45	Diamond Rings		

Valentine's Day Super Scatter (G)

Name: _____ Date: _____

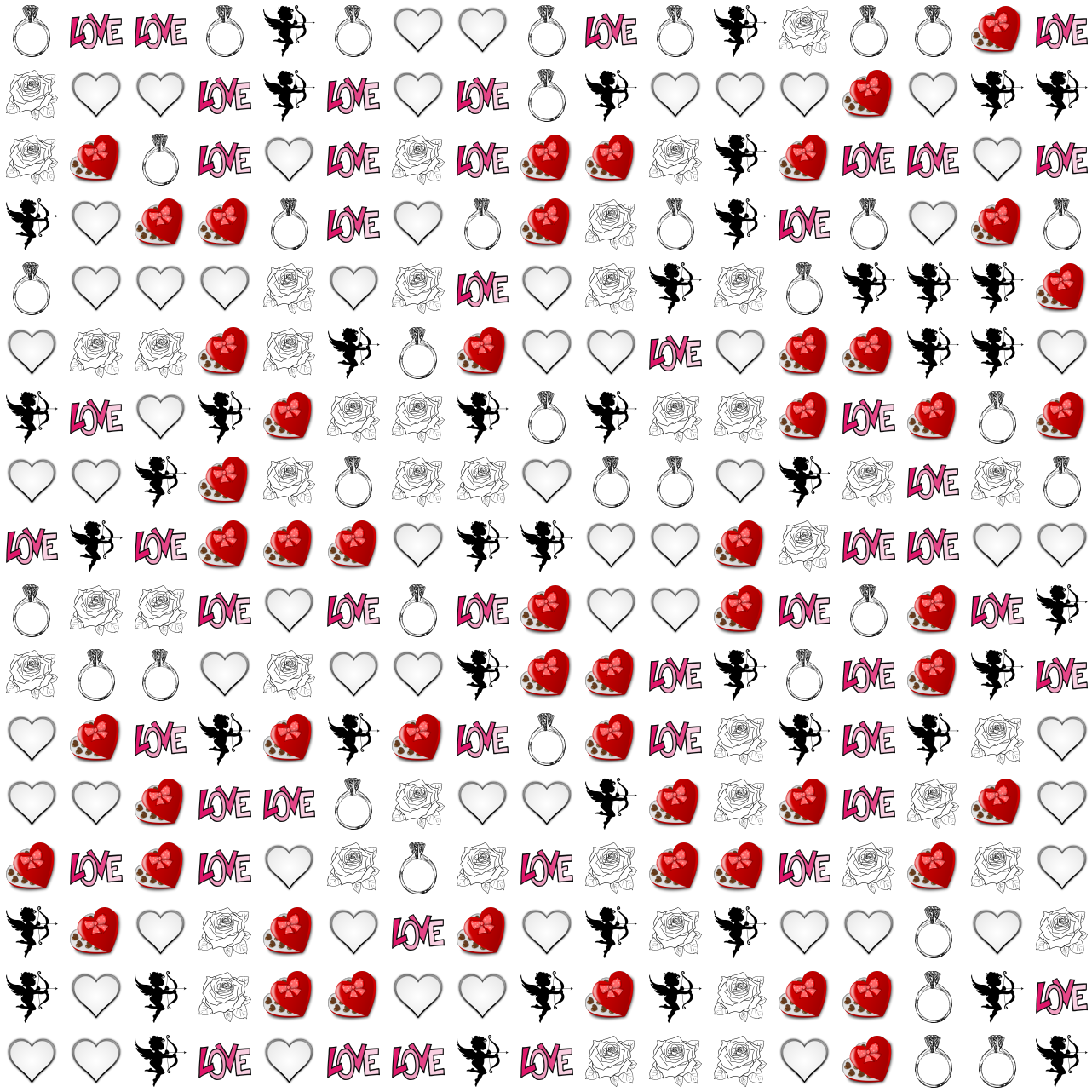

Count how many of each Valentine's Day item.

	Roses		Words of Love
	Cupids		Boxes of Chocolates
	Hearts		
	Diamond Rings		

Valentine's Day Super Scatter (G) Answers

Name: _____ Date: _____

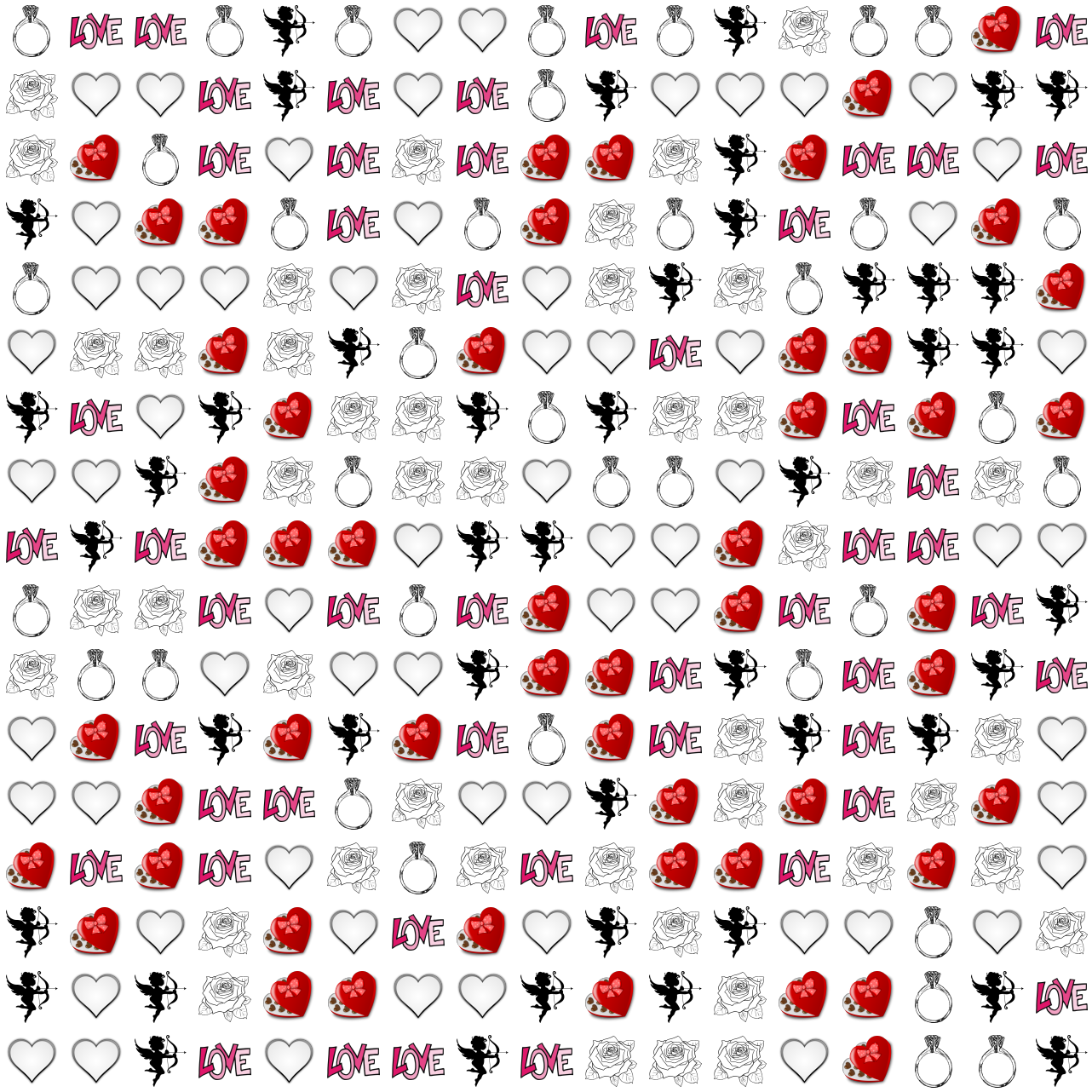

Count how many of each Valentine's Day item.

45	Roses	49	Words of Love
45	Cupids	52	Boxes of Chocolates
62	Hearts		
36	Diamond Rings		

Valentine's Day Super Scatter (H)

Name: _____ Date: _____

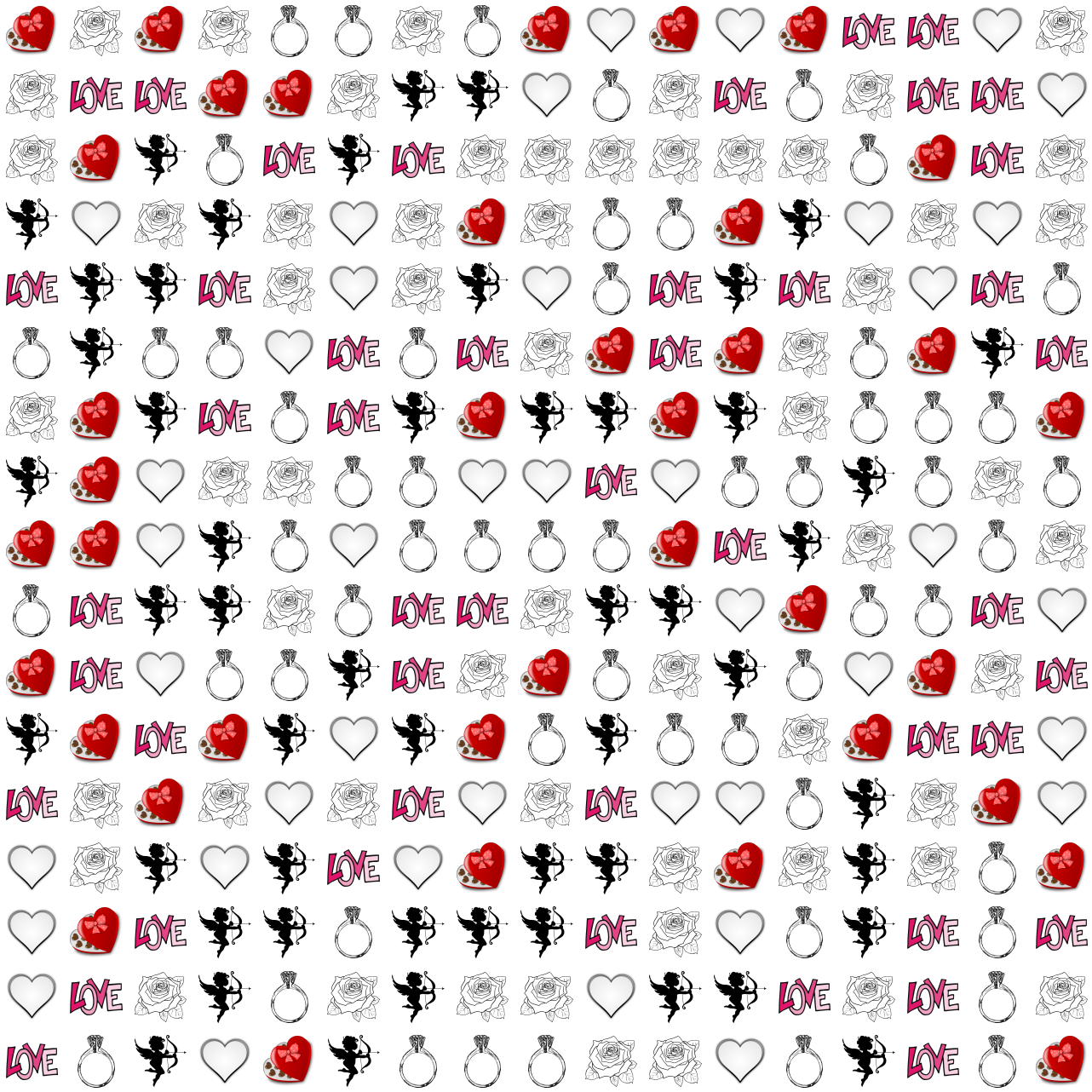

Count how many of each Valentine's Day item.

[ ]	Roses	[ ]	Words of Love
[ ]	Cupids	[ ]	Boxes of Chocolates
[ ]	Hearts		
[ ]	Diamond Rings		

Valentine's Day Super Scatter (H) Answers

Name: _____ Date: _____

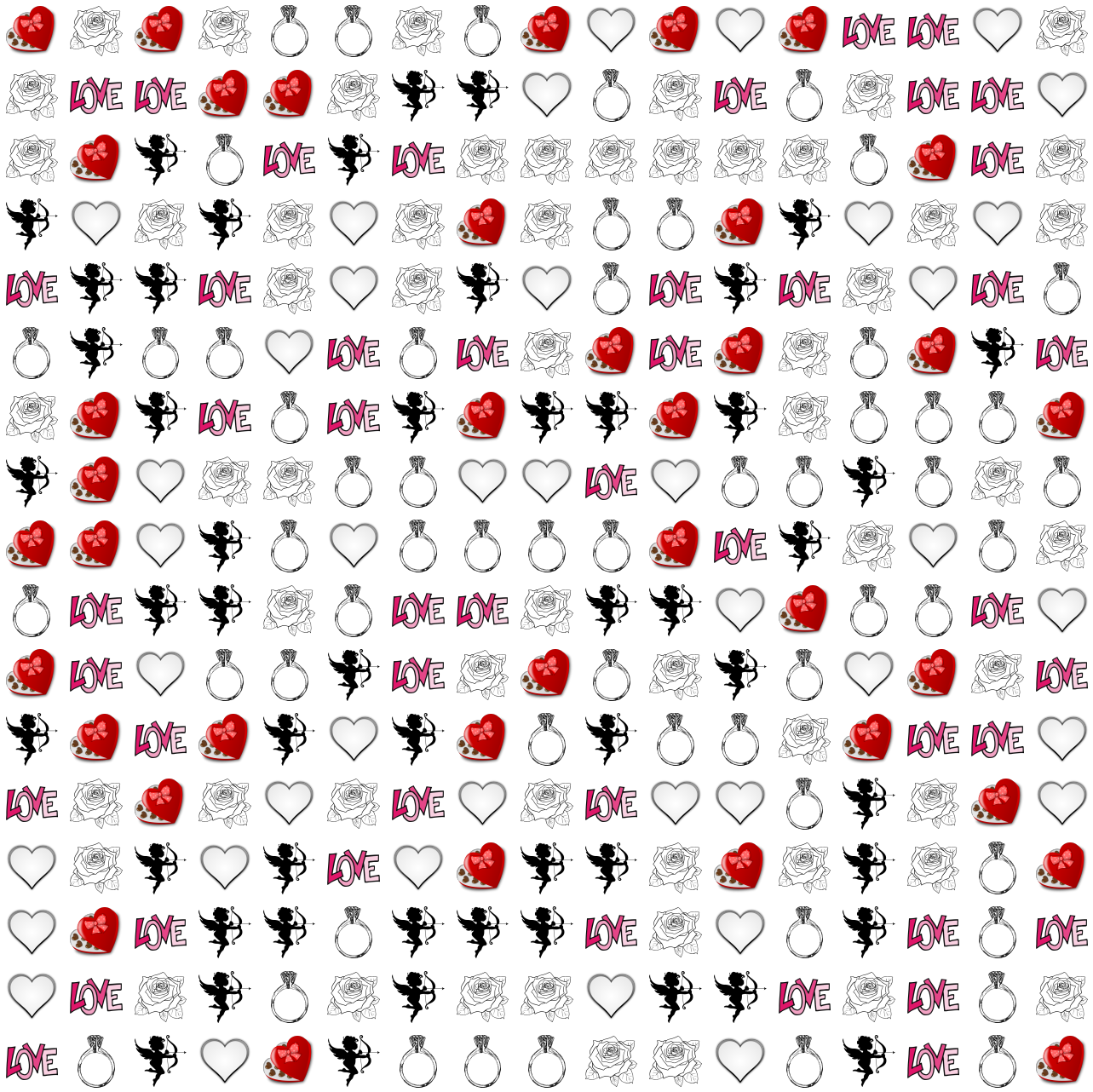

Count how many of each Valentine's Day item.

58	Roses	46	Words of Love
51	Cupids	38	Boxes of Chocolates
40	Hearts		
56	Diamond Rings		

Valentine's Day Super Scatter (I)

Name: _____ Date: _____

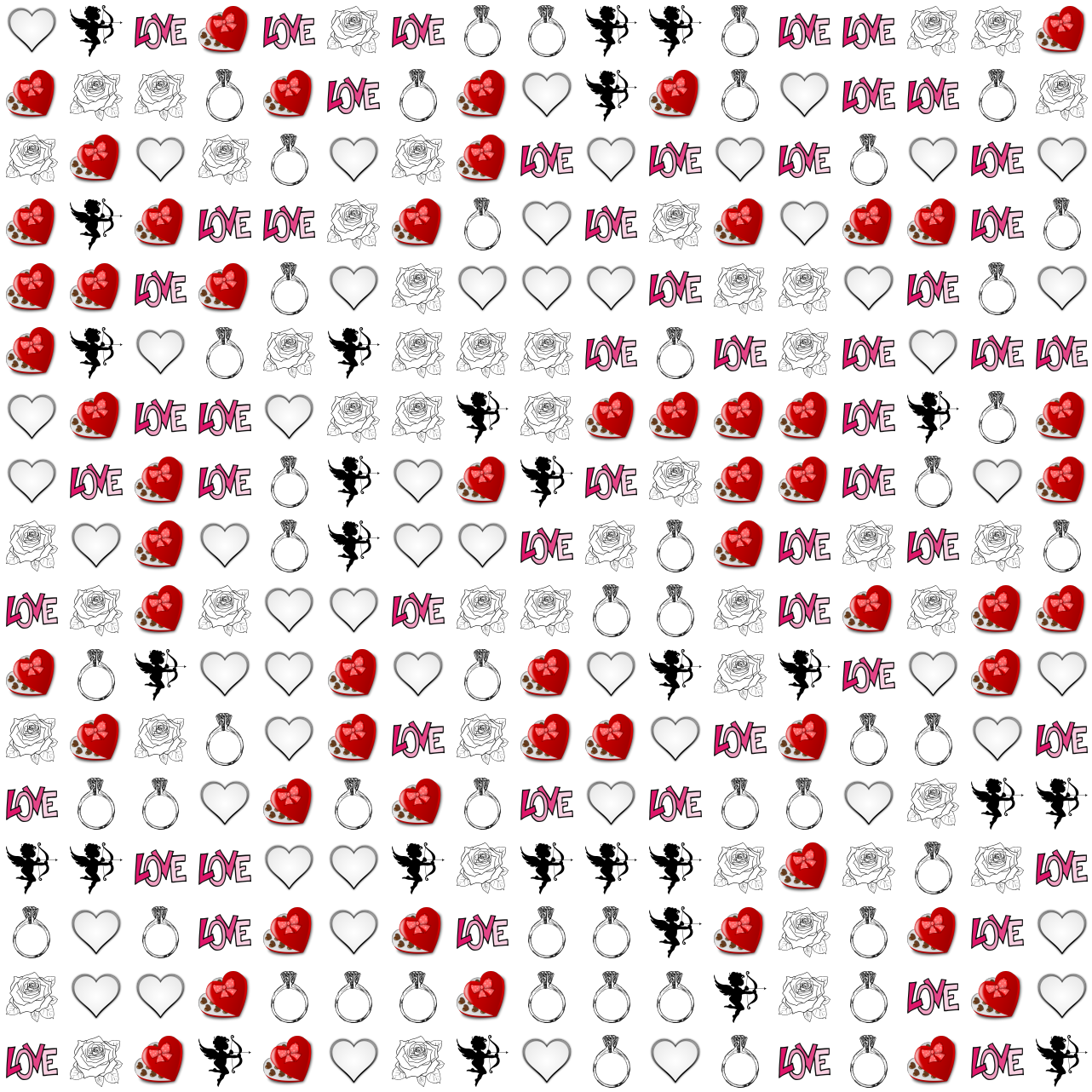

Count how many of each Valentine's Day item.

	Roses		Words of Love
	Cupids		Boxes of Chocolates
	Hearts		
	Diamond Rings		

Valentine's Day Super Scatter (I) Answers

Name: _____ Date: _____

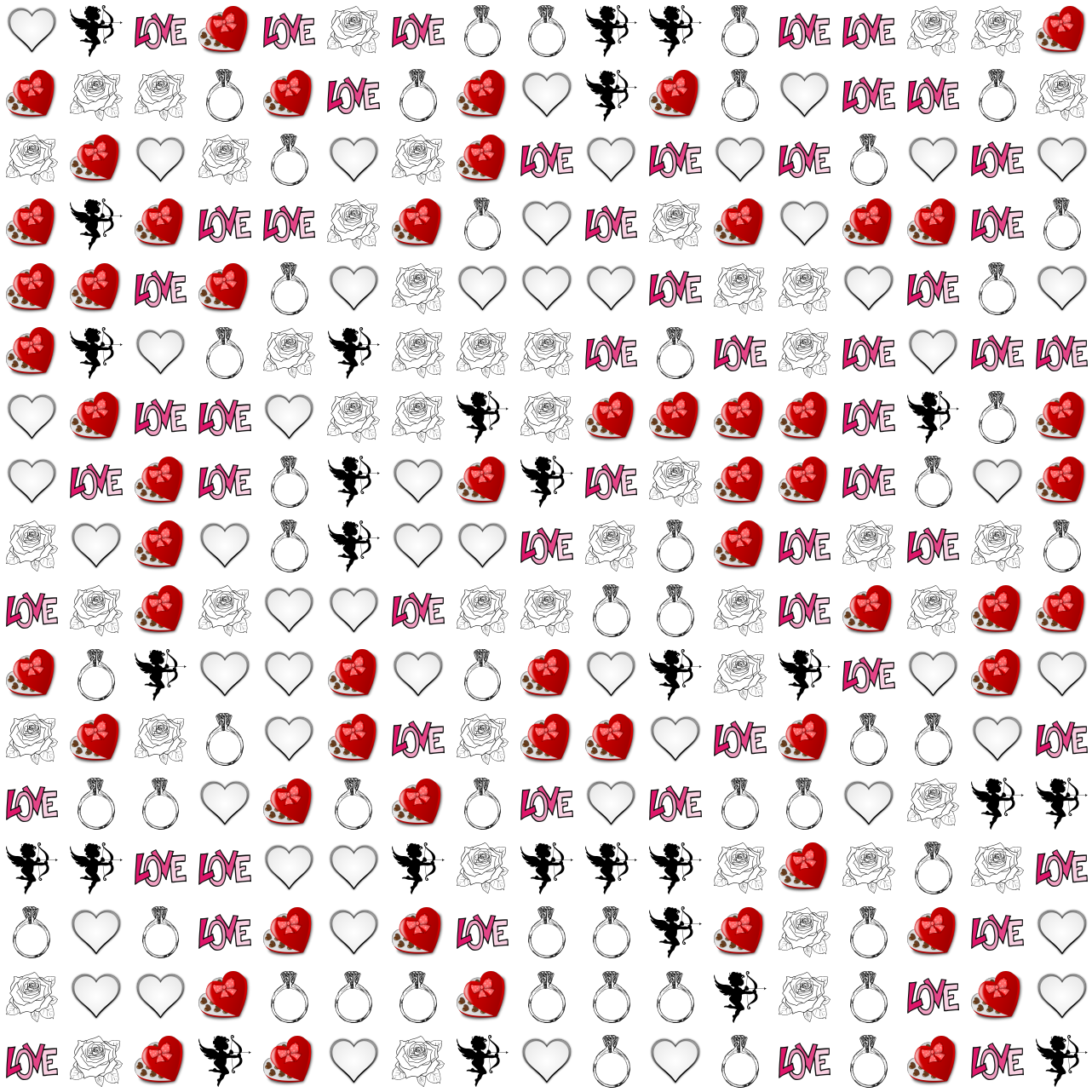

Count how many of each Valentine's Day item.

47	Roses	54	Words of Love
28	Cupids	57	Boxes of Chocolates
53	Hearts		
50	Diamond Rings		

Valentine's Day Super Scatter (J)

Name: _____ Date: _____

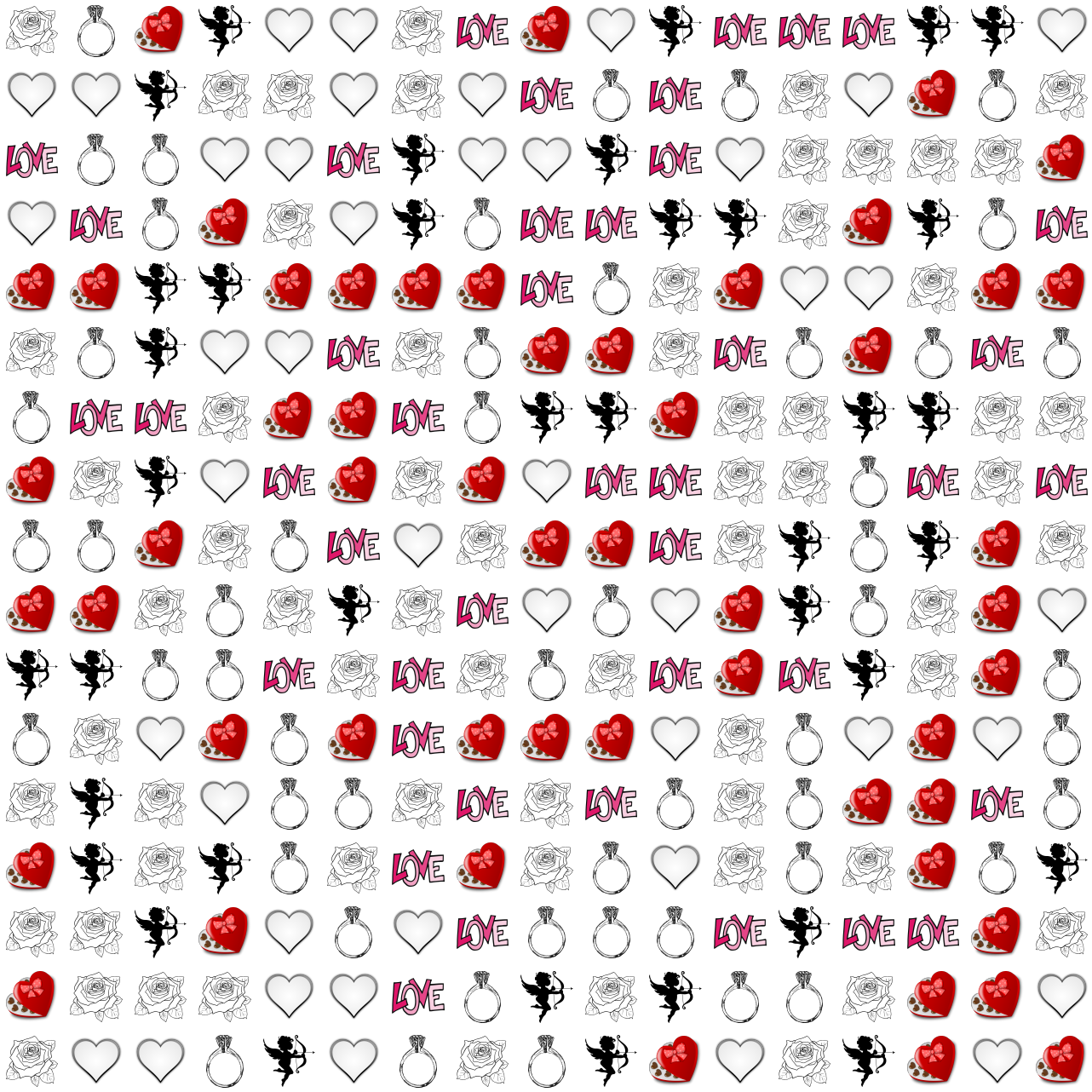

Count how many of each Valentine's Day item.

	Roses		Words of Love
	Cupids		Boxes of Chocolates
	Hearts		
	Diamond Rings		

Valentine's Day Super Scatter (J) Answers

Name: _____ Date: _____

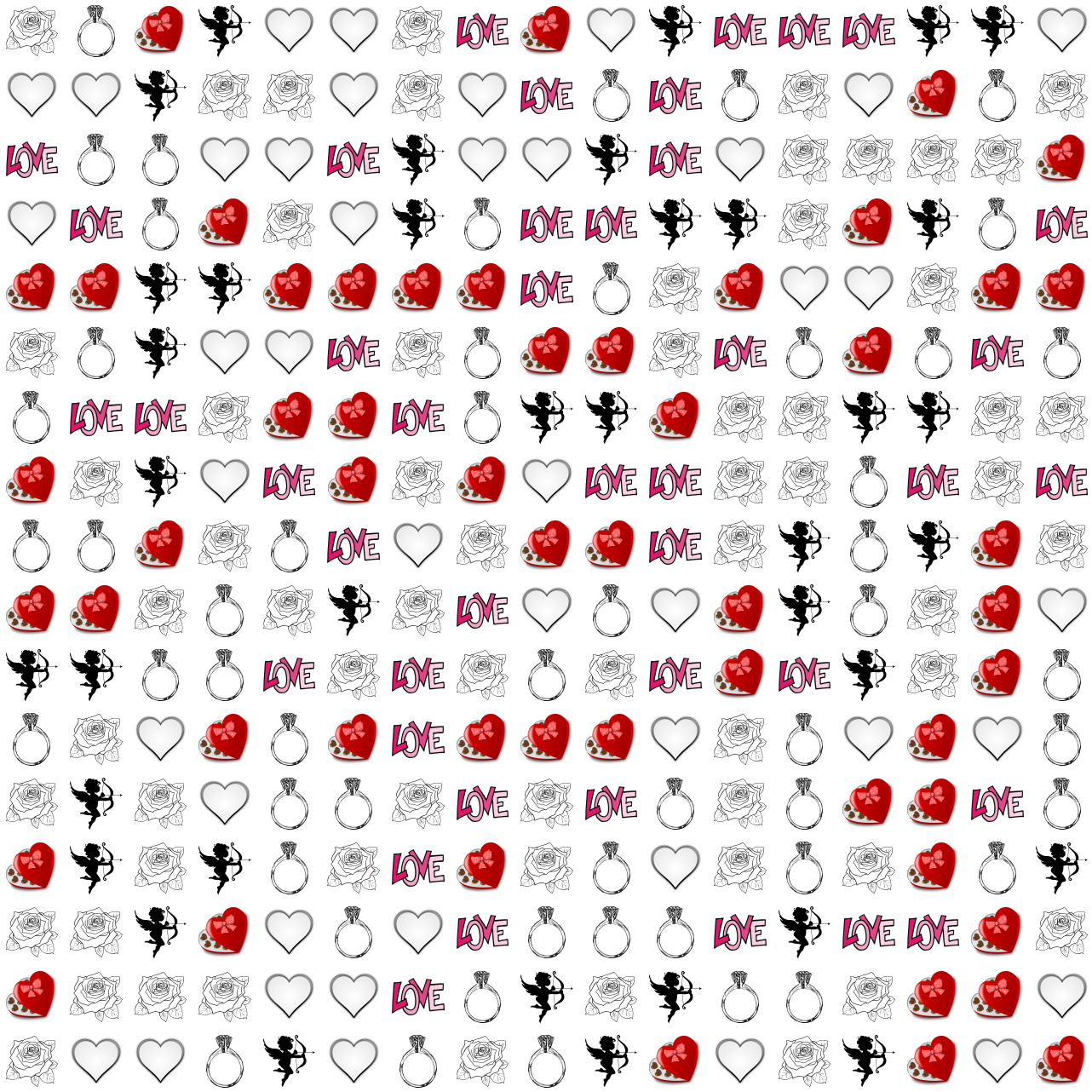

Count how many of each Valentine's Day item.

63	Roses	42	Words of Love
37	Cupids	53	Boxes of Chocolates
42	Hearts		
52	Diamond Rings		