Count the Cinnamon Hearts (A)

Count each group of cinnamon hearts.

1.

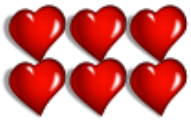

There are _____ cinnamon hearts in the group below.

2.

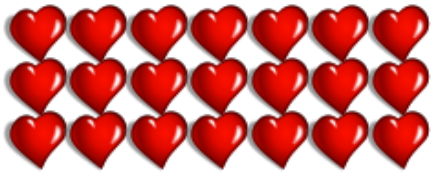

There are _____ cinnamon hearts in the group below.

3.

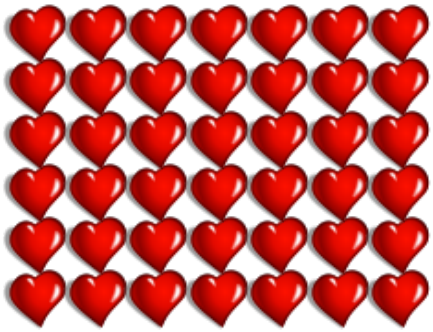

There are _____ cinnamon hearts in the group below.

4.

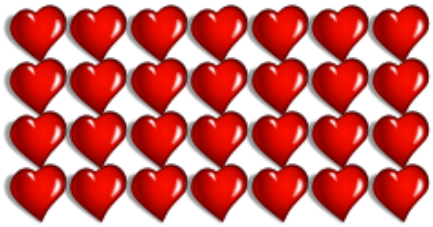

There are _____ cinnamon hearts in the group below.

5.

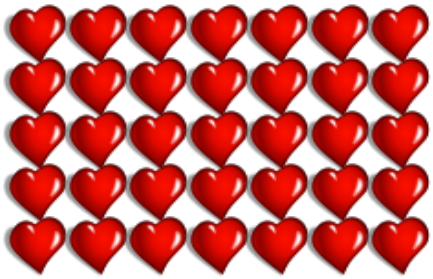

There are _____ cinnamon hearts in the group below.

6.

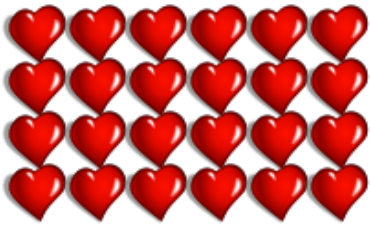

There are _____ cinnamon hearts in the group below.

Count the Cinnamon Hearts (A) Answers

Count each group of cinnamon hearts.

1.

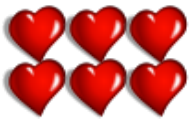

There are 6 cinnamon hearts in the group below.

2.

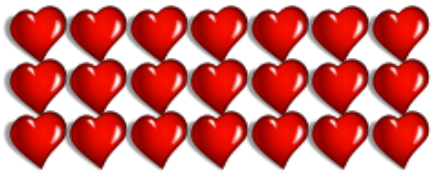

There are 21 cinnamon hearts in the group below.

3.

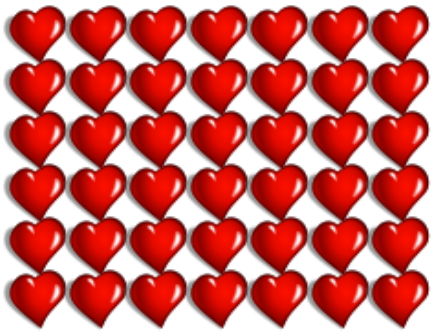

There are 42 cinnamon hearts in the group below.

4.

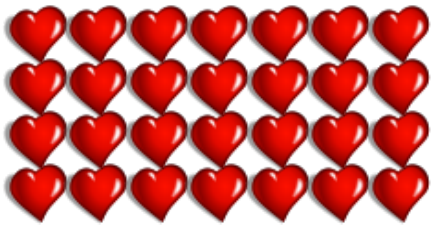

There are 28 cinnamon hearts in the group below.

5.

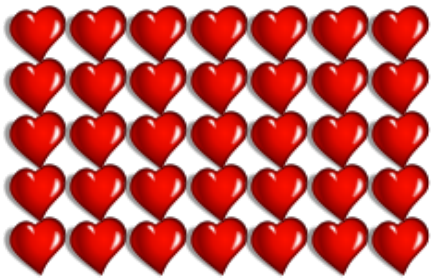

There are 35 cinnamon hearts in the group below.

6.

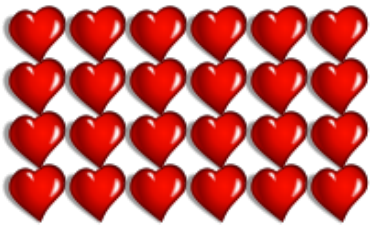

There are 24 cinnamon hearts in the group below.

Count the Cinnamon Hearts (B)

Count each group of cinnamon hearts.

1.

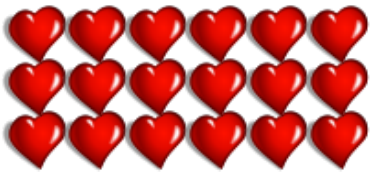

There are _____ cinnamon hearts in the group below.

2.

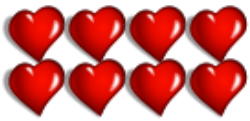

There are _____ cinnamon hearts in the group below.

3.

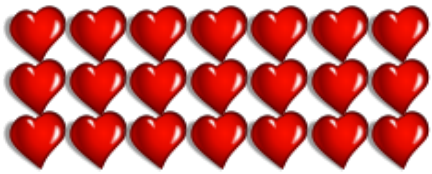

There are _____ cinnamon hearts in the group below.

4.

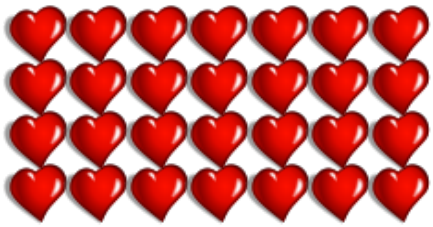

There are _____ cinnamon hearts in the group below.

5.

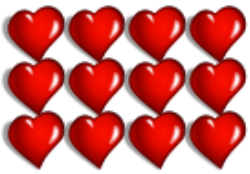

There are _____ cinnamon hearts in the group below.

6.

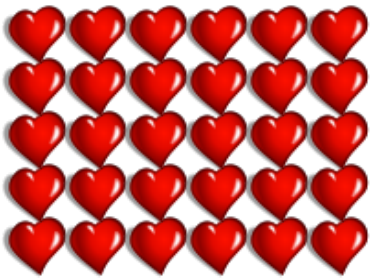

There are _____ cinnamon hearts in the group below.

Count the Cinnamon Hearts (B) Answers

Count each group of cinnamon hearts.

1.

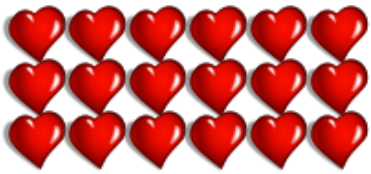

There are 18 cinnamon hearts in the group below.

2.

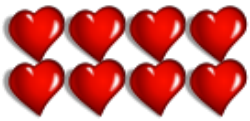

There are 8 cinnamon hearts in the group below.

3.

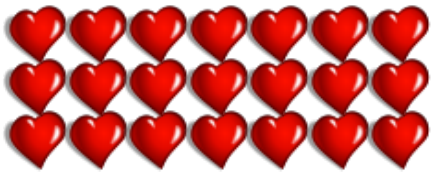

There are 21 cinnamon hearts in the group below.

4.

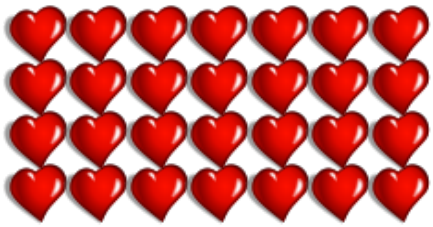

There are 28 cinnamon hearts in the group below.

5.

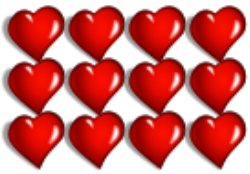

There are 12 cinnamon hearts in the group below.

6.

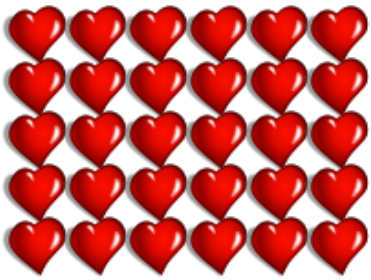

There are 30 cinnamon hearts in the group below.

Count the Cinnamon Hearts (C)

Count each group of cinnamon hearts.

1.

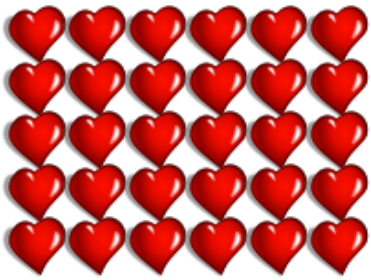

There are _____ cinnamon hearts in the group below.

2.

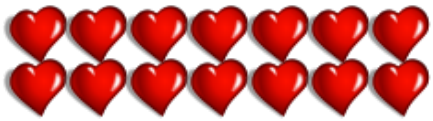

There are _____ cinnamon hearts in the group below.

3.

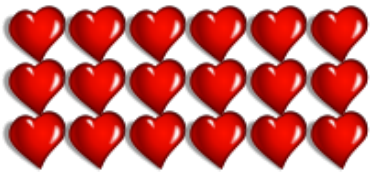

There are _____ cinnamon hearts in the group below.

4.

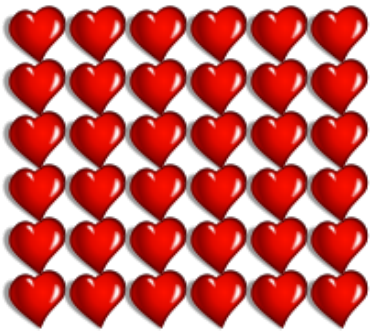

There are _____ cinnamon hearts in the group below.

5.

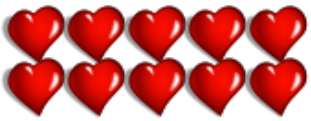

There are _____ cinnamon hearts in the group below.

6.

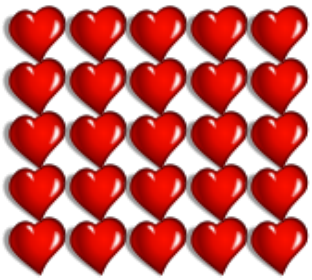

There are _____ cinnamon hearts in the group below.

Count the Cinnamon Hearts (C) Answers

Count each group of cinnamon hearts.

1.

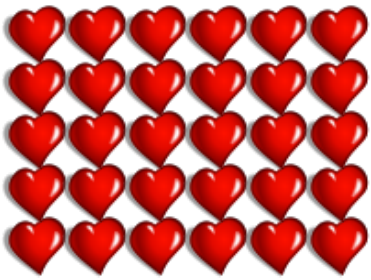

There are 30 cinnamon hearts in the group below.

2.

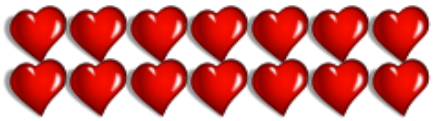

There are 14 cinnamon hearts in the group below.

3.

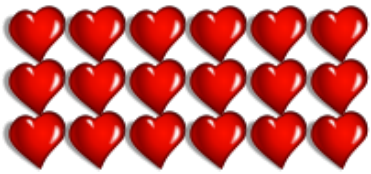

There are 18 cinnamon hearts in the group below.

4.

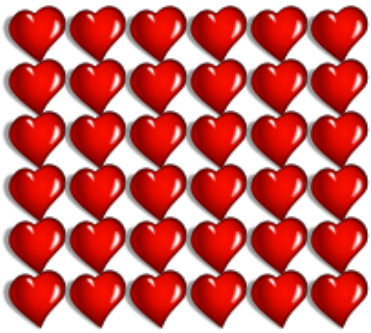

There are 36 cinnamon hearts in the group below.

5.

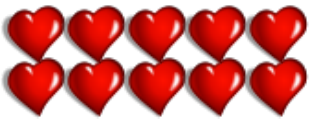

There are 10 cinnamon hearts in the group below.

6.

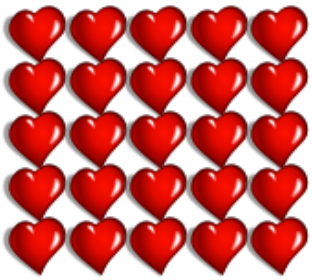

There are 25 cinnamon hearts in the group below.

Count the Cinnamon Hearts (D)

Count each group of cinnamon hearts.

1.

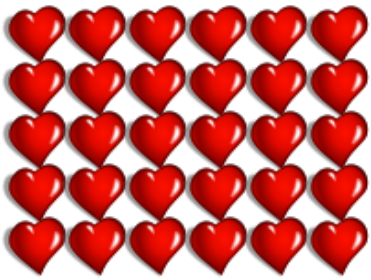

There are _____ cinnamon hearts in the group below.

2.

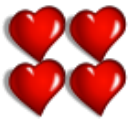

There are _____ cinnamon hearts in the group below.

3.

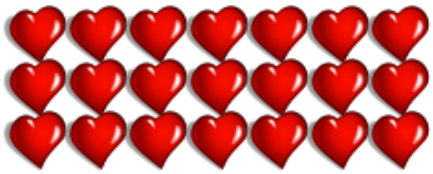

There are _____ cinnamon hearts in the group below.

4.

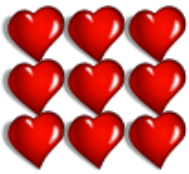

There are _____ cinnamon hearts in the group below.

5.

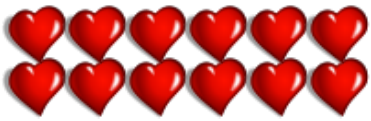

There are _____ cinnamon hearts in the group below.

6.

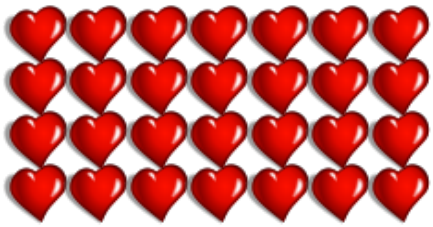

There are _____ cinnamon hearts in the group below.

Count the Cinnamon Hearts (♥) Answers

Count each group of cinnamon hearts.

1.

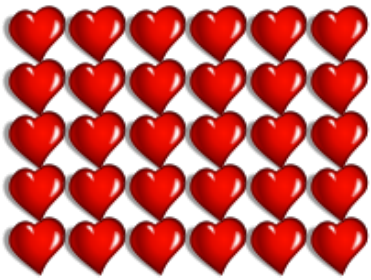

There are __30__ cinnamon hearts in the group below.

2.

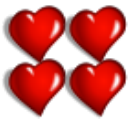

There are __4__ cinnamon hearts in the group below.

3.

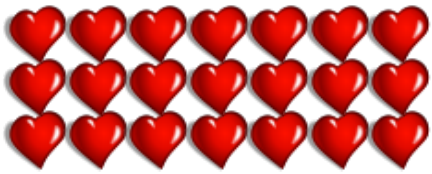

There are __21__ cinnamon hearts in the group below.

4.

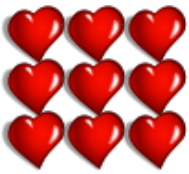

There are __9__ cinnamon hearts in the group below.

5.

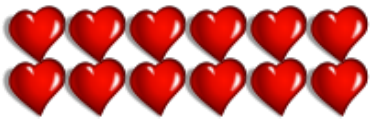

There are __12__ cinnamon hearts in the group below.

6.

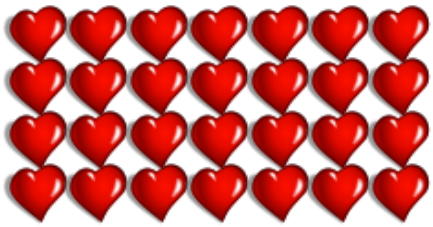

There are __28__ cinnamon hearts in the group below.

Happy Valentines Day from Math-Drills.com!

Count the Cinnamon Hearts (E)

Count each group of cinnamon hearts.

1.

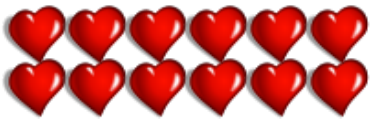

There are _____ cinnamon hearts in the group below.

2.

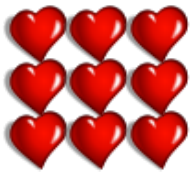

There are _____ cinnamon hearts in the group below.

3.

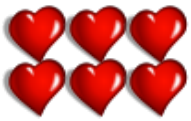

There are _____ cinnamon hearts in the group below.

4.

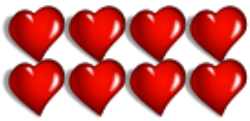

There are _____ cinnamon hearts in the group below.

5.

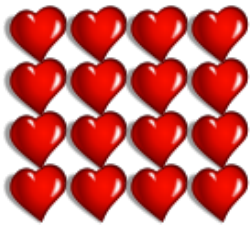

There are _____ cinnamon hearts in the group below.

6.

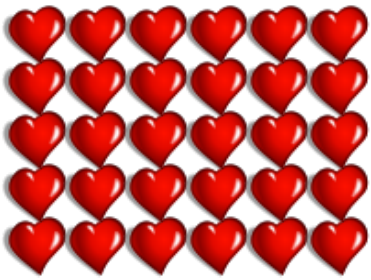

There are _____ cinnamon hearts in the group below.

Count the Cinnamon Hearts (E) Answers

Count each group of cinnamon hearts.

1.

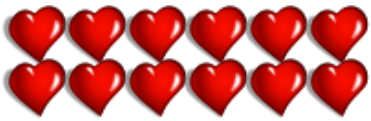

There are 12 cinnamon hearts in the group below.

2.

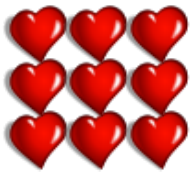

There are 9 cinnamon hearts in the group below.

3.

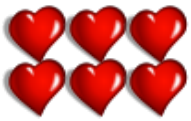

There are 6 cinnamon hearts in the group below.

4.

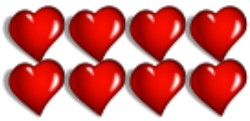

There are 8 cinnamon hearts in the group below.

5.

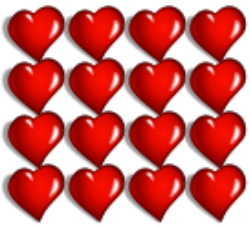

There are 16 cinnamon hearts in the group below.

6.

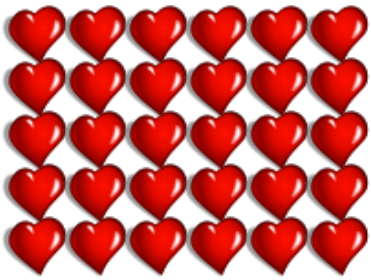

There are 30 cinnamon hearts in the group below.

Count the Cinnamon Hearts (F)

Count each group of cinnamon hearts.

1.

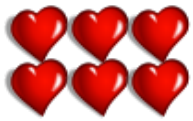

There are _____ cinnamon hearts in the group below.

2.

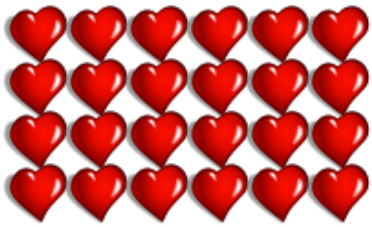

There are _____ cinnamon hearts in the group below.

3.

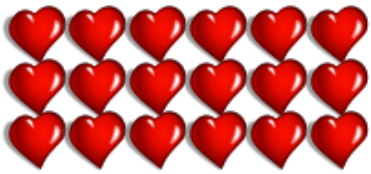

There are _____ cinnamon hearts in the group below.

4.

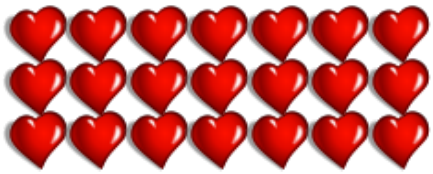

There are _____ cinnamon hearts in the group below.

5.

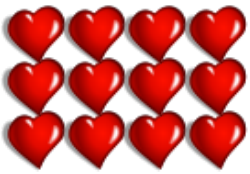

There are _____ cinnamon hearts in the group below.

6.

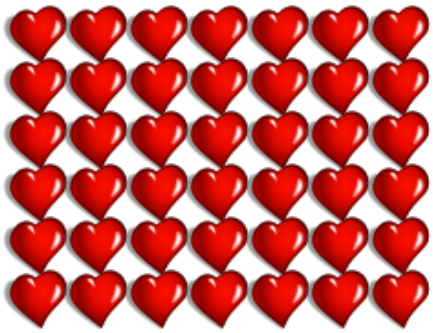

There are _____ cinnamon hearts in the group below.

Count the Cinnamon Hearts (F) Answers

Count each group of cinnamon hearts.

1.

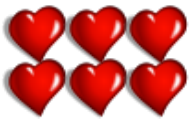

There are 6 cinnamon hearts in the group below.

2.

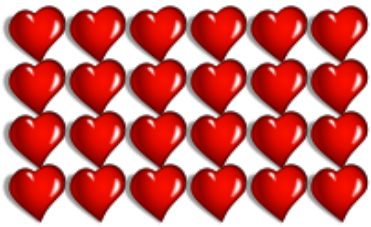

There are 24 cinnamon hearts in the group below.

3.

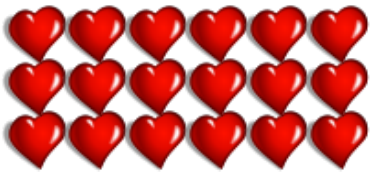

There are 18 cinnamon hearts in the group below.

4.

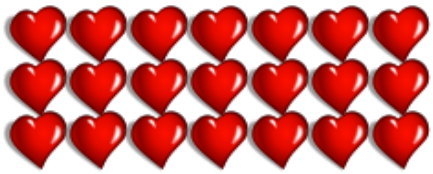

There are 21 cinnamon hearts in the group below.

5.

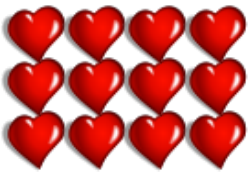

There are 12 cinnamon hearts in the group below.

6.

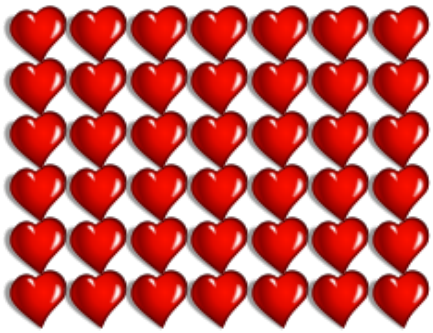

There are 42 cinnamon hearts in the group below.

Count the Cinnamon Hearts (G)

Count each group of cinnamon hearts.

1.

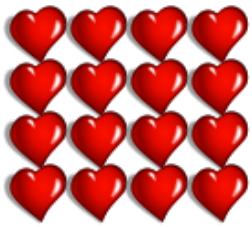

There are _____ cinnamon hearts in the group below.

2.

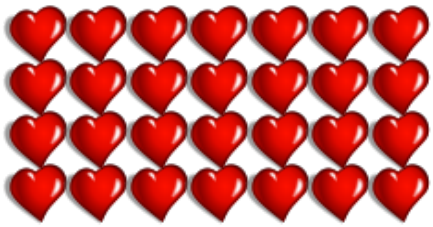

There are _____ cinnamon hearts in the group below.

3.

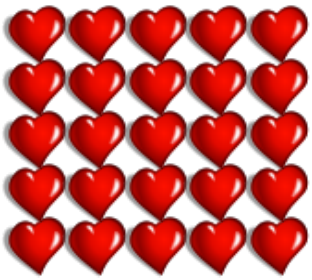

There are _____ cinnamon hearts in the group below.

4.

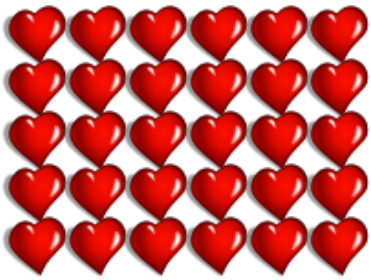

There are _____ cinnamon hearts in the group below.

5.

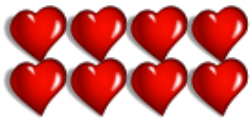

There are _____ cinnamon hearts in the group below.

6.

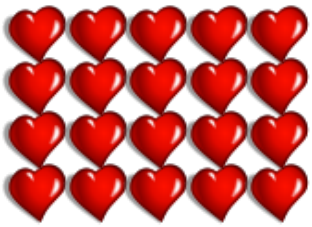

There are _____ cinnamon hearts in the group below.

Count the Cinnamon Hearts (G) Answers

Count each group of cinnamon hearts.

1.

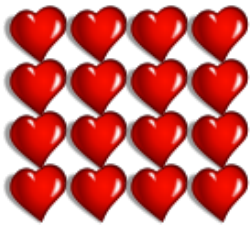

There are 16 cinnamon hearts in the group below.

2.

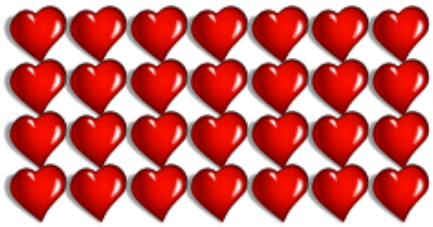

There are 28 cinnamon hearts in the group below.

3.

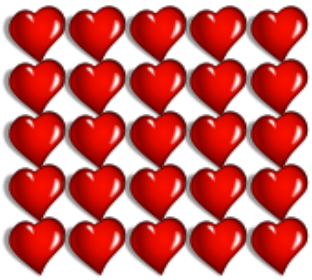

There are 25 cinnamon hearts in the group below.

4.

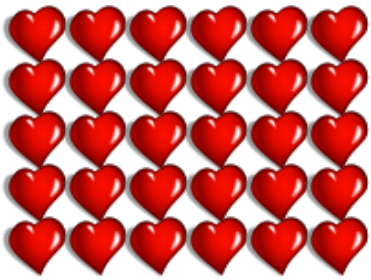

There are 30 cinnamon hearts in the group below.

5.

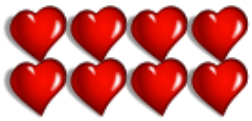

There are 8 cinnamon hearts in the group below.

6.

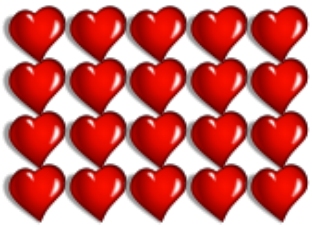

There are 20 cinnamon hearts in the group below.

Count the Cinnamon Hearts (H)

Count each group of cinnamon hearts.

1.

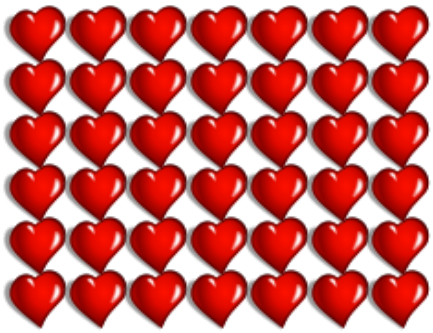

There are _____ cinnamon hearts in the group below.

2.

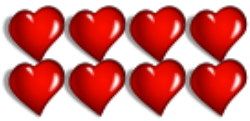

There are _____ cinnamon hearts in the group below.

3.

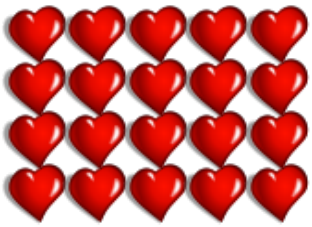

There are _____ cinnamon hearts in the group below.

4.

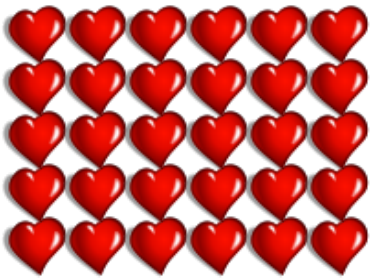

There are _____ cinnamon hearts in the group below.

5.

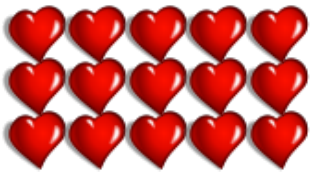

There are _____ cinnamon hearts in the group below.

6.

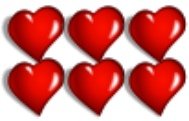

There are _____ cinnamon hearts in the group below.

Count the Cinnamon Hearts (H) Answers

Count each group of cinnamon hearts.

1.

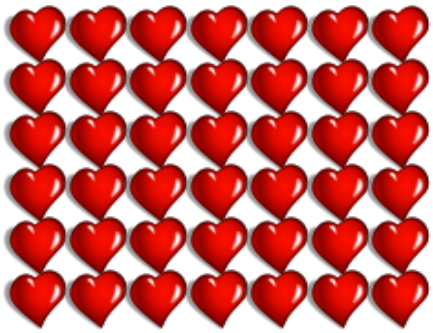

There are 42 cinnamon hearts in the group below.

2.

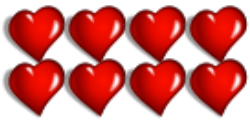

There are 8 cinnamon hearts in the group below.

3.

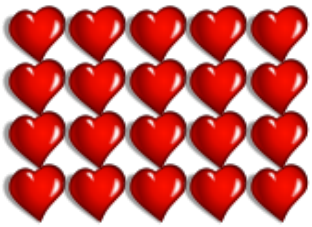

There are 20 cinnamon hearts in the group below.

4.

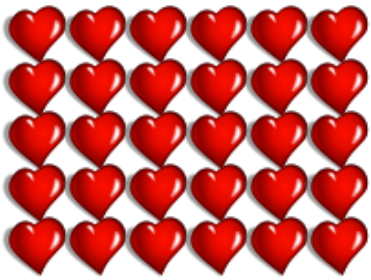

There are 30 cinnamon hearts in the group below.

5.

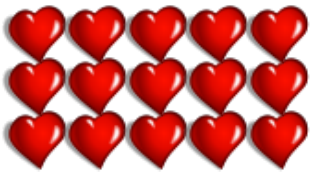

There are 15 cinnamon hearts in the group below.

6.

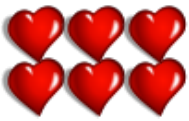

There are 6 cinnamon hearts in the group below.

Count the Cinnamon Hearts (i)

Count each group of cinnamon hearts.

1.

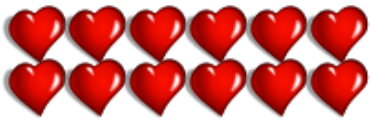

There are _____ cinnamon hearts in the group below.

2.

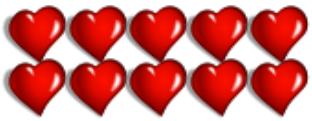

There are _____ cinnamon hearts in the group below.

3.

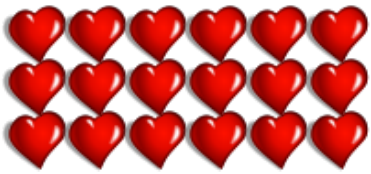

There are _____ cinnamon hearts in the group below.

4.

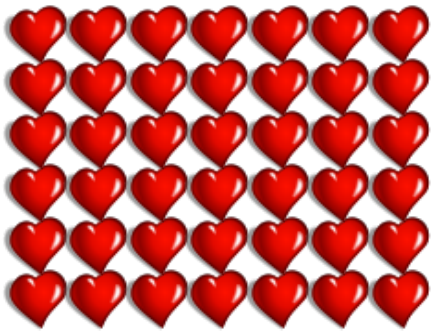

There are _____ cinnamon hearts in the group below.

5.

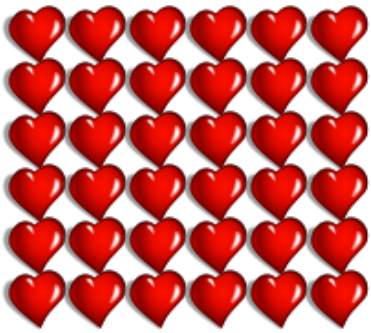

There are _____ cinnamon hearts in the group below.

6.

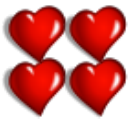

There are _____ cinnamon hearts in the group below.

Count the Cinnamon Hearts (i) Answers

Count each group of cinnamon hearts.

1.

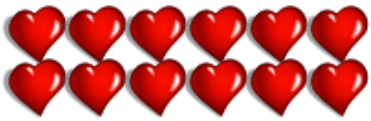

There are __12__ cinnamon hearts in the group below.

2.

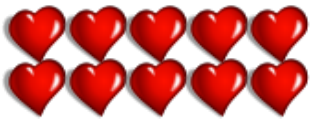

There are __10__ cinnamon hearts in the group below.

3.

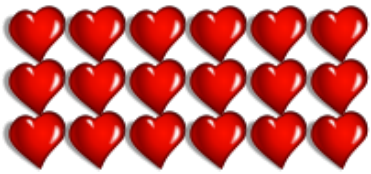

There are __18__ cinnamon hearts in the group below.

4.

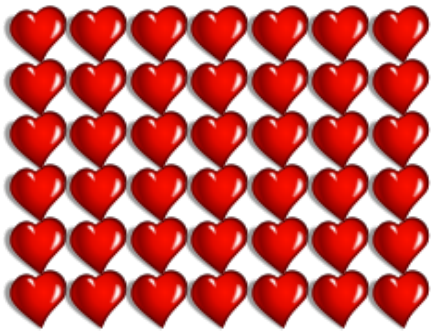

There are __42__ cinnamon hearts in the group below.

5.

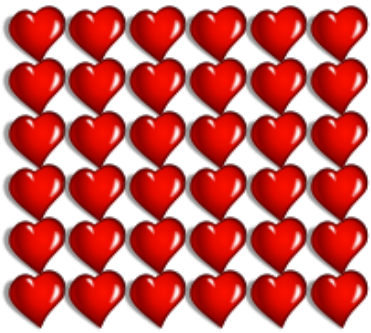

There are __36__ cinnamon hearts in the group below.

6.

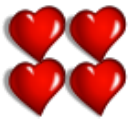

There are __4__ cinnamon hearts in the group below.

Count the Cinnamon Hearts (j)

Count each group of cinnamon hearts.

1.

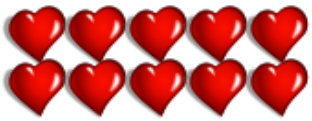

There are _____ cinnamon hearts in the group below.

2.

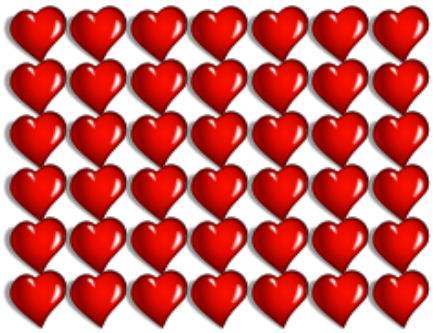

There are _____ cinnamon hearts in the group below.

3.

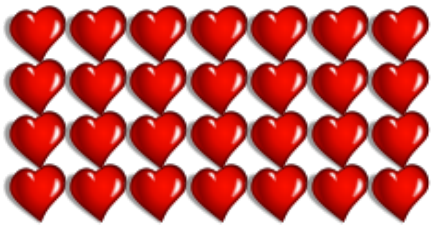

There are _____ cinnamon hearts in the group below.

4.

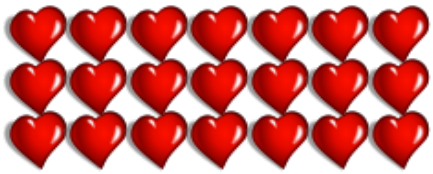

There are _____ cinnamon hearts in the group below.

5.

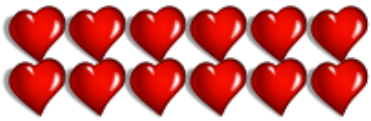

There are _____ cinnamon hearts in the group below.

6.

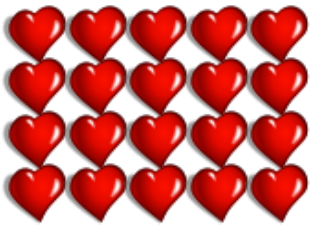

There are _____ cinnamon hearts in the group below.

Count the Cinnamon Hearts (j) Answers

Count each group of cinnamon hearts.

1.

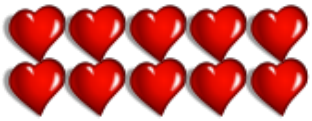

There are __10__ cinnamon hearts in the group below.

2.

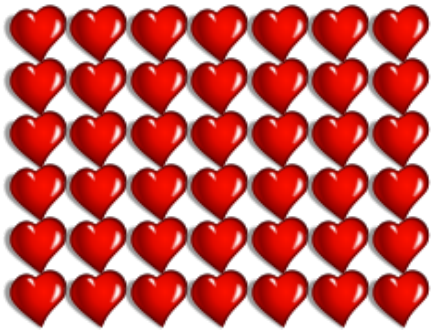

There are __42__ cinnamon hearts in the group below.

3.

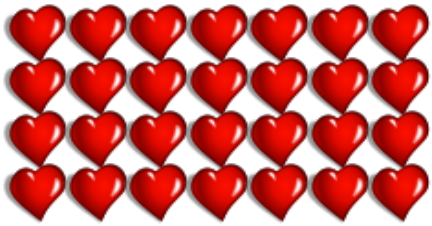

There are __28__ cinnamon hearts in the group below.

4.

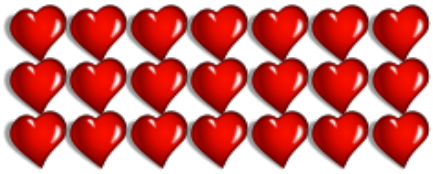

There are __21__ cinnamon hearts in the group below.

5.

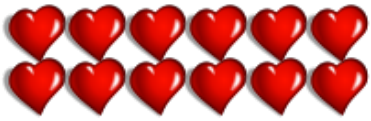

There are __12__ cinnamon hearts in the group below.

6.

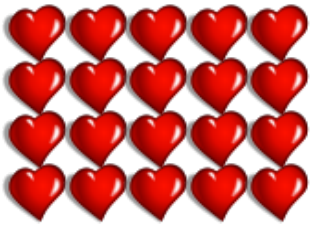

There are __20__ cinnamon hearts in the group below.