Sketching Time on Analog Clocks (C)

Name: _____ Date: _____

Sketch each time on the clock face above it.

1.

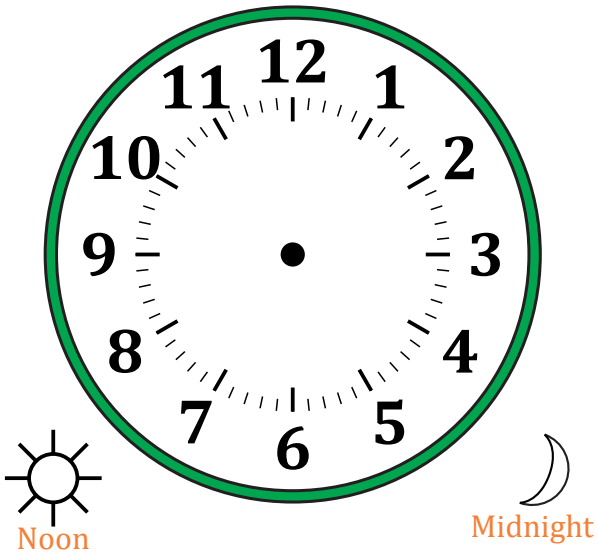

12:24:25 PM

2.

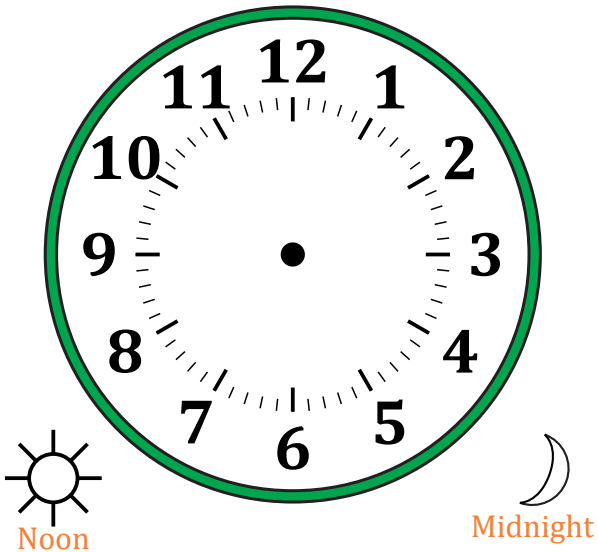

6:07:55 PM

3.

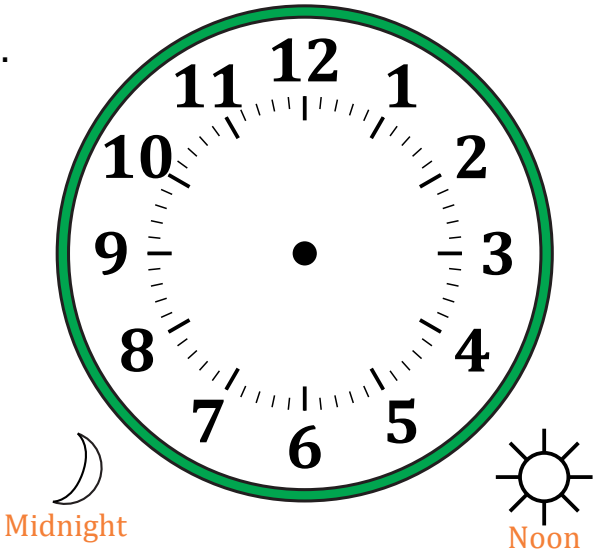

7:39:05 AM

4.

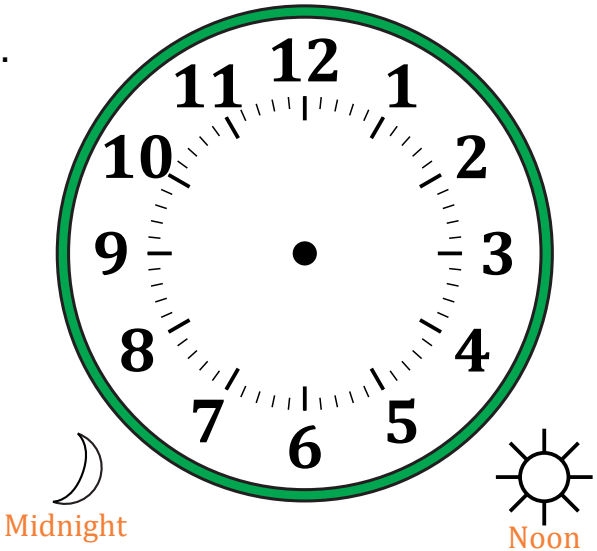

12:48:40 AM

Sketching Time on Analog Clocks (C) Answers

Name: _____ Date: _____

Sketch each time on the clock face above it.

1.

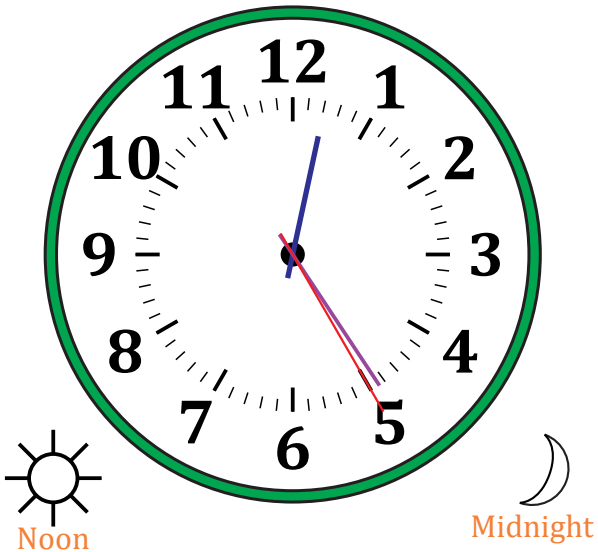

12:24:25 PM

2.

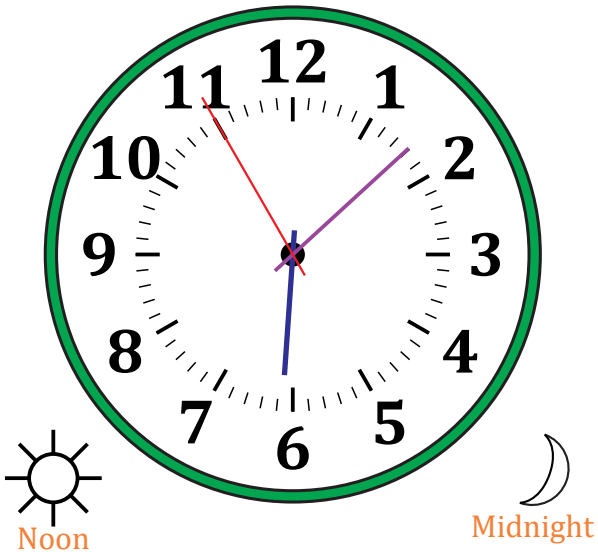

6:07:55 PM

3.

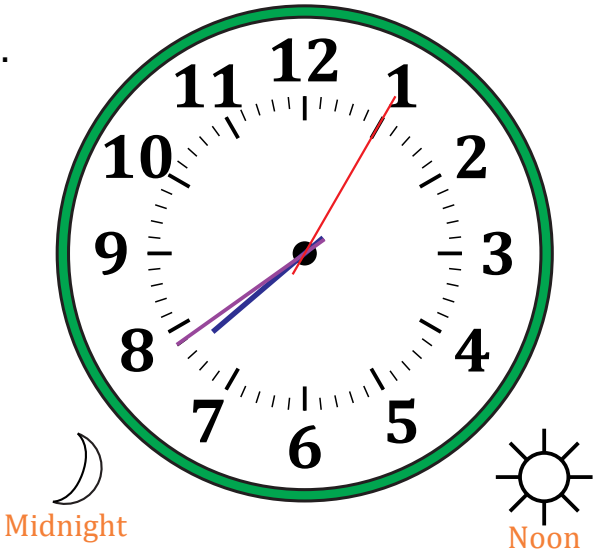

7:39:05 AM

4.

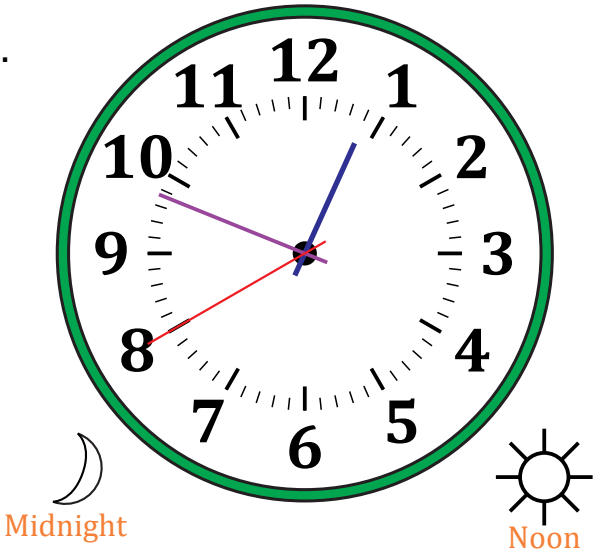

12:48:40 AM