Sketching Time on Analog Clocks (C)

Name: _____ Date: _____

Sketch each time on the clock face above it.

1.

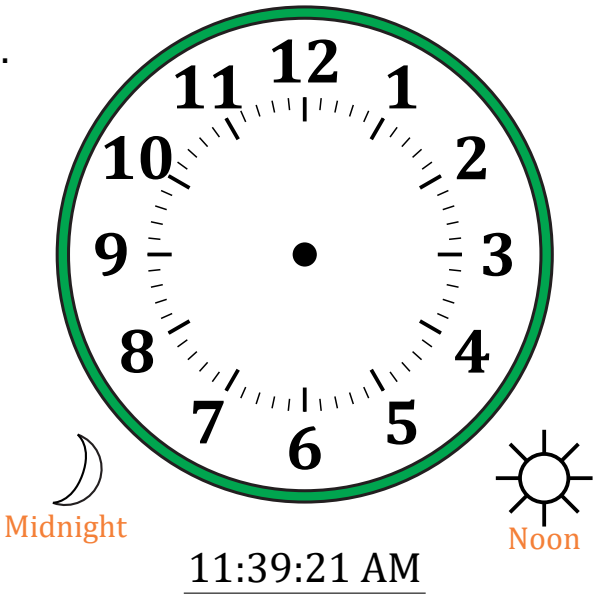

11:39:21 AM

2.

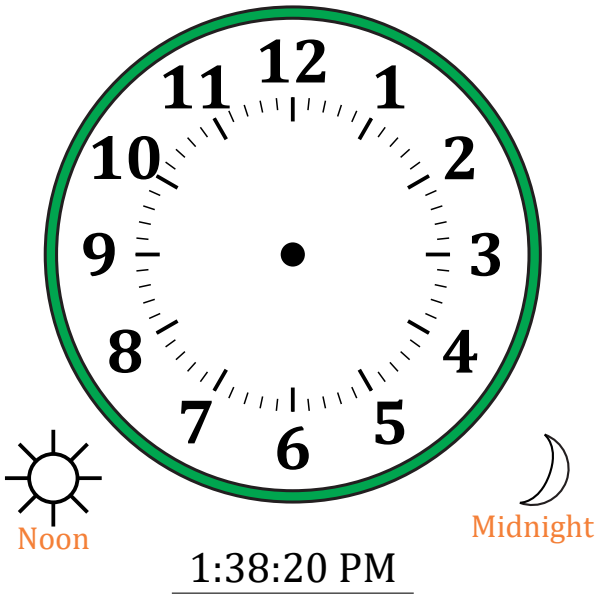

1:38:20 PM

3.

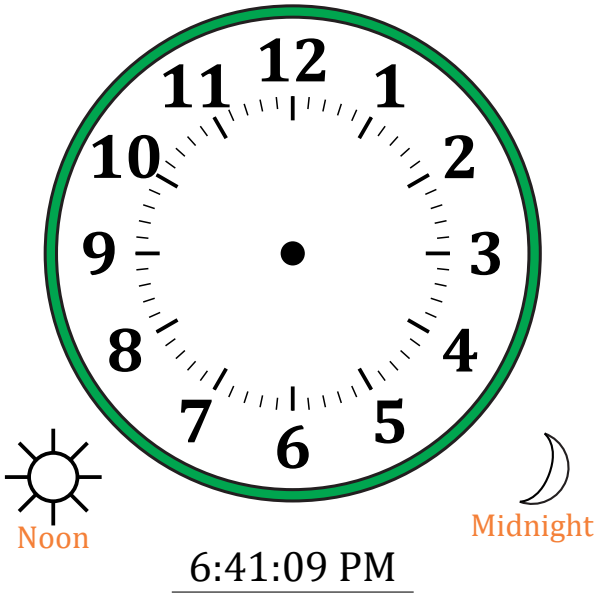

6:41:09 PM

4.

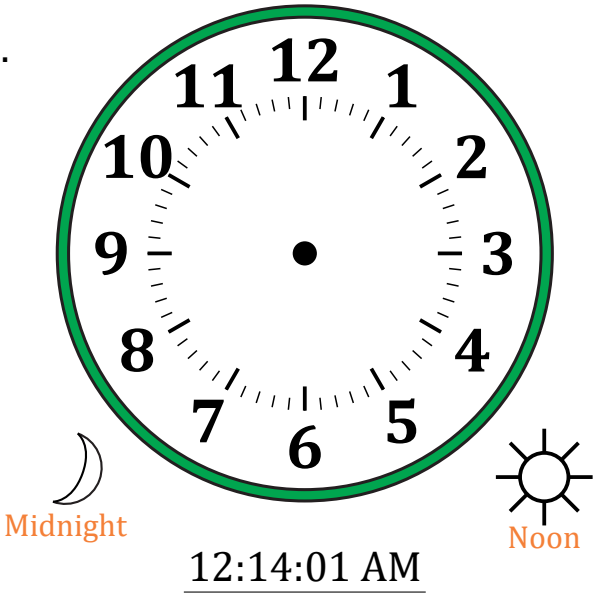

12:14:01 AM

Sketching Time on Analog Clocks (C) Answers

Name: _____ Date: _____

Sketch each time on the clock face above it.

1.

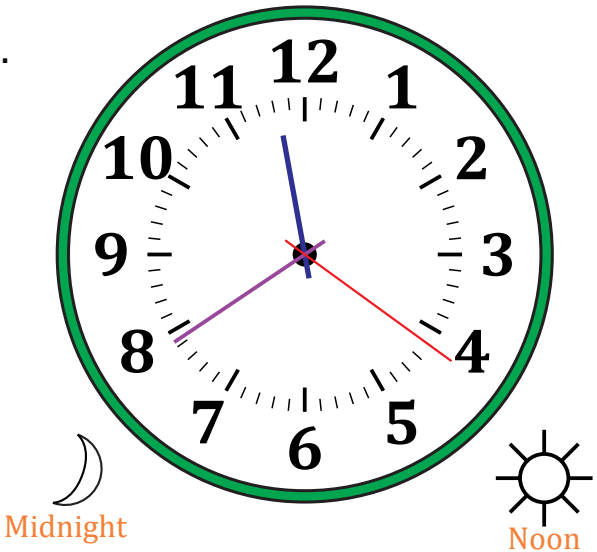

11:39:21 AM

2.

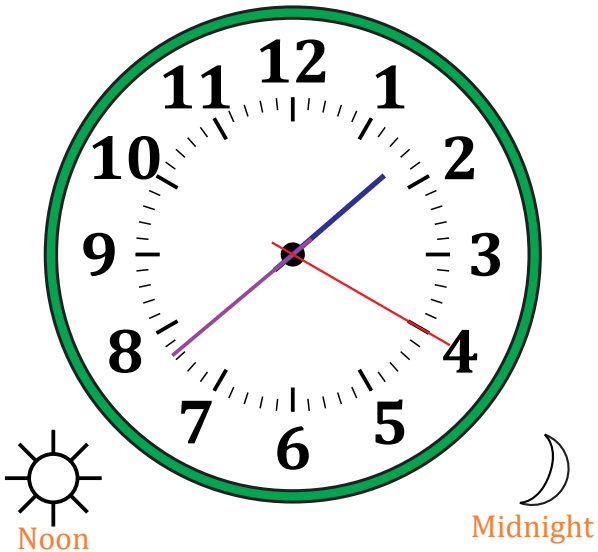

1:38:20 PM

3.

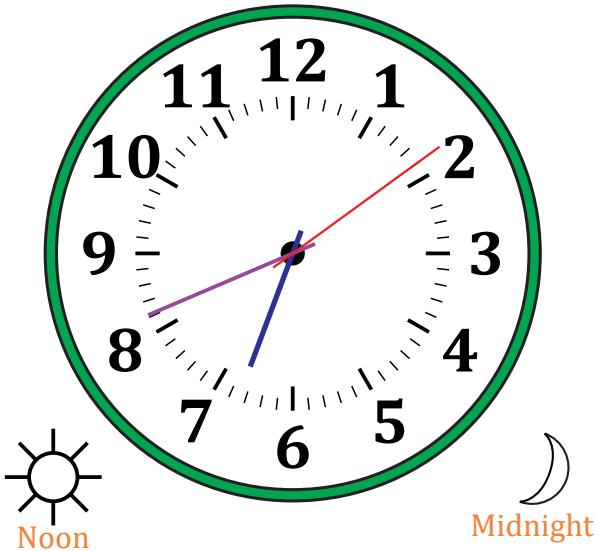

6:41:09 PM

4.

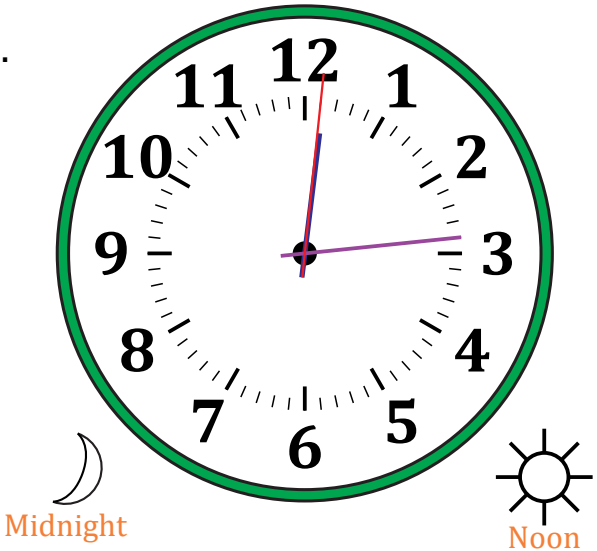

12:14:01 AM