Sketching Time on Analog Clocks (F)

Name: _____ Date: _____

Sketch each time on the clock face above it.

1. 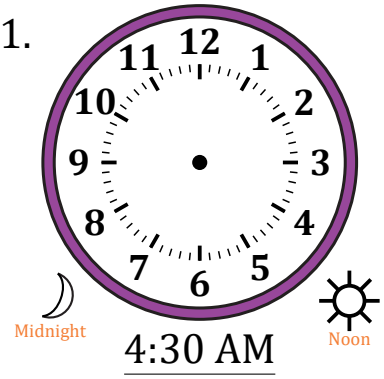

4:30 AM

2. 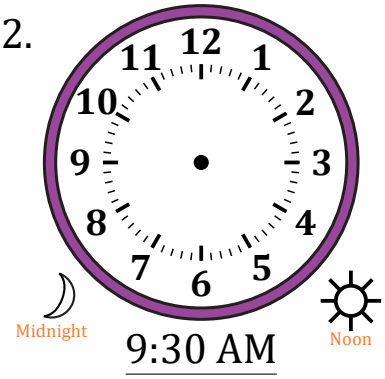

9:30 AM

3. 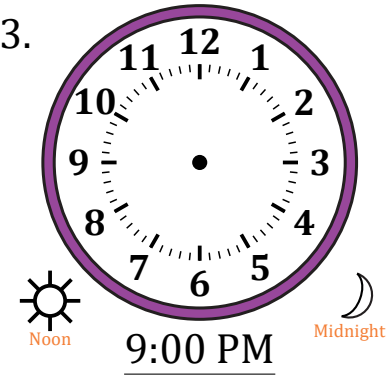

9:00 PM

4. 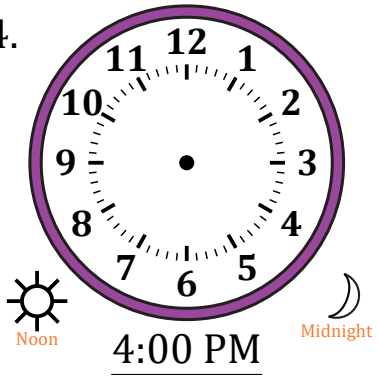

4:00 PM

5. 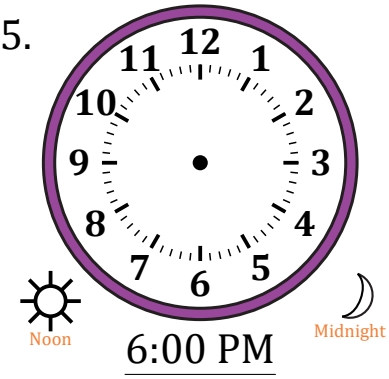

6:00 PM

6. 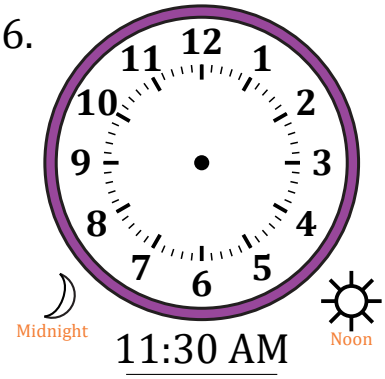

11:30 AM

7. 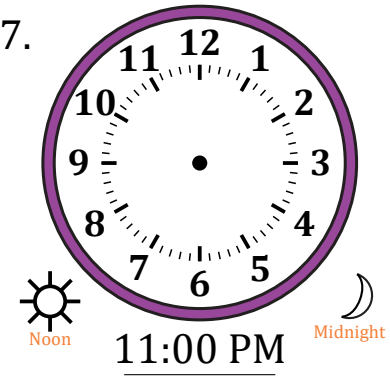

11:00 PM

8. 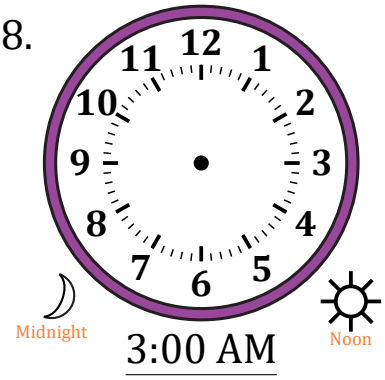

3:00 AM

9. 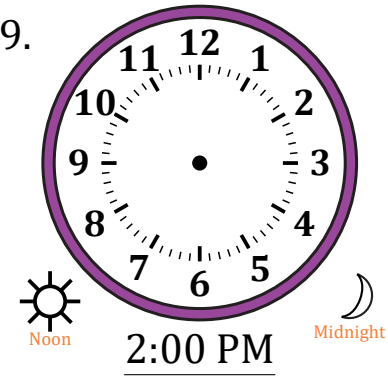

2:00 PM

10. 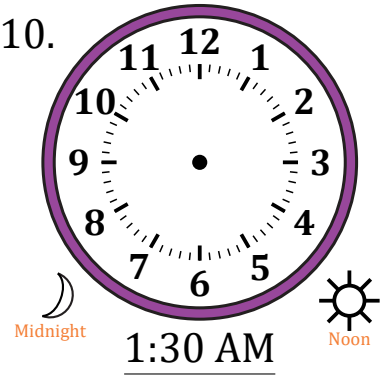

1:30 AM

11. 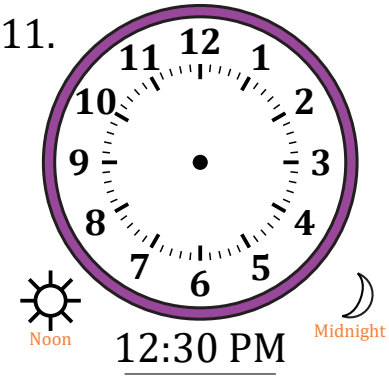

12:30 PM

12. 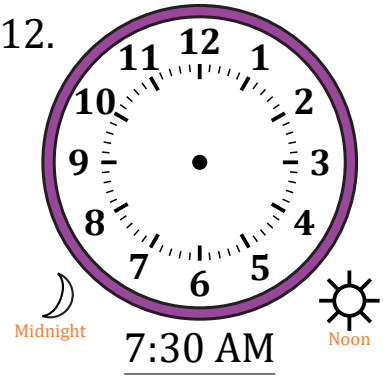

7:30 AM

Sketching Time on Analog Clocks (F) Answers

Name: _____ Date: _____

Sketch each time on the clock face above it.

1. 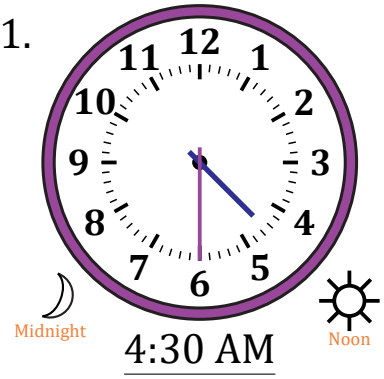

4:30 AM

2. 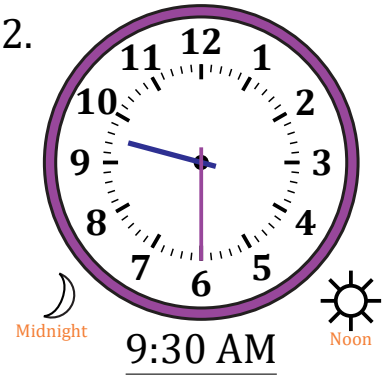

9:30 AM

3. 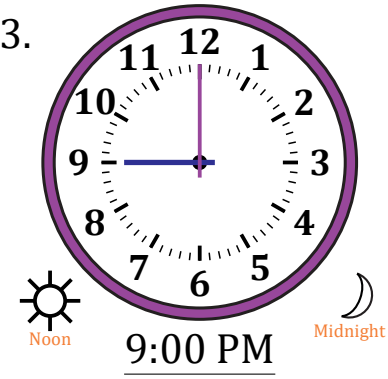

9:00 PM

4. 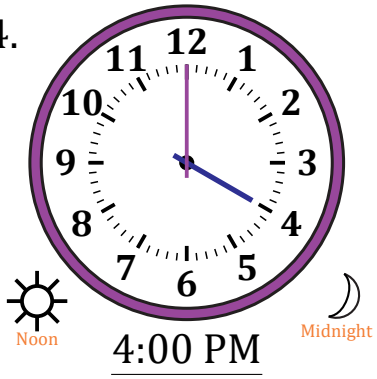

4:00 PM

5. 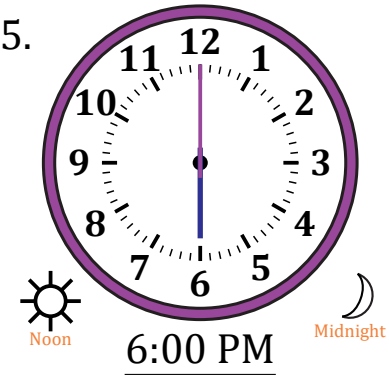

6:00 PM

6. 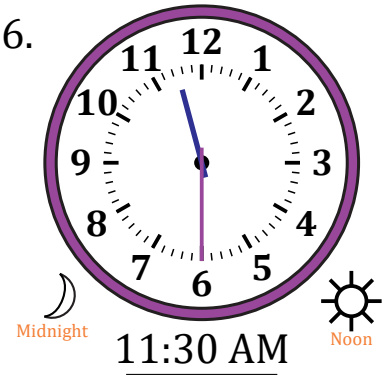

11:30 AM

7. 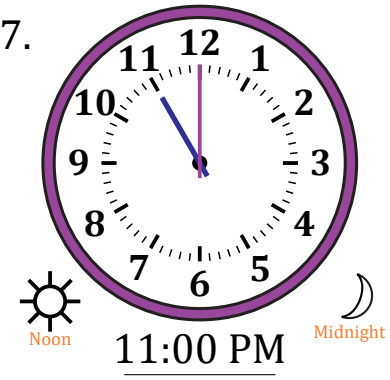

11:00 PM

8. 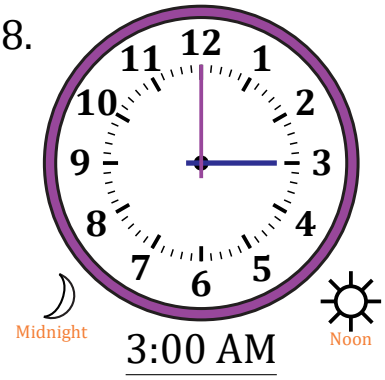

3:00 AM

9. 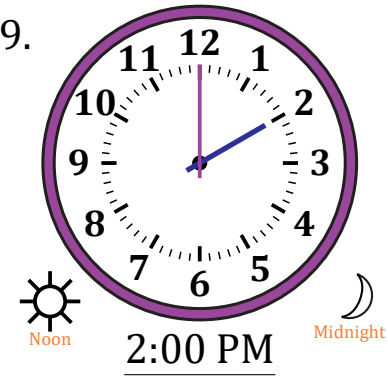

2:00 PM

10. 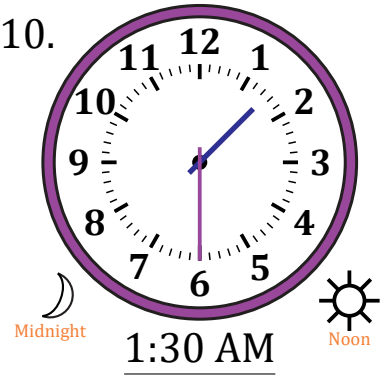

1:30 AM

11. 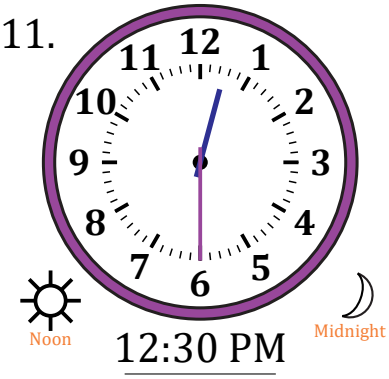

12:30 PM

12. 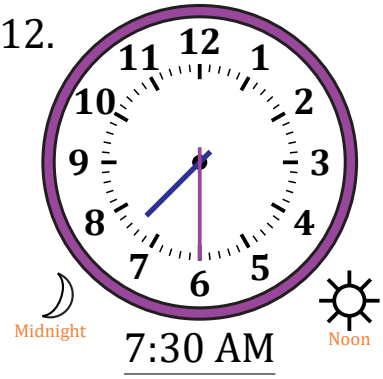

7:30 AM