Sketching Time on Analog Clocks (D)

Name: _____ Date: _____

Sketch each time on the clock face above it.

1.

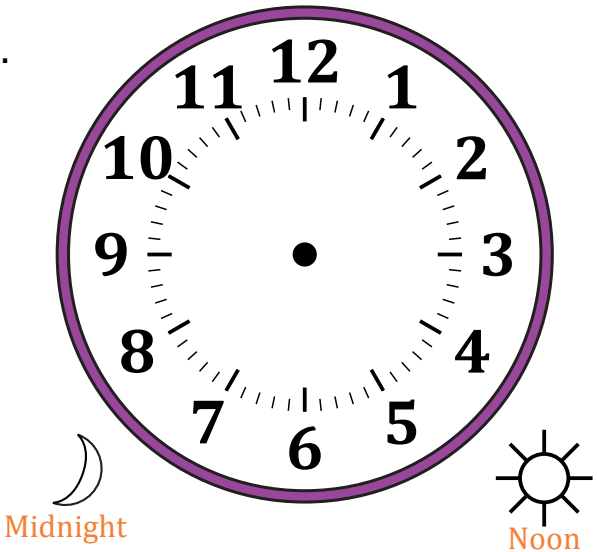

7:55 AM

2.

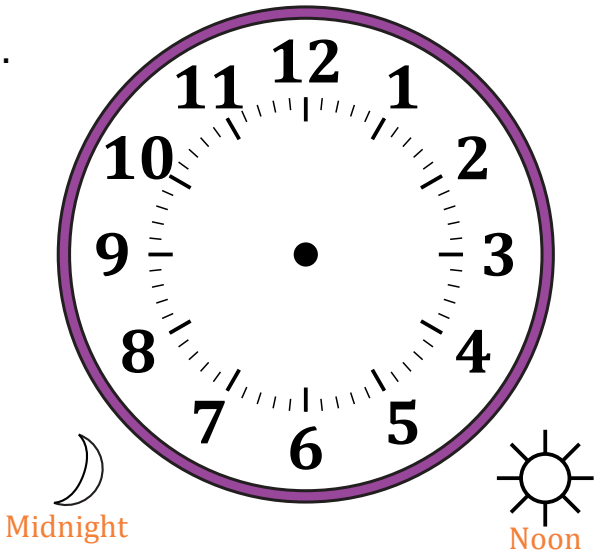

3:20 AM

3.

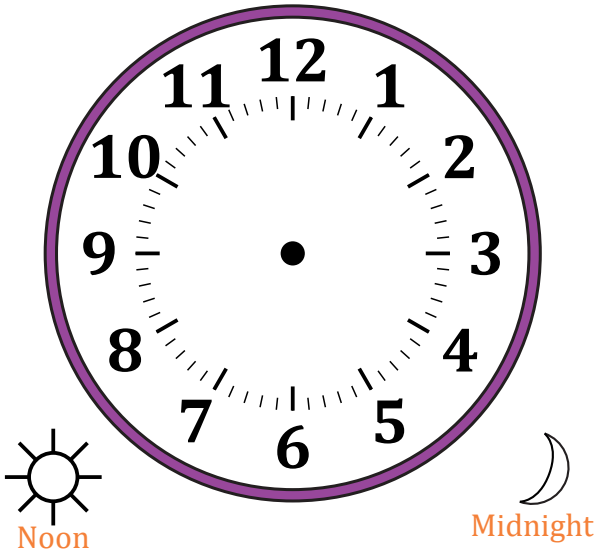

2:05 PM

4.

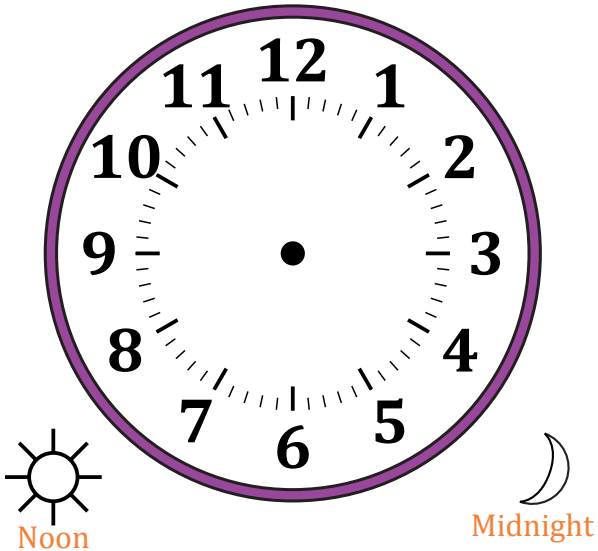

8:30 PM

Sketching Time on Analog Clocks (D) Answers

Name: _____ Date: _____

Sketch each time on the clock face above it.

1.

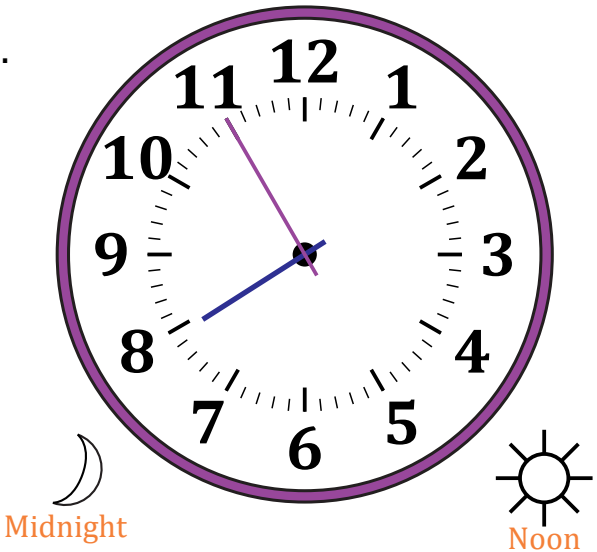

7:55 AM

2.

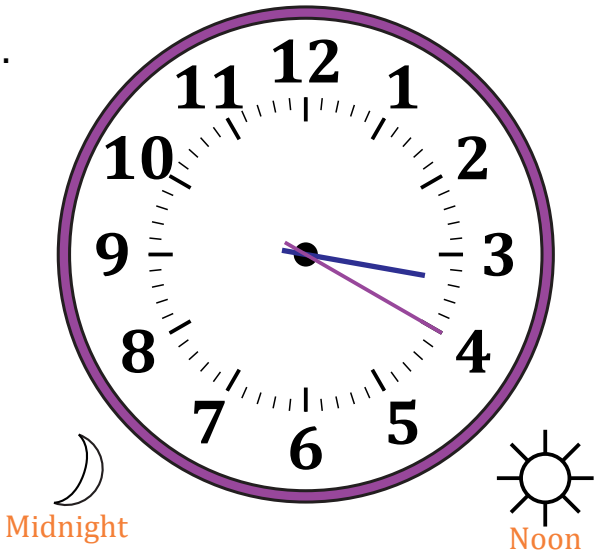

3:20 AM

3.

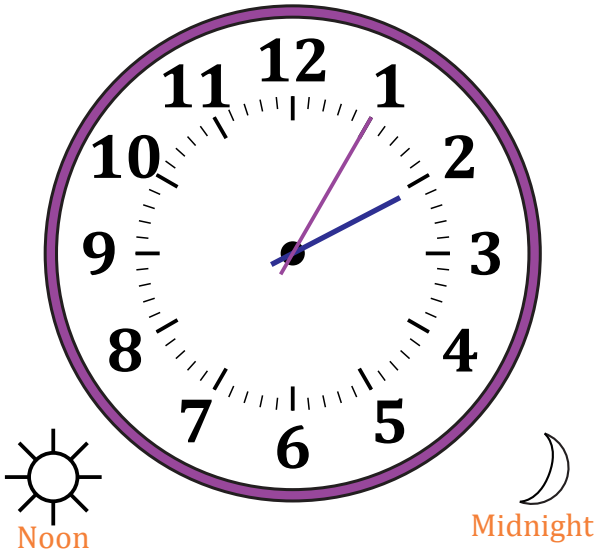

2:05 PM

4.

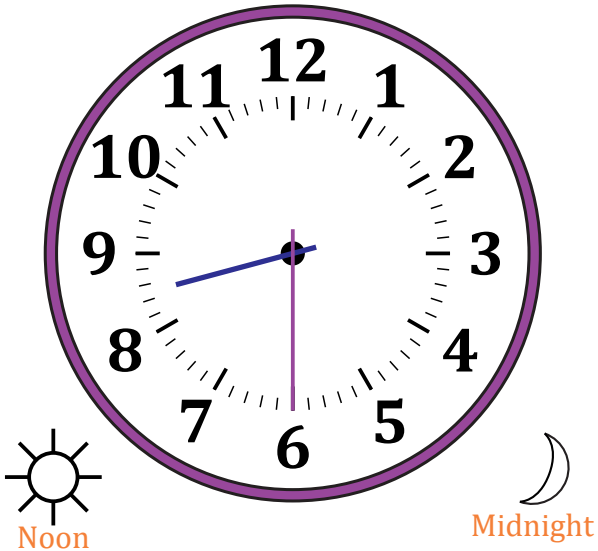

8:30 PM