Sketching Time on Analog Clocks (A)

Name: _____ Date: _____

Sketch each time on the clock face above it.

1. 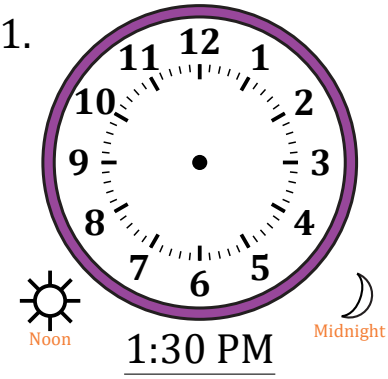

1:30 PM

2. 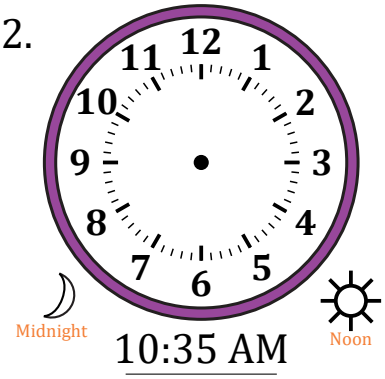

10:35 AM

3. 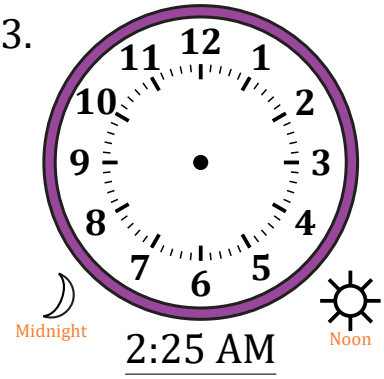

2:25 AM

4. 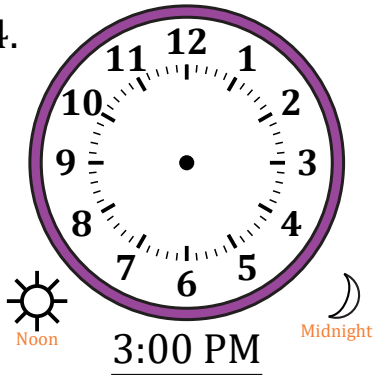

3:00 PM

5. 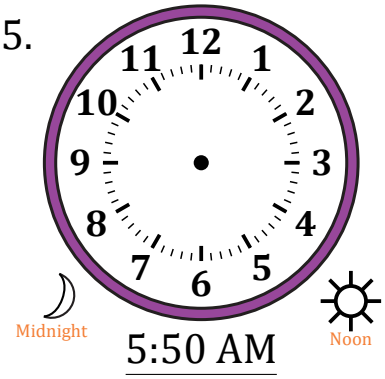

5:50 AM

6. 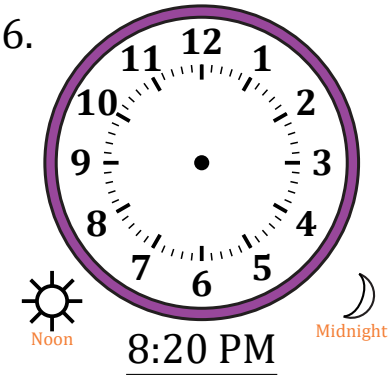

8:20 PM

7. 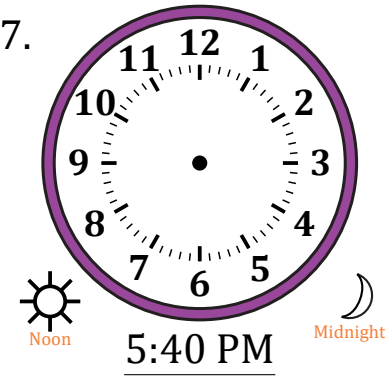

5:40 PM

8. 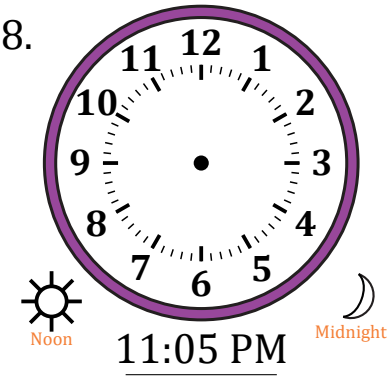

11:05 PM

9. 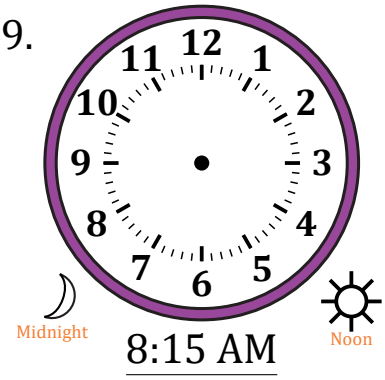

8:15 AM

10. 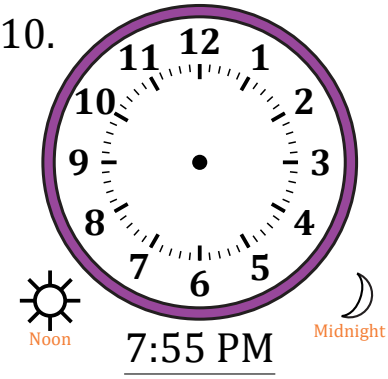

7:55 PM

11. 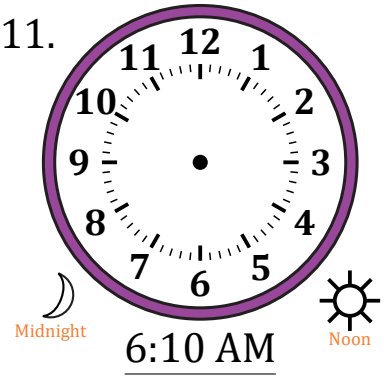

6:10 AM

12. 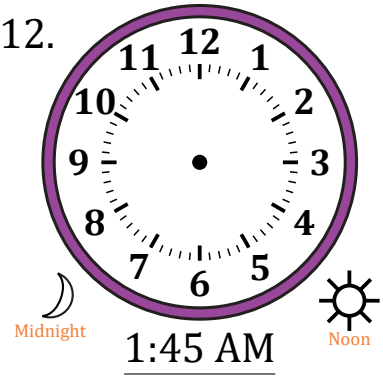

1:45 AM

Sketching Time on Analog Clocks (A) Answers

Name: _____ Date: _____

Sketch each time on the clock face above it.

1. 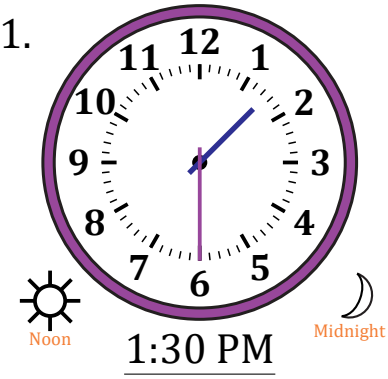

1:30 PM

2. 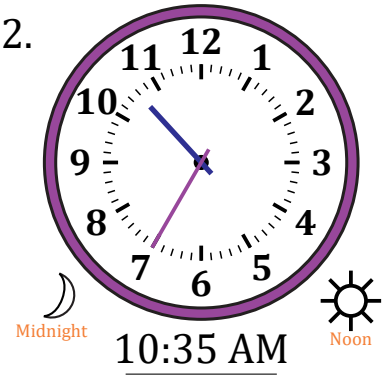

10:35 AM

3. 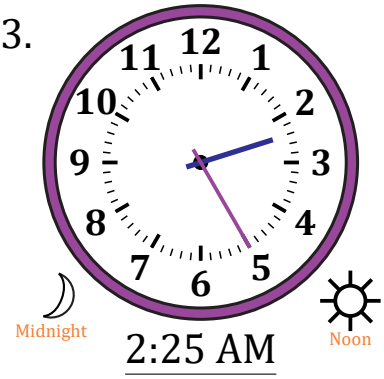

2:25 AM

4. 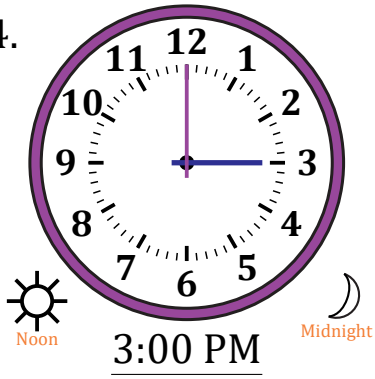

3:00 PM

5. 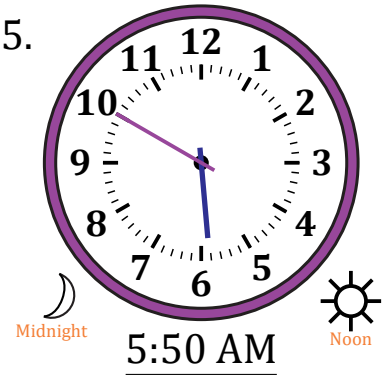

5:50 AM

6. 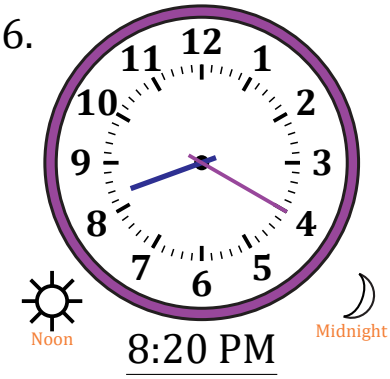

8:20 PM

7. 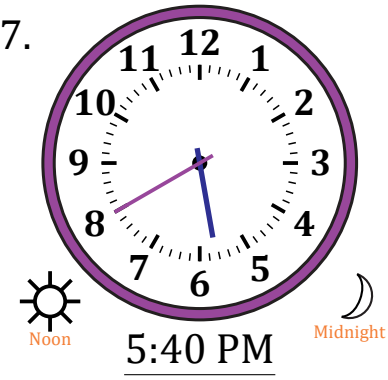

5:40 PM

8. 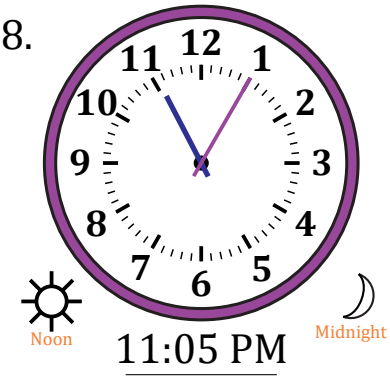

11:05 PM

9. 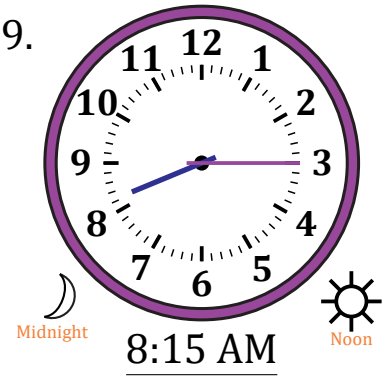

8:15 AM

10. 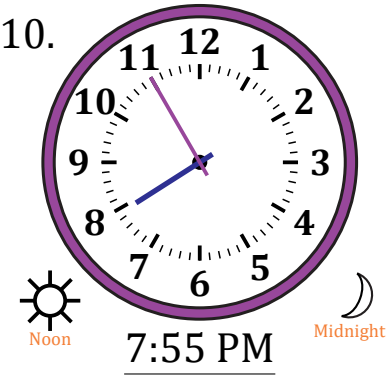

7:55 PM

11. 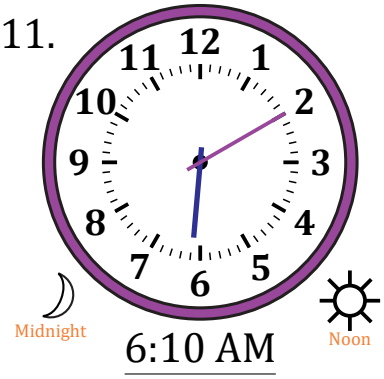

6:10 AM

12. 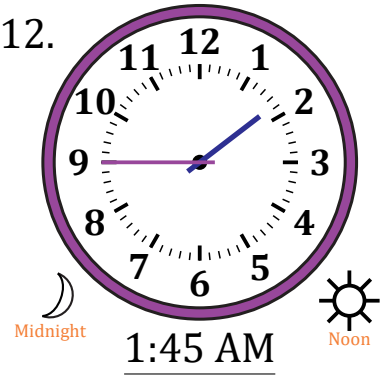

1:45 AM

Sketching Time on Analog Clocks (B)

Name: _____ Date: _____

Sketch each time on the clock face above it.

1. 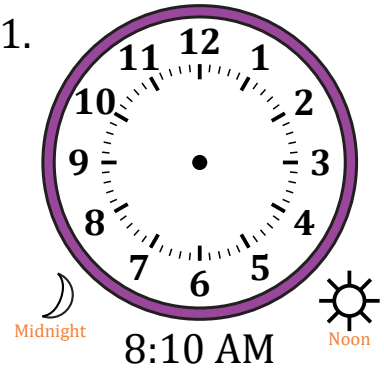

8:10 AM

2. 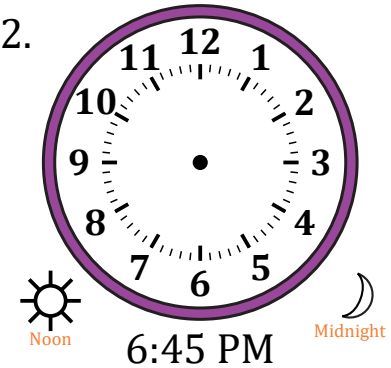

6:45 PM

3. 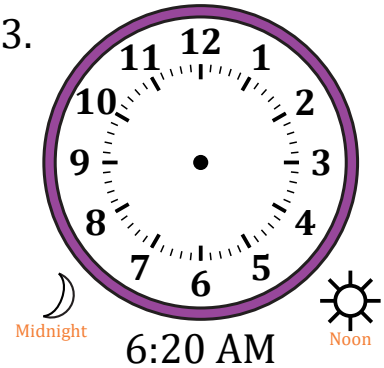

6:20 AM

4. 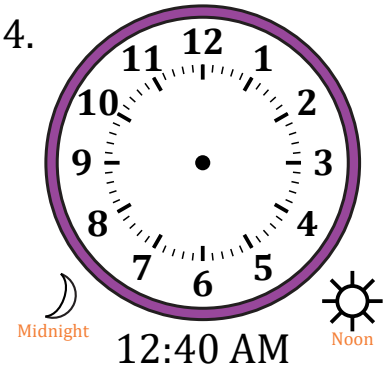

12:40 AM

5. 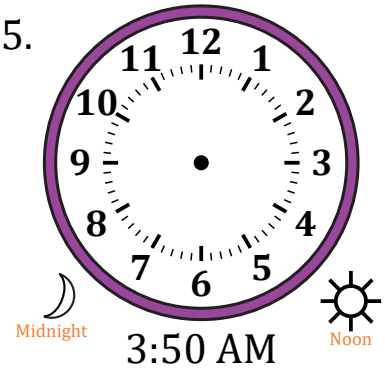

3:50 AM

6. 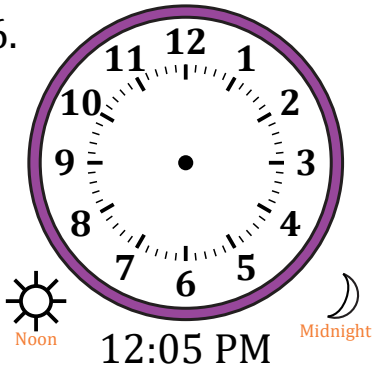

12:05 PM

7. 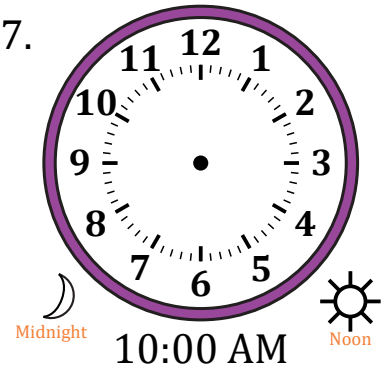

10:00 AM

8. 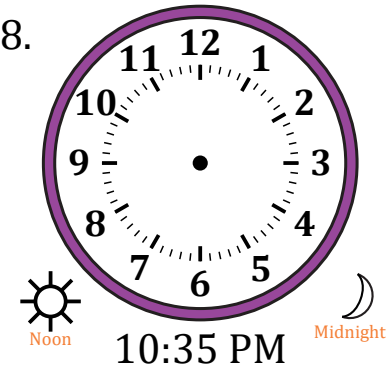

10:35 PM

9. 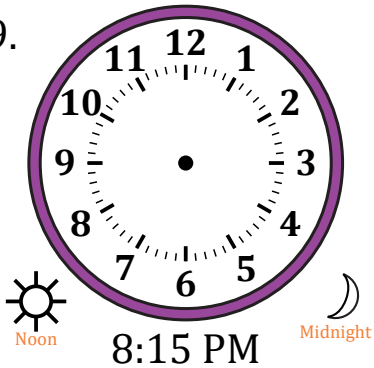

8:15 PM

10. 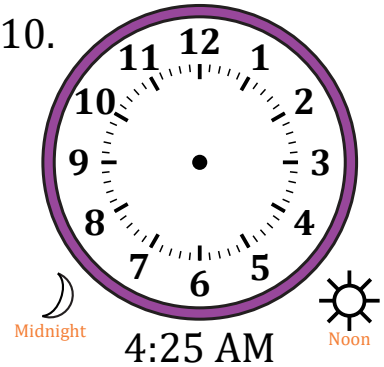

4:25 AM

11. 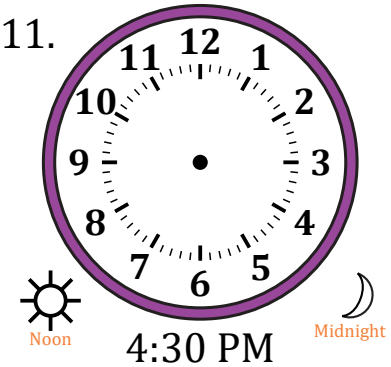

4:30 PM

12. 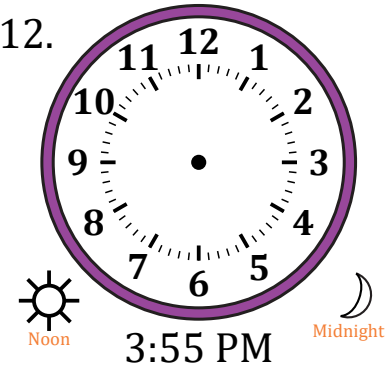

3:55 PM

Sketching Time on Analog Clocks (B) Answers

Name: _____ Date: _____

Sketch each time on the clock face above it.

1. 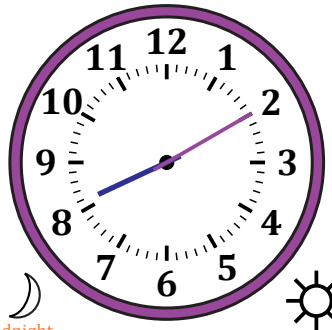

8:10 AM

2. 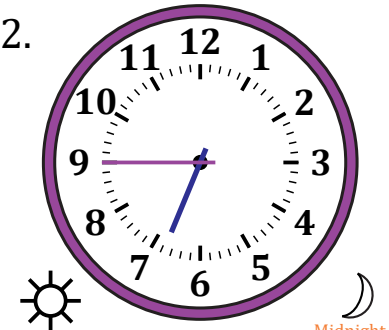

6:45 PM

3. 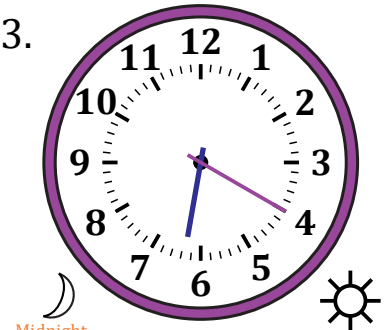

6:20 AM

4. 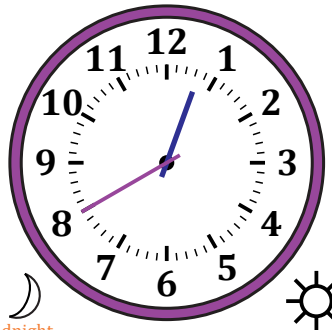

12:40 AM

5. 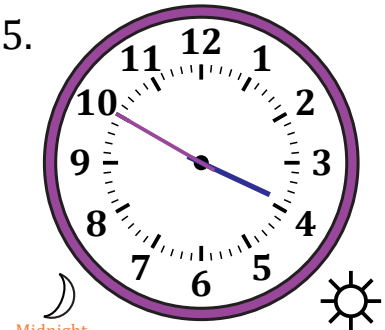

3:50 AM

6. 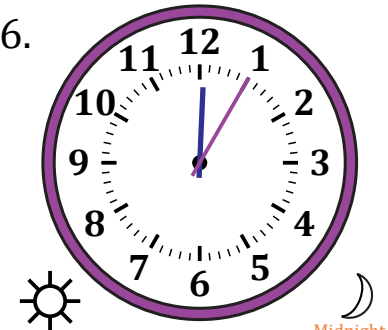

12:05 PM

7. 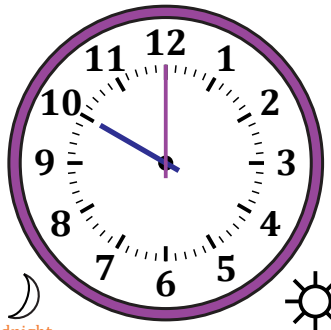

10:00 AM

8. 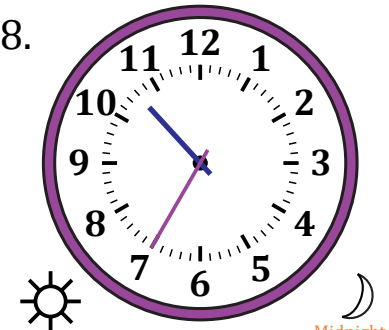

10:35 PM

9. 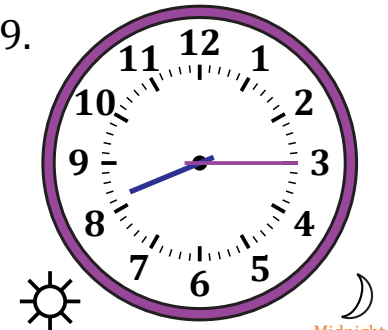

8:15 PM

10. 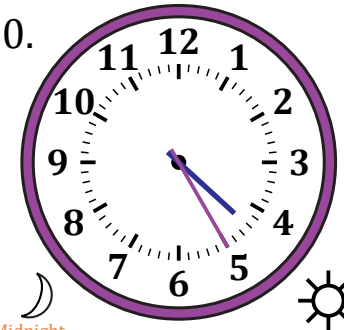

4:25 AM

11. 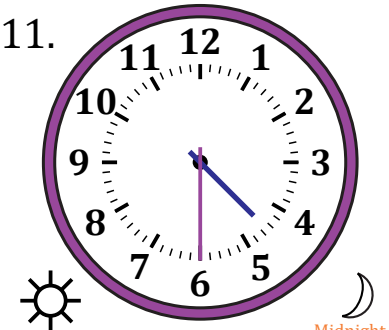

4:30 PM

12. 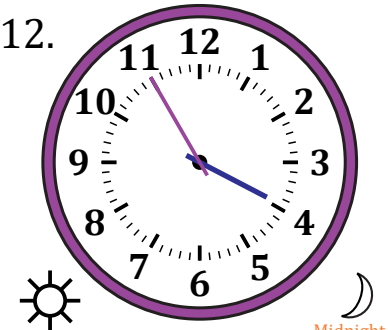

3:55 PM

Sketching Time on Analog Clocks (C)

Name: _____ Date: _____

Sketch each time on the clock face above it.

1. 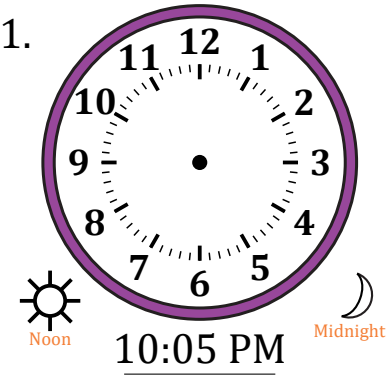

10:05 PM

2. 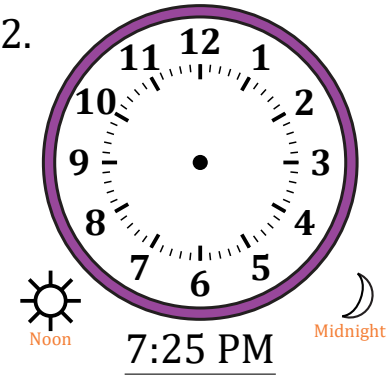

7:25 PM

3. 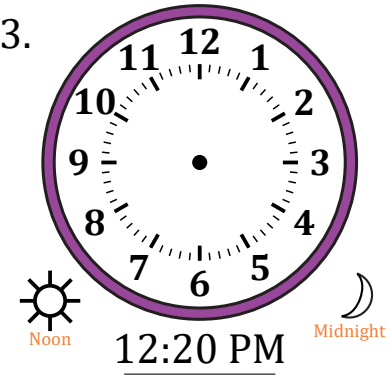

12:20 PM

4. 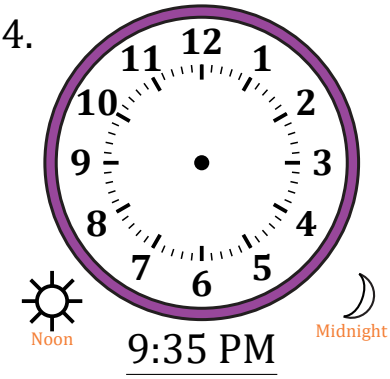

9:35 PM

5. 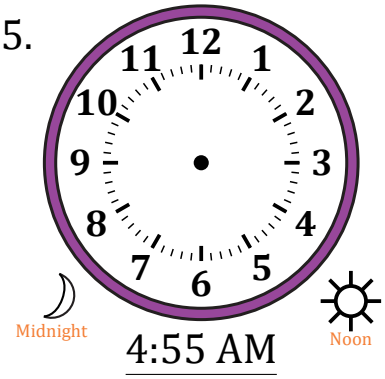

4:55 AM

6. 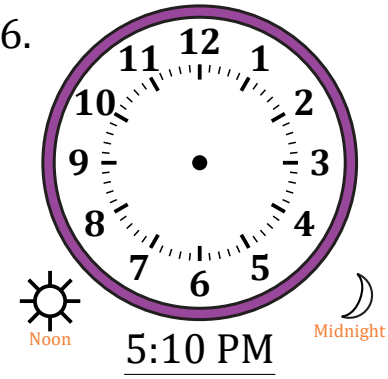

5:10 PM

7. 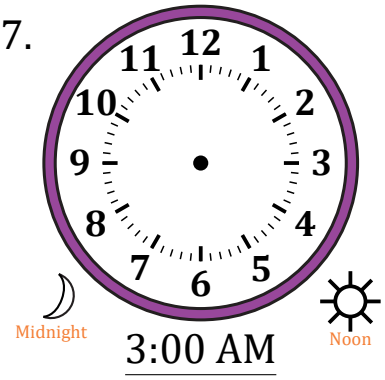

3:00 AM

8. 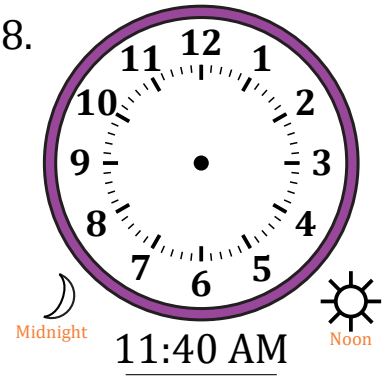

11:40 AM

9. 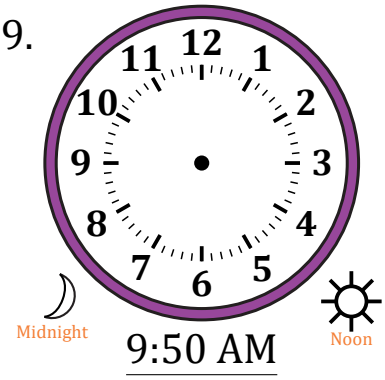

9:50 AM

10. 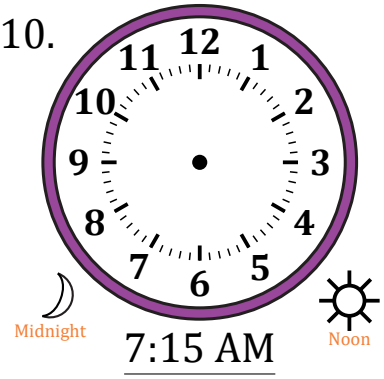

7:15 AM

11. 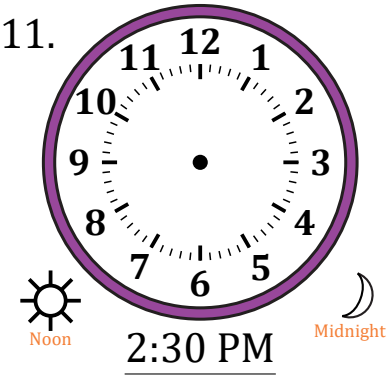

2:30 PM

12. 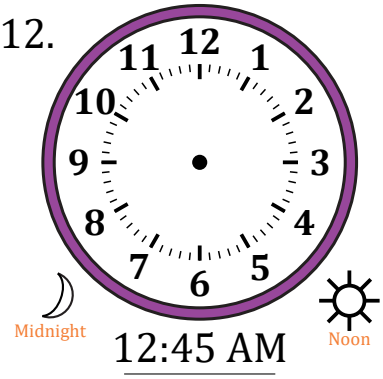

12:45 AM

Sketching Time on Analog Clocks (C) Answers

Name: _____ Date: _____

Sketch each time on the clock face above it.

1. 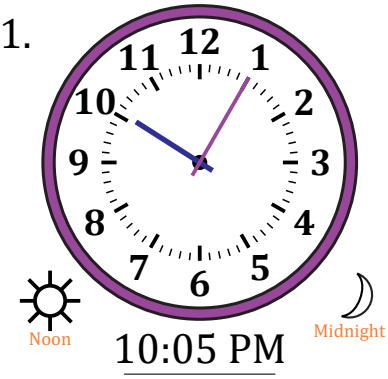

10:05 PM

2. 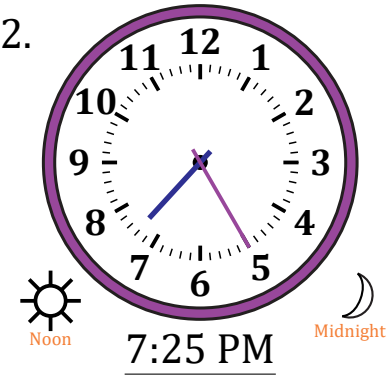

7:25 PM

3. 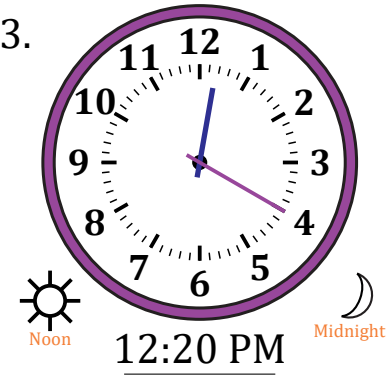

12:20 PM

4. 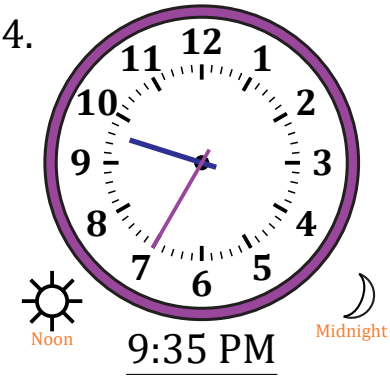

9:35 PM

5. 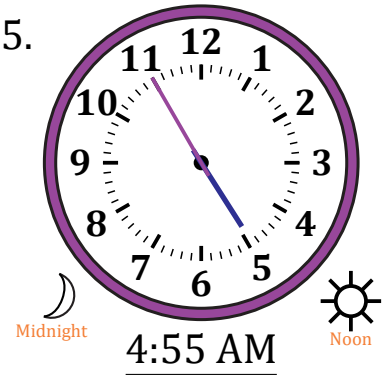

4:55 AM

6. 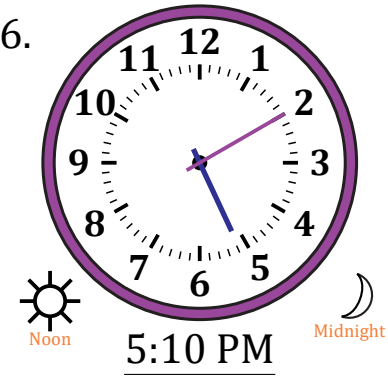

5:10 PM

7. 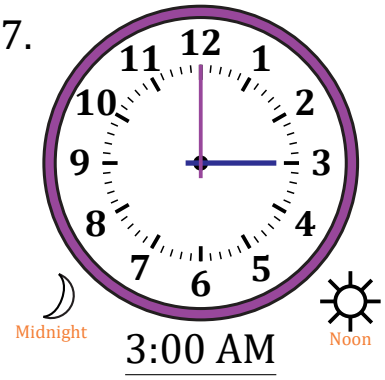

3:00 AM

8. 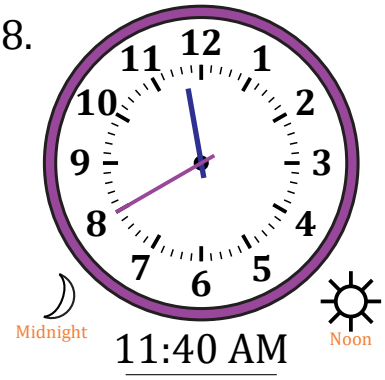

11:40 AM

9. 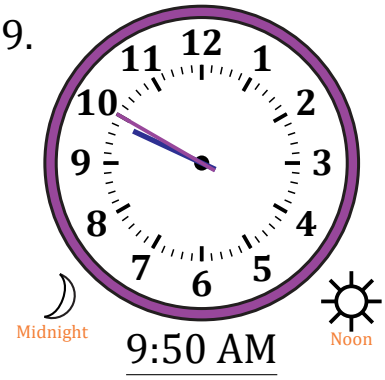

9:50 AM

10. 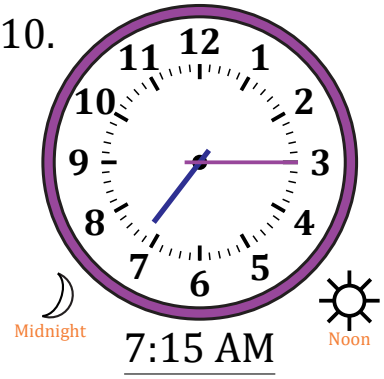

7:15 AM

11. 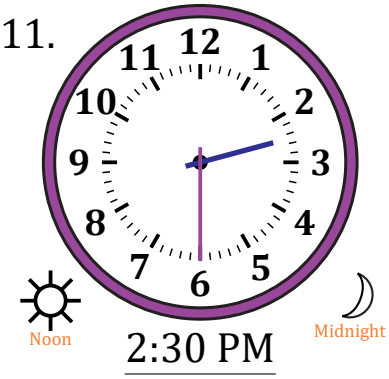

2:30 PM

12. 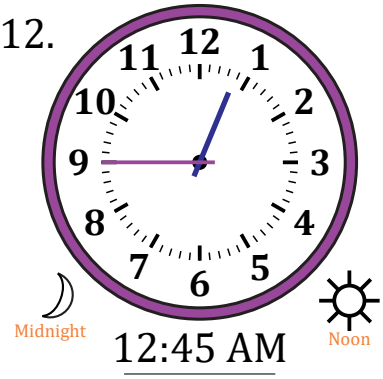

12:45 AM

Sketching Time on Analog Clocks (D)

Name: _____ Date: _____

Sketch each time on the clock face above it.

1. 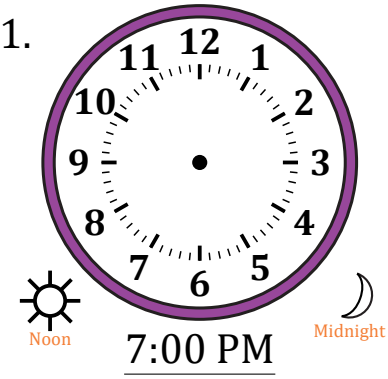

7:00 PM

2. 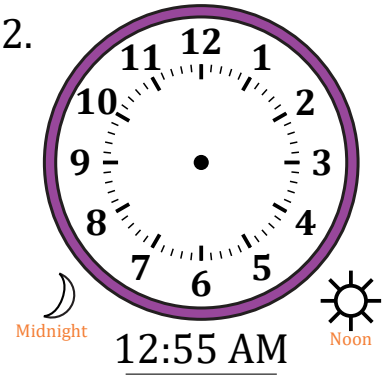

12:55 AM

3. 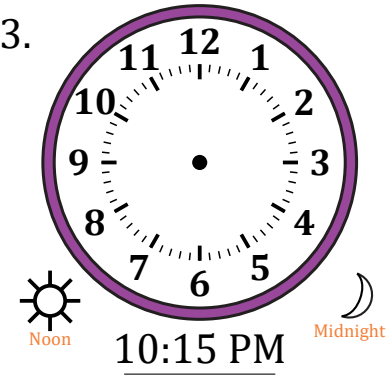

10:15 PM

4. 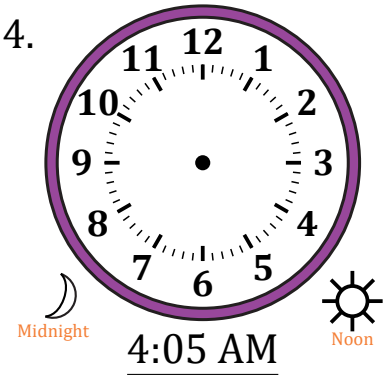

4:05 AM

5. 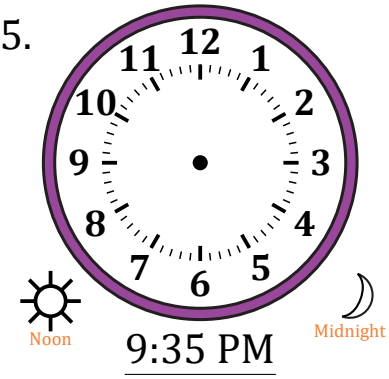

9:35 PM

6. 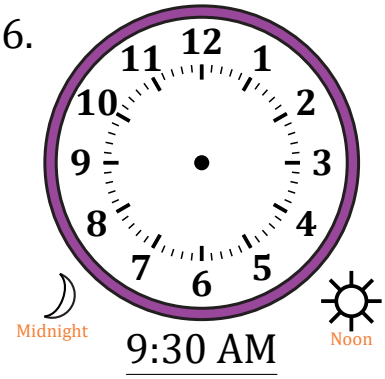

9:30 AM

7. 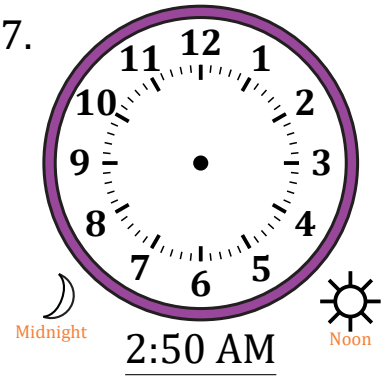

2:50 AM

8. 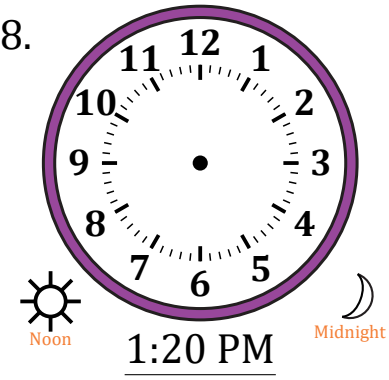

1:20 PM

9. 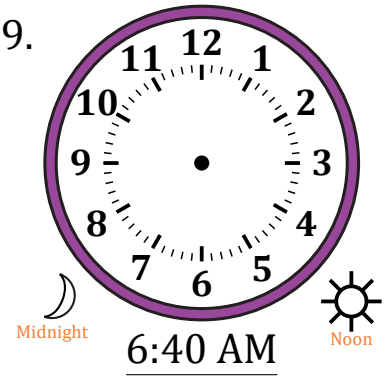

6:40 AM

10. 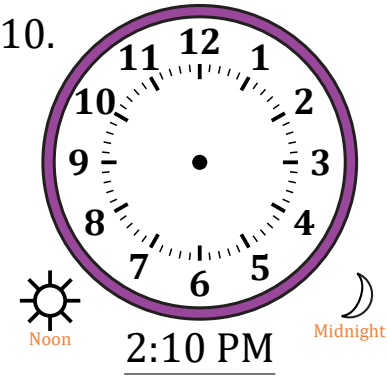

2:10 PM

11. 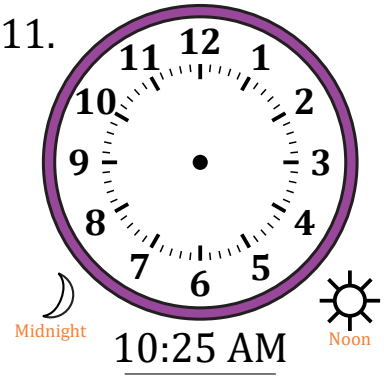

10:25 AM

12. 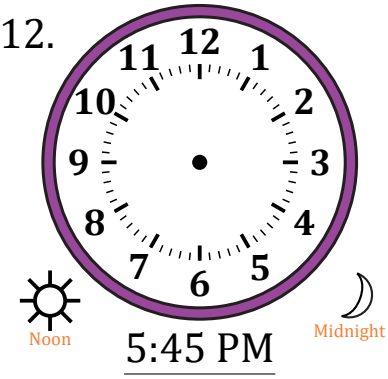

5:45 PM

Sketching Time on Analog Clocks (D) Answers

Name: _____ Date: _____

Sketch each time on the clock face above it.

1. 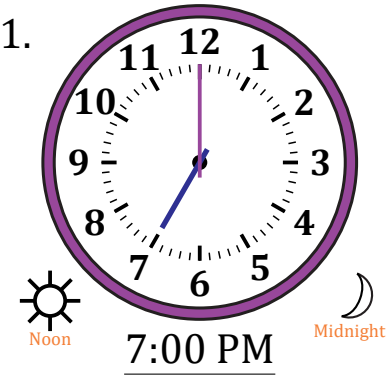

7:00 PM

2. 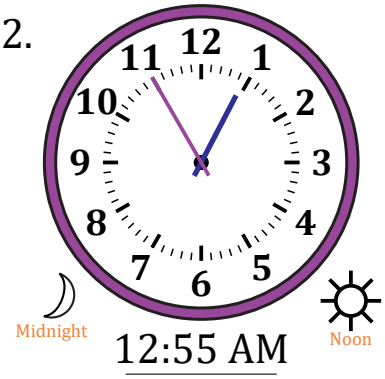

12:55 AM

3. 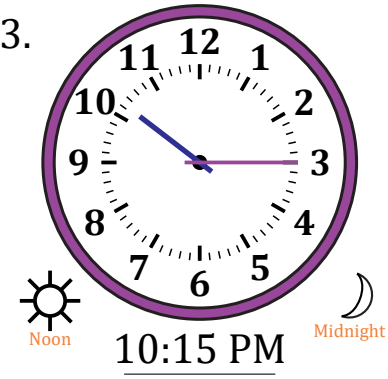

10:15 PM

4. 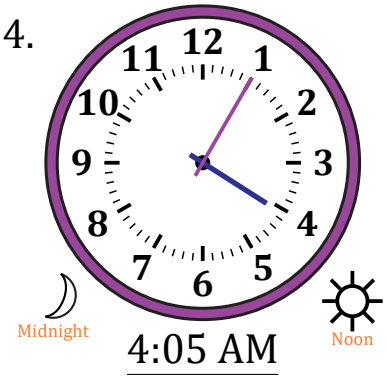

4:05 AM

5. 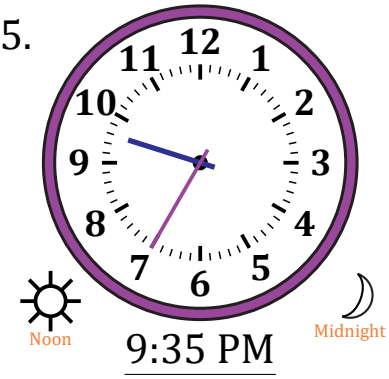

9:35 PM

6. 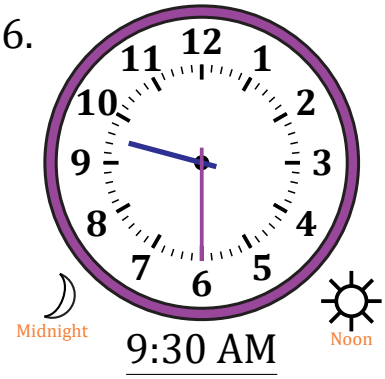

9:30 AM

7. 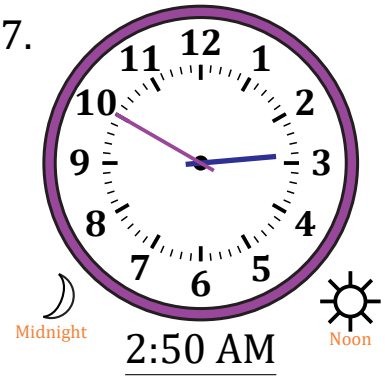

2:50 AM

8. 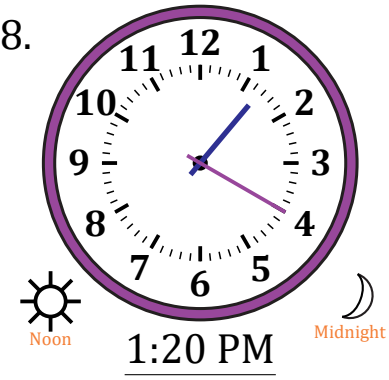

1:20 PM

9. 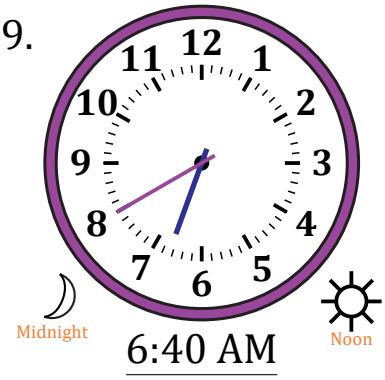

6:40 AM

10. 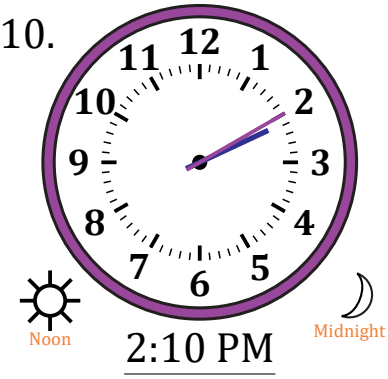

2:10 PM

11. 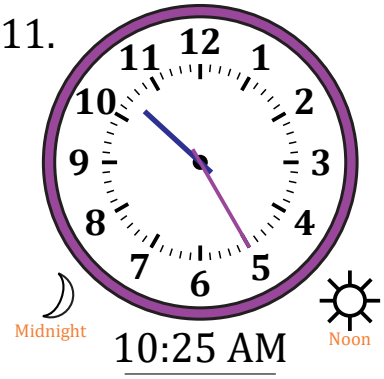

10:25 AM

12. 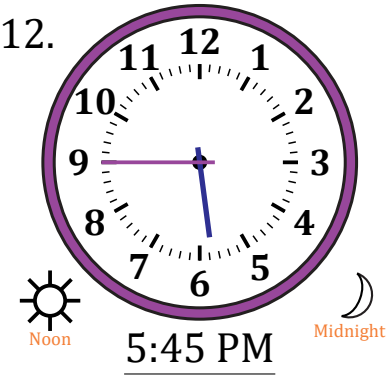

5:45 PM

Sketching Time on Analog Clocks (E)

Name: _____ Date: _____

Sketch each time on the clock face above it.

1. 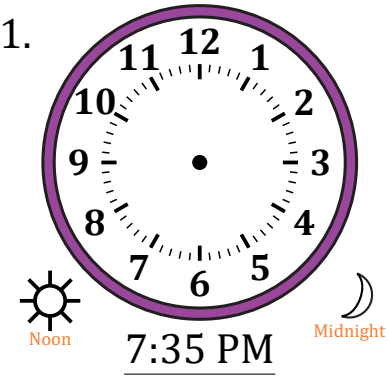

7:35 PM

2. 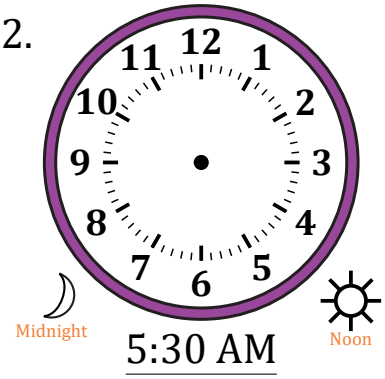

5:30 AM

3. 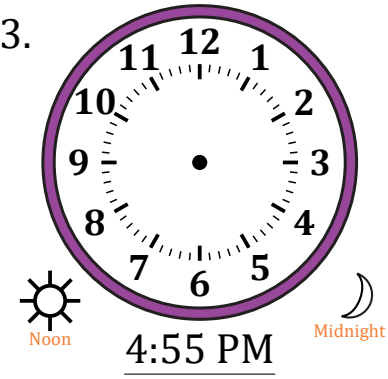

4:55 PM

4. 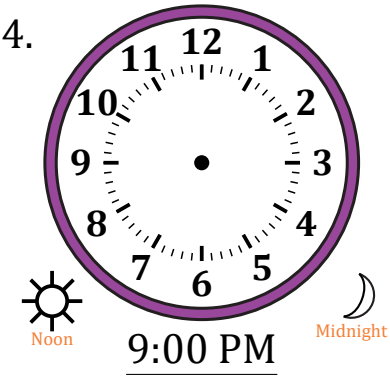

9:00 PM

5. 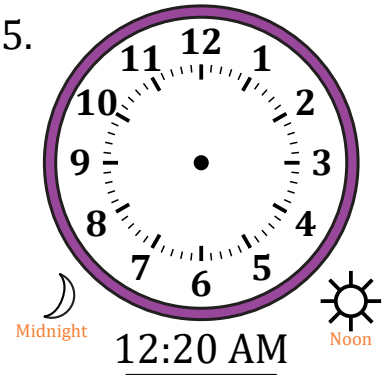

12:20 AM

6. 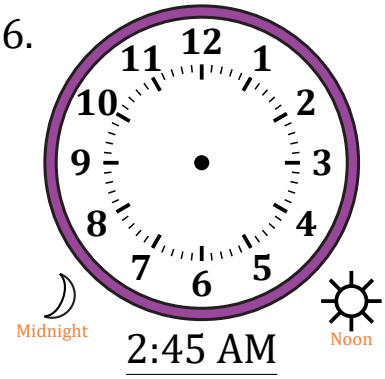

2:45 AM

7. 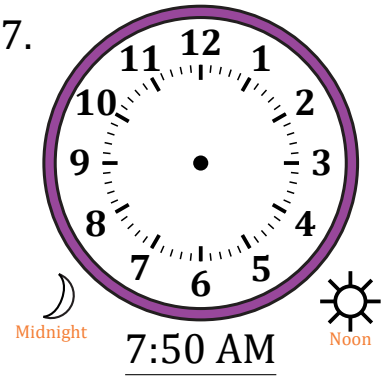

7:50 AM

8. 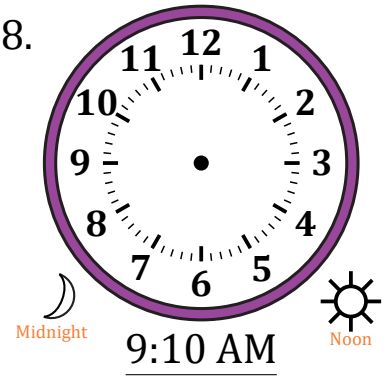

9:10 AM

9. 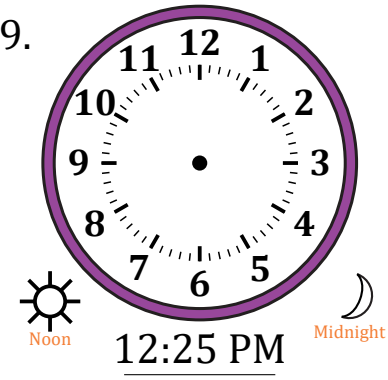

12:25 PM

10. 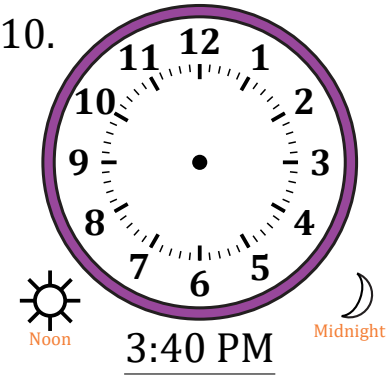

3:40 PM

11. 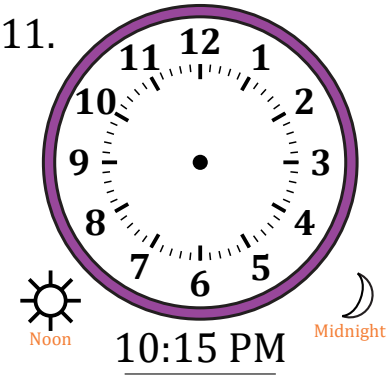

10:15 PM

12. 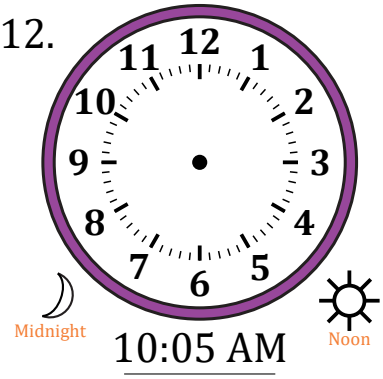

10:05 AM

Sketching Time on Analog Clocks (E) Answers

Name: _____ Date: _____

Sketch each time on the clock face above it.

1. 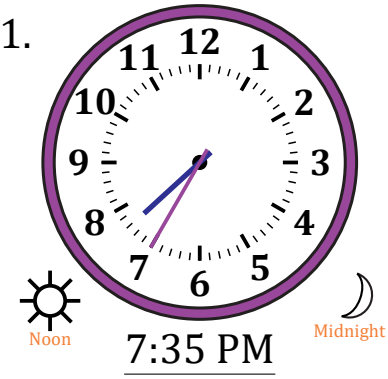

7:35 PM

2. 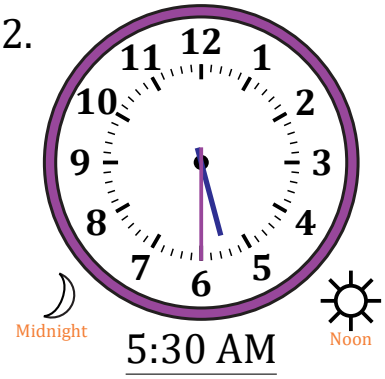

5:30 AM

3. 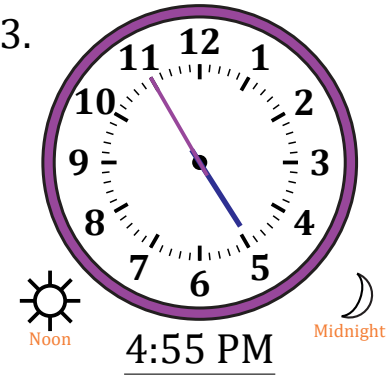

4:55 PM

4. 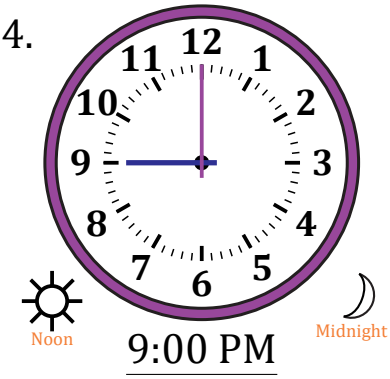

9:00 PM

5. 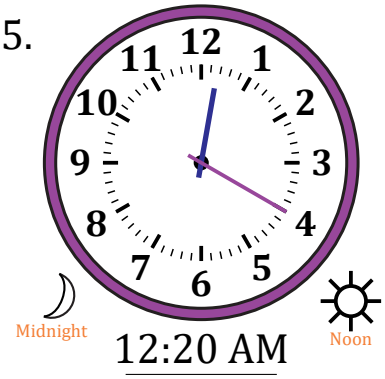

12:20 AM

6. 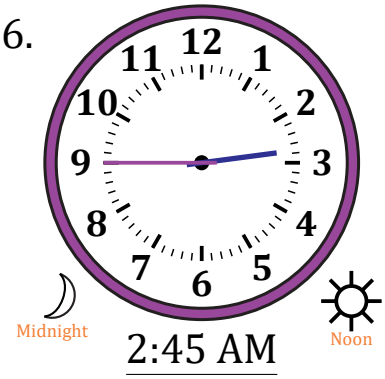

2:45 AM

7. 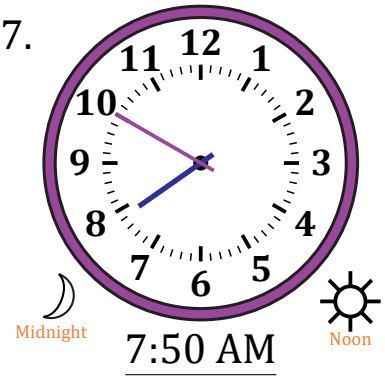

7:50 AM

8. 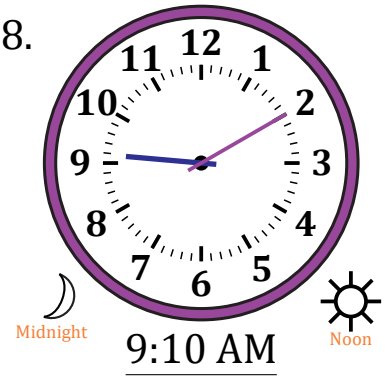

9:10 AM

9. 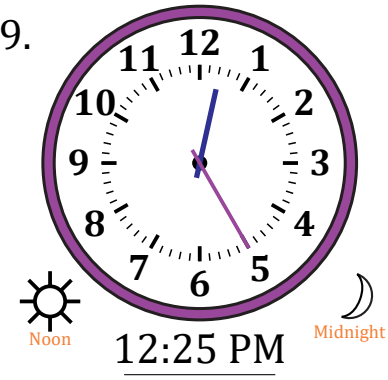

12:25 PM

10. 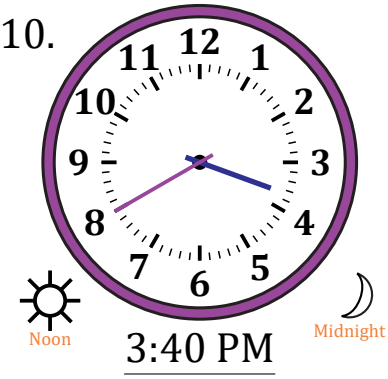

3:40 PM

11. 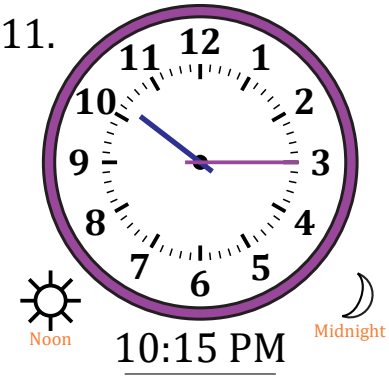

10:15 PM

12. 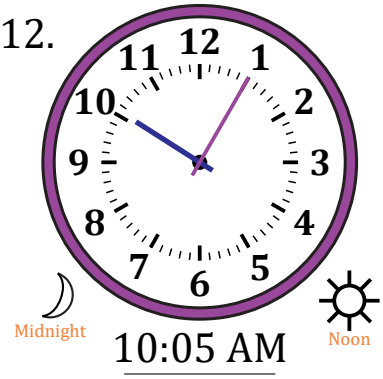

10:05 AM

Sketching Time on Analog Clocks (F)

Name: _____ Date: _____

Sketch each time on the clock face above it.

1. 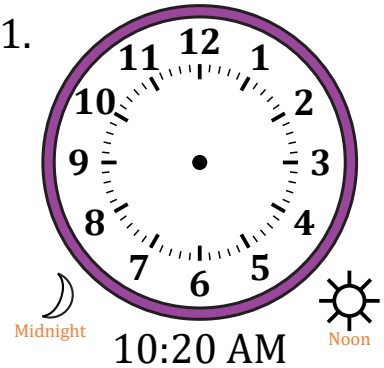

10:20 AM

2. 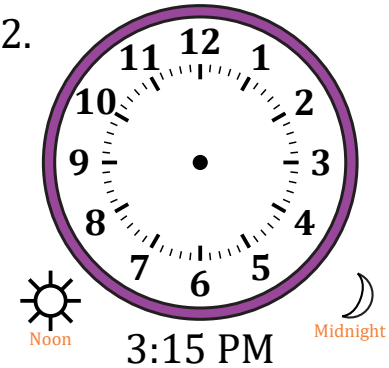

3:15 PM

3. 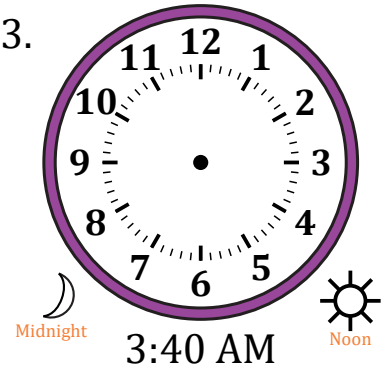

3:40 AM

4. 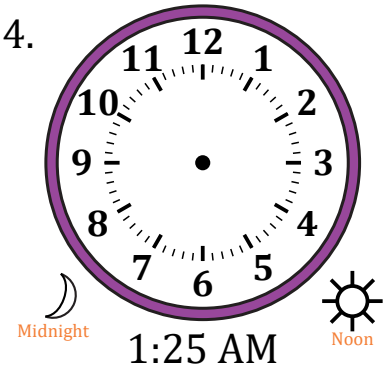

1:25 AM

5. 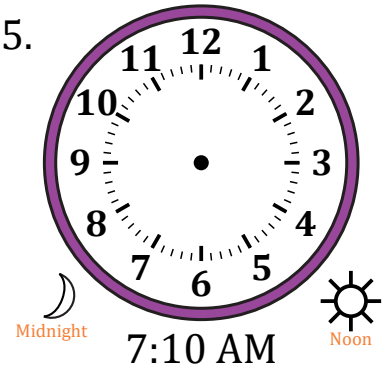

7:10 AM

6. 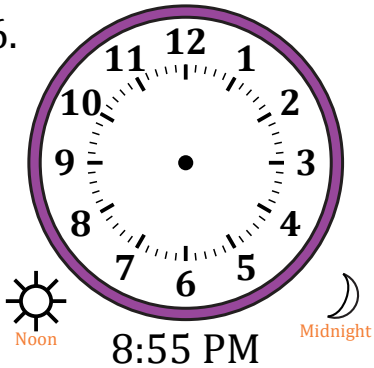

8:55 PM

7. 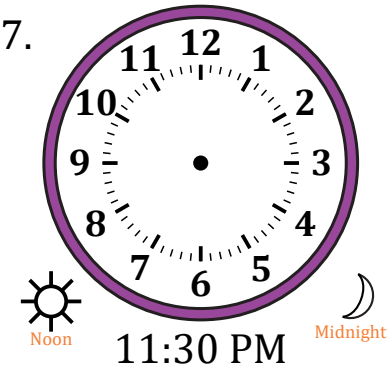

11:30 PM

8. 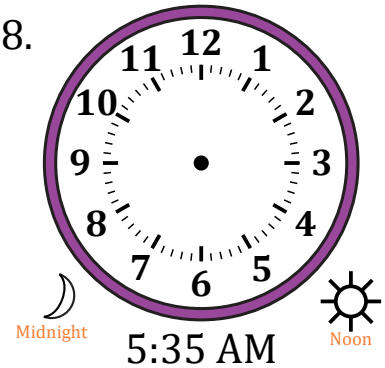

5:35 AM

9. 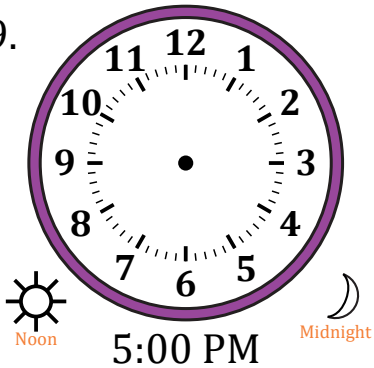

5:00 PM

10. 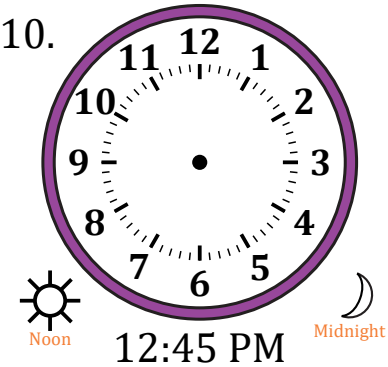

12:45 PM

11. 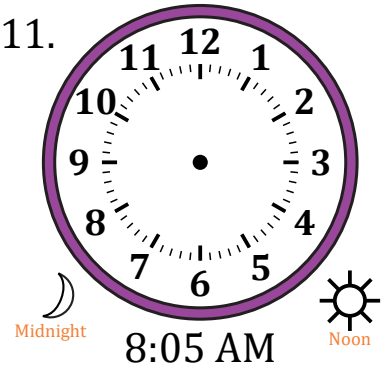

8:05 AM

12. 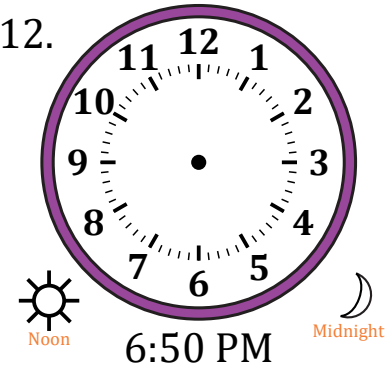

6:50 PM

Sketching Time on Analog Clocks (F) Answers

Name: _____ Date: _____

Sketch each time on the clock face above it.

1. 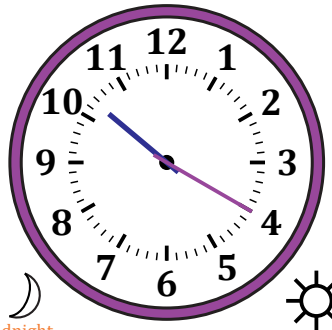

10:20 AM

2. 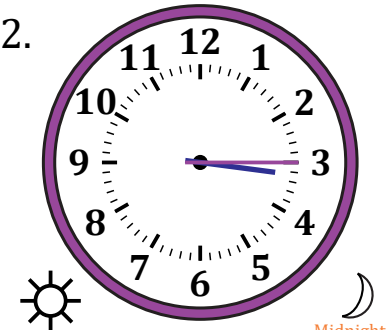

3:15 PM

3. 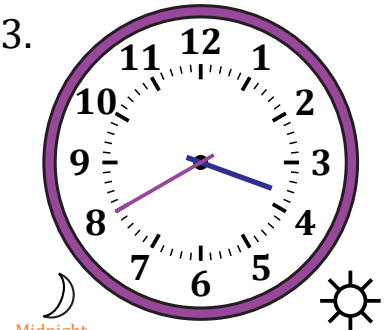

3:40 AM

4. 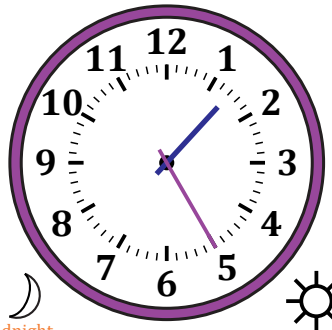

1:25 AM

5. 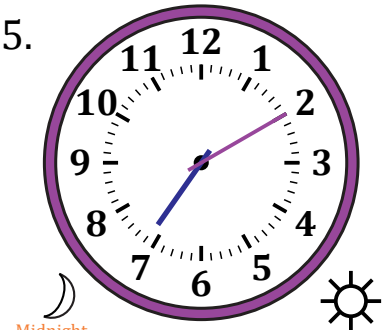

7:10 AM

6. 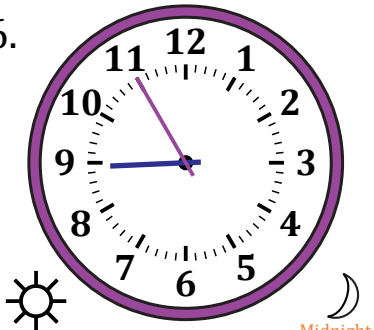

8:55 PM

7. 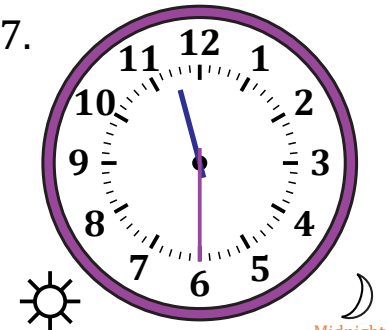

11:30 PM

8. 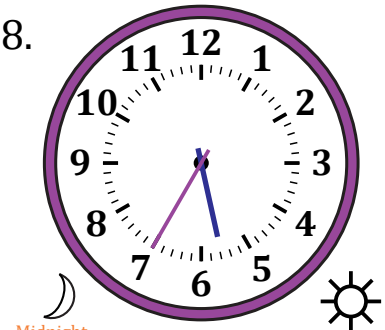

5:35 AM

9. 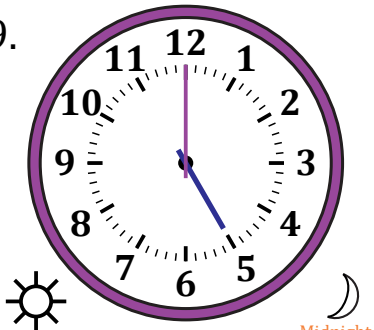

5:00 PM

10. 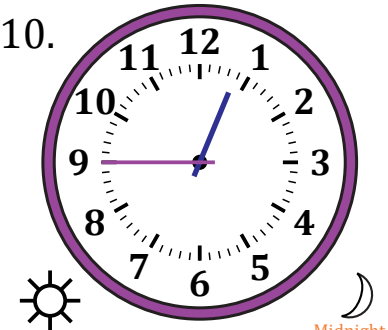

12:45 PM

11. 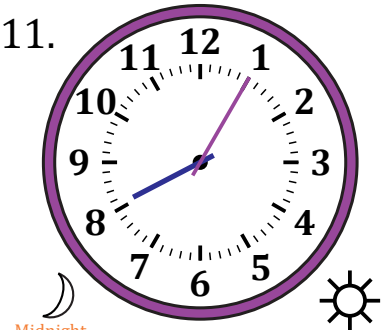

8:05 AM

12. 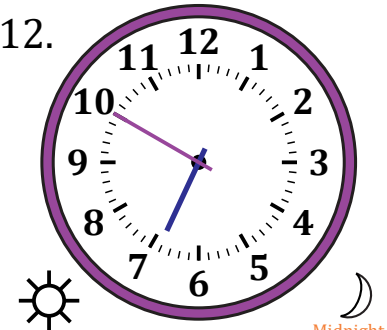

6:50 PM

Sketching Time on Analog Clocks (G)

Name: _____ Date: _____

Sketch each time on the clock face above it.

1. 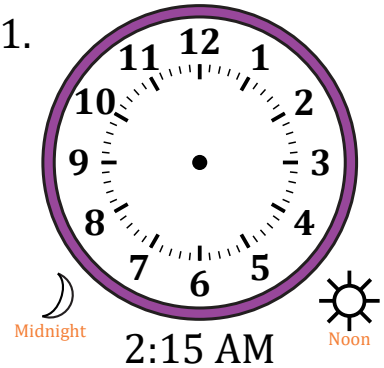

2:15 AM

2. 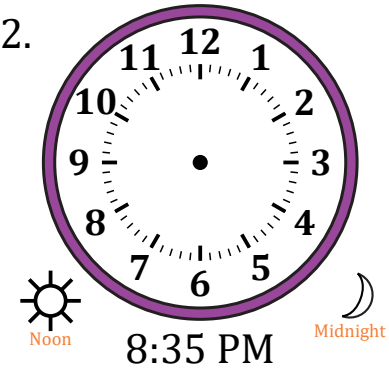

8:35 PM

3. 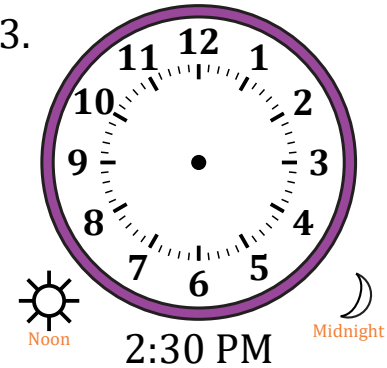

2:30 PM

4. 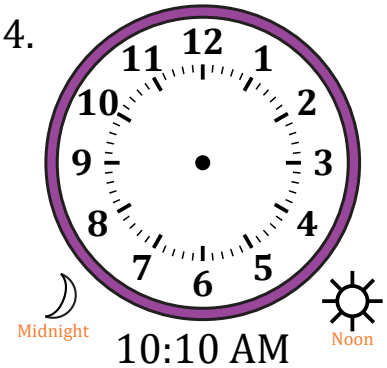

10:10 AM

5. 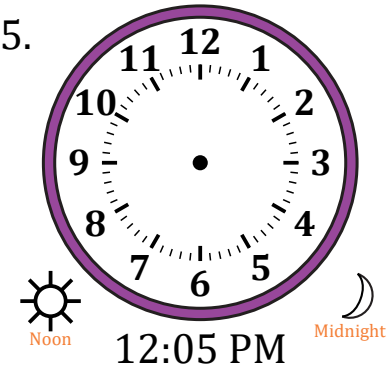

12:05 PM

6. 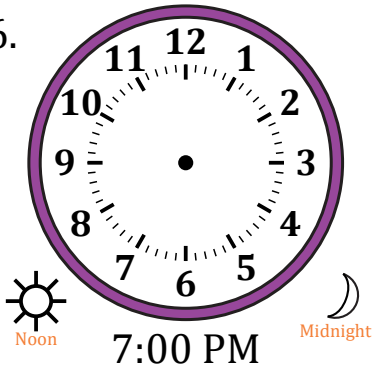

7:00 PM

7. 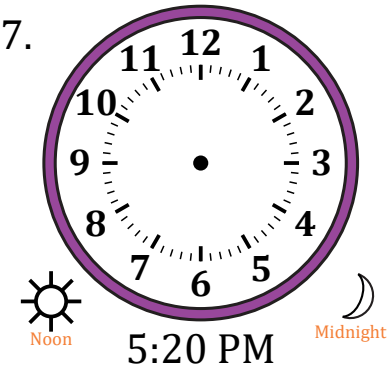

5:20 PM

8. 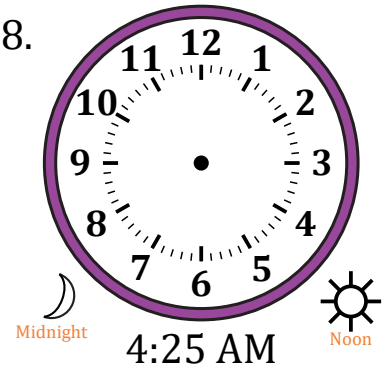

4:25 AM

9. 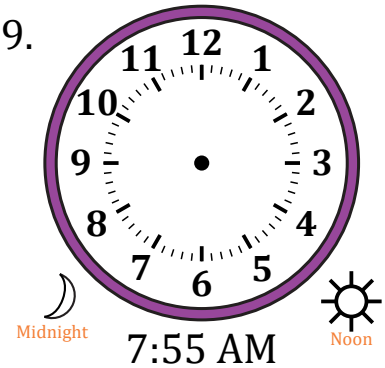

7:55 AM

10. 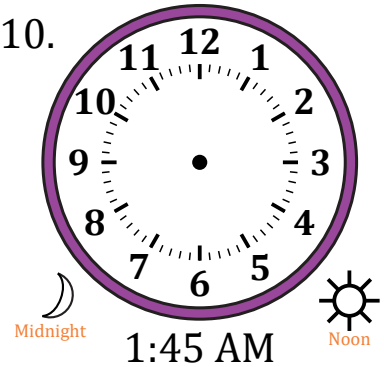

1:45 AM

11. 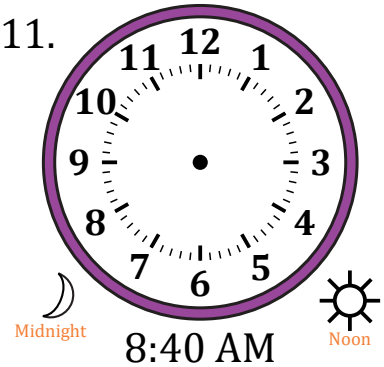

8:40 AM

12. 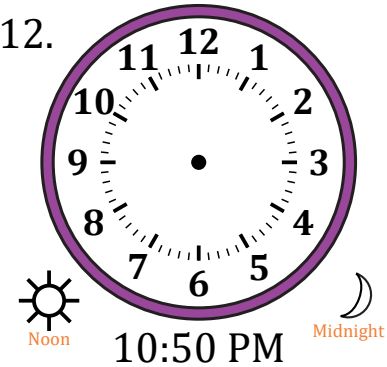

10:50 PM

Sketching Time on Analog Clocks (G) Answers

Name: _____ Date: _____

Sketch each time on the clock face above it.

1. 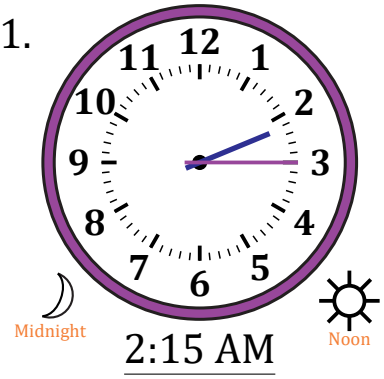

2:15 AM

2. 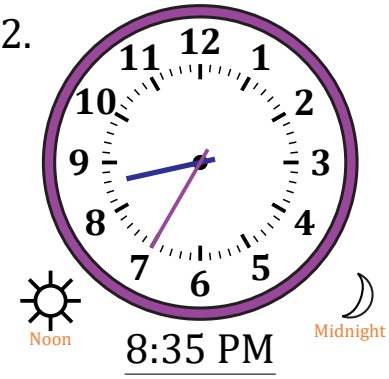

8:35 PM

3. 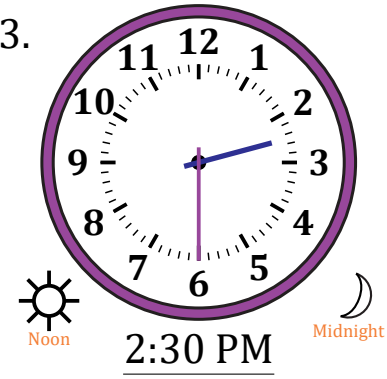

2:30 PM

4. 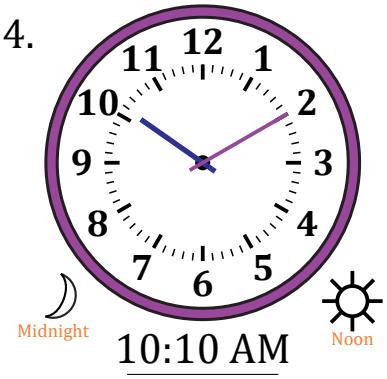

10:10 AM

5. 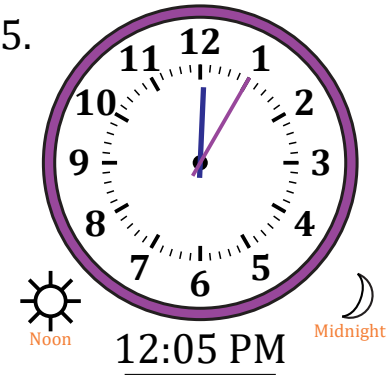

12:05 PM

6. 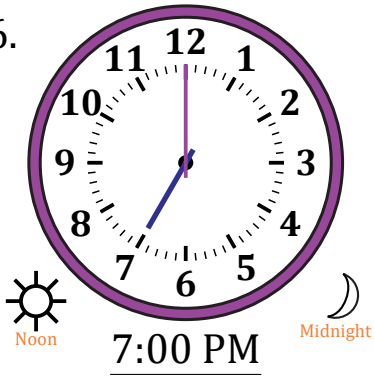

7:00 PM

7. 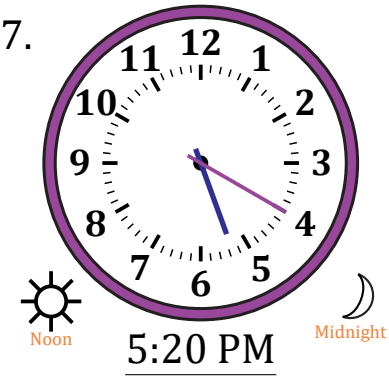

5:20 PM

8. 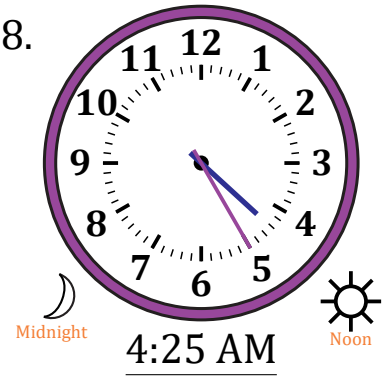

4:25 AM

9. 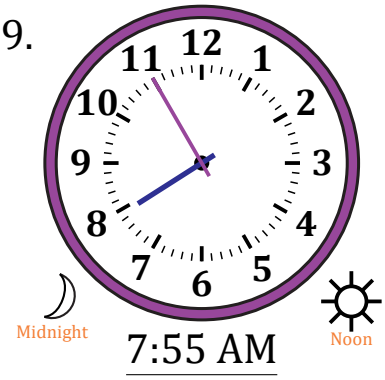

7:55 AM

10. 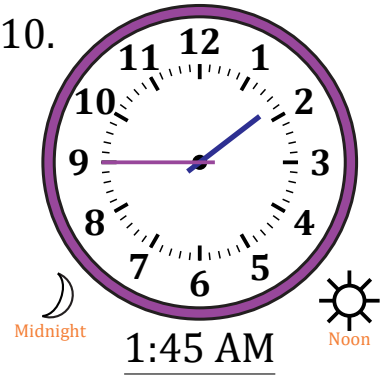

1:45 AM

11. 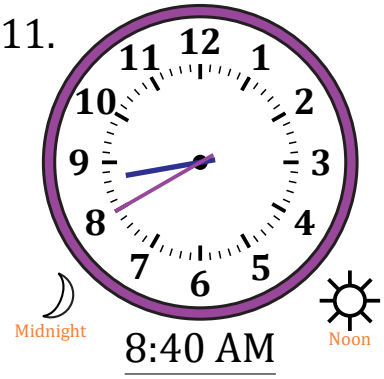

8:40 AM

12. 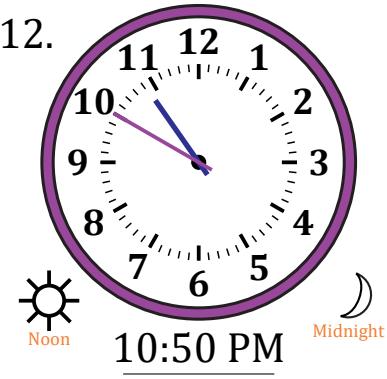

10:50 PM

Sketching Time on Analog Clocks (H)

Name: _____ Date: _____

Sketch each time on the clock face above it.

1. 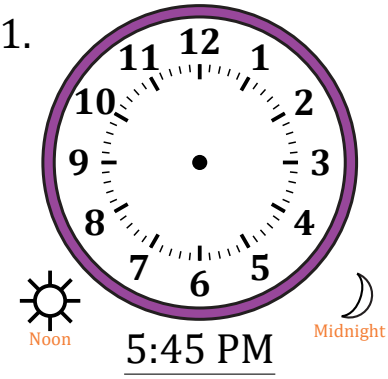

5:45 PM

2. 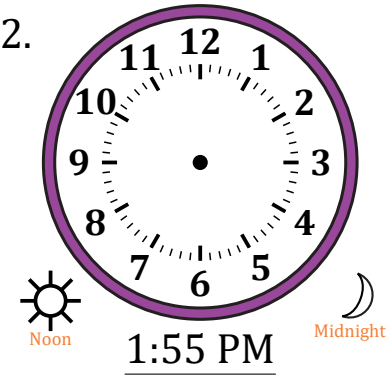

1:55 PM

3. 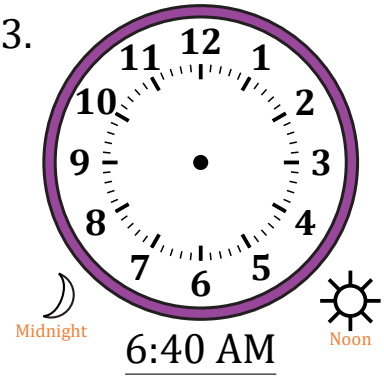

6:40 AM

4. 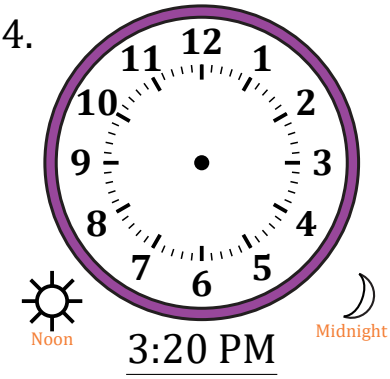

3:20 PM

5. 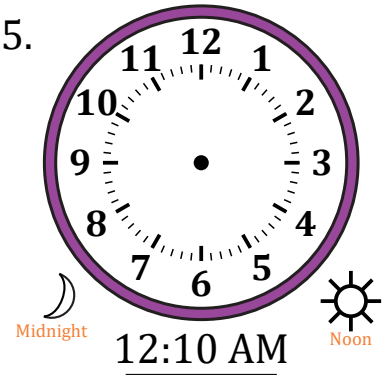

12:10 AM

6. 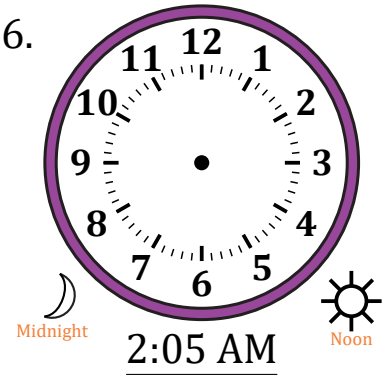

2:05 AM

7. 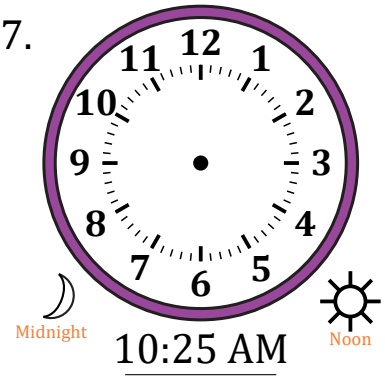

10:25 AM

8. 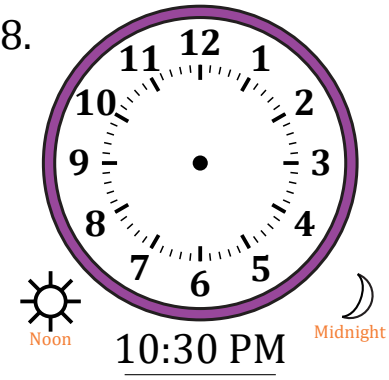

10:30 PM

9. 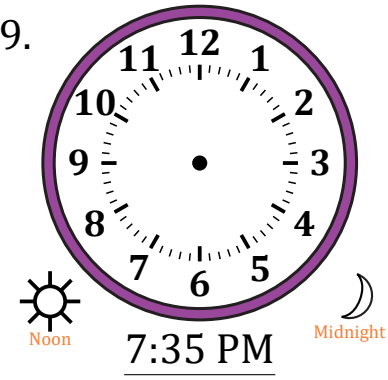

7:35 PM

10. 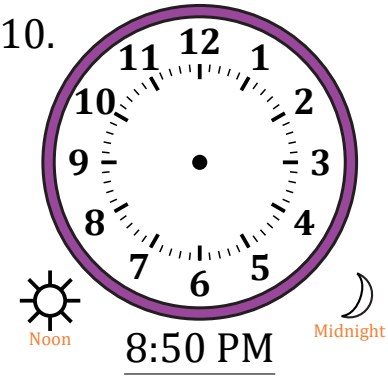

8:50 PM

11. 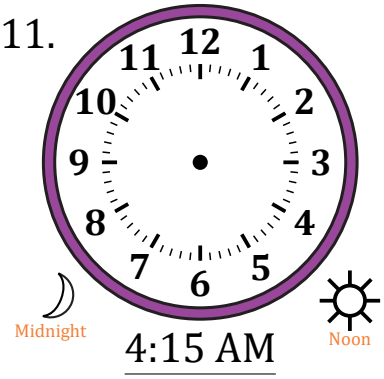

4:15 AM

12. 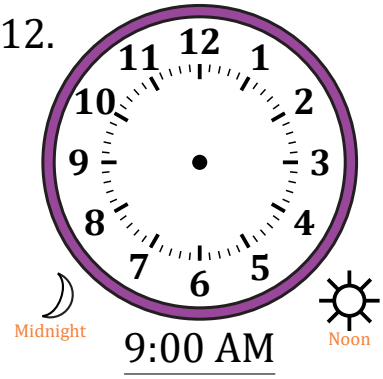

9:00 AM

Sketching Time on Analog Clocks (H) Answers

Name: _____ Date: _____

Sketch each time on the clock face above it.

1. 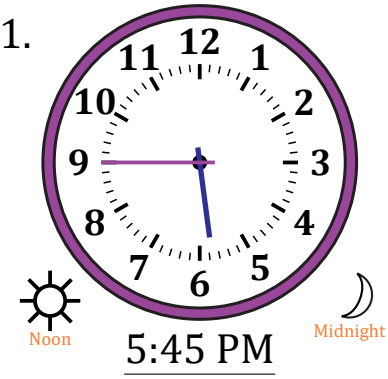

5:45 PM

2. 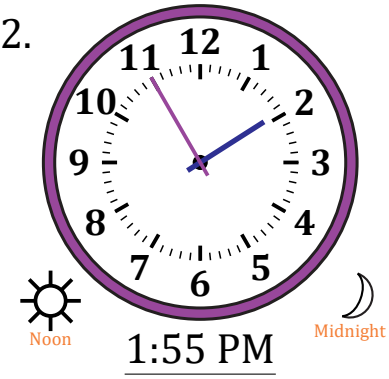

1:55 PM

3. 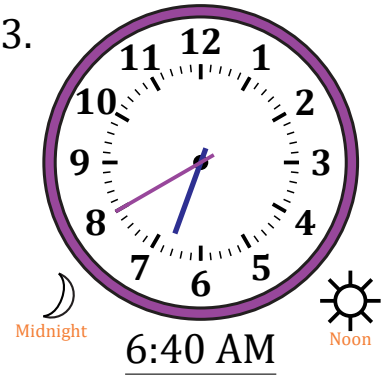

6:40 AM

4. 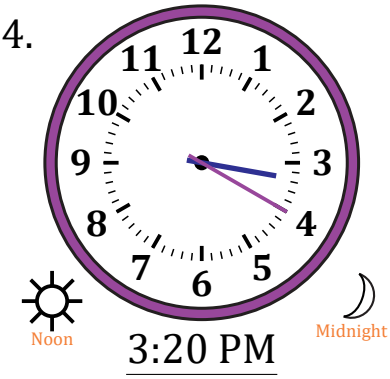

3:20 PM

5. 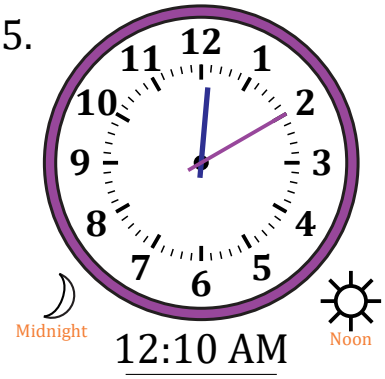

12:10 AM

6. 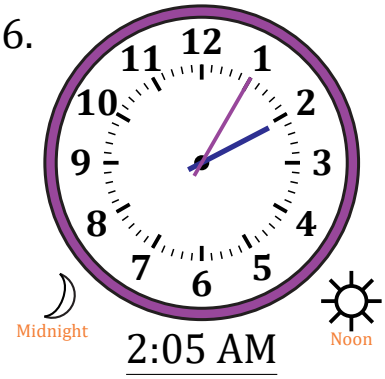

2:05 AM

7. 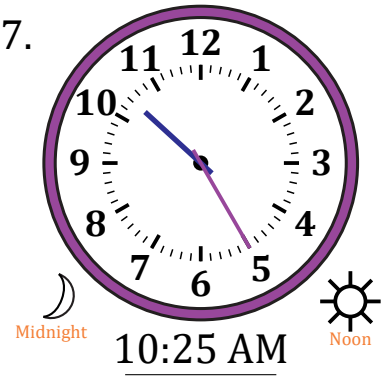

10:25 AM

8. 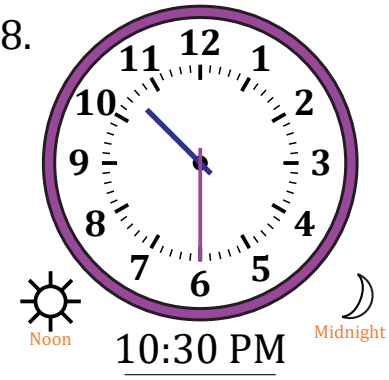

10:30 PM

9. 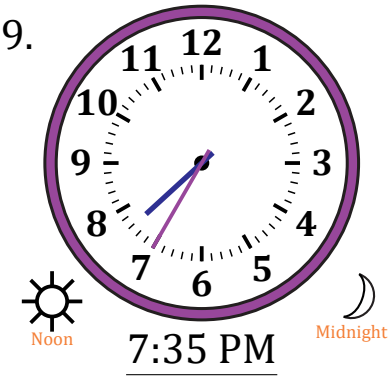

7:35 PM

10. 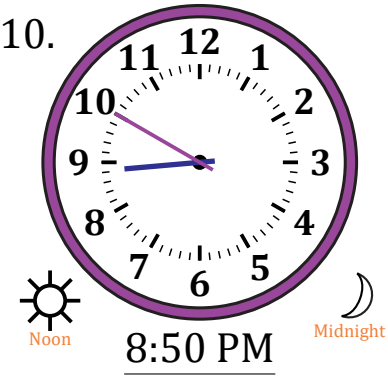

8:50 PM

11. 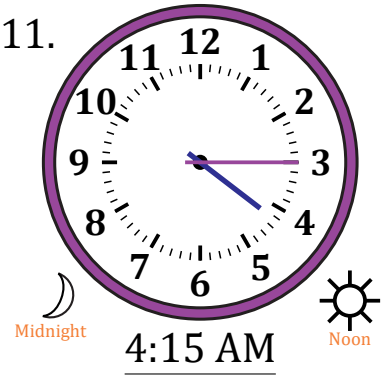

4:15 AM

12. 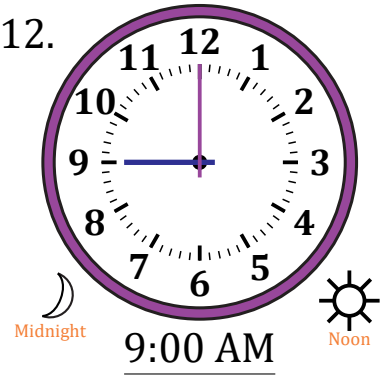

9:00 AM

Sketching Time on Analog Clocks (I)

Name: _____ Date: _____

Sketch each time on the clock face above it.

1. 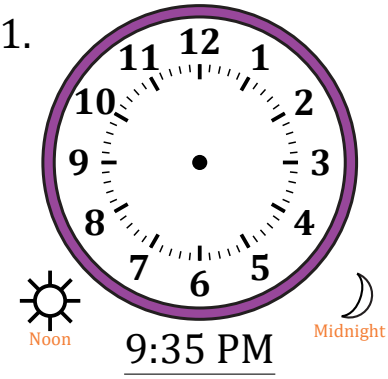

9:35 PM

2. 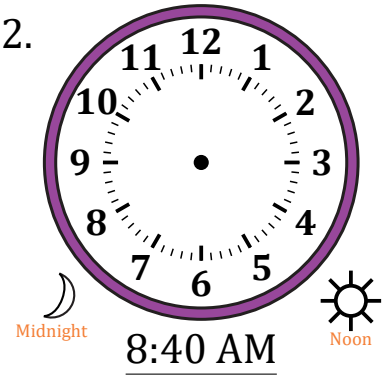

8:40 AM

3. 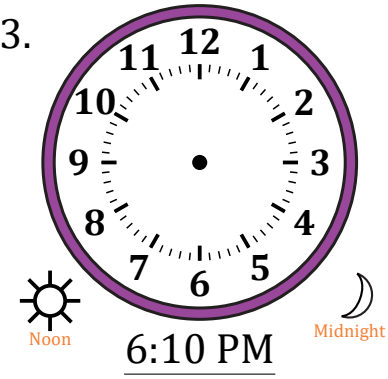

6:10 PM

4. 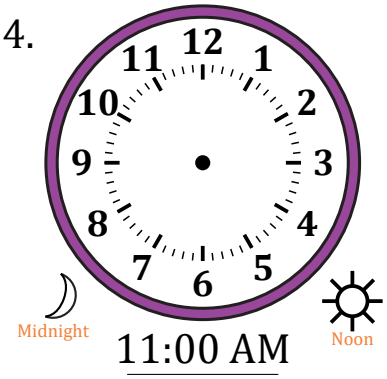

11:00 AM

5. 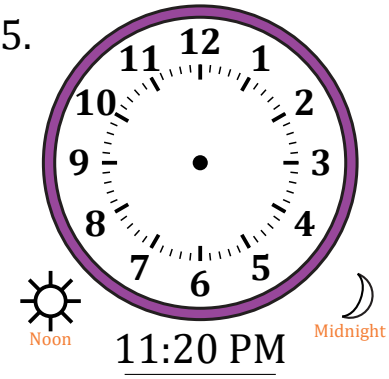

11:20 PM

6. 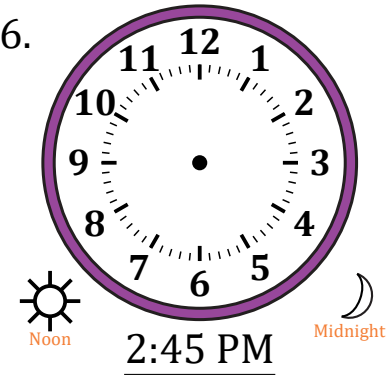

2:45 PM

7. 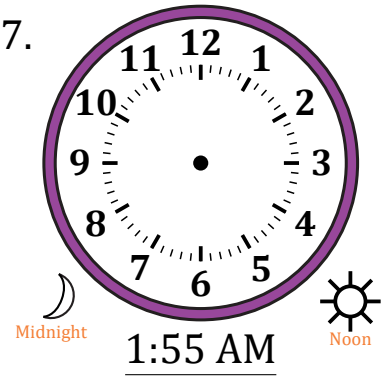

1:55 AM

8. 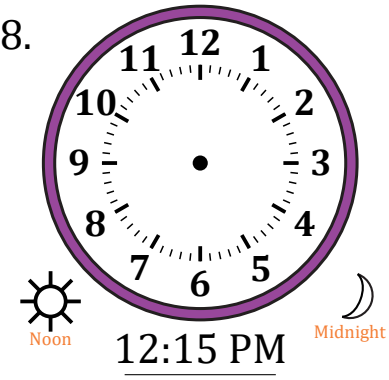

12:15 PM

9. 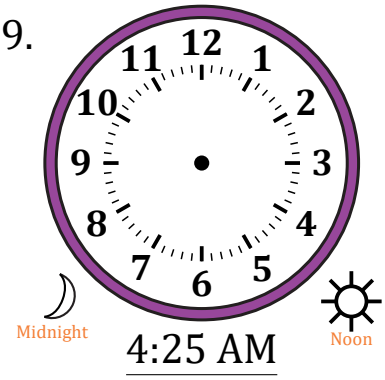

4:25 AM

10. 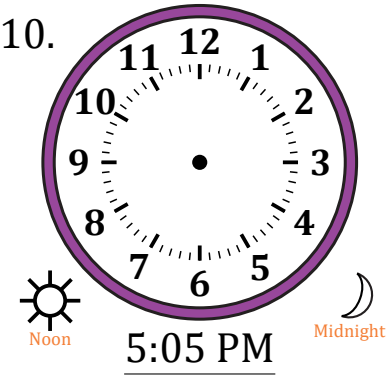

5:05 PM

11. 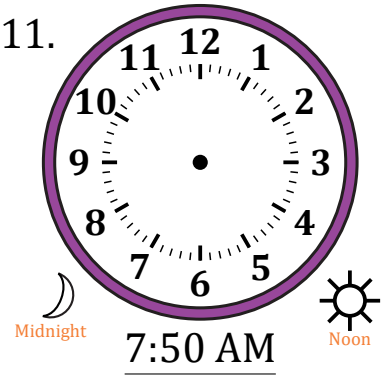

7:50 AM

12. 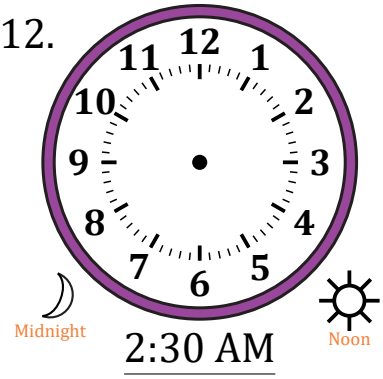

2:30 AM

Sketching Time on Analog Clocks (I) Answers

Name: _____ Date: _____

Sketch each time on the clock face above it.

1. 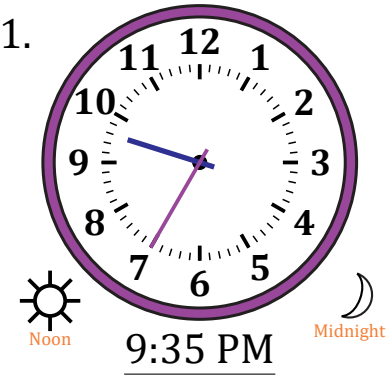

9:35 PM

2. 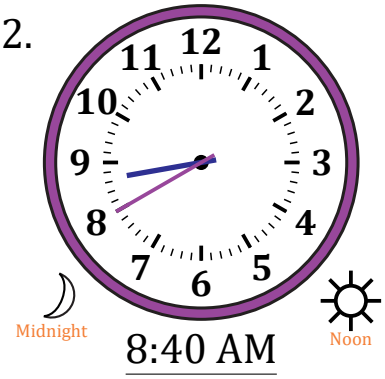

8:40 AM

3. 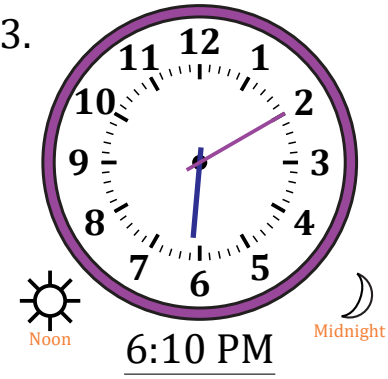

6:10 PM

4. 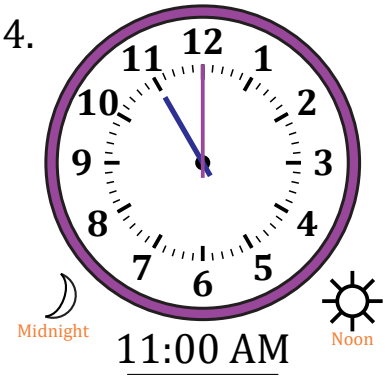

11:00 AM

5. 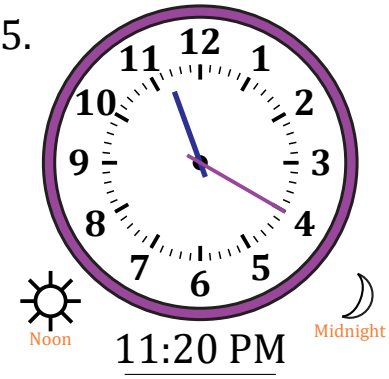

11:20 PM

6. 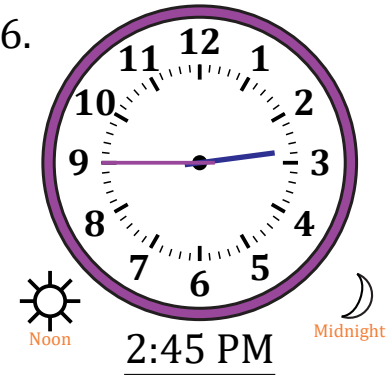

2:45 PM

7. 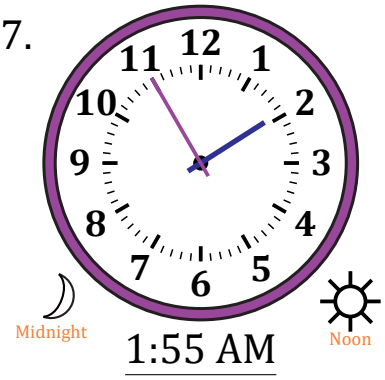

1:55 AM

8. 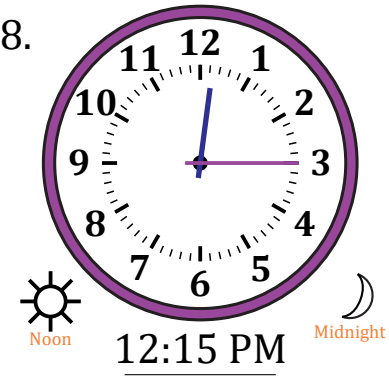

12:15 PM

9. 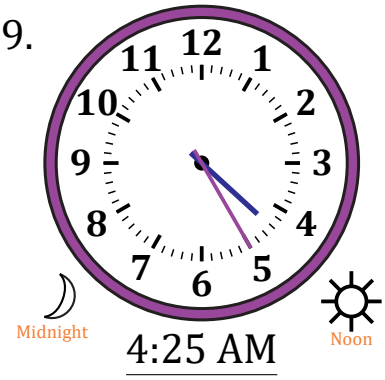

4:25 AM

10. 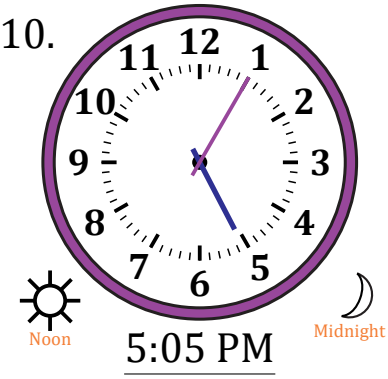

5:05 PM

11. 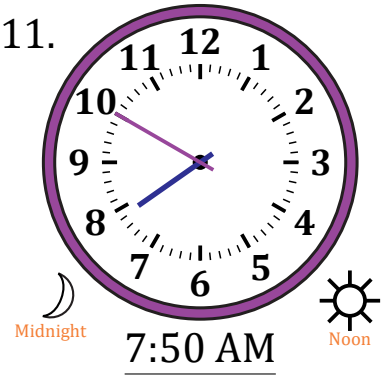

7:50 AM

12. 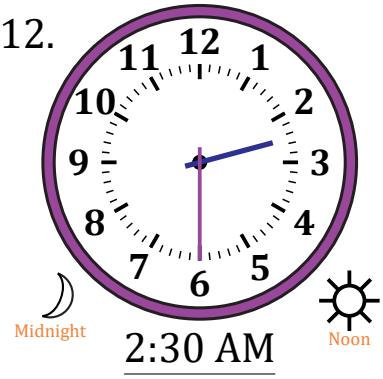

2:30 AM

Sketching Time on Analog Clocks (J)

Name: _____ Date: _____

Sketch each time on the clock face above it.

1. 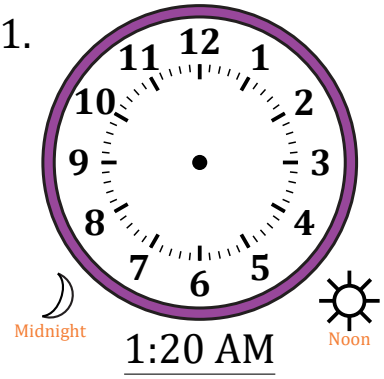

1:20 AM

2. 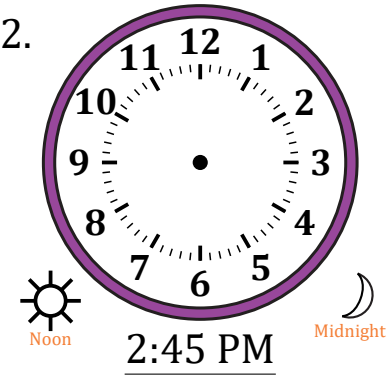

2:45 PM

3. 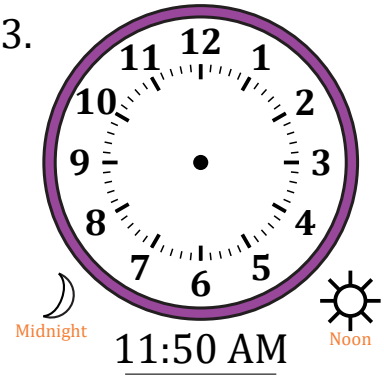

11:50 AM

4. 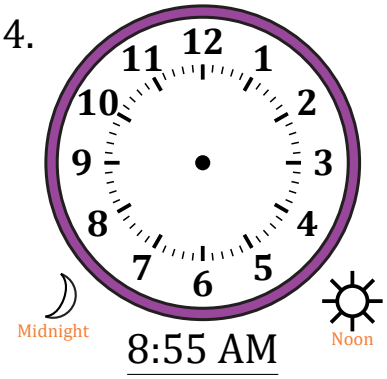

8:55 AM

5. 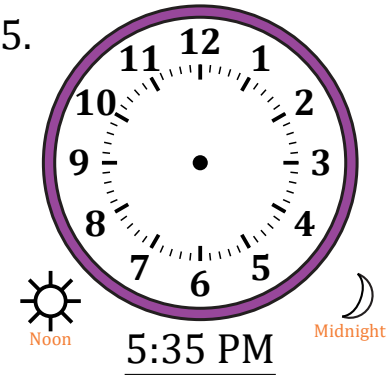

5:35 PM

6. 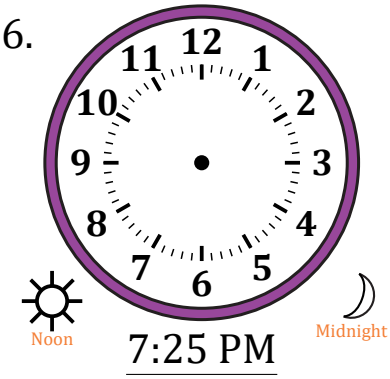

7:25 PM

7. 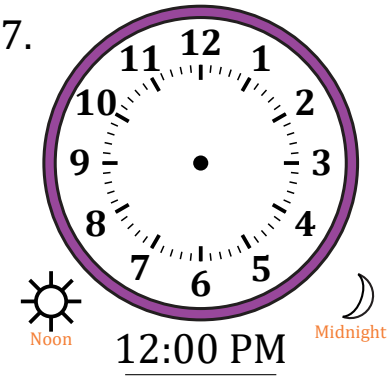

12:00 PM

8. 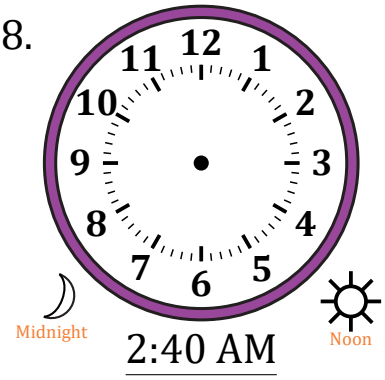

2:40 AM

9. 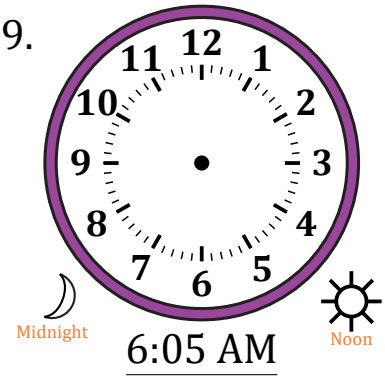

6:05 AM

10. 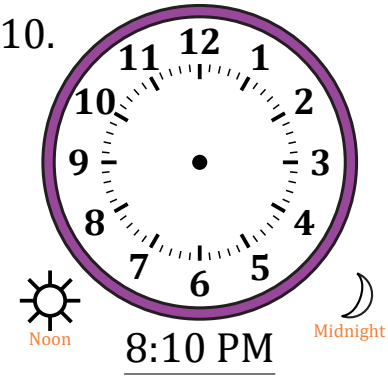

8:10 PM

11. 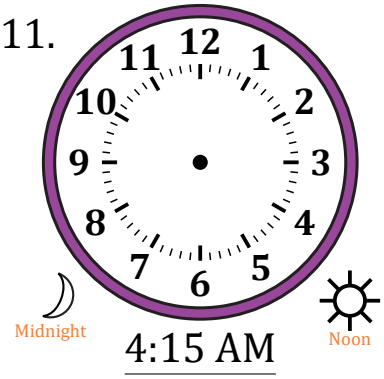

4:15 AM

12. 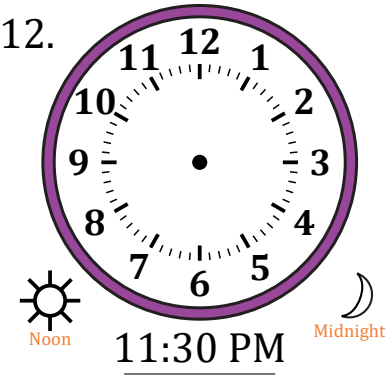

11:30 PM

Sketching Time on Analog Clocks (J) Answers

Name: _____ Date: _____

Sketch each time on the clock face above it.

1.
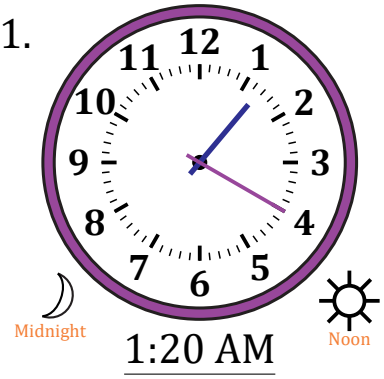

1:20 AM

2.
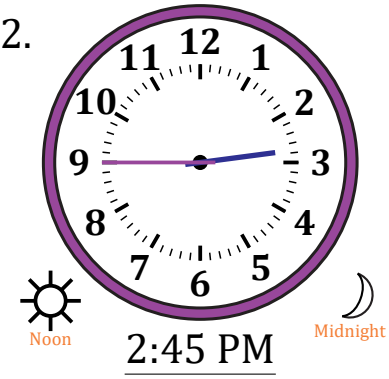

2:45 PM

3.
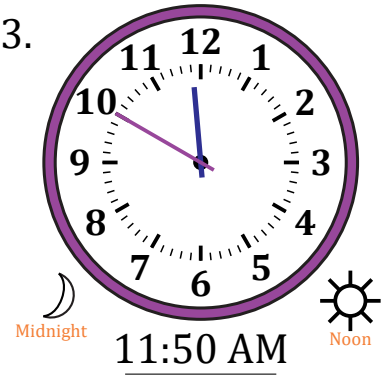

11:50 AM

4.
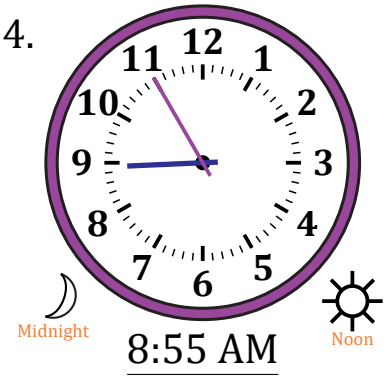

8:55 AM

5.
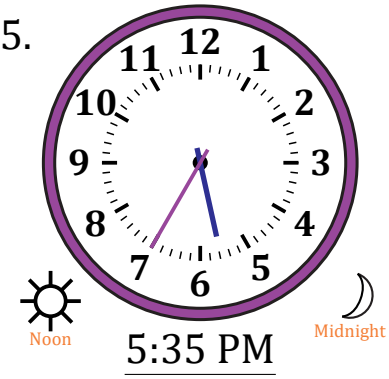

5:35 PM

6.
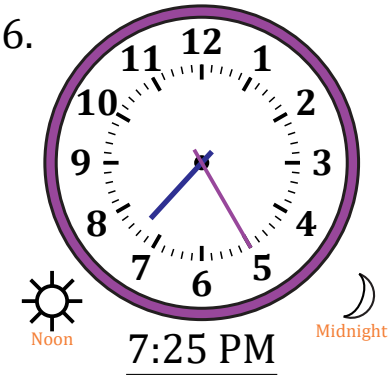

7:25 PM

7.
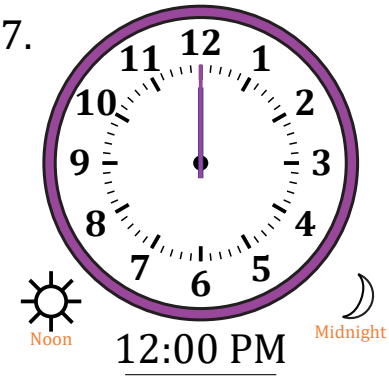

12:00 PM

8.
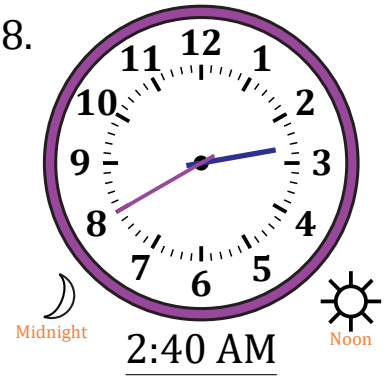

2:40 AM

9.
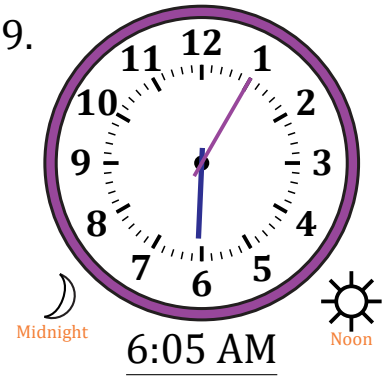

6:05 AM

10.
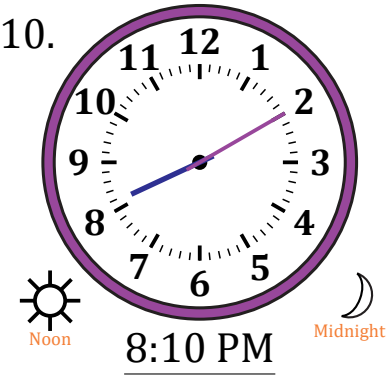

8:10 PM

11.
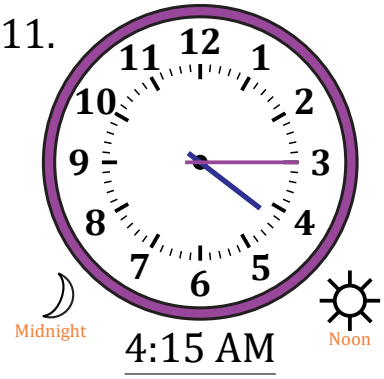

4:15 AM

12.
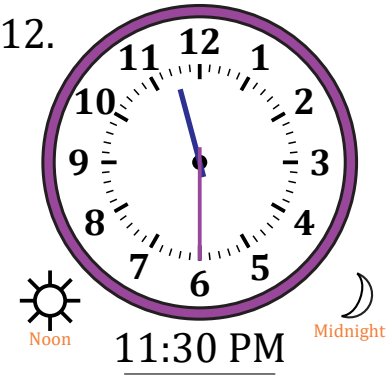

11:30 PM