







Sketching Time on Analog Clocks (J)




Name: _____




Date: _____

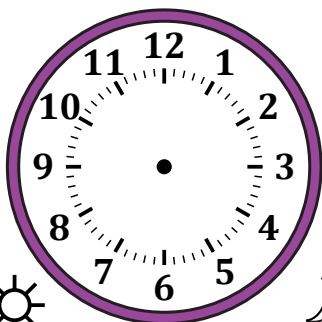


Sketch each time on the clock face above it.




1. 
Midnight  Noon 
1:20 AM




2. 
Noon  Midnight 
2:45 PM




3. 
Midnight  Noon 
11:50 AM




4. 
Midnight  Noon 
8:55 AM

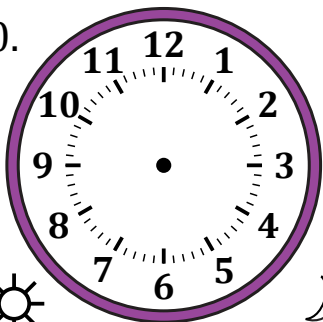


5. 
Noon  Midnight 
5:35 PM




6. 
Noon  Midnight 
7:25 PM



7. 
Noon  Midnight 
12:00 PM

8. 
Midnight  Noon 
2:40 AM

9. 
Midnight  Noon 
6:05 AM

10. 
Noon  Midnight 
8:10 PM

11. 
Midnight  Noon 
4:15 AM

12. 
Noon  Midnight 
11:30 PM