Sketching Time on Analog Clocks (J)

Name: _____ Date: _____

Sketch each time on the clock face above it.

1. 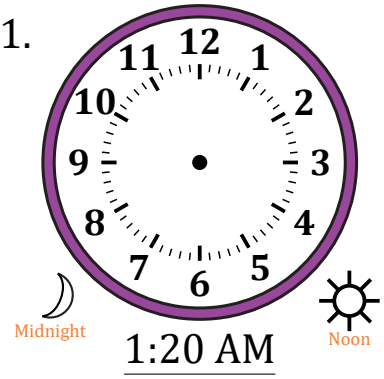

1:20 AM

2. 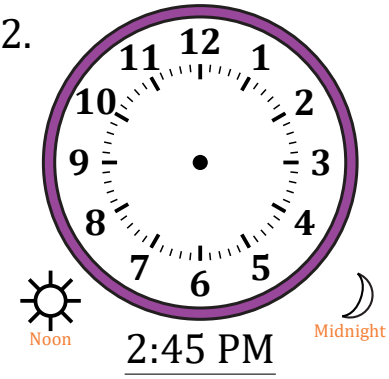

2:45 PM

3. 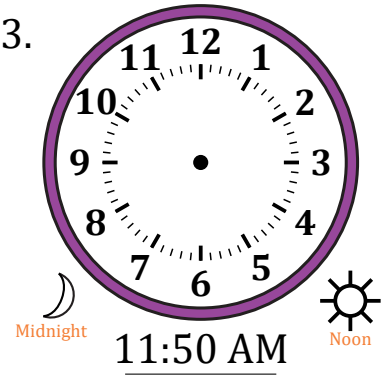

11:50 AM

4. 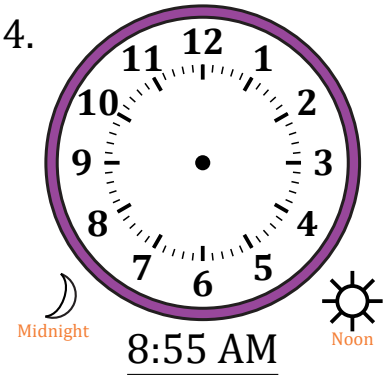

8:55 AM

5. 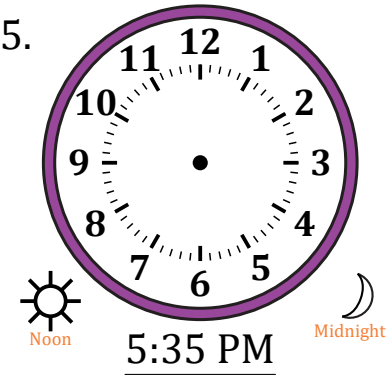

5:35 PM

6. 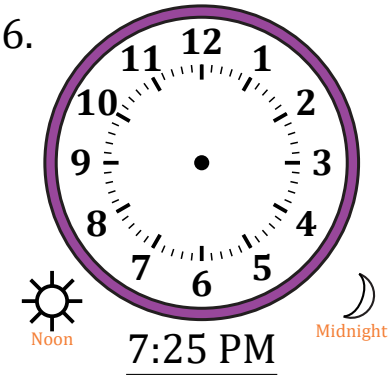

7:25 PM

7. 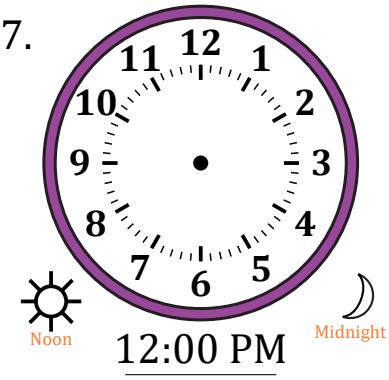

12:00 PM

8. 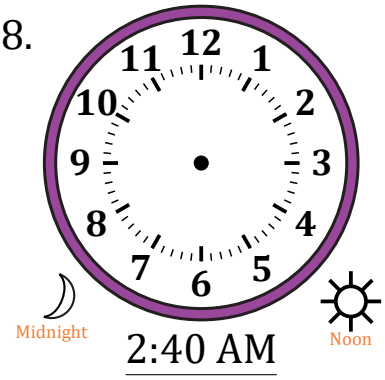

2:40 AM

9. 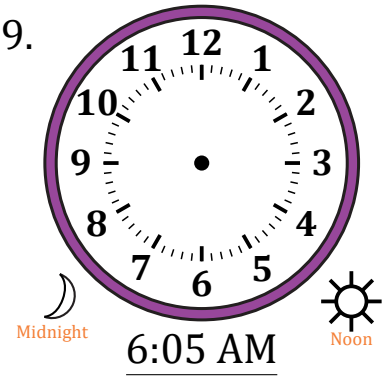

6:05 AM

10. 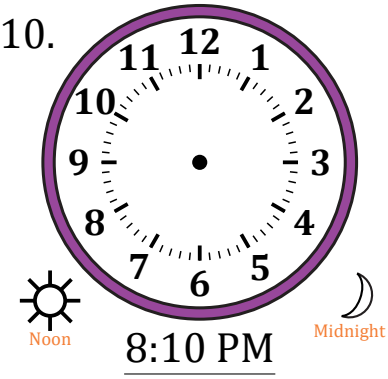

8:10 PM

11. 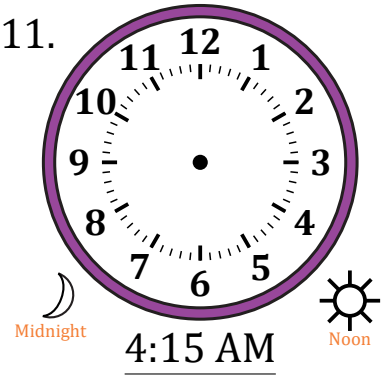

4:15 AM

12. 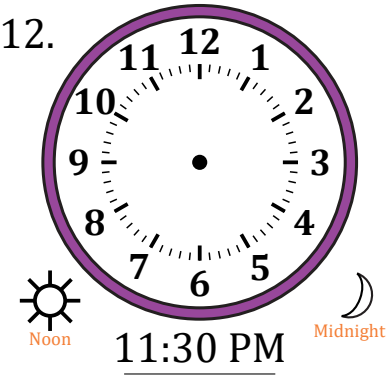

11:30 PM

Sketching Time on Analog Clocks (J) Answers

Name: _____ Date: _____

Sketch each time on the clock face above it.

1.
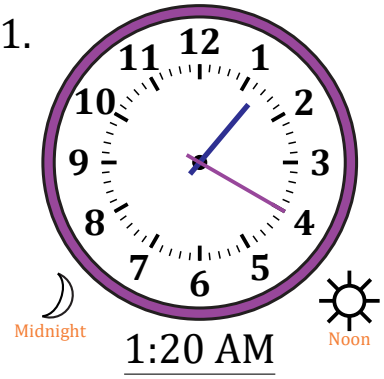

1:20 AM

2.
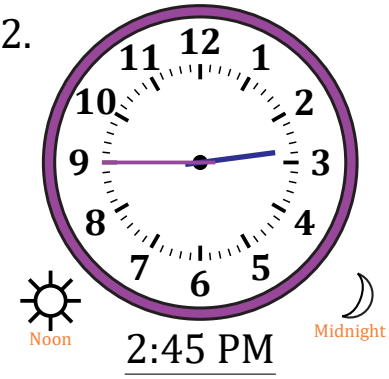

2:45 PM

3.
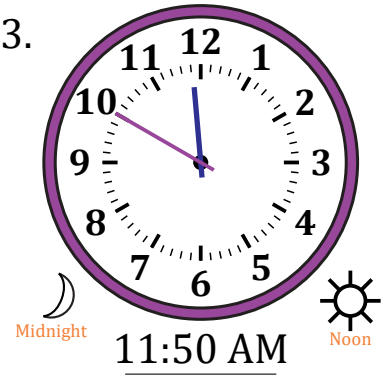

11:50 AM

4.
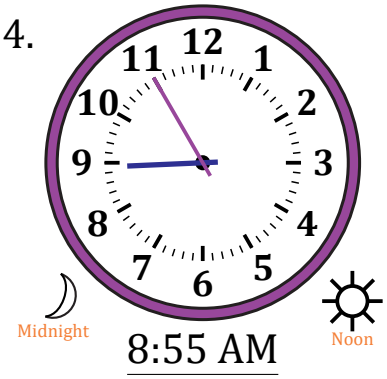

8:55 AM

5.
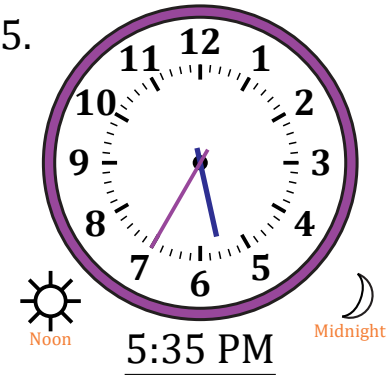

5:35 PM

6.
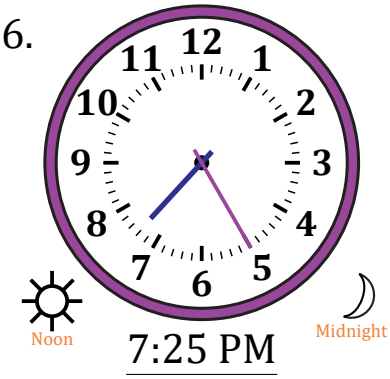

7:25 PM

7.
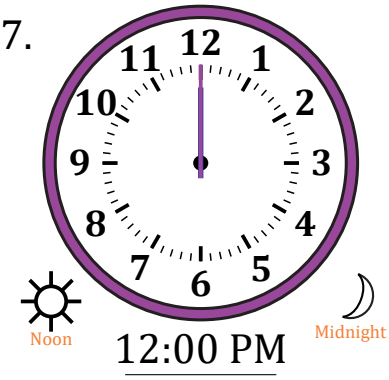

12:00 PM

8.
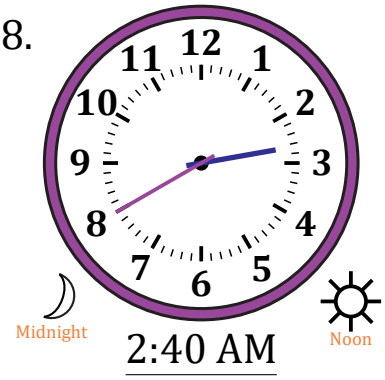

2:40 AM

9.
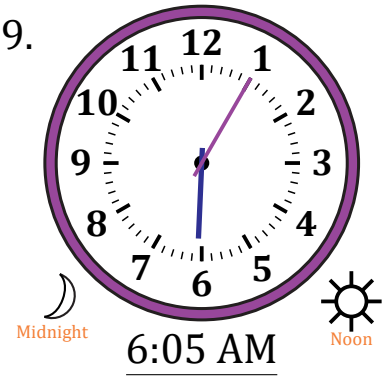

6:05 AM

10.
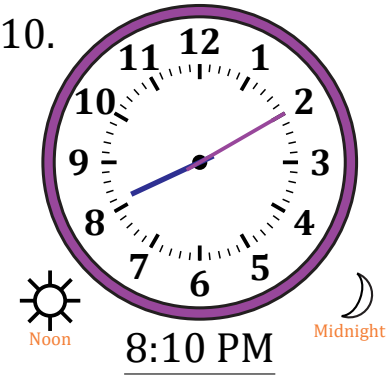

8:10 PM

11.
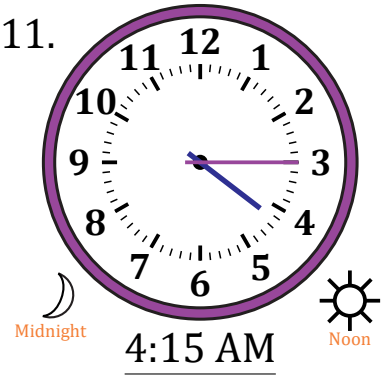

4:15 AM

12.
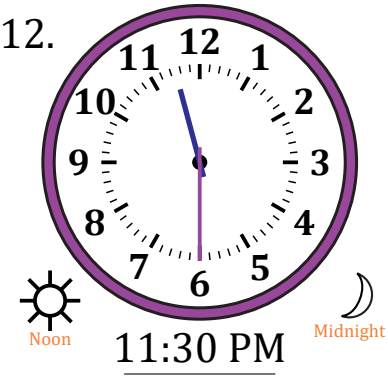

11:30 PM