Sketching Time on Analog Clocks (D)

Name: _____ Date: _____

Sketch each time on the clock face above it.

1. 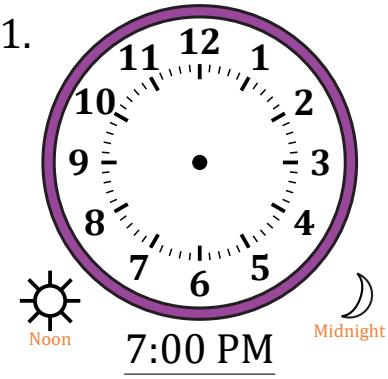

7:00 PM

2. 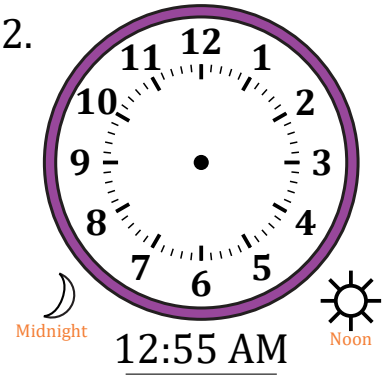

12:55 AM

3. 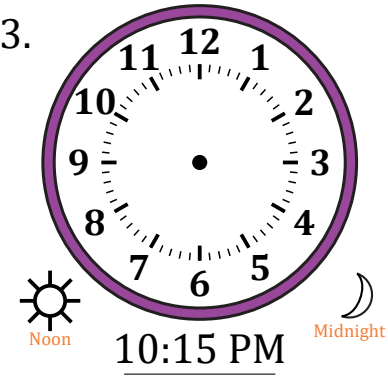

10:15 PM

4. 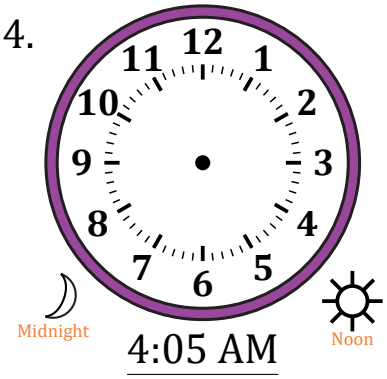

4:05 AM

5. 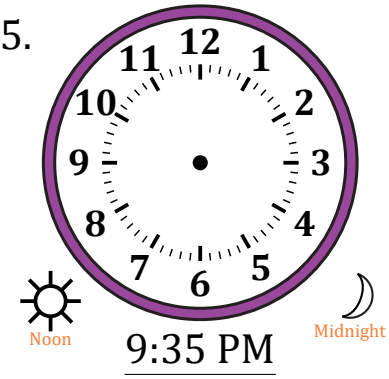

9:35 PM

6. 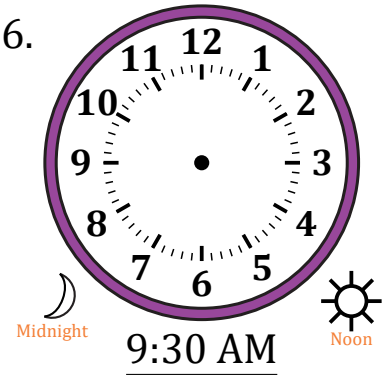

9:30 AM

7. 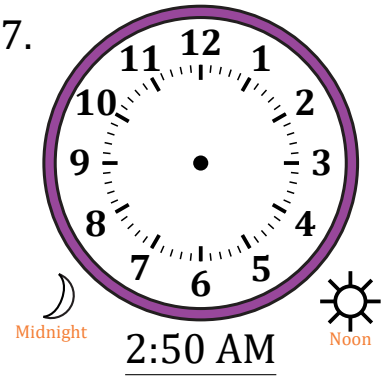

2:50 AM

8. 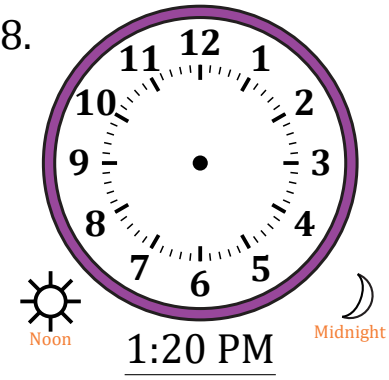

1:20 PM

9. 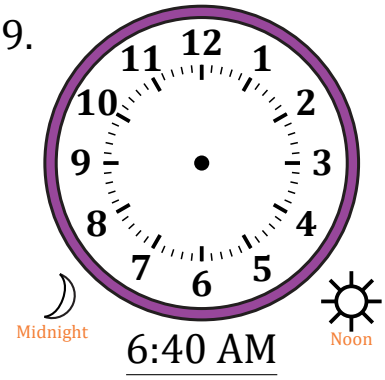

6:40 AM

10. 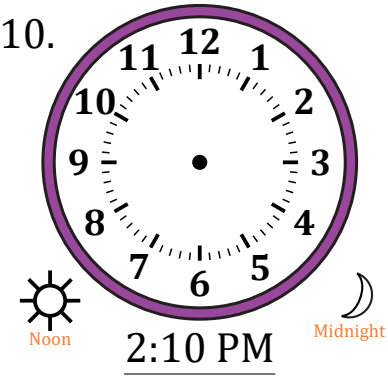

2:10 PM

11. 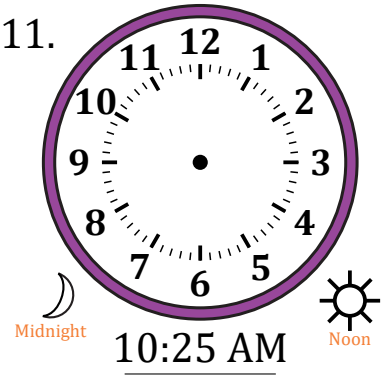

10:25 AM

12. 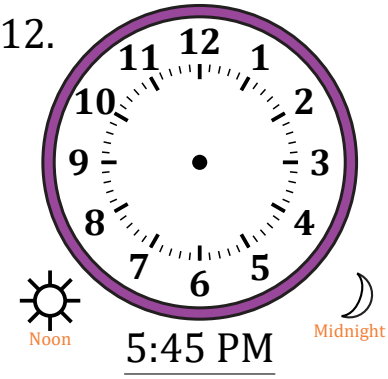

5:45 PM

Sketching Time on Analog Clocks (D) Answers

Name: _____ Date: _____

Sketch each time on the clock face above it.

1. 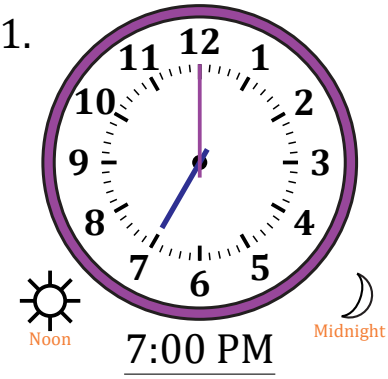

7:00 PM

2. 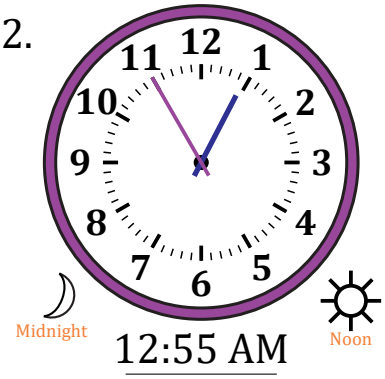

12:55 AM

3. 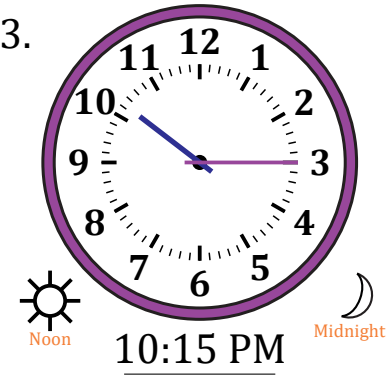

10:15 PM

4. 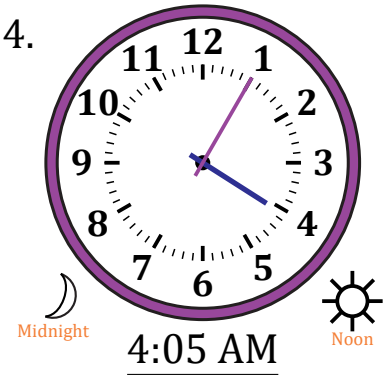

4:05 AM

5. 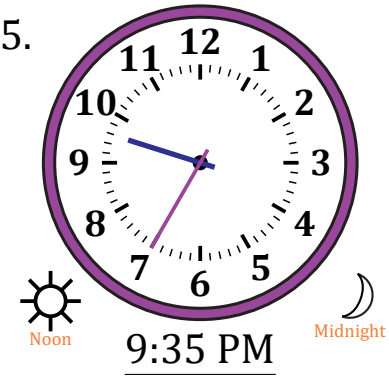

9:35 PM

6. 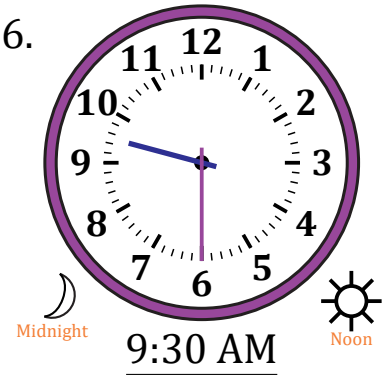

9:30 AM

7. 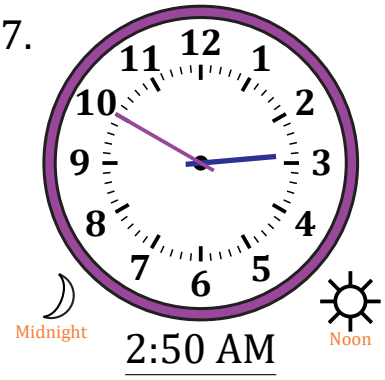

2:50 AM

8. 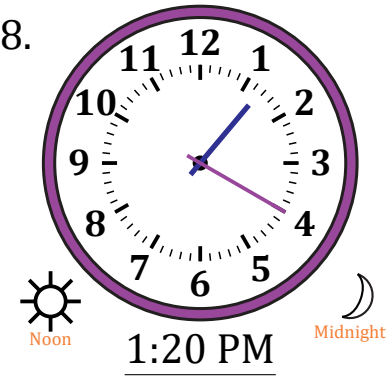

1:20 PM

9. 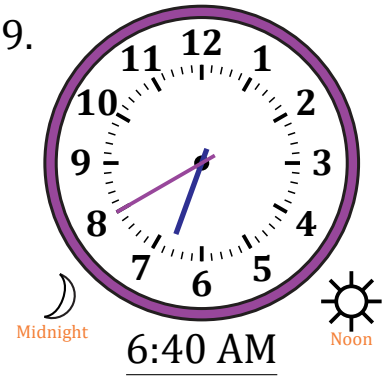

6:40 AM

10. 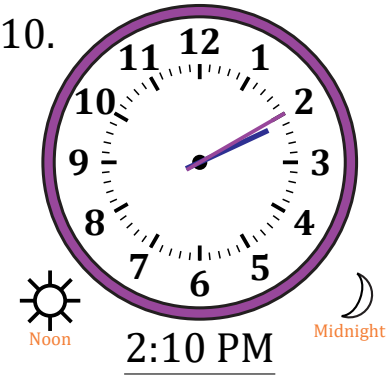

2:10 PM

11. 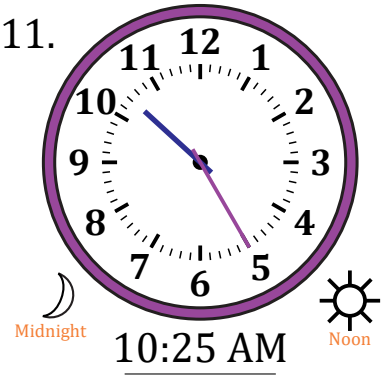

10:25 AM

12. 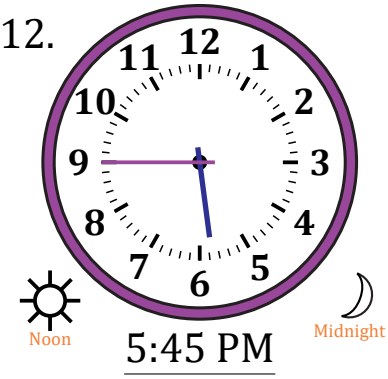

5:45 PM