



Sketching Time on Analog Clocks (A)


Name: _____


Date: _____


Sketch each time on the clock face above it.


1. 
Noon Midnight
1:30 PM


2. 
Midnight Noon
10:35 AM


3. 
Midnight Noon
2:25 AM


4. 
Noon Midnight
3:00 PM

5. 
Midnight Noon
5:50 AM


6. 
Noon Midnight
8:20 PM


7. 
Noon Midnight
5:40 PM

8. 
Noon Midnight
11:05 PM

9. 
Midnight Noon
8:15 AM

10. 
Noon Midnight
7:55 PM

11. 
Midnight Noon
6:10 AM

12. 
Midnight Noon
1:45 AM