Sketching Time on Analog Clocks (A)

Name: _____ Date: _____

Sketch each time on the clock face above it.

1.

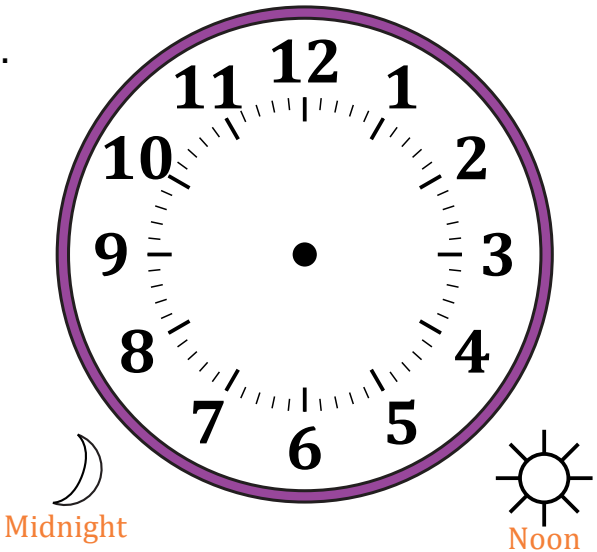

12:47 AM

2.

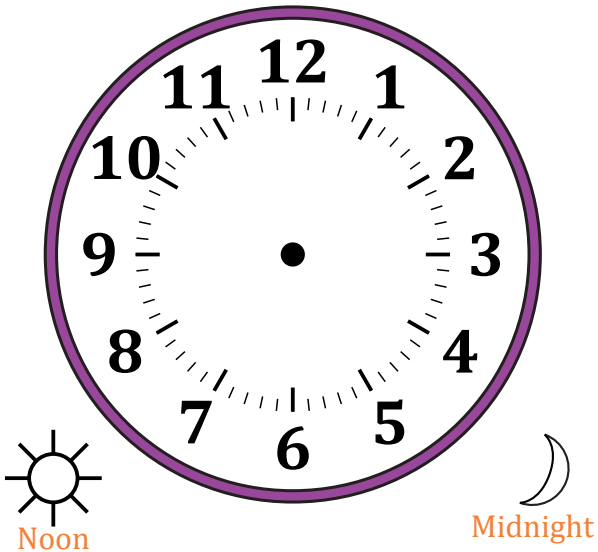

8:31 PM

3.

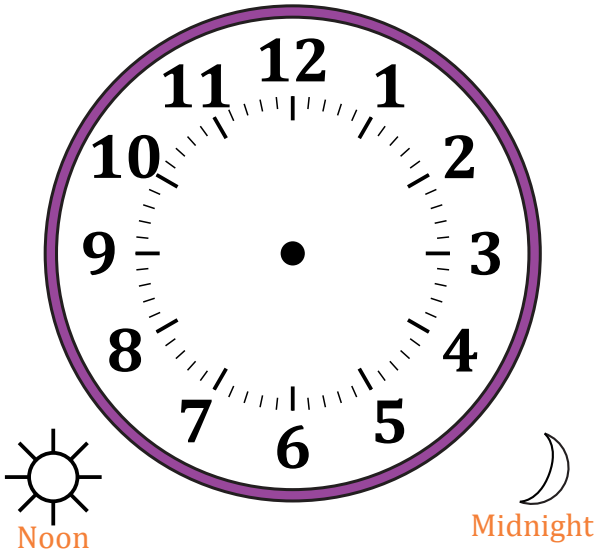

3:18 PM

4.

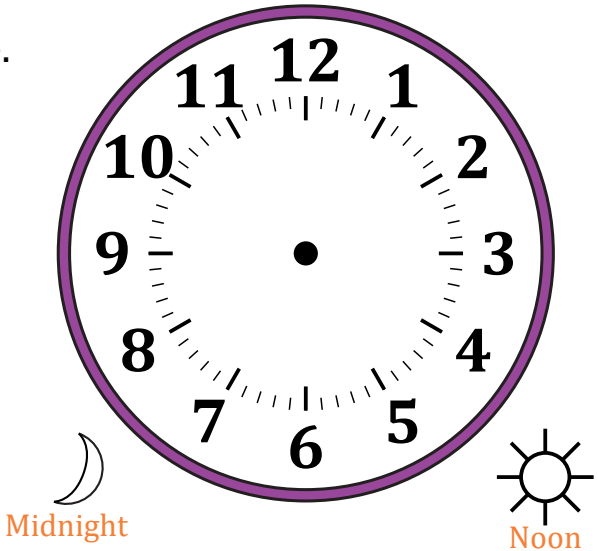

8:25 AM

Sketching Time on Analog Clocks (A) Answers

Name: _____ Date: _____

Sketch each time on the clock face above it.

1.

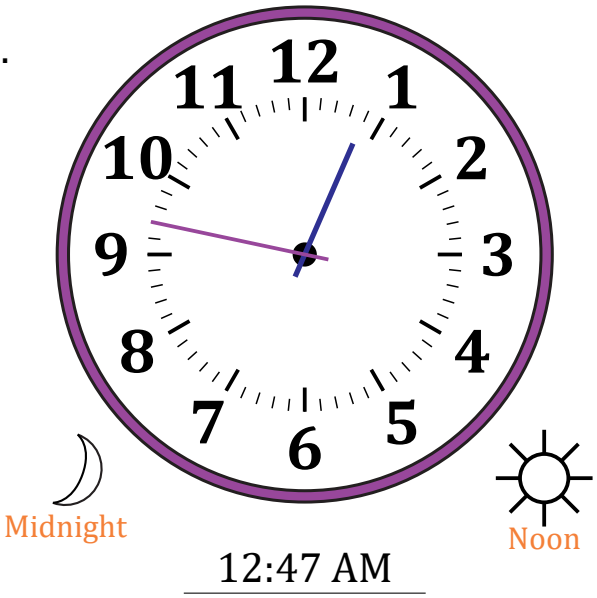

12:47 AM

2.

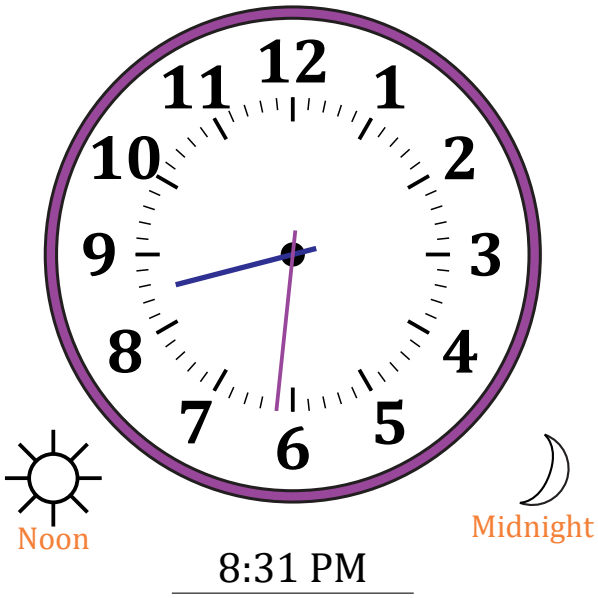

8:31 PM

3.

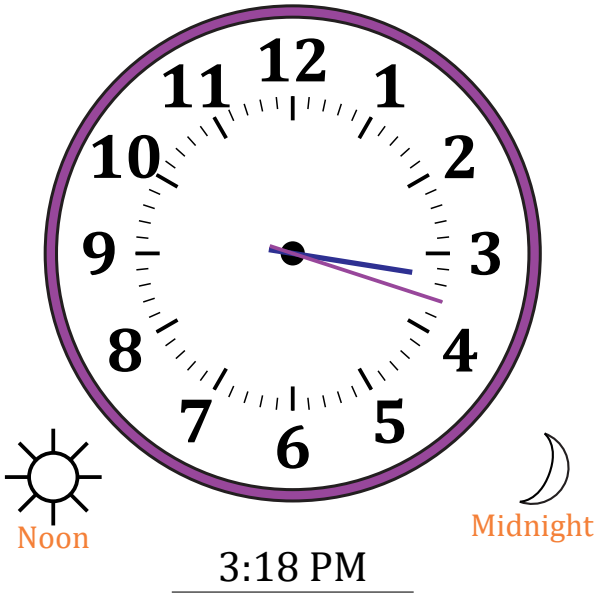

3:18 PM

4.

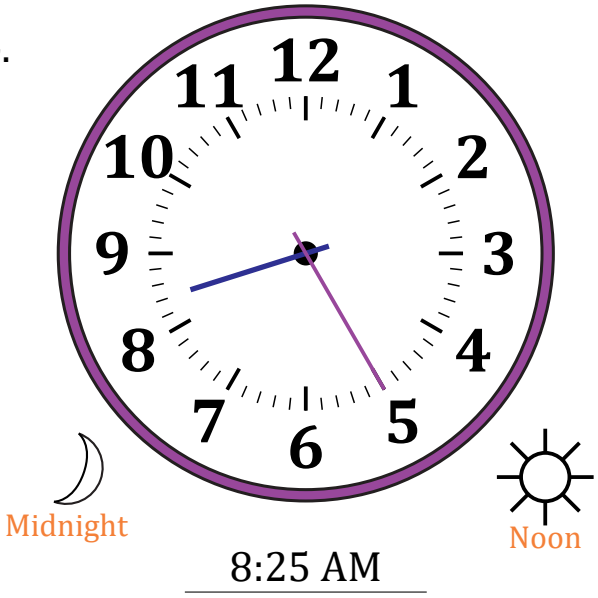

8:25 AM