Sketching Time on Analog Clocks (A)

Name: _____ Date: _____

Sketch each time on the clock face above it.

1. 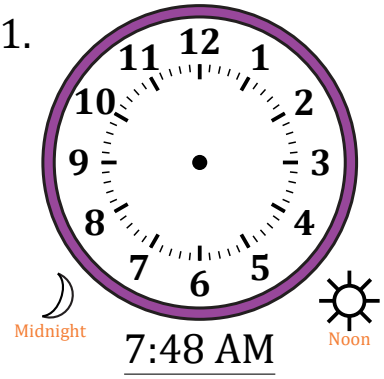

7:48 AM

2. 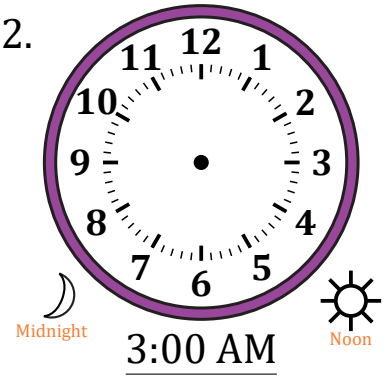

3:00 AM

3. 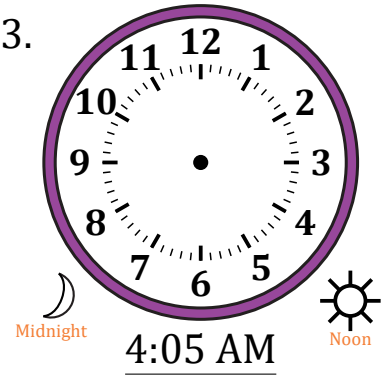

4:05 AM

4. 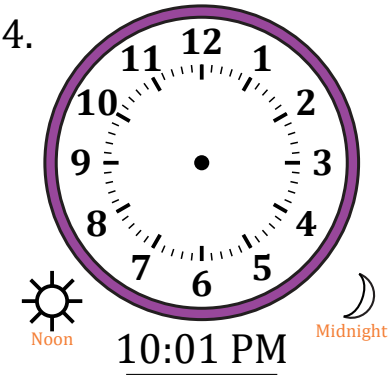

10:01 PM

5. 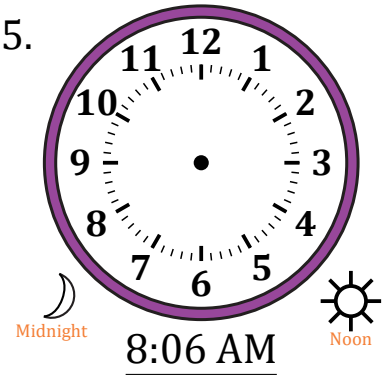

8:06 AM

6. 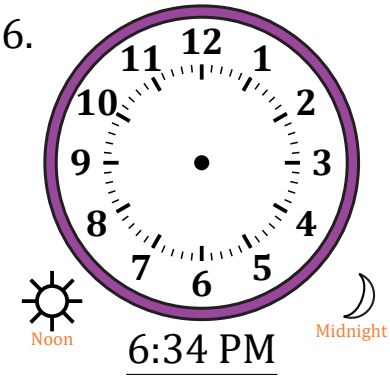

6:34 PM

7. 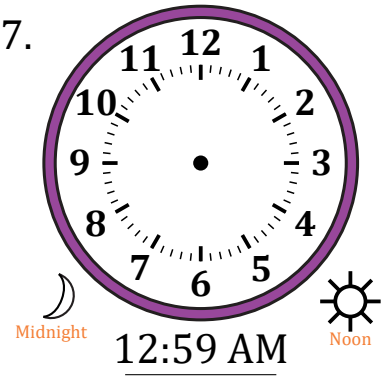

12:59 AM

8. 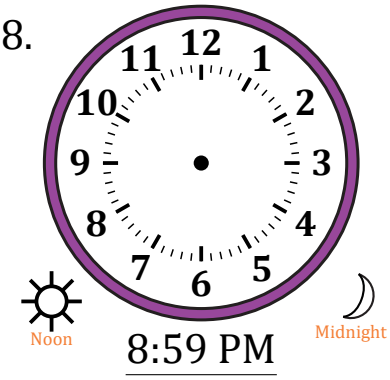

8:59 PM

9. 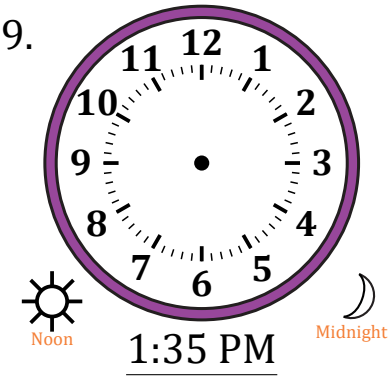

1:35 PM

10. 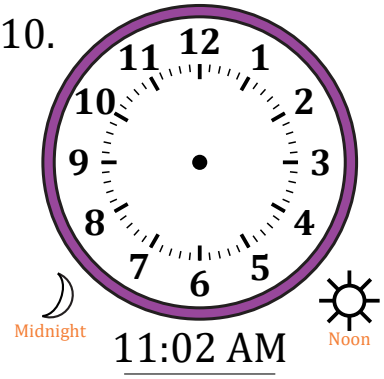

11:02 AM

11. 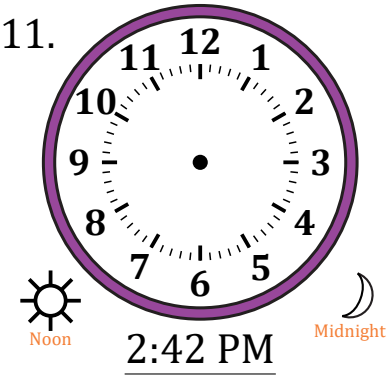

2:42 PM

12. 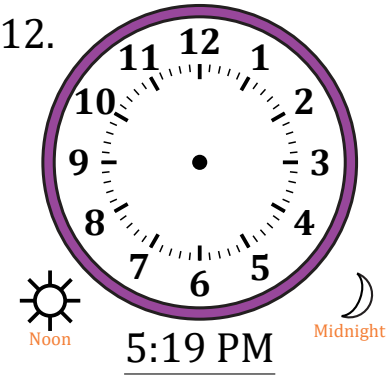

5:19 PM

Sketching Time on Analog Clocks (A) Answers

Name: _____ Date: _____

Sketch each time on the clock face above it.

1. 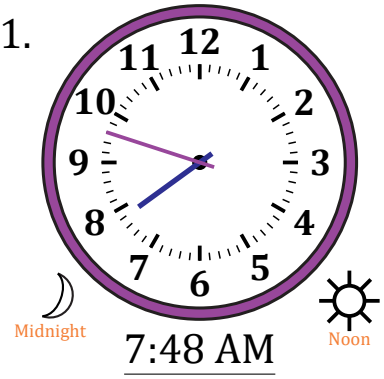

7:48 AM

2. 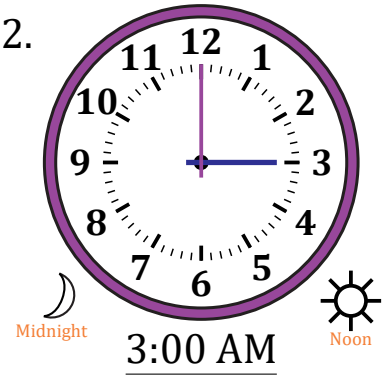

3:00 AM

3. 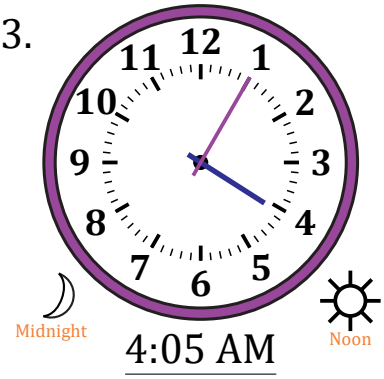

4:05 AM

4. 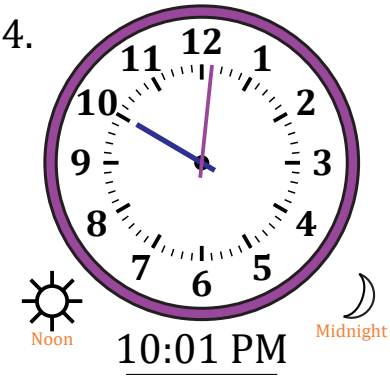

10:01 PM

5. 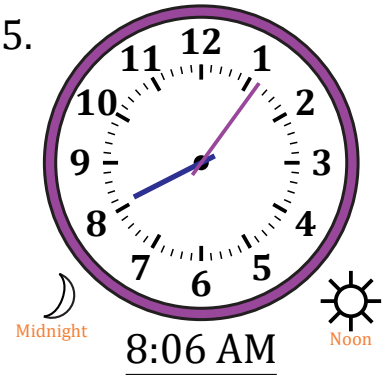

8:06 AM

6. 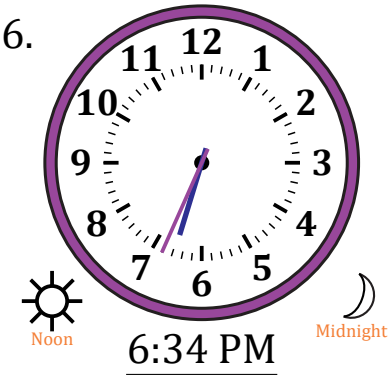

6:34 PM

7. 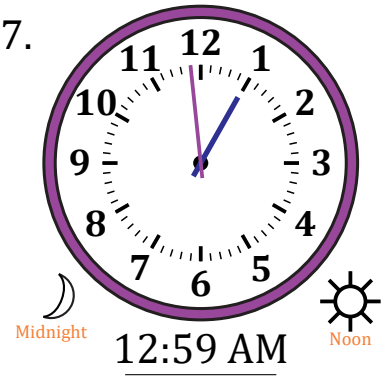

12:59 AM

8. 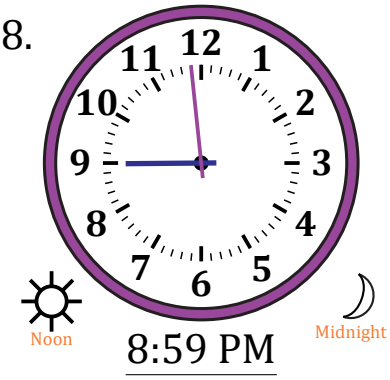

8:59 PM

9. 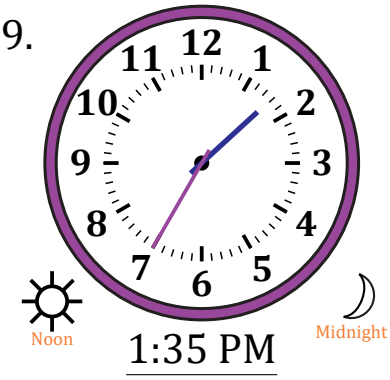

1:35 PM

10. 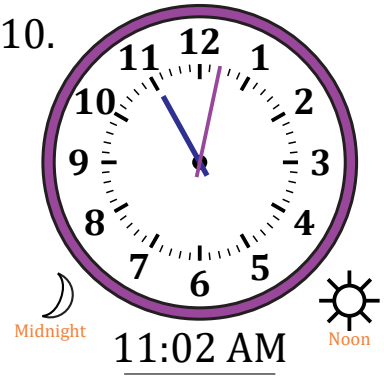

11:02 AM

11. 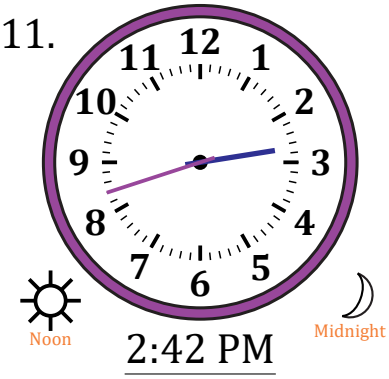

2:42 PM

12. 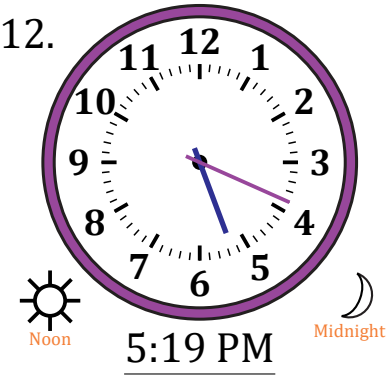

5:19 PM

Sketching Time on Analog Clocks (B)

Name: _____ Date: _____

Sketch each time on the clock face above it.

1. 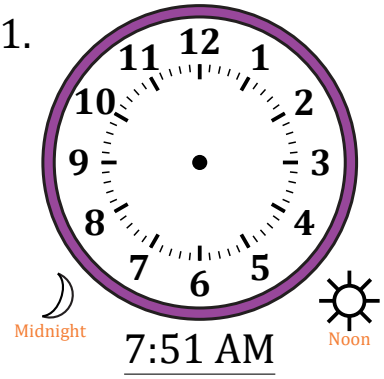

7:51 AM

2. 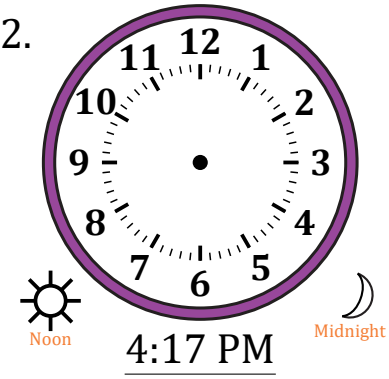

4:17 PM

3. 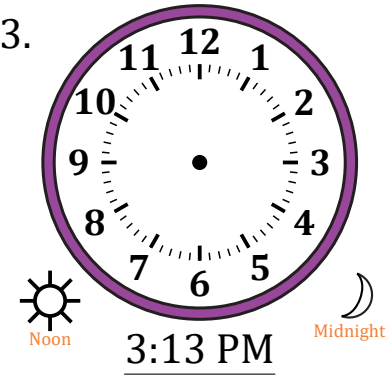

3:13 PM

4. 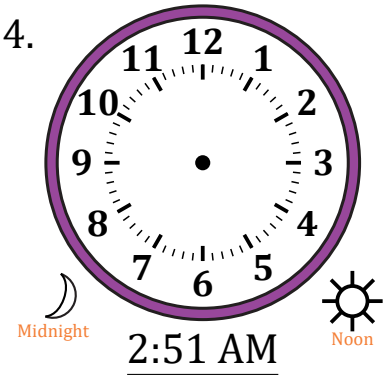

2:51 AM

5. 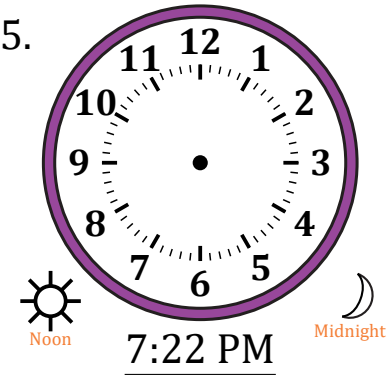

7:22 PM

6. 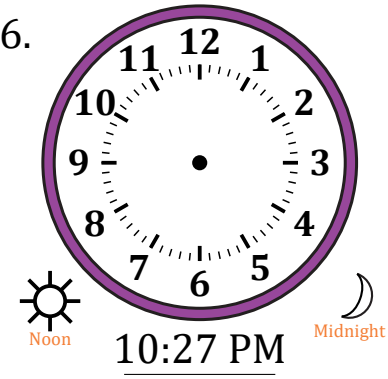

10:27 PM

7. 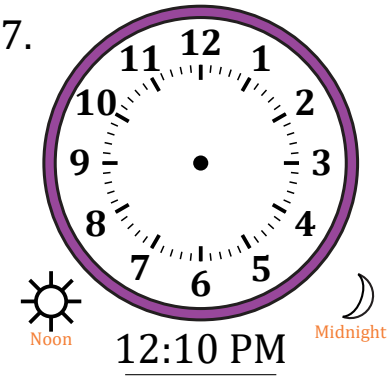

12:10 PM

8. 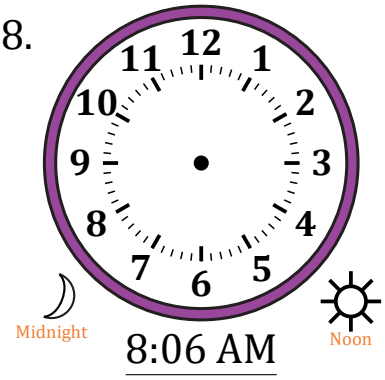

8:06 AM

9. 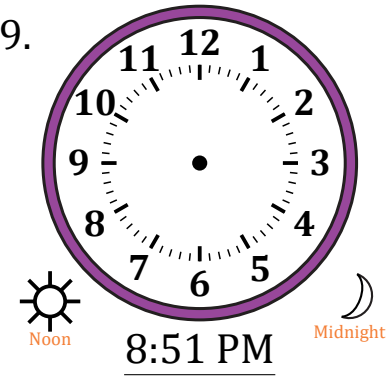

8:51 PM

10. 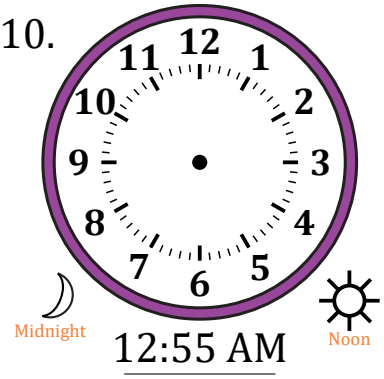

12:55 AM

11. 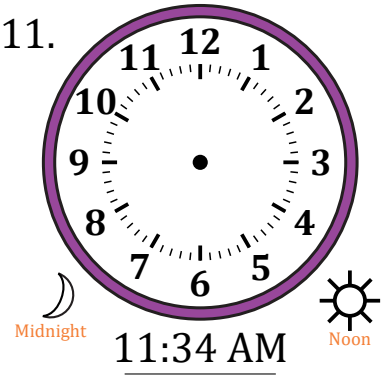

11:34 AM

12. 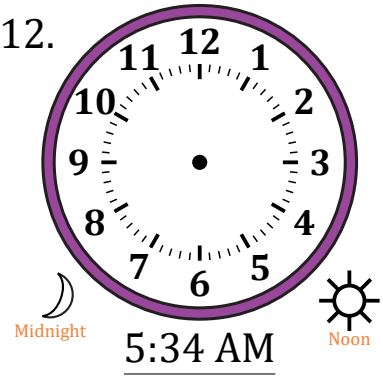

5:34 AM

Sketching Time on Analog Clocks (B) Answers

Name: _____ Date: _____

Sketch each time on the clock face above it.

1. 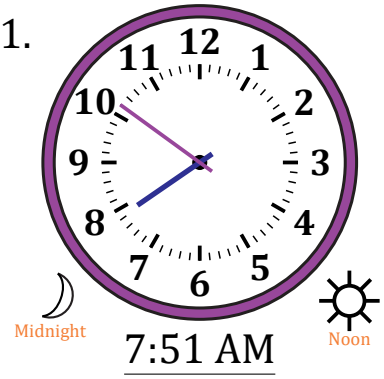

7:51 AM

2. 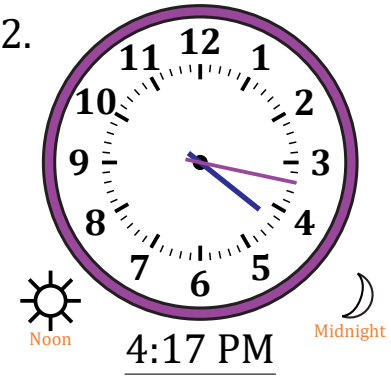

4:17 PM

3. 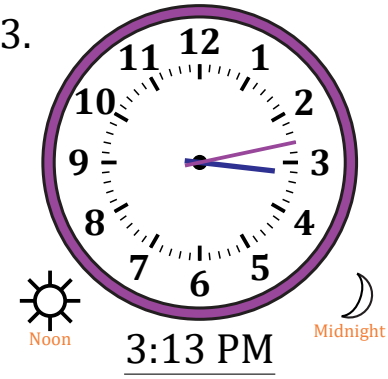

3:13 PM

4. 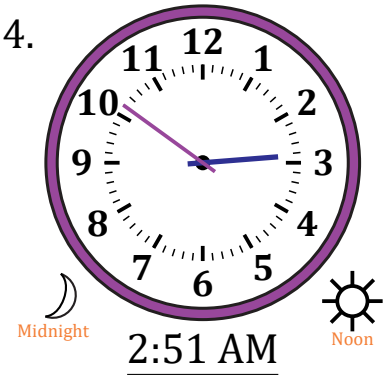

2:51 AM

5. 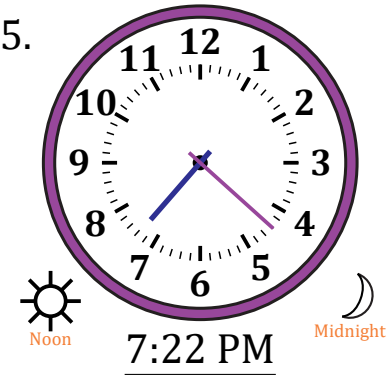

7:22 PM

6. 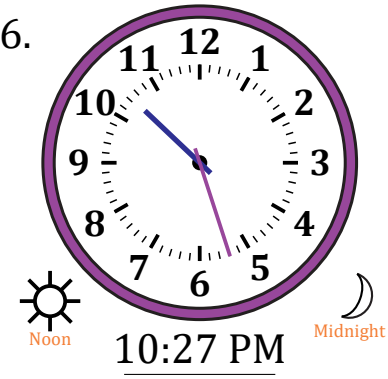

10:27 PM

7. 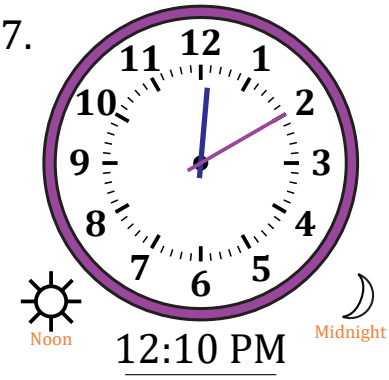

12:10 PM

8. 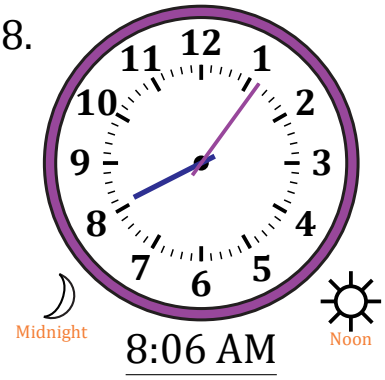

8:06 AM

9. 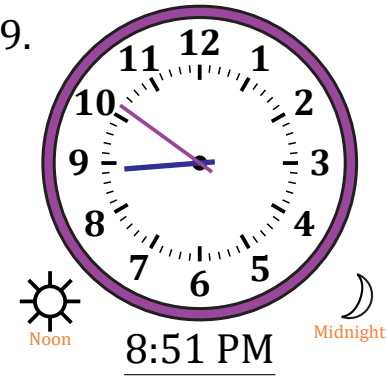

8:51 PM

10. 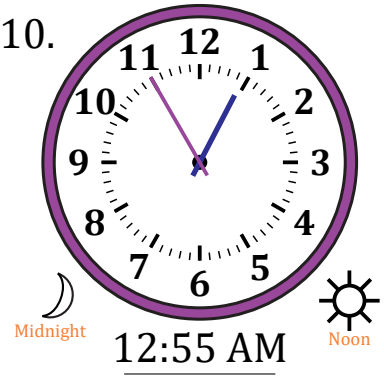

12:55 AM

11. 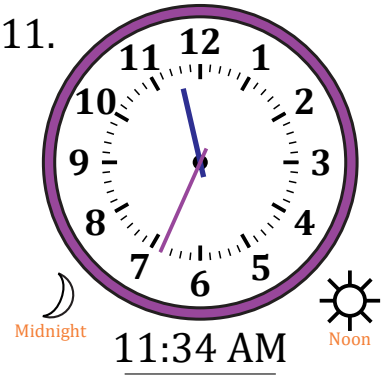

11:34 AM

12. 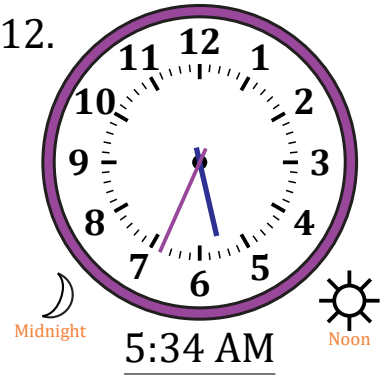

5:34 AM

Sketching Time on Analog Clocks (C)

Name: _____ Date: _____

Sketch each time on the clock face above it.

1. 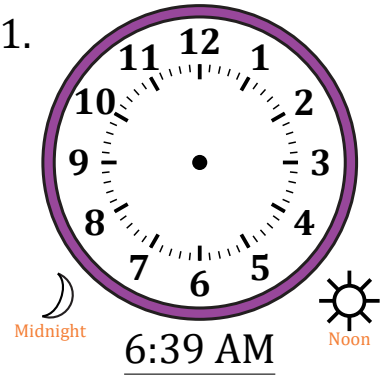

6:39 AM

2. 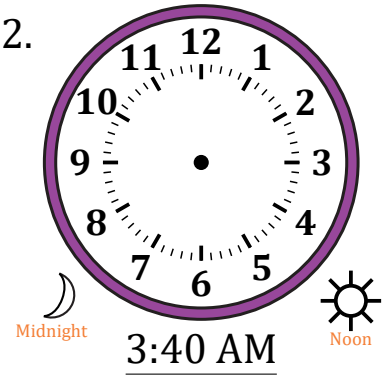

3:40 AM

3. 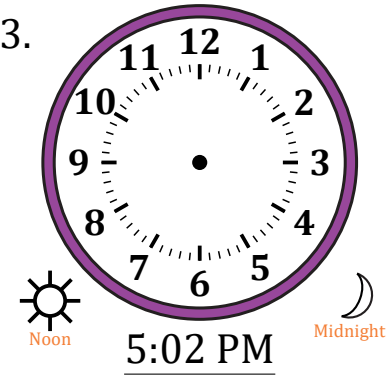

5:02 PM

4. 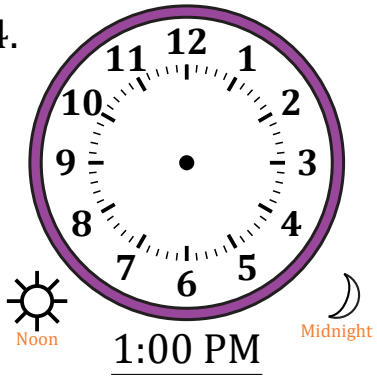

1:00 PM

5. 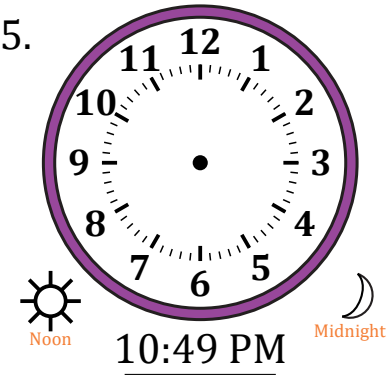

10:49 PM

6. 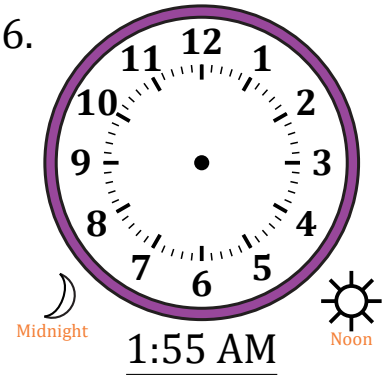

1:55 AM

7. 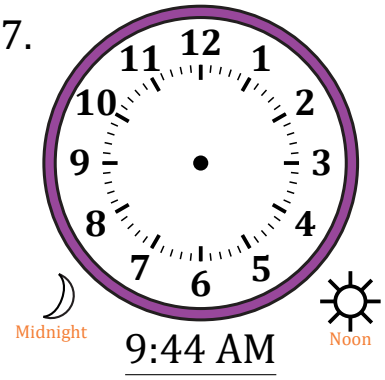

9:44 AM

8. 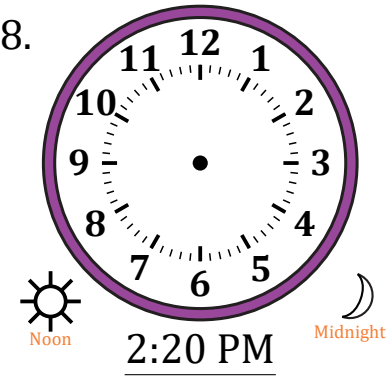

2:20 PM

9. 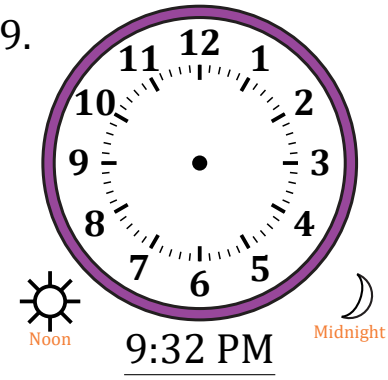

9:32 PM

10. 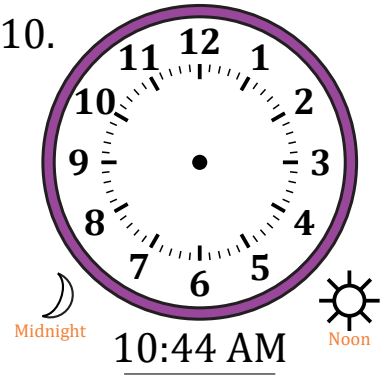

10:44 AM

11. 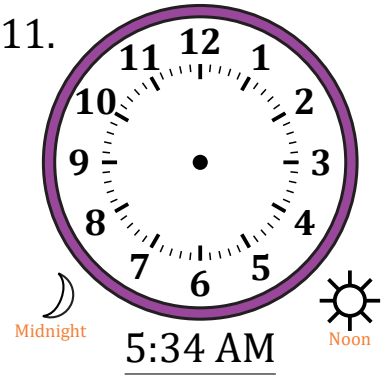

5:34 AM

12. 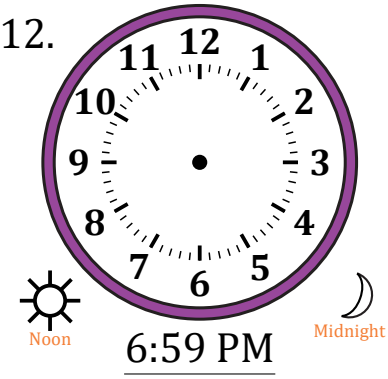

6:59 PM

Sketching Time on Analog Clocks (C) Answers

Name: _____ Date: _____

Sketch each time on the clock face above it.

1. 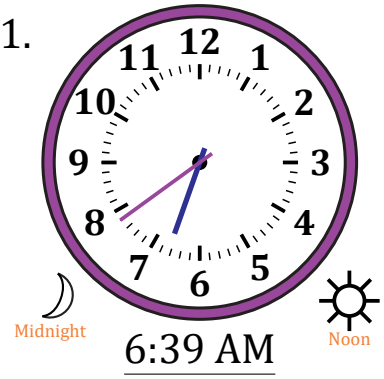

6:39 AM

2. 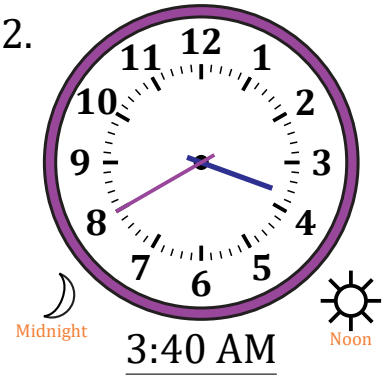

3:40 AM

3. 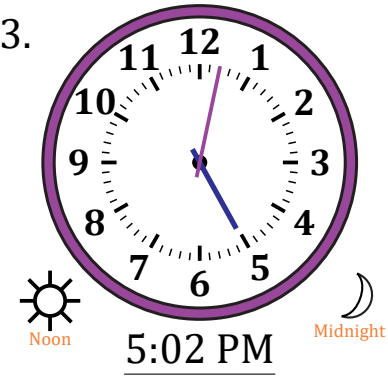

5:02 PM

4. 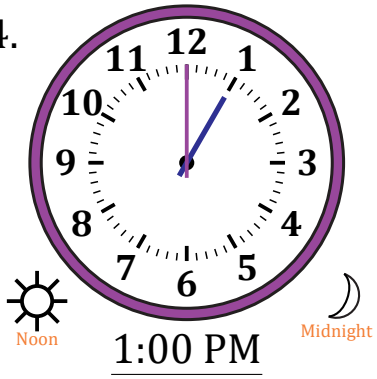

1:00 PM

5. 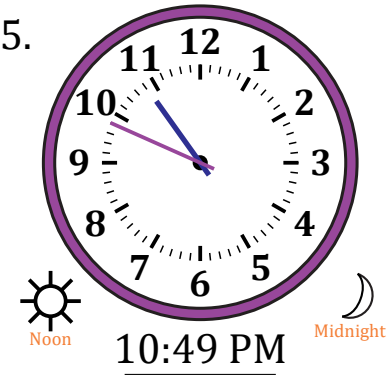

10:49 PM

6. 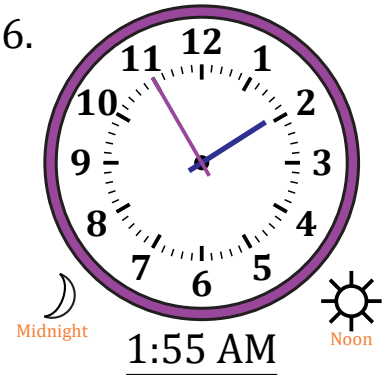

1:55 AM

7. 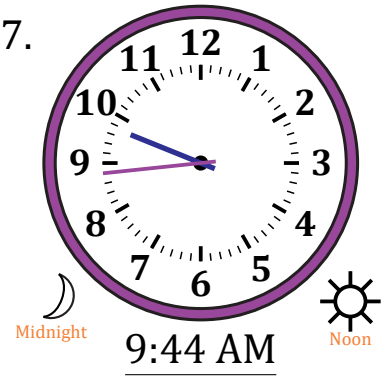

9:44 AM

8. 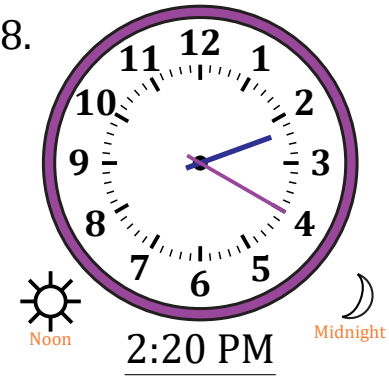

2:20 PM

9. 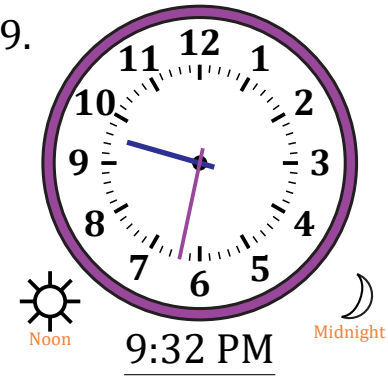

9:32 PM

10. 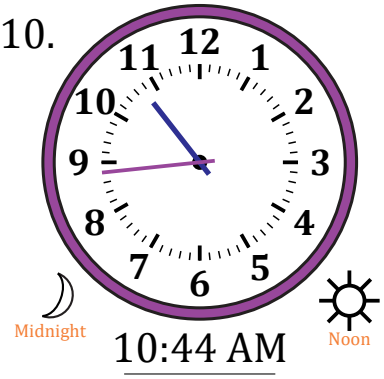

10:44 AM

11. 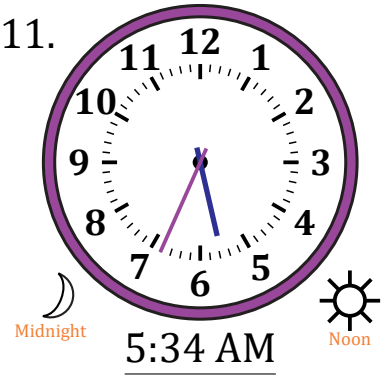

5:34 AM

12. 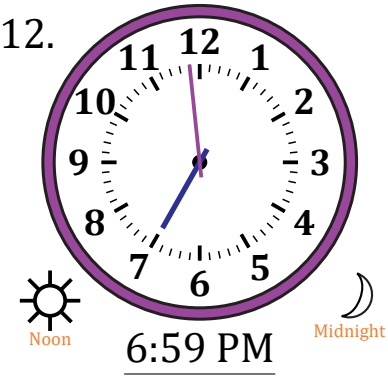

6:59 PM

Sketching Time on Analog Clocks (D)

Name: _____ Date: _____

Sketch each time on the clock face above it.

1. 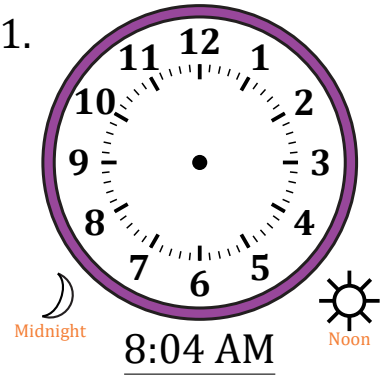

8:04 AM

2. 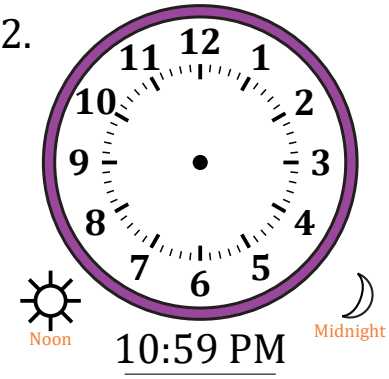

10:59 PM

3. 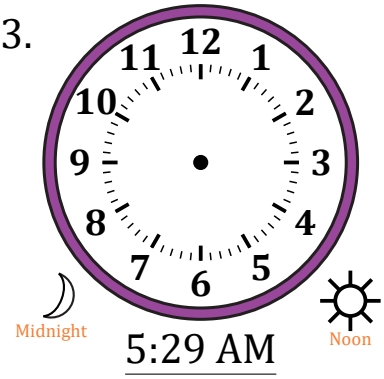

5:29 AM

4. 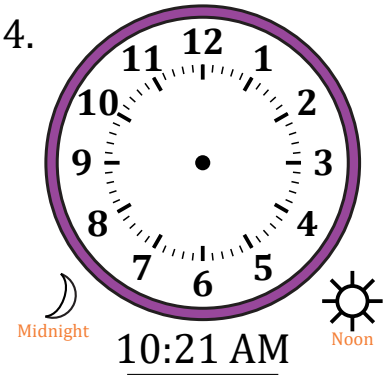

10:21 AM

5. 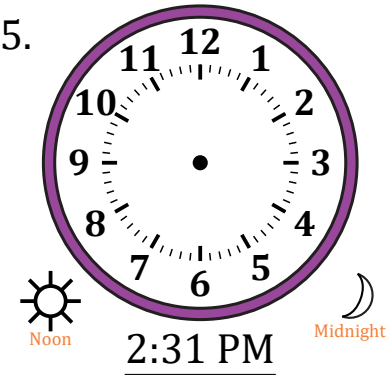

2:31 PM

6. 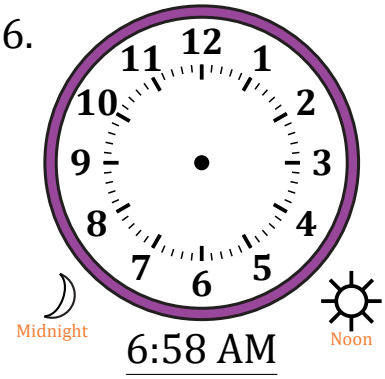

6:58 AM

7. 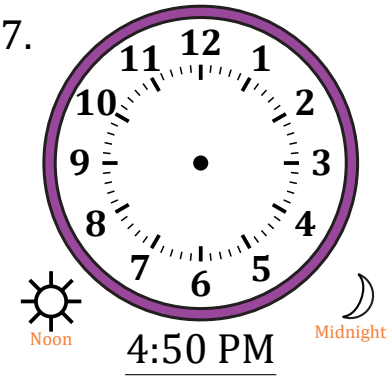

4:50 PM

8. 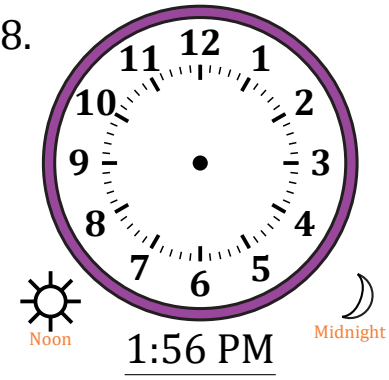

1:56 PM

9. 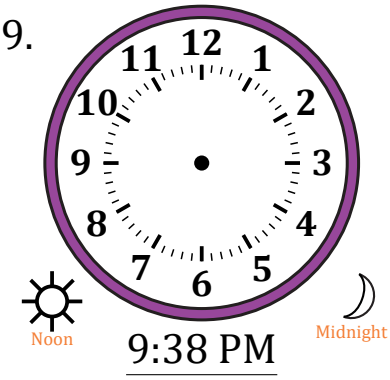

9:38 PM

10. 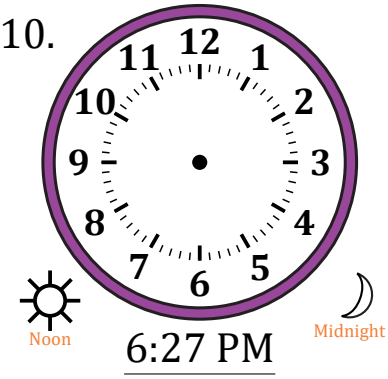

6:27 PM

11. 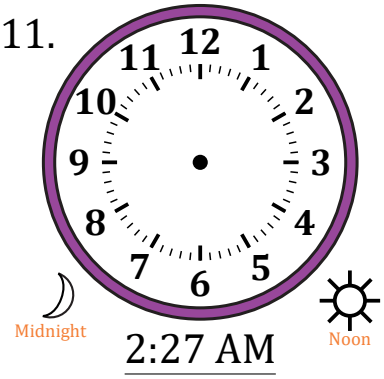

2:27 AM

12. 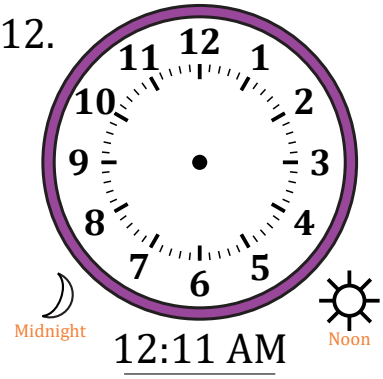

12:11 AM

Sketching Time on Analog Clocks (D) Answers

Name: _____ Date: _____

Sketch each time on the clock face above it.

1. 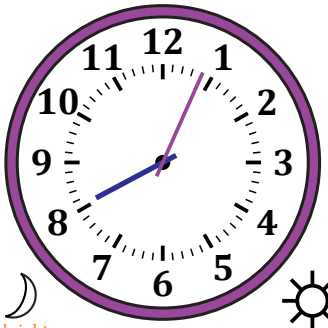

8:04 AM

2. 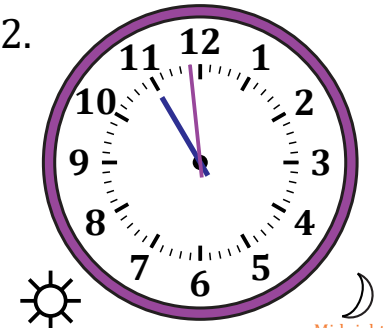

10:59 PM

3. 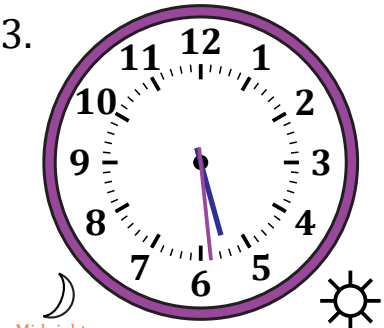

5:29 AM

4. 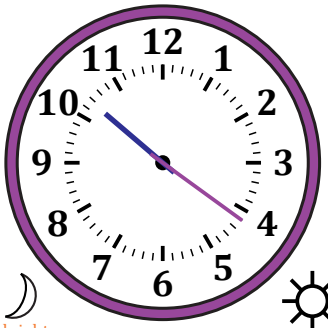

10:21 AM

5. 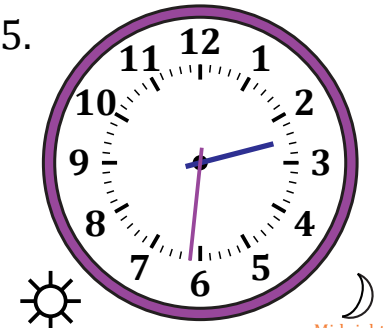

2:31 PM

6. 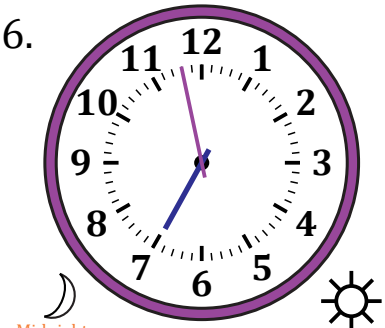

6:58 AM

7. 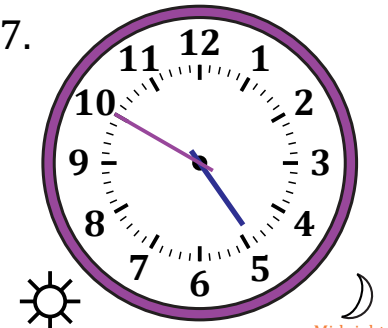

4:50 PM

8. 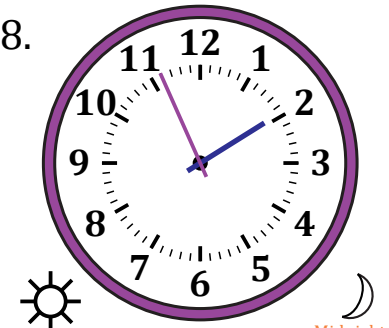

1:56 PM

9. 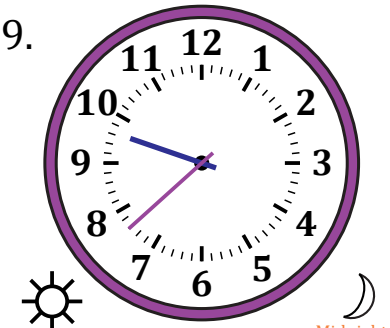

9:38 PM

10. 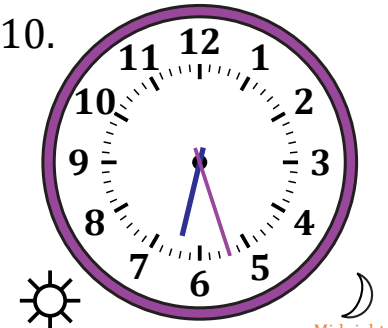

6:27 PM

11. 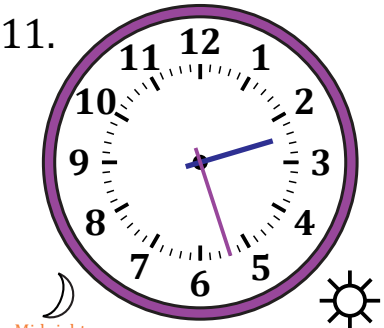

2:27 AM

12. 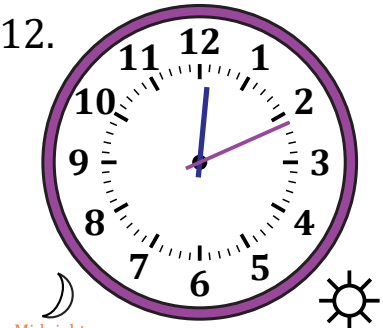

12:11 AM

Sketching Time on Analog Clocks (E)

Name: _____ Date: _____

Sketch each time on the clock face above it.

1. 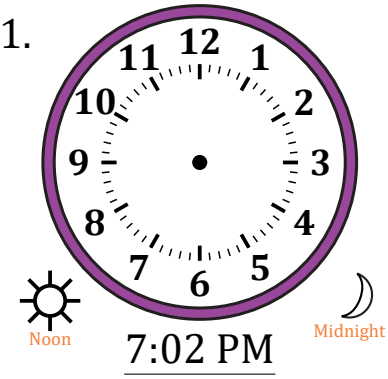

7:02 PM

2. 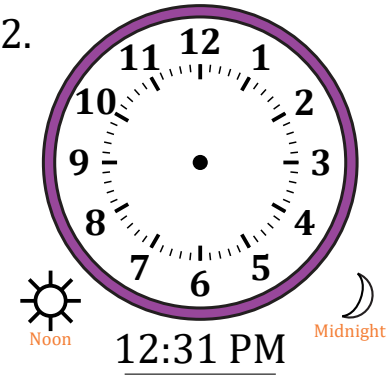

12:31 PM

3. 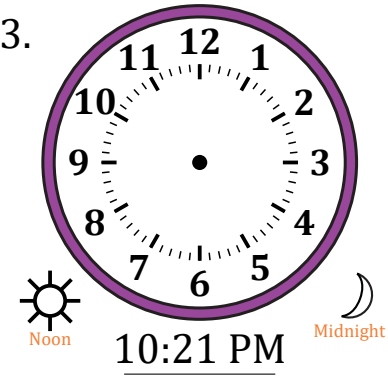

10:21 PM

4. 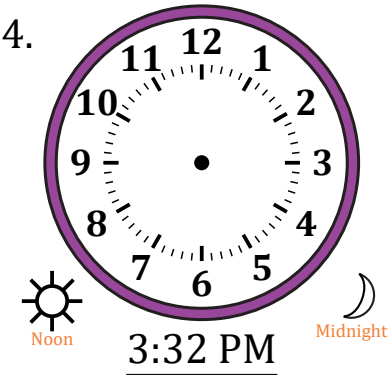

3:32 PM

5. 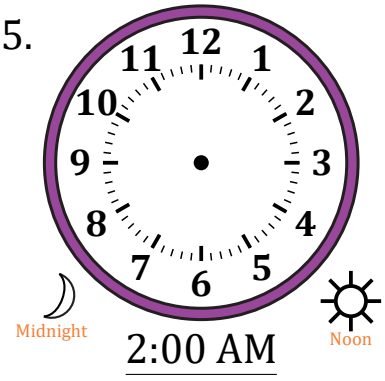

2:00 AM

6. 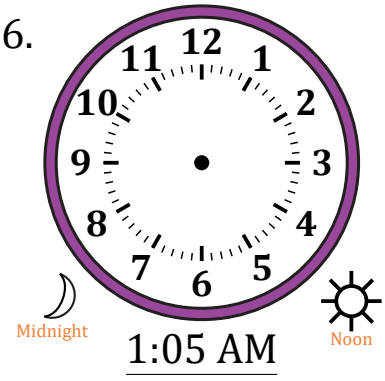

1:05 AM

7. 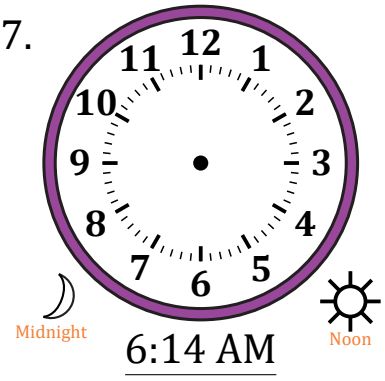

6:14 AM

8. 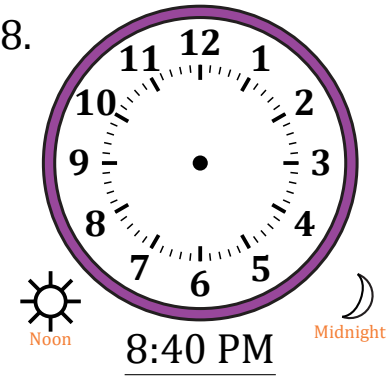

8:40 PM

9. 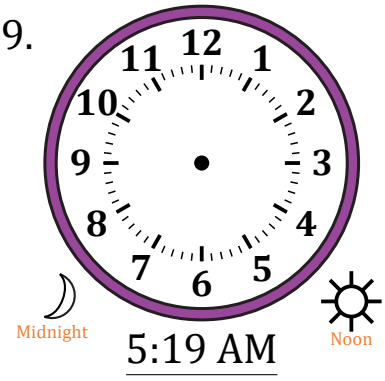

5:19 AM

10. 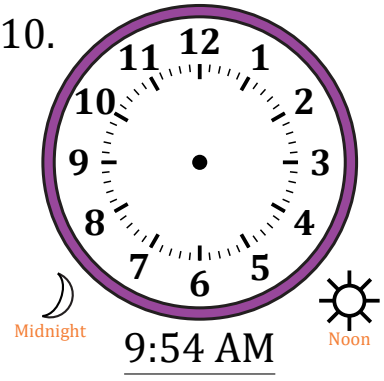

9:54 AM

11. 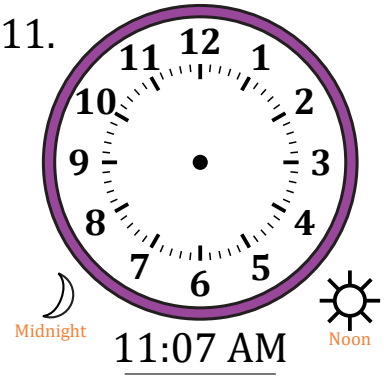

11:07 AM

12. 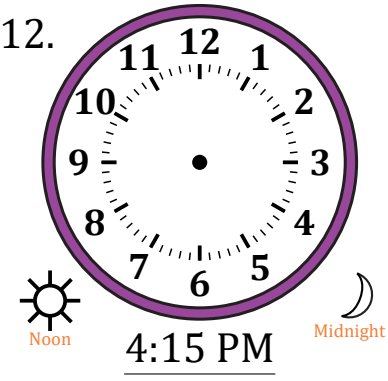

4:15 PM

Sketching Time on Analog Clocks (E) Answers

Name: _____ Date: _____

Sketch each time on the clock face above it.

1. 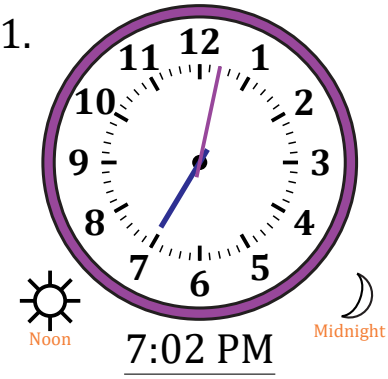

7:02 PM

2. 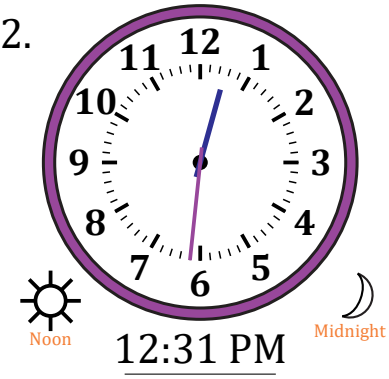

12:31 PM

3. 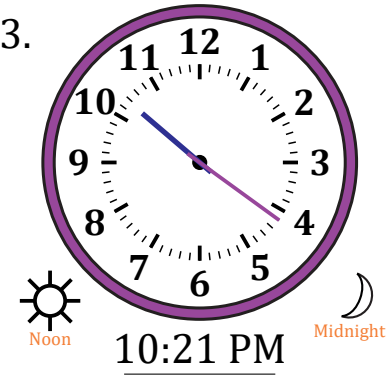

10:21 PM

4. 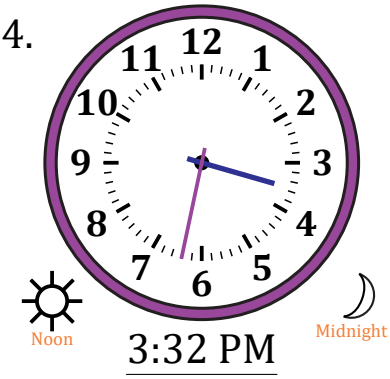

3:32 PM

5. 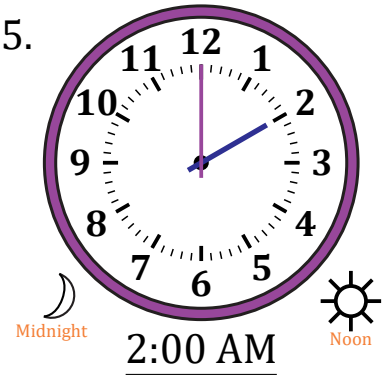

2:00 AM

6. 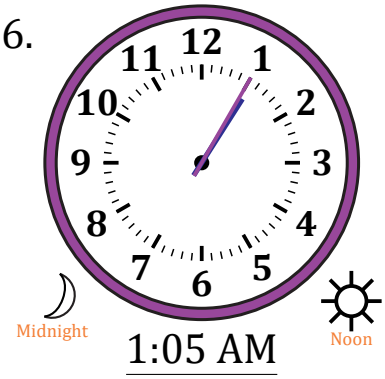

1:05 AM

7. 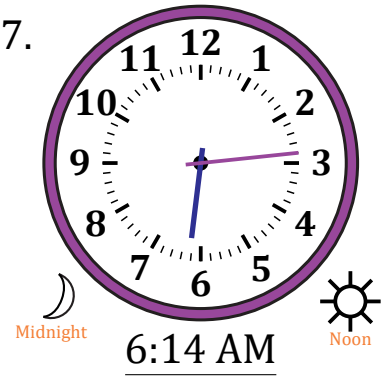

6:14 AM

8. 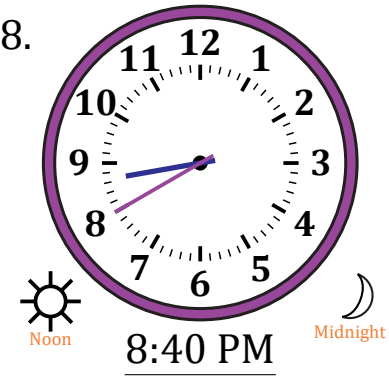

8:40 PM

9. 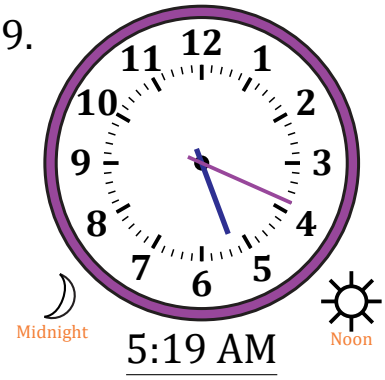

5:19 AM

10. 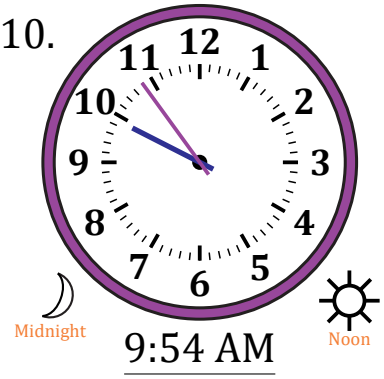

9:54 AM

11. 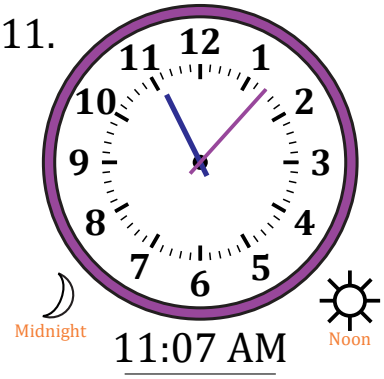

11:07 AM

12. 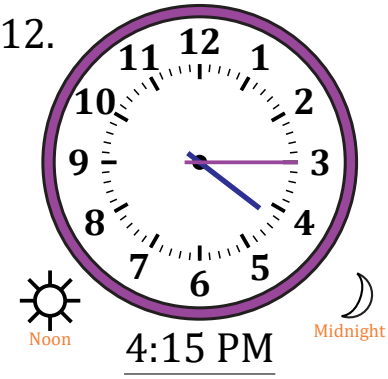

4:15 PM

Sketching Time on Analog Clocks (F)

Name: _____ Date: _____

Sketch each time on the clock face above it.

1. 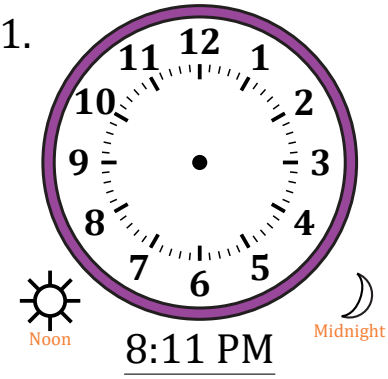

8:11 PM

2. 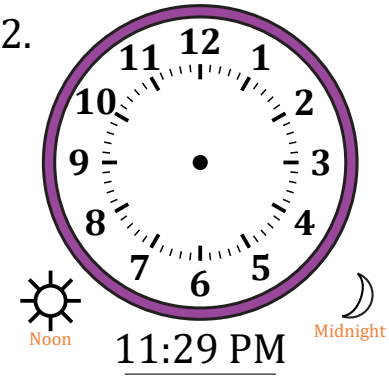

11:29 PM

3. 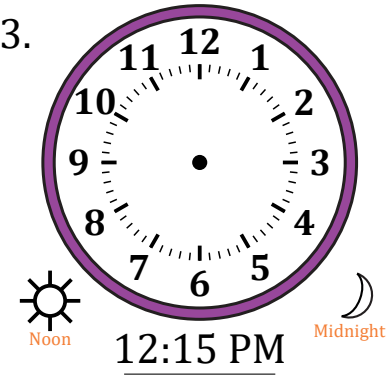

12:15 PM

4. 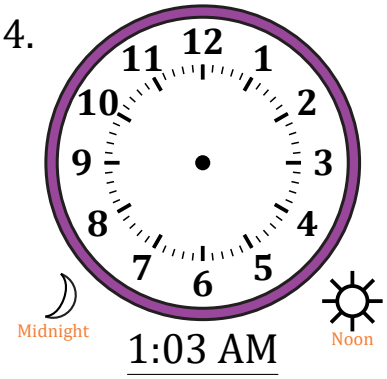

1:03 AM

5. 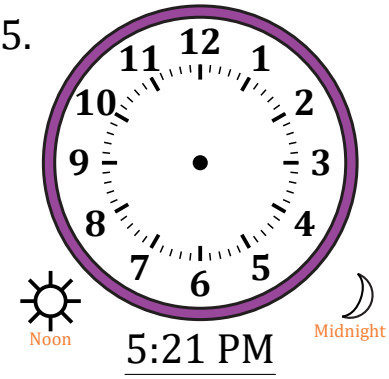

5:21 PM

6. 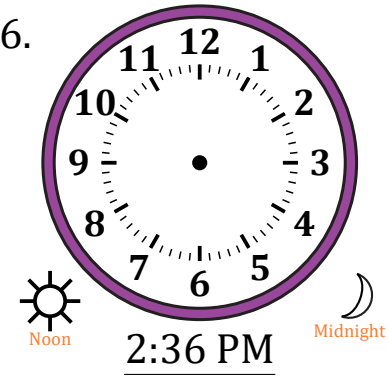

2:36 PM

7. 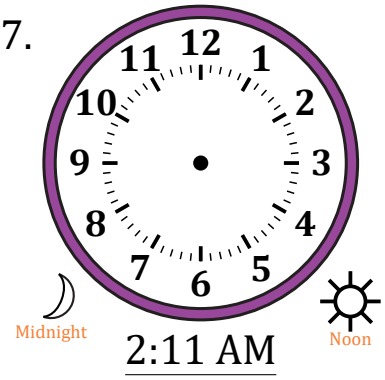

2:11 AM

8. 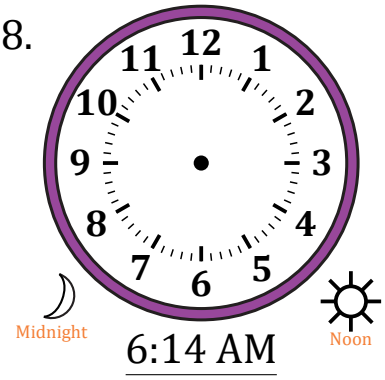

6:14 AM

9. 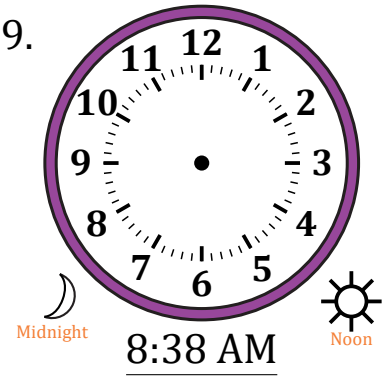

8:38 AM

10. 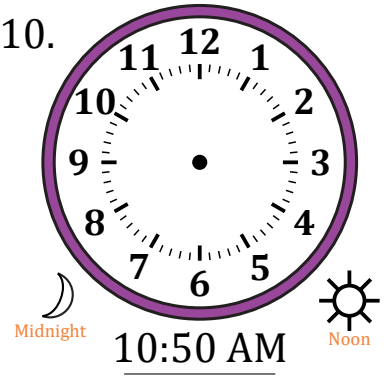

10:50 AM

11. 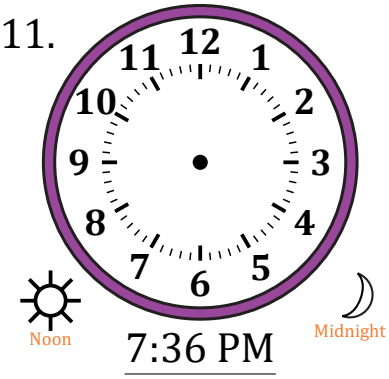

7:36 PM

12. 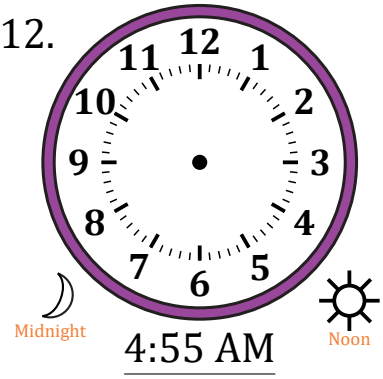

4:55 AM

Sketching Time on Analog Clocks (F) Answers

Name: _____ Date: _____

Sketch each time on the clock face above it.

1. 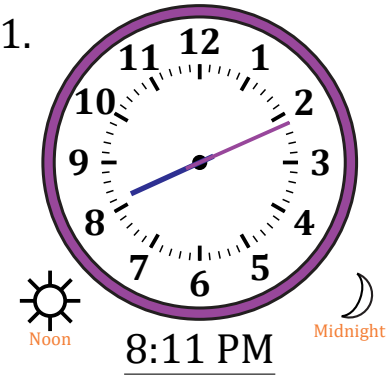

8:11 PM

2. 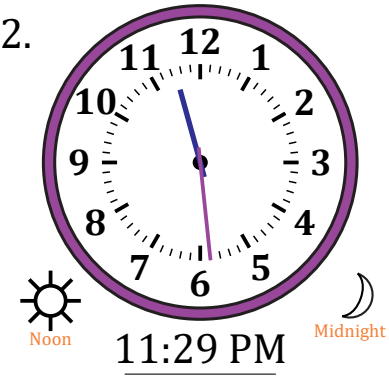

11:29 PM

3. 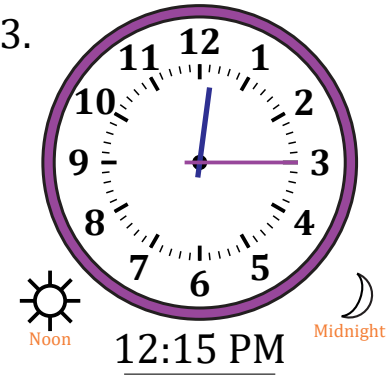

12:15 PM

4. 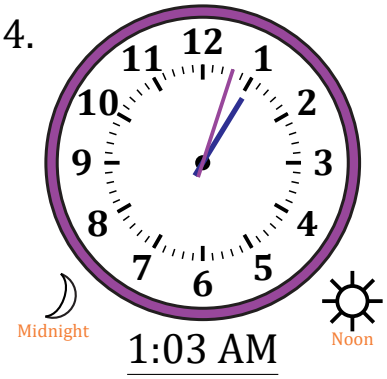

1:03 AM

5. 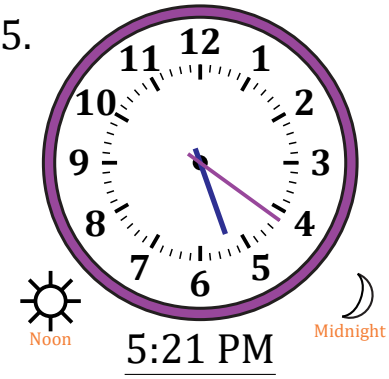

5:21 PM

6. 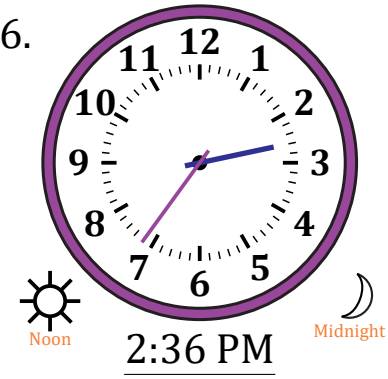

2:36 PM

7. 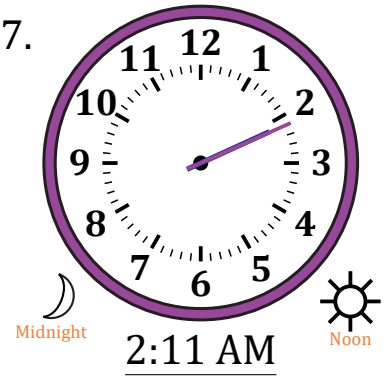

2:11 AM

8. 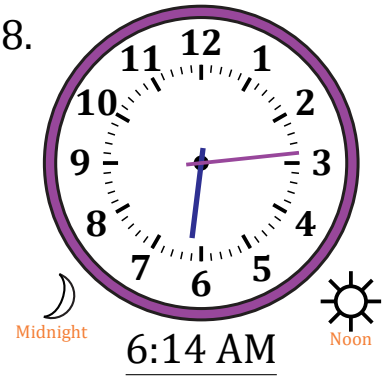

6:14 AM

9. 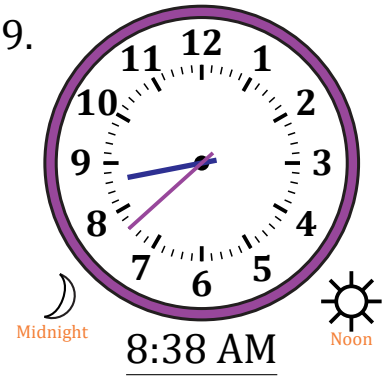

8:38 AM

10. 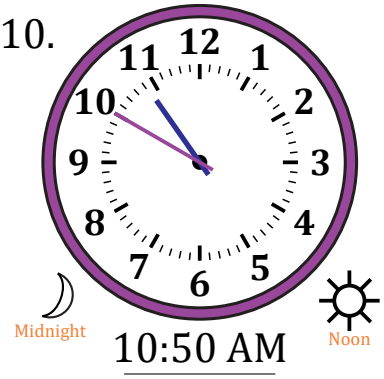

10:50 AM

11. 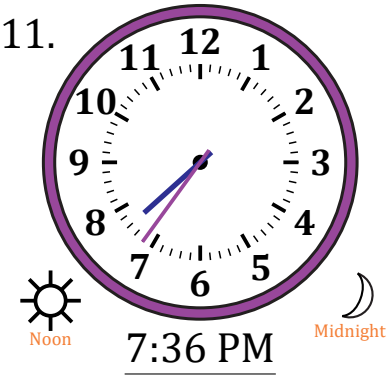

7:36 PM

12. 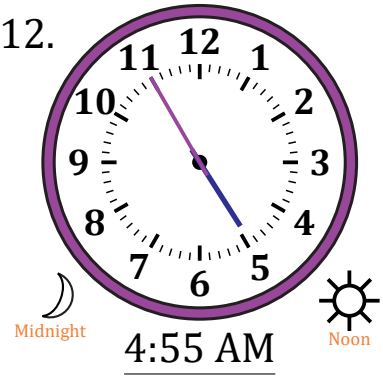

4:55 AM

Sketching Time on Analog Clocks (G)

Name: _____ Date: _____

Sketch each time on the clock face above it.

1. 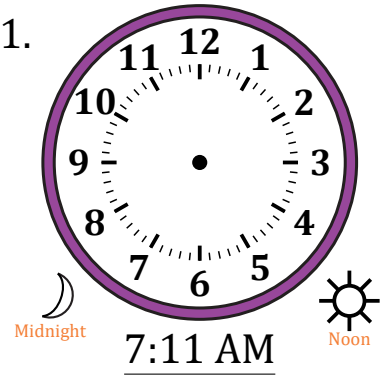

7:11 AM

2. 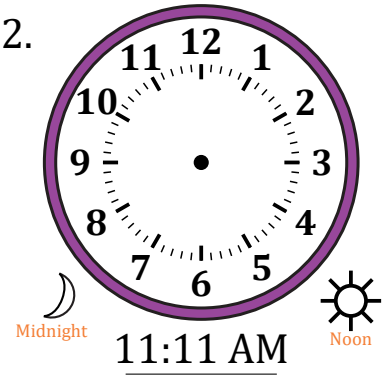

11:11 AM

3. 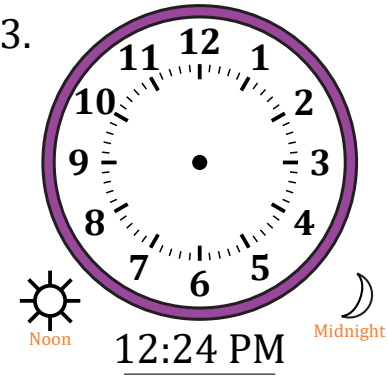

12:24 PM

4. 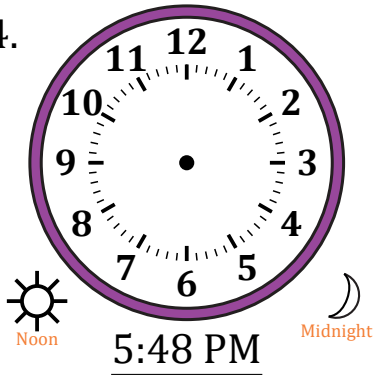

5:48 PM

5. 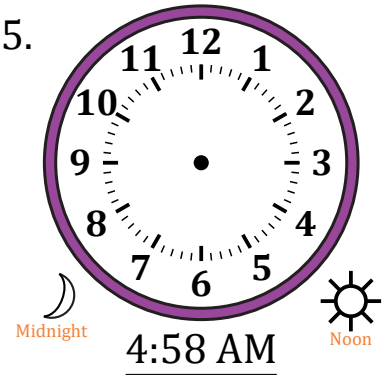

4:58 AM

6. 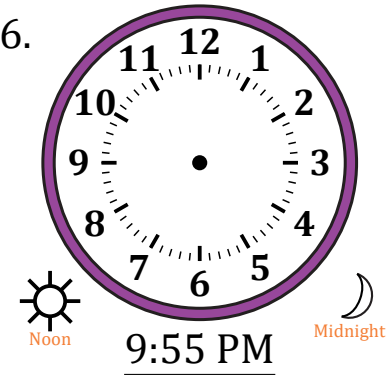

9:55 PM

7. 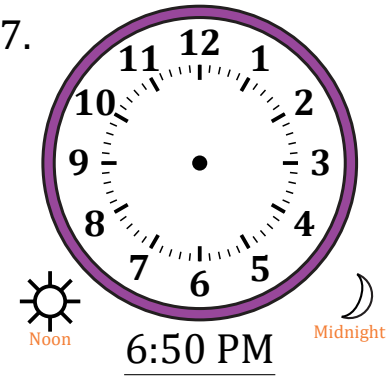

6:50 PM

8. 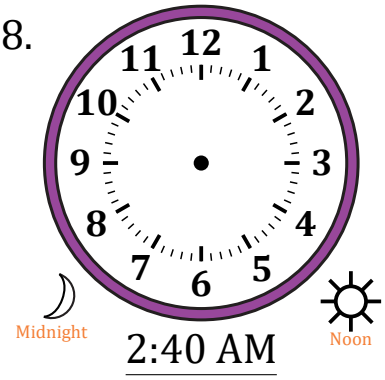

2:40 AM

9. 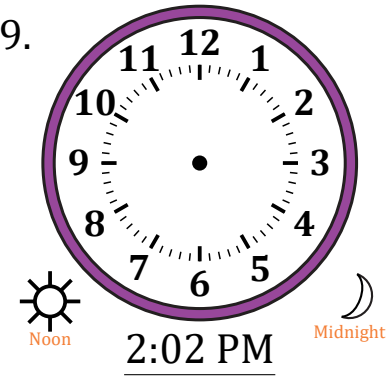

2:02 PM

10. 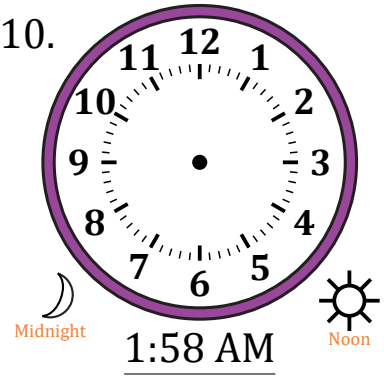

1:58 AM

11. 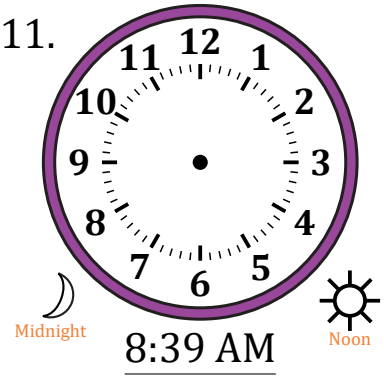

8:39 AM

12. 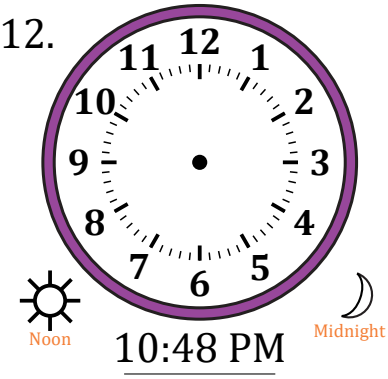

10:48 PM

Sketching Time on Analog Clocks (G) Answers

Name: _____ Date: _____

Sketch each time on the clock face above it.

1. 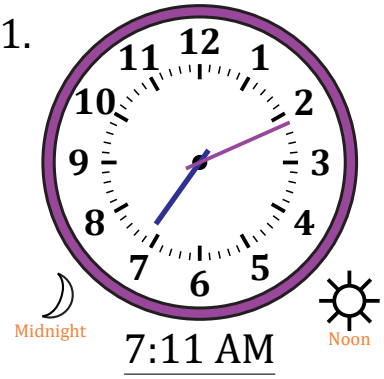

7:11 AM

2. 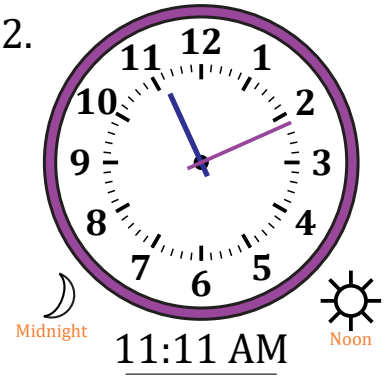

11:11 AM

3. 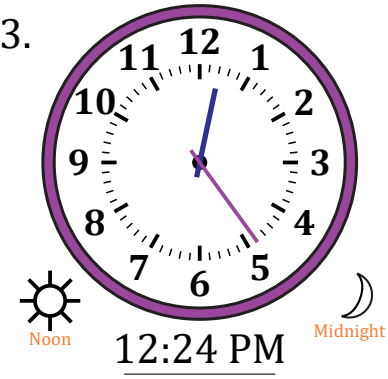

12:24 PM

4. 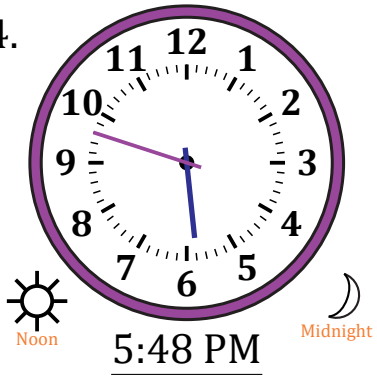

5:48 PM

5. 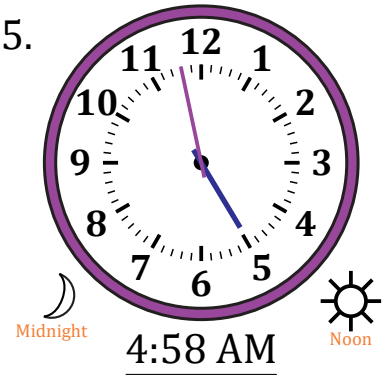

4:58 AM

6. 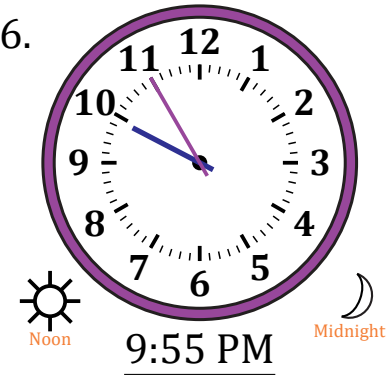

9:55 PM

7. 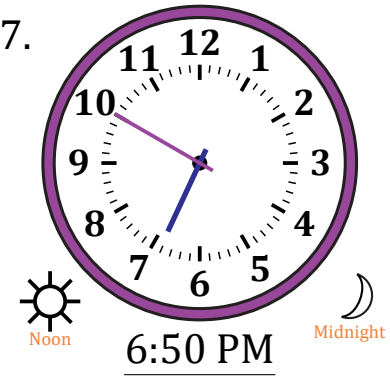

6:50 PM

8. 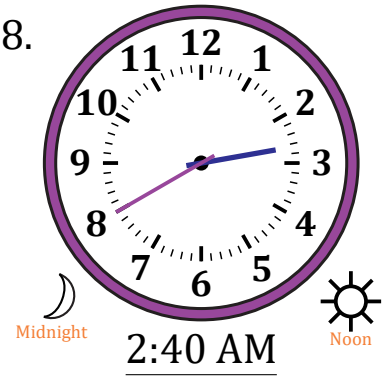

2:40 AM

9. 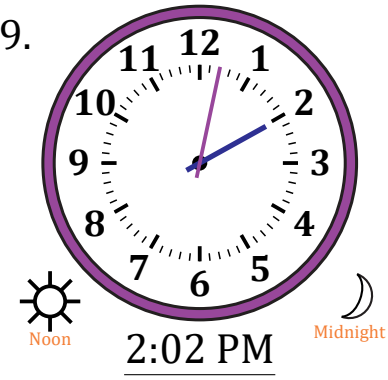

2:02 PM

10. 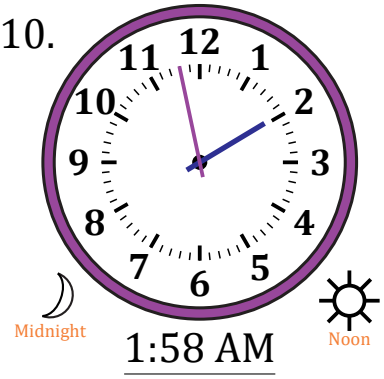

1:58 AM

11. 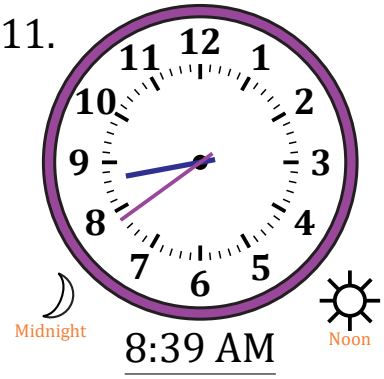

8:39 AM

12. 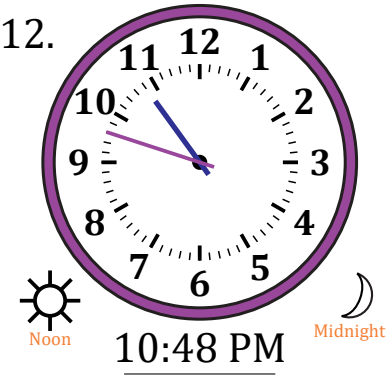

10:48 PM

Sketching Time on Analog Clocks (H)

Name: _____ Date: _____

Sketch each time on the clock face above it.

1. 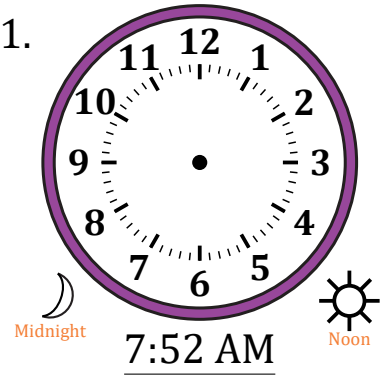

7:52 AM

2. 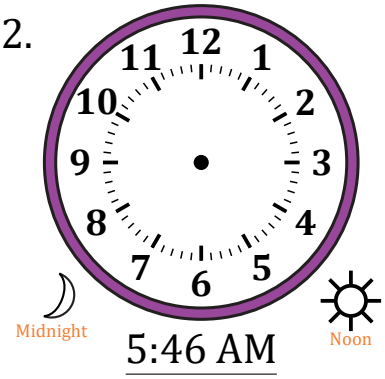

5:46 AM

3. 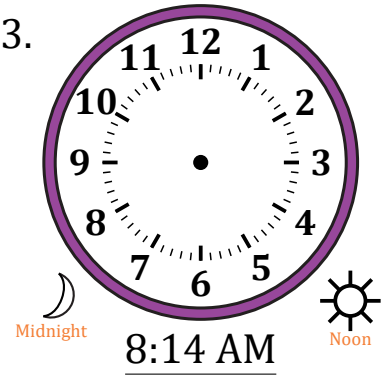

8:14 AM

4. 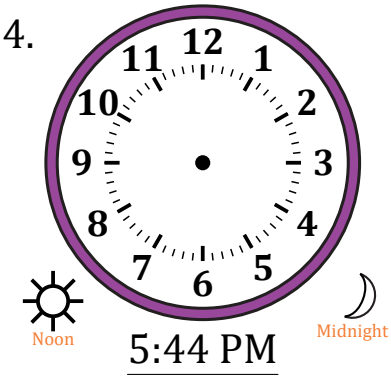

5:44 PM

5. 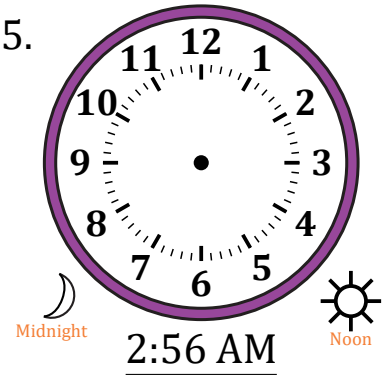

2:56 AM

6. 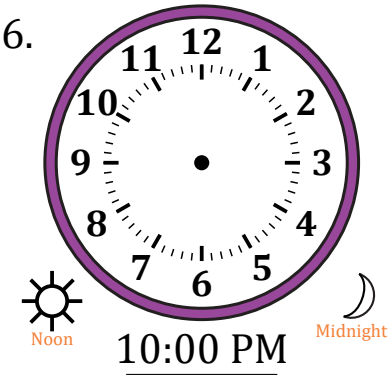

10:00 PM

7. 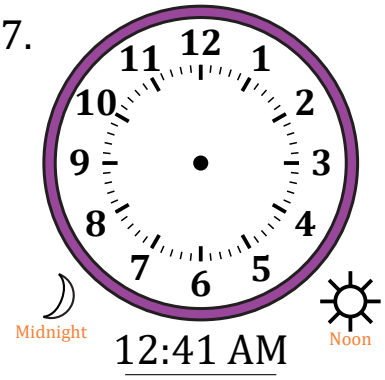

12:41 AM

8. 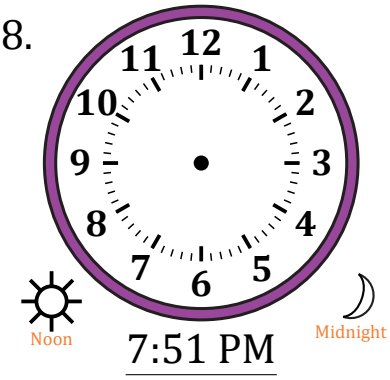

7:51 PM

9. 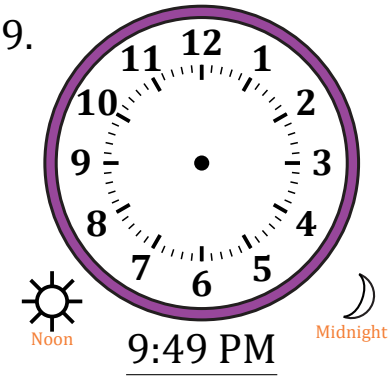

9:49 PM

10. 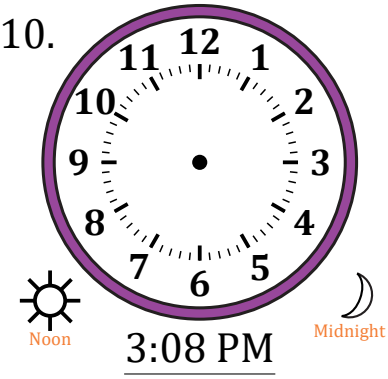

3:08 PM

11. 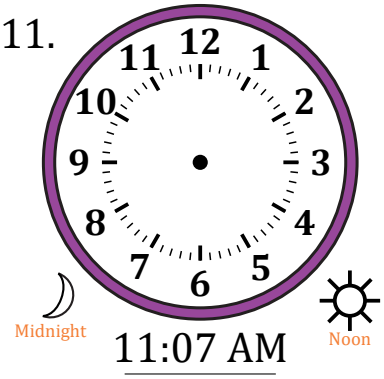

11:07 AM

12. 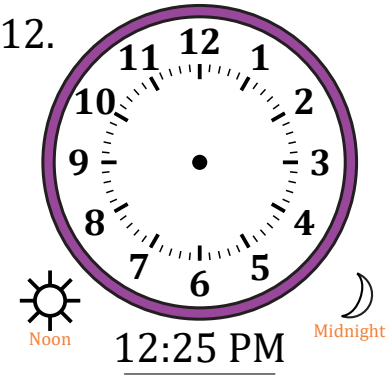

12:25 PM

Sketching Time on Analog Clocks (H) Answers

Name: _____ Date: _____

Sketch each time on the clock face above it.

1. 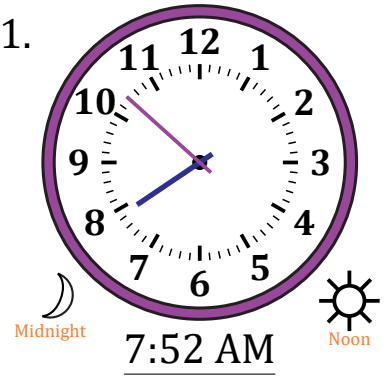

7:52 AM

2. 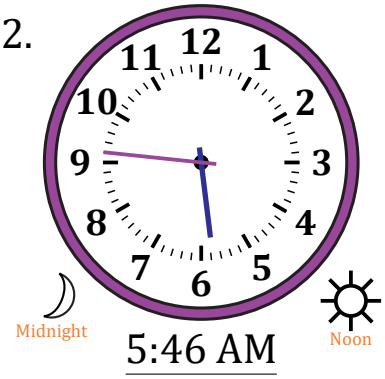

5:46 AM

3. 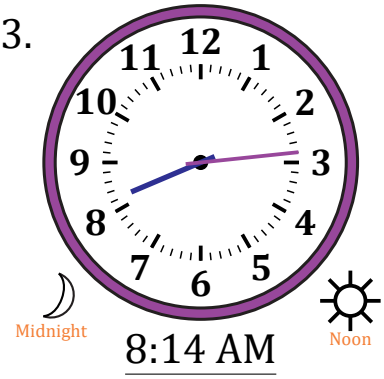

8:14 AM

4. 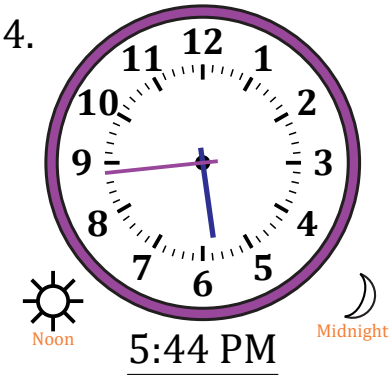

5:44 PM

5. 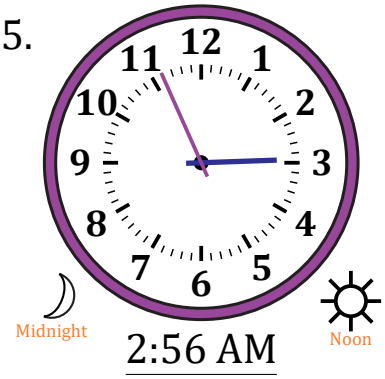

2:56 AM

6. 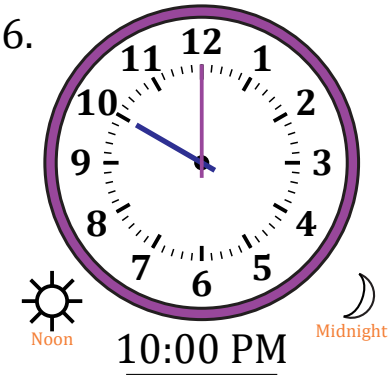

10:00 PM

7. 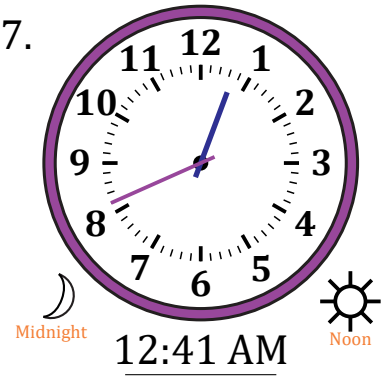

12:41 AM

8. 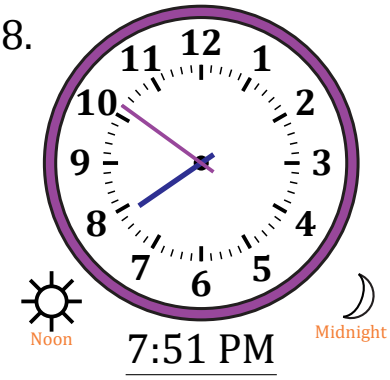

7:51 PM

9. 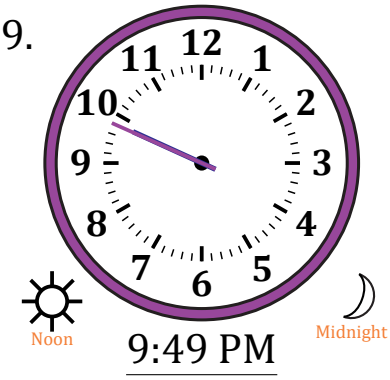

9:49 PM

10. 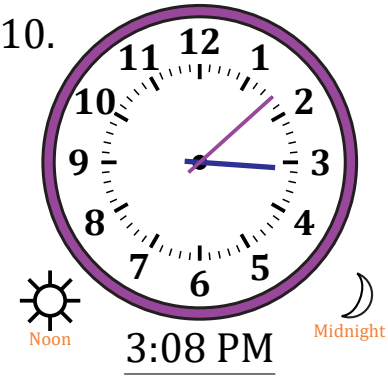

3:08 PM

11. 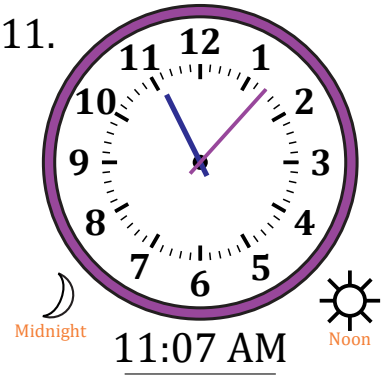

11:07 AM

12. 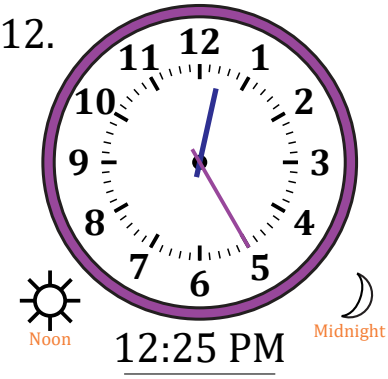

12:25 PM

Sketching Time on Analog Clocks (I)

Name: _____ Date: _____

Sketch each time on the clock face above it.

1. 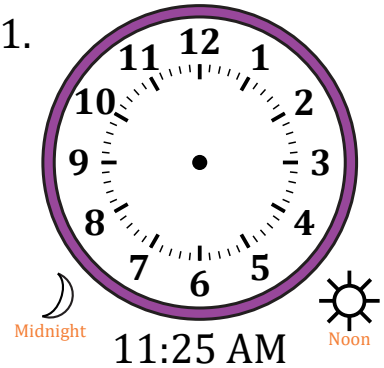

11:25 AM

2. 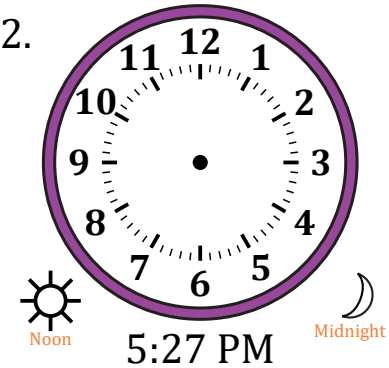

5:27 PM

3. 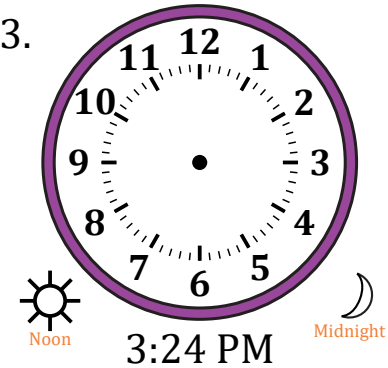

3:24 PM

4. 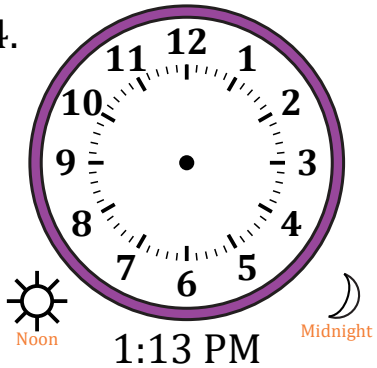

1:13 PM

5. 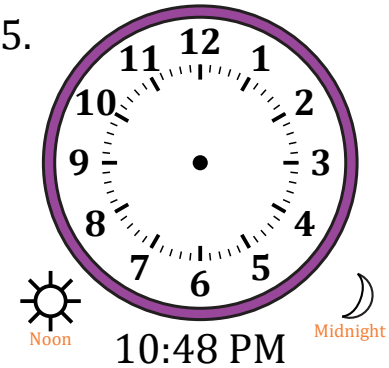

10:48 PM

6. 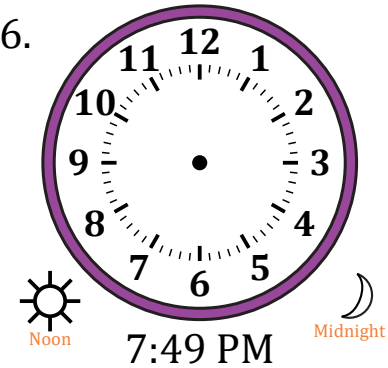

7:49 PM

7. 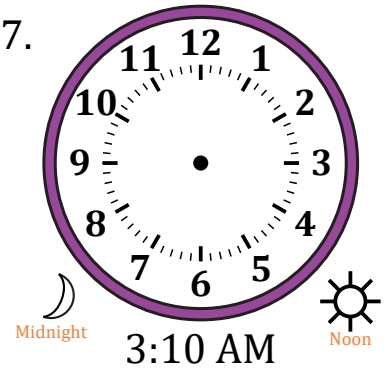

3:10 AM

8. 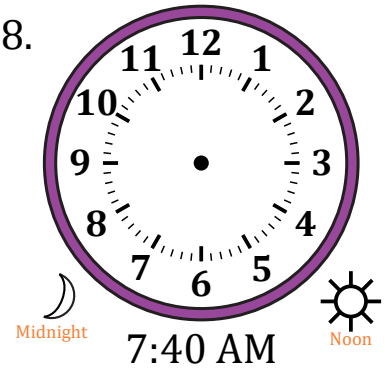

7:40 AM

9. 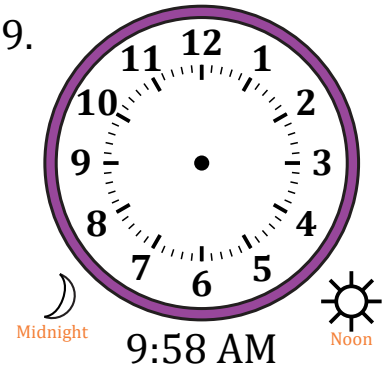

9:58 AM

10. 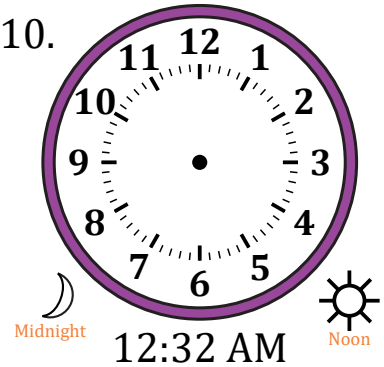

12:32 AM

11. 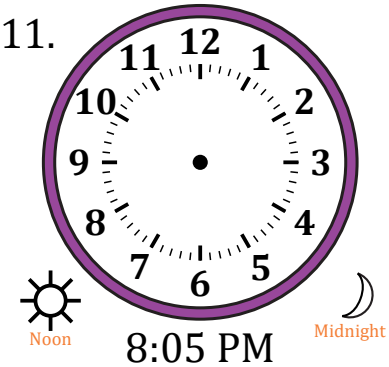

8:05 PM

12. 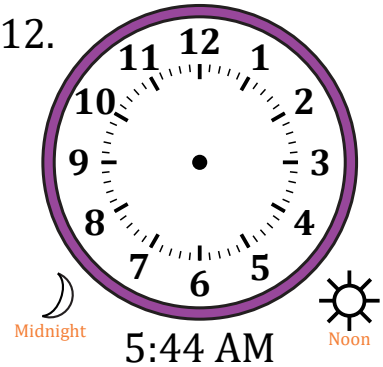

5:44 AM

Sketching Time on Analog Clocks (I) Answers

Name: _____ Date: _____

Sketch each time on the clock face above it.

1. 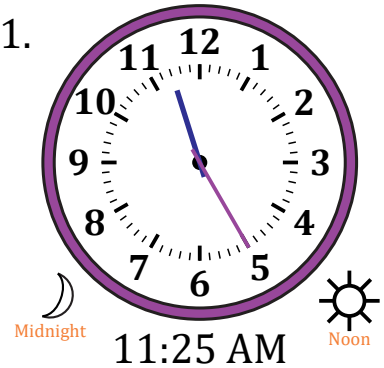

11:25 AM

2. 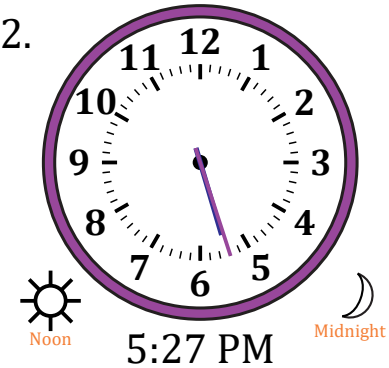

5:27 PM

3. 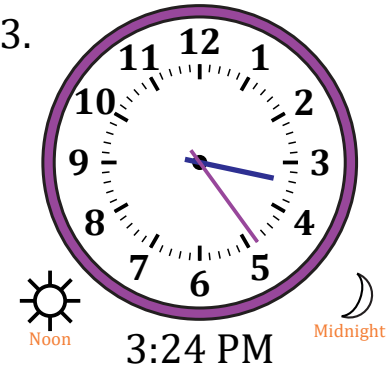

3:24 PM

4. 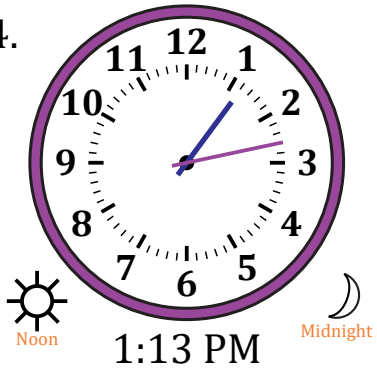

1:13 PM

5. 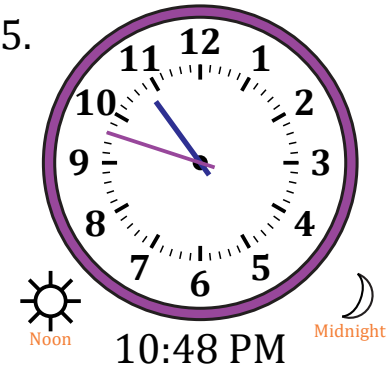

10:48 PM

6. 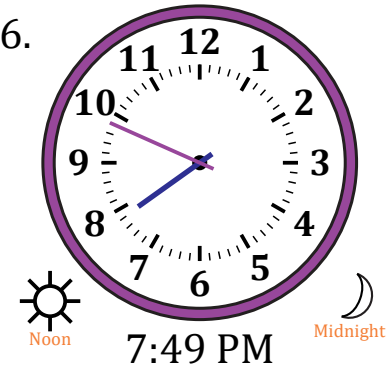

7:49 PM

7. 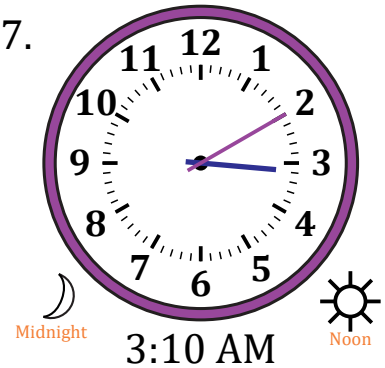

3:10 AM

8. 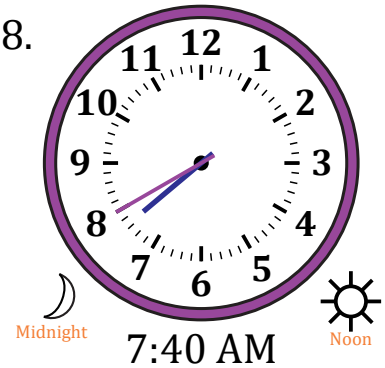

7:40 AM

9. 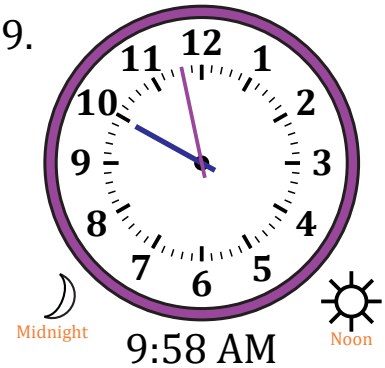

9:58 AM

10. 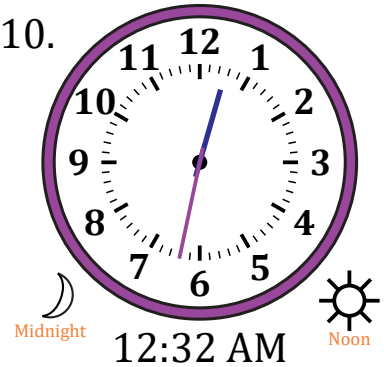

12:32 AM

11. 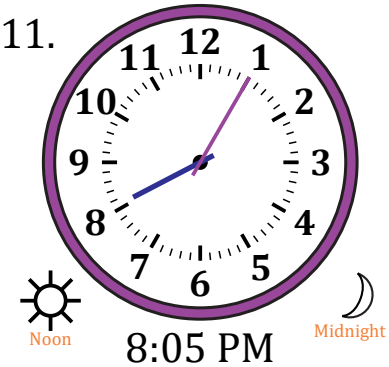

8:05 PM

12. 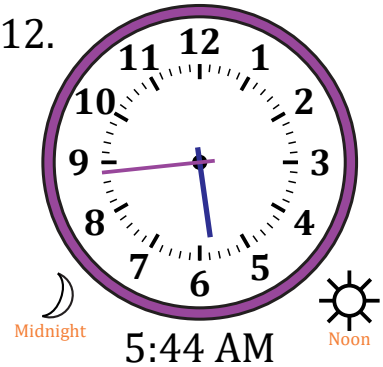

5:44 AM

Sketching Time on Analog Clocks (J)

Name: _____ Date: _____

Sketch each time on the clock face above it.

1. 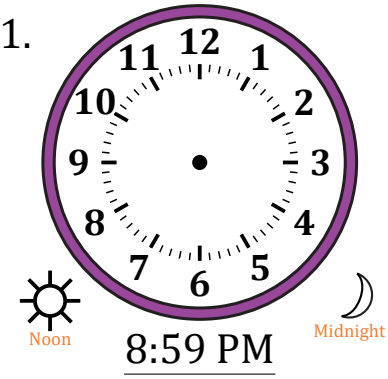

8:59 PM

2. 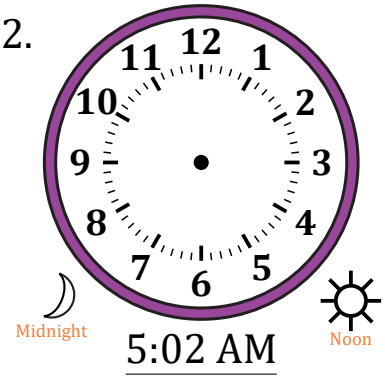

5:02 AM

3. 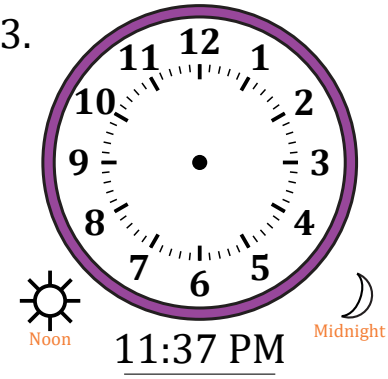

11:37 PM

4. 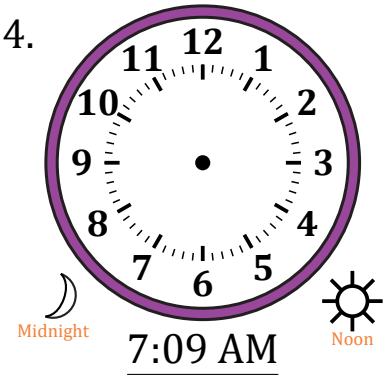

7:09 AM

5. 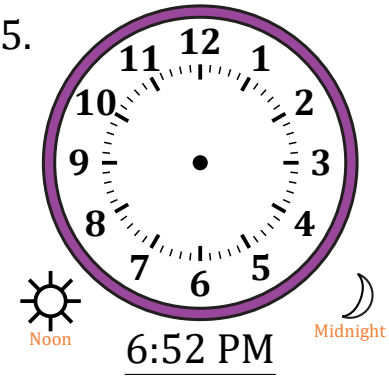

6:52 PM

6. 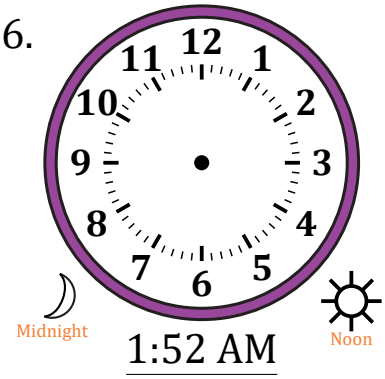

1:52 AM

7. 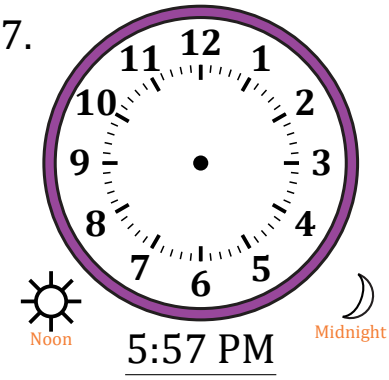

5:57 PM

8. 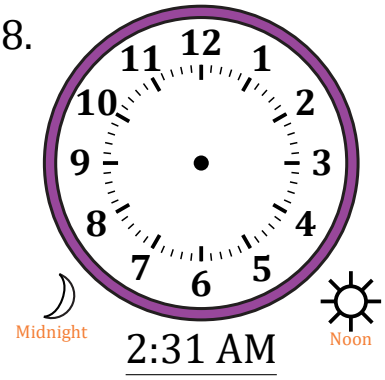

2:31 AM

9. 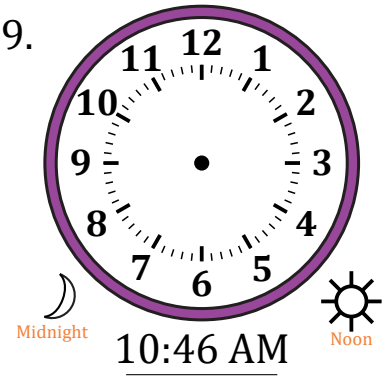

10:46 AM

10. 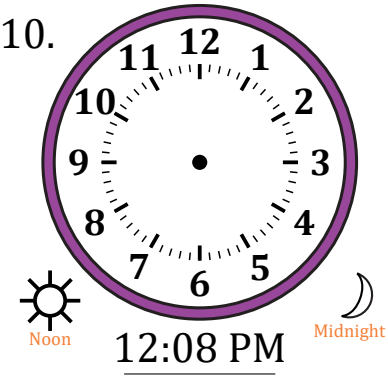

12:08 PM

11. 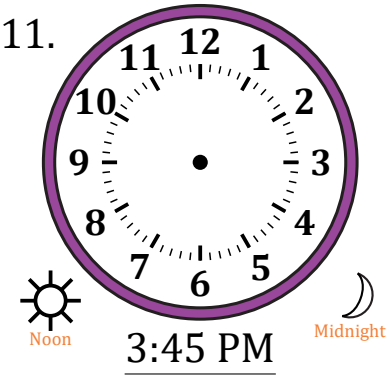

3:45 PM

12. 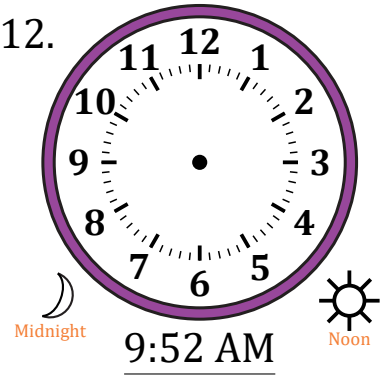

9:52 AM

Sketching Time on Analog Clocks (J) Answers

Name: _____ Date: _____

Sketch each time on the clock face above it.

1. 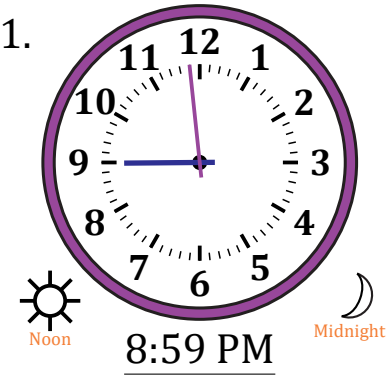

8:59 PM

2. 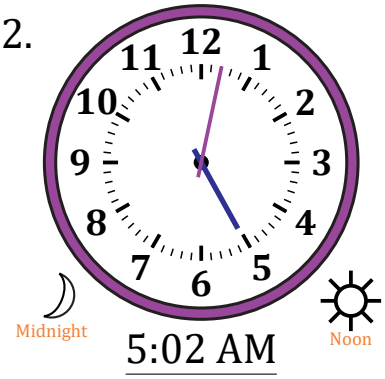

5:02 AM

3. 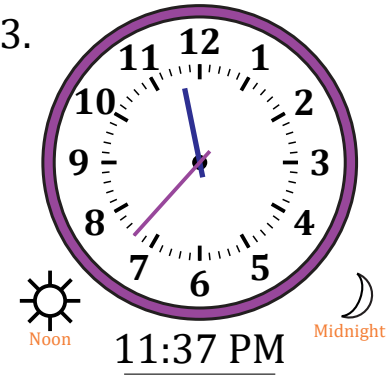

11:37 PM

4. 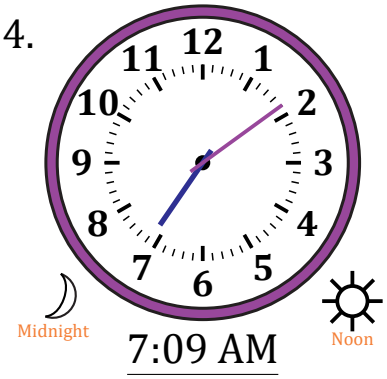

7:09 AM

5. 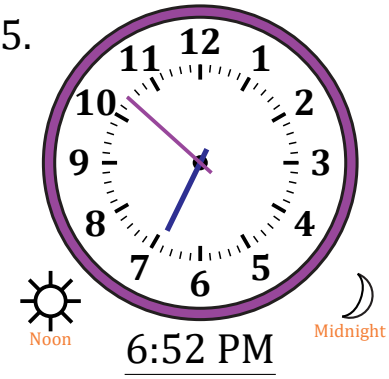

6:52 PM

6. 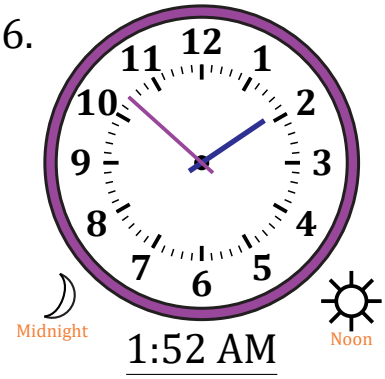

1:52 AM

7. 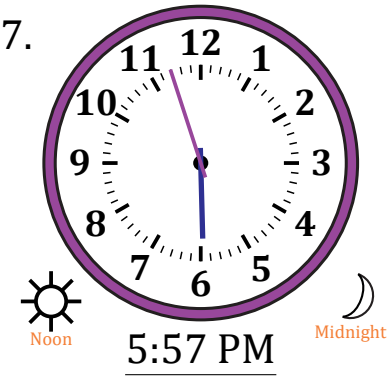

5:57 PM

8. 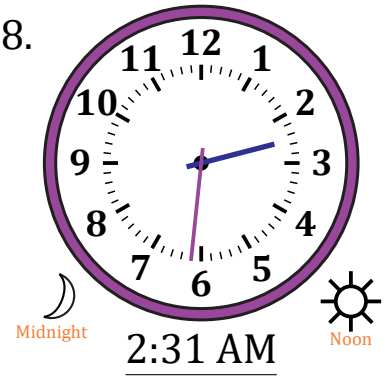

2:31 AM

9. 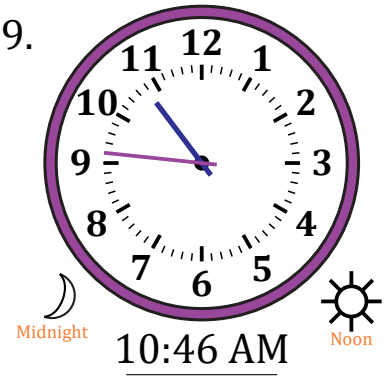

10:46 AM

10. 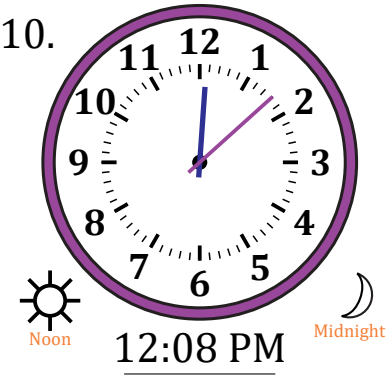

12:08 PM

11. 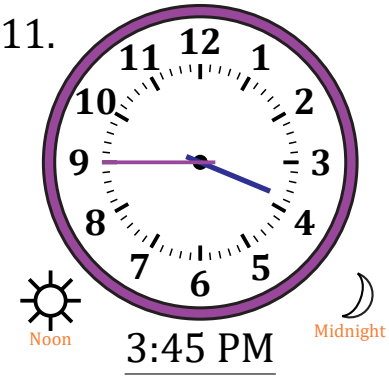

3:45 PM

12. 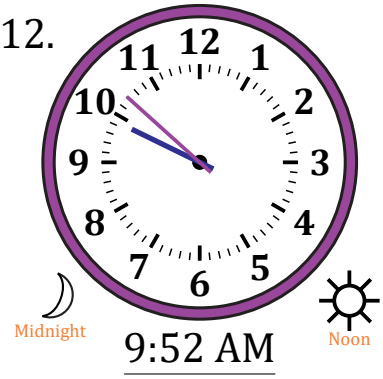

9:52 AM