Sketching Time on Analog Clocks (F)

Name: _____ Date: _____

Sketch each time on the clock face above it.

1. 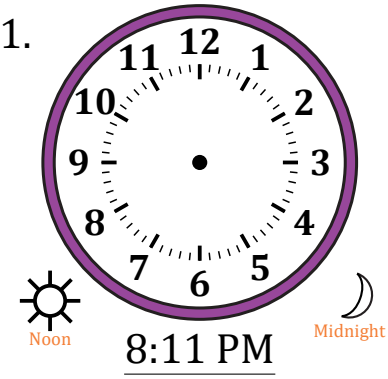

8:11 PM

2. 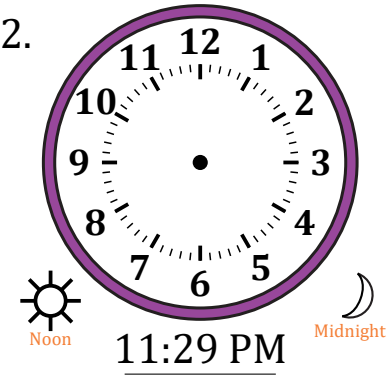

11:29 PM

3. 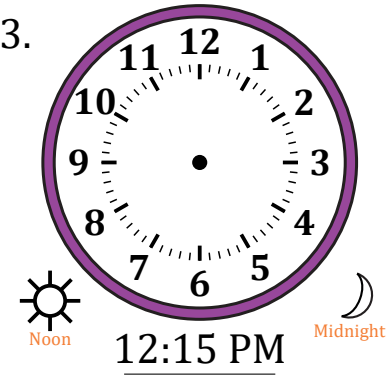

12:15 PM

4. 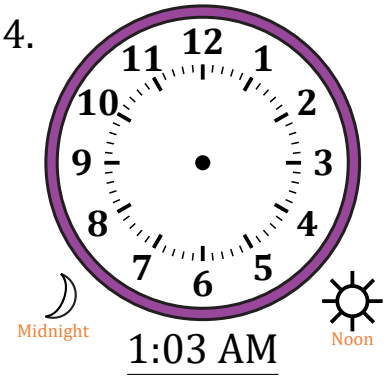

1:03 AM

5. 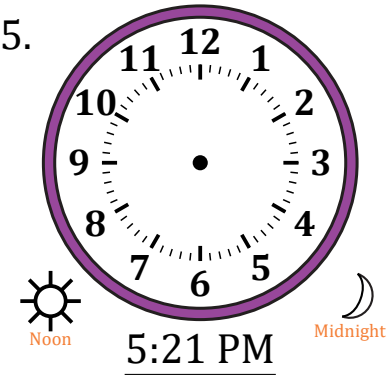

5:21 PM

6. 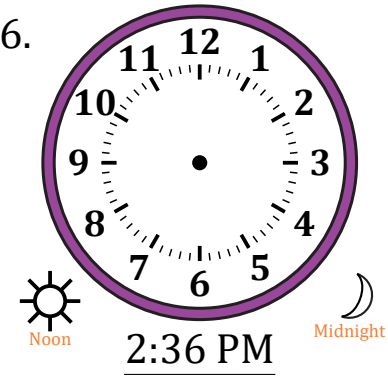

2:36 PM

7. 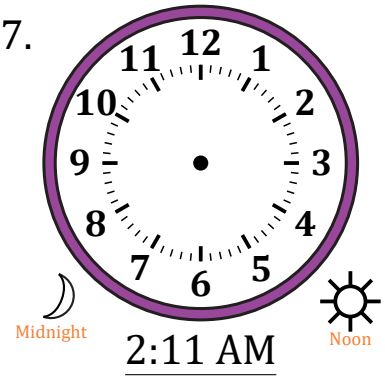

2:11 AM

8. 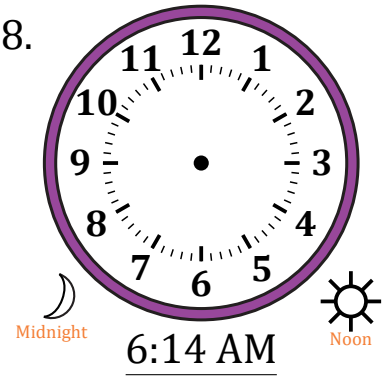

6:14 AM

9. 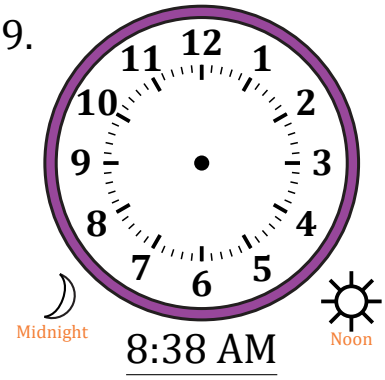

8:38 AM

10. 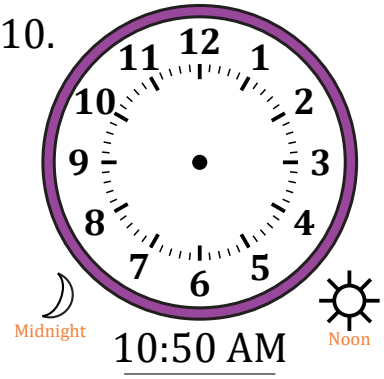

10:50 AM

11. 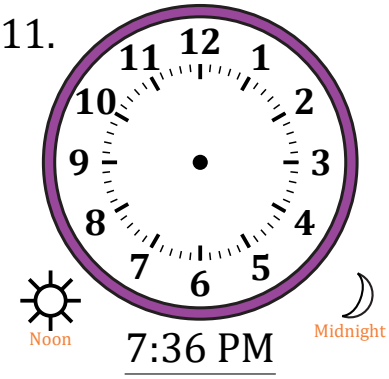

7:36 PM

12. 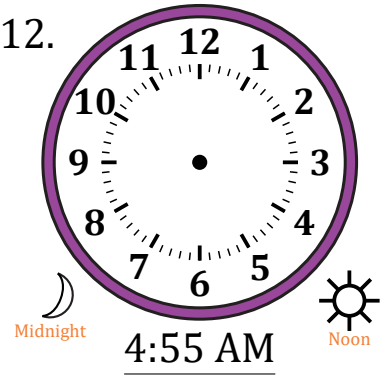

4:55 AM