Sketching Time on Analog Clocks (A)

Name: _____ Date: _____

Sketch each time on the clock face above it.

1. 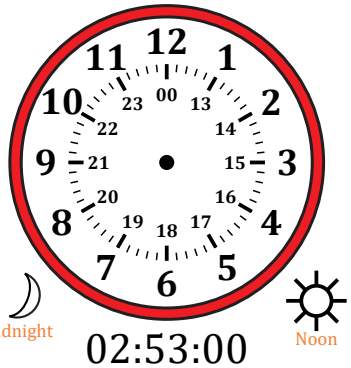

02:53:00

2. 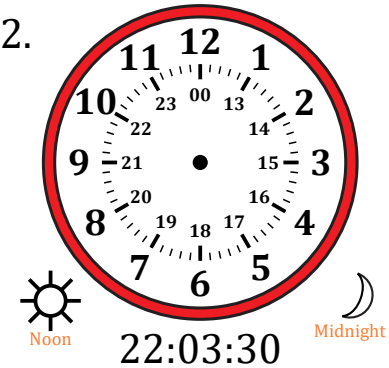

22:03:30

3. 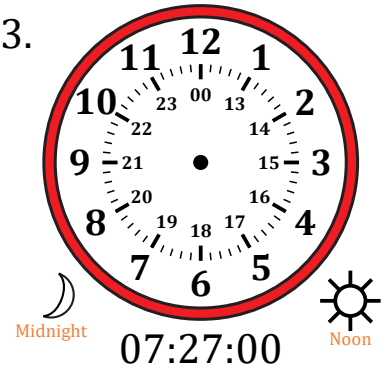

07:27:00

4. 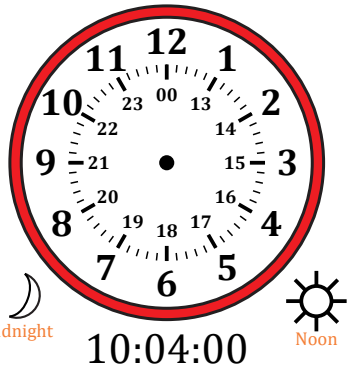

10:04:00

5. 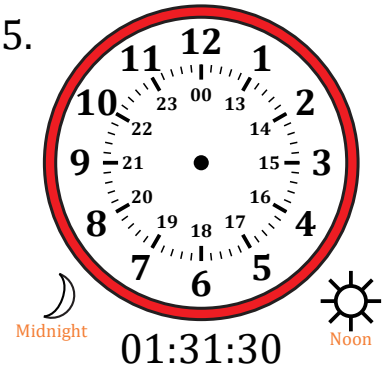

01:31:30

6. 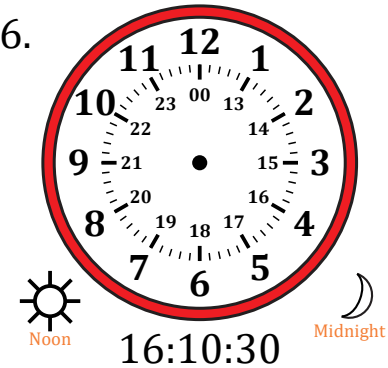

16:10:30

7. 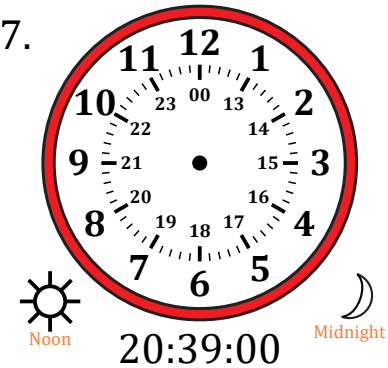

20:39:00

8. 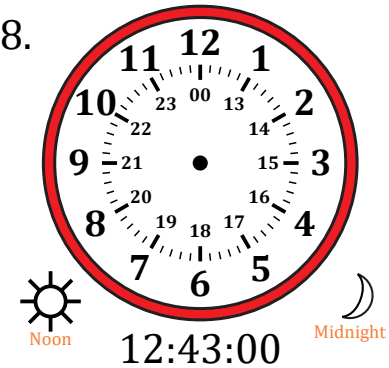

12:43:00

9. 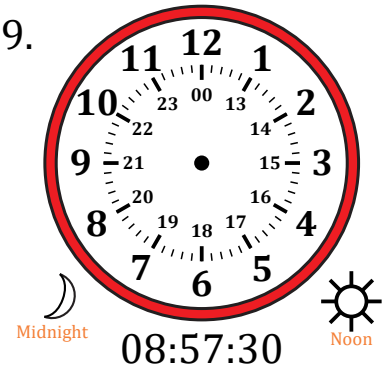

08:57:30

10. 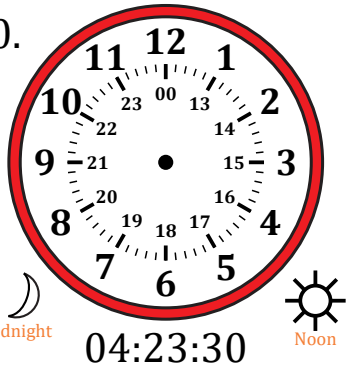

04:23:30

11. 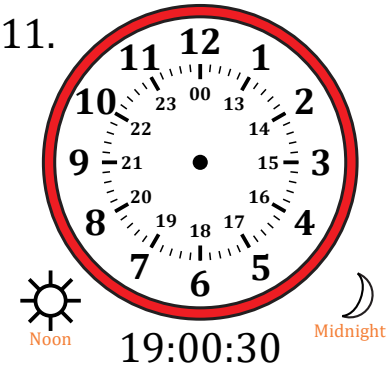

19:00:30

12. 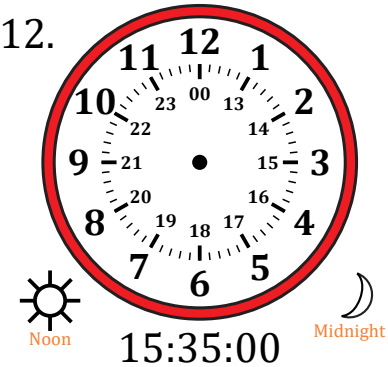

15:35:00

Sketching Time on Analog Clocks (A) Answers

Name: _____ Date: _____

Sketch each time on the clock face above it.

1. 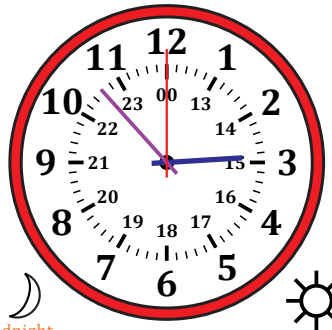

02:53:00

2. 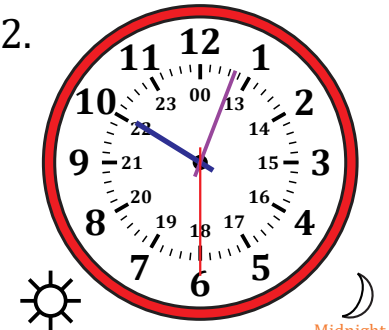

22:03:30

3. 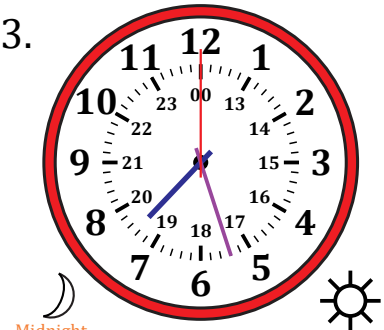

07:27:00

4. 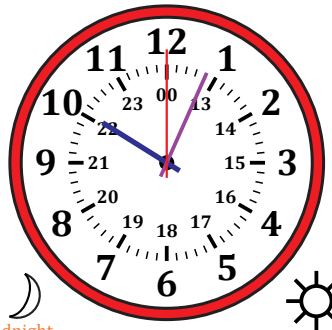

10:04:00

5. 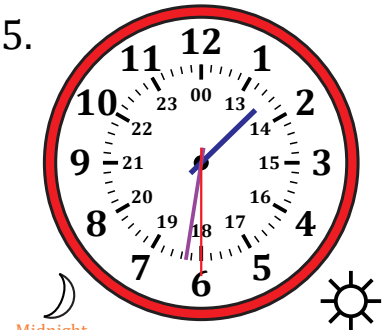

01:31:30

6. 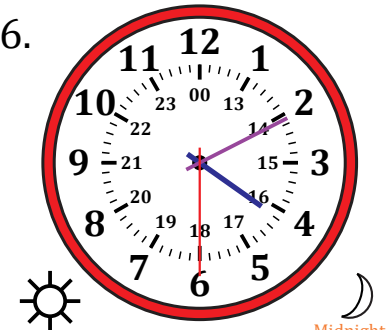

16:10:30

7. 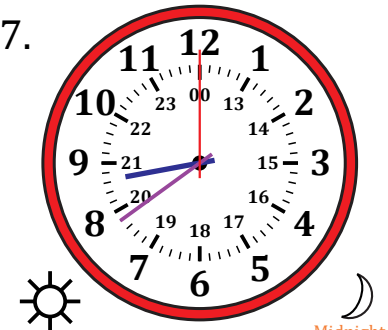

20:39:00

8. 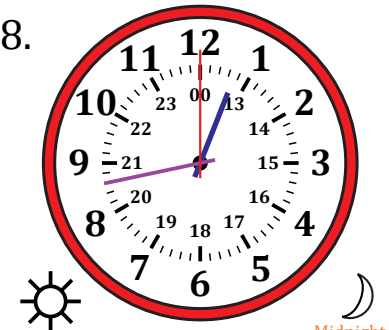

12:43:00

9. 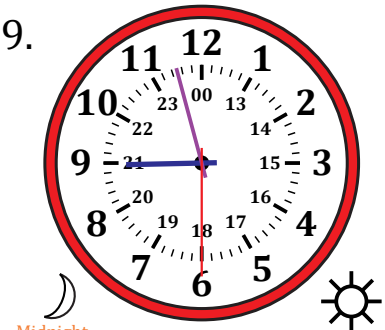

08:57:30

10. 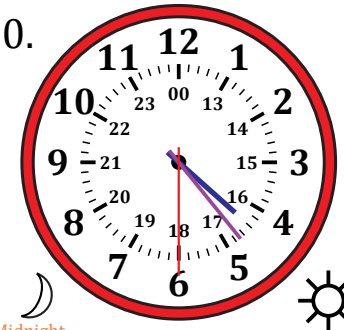

04:23:30

11. 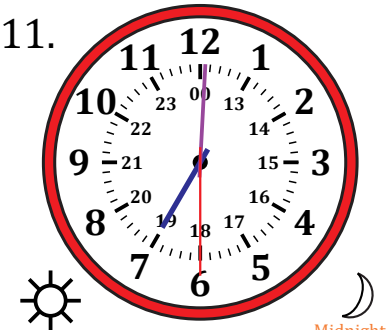

19:00:30

12. 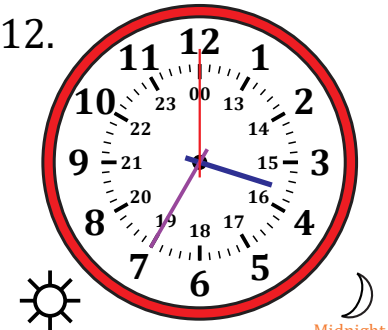

15:35:00

Sketching Time on Analog Clocks (B)

Name: _____ Date: _____

Sketch each time on the clock face above it.

1. 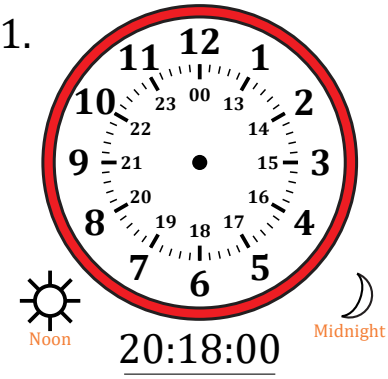

20:18:00

2. 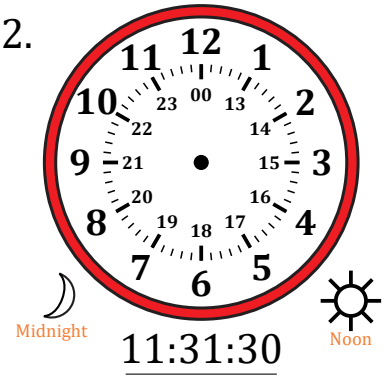

11:31:30

3. 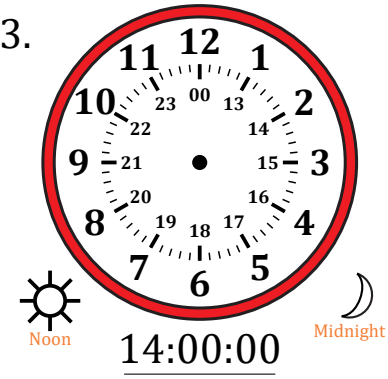

14:00:00

4. 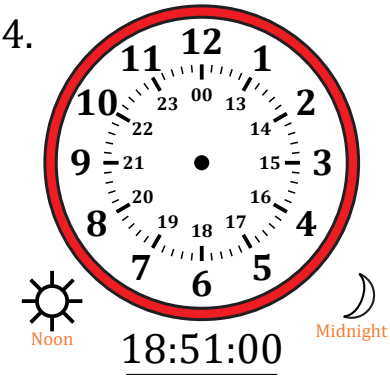

18:51:00

5. 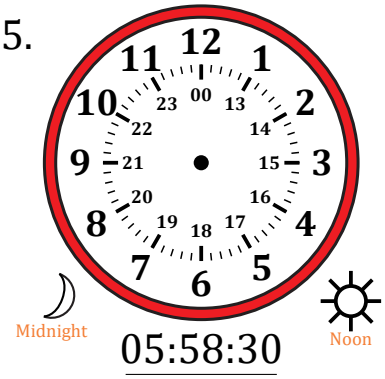

05:58:30

6. 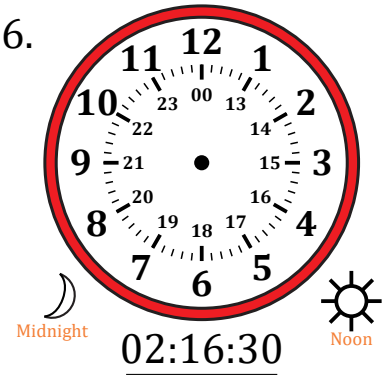

02:16:30

7. 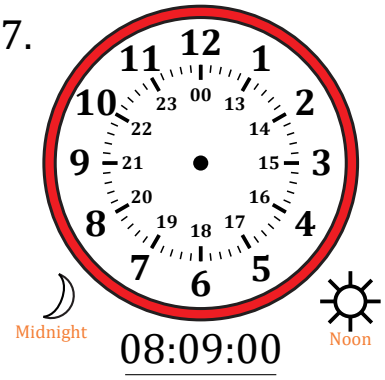

08:09:00

8. 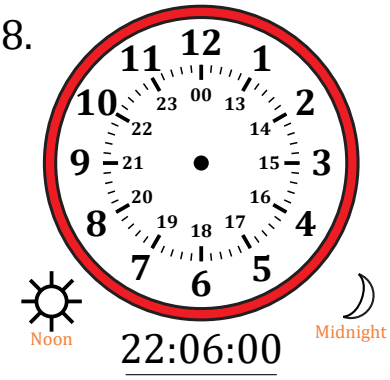

22:06:00

9. 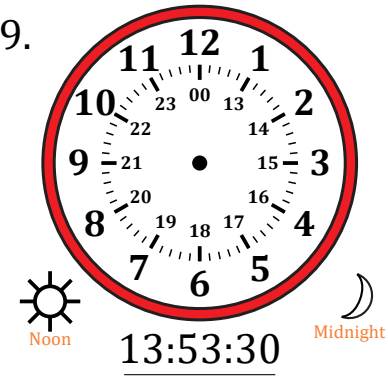

13:53:30

10. 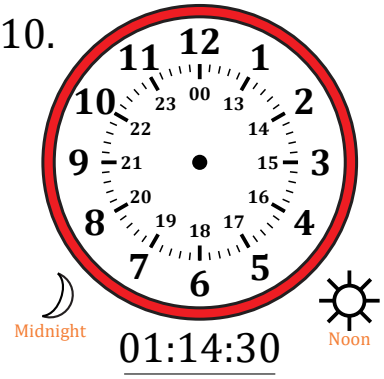

01:14:30

11. 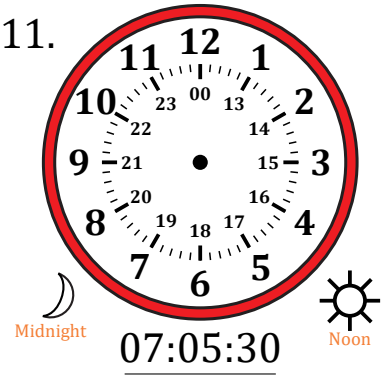

07:05:30

12. 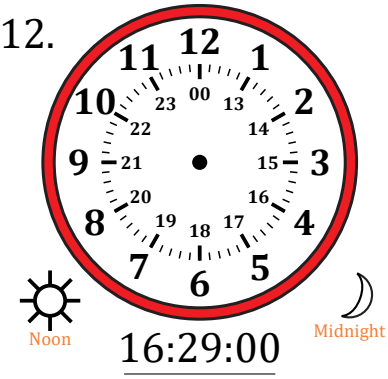

16:29:00

Sketching Time on Analog Clocks (B) Answers

Name: _____ Date: _____

Sketch each time on the clock face above it.

1.
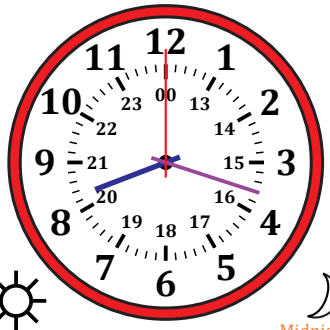

20:18:00

2.
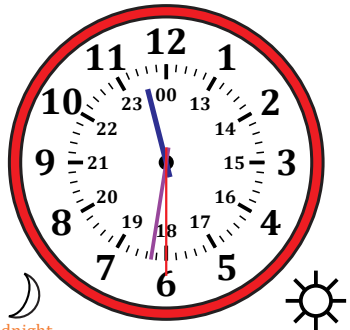

11:31:30

3.
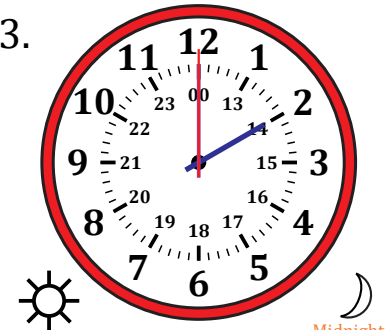

14:00:00

4.
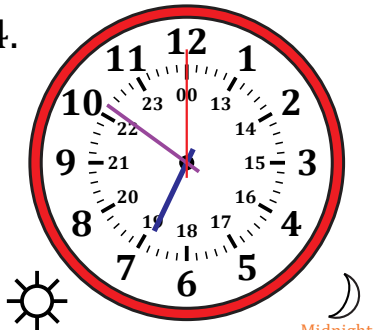

18:51:00

5.
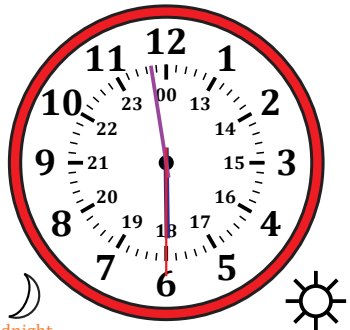

05:58:30

6.
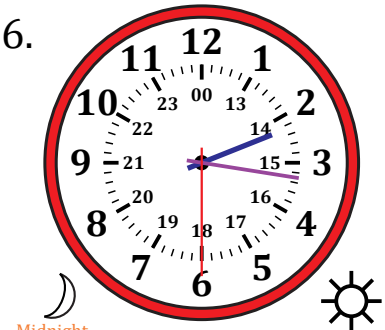

02:16:30

7.
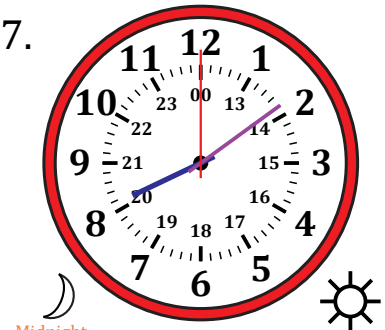

08:09:00

8.
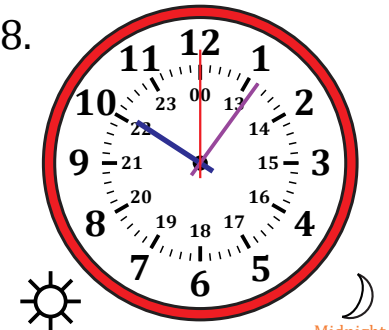

22:06:00

9.
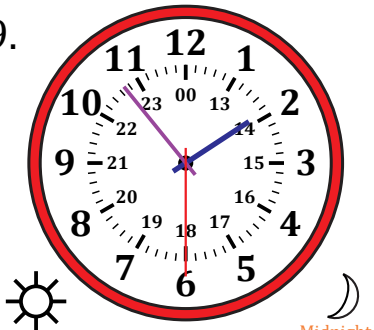

13:53:30

10.
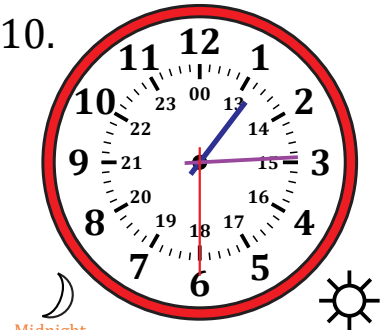

01:14:30

11.
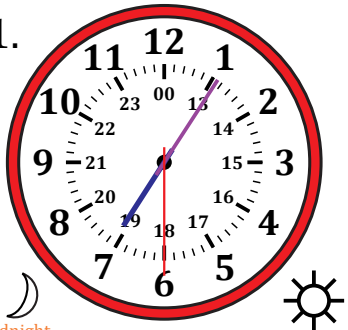

07:05:30

12.
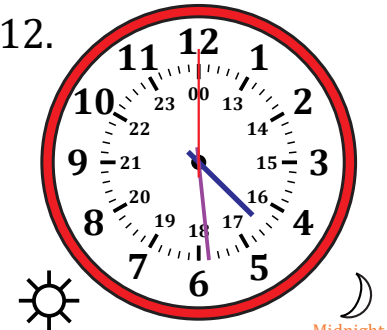

16:29:00

Sketching Time on Analog Clocks (C)

Name: _____ Date: _____

Sketch each time on the clock face above it.

1. 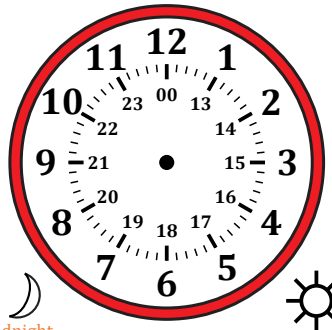

11:59:30

2. 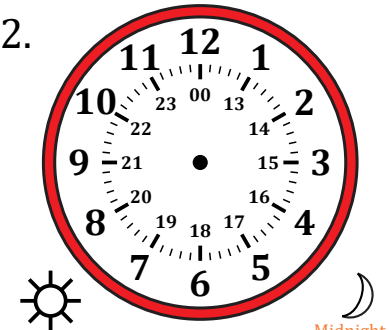

17:59:30

3. 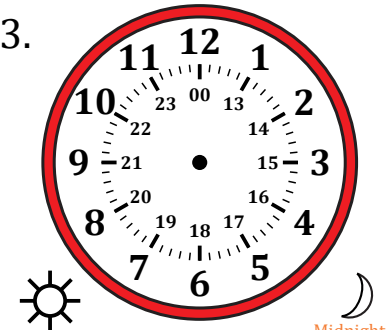

14:45:00

4. 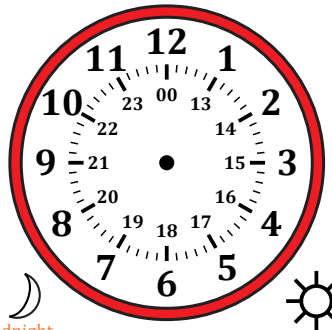

02:15:00

5. 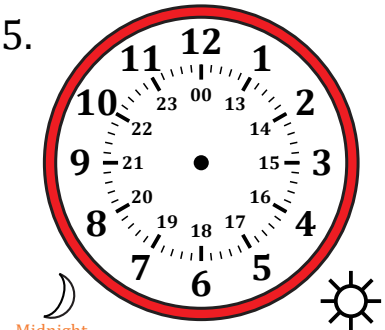

00:34:00

6. 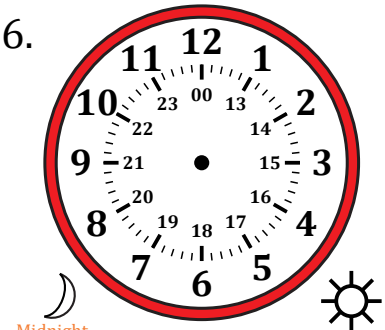

04:27:00

7. 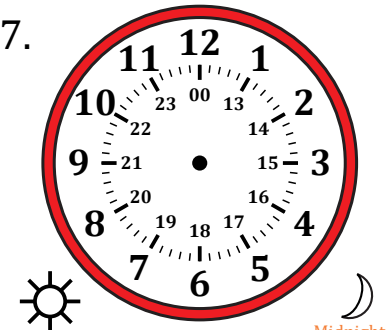

20:31:30

8. 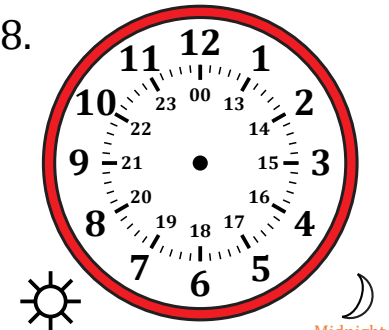

19:51:00

9. 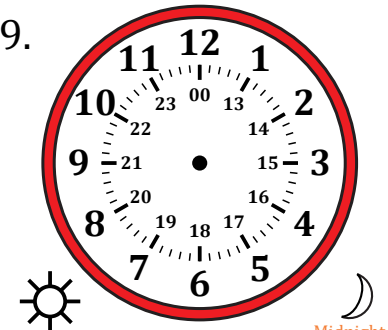

13:32:30

10. 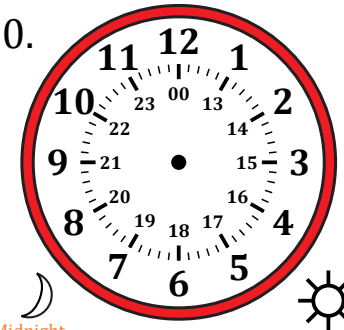

07:15:30

11. 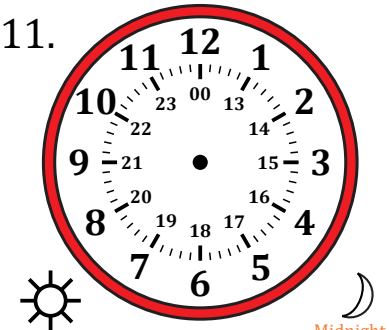

23:23:00

12. 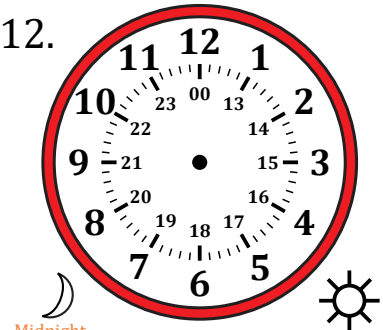

08:46:30

Sketching Time on Analog Clocks (C) Answers

Name: _____ Date: _____

Sketch each time on the clock face above it.

1. 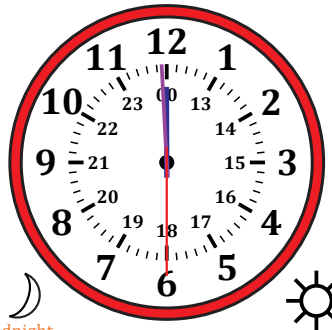

11:59:30

2. 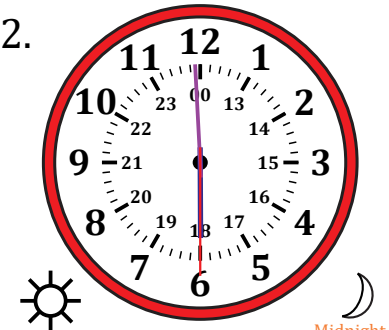

17:59:30

3. 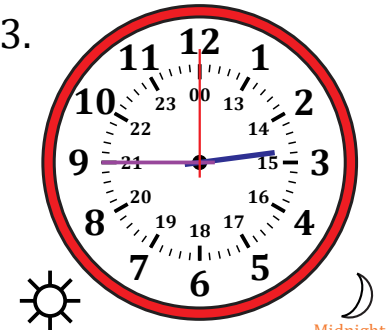

14:45:00

4. 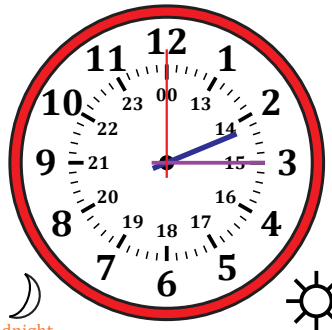

02:15:00

5. 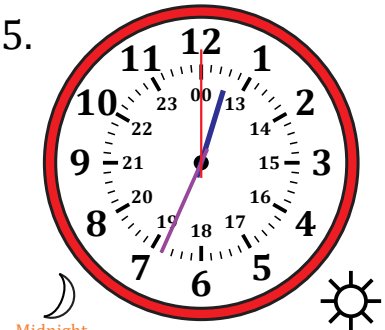

00:34:00

6. 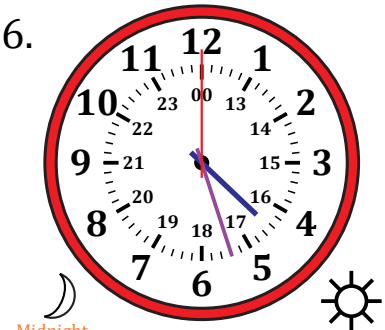

04:27:00

7. 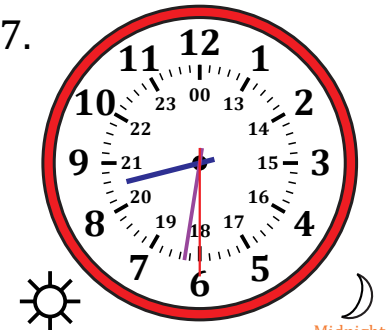

20:31:30

8. 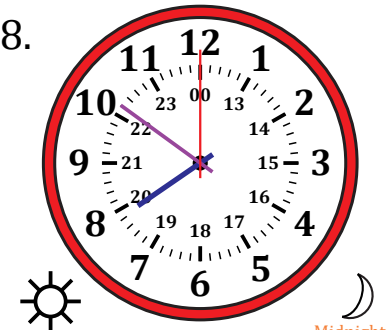

19:51:00

9. 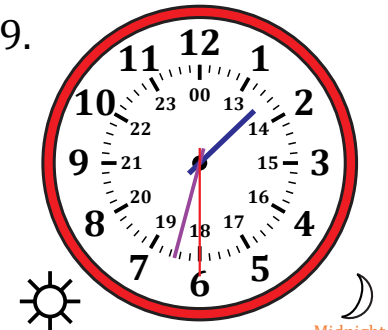

13:32:30

10. 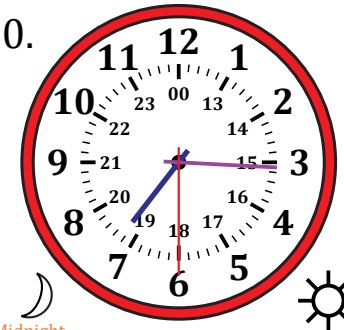

07:15:30

11. 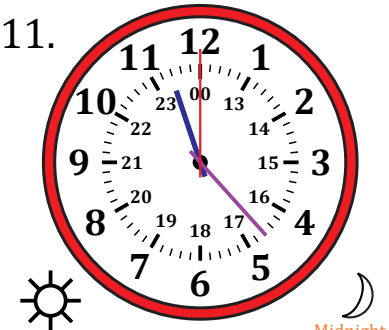

23:23:00

12. 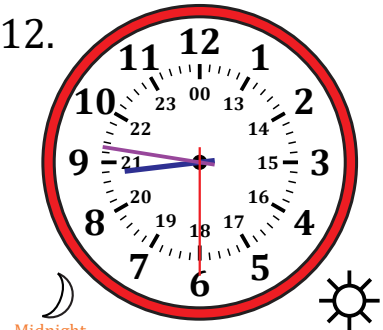

08:46:30

Sketching Time on Analog Clocks (D)

Name: _____ Date: _____

Sketch each time on the clock face above it.

1. 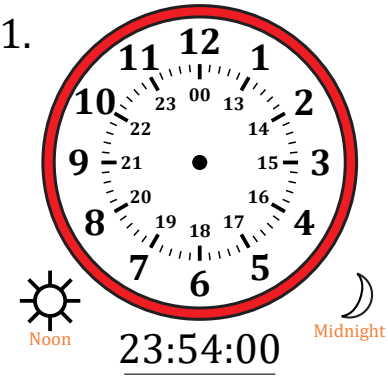

23:54:00

2. 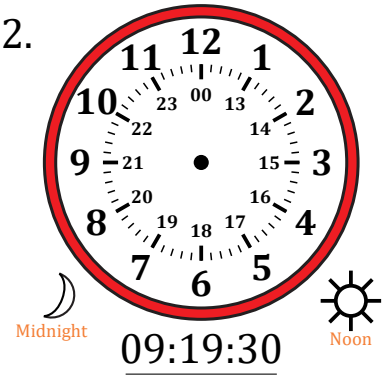

09:19:30

3. 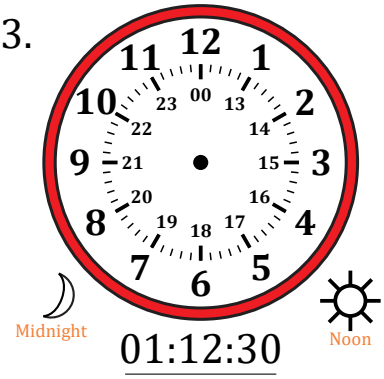

01:12:30

4. 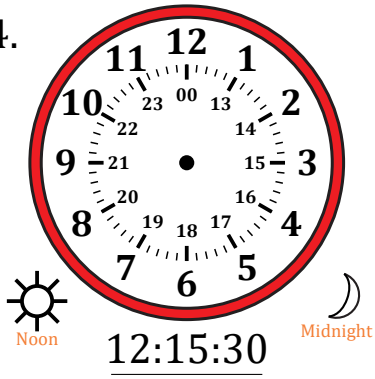

12:15:30

5. 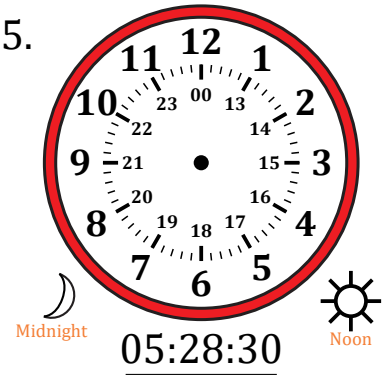

05:28:30

6. 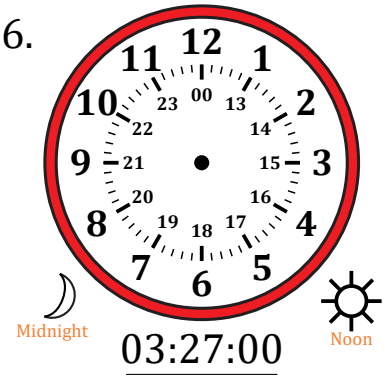

03:27:00

7. 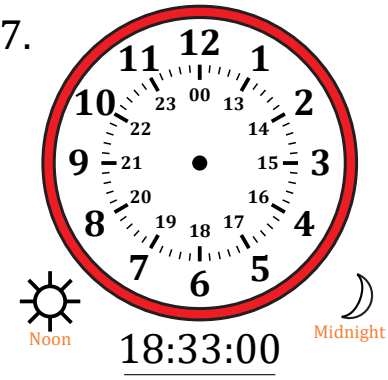

18:33:00

8. 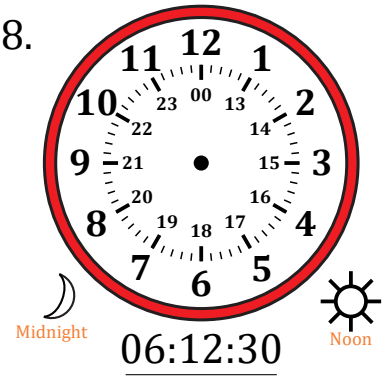

06:12:30

9. 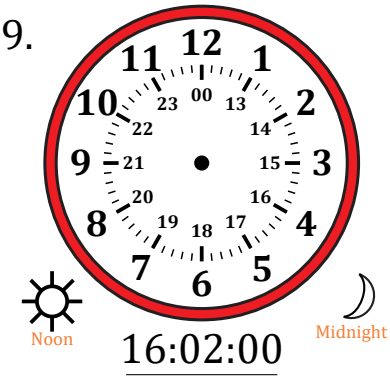

16:02:00

10. 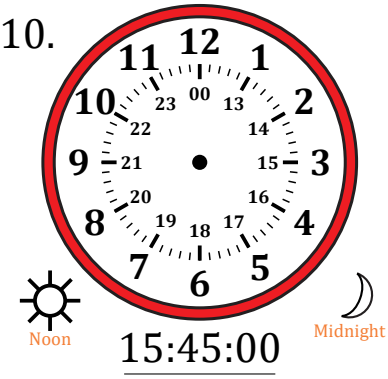

15:45:00

11. 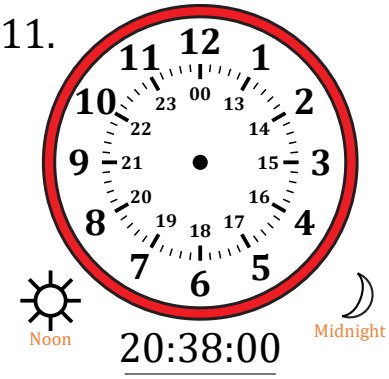

20:38:00

12. 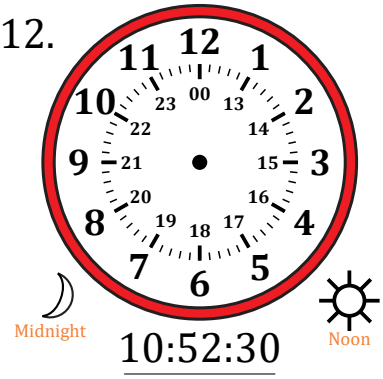

10:52:30

Sketching Time on Analog Clocks (D) Answers

Name: _____ Date: _____

Sketch each time on the clock face above it.

1. 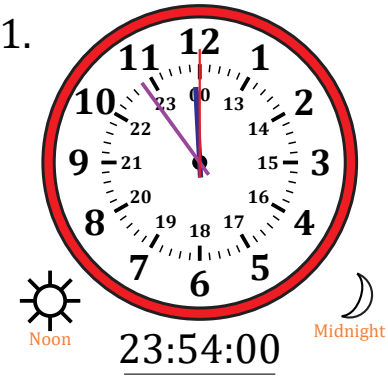

23:54:00

2. 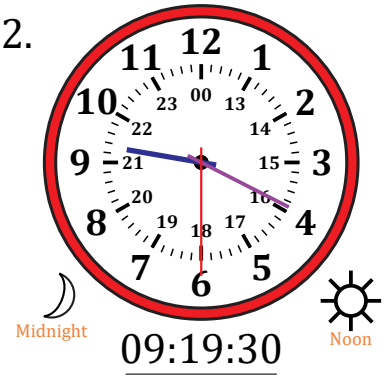

09:19:30

3. 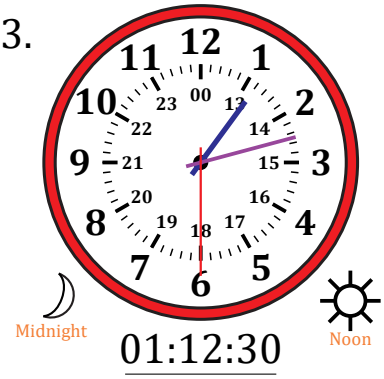

01:12:30

4. 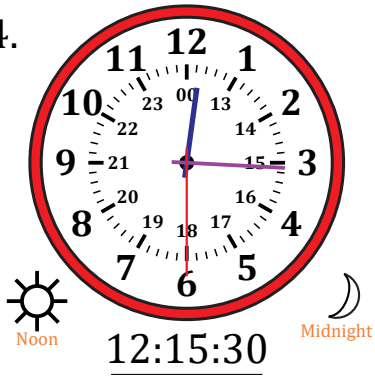

12:15:30

5. 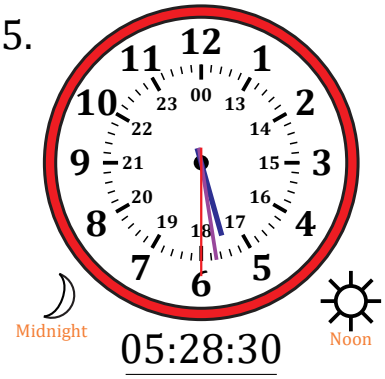

05:28:30

6. 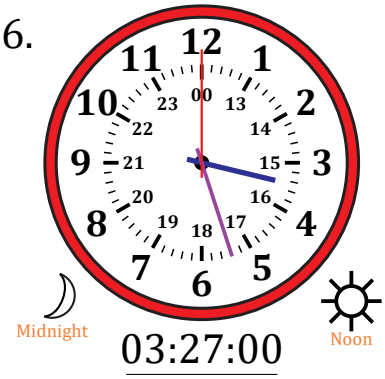

03:27:00

7. 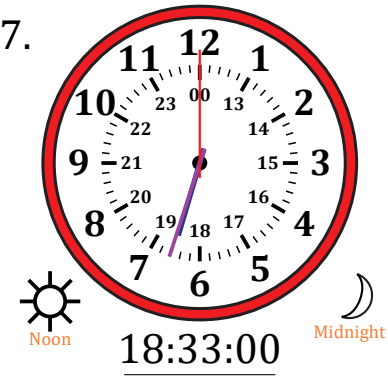

18:33:00

8. 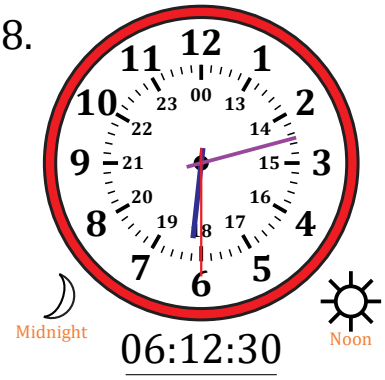

06:12:30

9. 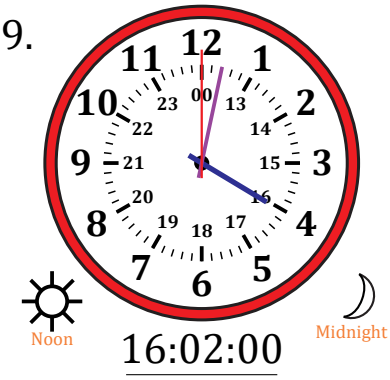

16:02:00

10. 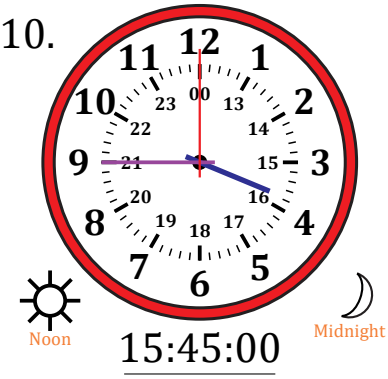

15:45:00

11. 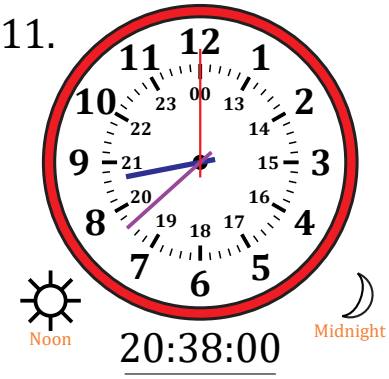

20:38:00

12. 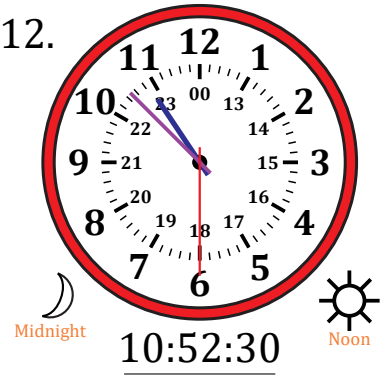

10:52:30

Sketching Time on Analog Clocks (E)

Name: _____ Date: _____

Sketch each time on the clock face above it.

1. 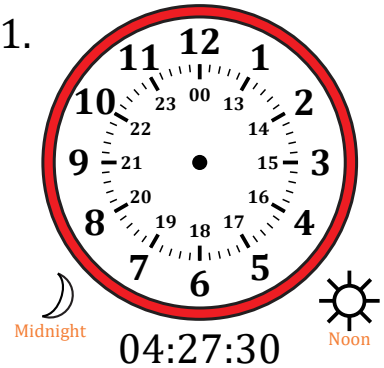

04:27:30

2. 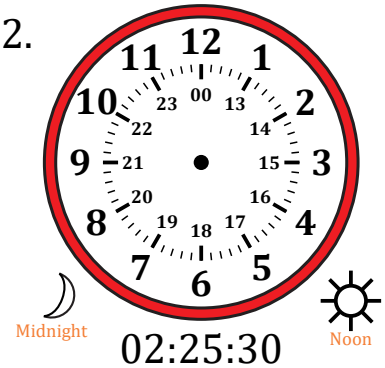

02:25:30

3. 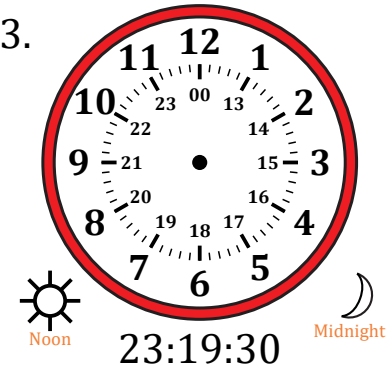

23:19:30

4. 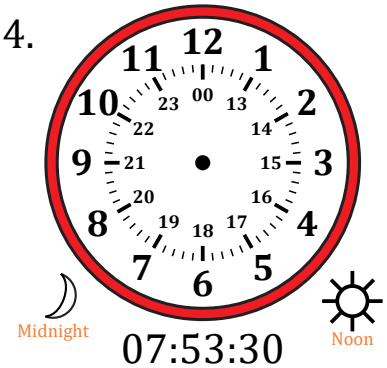

07:53:30

5. 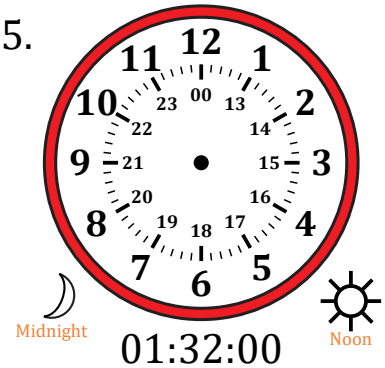

01:32:00

6. 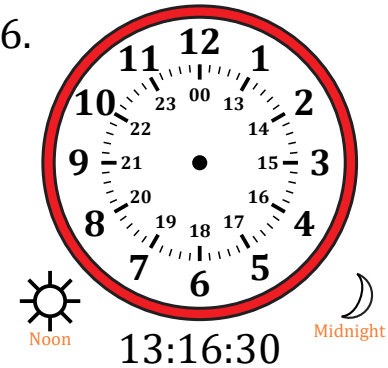

13:16:30

7. 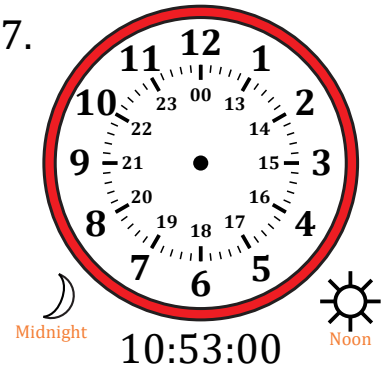

10:53:00

8. 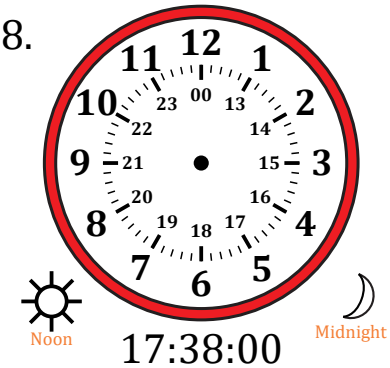

17:38:00

9. 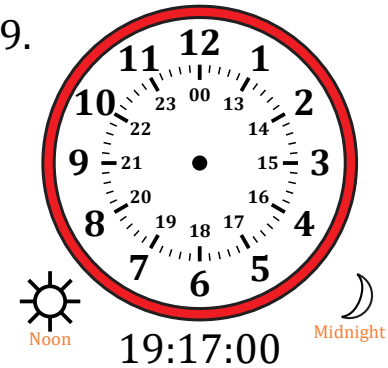

19:17:00

10. 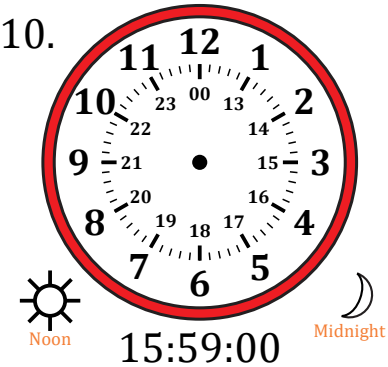

15:59:00

11. 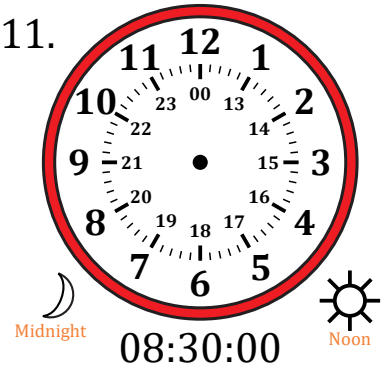

08:30:00

12. 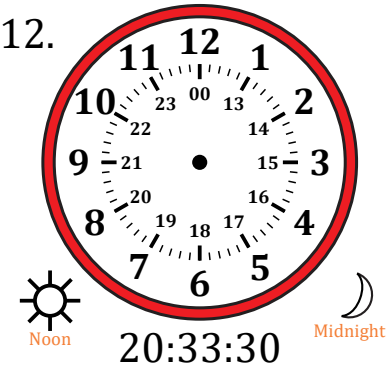

20:33:30

Sketching Time on Analog Clocks (E) Answers

Name: _____ Date: _____

Sketch each time on the clock face above it.

1. 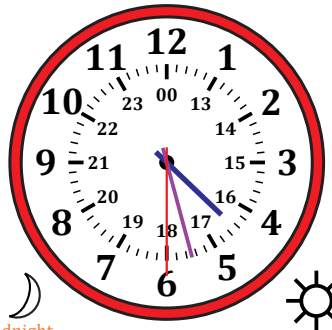

04:27:30

2. 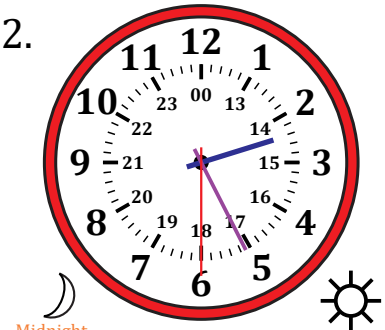

02:25:30

3. 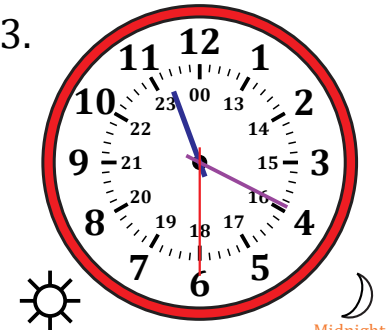

23:19:30

4. 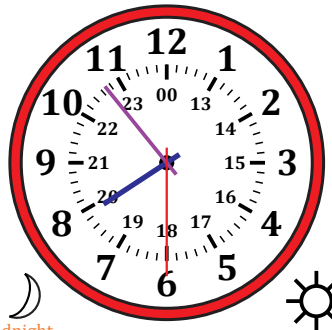

07:53:30

5. 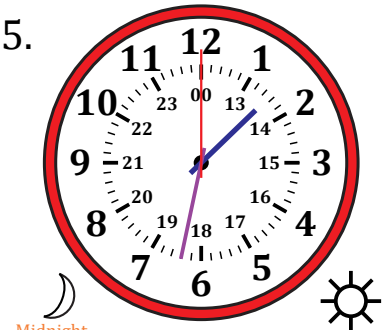

01:32:00

6. 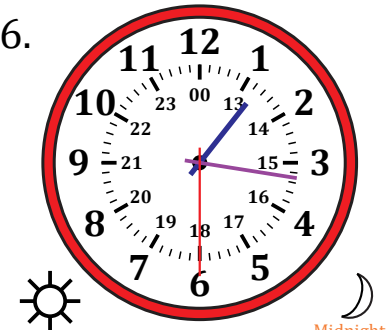

13:16:30

7. 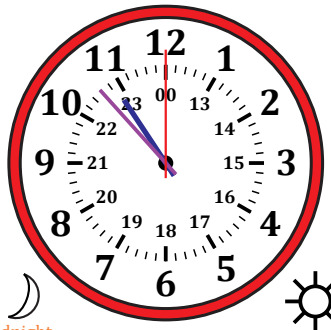

10:53:00

8. 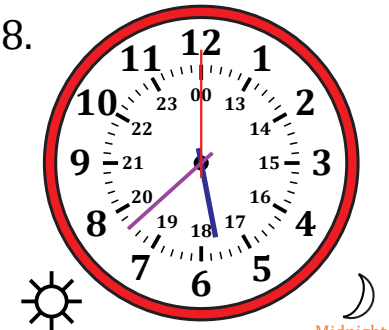

17:38:00

9. 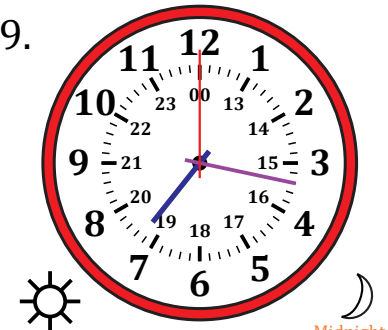

19:17:00

10. 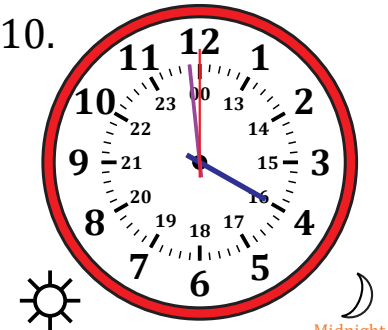

15:59:00

11. 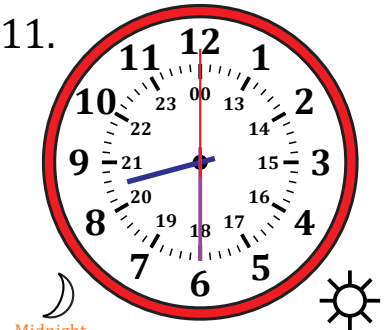

08:30:00

12. 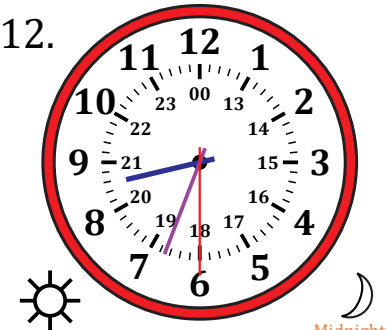

20:33:30

Sketching Time on Analog Clocks (F)

Name: _____ Date: _____

Sketch each time on the clock face above it.

1. 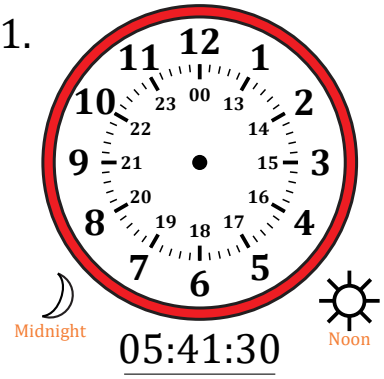

05:41:30

2. 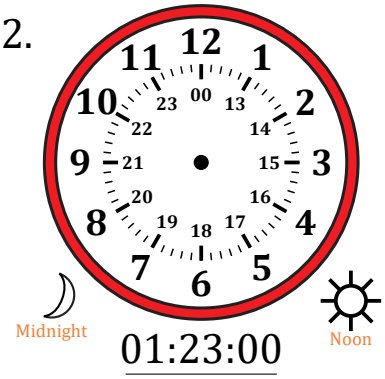

01:23:00

3. 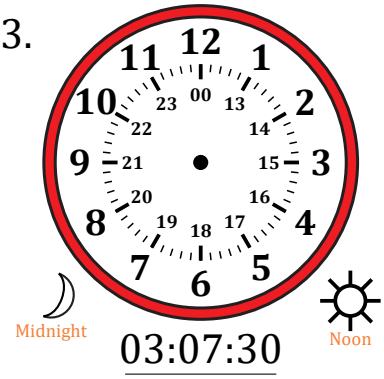

03:07:30

4. 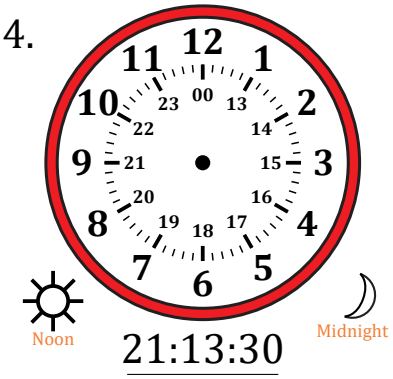

21:13:30

5. 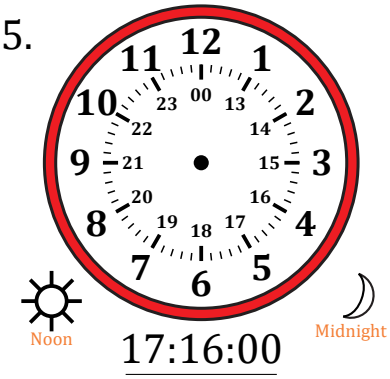

17:16:00

6. 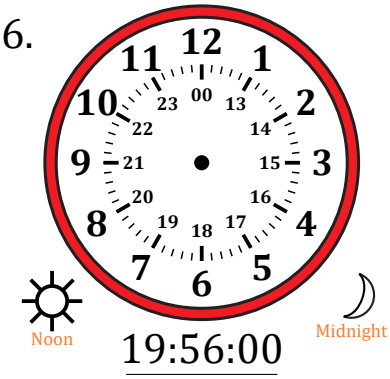

19:56:00

7. 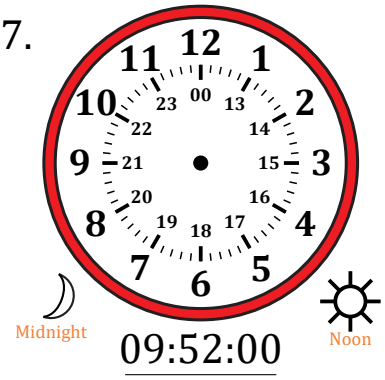

09:52:00

8. 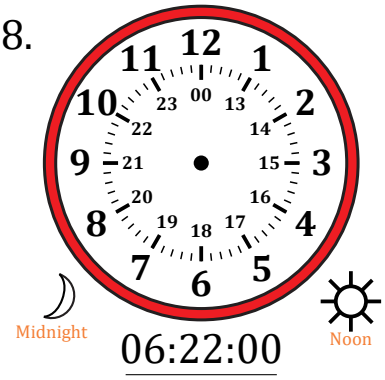

06:22:00

9. 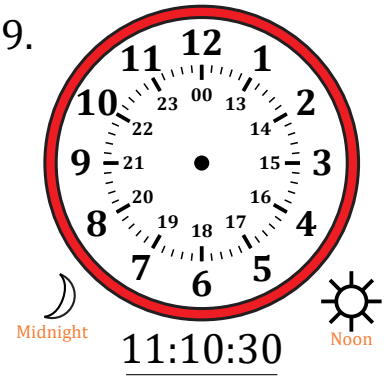

11:10:30

10. 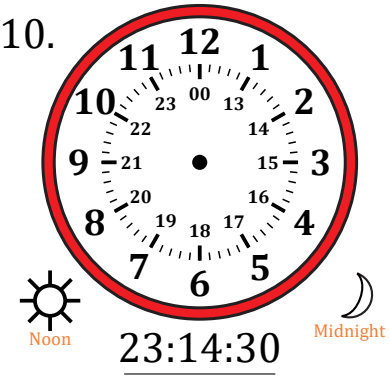

23:14:30

11. 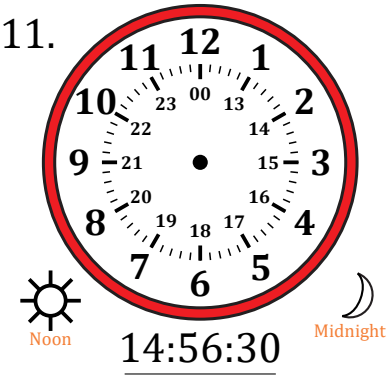

14:56:30

12. 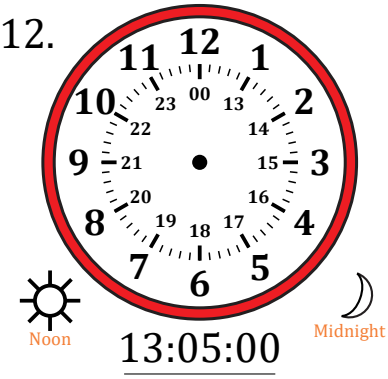

13:05:00

Sketching Time on Analog Clocks (F) Answers

Name: _____ Date: _____

Sketch each time on the clock face above it.

1.
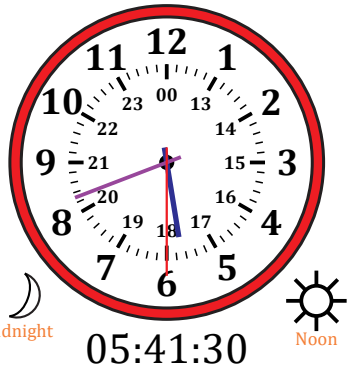

05:41:30

2.
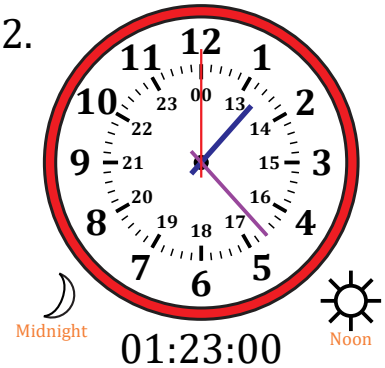

01:23:00

3.
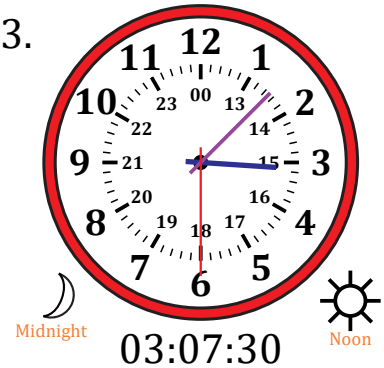

03:07:30

4.
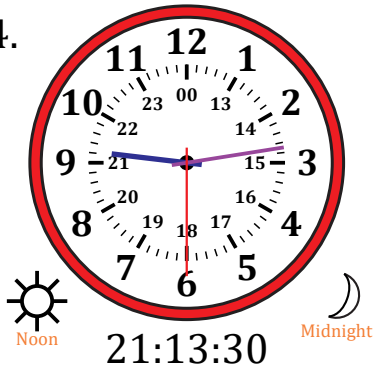

21:13:30

5.
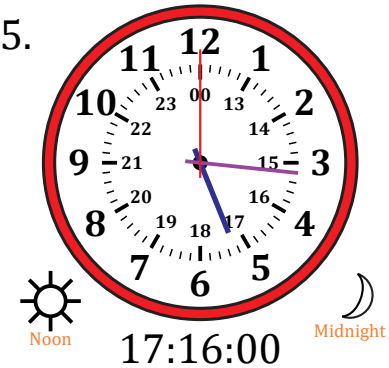

17:16:00

6.
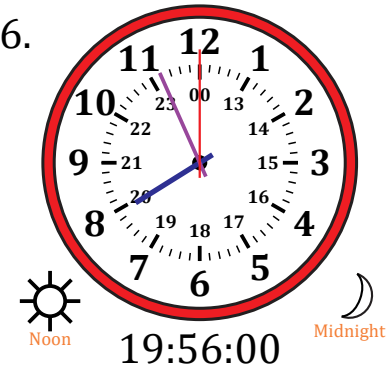

19:56:00

7.
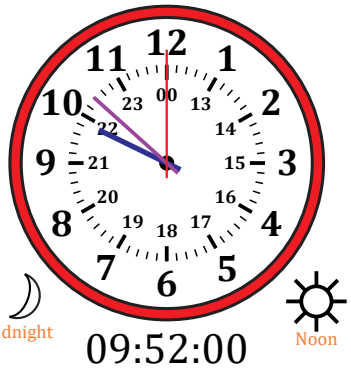

09:52:00

8.
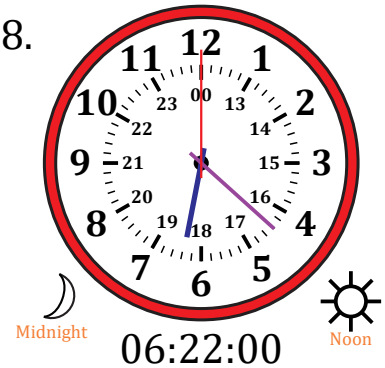

06:22:00

9.
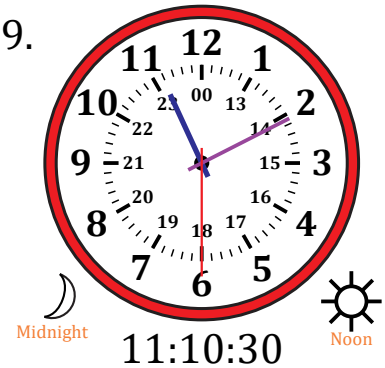

11:10:30

10.
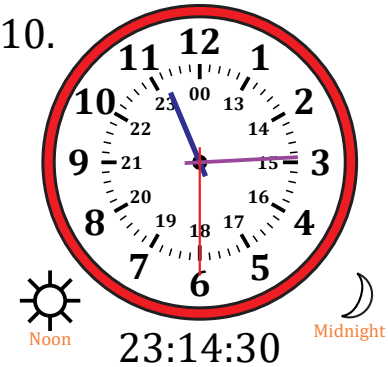

23:14:30

11.
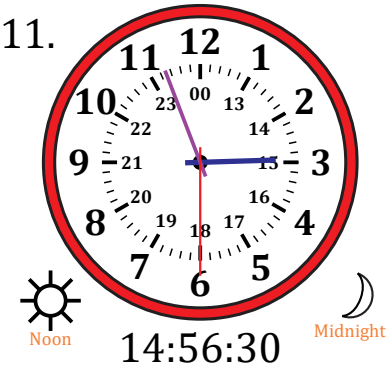

14:56:30

12.
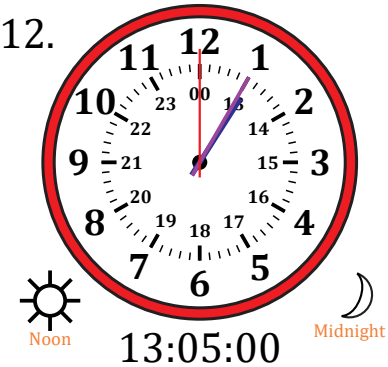

13:05:00

Sketching Time on Analog Clocks (G)

Name: _____ Date: _____

Sketch each time on the clock face above it.

1. 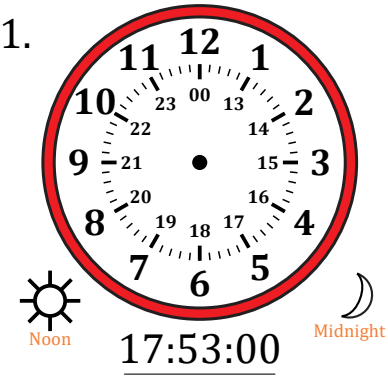

17:53:00

2. 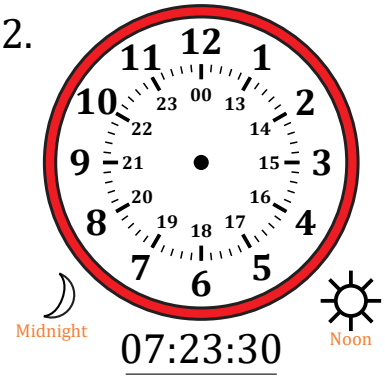

07:23:30

3. 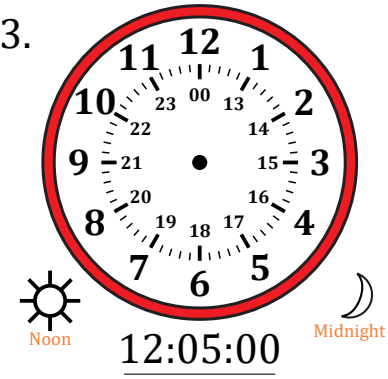

12:05:00

4. 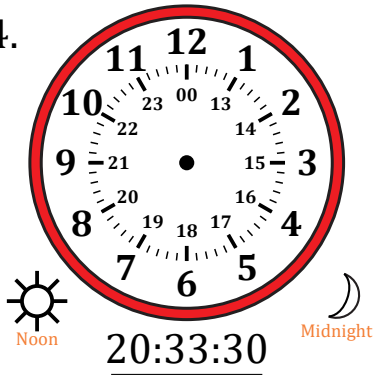

20:33:30

5. 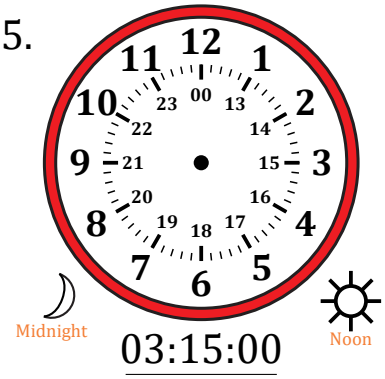

03:15:00

6. 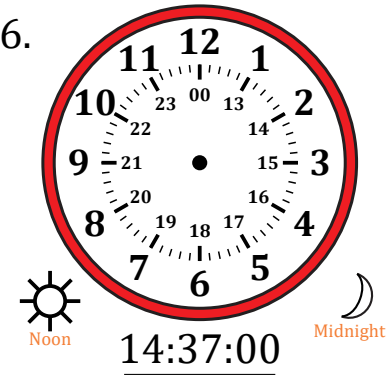

14:37:00

7. 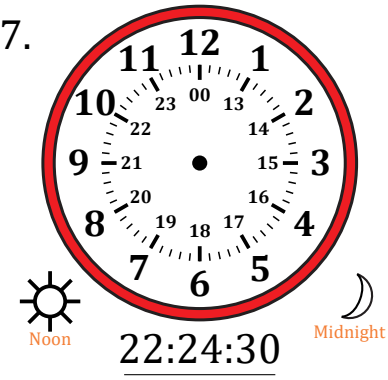

22:24:30

8. 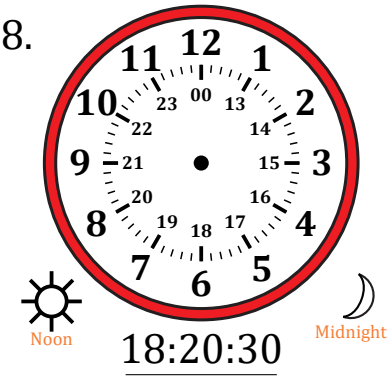

18:20:30

9. 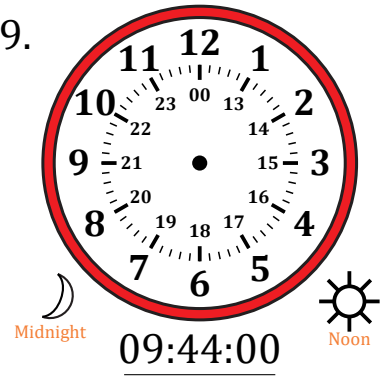

09:44:00

10. 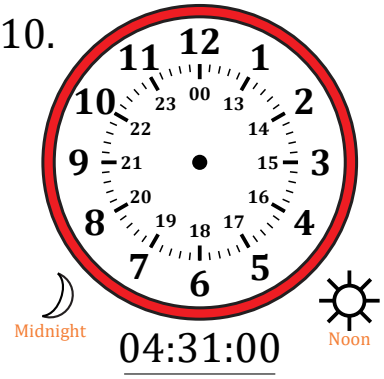

04:31:00

11. 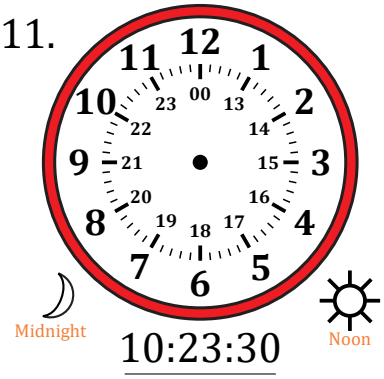

10:23:30

12. 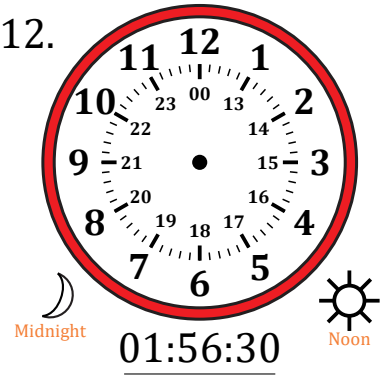

01:56:30

Sketching Time on Analog Clocks (G) Answers

Name: _____ Date: _____

Sketch each time on the clock face above it.

1.
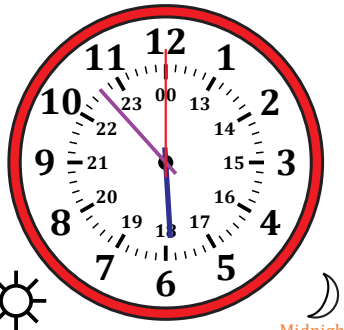

17:53:00

2.
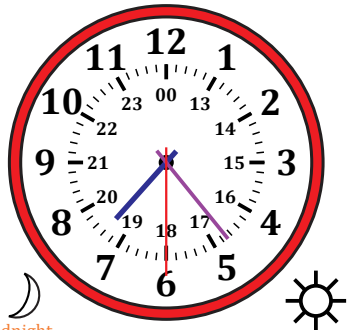

07:23:30

3.
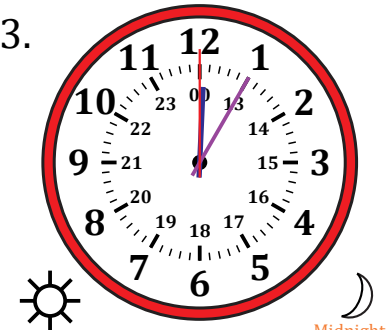

12:05:00

4.
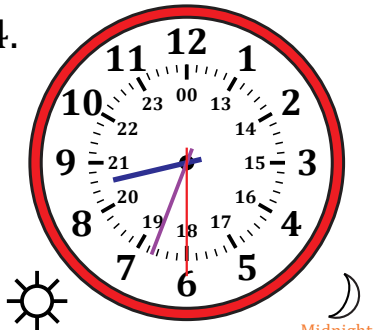

20:33:30

5.
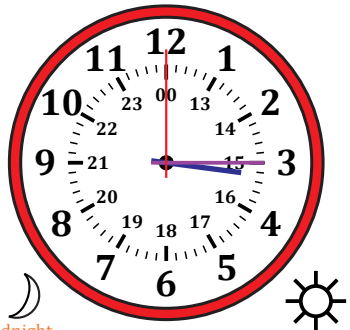

03:15:00

6.
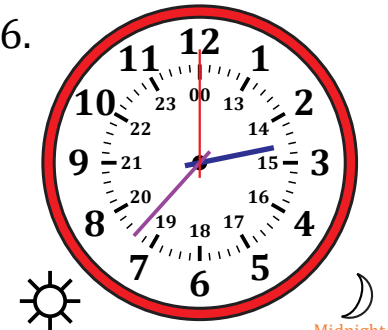

14:37:00

7.
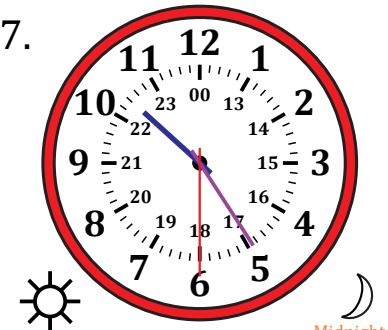

22:24:30

8.
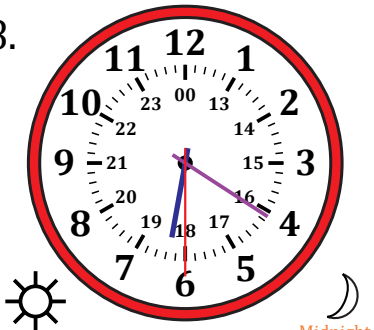

18:20:30

9.
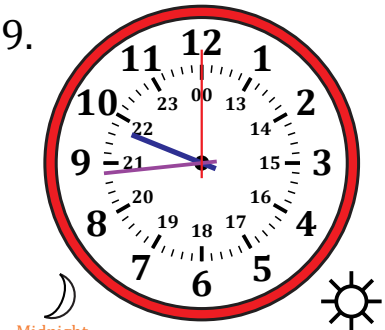

09:44:00

10.
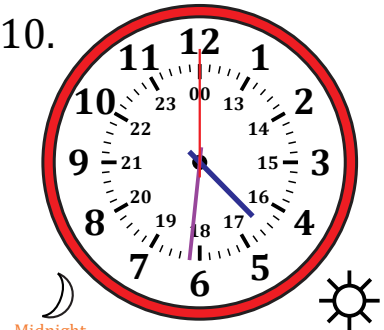

04:31:00

11.
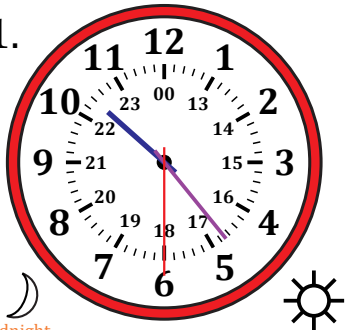

10:23:30

12.
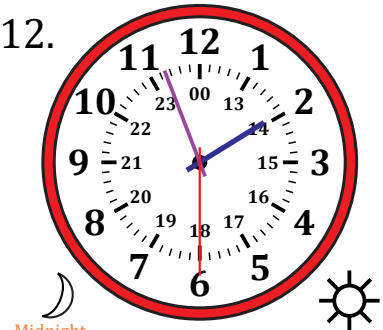

01:56:30

Sketching Time on Analog Clocks (H)

Name: _____ Date: _____

Sketch each time on the clock face above it.

1. 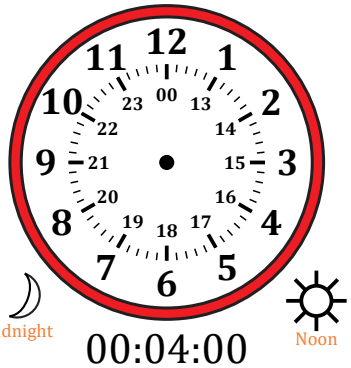

00:04:00

2. 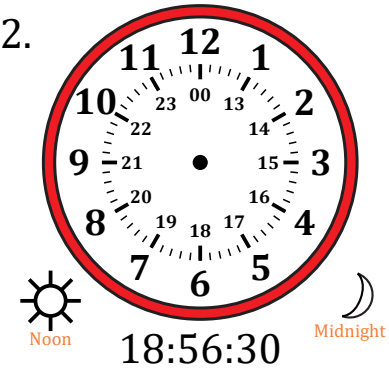

18:56:30

3. 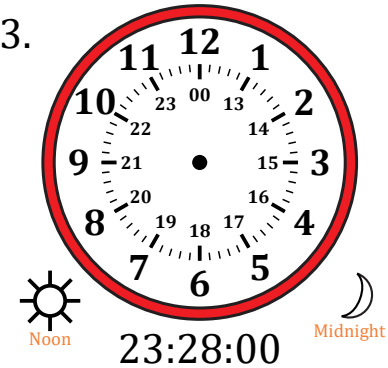

23:28:00

4. 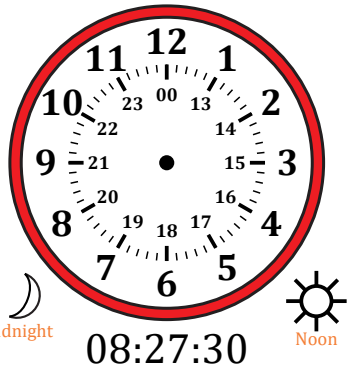

08:27:30

5. 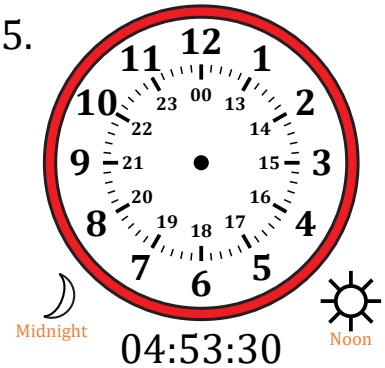

04:53:30

6. 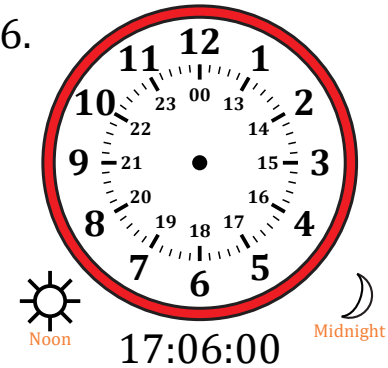

17:06:00

7. 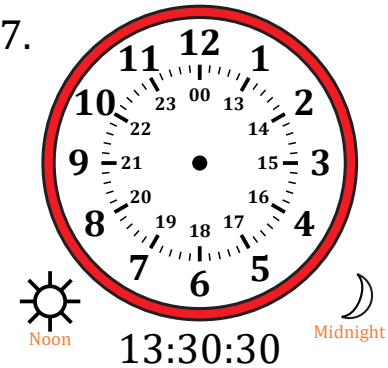

13:30:30

8. 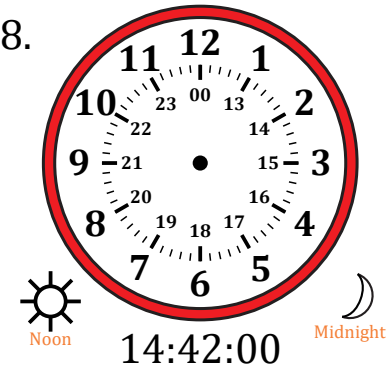

14:42:00

9. 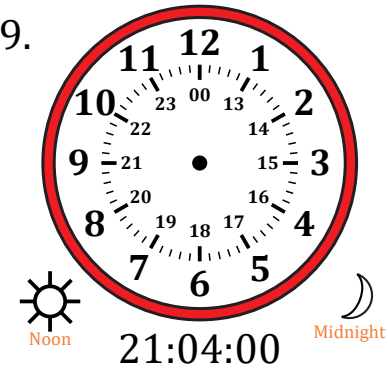

21:04:00

10. 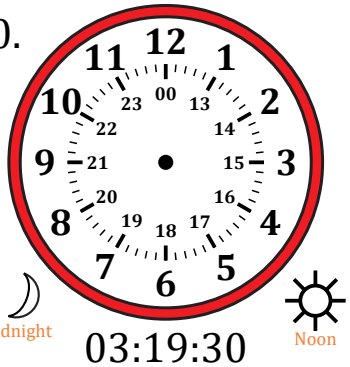

03:19:30

11. 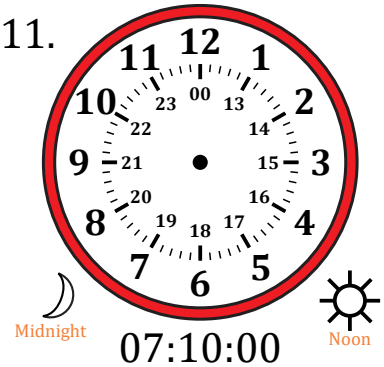

07:10:00

12. 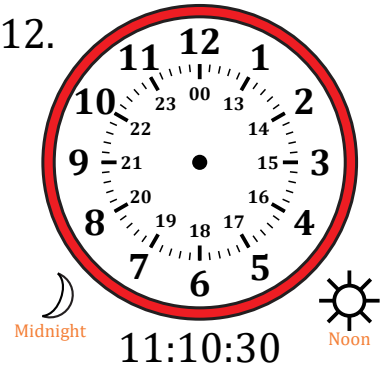

11:10:30

Sketching Time on Analog Clocks (H) Answers

Name: _____ Date: _____

Sketch each time on the clock face above it.

1.
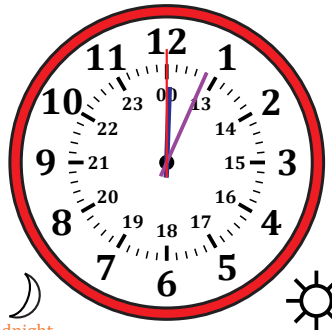

00:04:00

2.
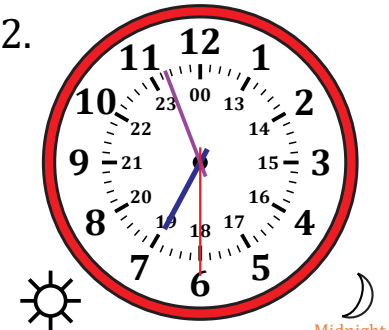

18:56:30

3.
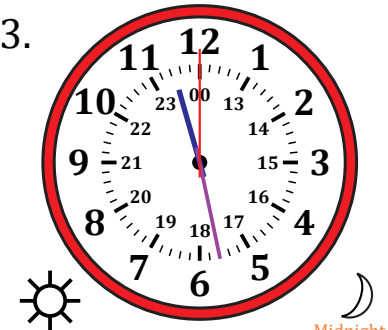

23:28:00

4.
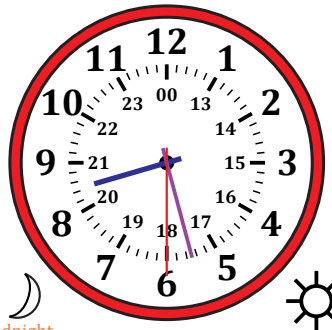

08:27:30

5.
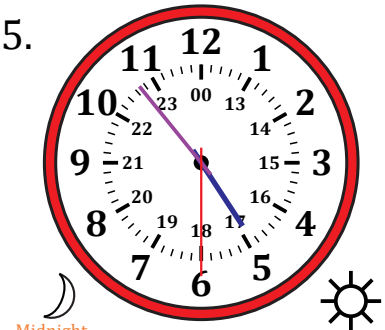

04:53:30

6.
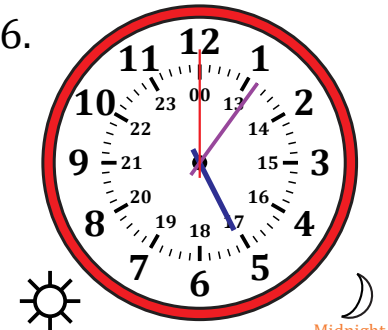

17:06:00

7.
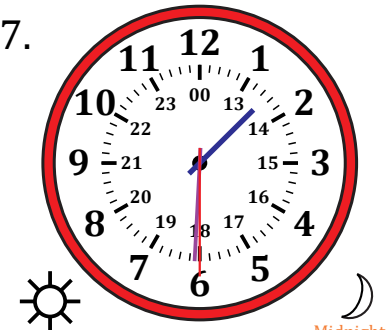

13:30:30

8.
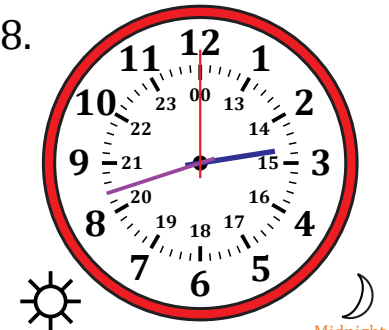

14:42:00

9.
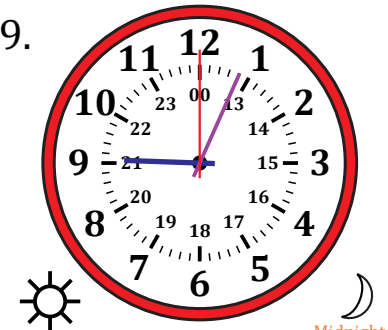

21:04:00

10.
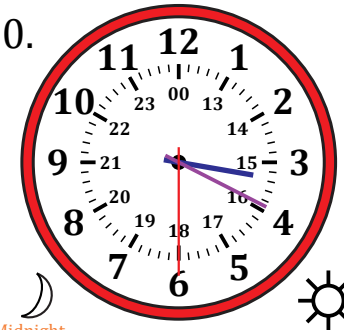

03:19:30

11.
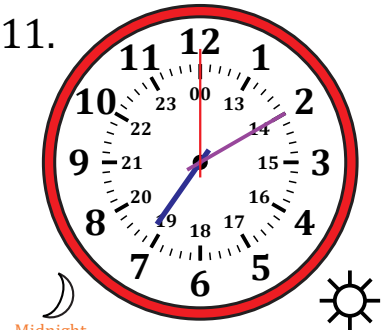

07:10:00

12.
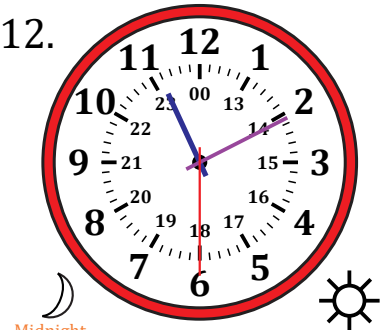

11:10:30

Sketching Time on Analog Clocks (I)

Name: _____ Date: _____

Sketch each time on the clock face above it.

1. 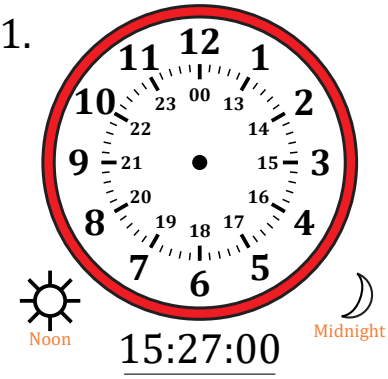

15:27:00

2. 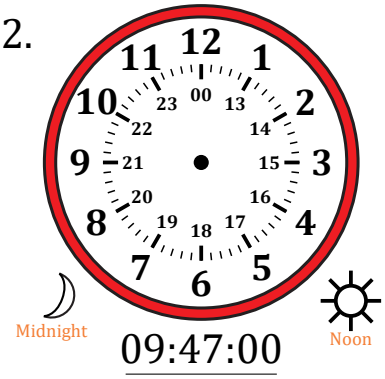

09:47:00

3. 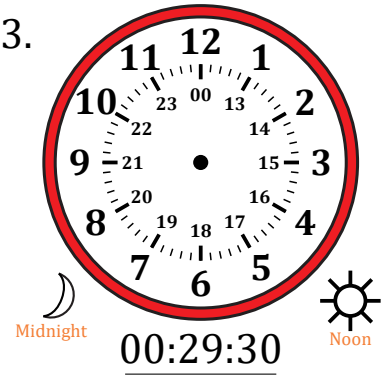

00:29:30

4. 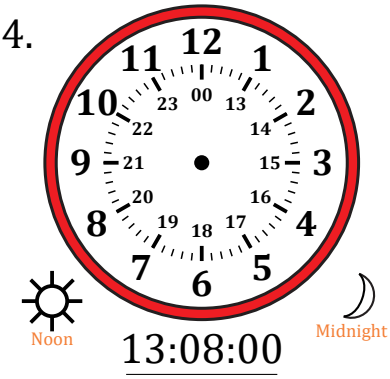

13:08:00

5. 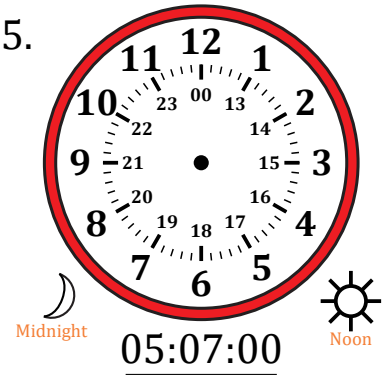

05:07:00

6. 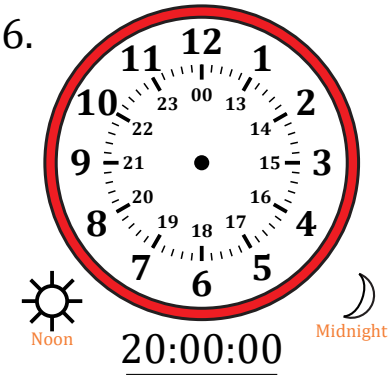

20:00:00

7. 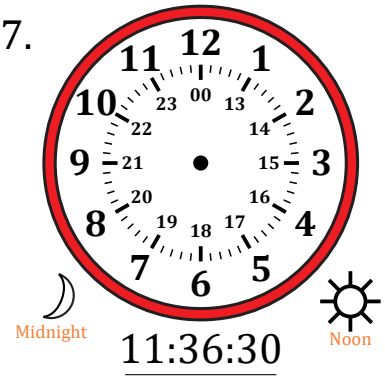

11:36:30

8. 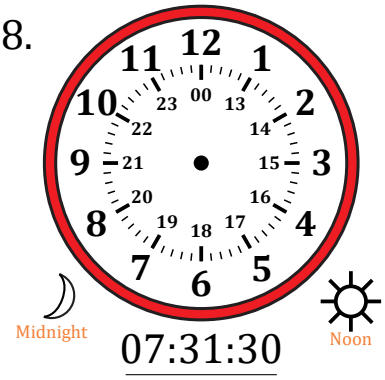

07:31:30

9. 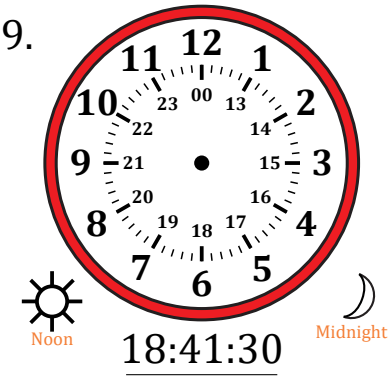

18:41:30

10. 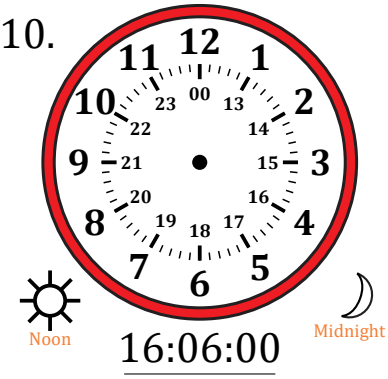

16:06:00

11. 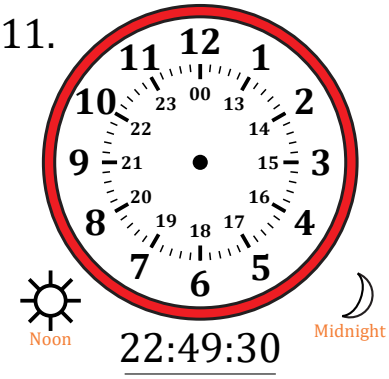

22:49:30

12. 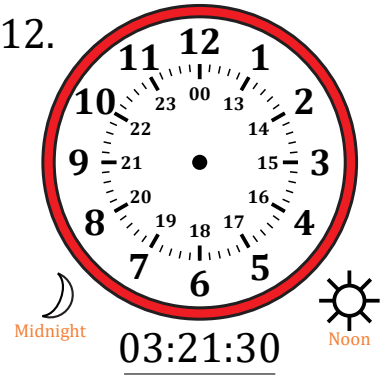

03:21:30

Sketching Time on Analog Clocks (I) Answers

Name: _____ Date: _____

Sketch each time on the clock face above it.

1. 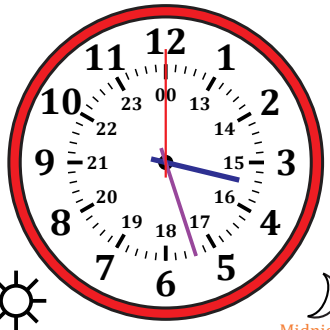

15:27:00

2. 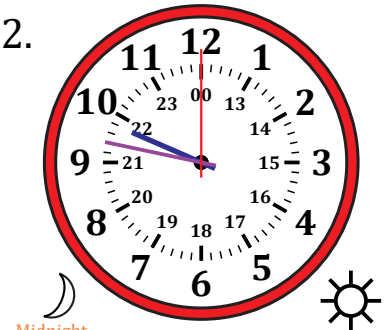

09:47:00

3. 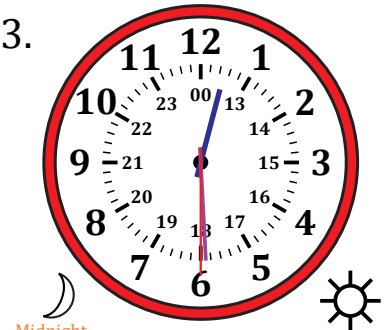

00:29:30

4. 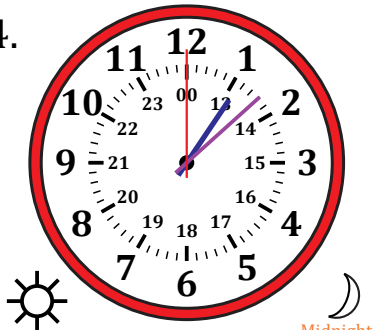

13:08:00

5. 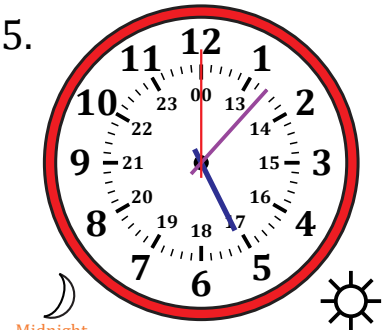

05:07:00

6. 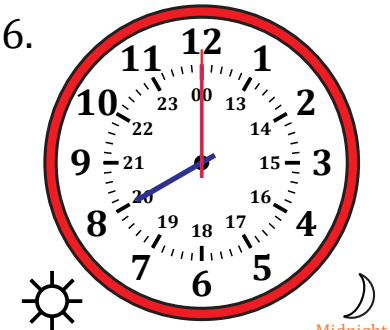

20:00:00

7. 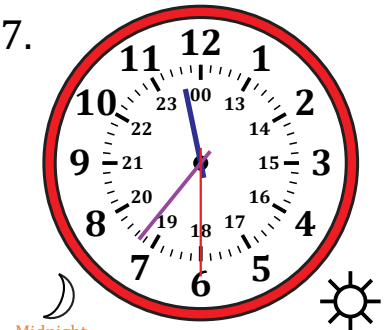

11:36:30

8. 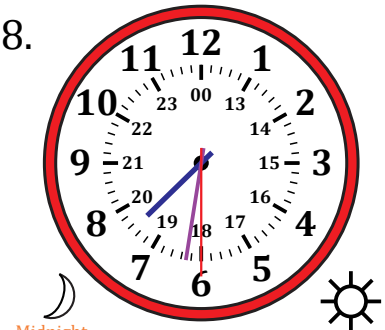

07:31:30

9. 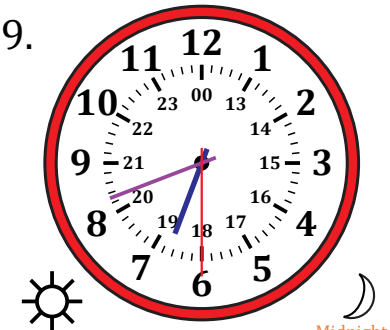

18:41:30

10. 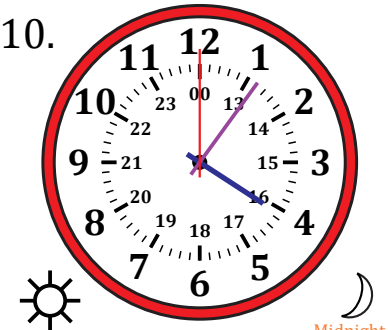

16:06:00

11. 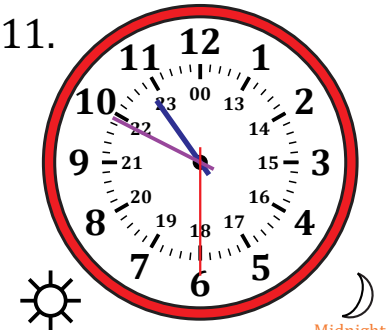

22:49:30

12. 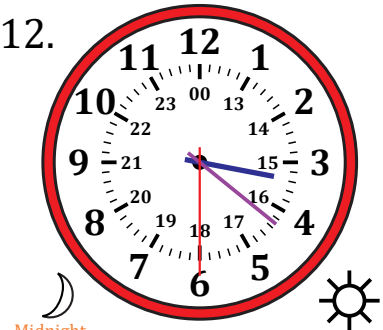

03:21:30

Sketching Time on Analog Clocks (J)

Name: _____ Date: _____

Sketch each time on the clock face above it.

1. 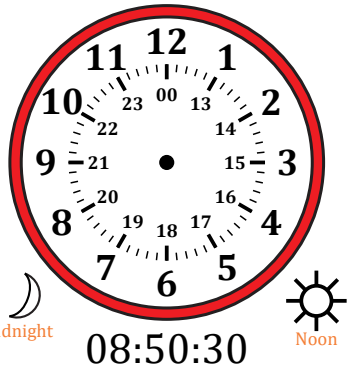

08:50:30

2. 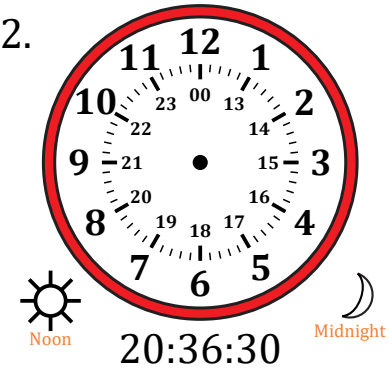

20:36:30

3. 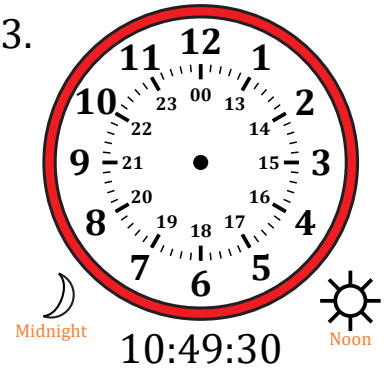

10:49:30

4. 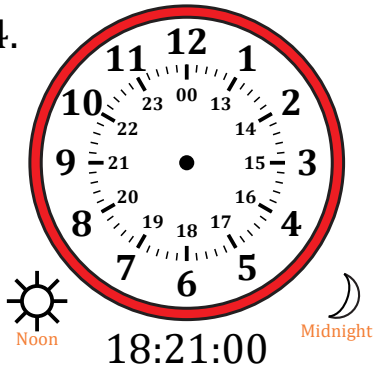

18:21:00

5. 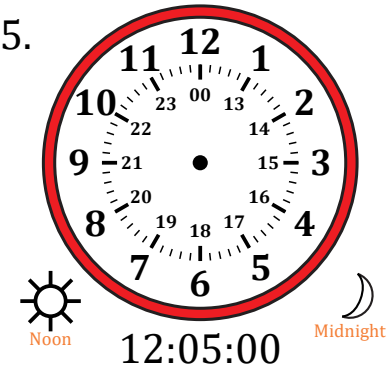

12:05:00

6. 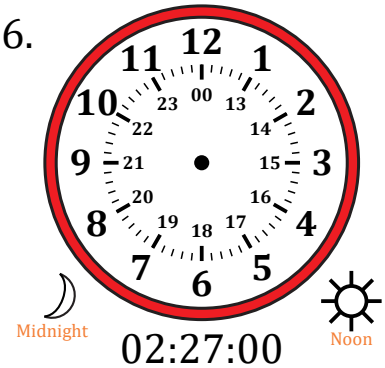

02:27:00

7. 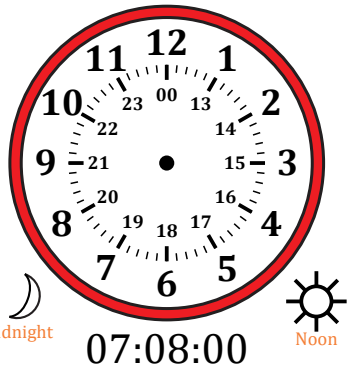

07:08:00

8. 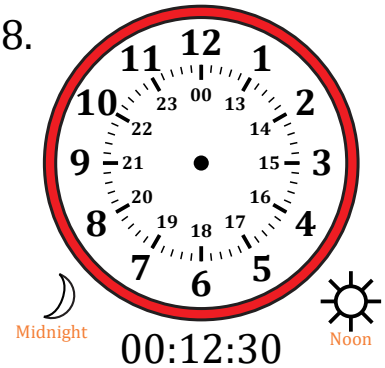

00:12:30

9. 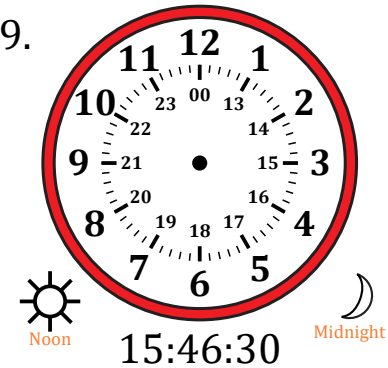

15:46:30

10. 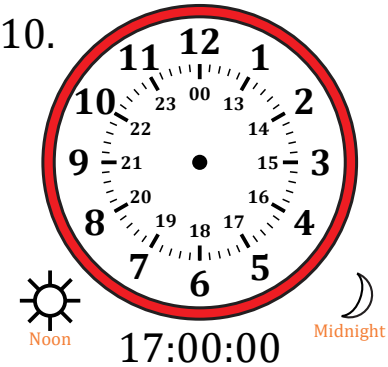

17:00:00

11. 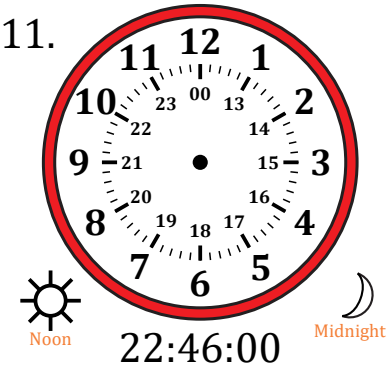

22:46:00

12. 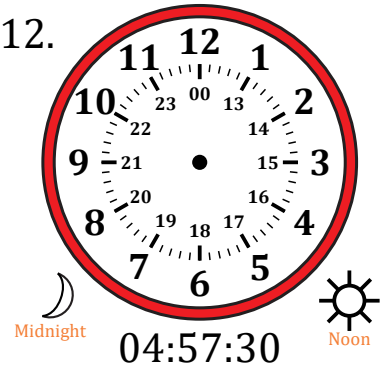

04:57:30

Sketching Time on Analog Clocks (J) Answers

Name: _____ Date: _____

Sketch each time on the clock face above it.

1. 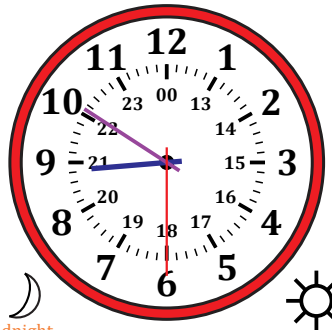

08:50:30

2. 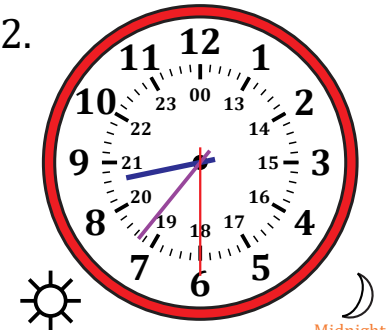

20:36:30

3. 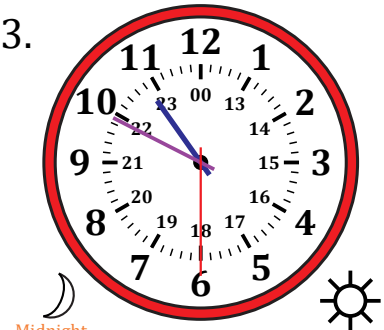

10:49:30

4. 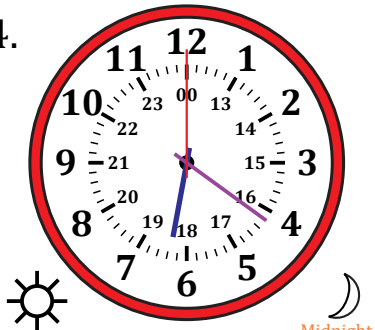

18:21:00

5. 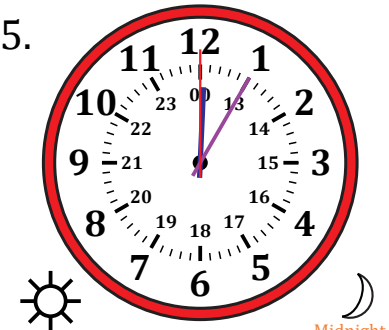

12:05:00

6. 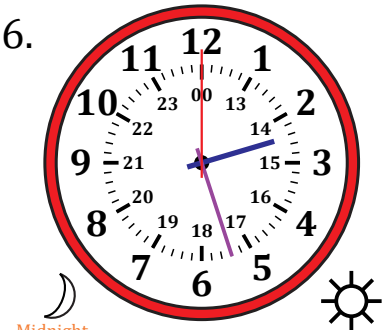

02:27:00

7. 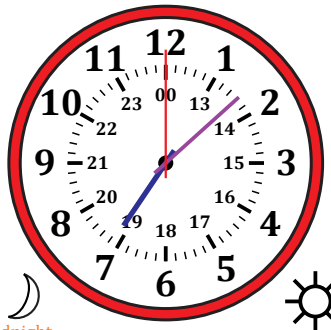

07:08:00

8. 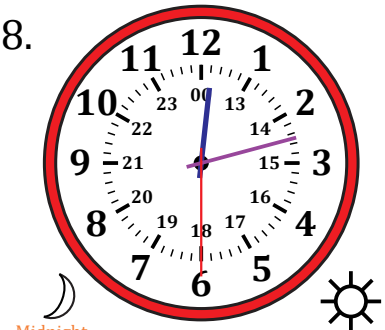

00:12:30

9. 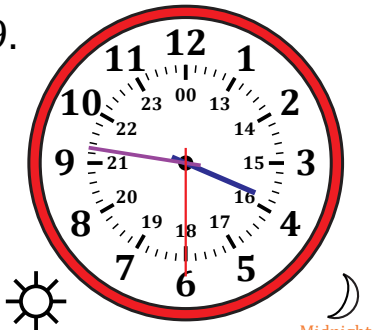

15:46:30

10. 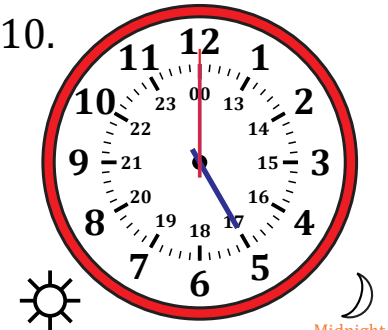

17:00:00

11. 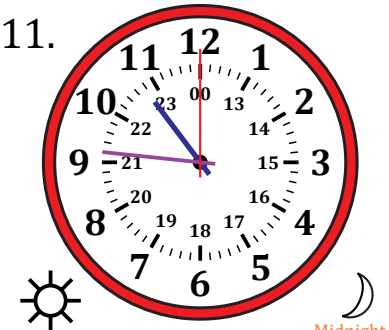

22:46:00

12. 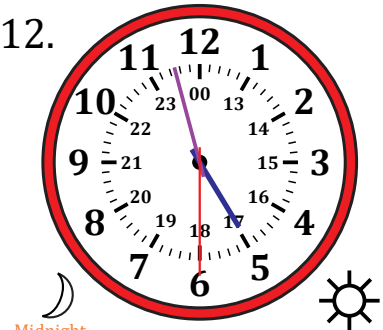

04:57:30