Sketching Time on Analog Clocks (J)

Name: _____ Date: _____

Sketch each time on the clock face above it.

1. 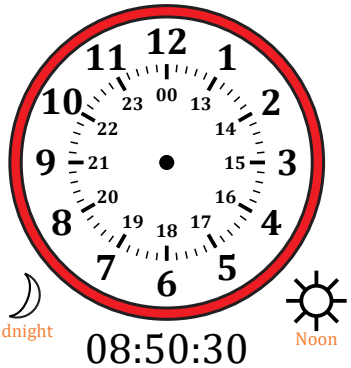

08:50:30

2. 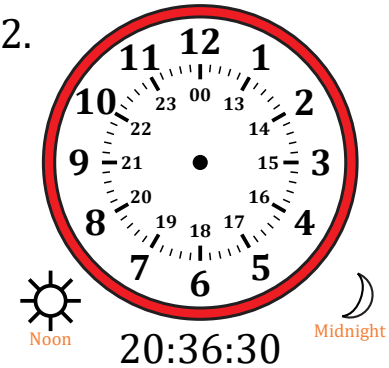

20:36:30

3. 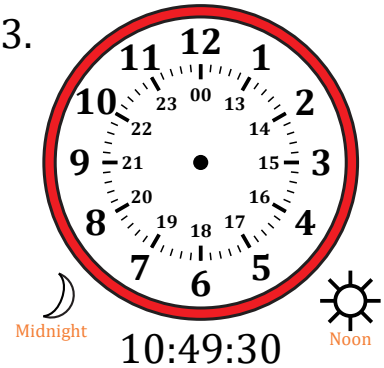

10:49:30

4. 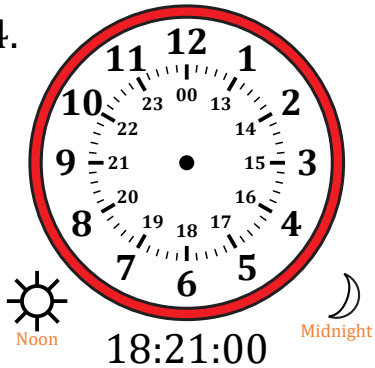

18:21:00

5. 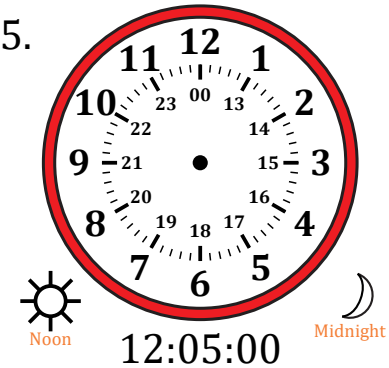

12:05:00

6. 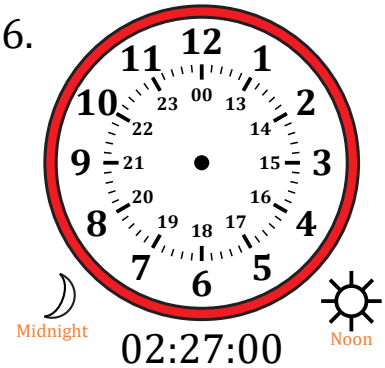

02:27:00

7. 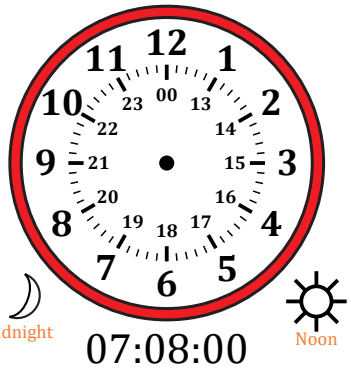

07:08:00

8. 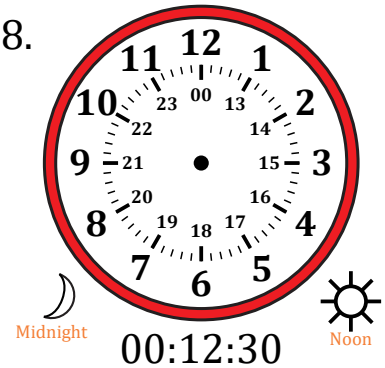

00:12:30

9. 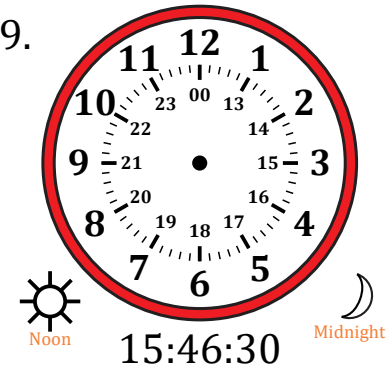

15:46:30

10. 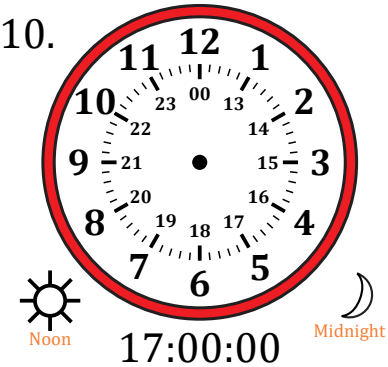

17:00:00

11. 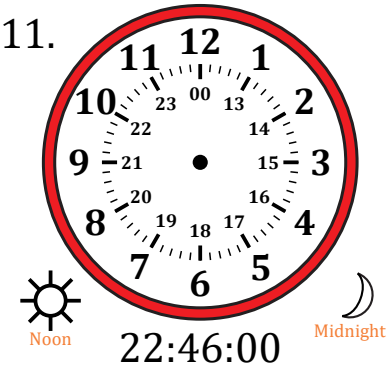

22:46:00

12. 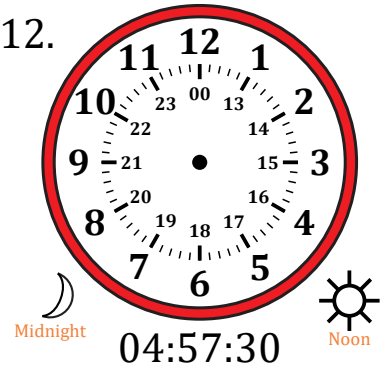

04:57:30

Sketching Time on Analog Clocks (J) Answers

Name: _____ Date: _____

Sketch each time on the clock face above it.

1. 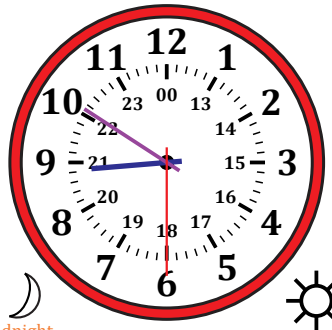

08:50:30

2. 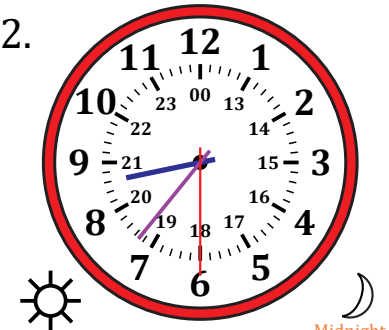

20:36:30

3. 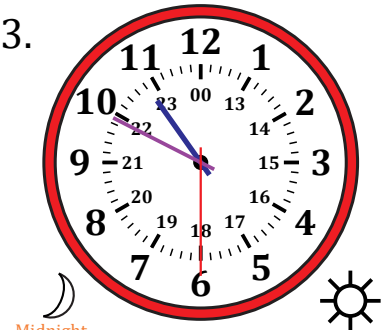

10:49:30

4. 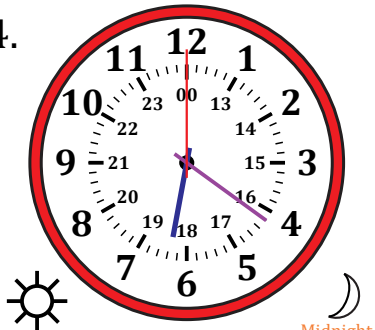

18:21:00

5. 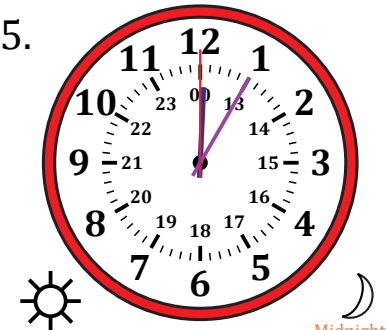

12:05:00

6. 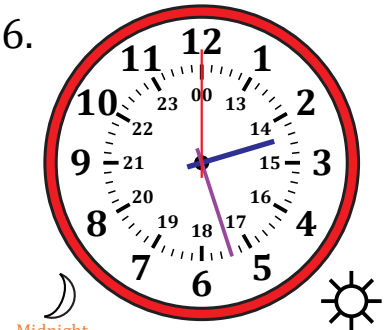

02:27:00

7. 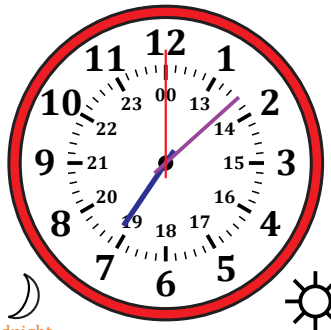

07:08:00

8. 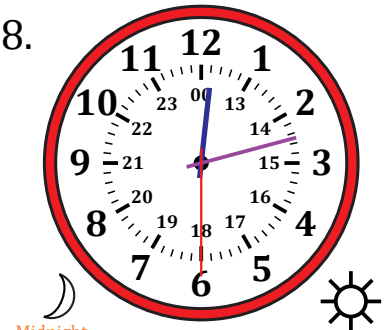

00:12:30

9. 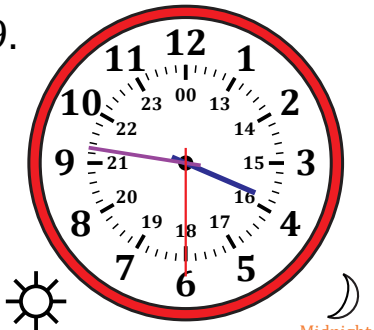

15:46:30

10. 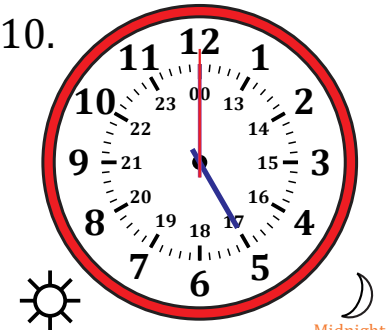

17:00:00

11. 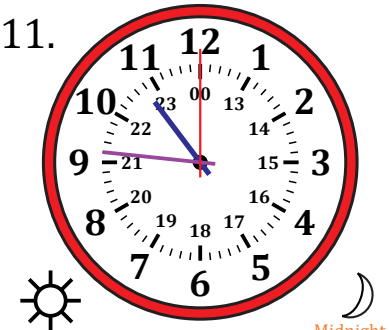

22:46:00

12. 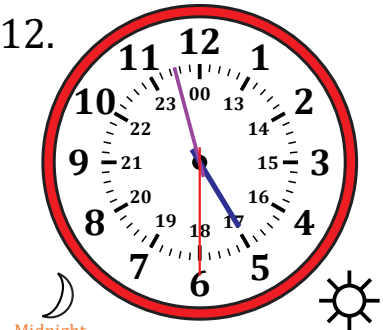

04:57:30