Sketching Time on Analog Clocks (H)

Name: _____ Date: _____

Sketch each time on the clock face above it.

1. 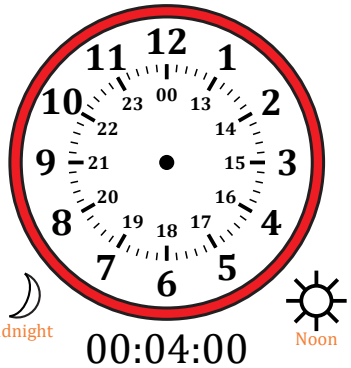

00:04:00

2. 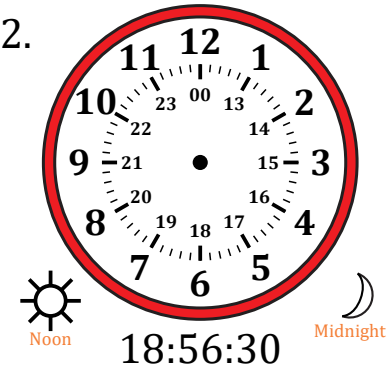

18:56:30

3. 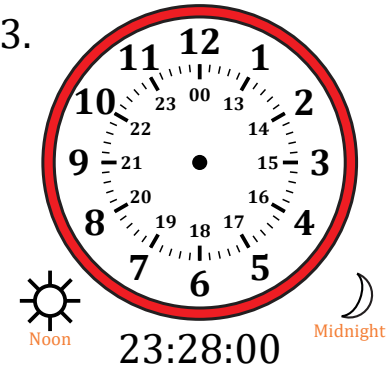

23:28:00

4. 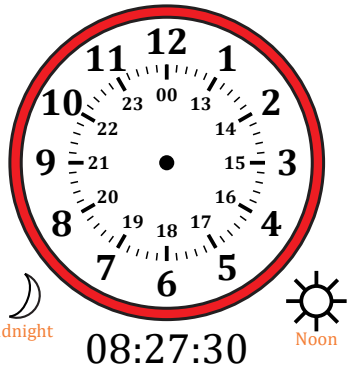

08:27:30

5. 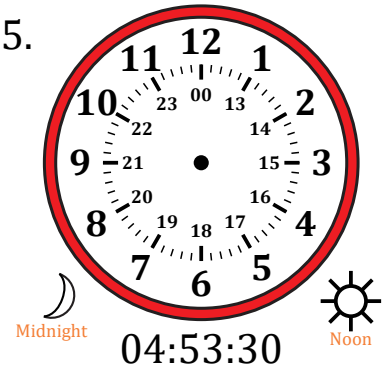

04:53:30

6. 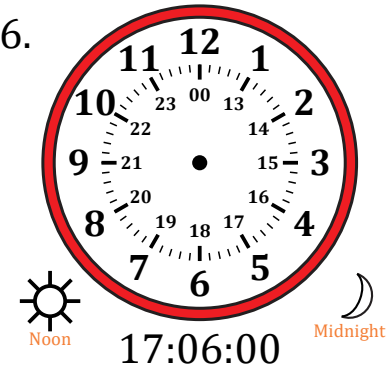

17:06:00

7. 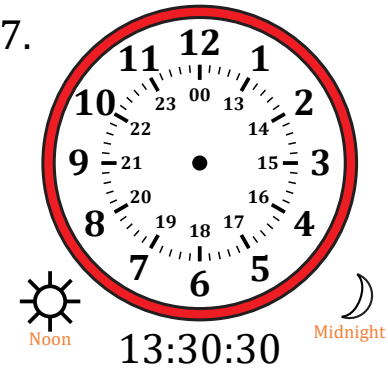

13:30:30

8. 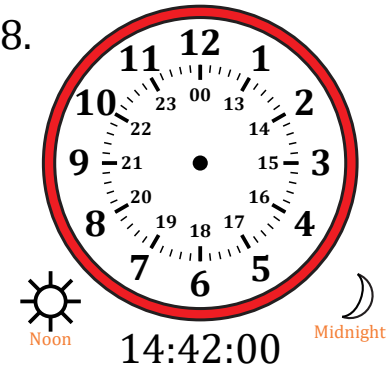

14:42:00

9. 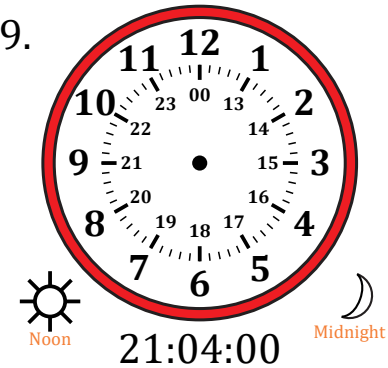

21:04:00

10. 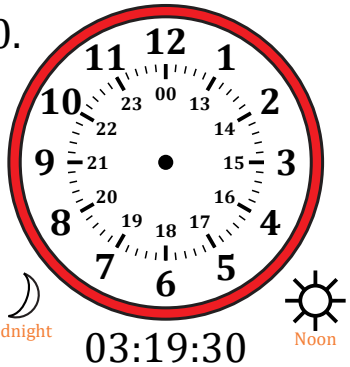

03:19:30

11. 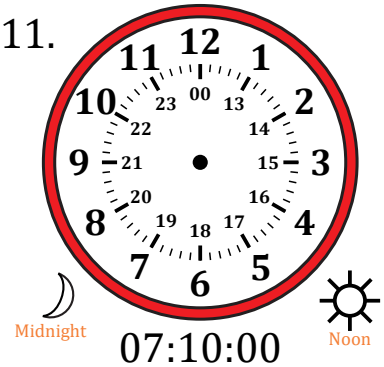

07:10:00

12. 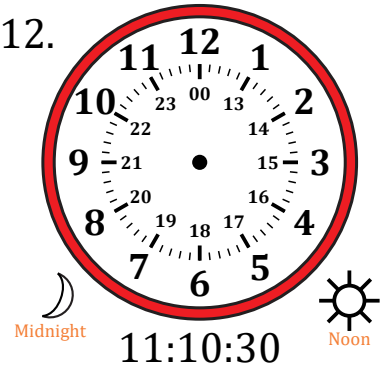

11:10:30

Sketching Time on Analog Clocks (H) Answers

Name: _____ Date: _____

Sketch each time on the clock face above it.

1.
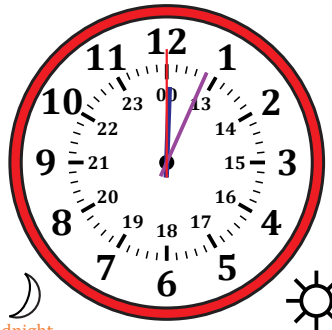

00:04:00

2.
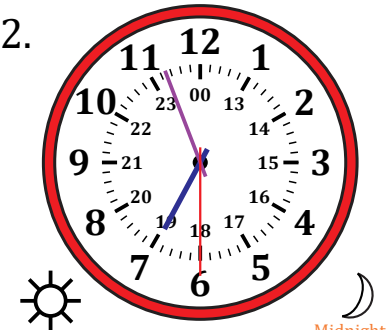

18:56:30

3.
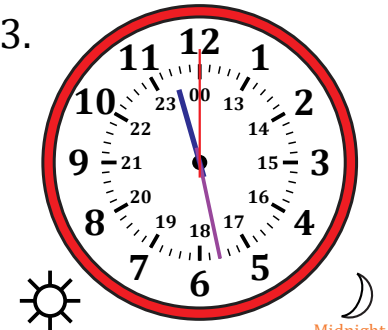

23:28:00

4.
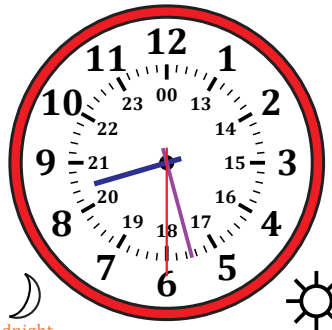

08:27:30

5.
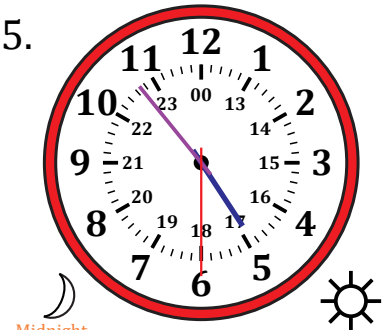

04:53:30

6.
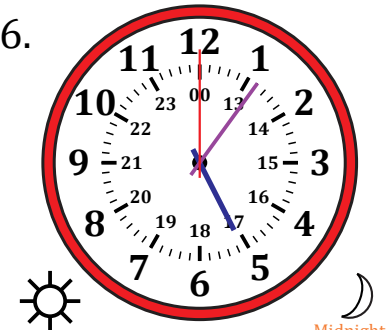

17:06:00

7.
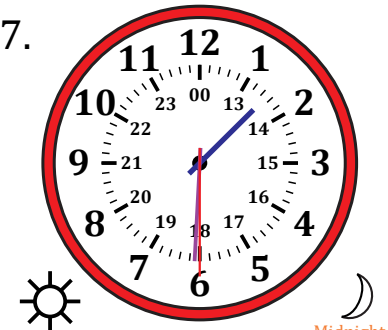

13:30:30

8.
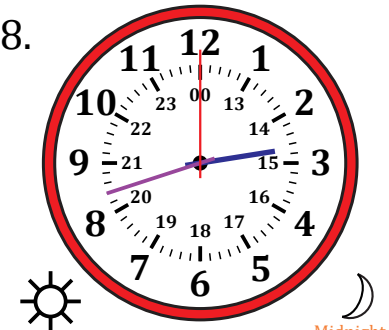

14:42:00

9.
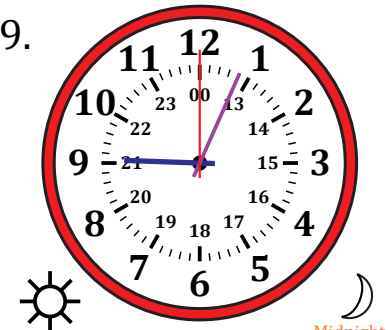

21:04:00

10.
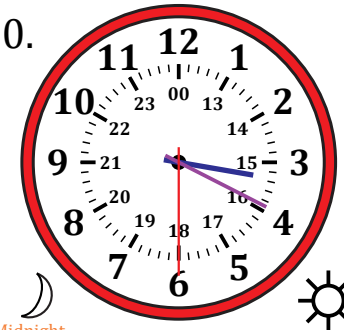

03:19:30

11.
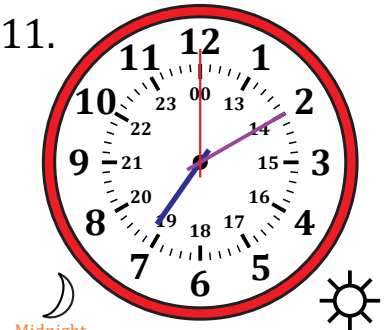

07:10:00

12.
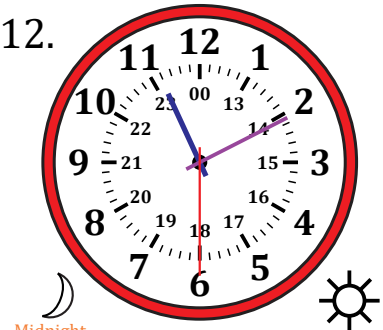

11:10:30