Sketching Time on Analog Clocks (F)

Name: _____ Date: _____

Sketch each time on the clock face above it.

1. 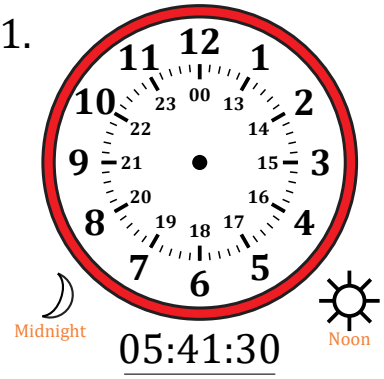

05:41:30

2. 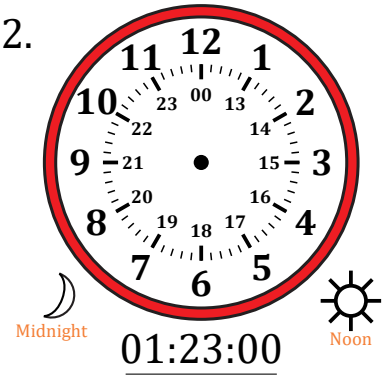

01:23:00

3. 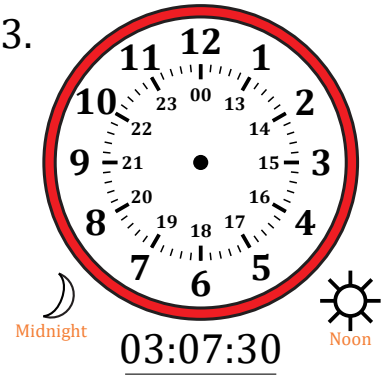

03:07:30

4. 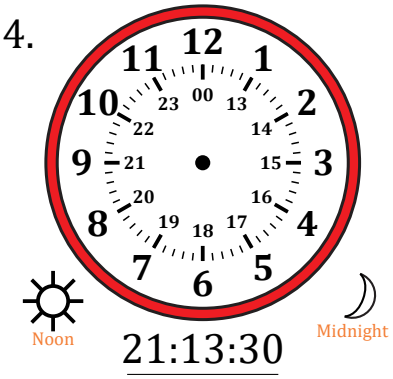

21:13:30

5. 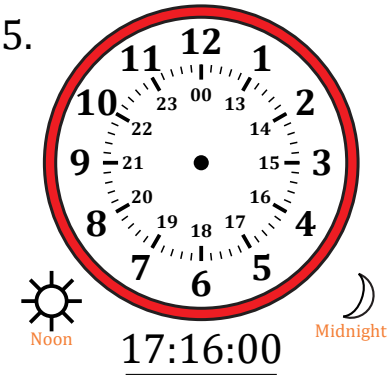

17:16:00

6. 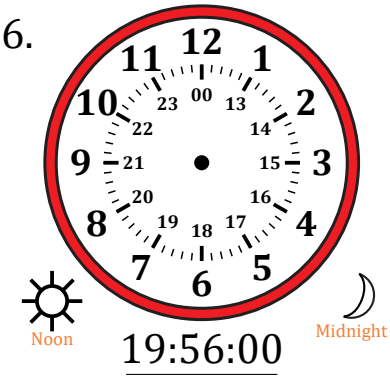

19:56:00

7. 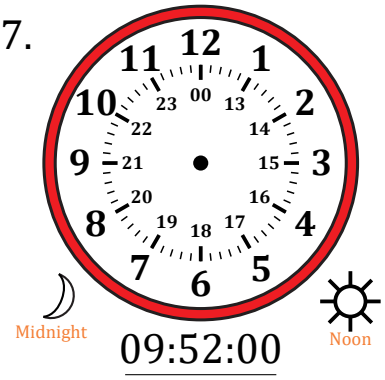

09:52:00

8. 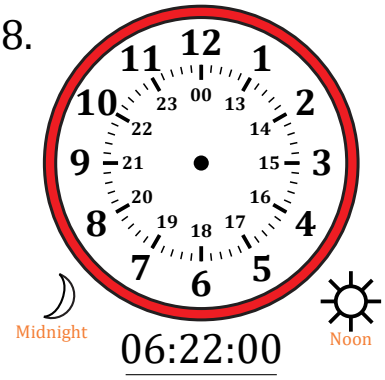

06:22:00

9. 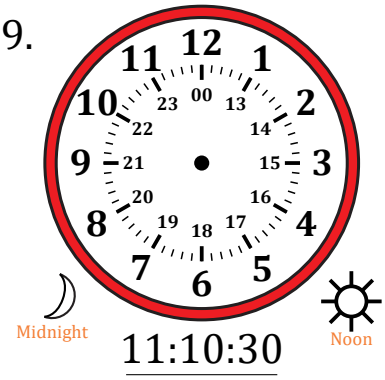

11:10:30

10. 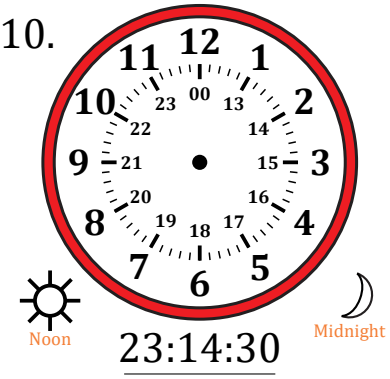

23:14:30

11. 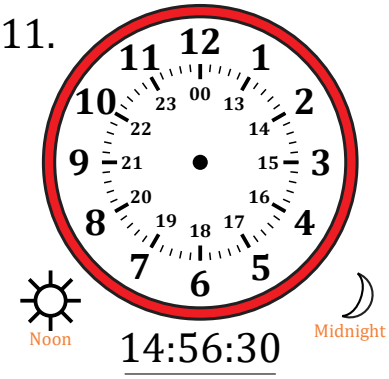

14:56:30

12. 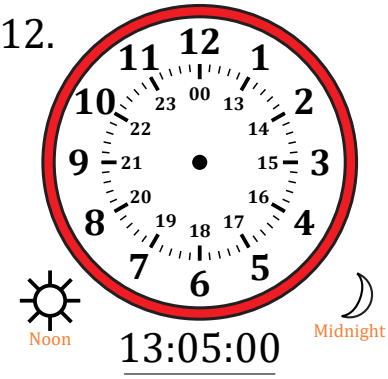

13:05:00

Sketching Time on Analog Clocks (F) Answers

Name: _____ Date: _____

Sketch each time on the clock face above it.

1.
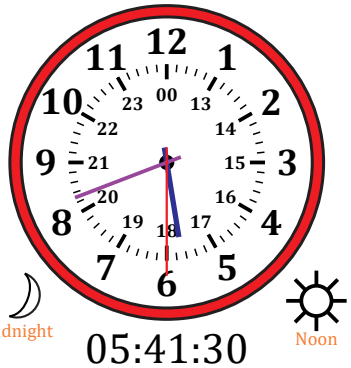

05:41:30

2.
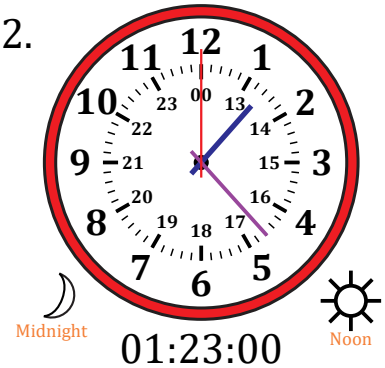

01:23:00

3.
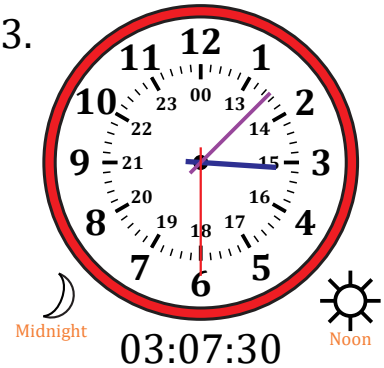

03:07:30

4.
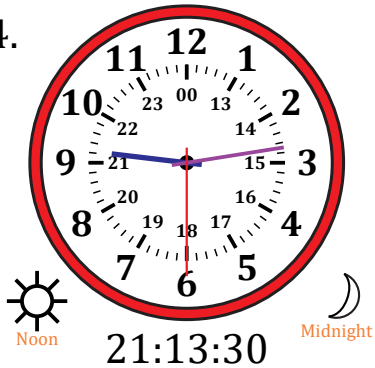

21:13:30

5.
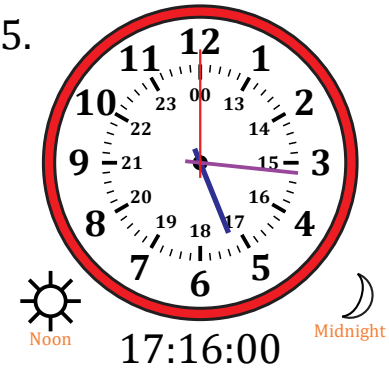

17:16:00

6.
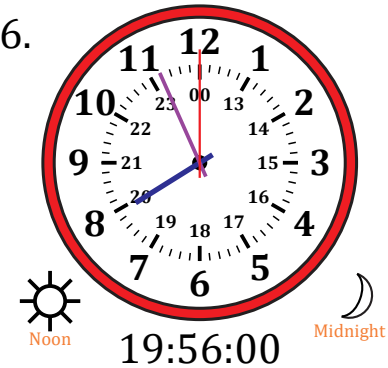

19:56:00

7.
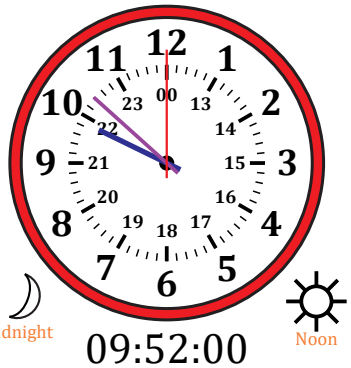

09:52:00

8.
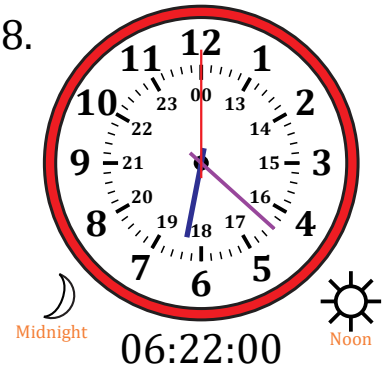

06:22:00

9.
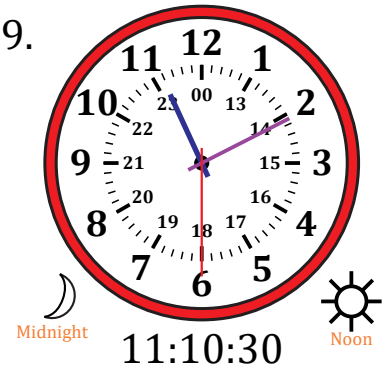

11:10:30

10.
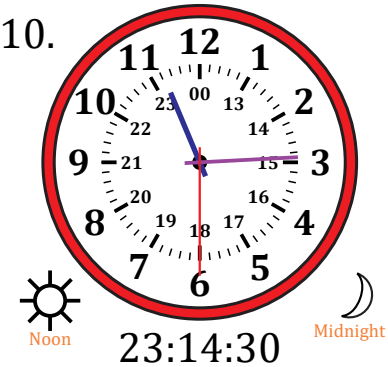

23:14:30

11.
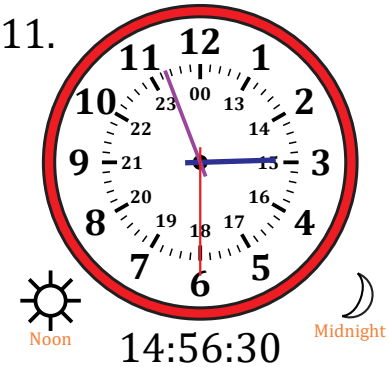

14:56:30

12.
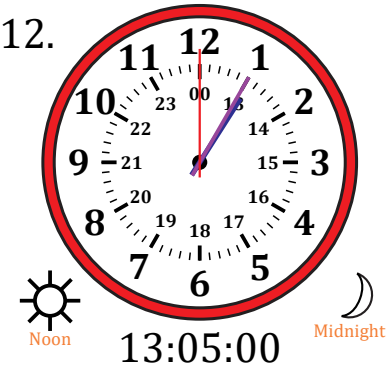

13:05:00