Sketching Time on Analog Clocks (C)

Name: _____ Date: _____

Sketch each time on the clock face above it.

1. 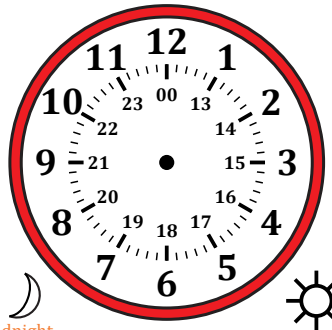

11:59:30

2. 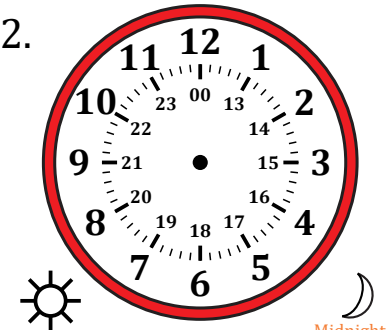

17:59:30

3. 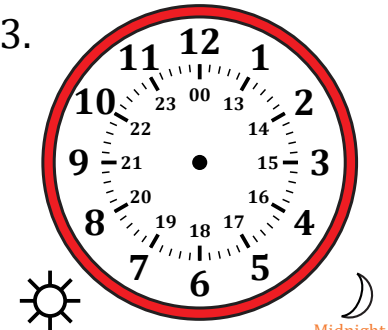

14:45:00

4. 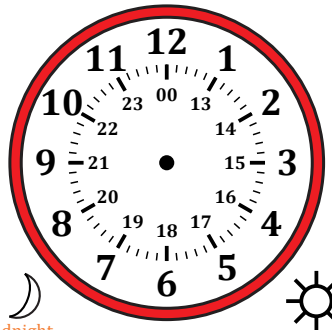

02:15:00

5. 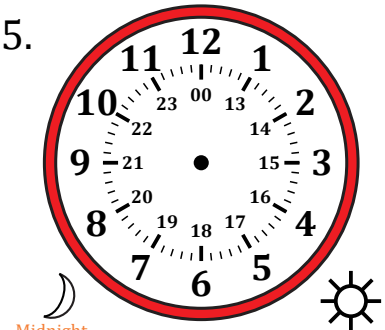

00:34:00

6. 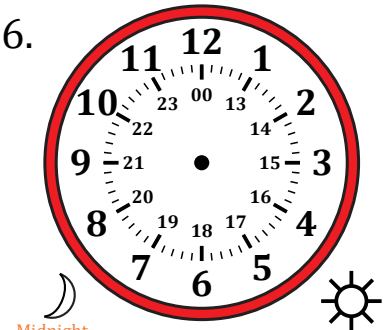

04:27:00

7. 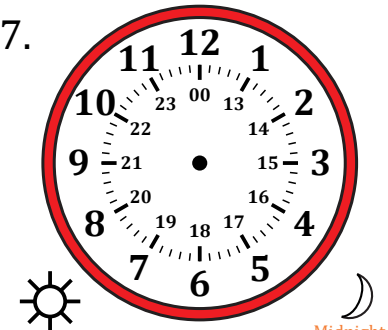

20:31:30

8. 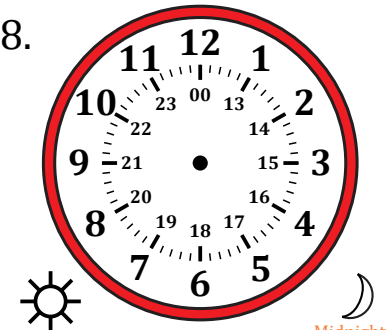

19:51:00

9. 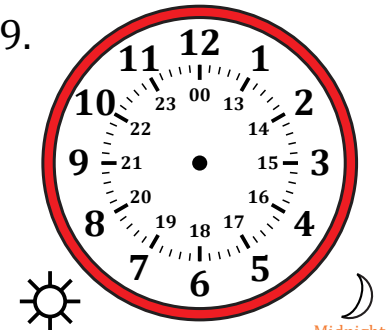

13:32:30

10. 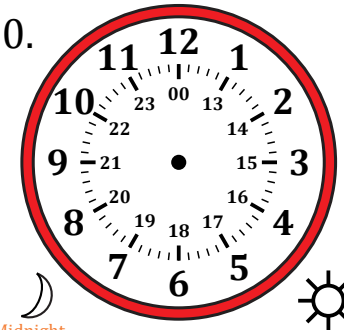

07:15:30

11. 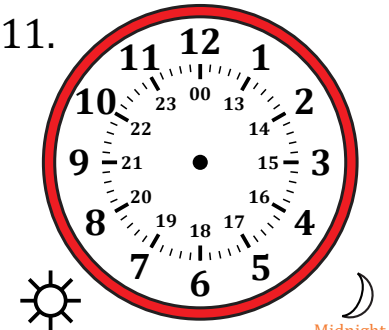

23:23:00

12. 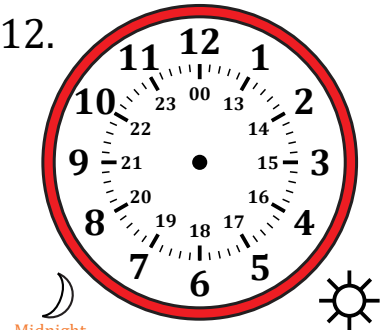

08:46:30