Sketching Time on Analog Clocks (D)

Name: _____ Date: _____

Sketch each time on the clock face above it.

1.

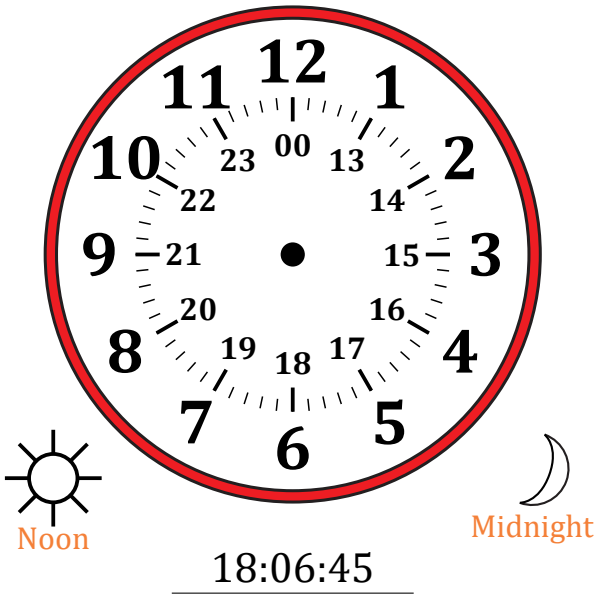

18:06:45

2.

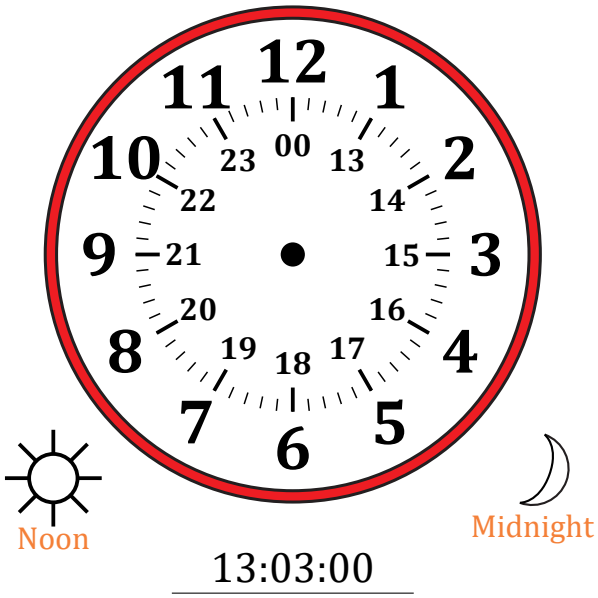

13:03:00

3.

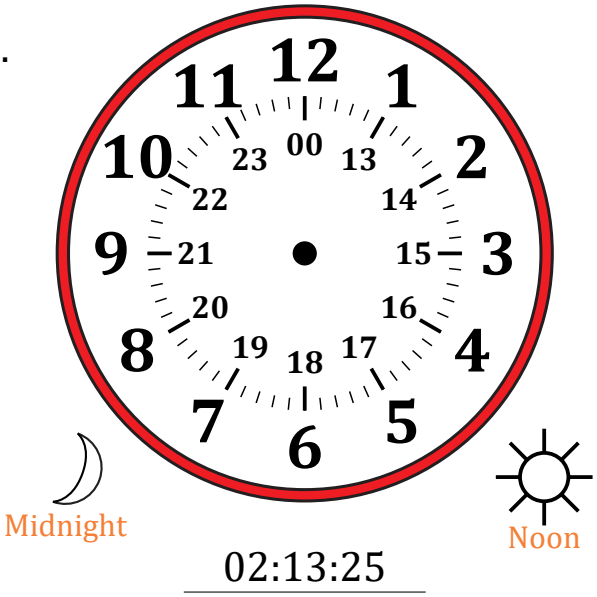

02:13:25

4.

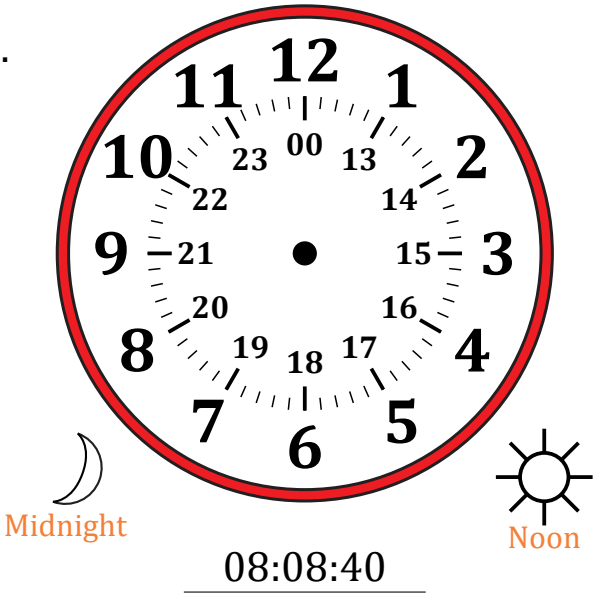

08:08:40

Sketching Time on Analog Clocks (D) Answers

Name: _____ Date: _____

Sketch each time on the clock face above it.

1.

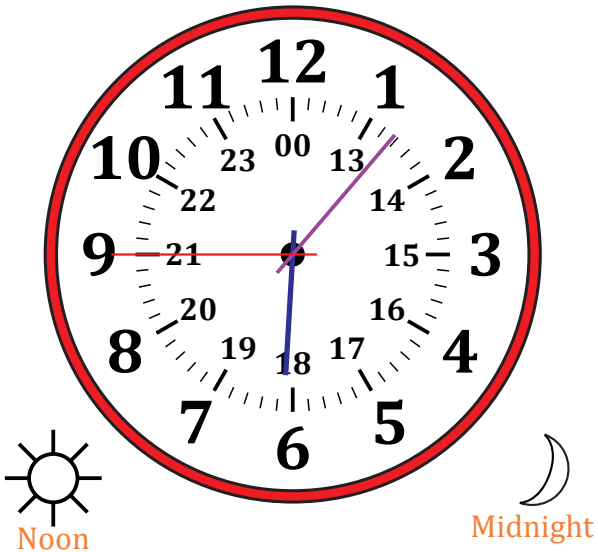

18:06:45

2.

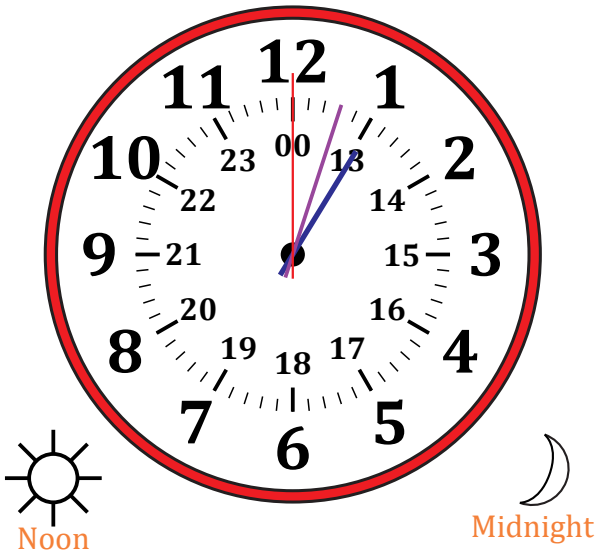

13:03:00

3.

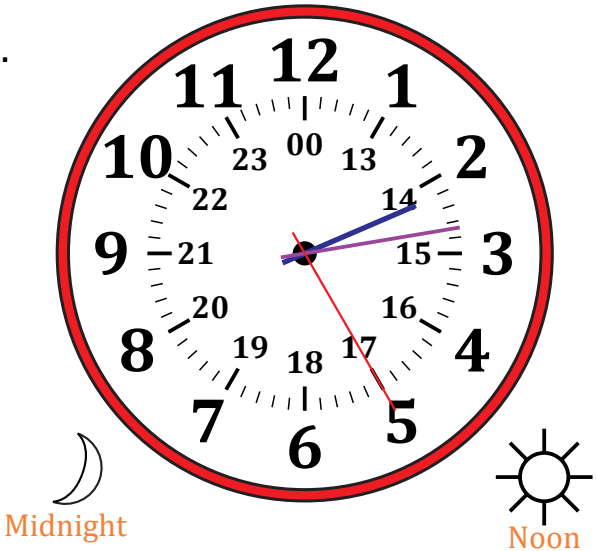

02:13:25

4.

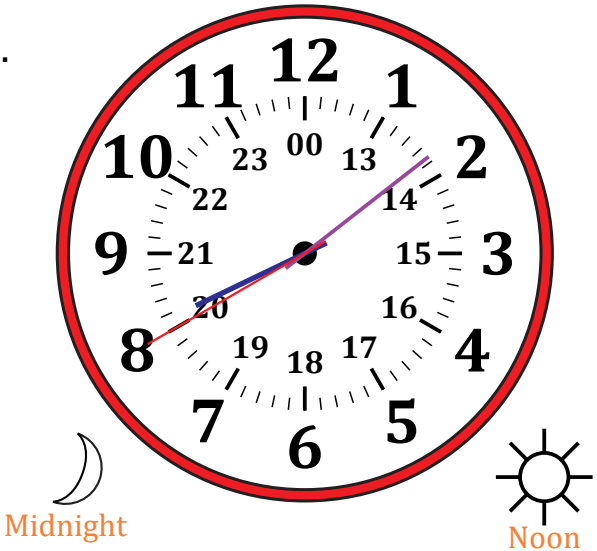

08:08:40