Sketching Time on Analog Clocks (C)

Name: _____ Date: _____

Sketch each time on the clock face above it.

1.

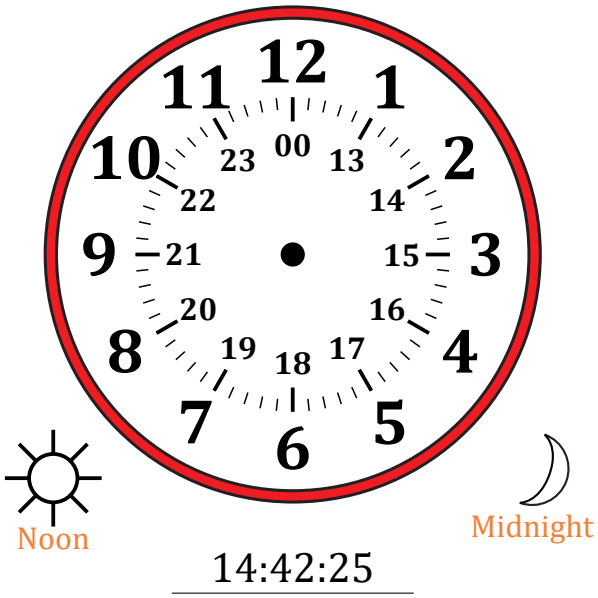

14:42:25

2.

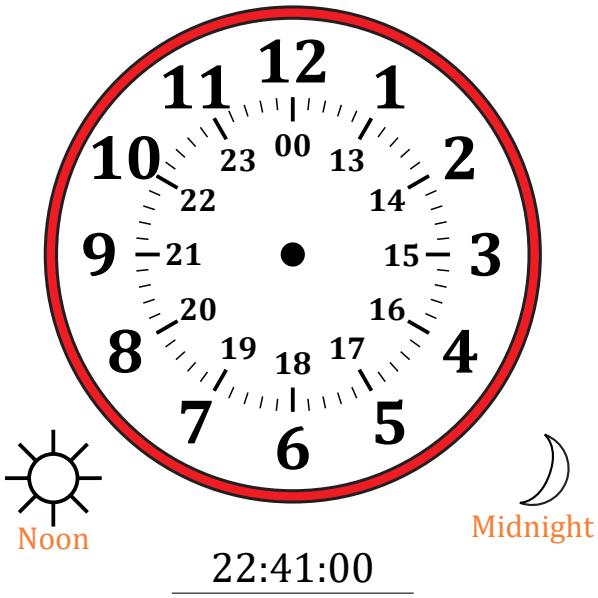

22:41:00

3.

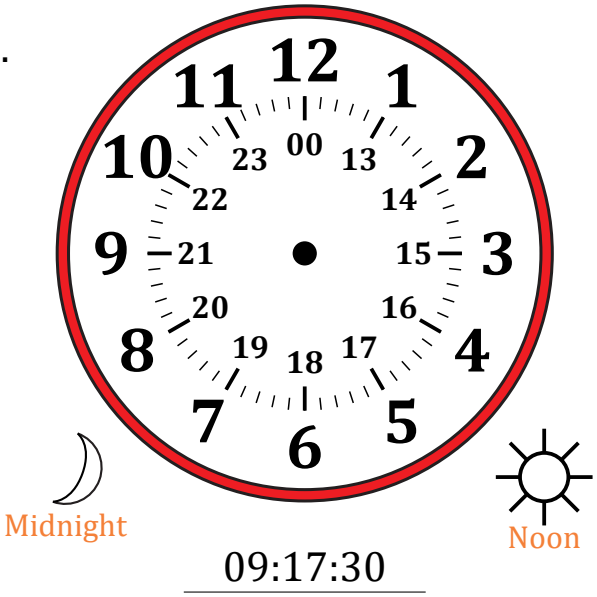

09:17:30

4.

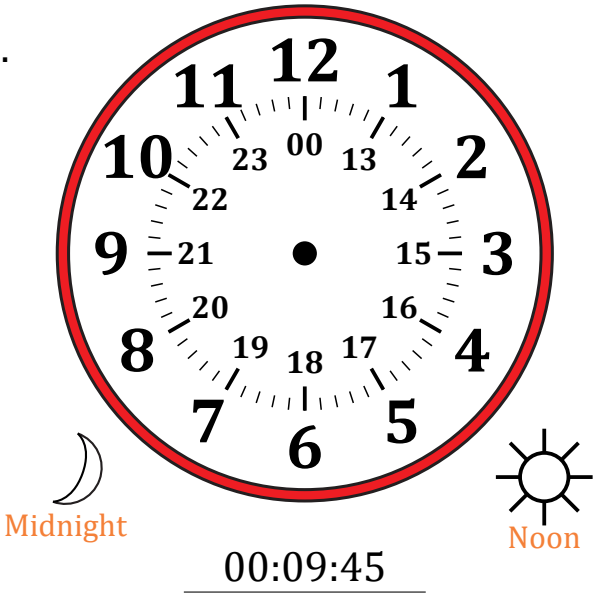

00:09:45

Sketching Time on Analog Clocks (C) Answers

Name: _____ Date: _____

Sketch each time on the clock face above it.

1.

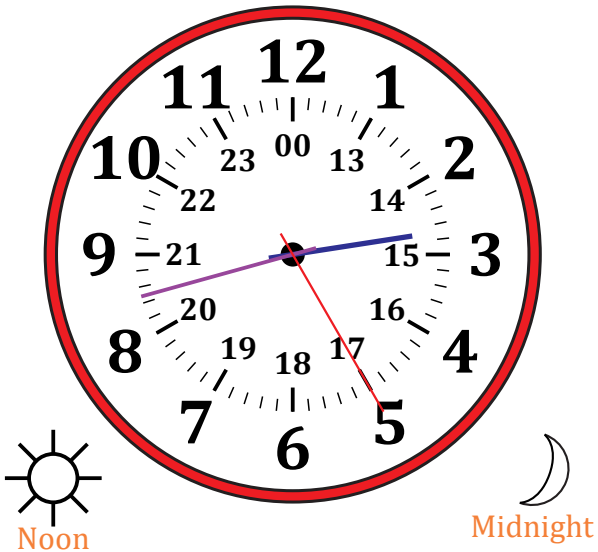

14:42:25

2.

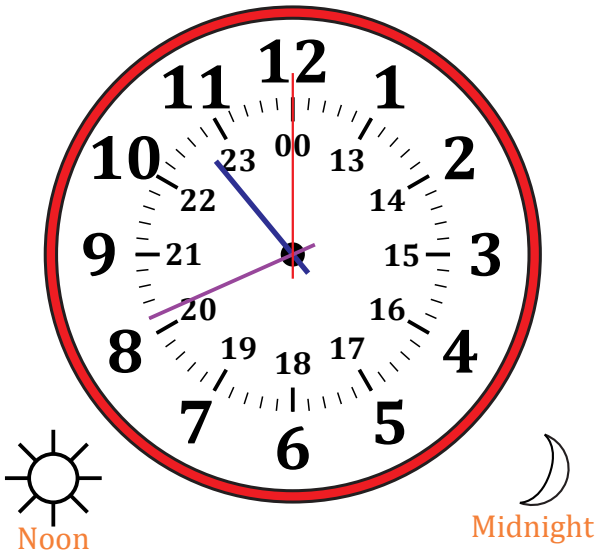

22:41:00

3.

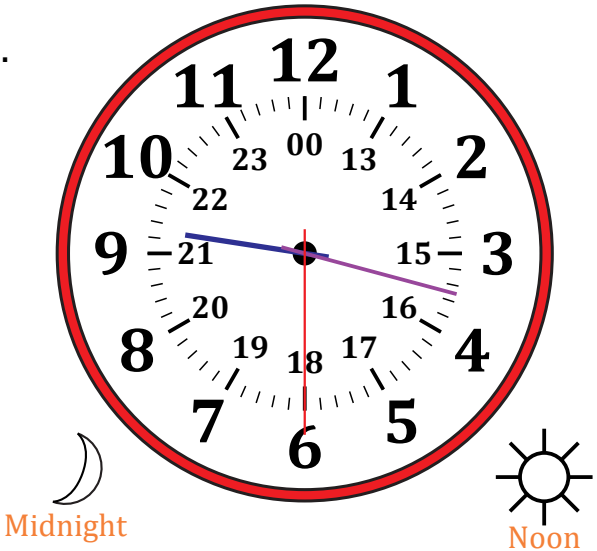

09:17:30

4.

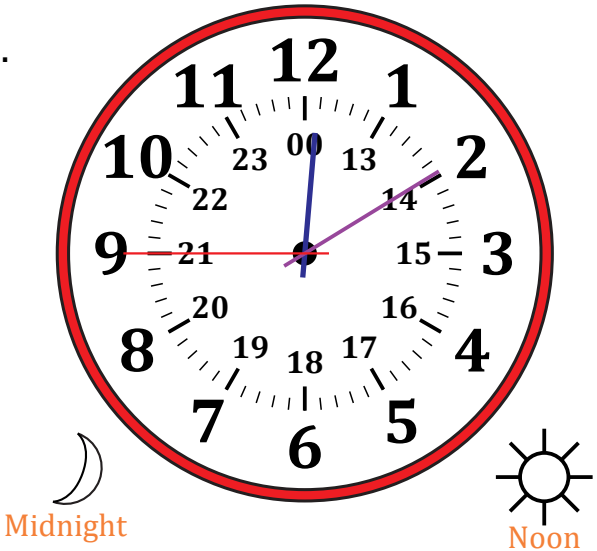

00:09:45