Sketching Time on Analog Clocks (A)

Name: _____ Date: _____

Sketch each time on the clock face above it.

1.

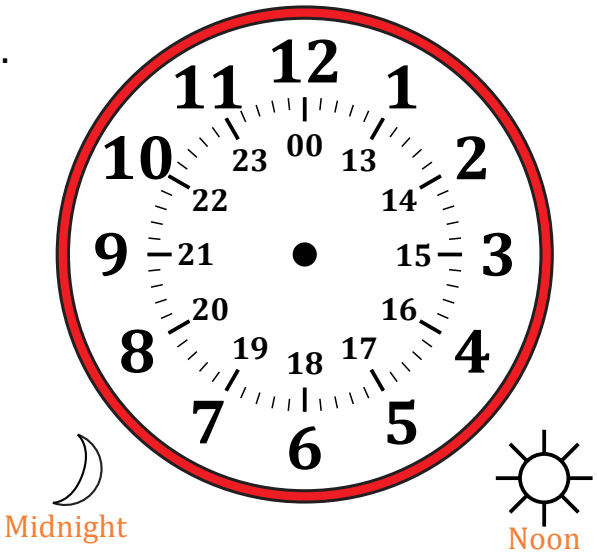

02:57:43

2.

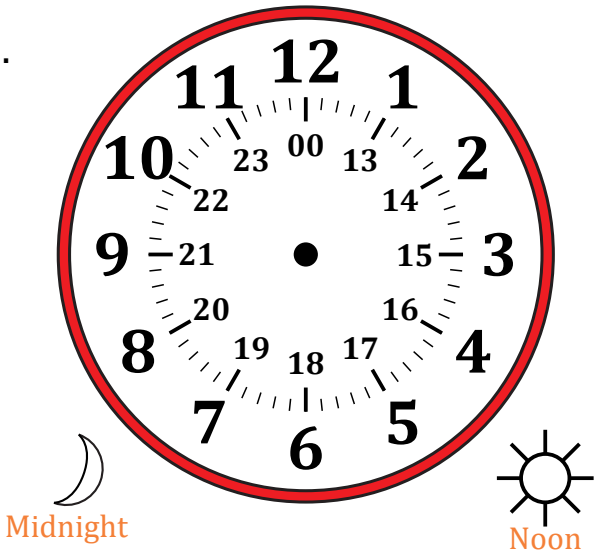

10:31:21

3.

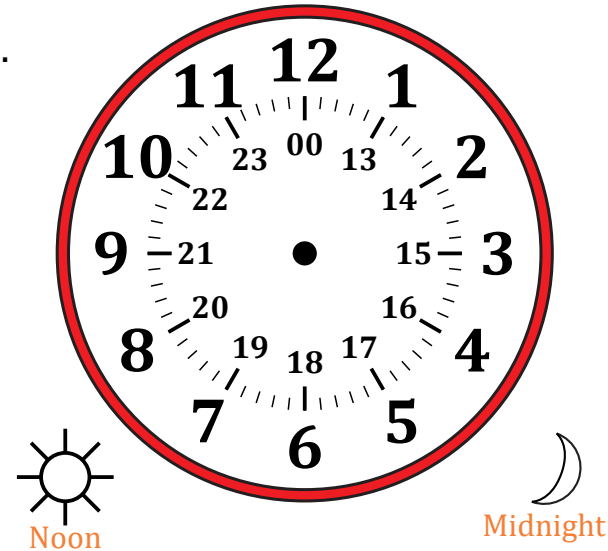

23:28:52

4.

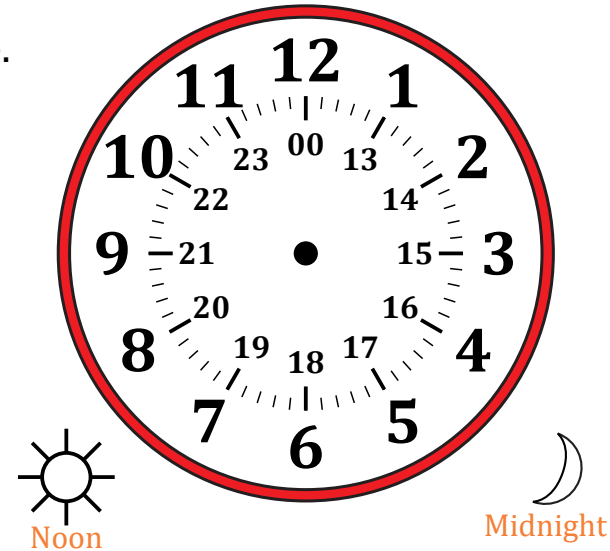

13:59:05

Sketching Time on Analog Clocks (A) Answers

Name: _____ Date: _____

Sketch each time on the clock face above it.

1.

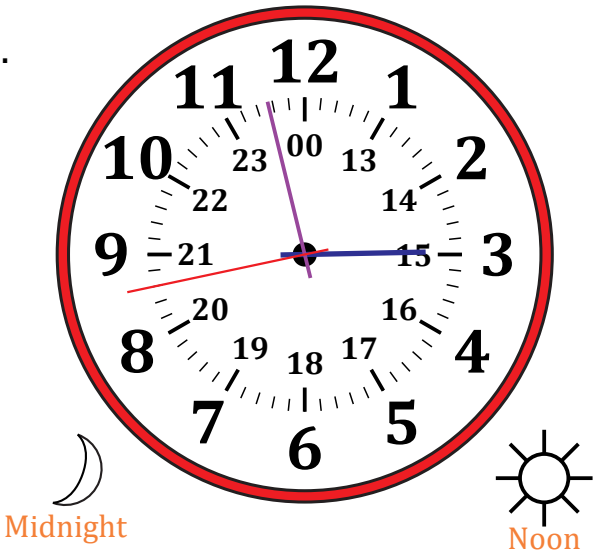

02:57:43

2.

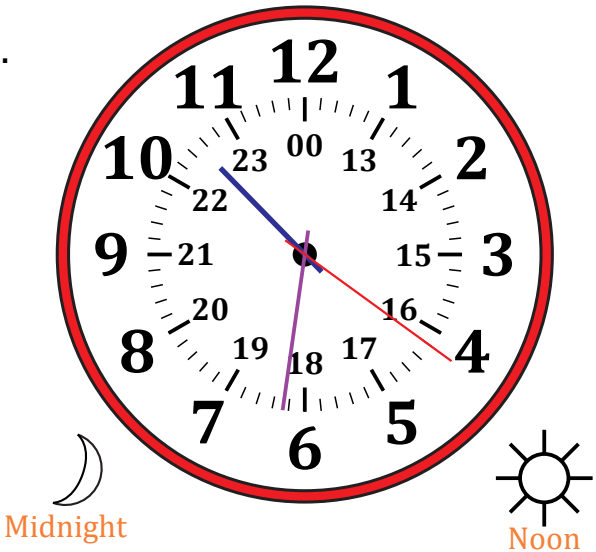

10:31:21

3.

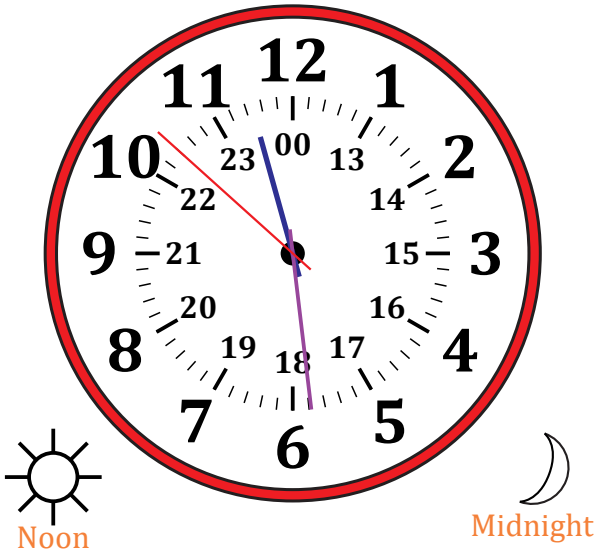

23:28:52

4.

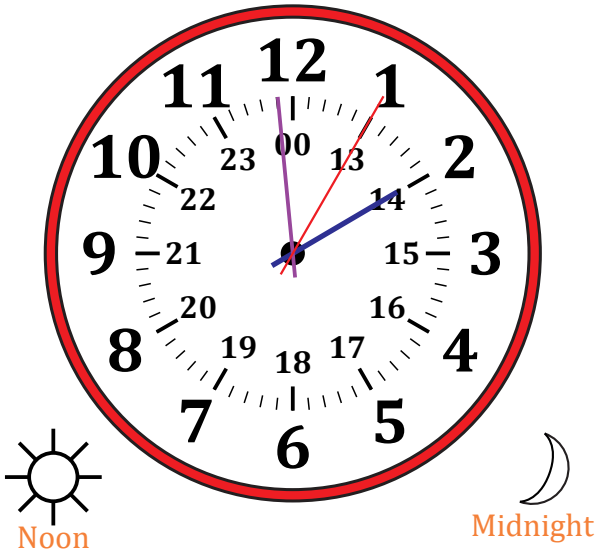

13:59:05