Sketching Time on Analog Clocks (G)

Name: _____ Date: _____

Sketch each time on the clock face above it.

1.

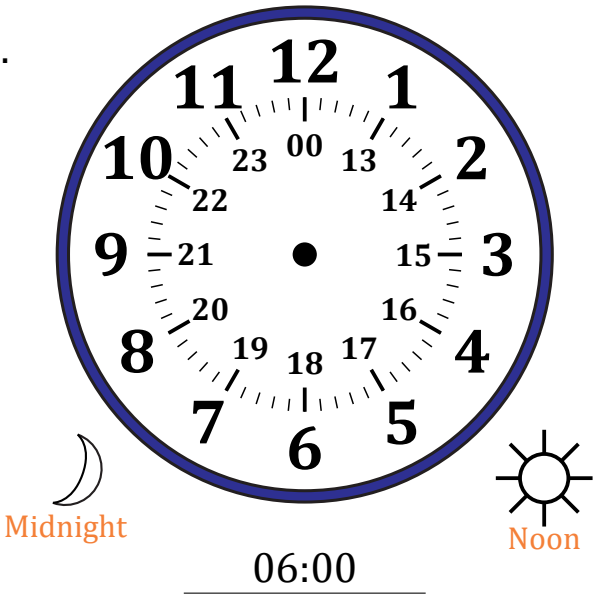

06:00

2.

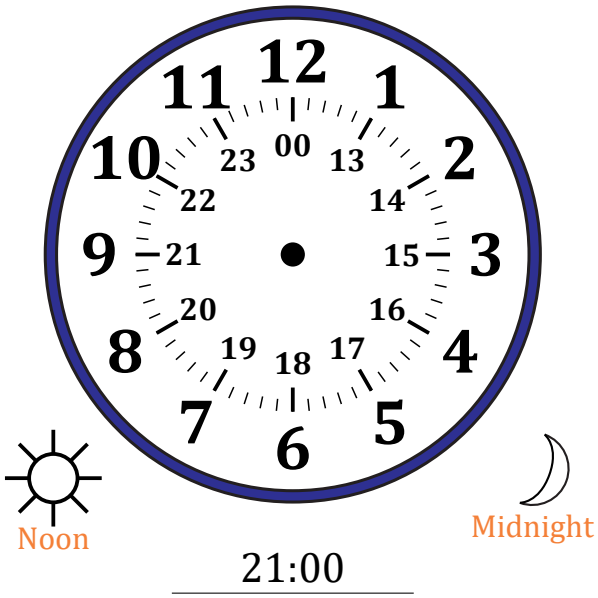

21:00

3.

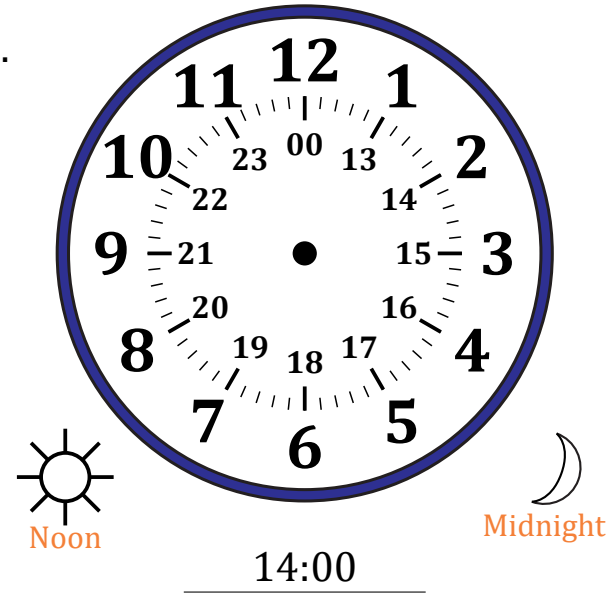

14:00

4.

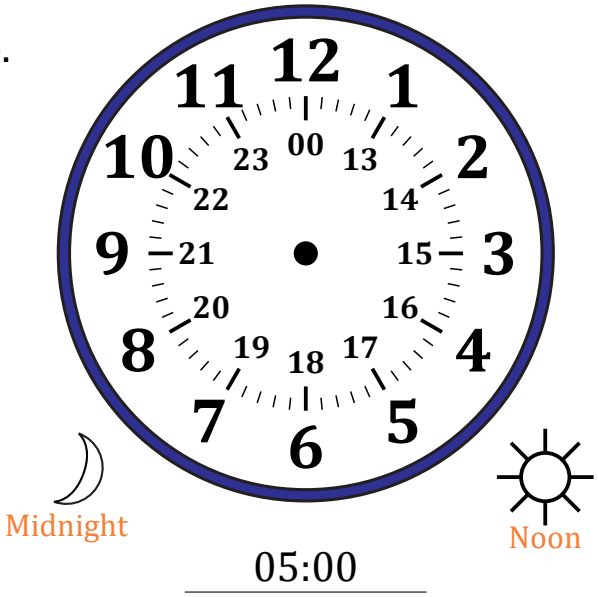

05:00

Sketching Time on Analog Clocks (G) Answers

Name: _____ Date: _____

Sketch each time on the clock face above it.

1.

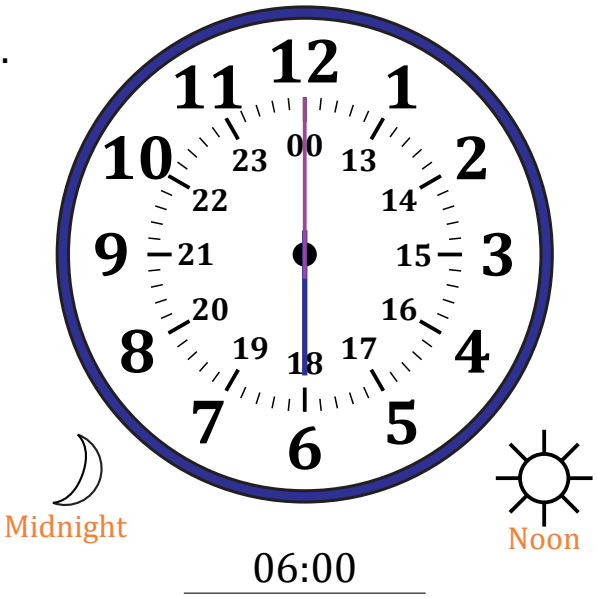

06:00

2.

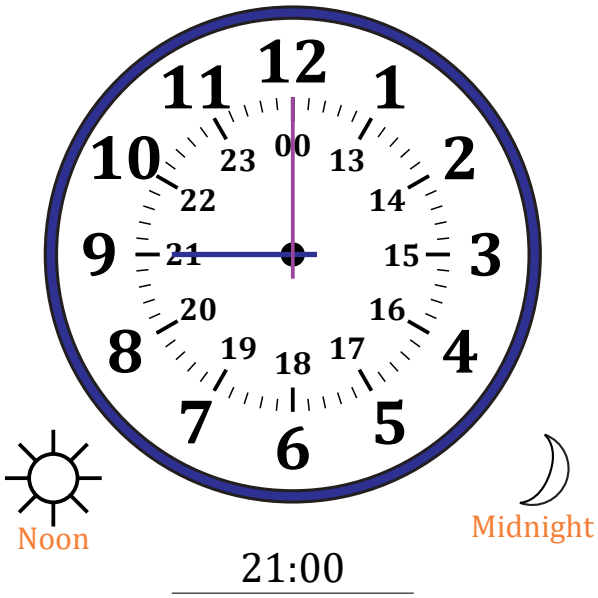

21:00

3.

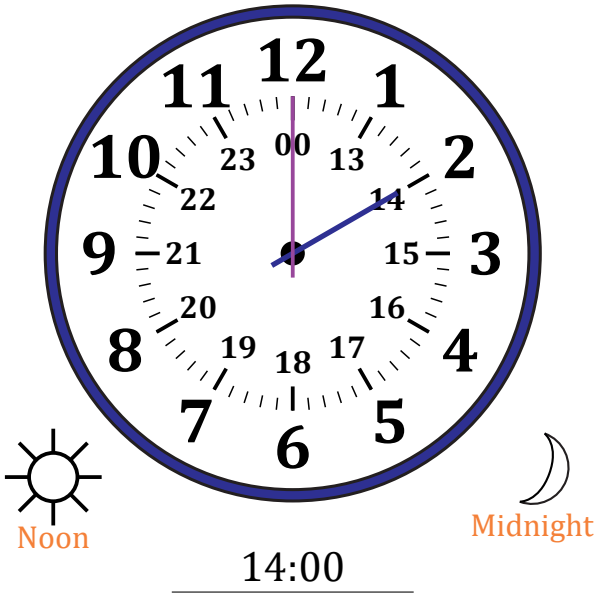

14:00

4.

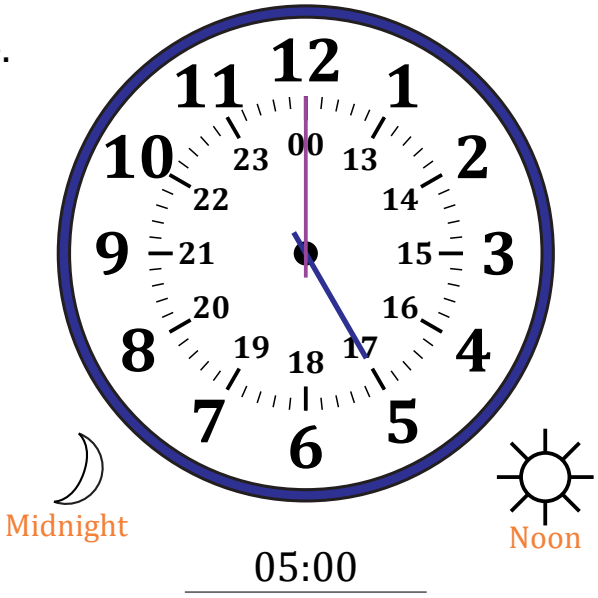

05:00