Sketching Time on Analog Clocks (F)

Name: _____ Date: _____

Sketch each time on the clock face above it.

1.

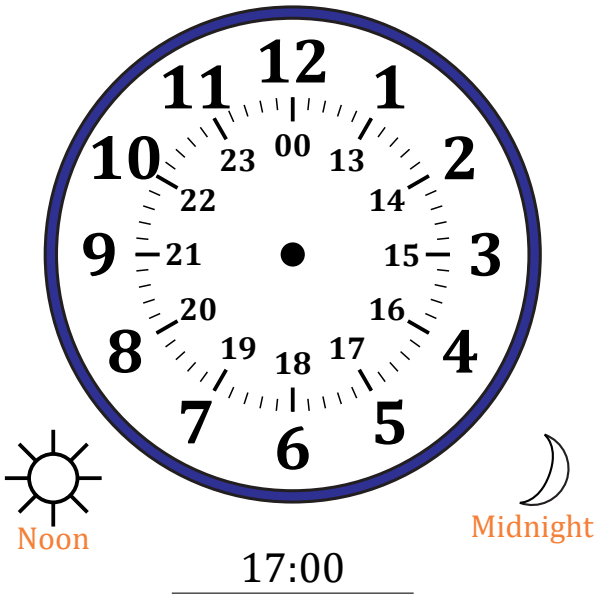

17:00

2.

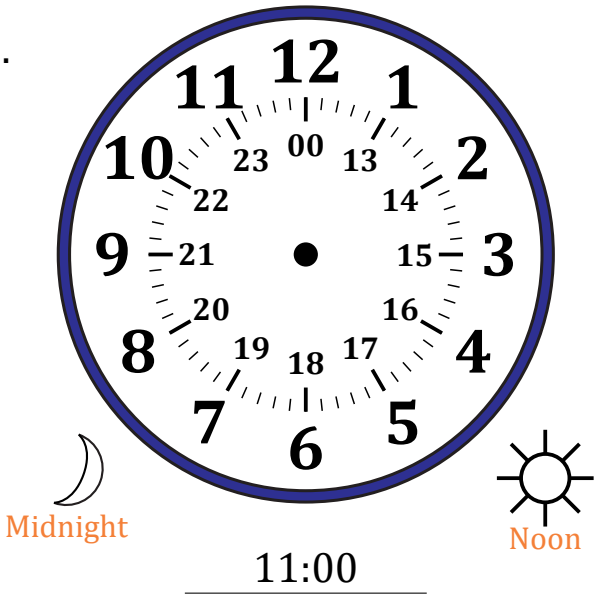

11:00

3.

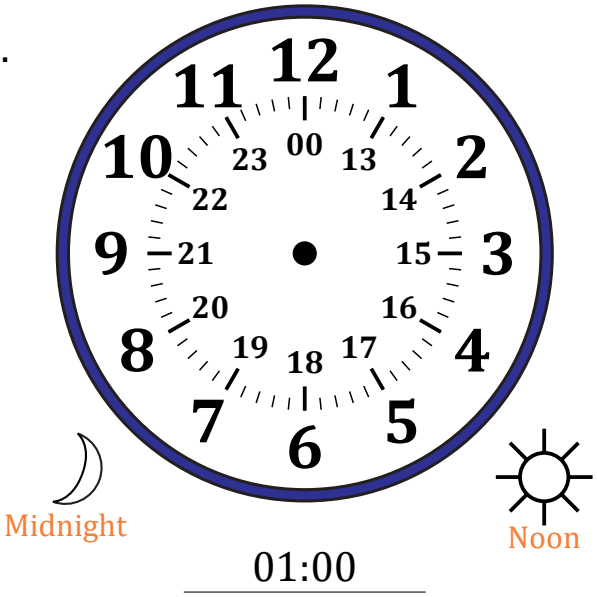

01:00

4.

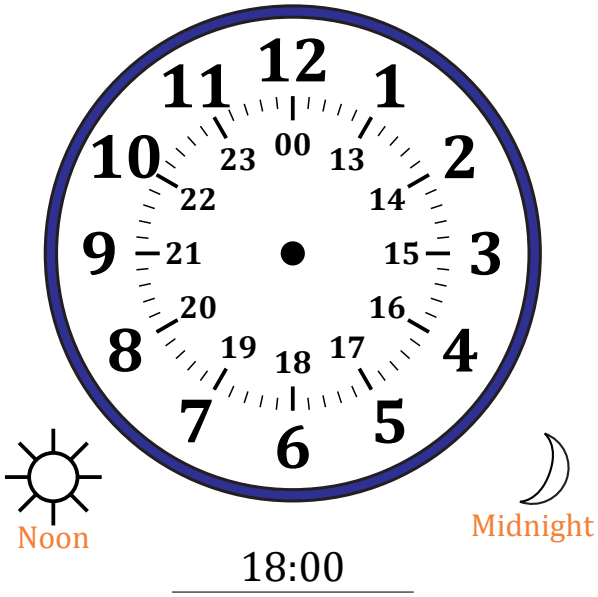

18:00

Sketching Time on Analog Clocks (F) Answers

Name: _____ Date: _____

Sketch each time on the clock face above it.

1.

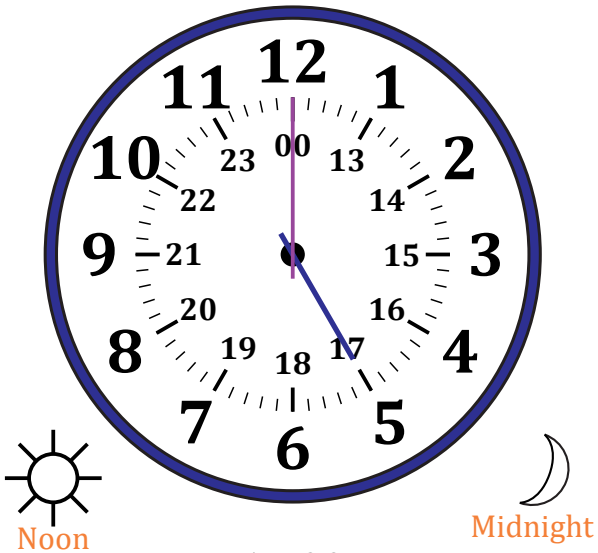

17:00

2.

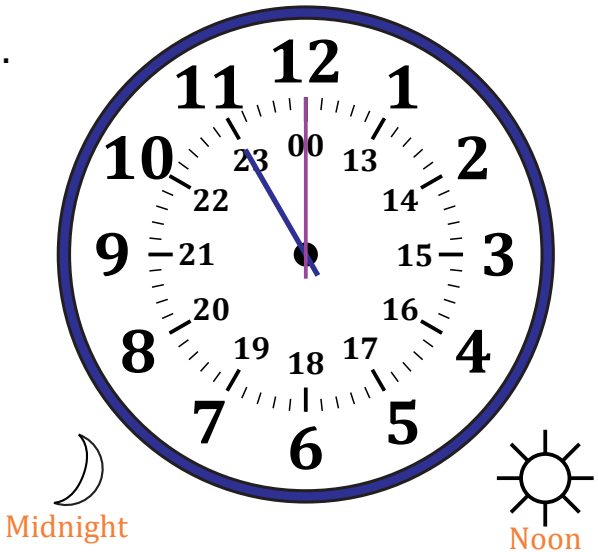

11:00

3.

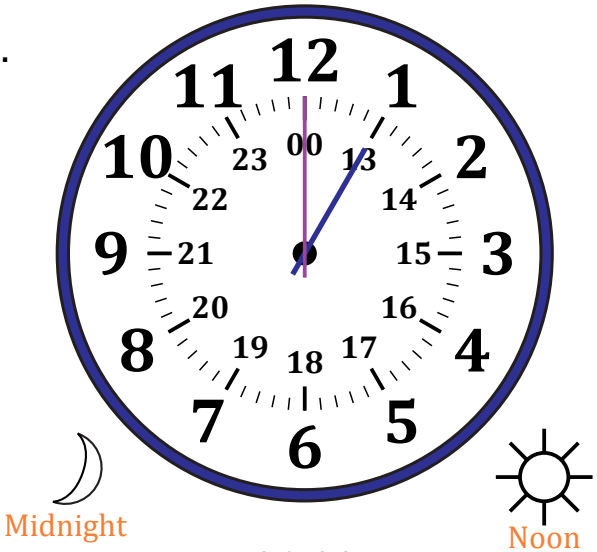

01:00

4.

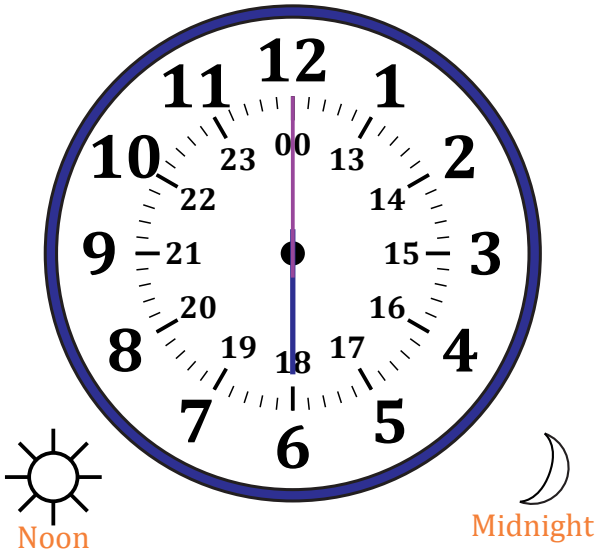

18:00