Sketching Time on Analog Clocks (J)

Name: _____ Date: _____

Sketch each time on the clock face above it.

1.

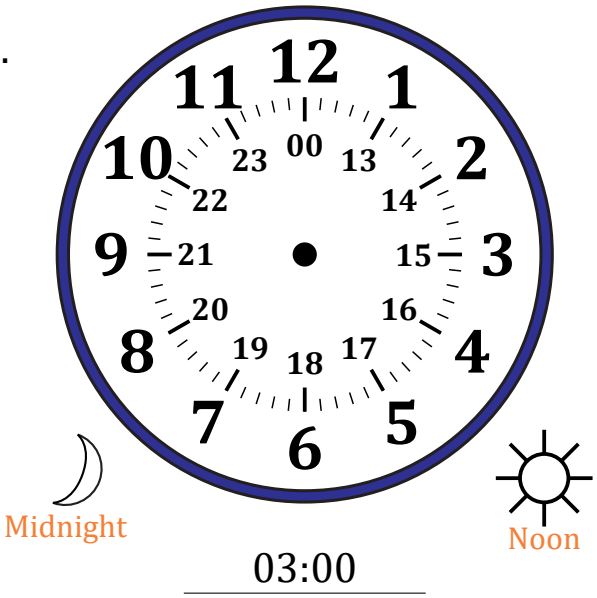

03:00

2.

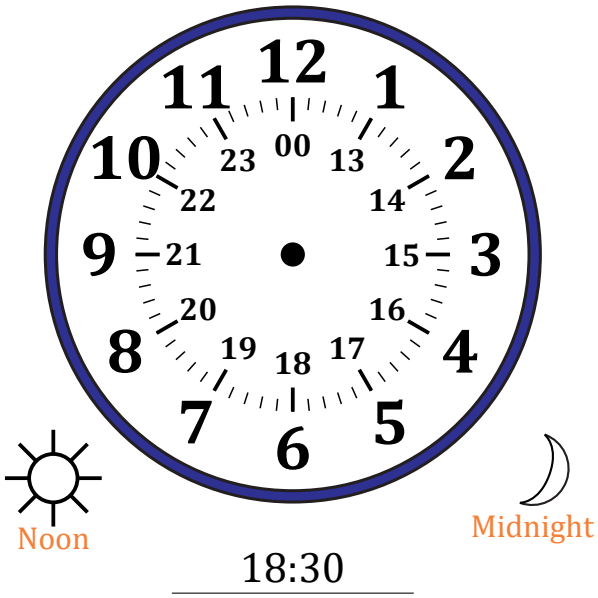

18:30

3.

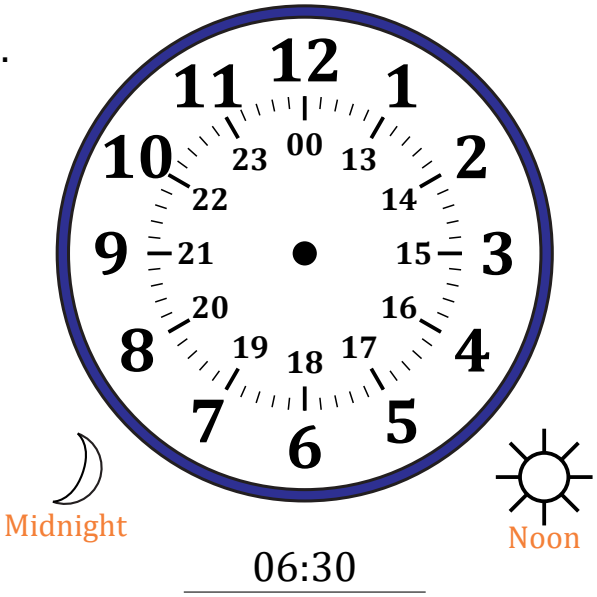

06:30

4.

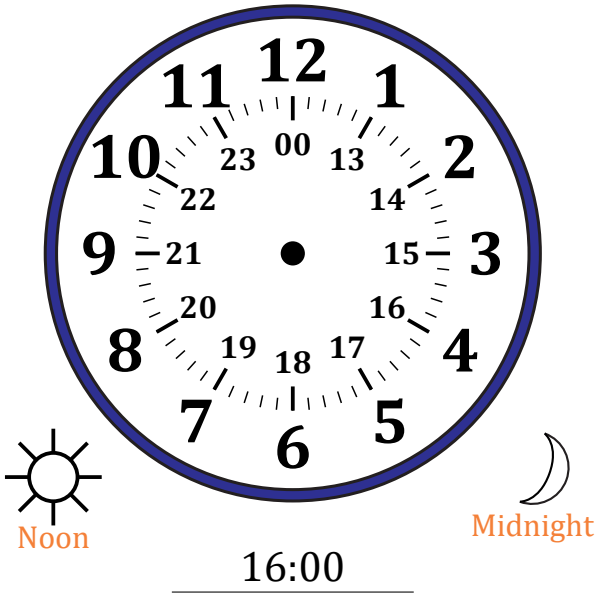

16:00

Sketching Time on Analog Clocks (J) Answers

Name: _____ Date: _____

Sketch each time on the clock face above it.

1.

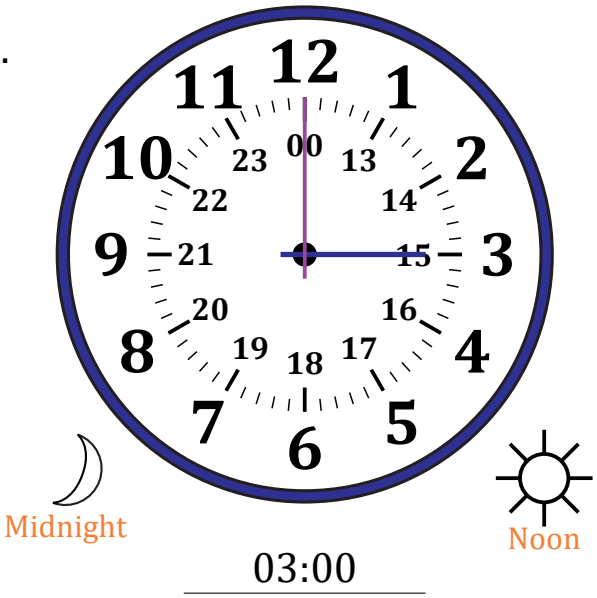

03:00

2.

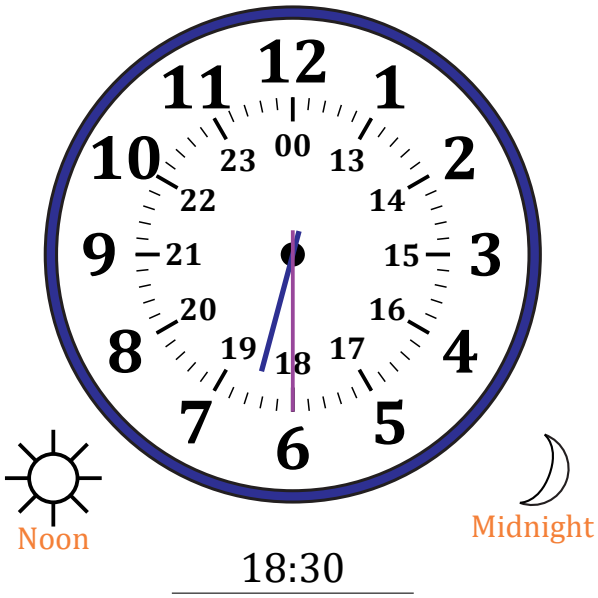

18:30

3.

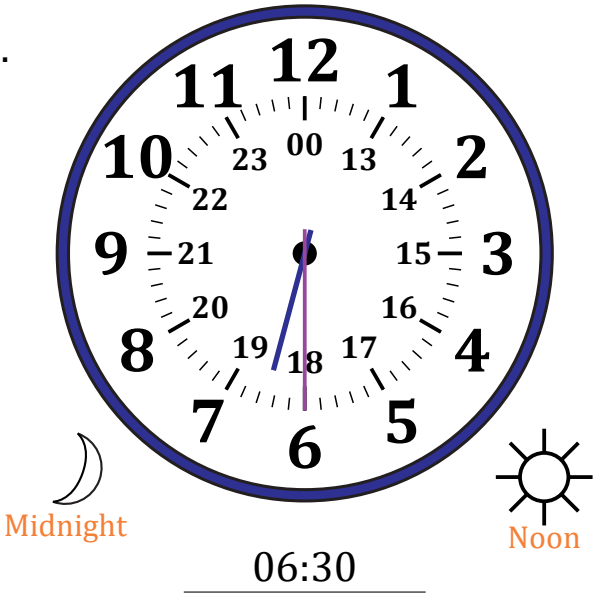

06:30

4.

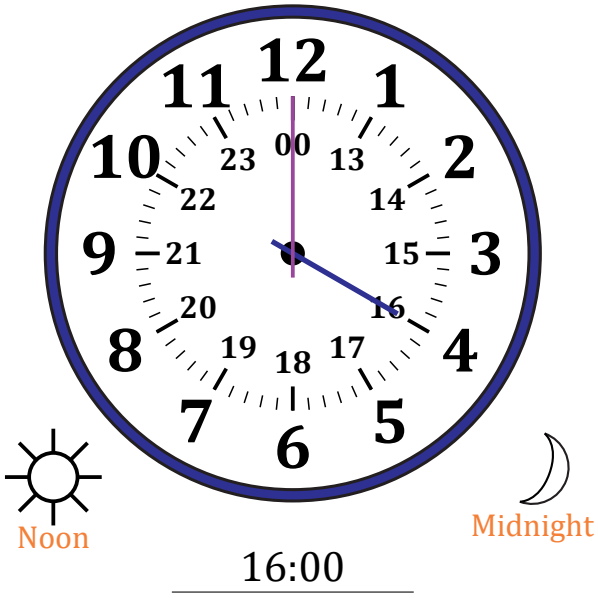

16:00