# Sketching Time on Analog Clocks (G)

Name: _____ Date: _____

Sketch each time on the clock face above it.

1.

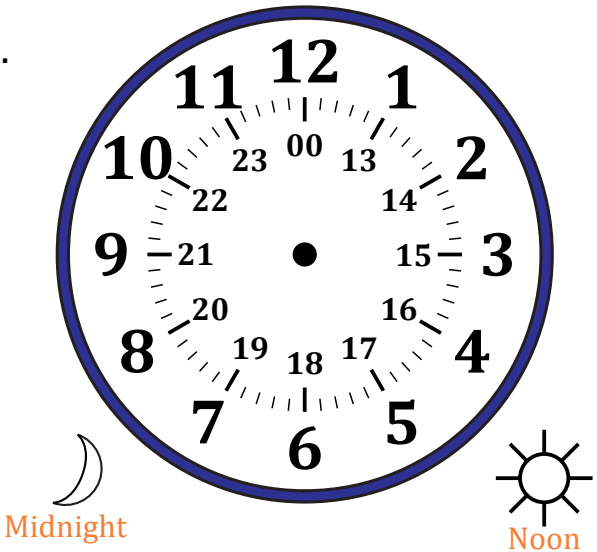


06:30

2.

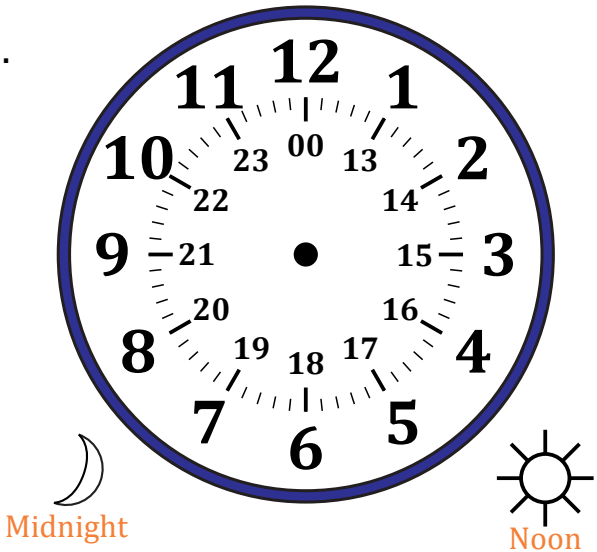


02:00

3.

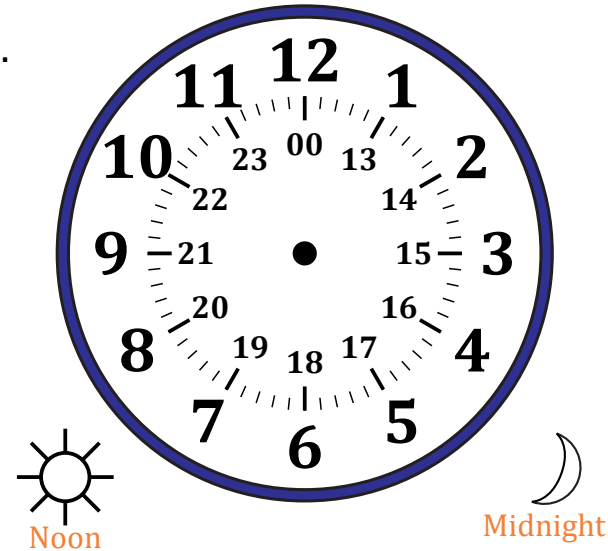


15:30

4.

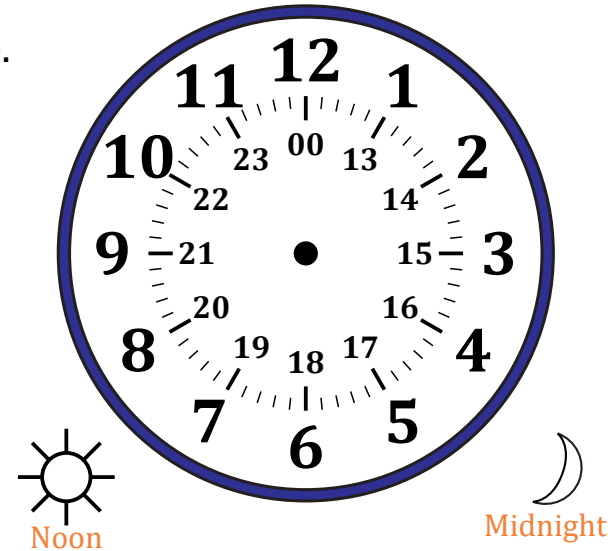


19:00