# Sketching Time on Analog Clocks (H)

Name: _____ Date: _____

Sketch each time on the clock face above it.

1.

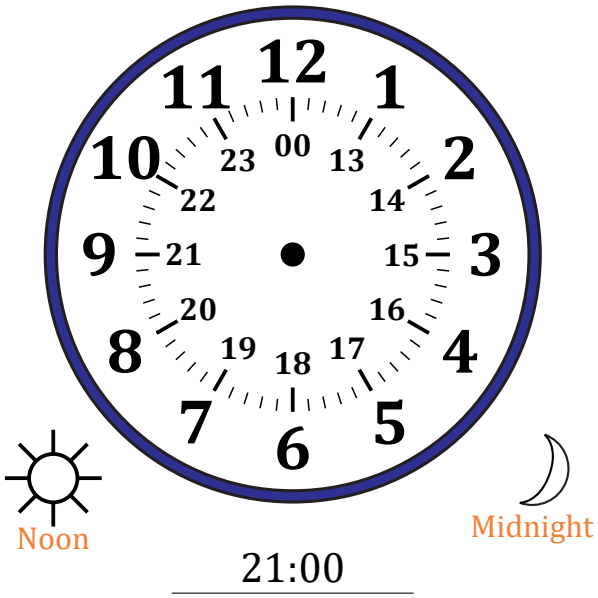


21:00

2.

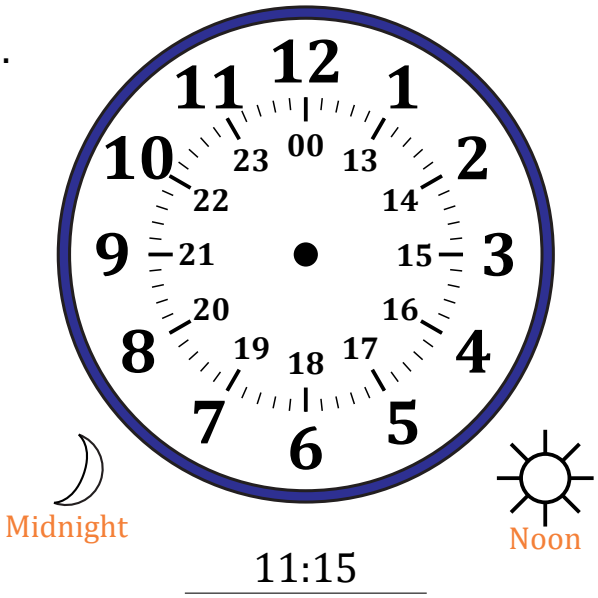


11:15

3.

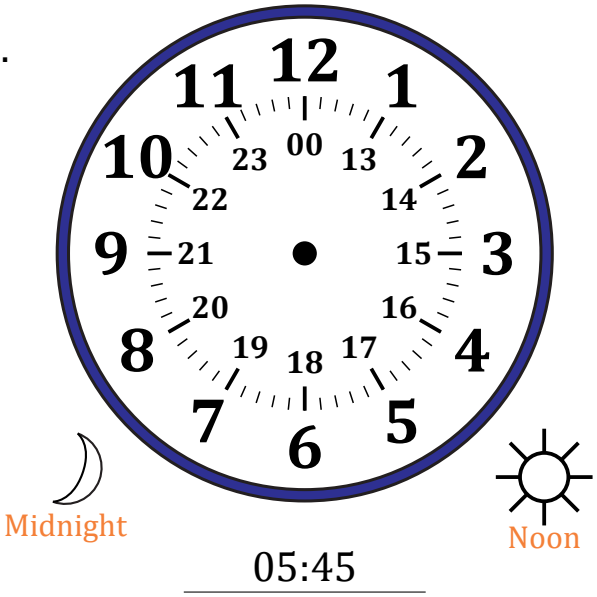


05:45

4.

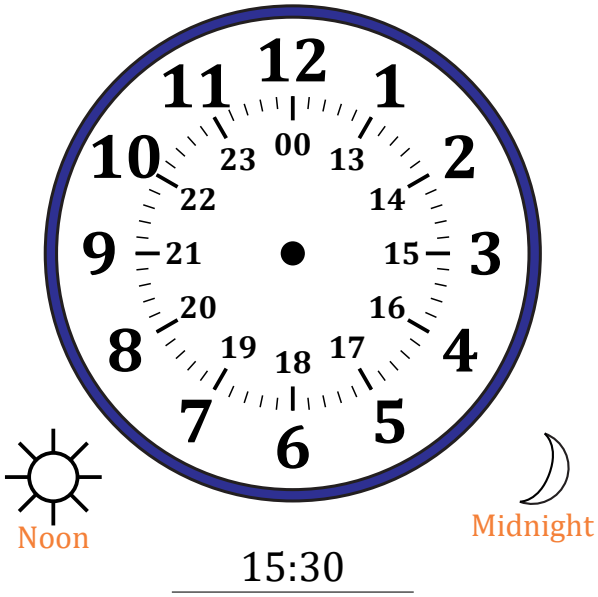


15:30