Sketching Time on Analog Clocks (F)

Name: _____ Date: _____

Sketch each time on the clock face above it.

1.

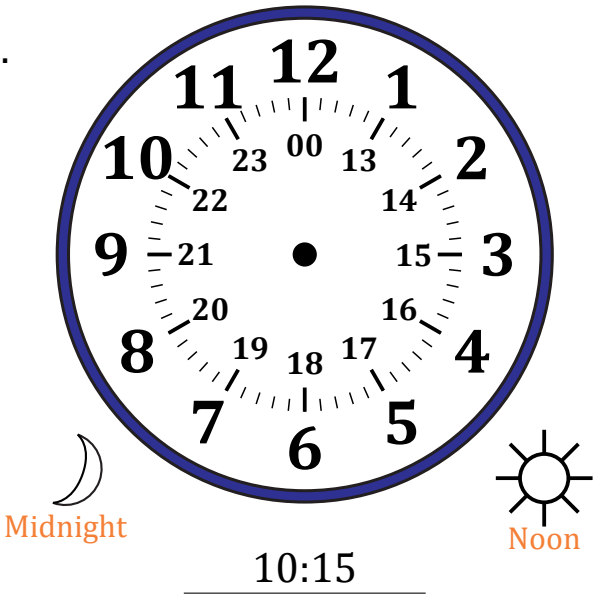

10:15

2.

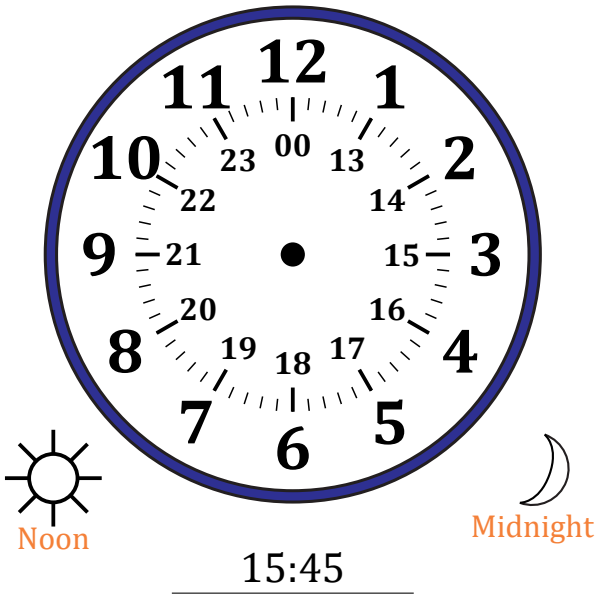

15:45

3.

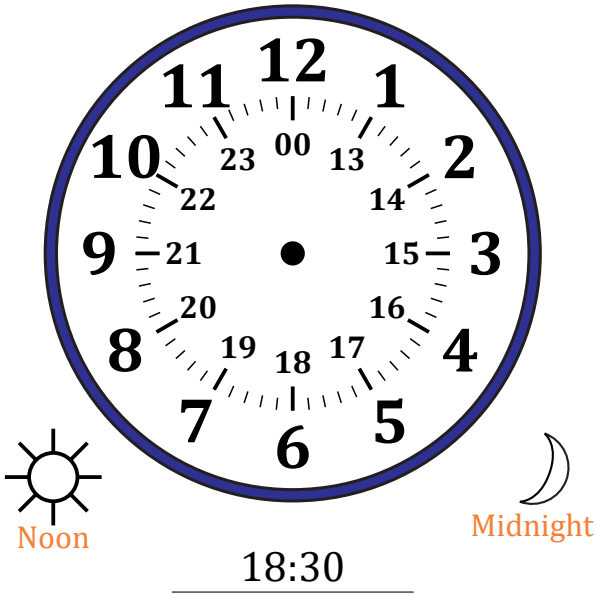

18:30

4.

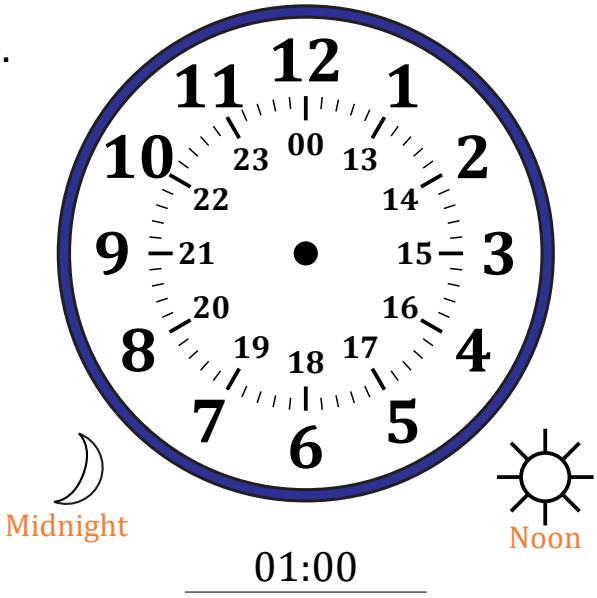

01:00

Sketching Time on Analog Clocks (F) Answers

Name: _____ Date: _____

Sketch each time on the clock face above it.

1.

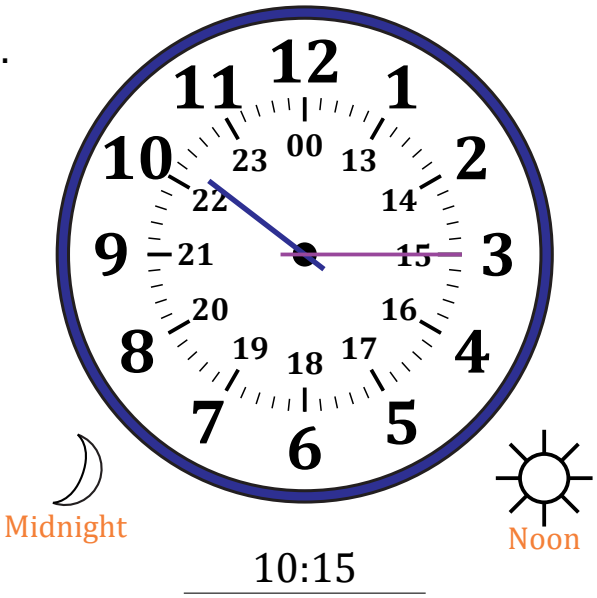

10:15

2.

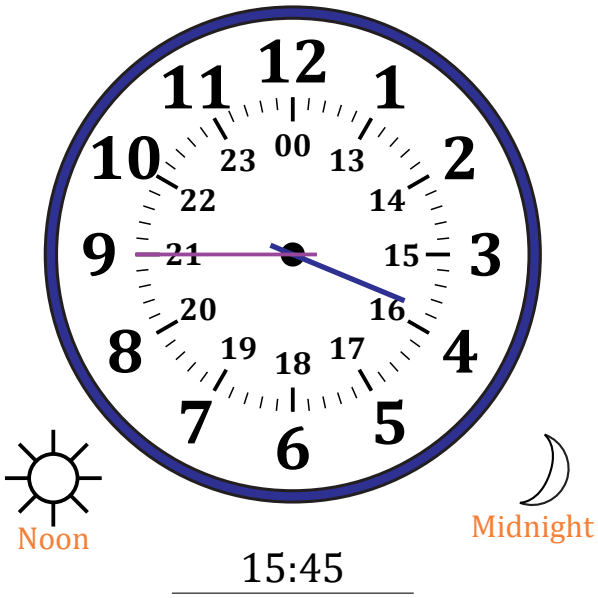

15:45

3.

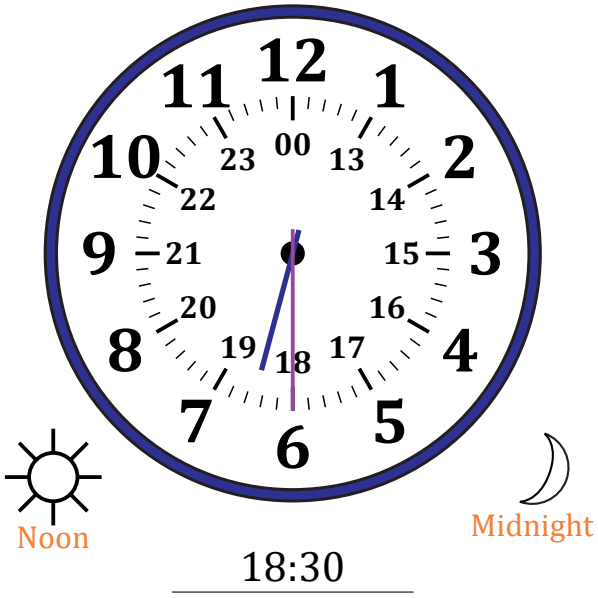

18:30

4.

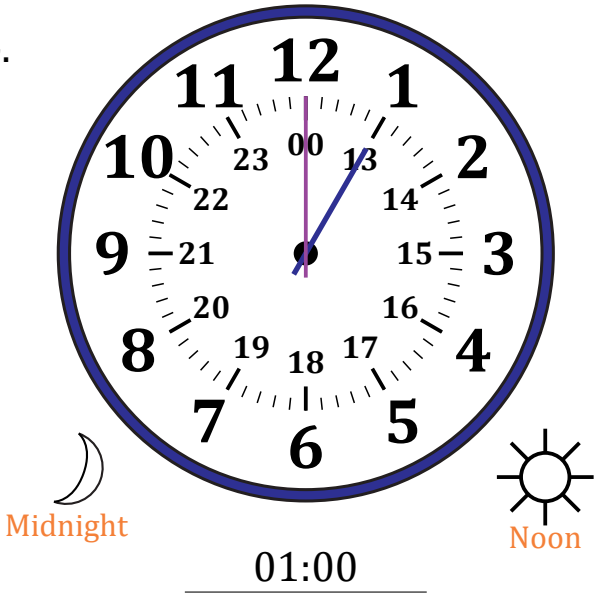

01:00