Sketching Time on Analog Clocks (A)

Name: _____ Date: _____

Sketch each time on the clock face above it.

1. 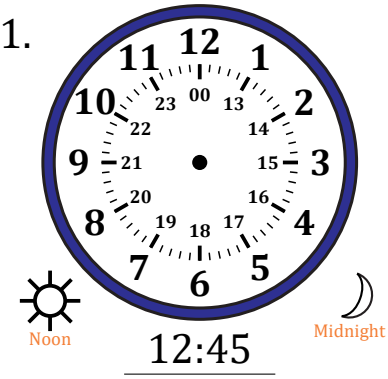

12:45

2. 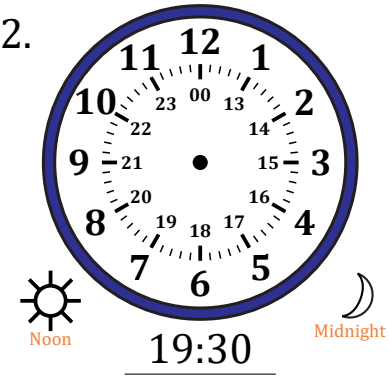

19:30

3. 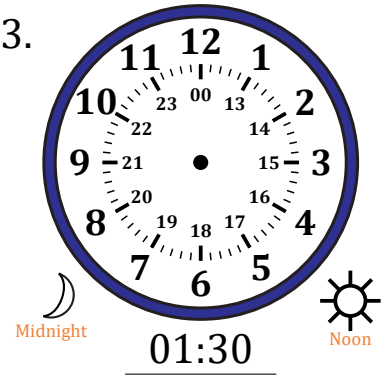

01:30

4. 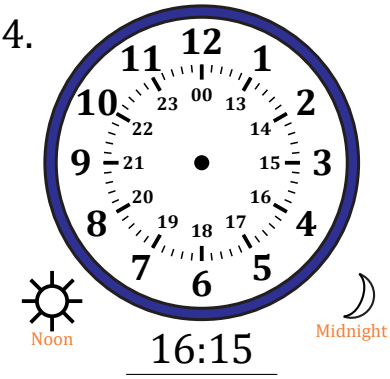

16:15

5. 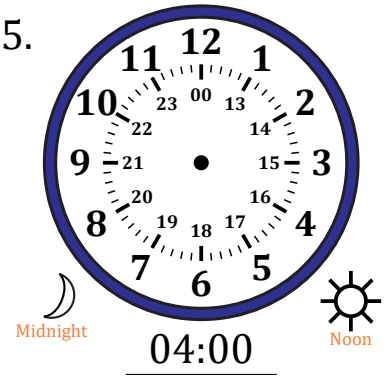

04:00

6. 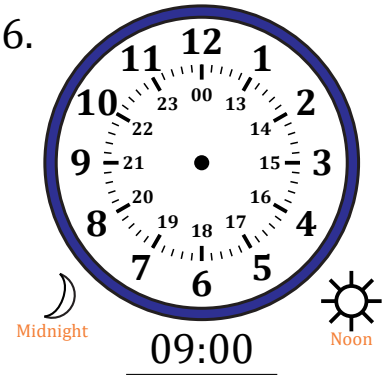

09:00

7. 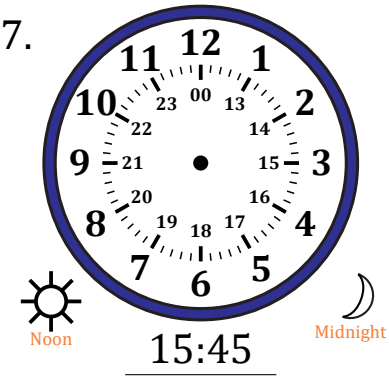

15:45

8. 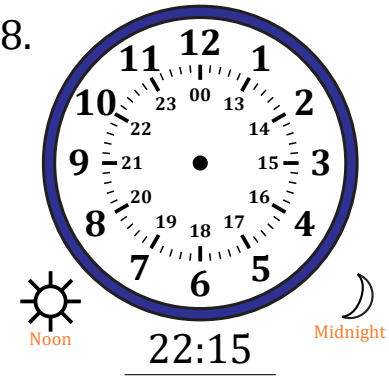

22:15

9. 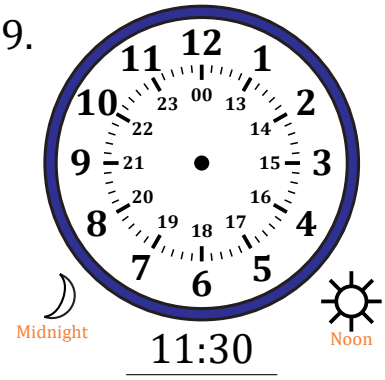

11:30

10. 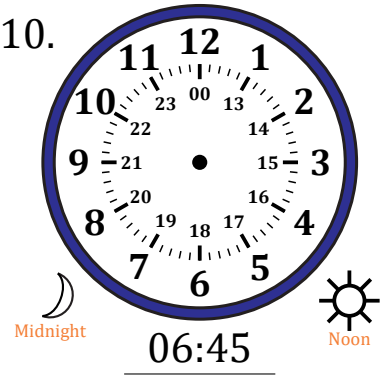

06:45

11. 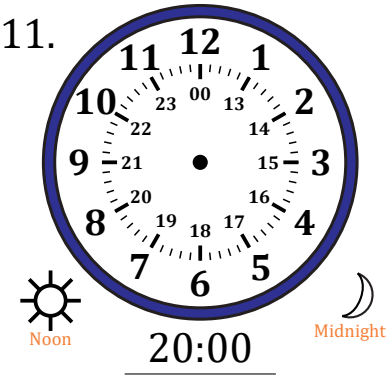

20:00

12. 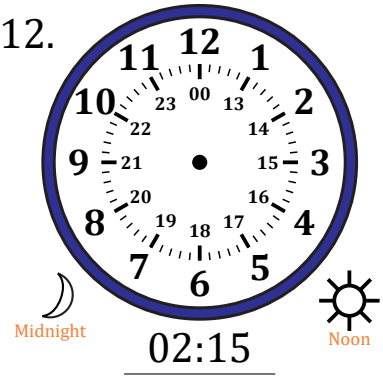

02:15

Sketching Time on Analog Clocks (A) Answers

Name: _____ Date: _____

Sketch each time on the clock face above it.

1. 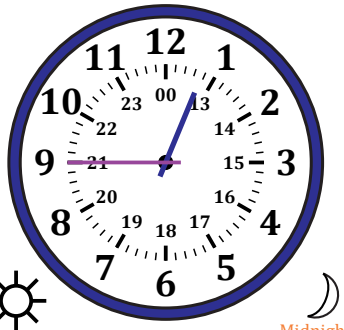

12:45

2. 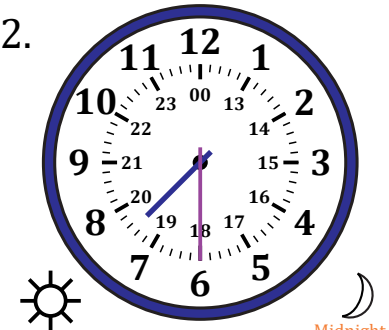

19:30

3. 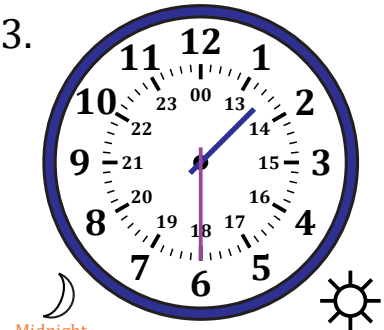

01:30

4. 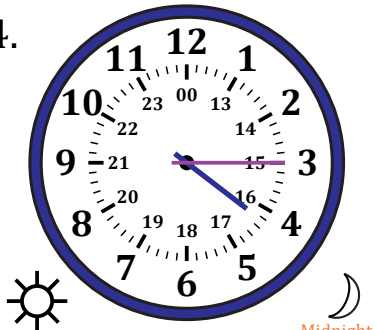

16:15

5. 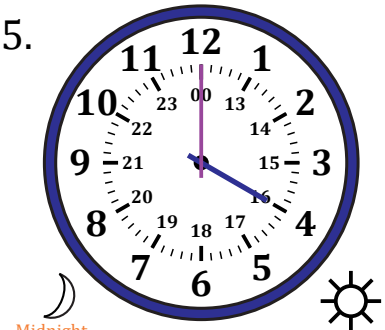

04:00

6. 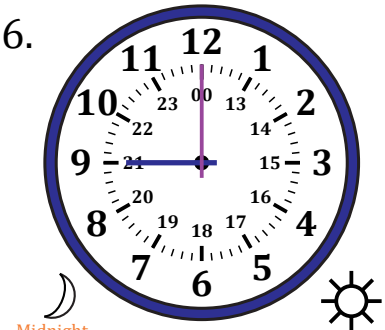

09:00

7. 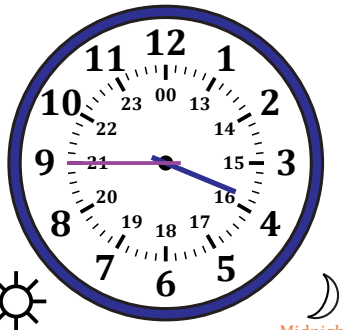

15:45

8. 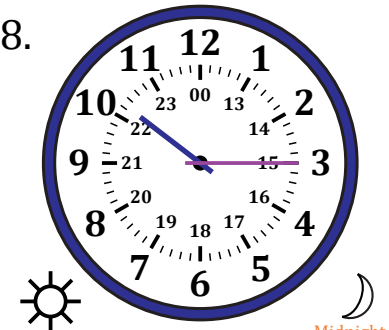

22:15

9. 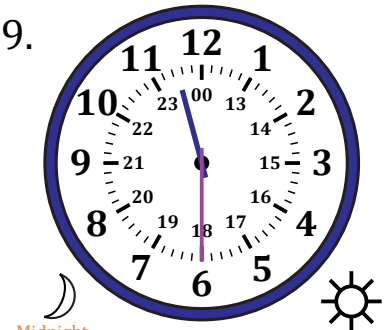

11:30

10. 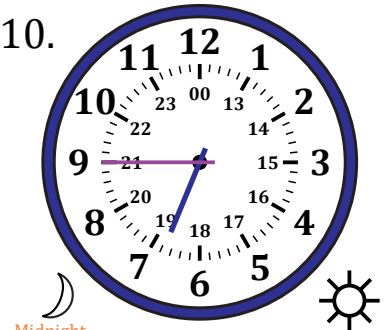

06:45

11. 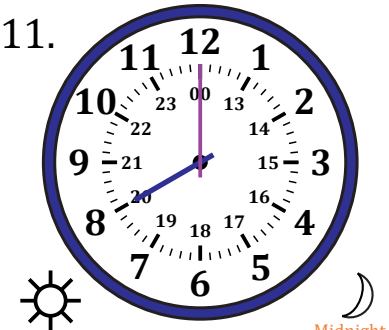

20:00

12. 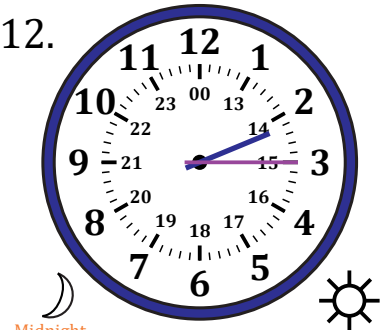

02:15