Sketching Time on Analog Clocks (G)

Name: _____ Date: _____

Sketch each time on the clock face above it.

1.

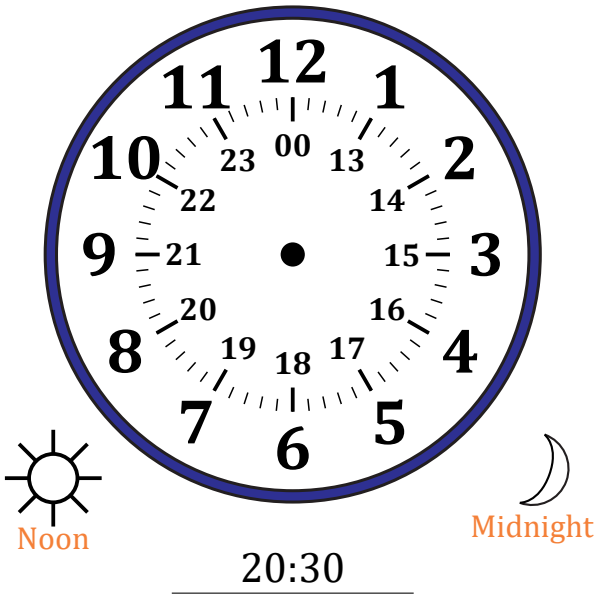

20:30

2.

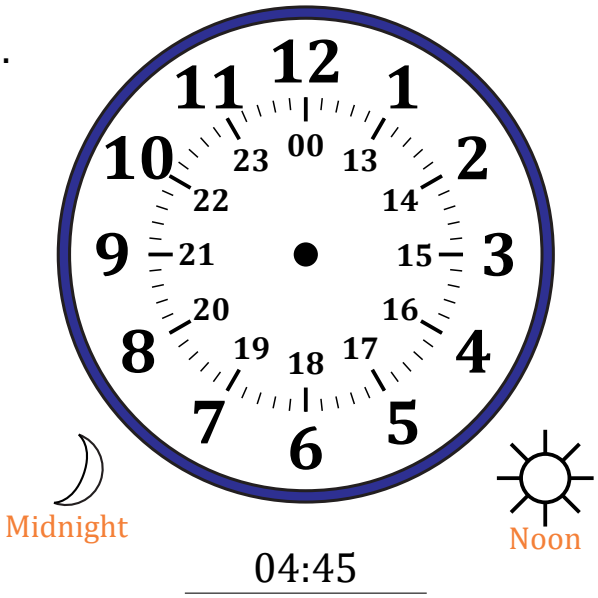

04:45

3.

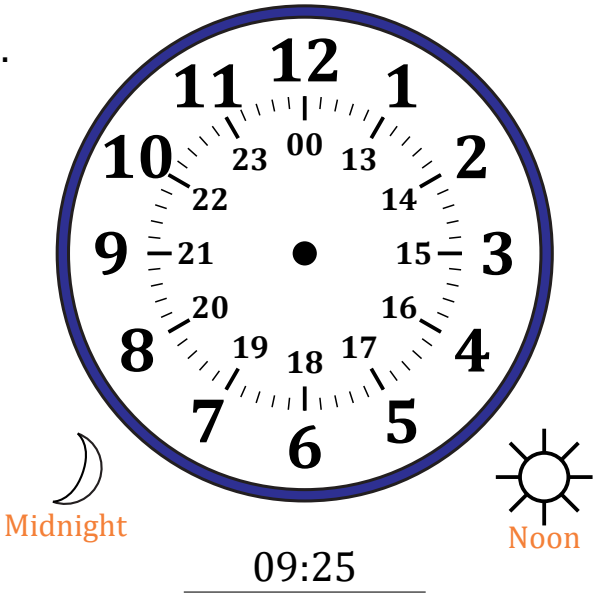

09:25

4.

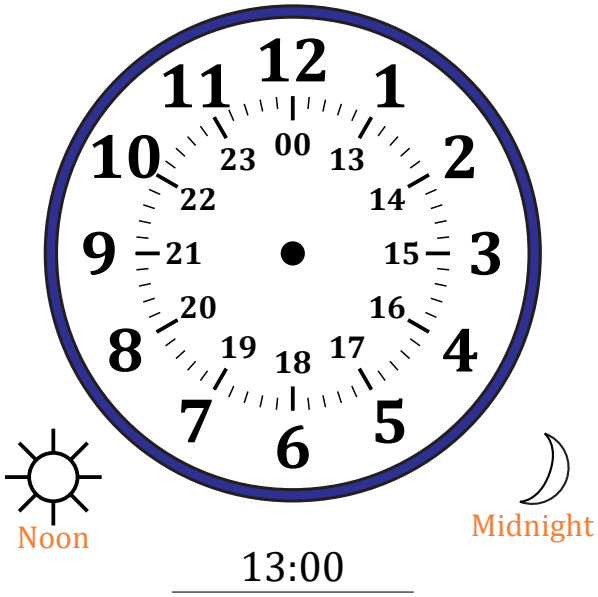

13:00

Sketching Time on Analog Clocks (G) Answers

Name: _____ Date: _____

Sketch each time on the clock face above it.

1.

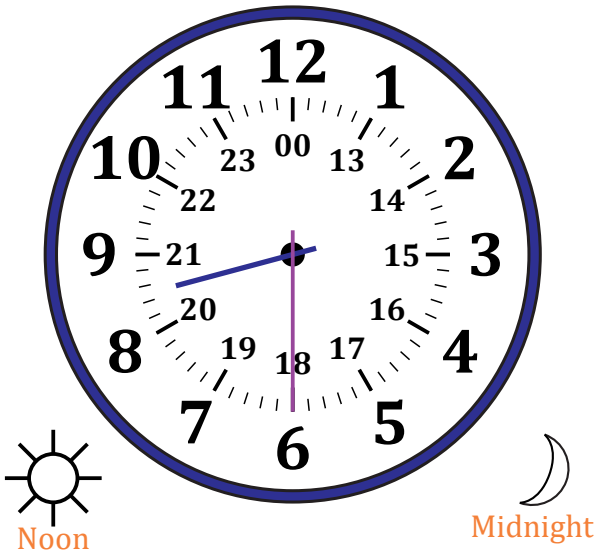

20:30

2.

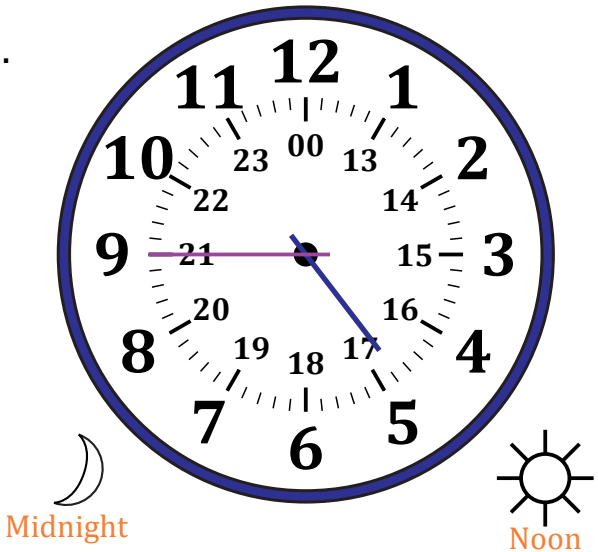

04:45

3.

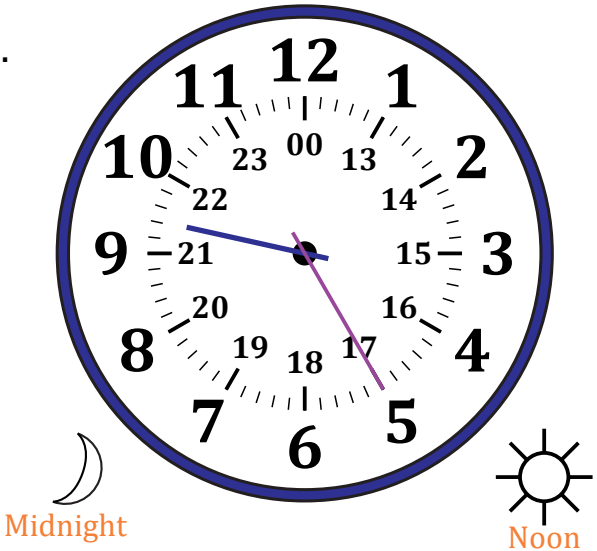

09:25

4.

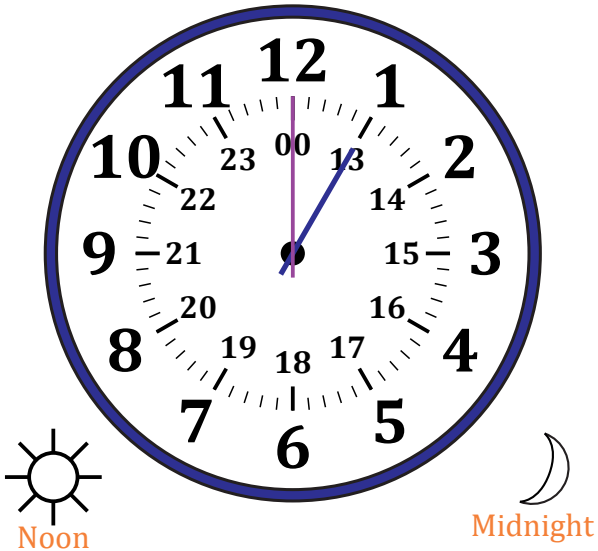

13:00