Sketching Time on Analog Clocks (H)

Name: _____ Date: _____

Sketch each time on the clock face above it.

1. 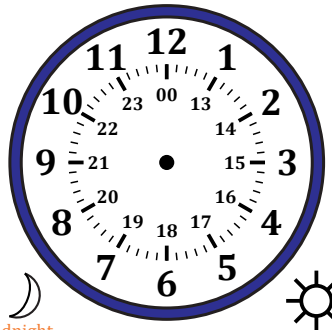

00:49

2. 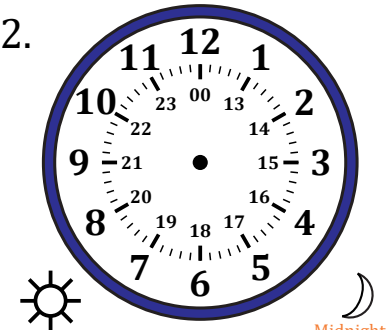

21:03

3. 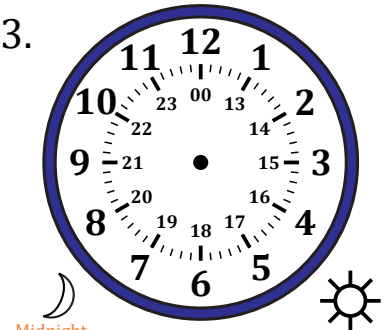

02:45

4. 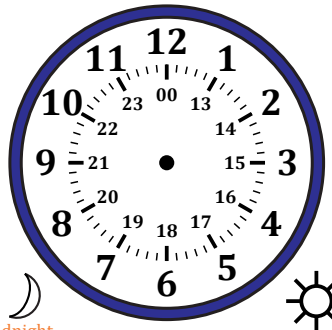

06:53

5. 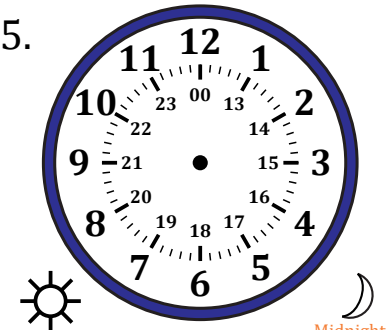

22:07

6. 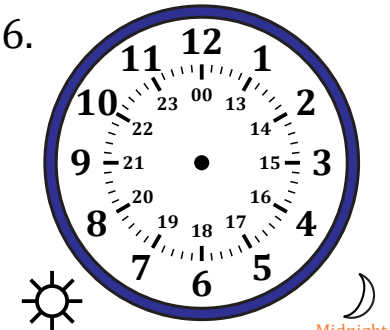

18:39

7. 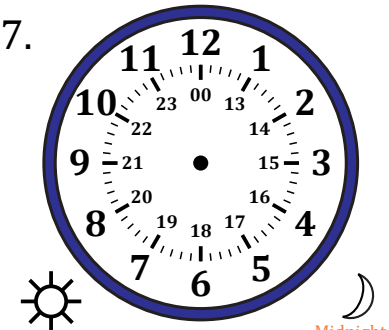

14:01

8. 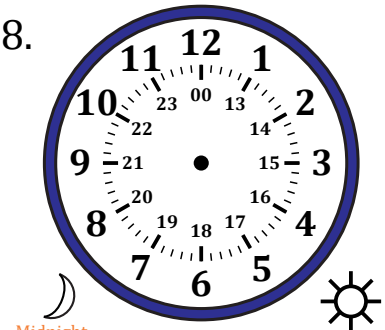

05:13

9. 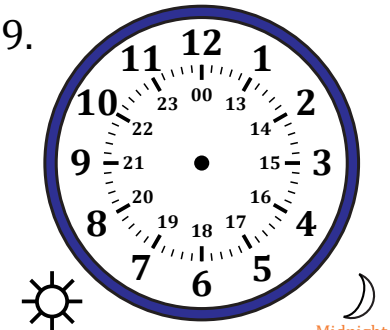

16:17

10. 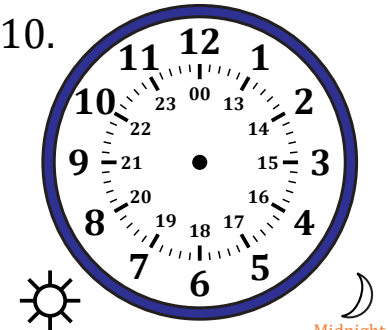

12:13

11. 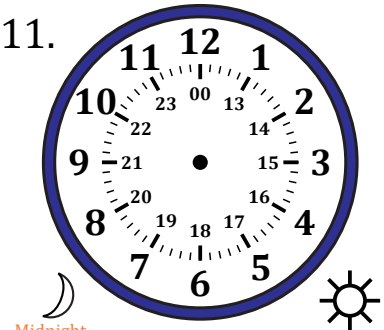

11:50

12. 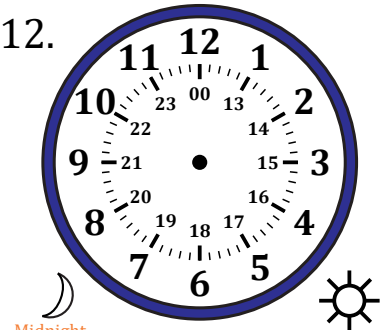

09:15

Sketching Time on Analog Clocks (H) Answers

Name: _____ Date: _____

Sketch each time on the clock face above it.

1. 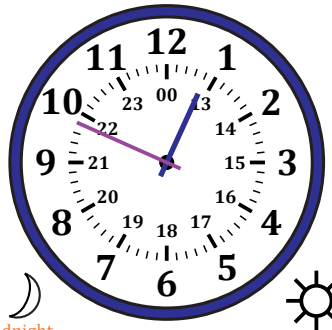

00:49

2. 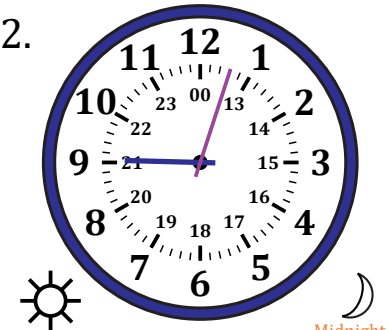

21:03

3. 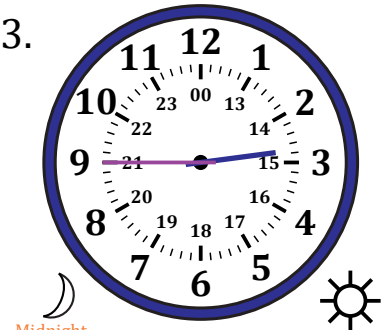

02:45

4. 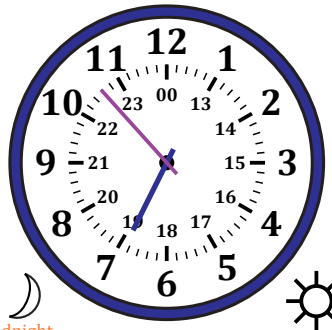

06:53

5. 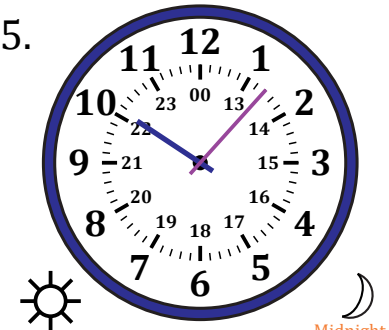

22:07

6. 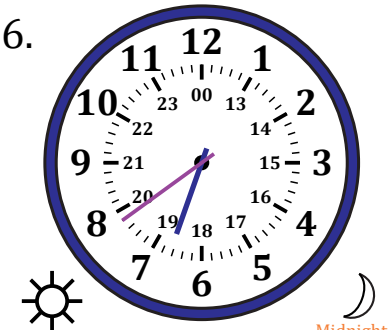

18:39

7. 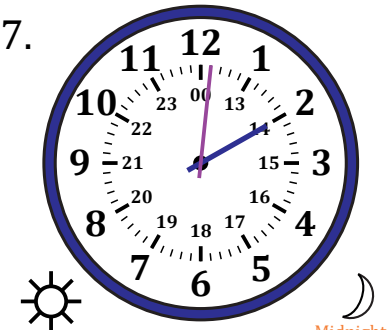

14:01

8. 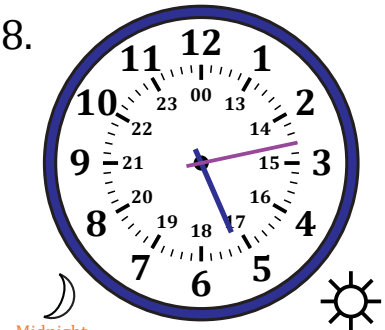

05:13

9. 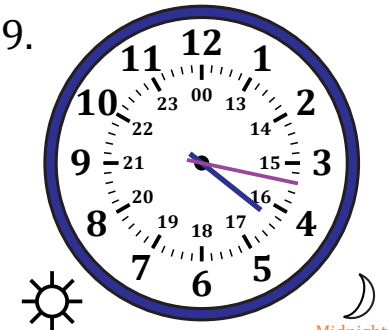

16:17

10. 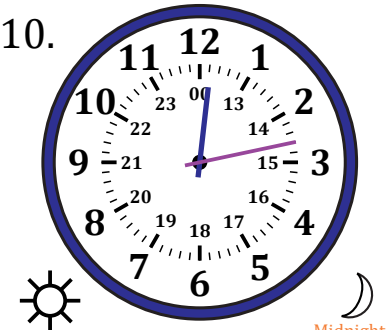

12:13

11. 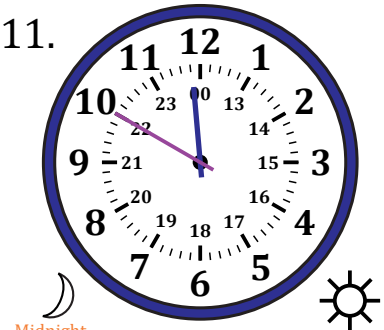

11:50

12. 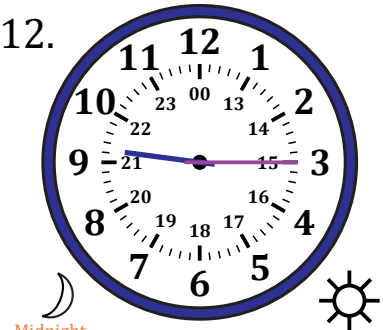

09:15