Reading Time on Analog Clocks (A)

Name: _____ Date: _____

Read each time and write it in the space under the clock.

1. 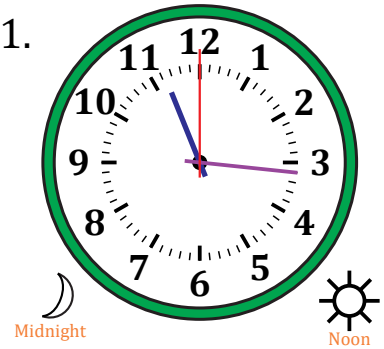

_____

2. 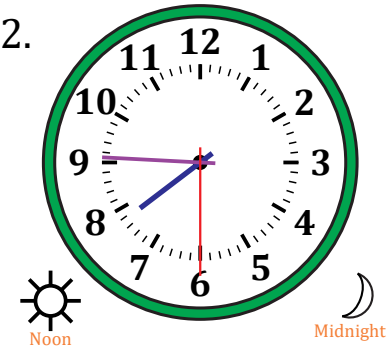

_____

3. 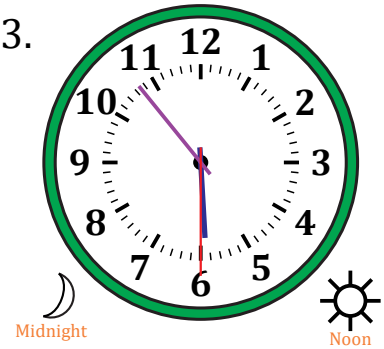

_____

4. 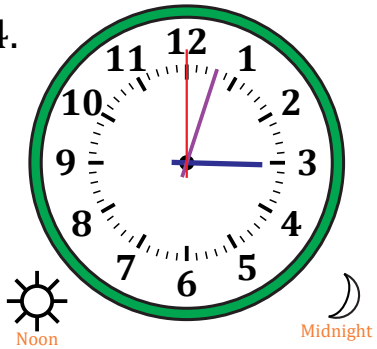

_____

5. 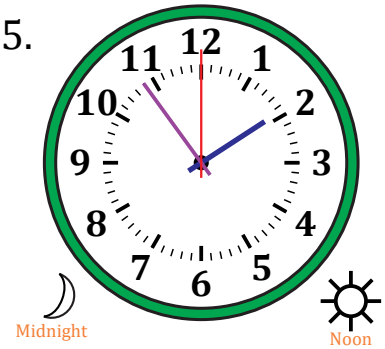

_____

6. 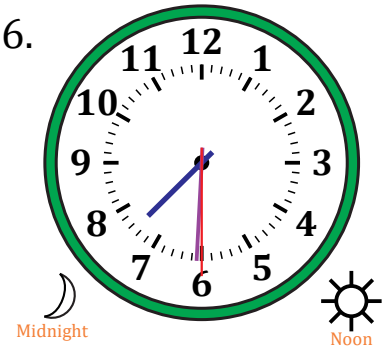

_____

7. 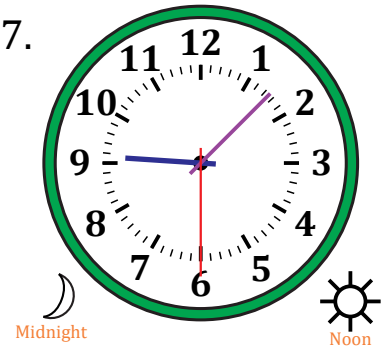

_____

8. 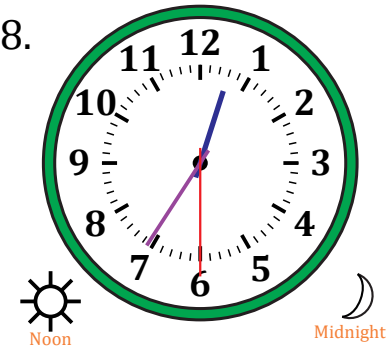

_____

9. 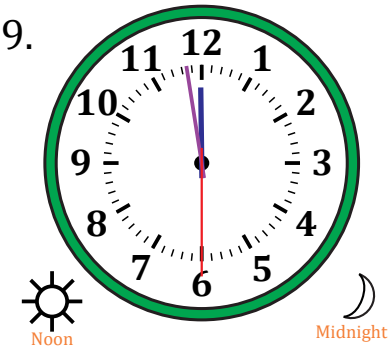

_____

10. 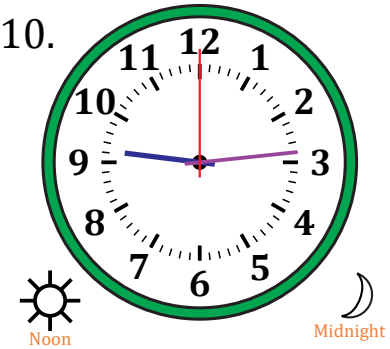

_____

11. 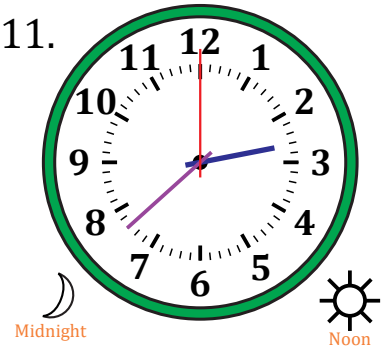

_____

12. 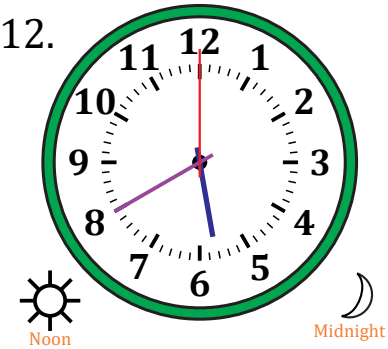

_____

Reading Time on Analog Clocks (A) Answers

Name: _____ Date: _____

Read each time and write it in the space under the clock.

1. 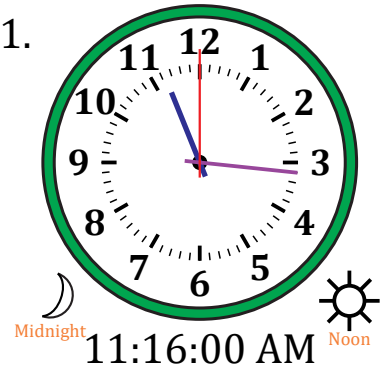

11:16:00 AM

2. 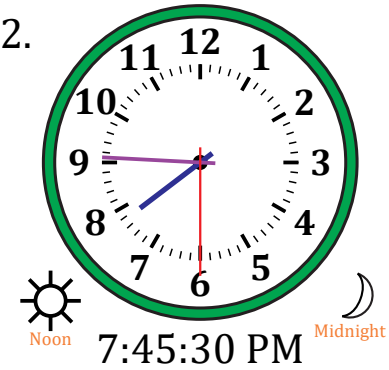

7:45:30 PM

3. 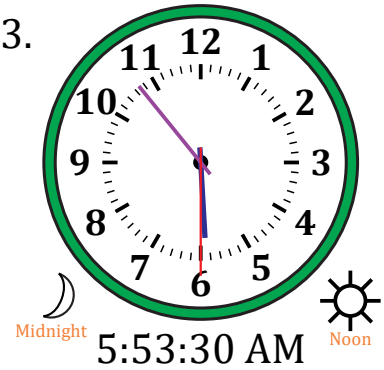

5:53:30 AM

4. 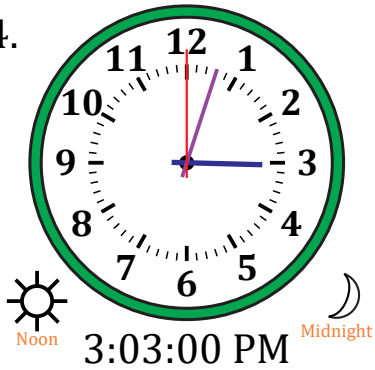

3:03:00 PM

5. 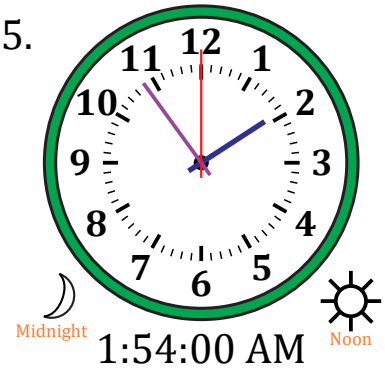

1:54:00 AM

6. 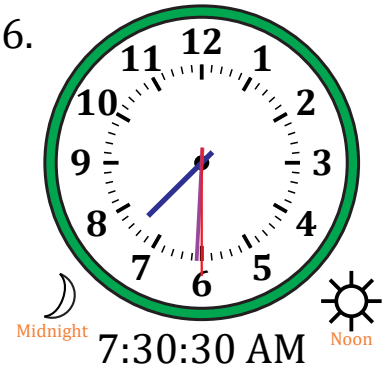

7:30:30 AM

7. 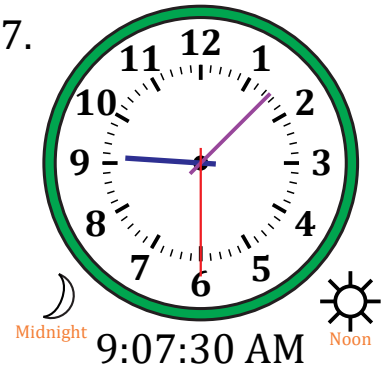

9:07:30 AM

8. 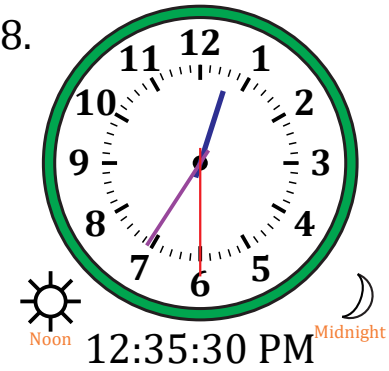

12:35:30 PM

9. 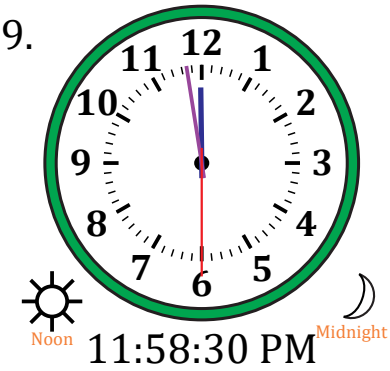

11:58:30 PM

10. 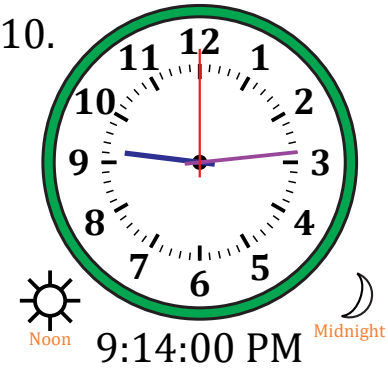

9:14:00 PM

11. 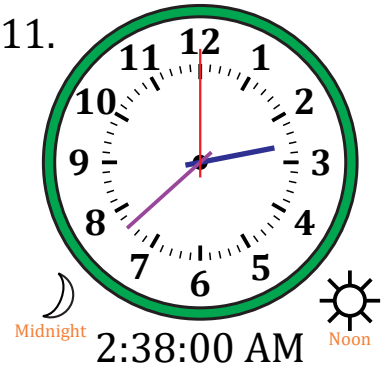

2:38:00 AM

12. 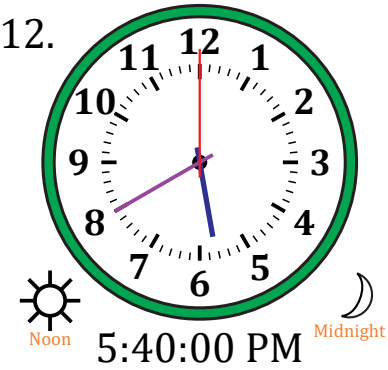

5:40:00 PM

Reading Time on Analog Clocks (B)

Name: _____ Date: _____

Read each time and write it in the space under the clock.

1.
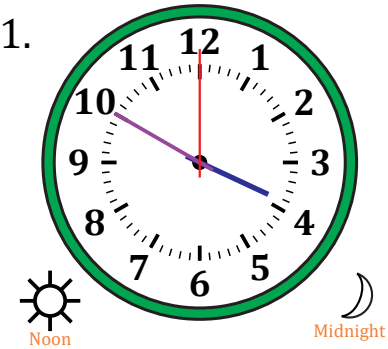

_____

2.
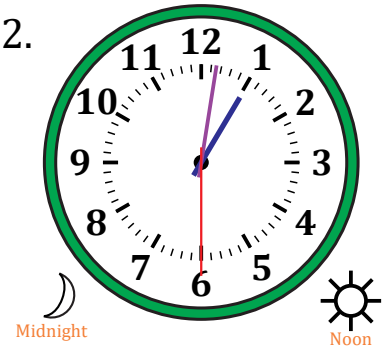

_____

3.
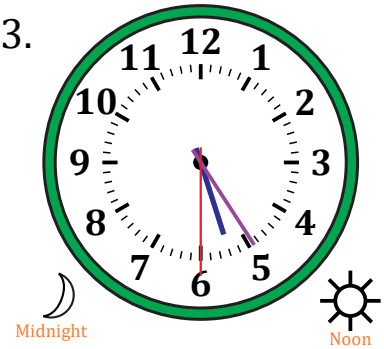

_____

4.
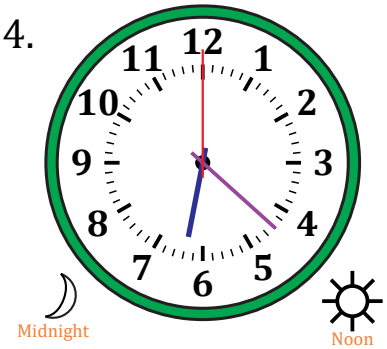

_____

5.
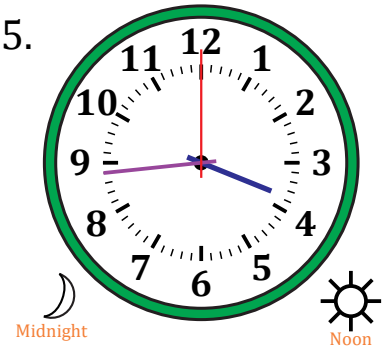

_____

6.
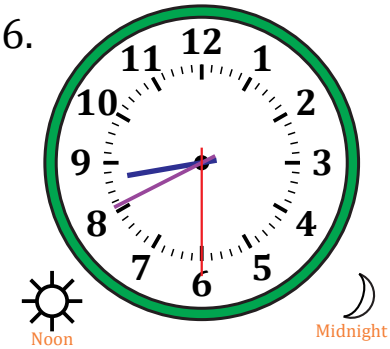

_____

7.
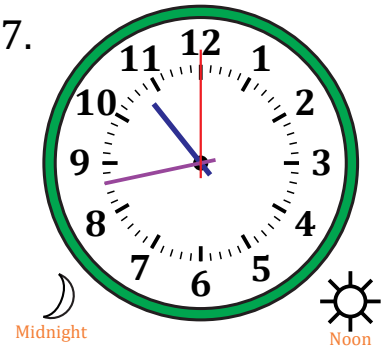

_____

8.
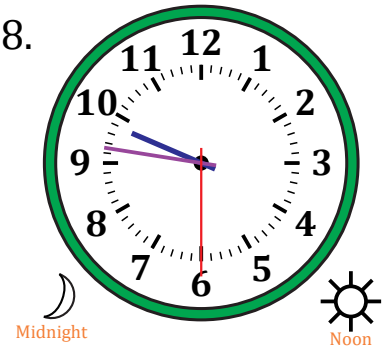

_____

9.
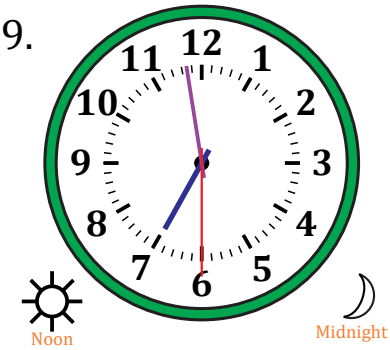

_____

10.
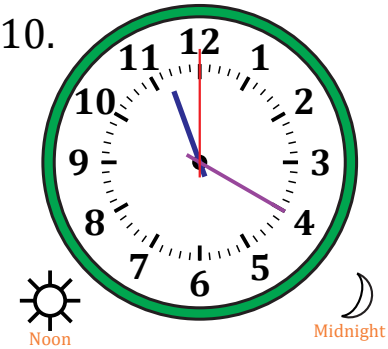

_____

11.
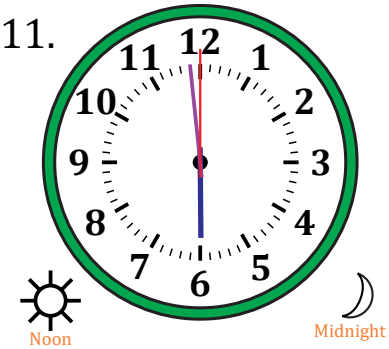

_____

12.
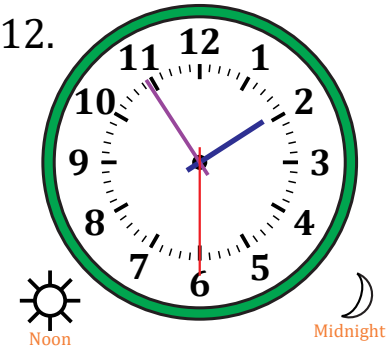

_____

Reading Time on Analog Clocks (B) Answers

Name: _____ Date: _____

Read each time and write it in the space under the clock.

1. 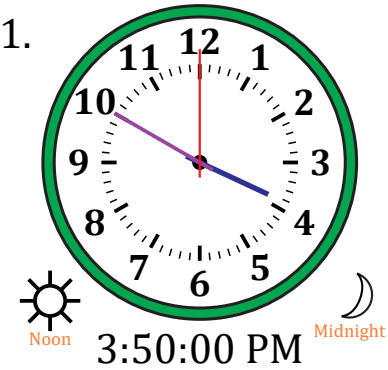

3:50:00 PM

2. 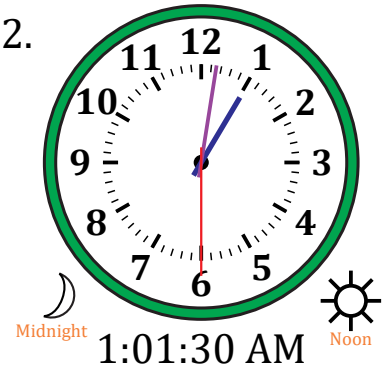

1:01:30 AM

3. 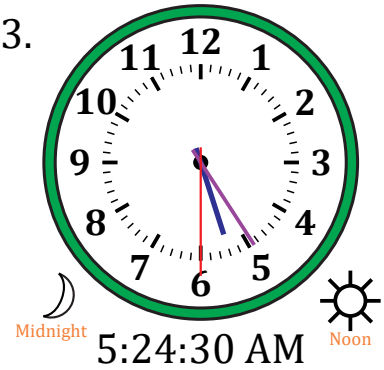

5:24:30 AM

4. 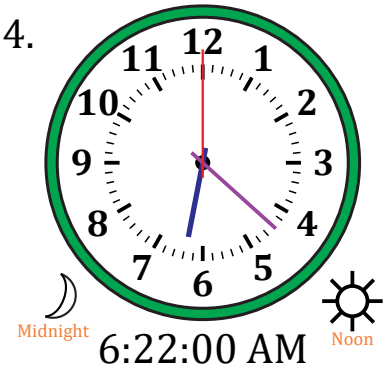

6:22:00 AM

5. 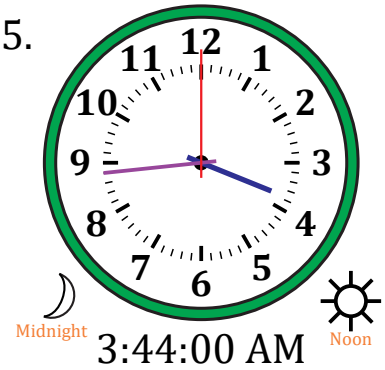

3:44:00 AM

6. 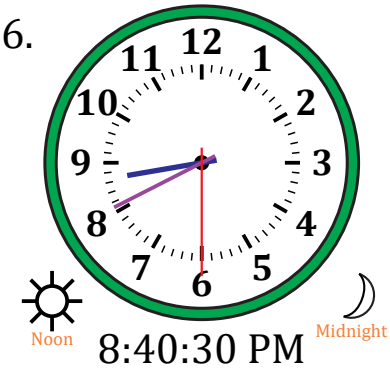

8:40:30 PM

7. 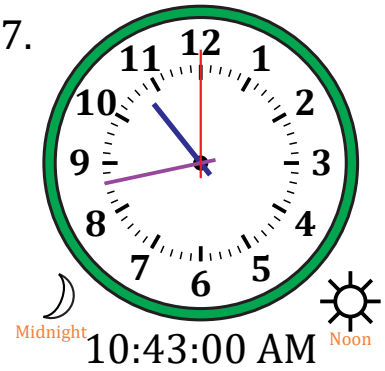

10:43:00 AM

8. 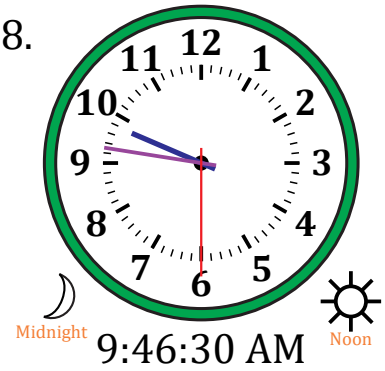

9:46:30 AM

9. 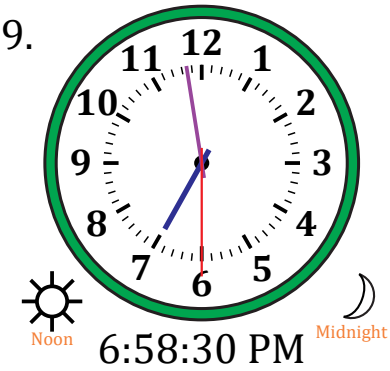

6:58:30 PM

10. 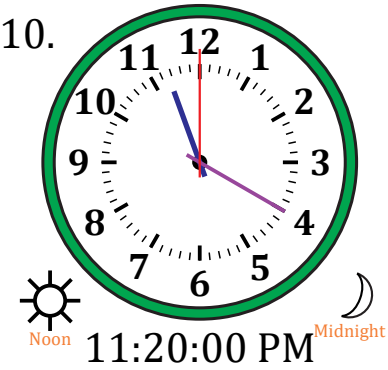

11:20:00 PM

11. 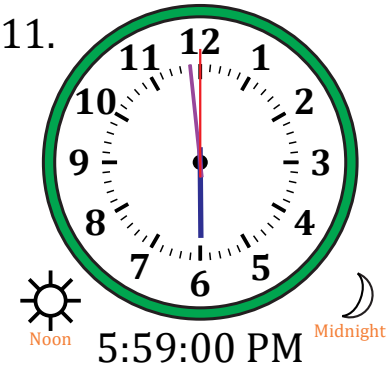

5:59:00 PM

12. 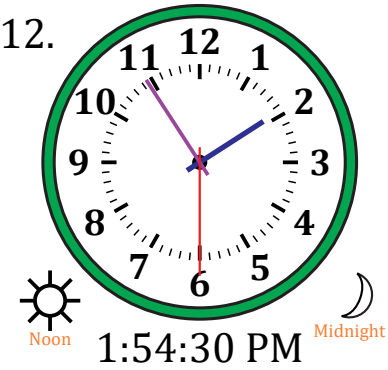

1:54:30 PM

Reading Time on Analog Clocks (C)

Name: _____ Date: _____

Read each time and write it in the space under the clock.

1.
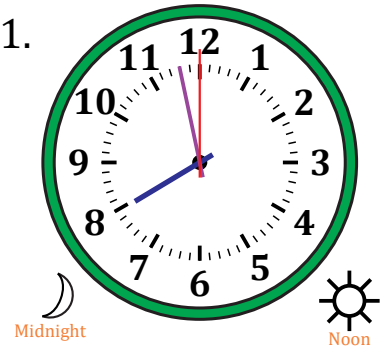

_____

2.
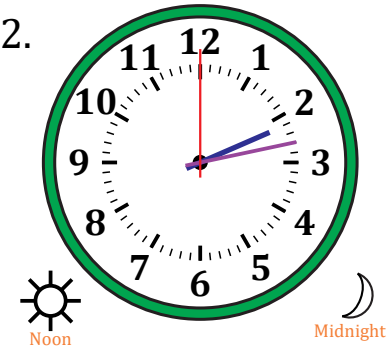

_____

3.
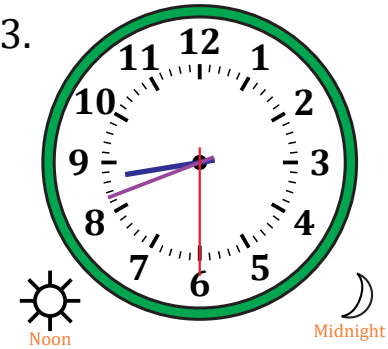

_____

4.
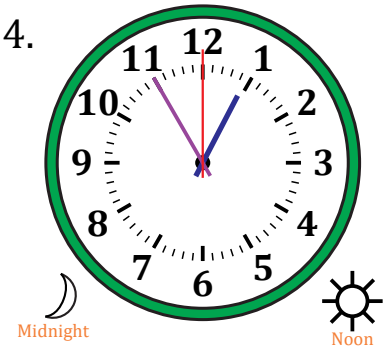

_____

5.
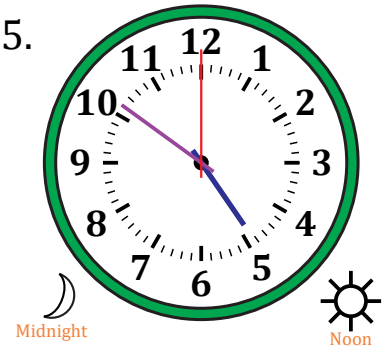

_____

6.
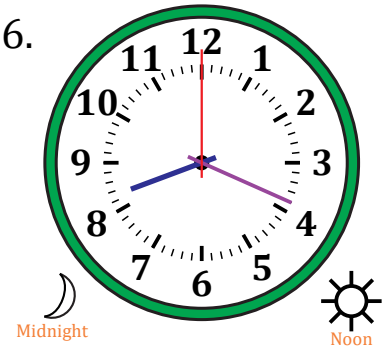

_____

7.
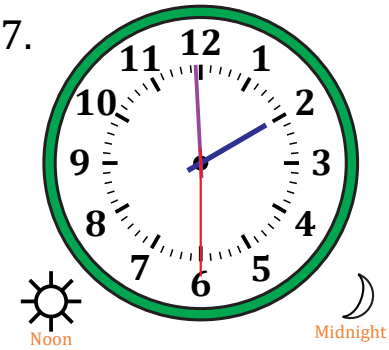

_____

8.
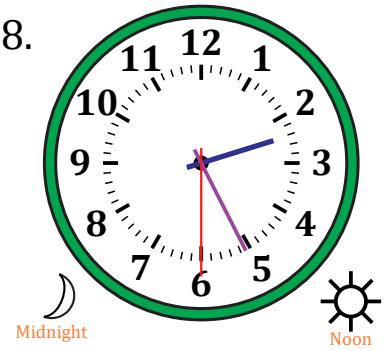

_____

9.
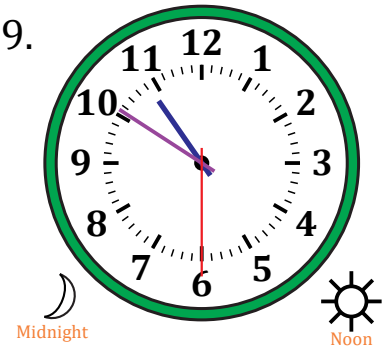

_____

10.
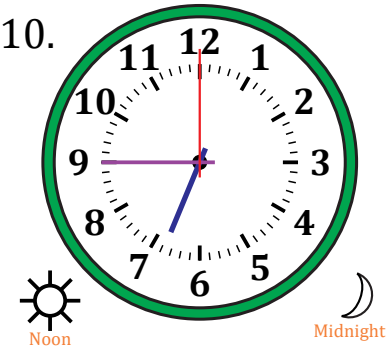

_____

11.
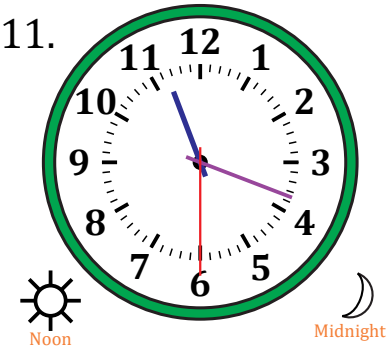

_____

12.
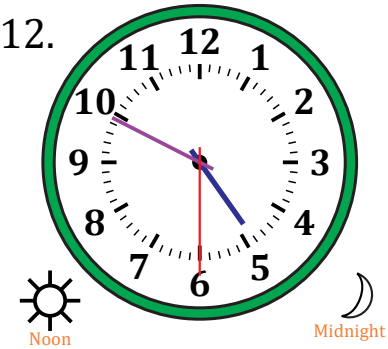

_____

Reading Time on Analog Clocks (C) Answers

Name: _____ Date: _____

Read each time and write it in the space under the clock.

1. 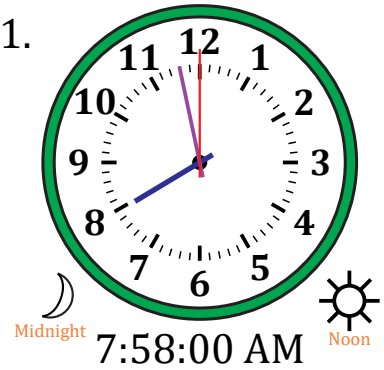

7:58:00 AM

2. 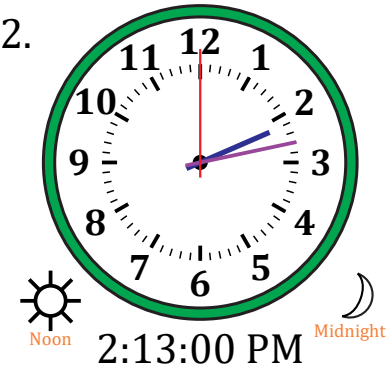

2:13:00 PM

3. 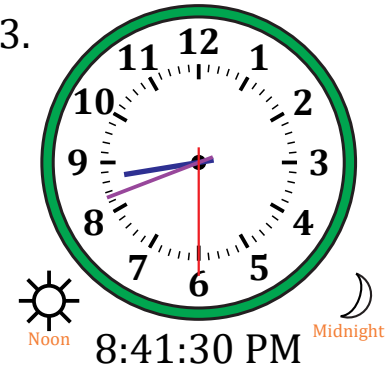

8:41:30 PM

4. 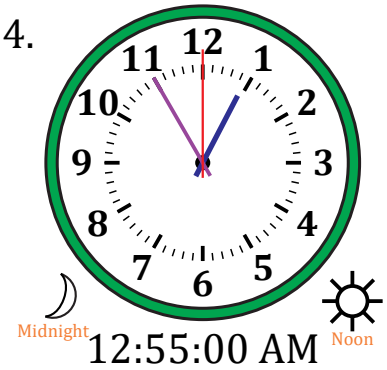

12:55:00 AM

5. 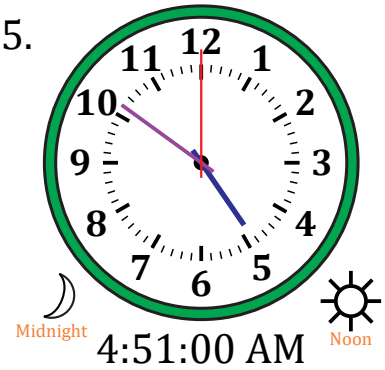

4:51:00 AM

6. 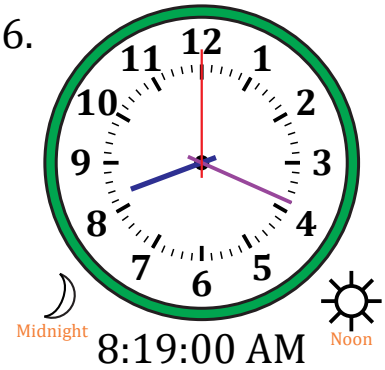

8:19:00 AM

7. 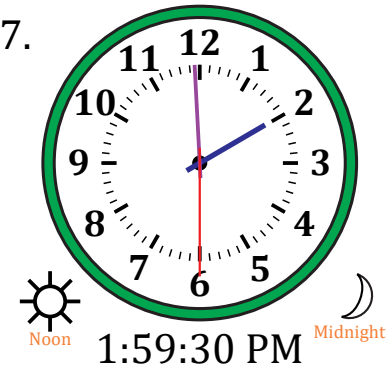

1:59:30 PM

8. 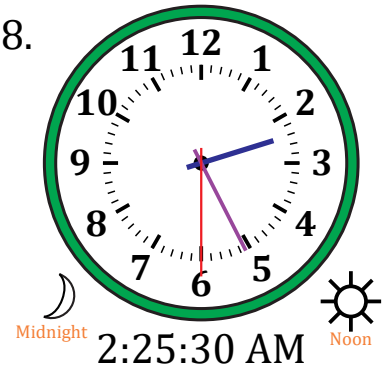

2:25:30 AM

9. 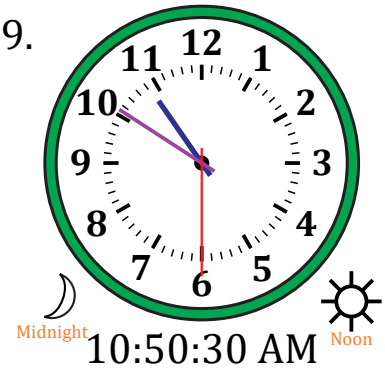

10:50:30 AM

10. 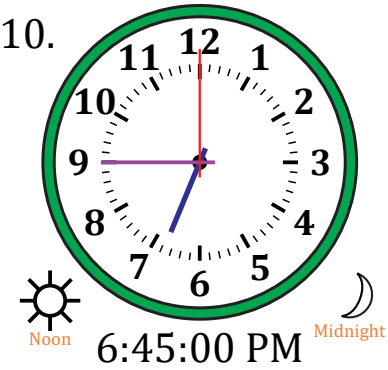

6:45:00 PM

11. 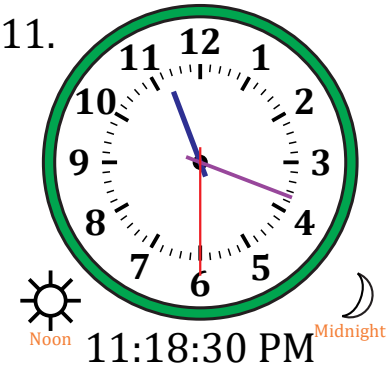

11:18:30 PM

12. 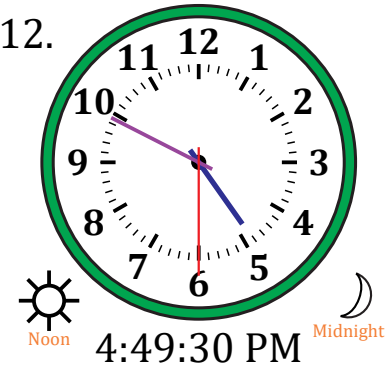

4:49:30 PM

Reading Time on Analog Clocks (D)

Name: _____ Date: _____

Read each time and write it in the space under the clock.

1.
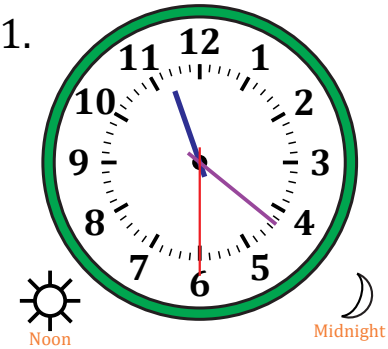

_____

2.
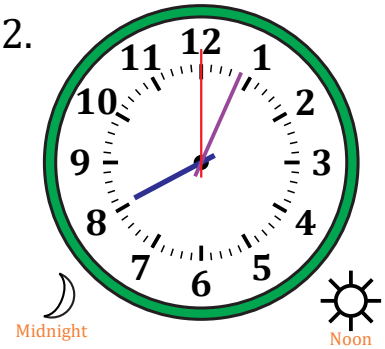

_____

3.
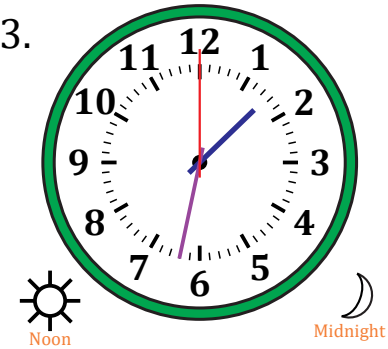

_____

4.
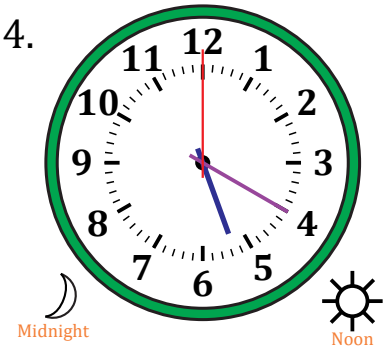

_____

5.
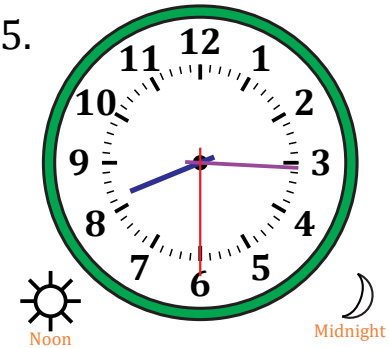

_____

6.
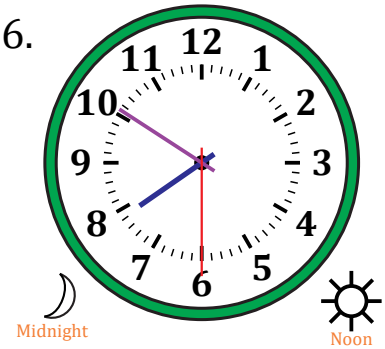

_____

7.
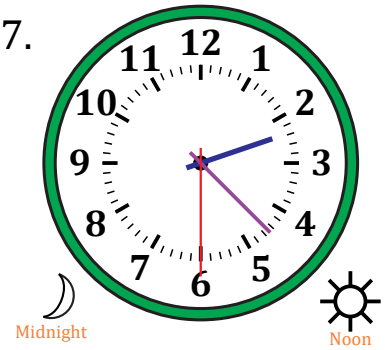

_____

8.
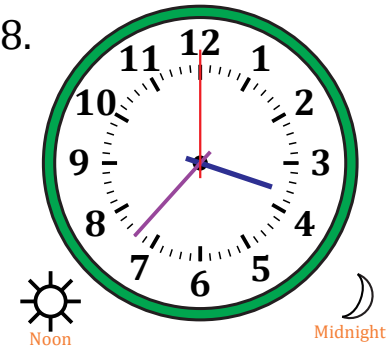

_____

9.
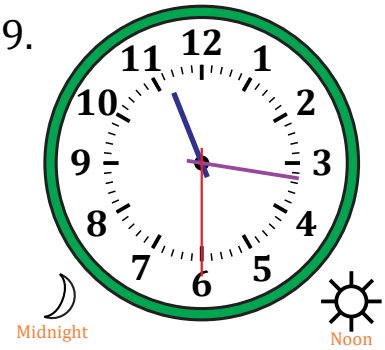

_____

10.
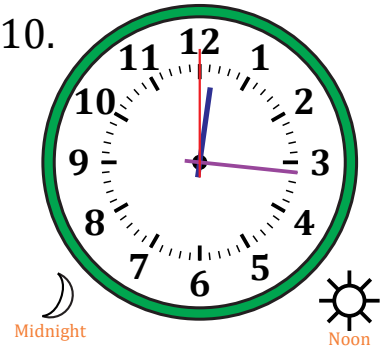

_____

11.
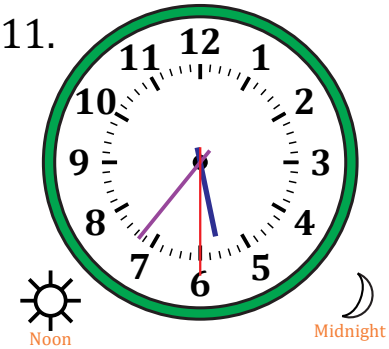

_____

12.
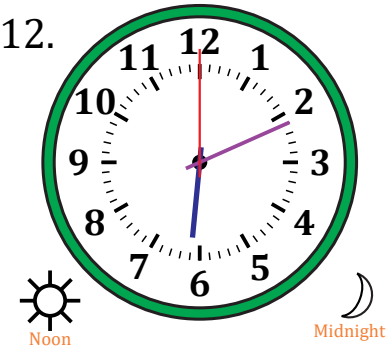

_____

Reading Time on Analog Clocks (D) Answers

Name: _____ Date: _____

Read each time and write it in the space under the clock.

1. 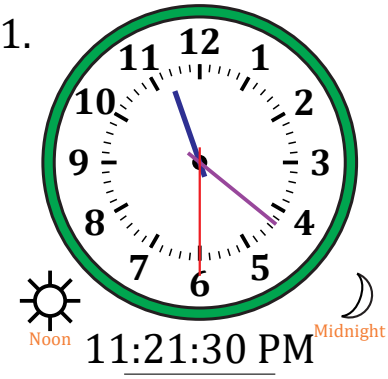

11:21:30 PM

2. 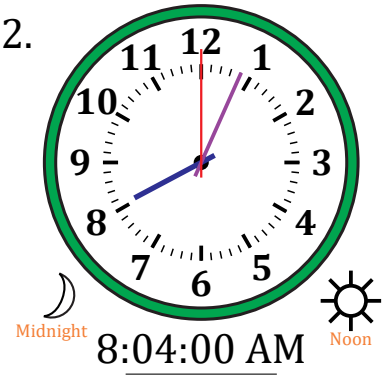

8:04:00 AM

3. 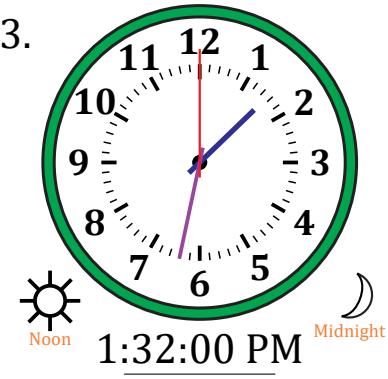

1:32:00 PM

4. 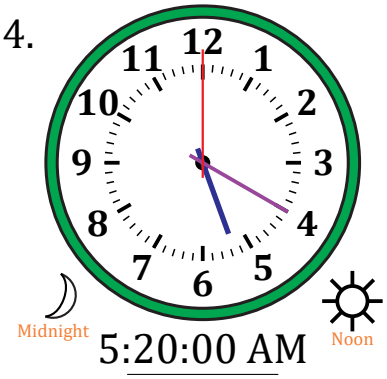

5:20:00 AM

5. 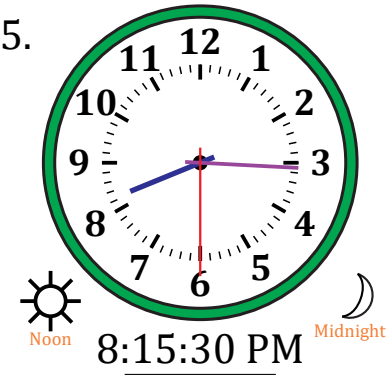

8:15:30 PM

6. 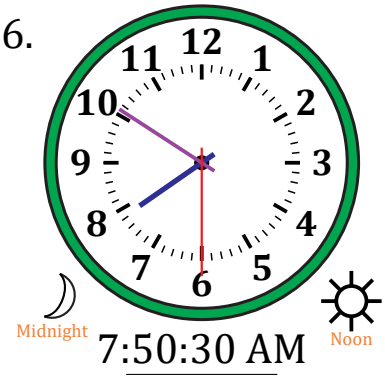

7:50:30 AM

7. 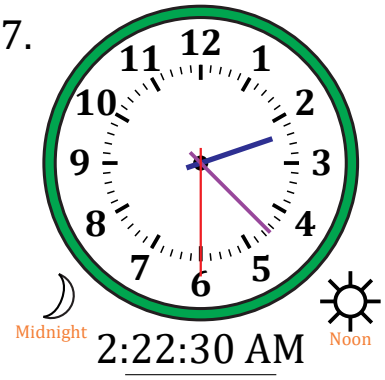

2:22:30 AM

8. 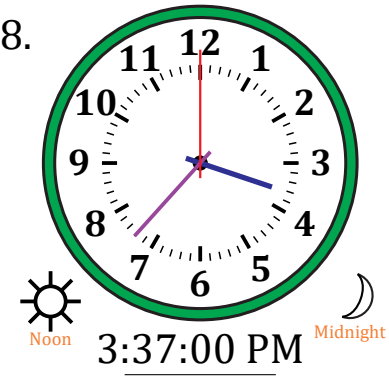

3:37:00 PM

9. 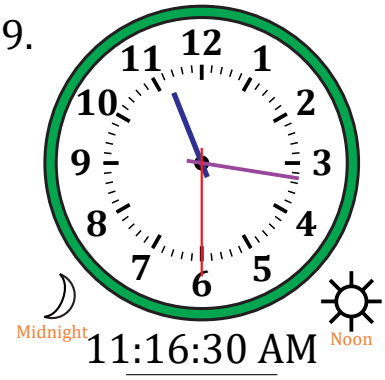

11:16:30 AM

10. 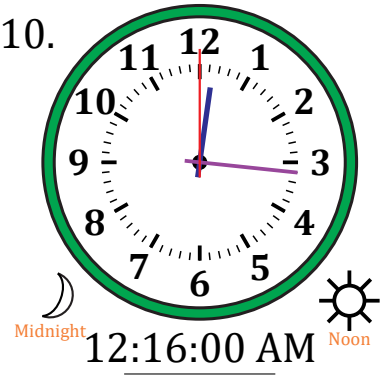

12:16:00 AM

11. 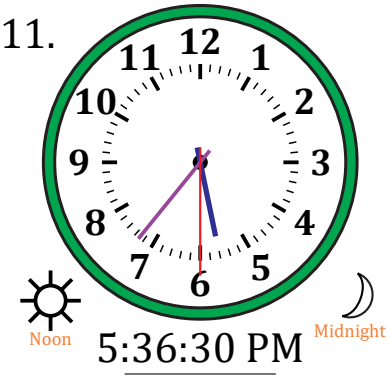

5:36:30 PM

12. 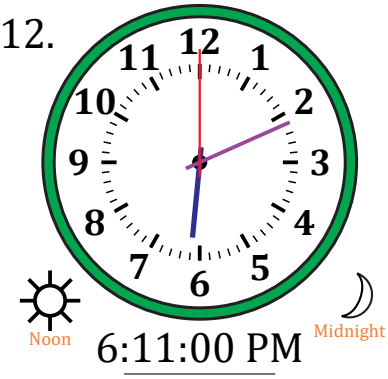

6:11:00 PM

Reading Time on Analog Clocks (E)

Name: _____ Date: _____

Read each time and write it in the space under the clock.

1. 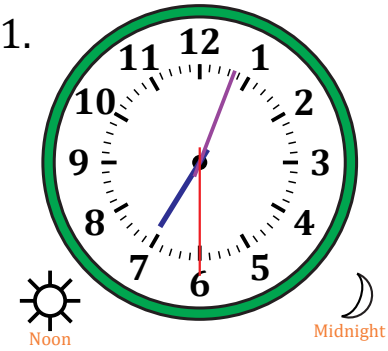

_____

2. 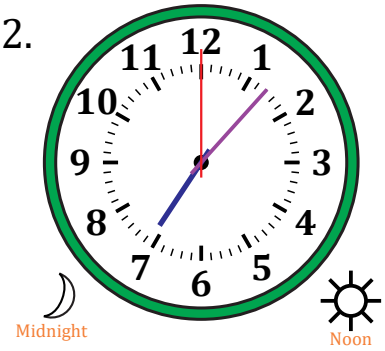

_____

3. 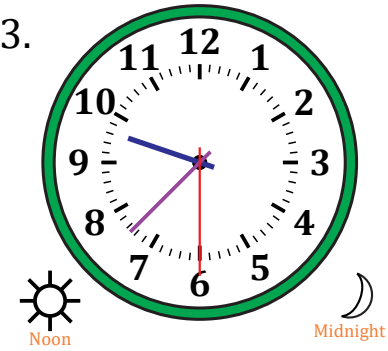

_____

4. 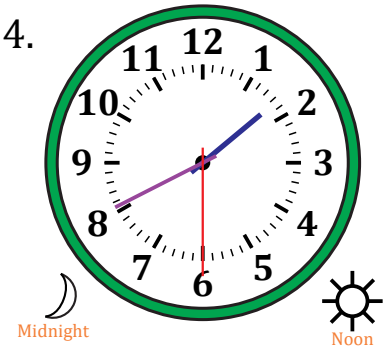

_____

5. 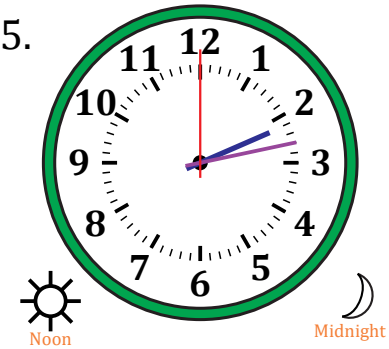

_____

6. 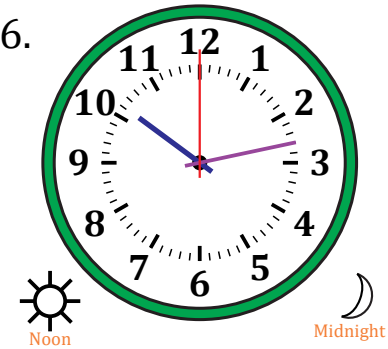

_____

7. 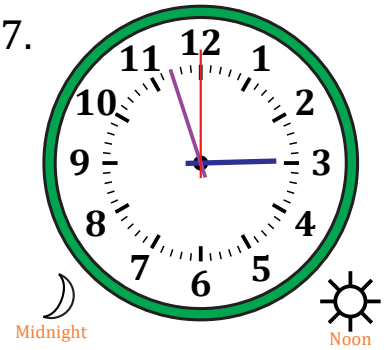

_____

8. 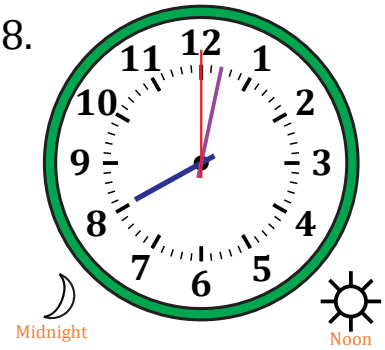

_____

9. 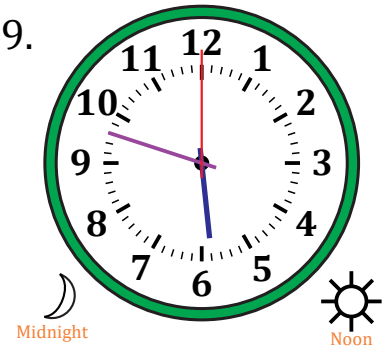

_____

10. 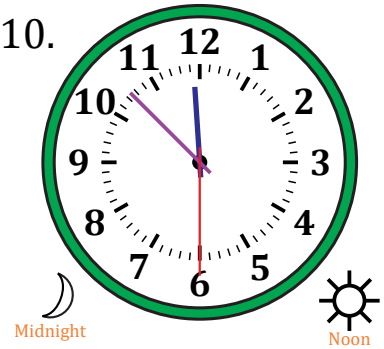

_____

11. 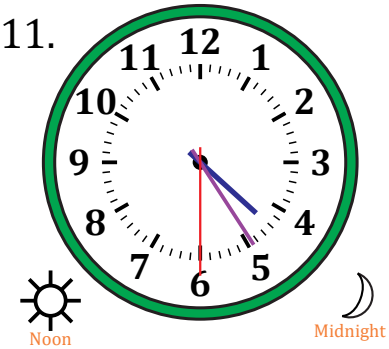

_____

12. 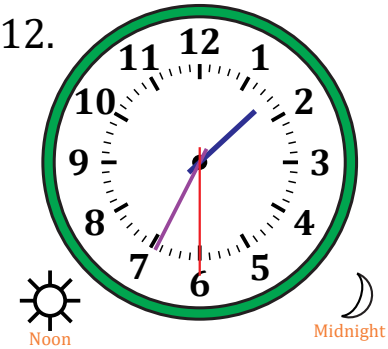

_____

Reading Time on Analog Clocks (E) Answers

Name: _____ Date: _____

Read each time and write it in the space under the clock.

1. 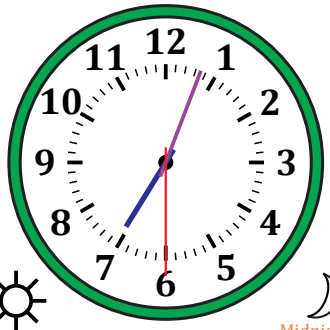

7:03:30 PM

2. 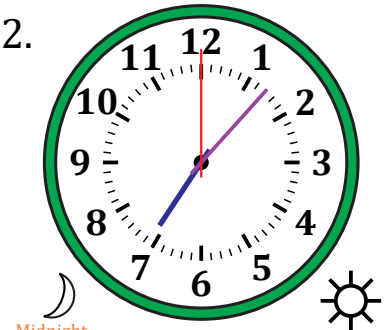

7:07:00 AM

3. 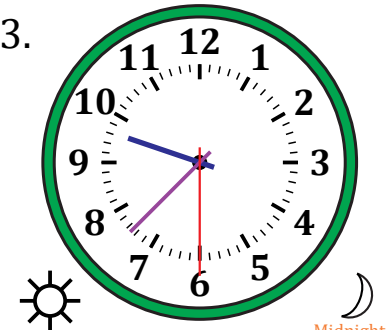

9:37:30 PM

4. 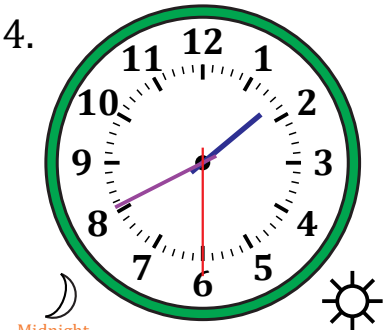

1:40:30 AM

5. 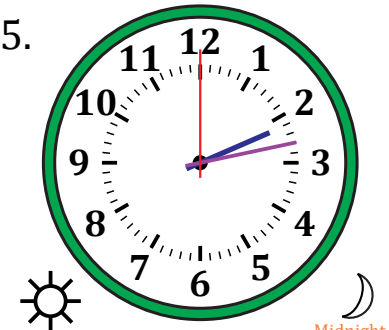

2:13:00 PM

6. 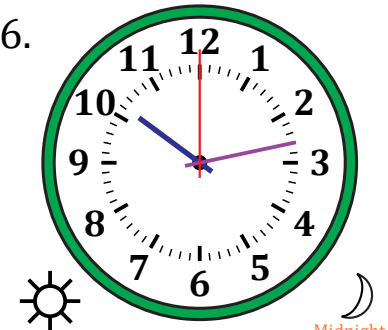

10:13:00 PM

7. 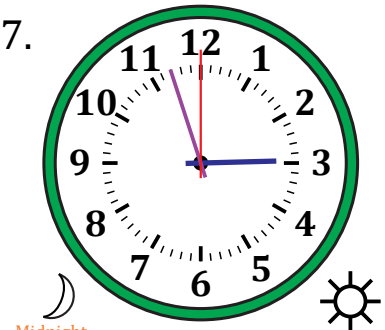

2:57:00 AM

8. 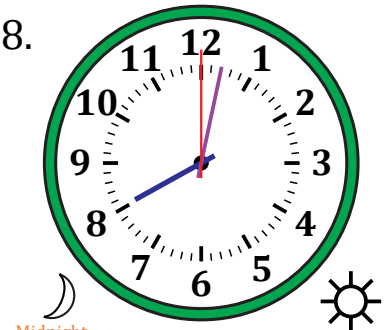

8:02:00 AM

9. 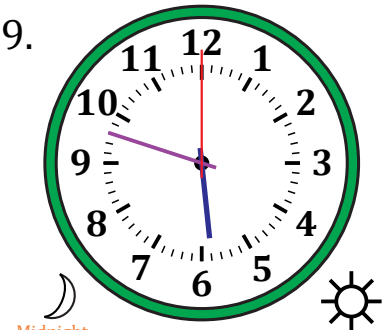

5:48:00 AM

10. 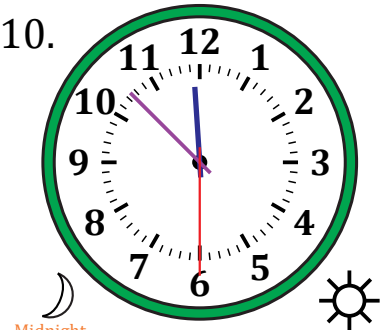

11:52:30 AM

11. 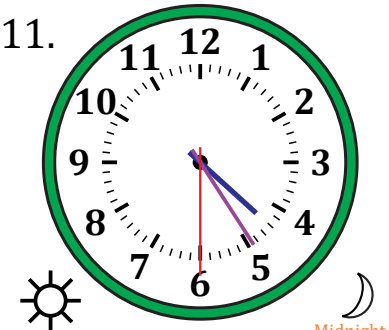

4:24:30 PM

12. 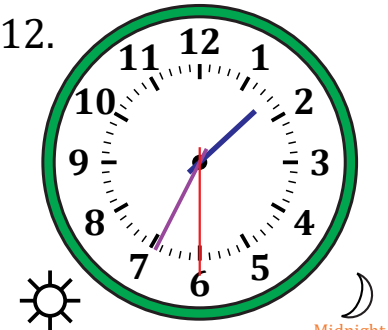

1:34:30 PM

Reading Time on Analog Clocks (F)

Name: _____ Date: _____

Read each time and write it in the space under the clock.

1. 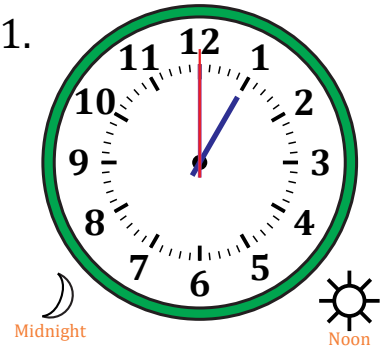

_____

2. 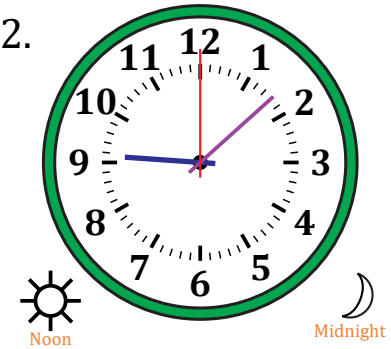

_____

3. 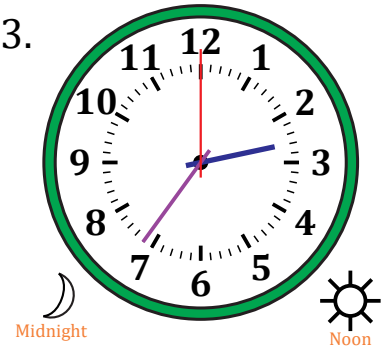

_____

4. 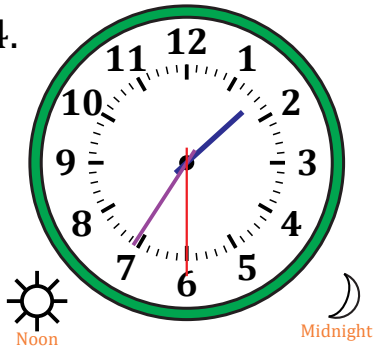

_____

5. 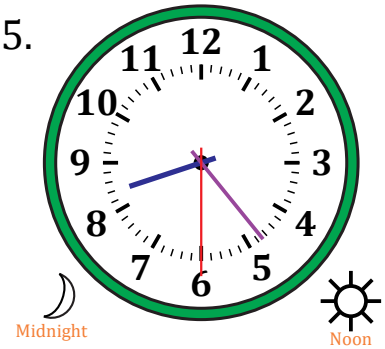

_____

6. 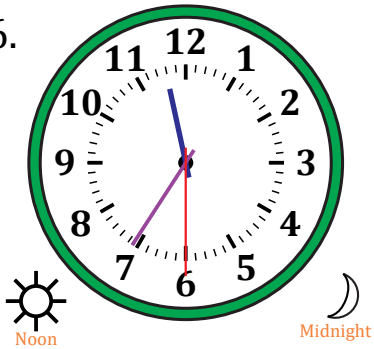

_____

7. 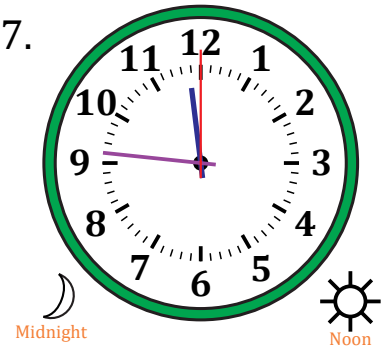

_____

8. 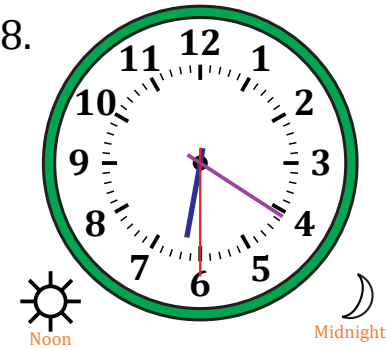

_____

9. 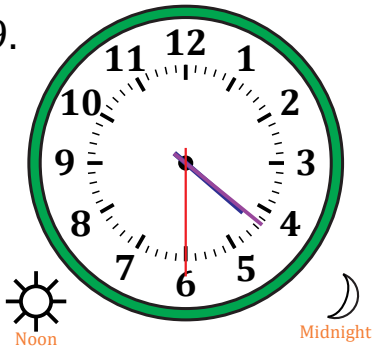

_____

10. 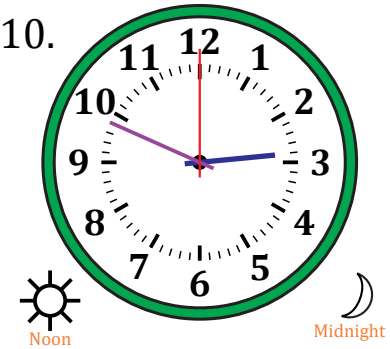

_____

11. 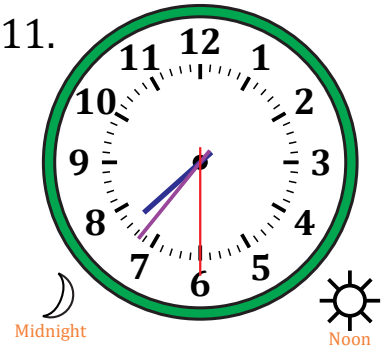

_____

12. 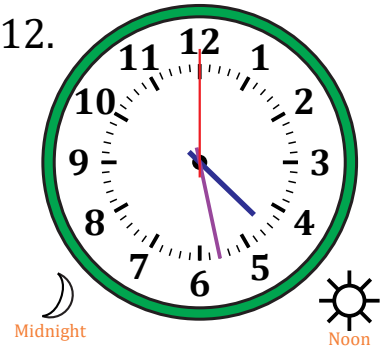

_____

Reading Time on Analog Clocks (F) Answers

Name: _____ Date: _____

Read each time and write it in the space under the clock.

1.
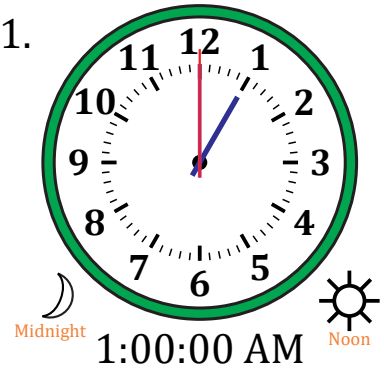

1:00:00 AM

2.
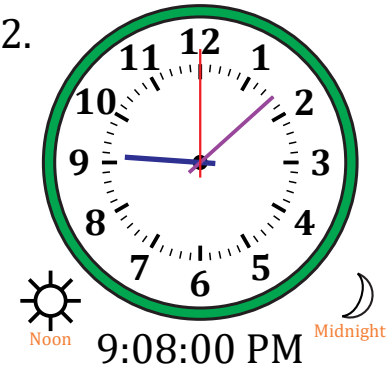

9:08:00 PM

3.
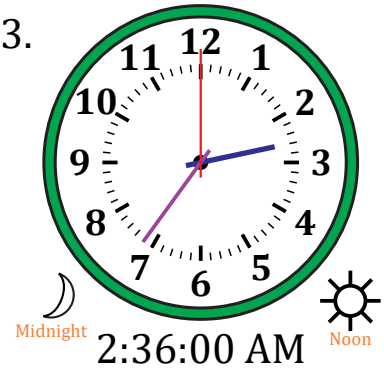

2:36:00 AM

4.
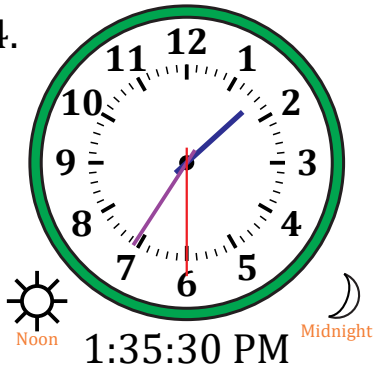

1:35:30 PM

5.
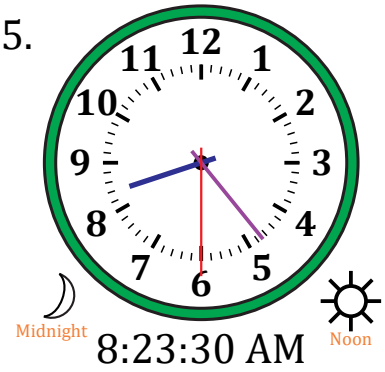

8:23:30 AM

6.
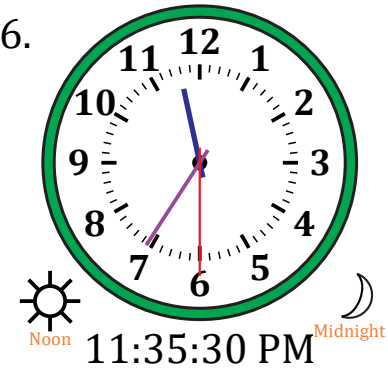

11:35:30 PM

7.
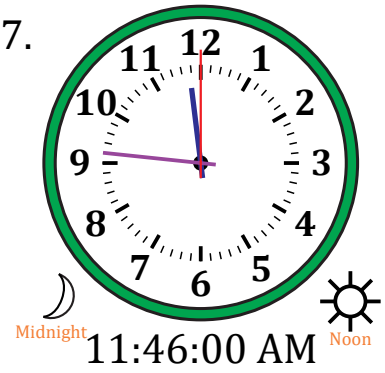

11:46:00 AM

8.
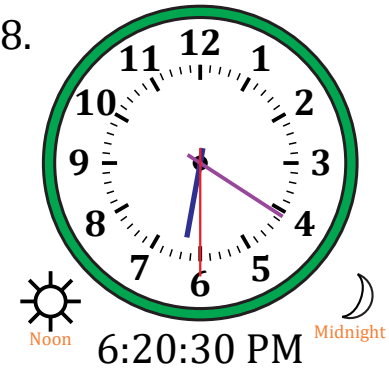

6:20:30 PM

9.
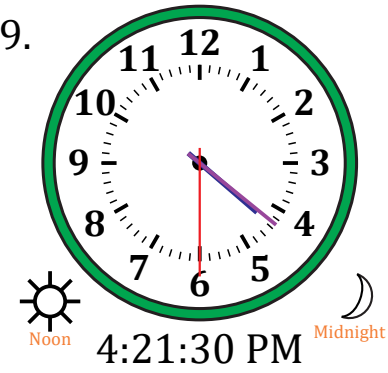

4:21:30 PM

10.
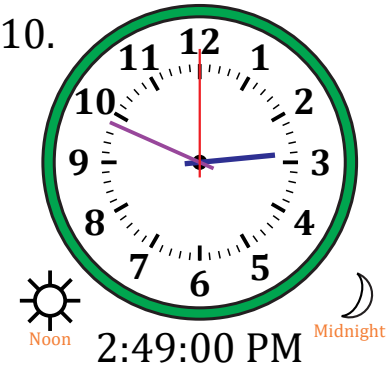

2:49:00 PM

11.
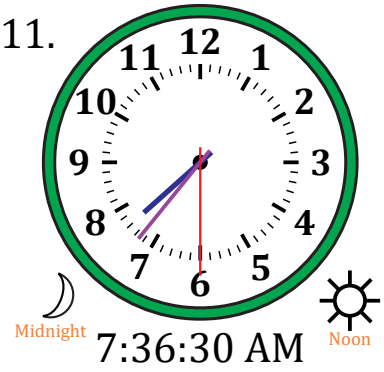

7:36:30 AM

12.
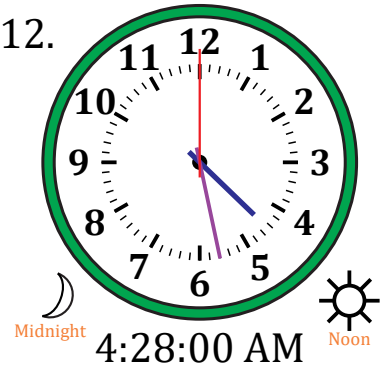

4:28:00 AM

Reading Time on Analog Clocks (G)

Name: _____ Date: _____

Read each time and write it in the space under the clock.

1.
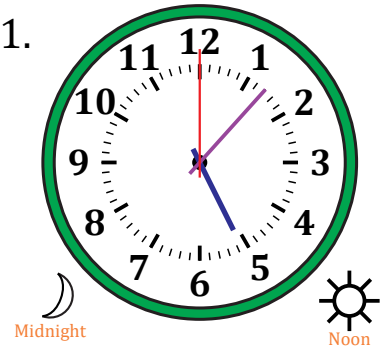

_____

2.
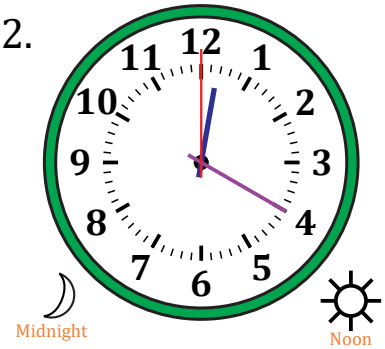

_____

3.
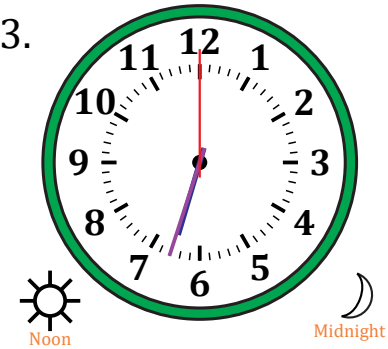

_____

4.
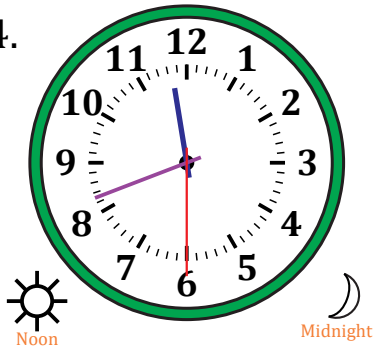

_____

5.
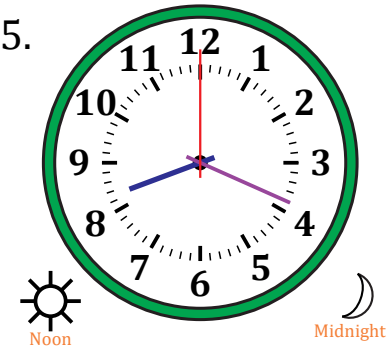

_____

6.
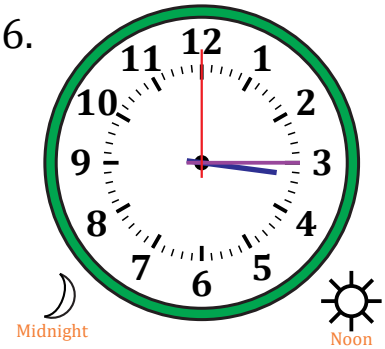

_____

7.
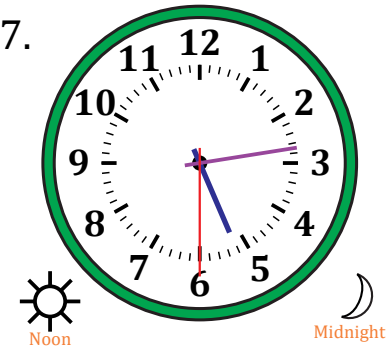

_____

8.
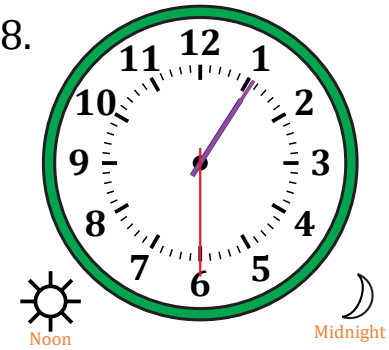

_____

9.
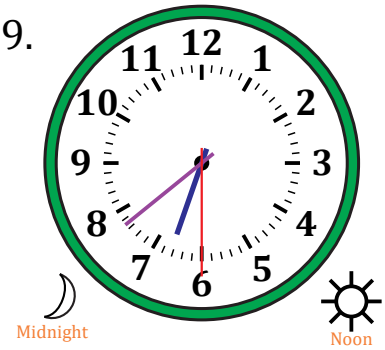

_____

10.
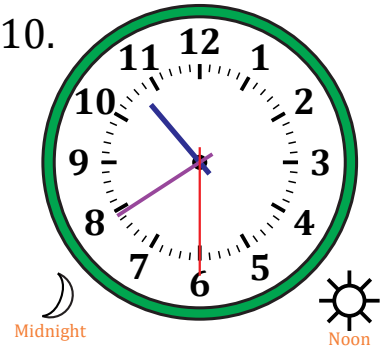

_____

11.
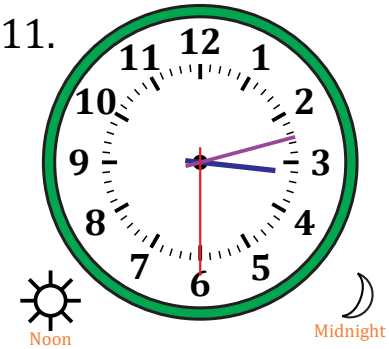

_____

12.
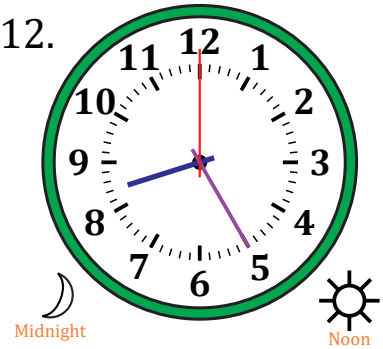

_____

Reading Time on Analog Clocks (G) Answers

Name: _____ Date: _____

Read each time and write it in the space under the clock.

1. 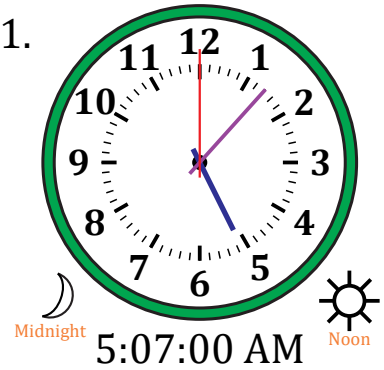

5:07:00 AM

2. 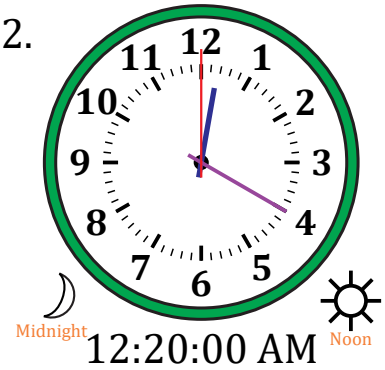

12:20:00 AM

3. 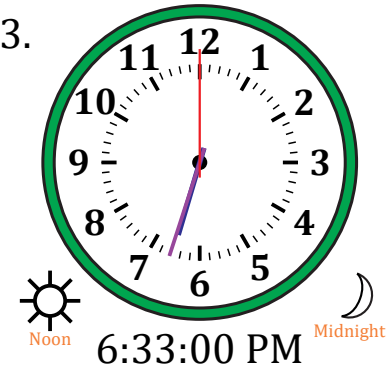

6:33:00 PM

4. 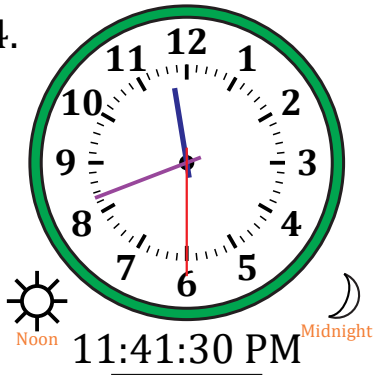

11:41:30 PM

5. 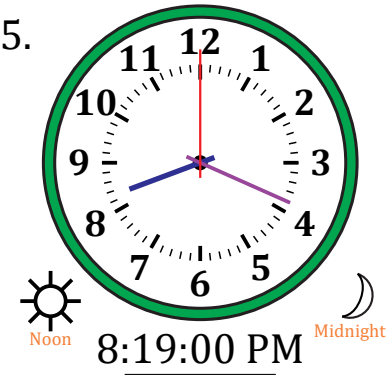

8:19:00 PM

6. 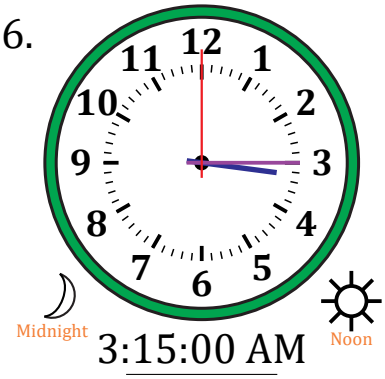

3:15:00 AM

7. 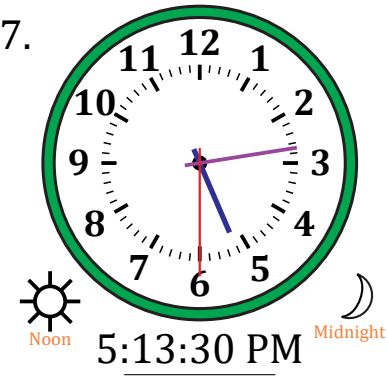

5:13:30 PM

8. 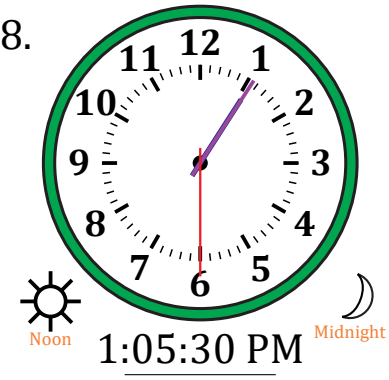

1:05:30 PM

9. 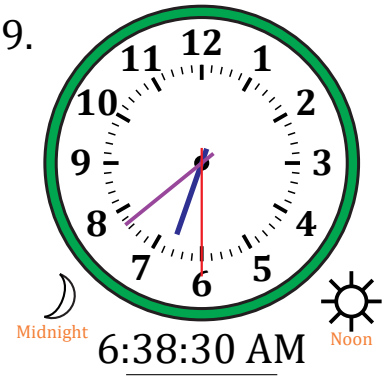

6:38:30 AM

10. 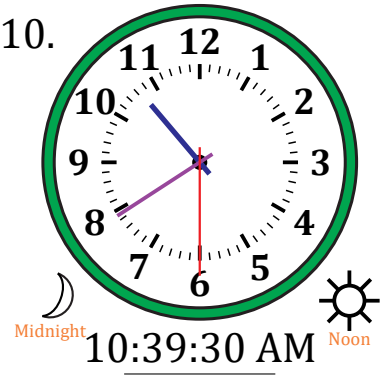

10:39:30 AM

11. 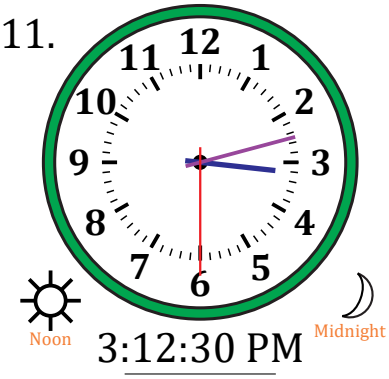

3:12:30 PM

12. 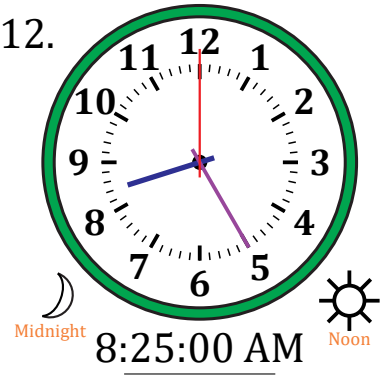

8:25:00 AM

Reading Time on Analog Clocks (H)

Name: _____ Date: _____

Read each time and write it in the space under the clock.

1.
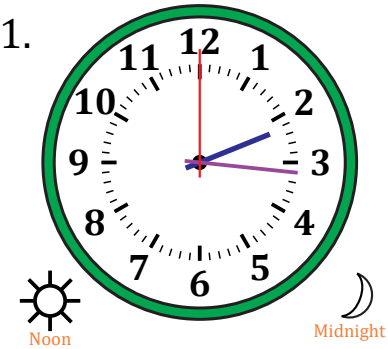

_____

2.
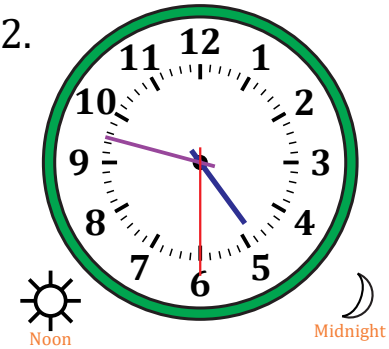

_____

3.
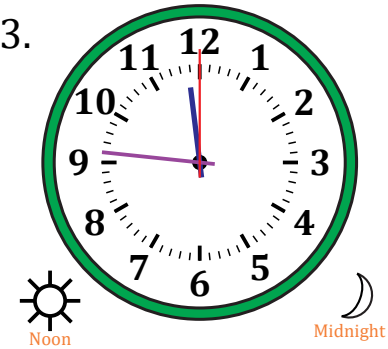

_____

4.
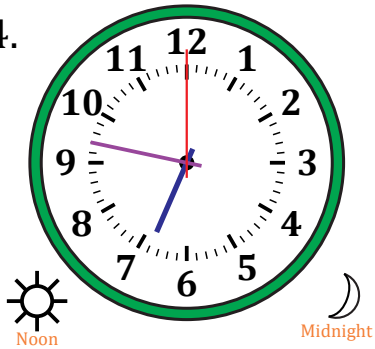

_____

5.
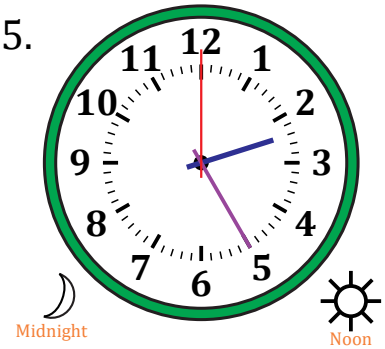

_____

6.
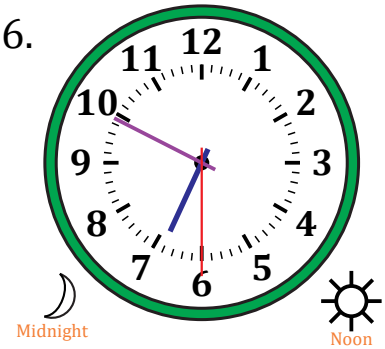

_____

7.
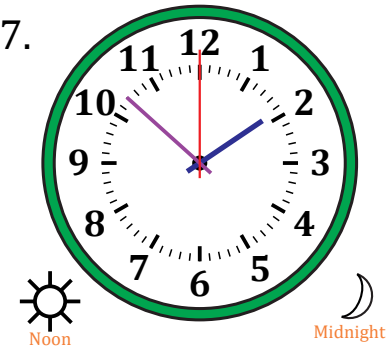

_____

8.
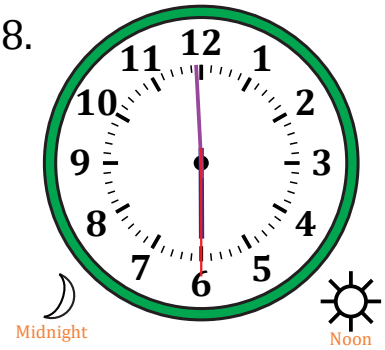

_____

9.
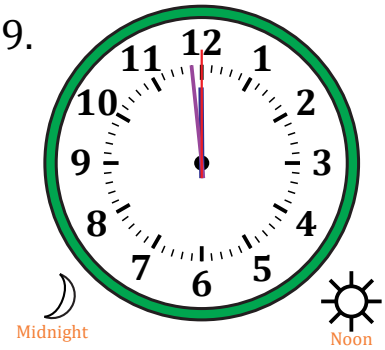

_____

10.
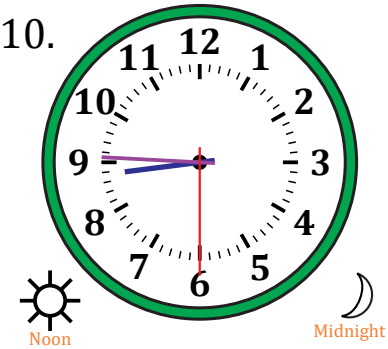

_____

11.
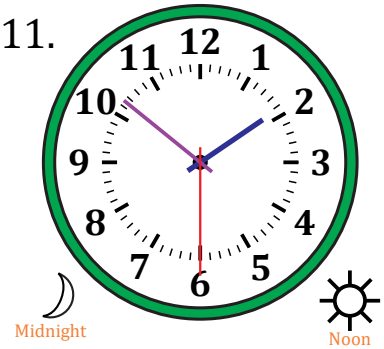

_____

12.
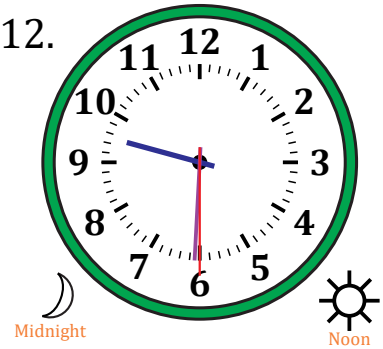

_____

Reading Time on Analog Clocks (H) Answers

Name: _____ Date: _____

Read each time and write it in the space under the clock.

1. 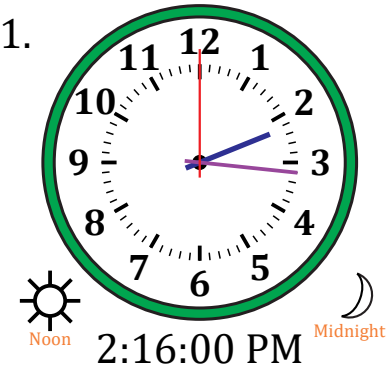

2:16:00 PM

2. 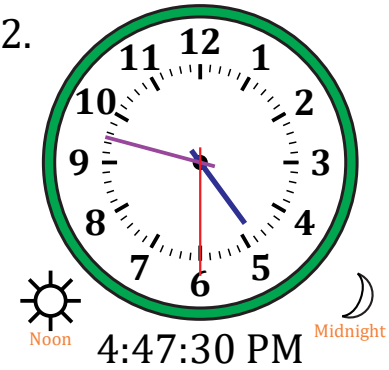

4:47:30 PM

3. 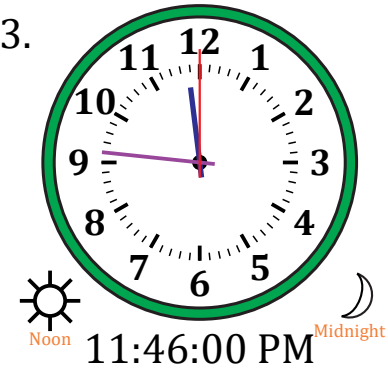

11:46:00 PM

4. 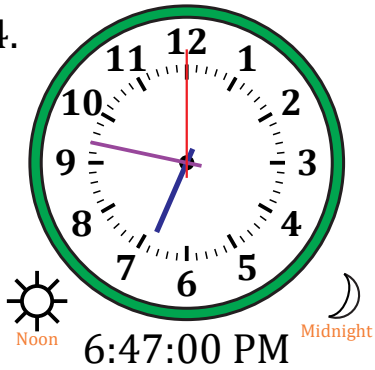

6:47:00 PM

5. 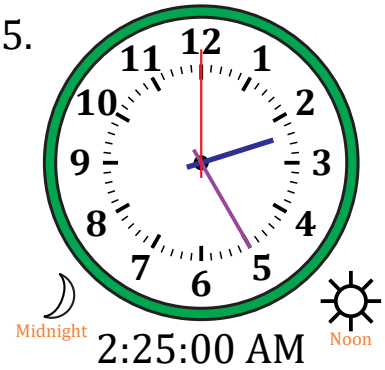

2:25:00 AM

6. 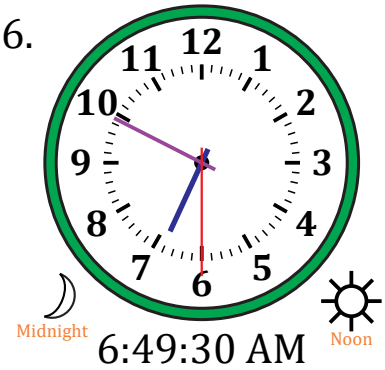

6:49:30 AM

7. 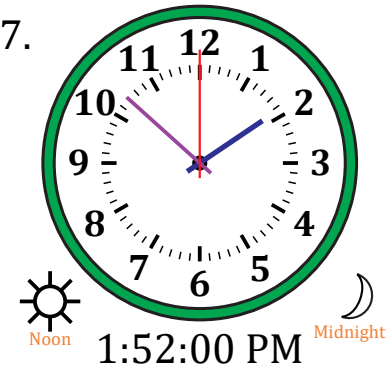

1:52:00 PM

8. 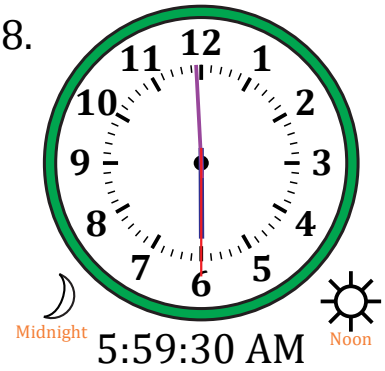

5:59:30 AM

9. 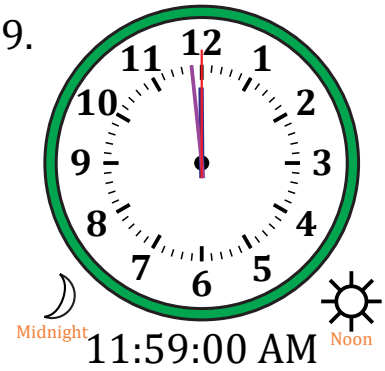

11:59:00 AM

10. 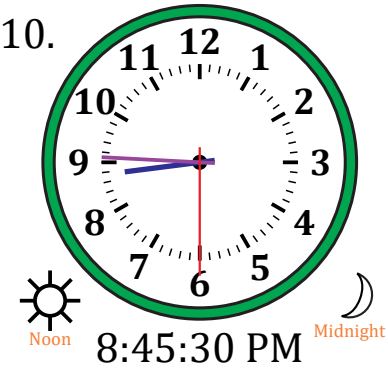

8:45:30 PM

11. 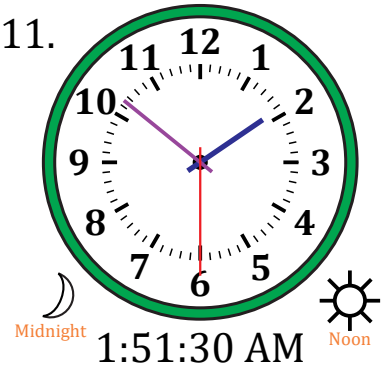

1:51:30 AM

12. 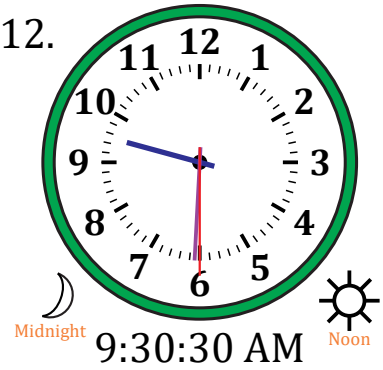

9:30:30 AM

Reading Time on Analog Clocks (I)

Name: _____ Date: _____

Read each time and write it in the space under the clock.

1.
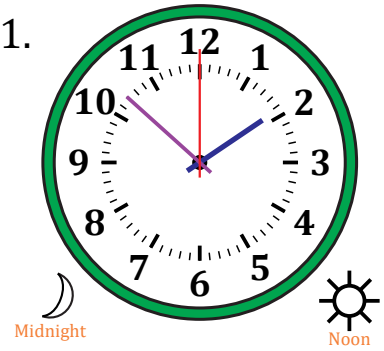

_____

2.
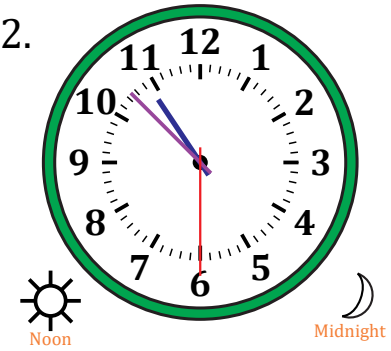

_____

3.
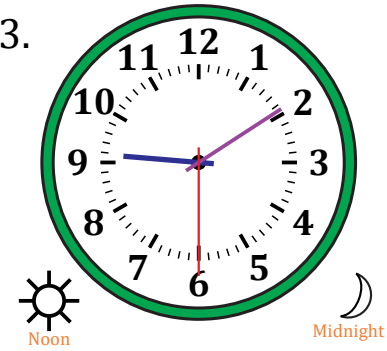

_____

4.
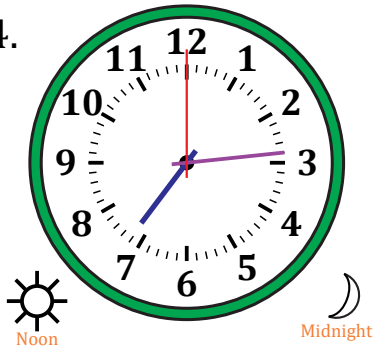

_____

5.
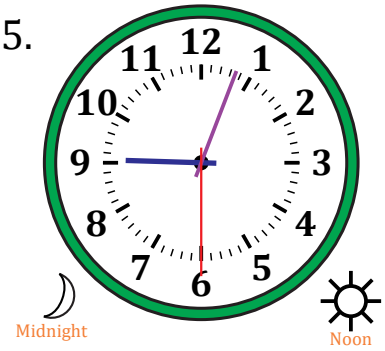

_____

6.
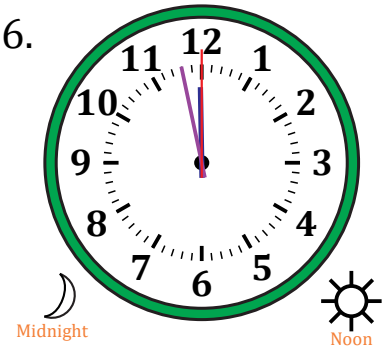

_____

7.
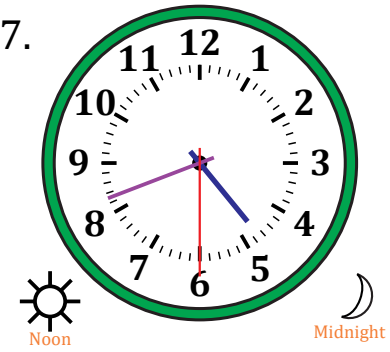

_____

8.
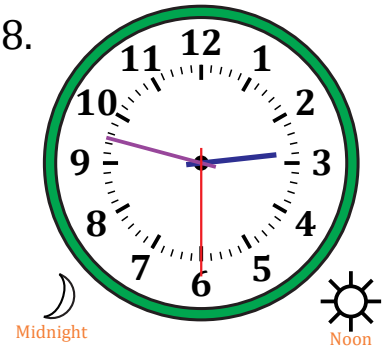

_____

9.
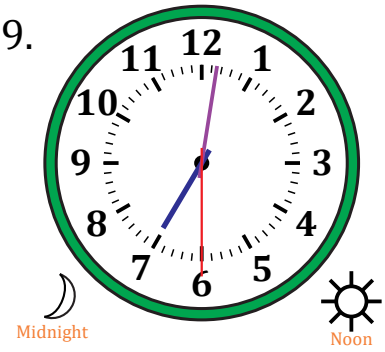

_____

10.
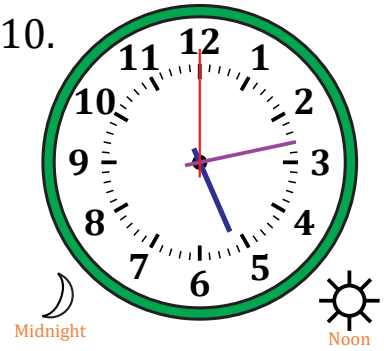

_____

11.
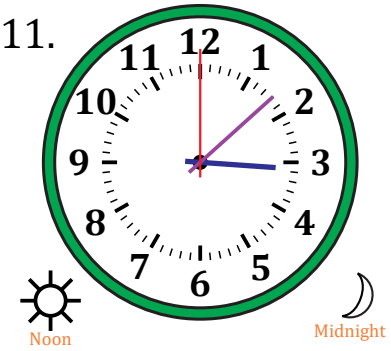

_____

12.
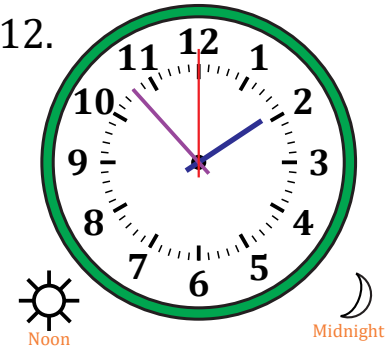

_____

Reading Time on Analog Clocks (I) Answers

Name: _____ Date: _____

Read each time and write it in the space under the clock.

1. 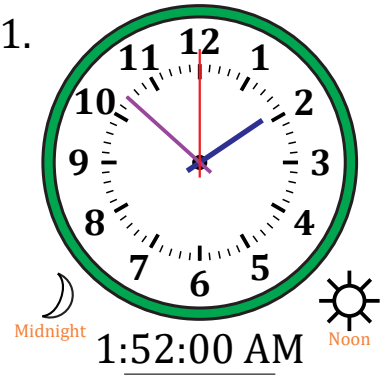

1:52:00 AM

2. 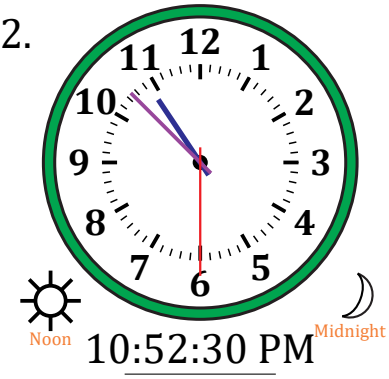

10:52:30 PM

3. 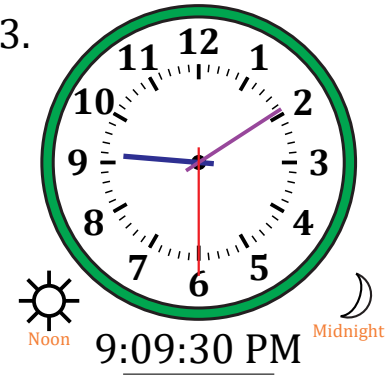

9:09:30 PM

4. 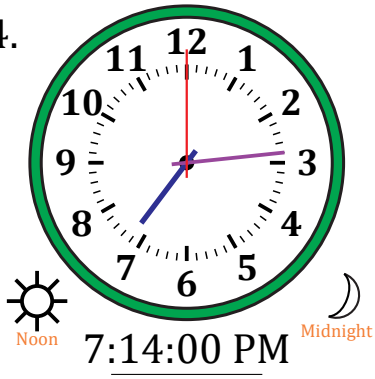

7:14:00 PM

5. 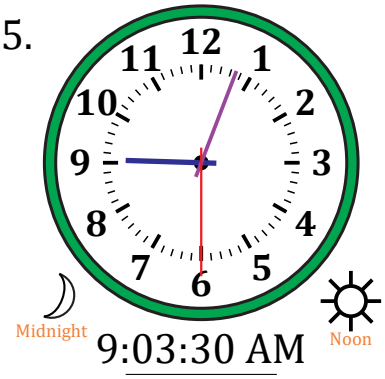

9:03:30 AM

6. 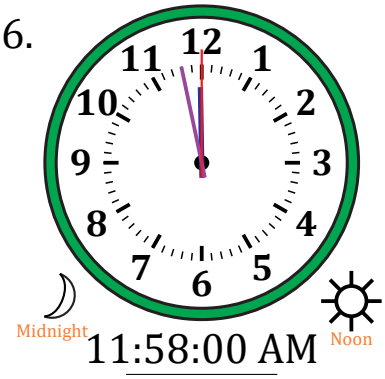

11:58:00 AM

7. 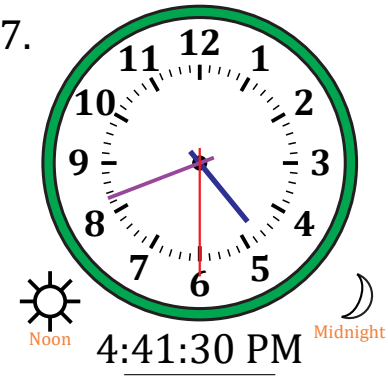

4:41:30 PM

8. 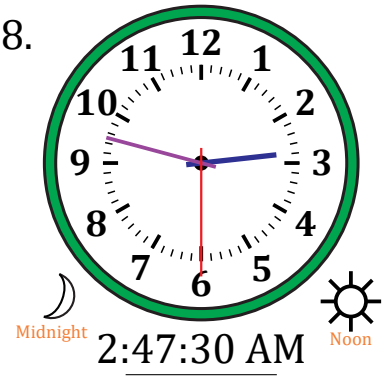

2:47:30 AM

9. 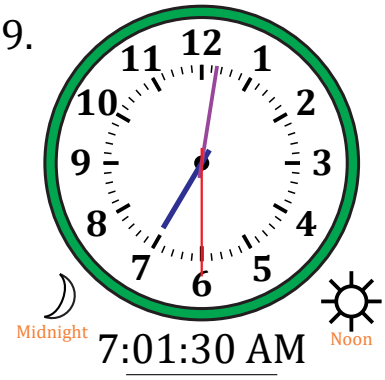

7:01:30 AM

10. 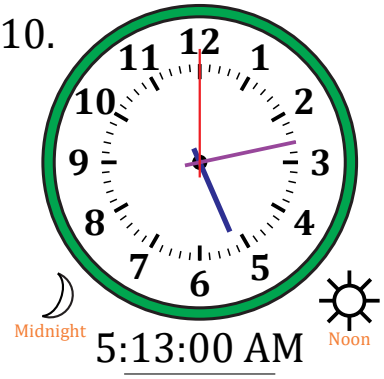

5:13:00 AM

11. 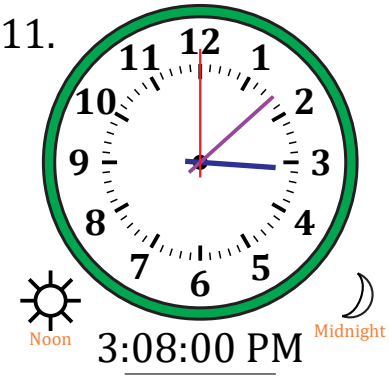

3:08:00 PM

12. 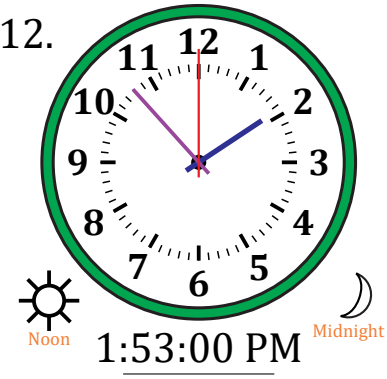

1:53:00 PM

Reading Time on Analog Clocks (J)

Name: _____ Date: _____

Read each time and write it in the space under the clock.

1.
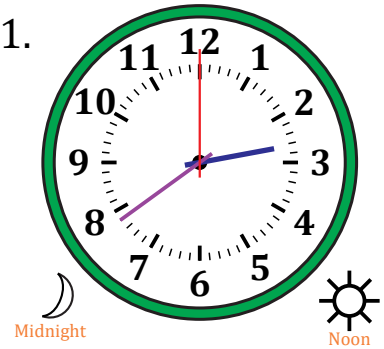

_____

2.
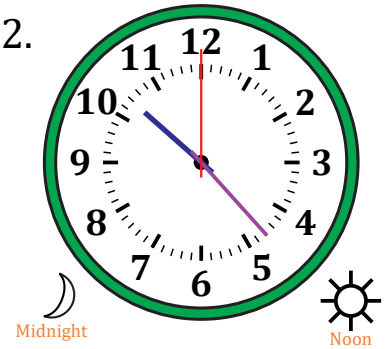

_____

3.
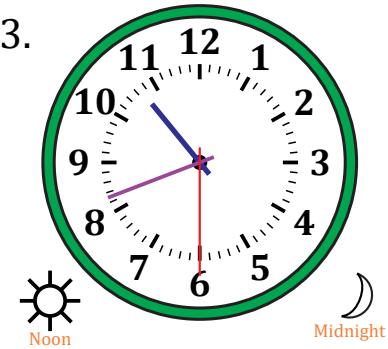

_____

4.
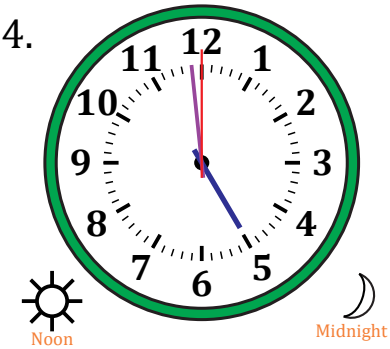

_____

5.
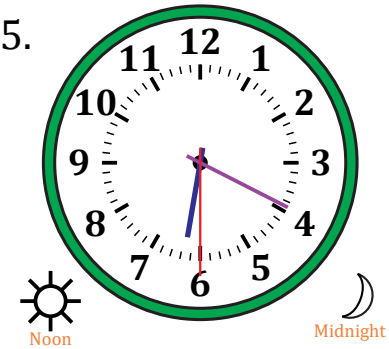

_____

6.
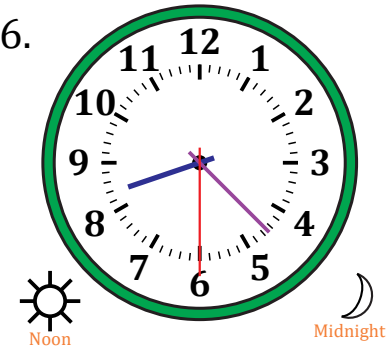

_____

7.
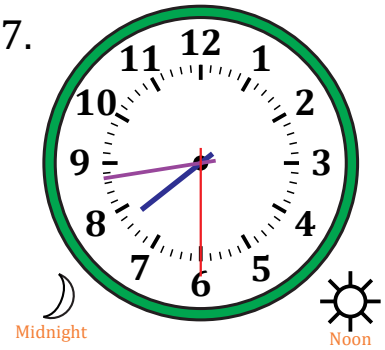

_____

8.
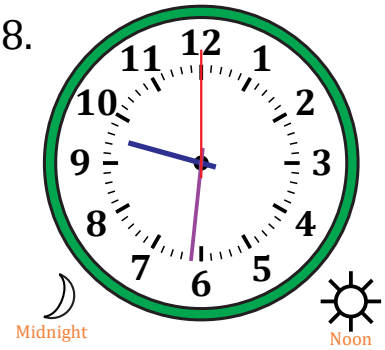

_____

9.
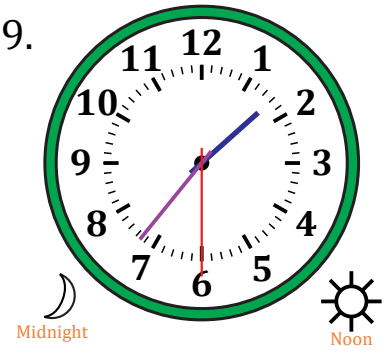

_____

10.
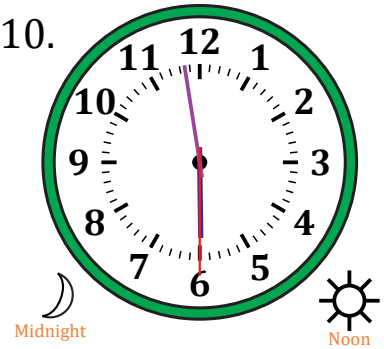

_____

11.
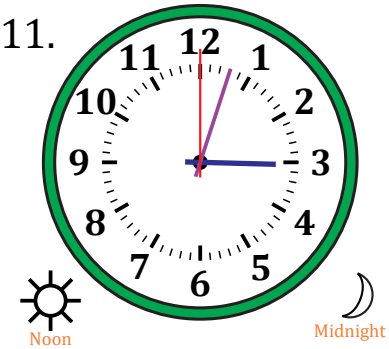

_____

12.
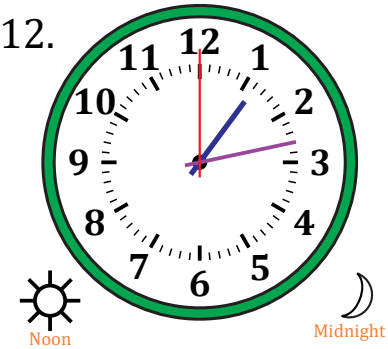

_____

Reading Time on Analog Clocks (J) Answers

Name: _____ Date: _____

Read each time and write it in the space under the clock.

1. 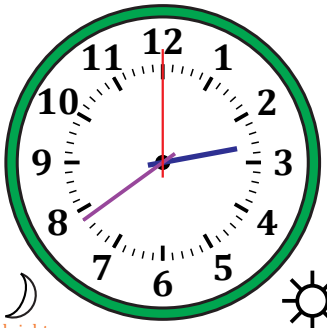

2:39:00 AM

2. 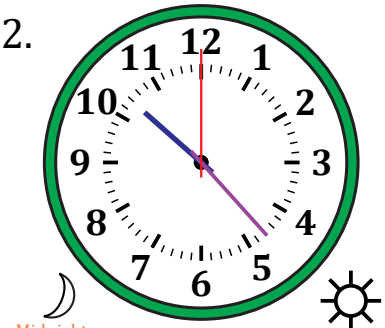

10:23:00 AM

3. 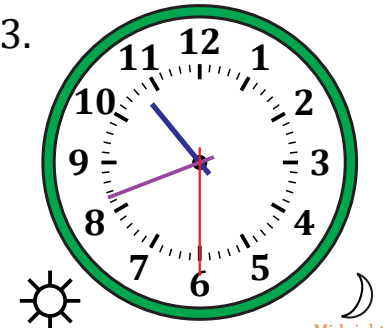

10:41:30 PM

4. 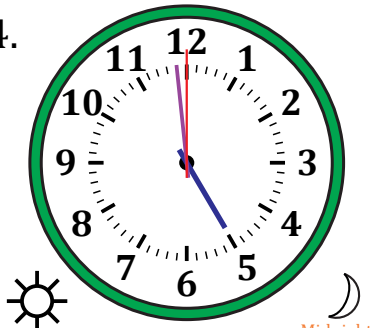

4:59:00 PM

5. 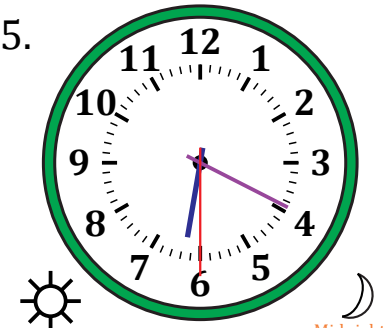

6:19:30 PM

6. 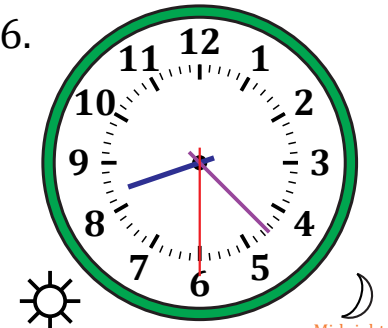

8:22:30 PM

7. 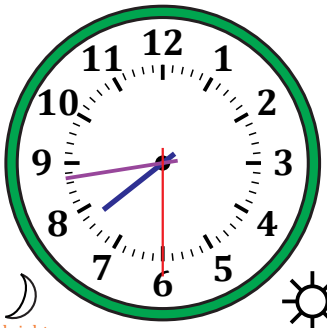

7:43:30 AM

8. 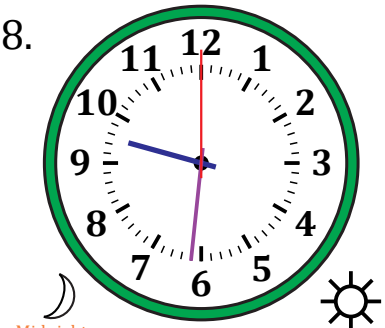

9:31:00 AM

9. 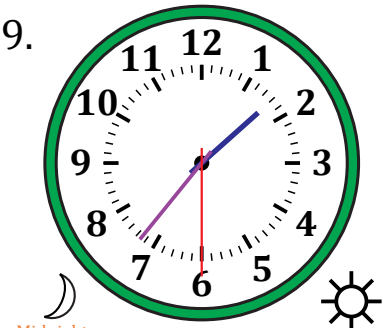

1:36:30 AM

10. 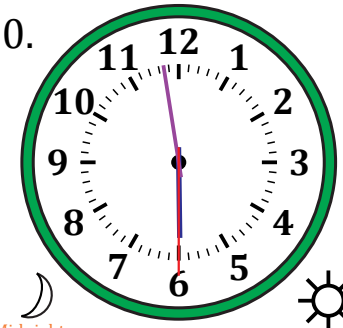

5:58:30 AM

11. 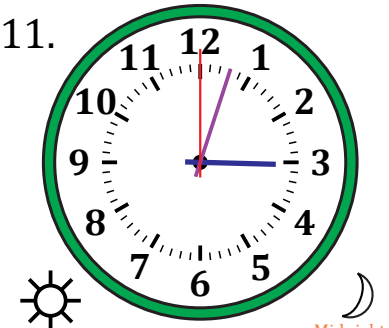

3:03:00 PM

12. 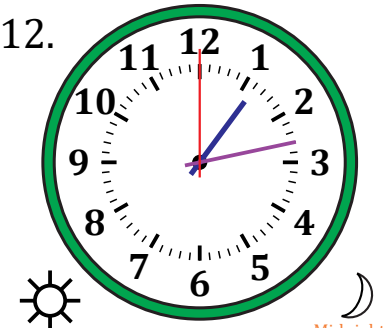

1:13:00 PM