Reading Time on Analog Clocks (J)

Name: _____ Date: _____

Read each time and write it in the space under the clock.

1.
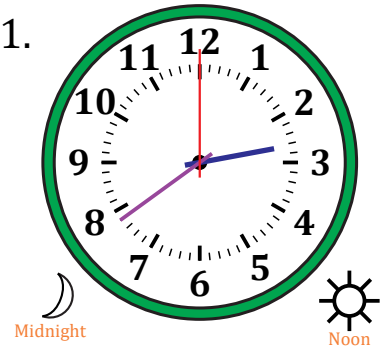

_____

2.
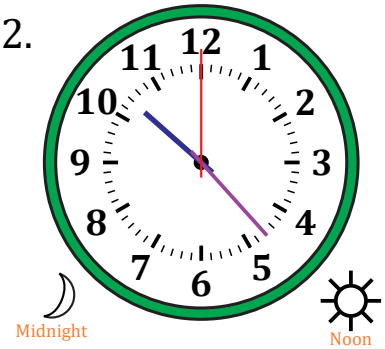

_____

3.
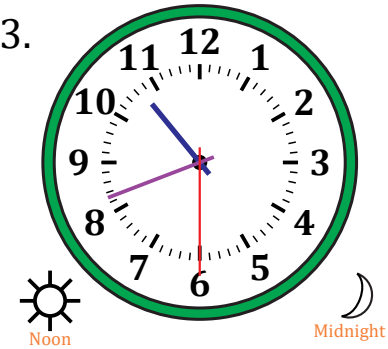

_____

4.
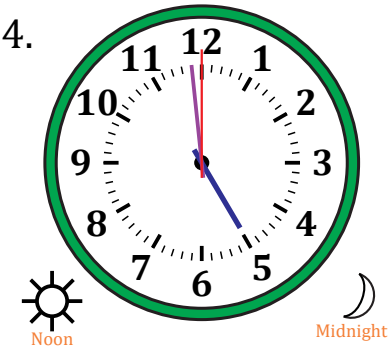

_____

5.
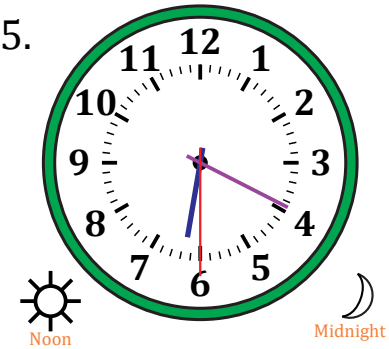

_____

6.
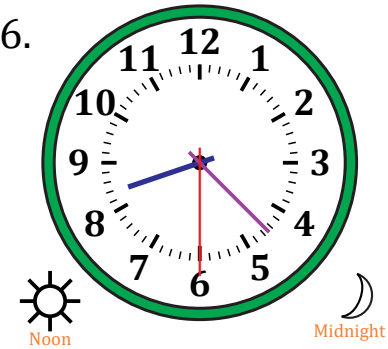

_____

7.
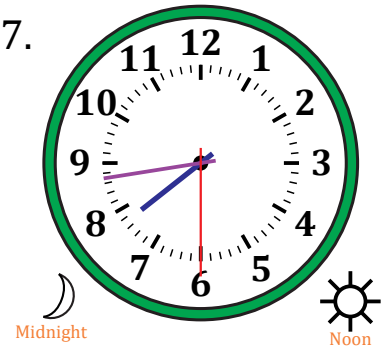

_____

8.
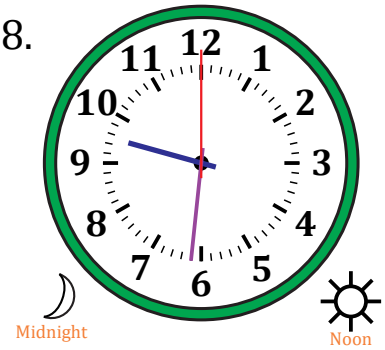

_____

9.
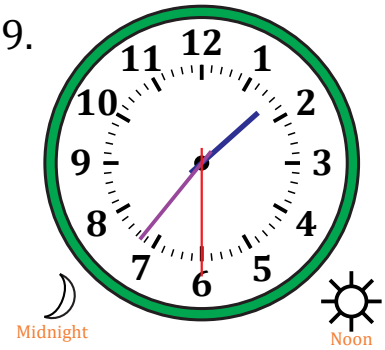

_____

10.
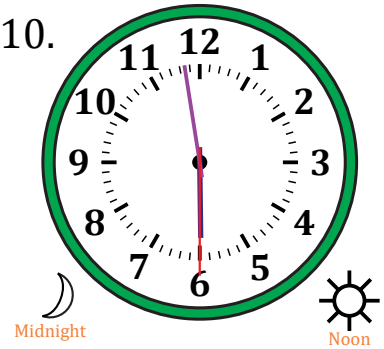

_____

11.
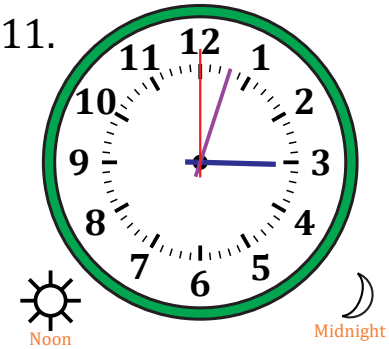

_____

12.
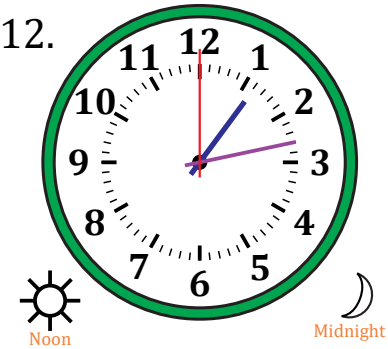

_____

Reading Time on Analog Clocks (J) Answers

Name: _____ Date: _____

Read each time and write it in the space under the clock.

1. 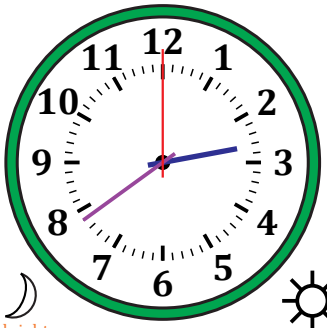

2:39:00 AM

2. 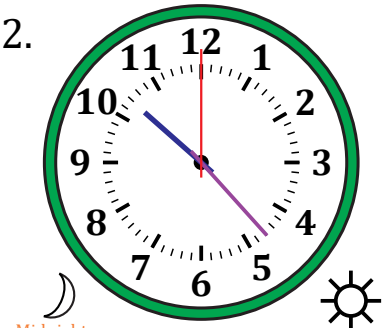

10:23:00 AM

3. 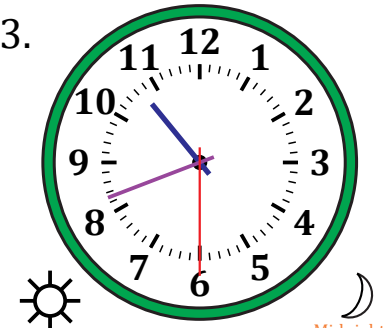

10:41:30 PM

4. 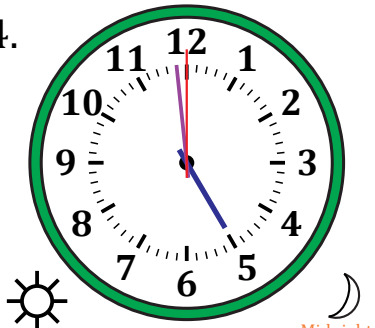

4:59:00 PM

5. 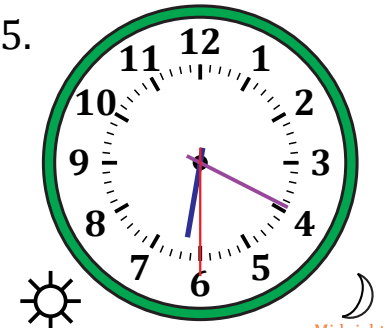

6:19:30 PM

6. 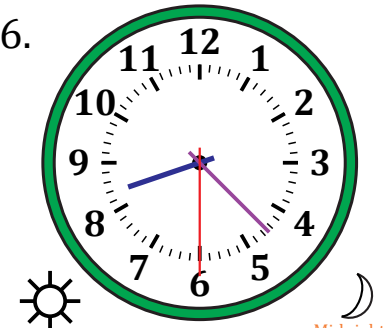

8:22:30 PM

7. 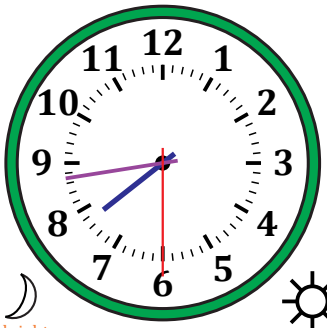

7:43:30 AM

8. 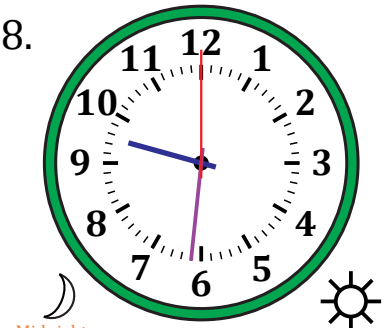

9:31:00 AM

9. 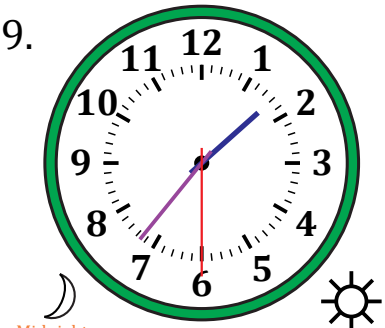

1:36:30 AM

10. 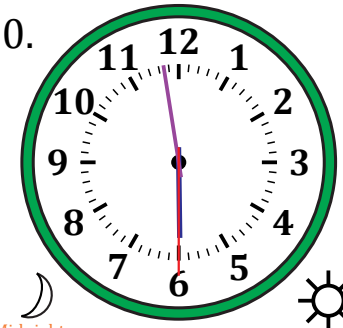

5:58:30 AM

11. 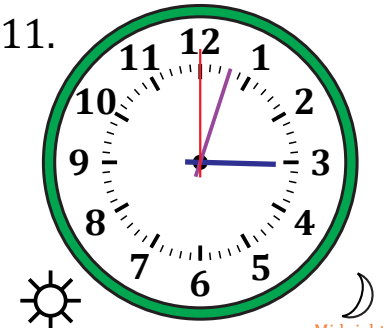

3:03:00 PM

12. 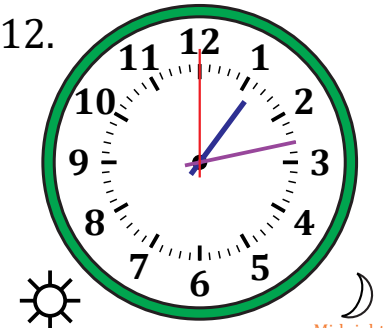

1:13:00 PM