Reading Time on Analog Clocks (C)

Name: _____ Date: _____

Read each time and write it in the space under the clock.

1.

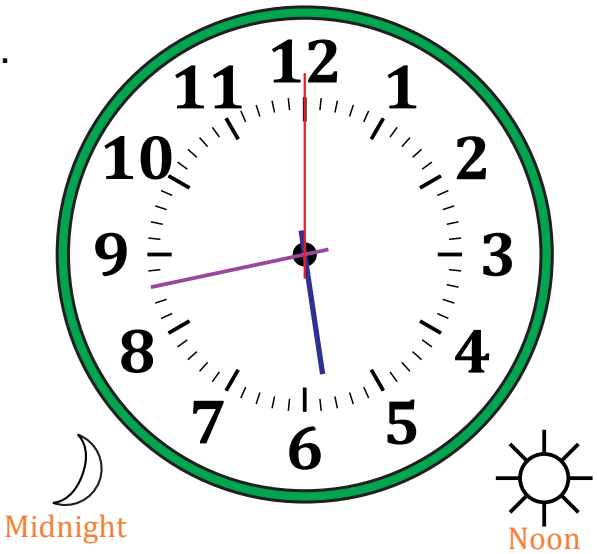

_____

2.

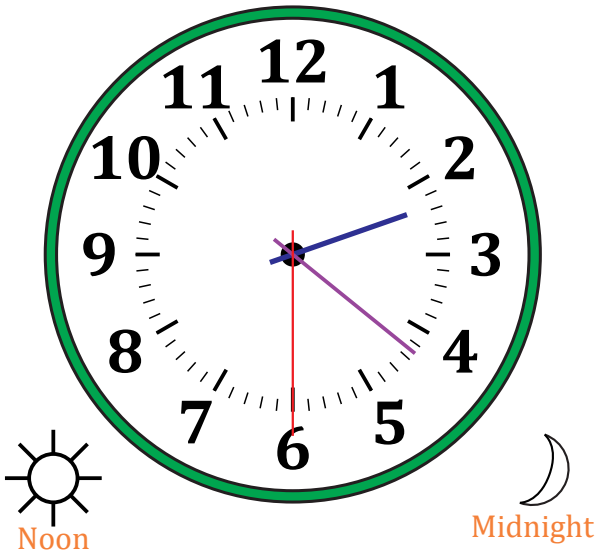

_____

3.

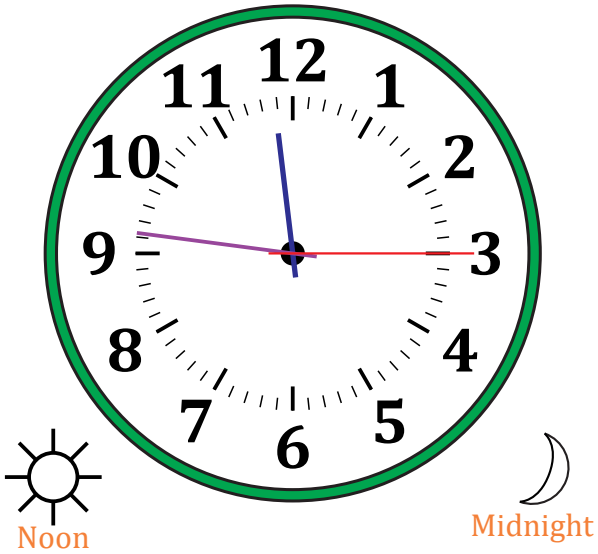

_____

4.

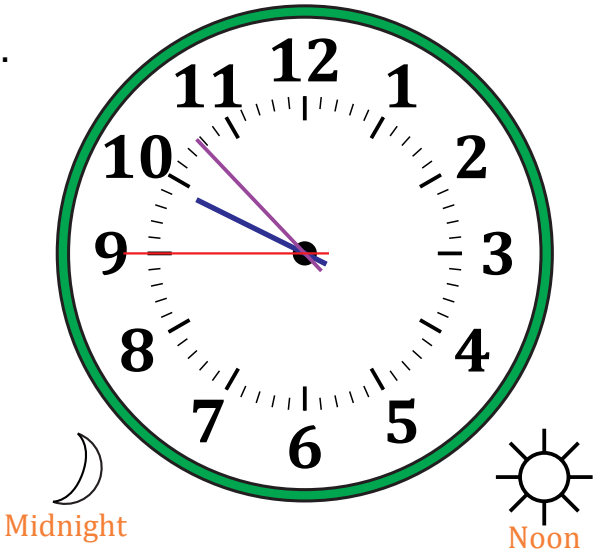

_____

Reading Time on Analog Clocks (C) Answers

Name: _____ Date: _____

Read each time and write it in the space under the clock.

1.

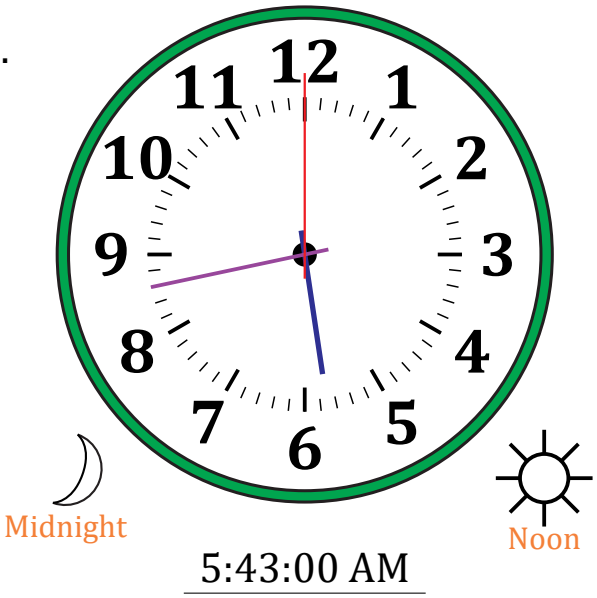

5:43:00 AM

2.

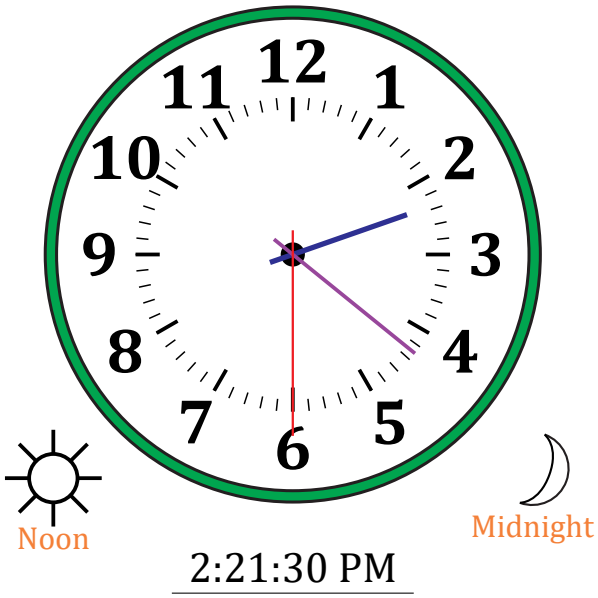

2:21:30 PM

3.

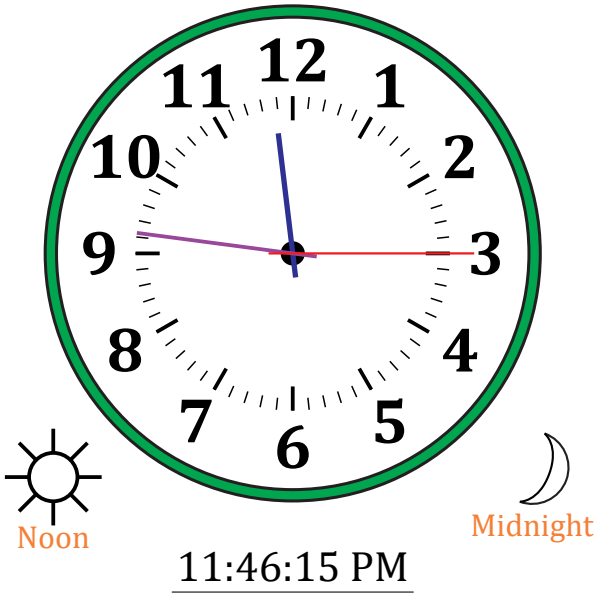

11:46:15 PM

4.

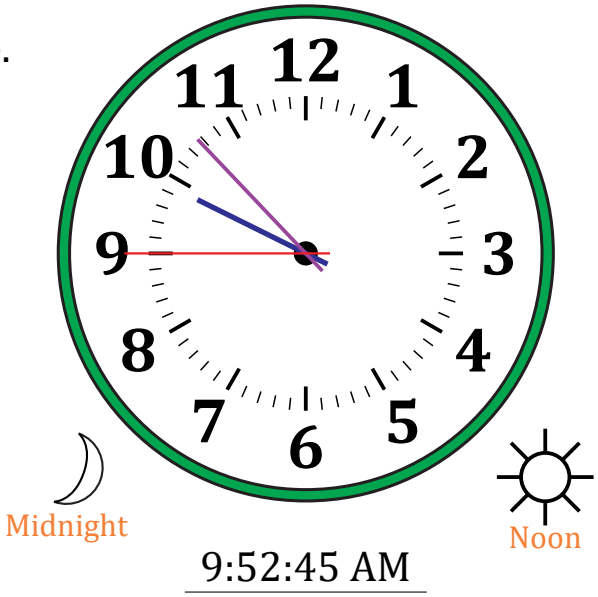

9:52:45 AM