Reading Time on Analog Clocks (J)

Name: _____ Date: _____

Read each time and write it in the space under the clock.

1.
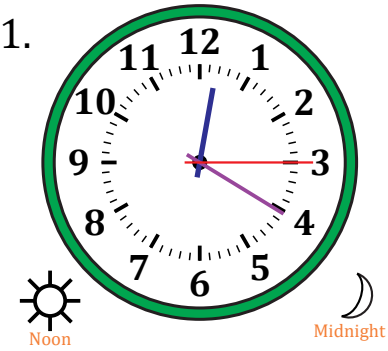

_____

2.
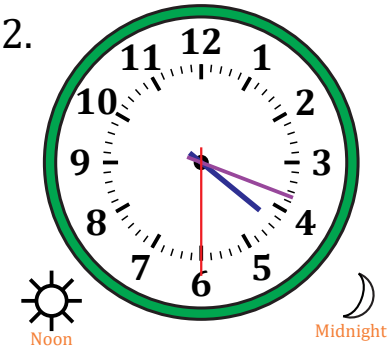

_____

3.
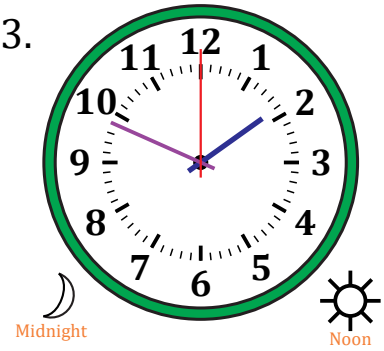

_____

4.
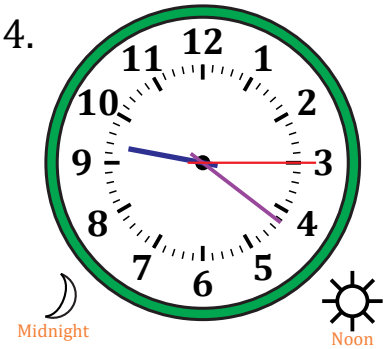

_____

5.
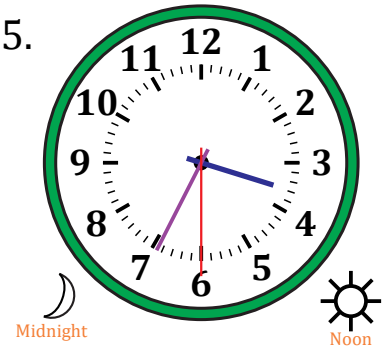

_____

6.
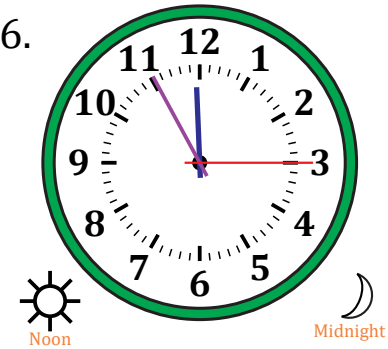

_____

7.
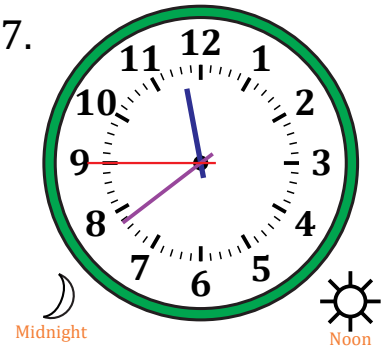

_____

8.
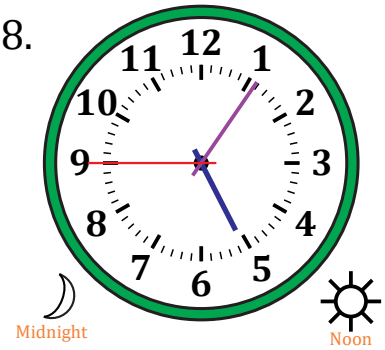

_____

9.
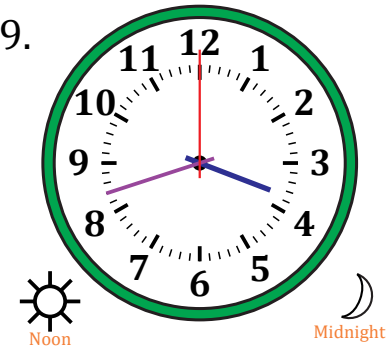

_____

10.
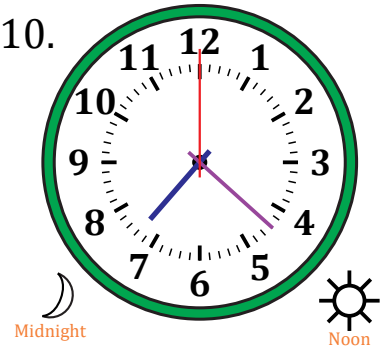

_____

11.
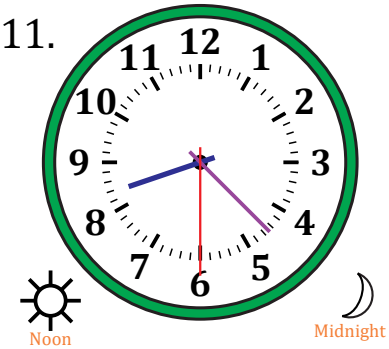

_____

12.
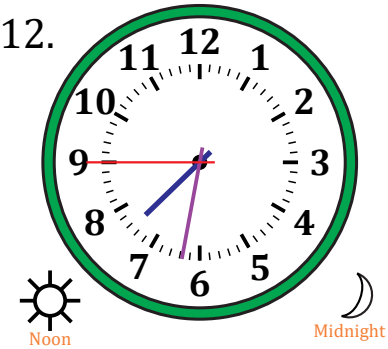

_____

Reading Time on Analog Clocks (J) Answers

Name: _____ Date: _____

Read each time and write it in the space under the clock.

1.
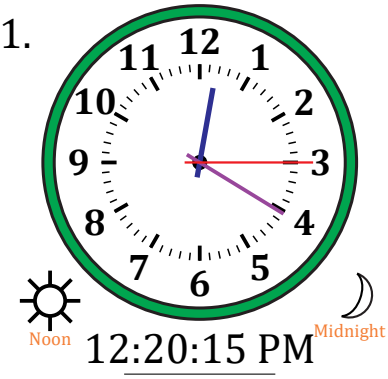

12:20:15 PM

2.
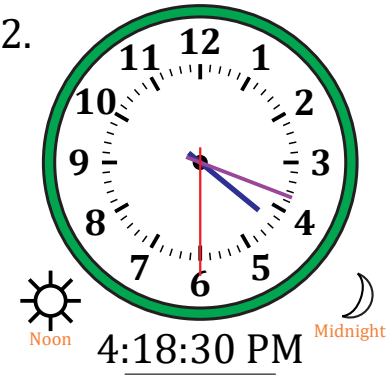

4:18:30 PM

3.
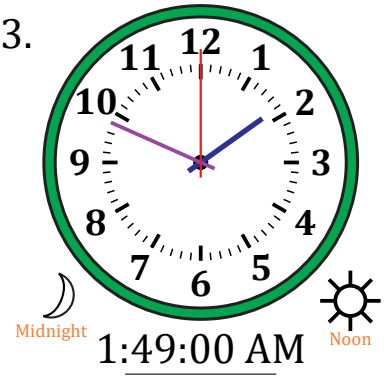

1:49:00 AM

4.
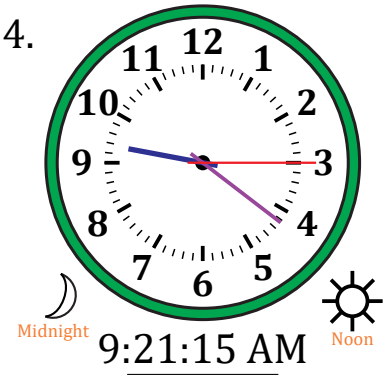

9:21:15 AM

5.
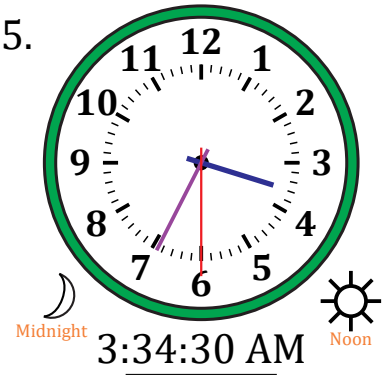

3:34:30 AM

6.
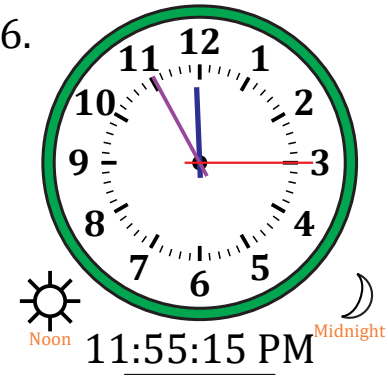

11:55:15 PM

7.
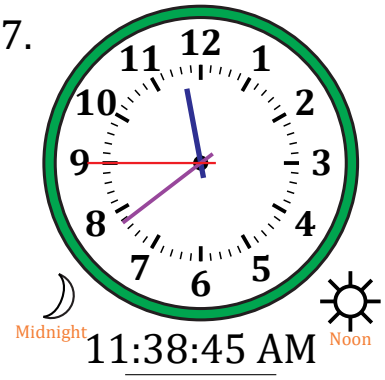

11:38:45 AM

8.
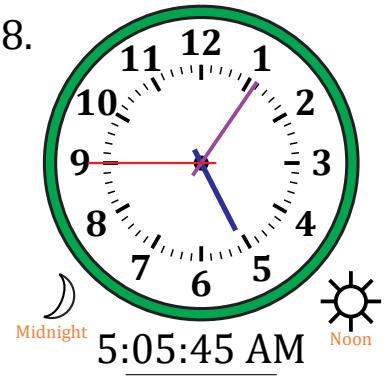

5:05:45 AM

9.
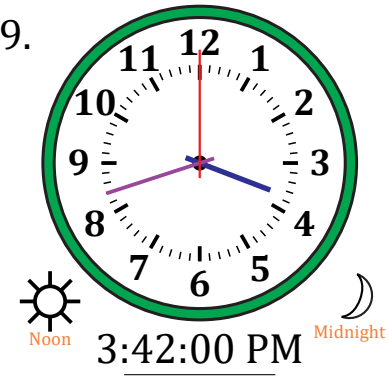

3:42:00 PM

10.
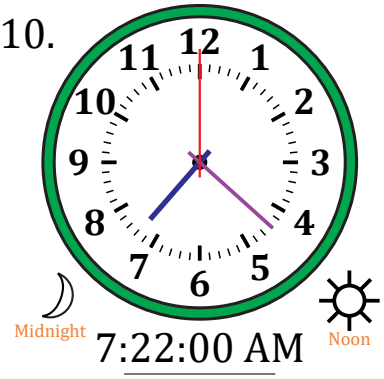

7:22:00 AM

11.
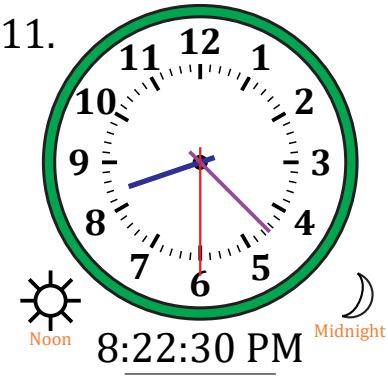

8:22:30 PM

12.
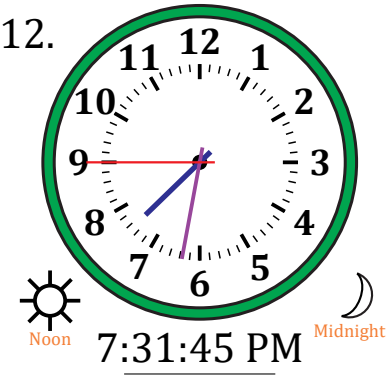

7:31:45 PM