Reading Time on Analog Clocks (F)

Name: _____ Date: _____

Read each time and write it in the space under the clock.

1.
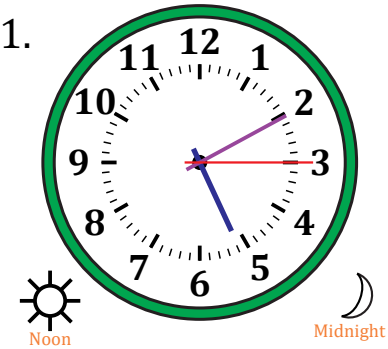

_____

2.
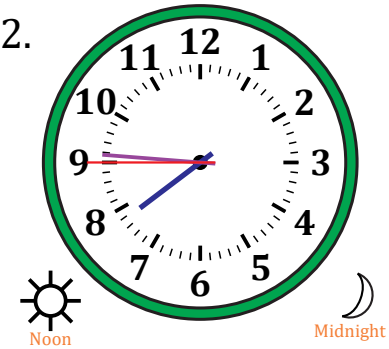

_____

3.
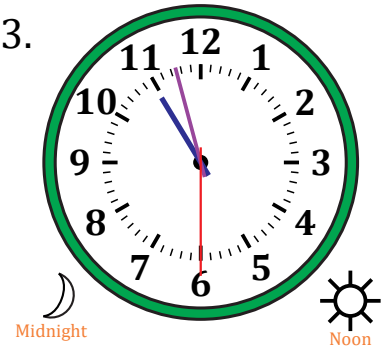

_____

4.
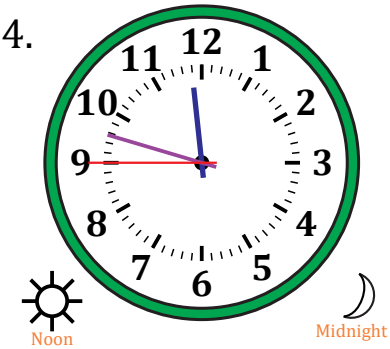

_____

5.
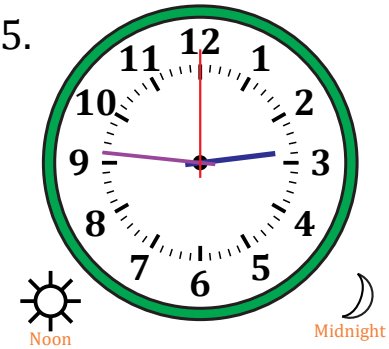

_____

6.
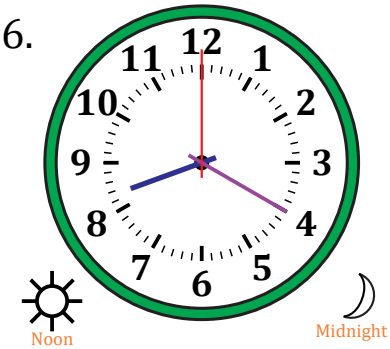

_____

7.
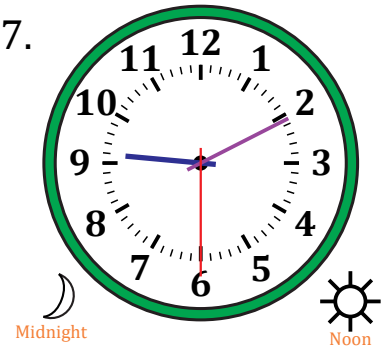

_____

8.
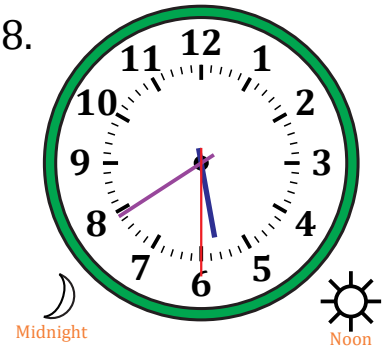

_____

9.
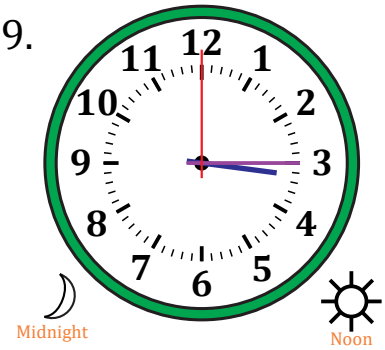

_____

10.
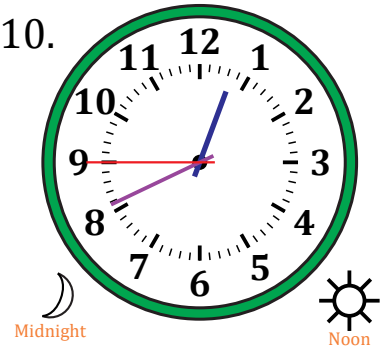

_____

11.
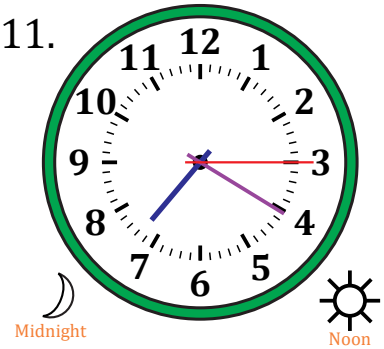

_____

12.
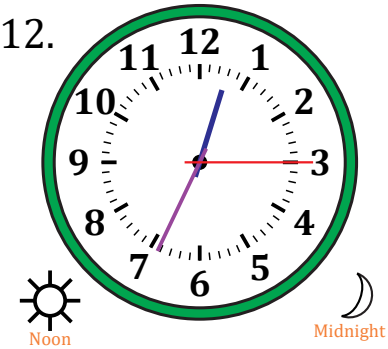

_____

Reading Time on Analog Clocks (F) Answers

Name: _____ Date: _____

Read each time and write it in the space under the clock.

1. 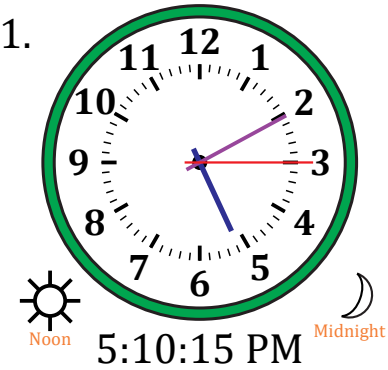

5:10:15 PM

2. 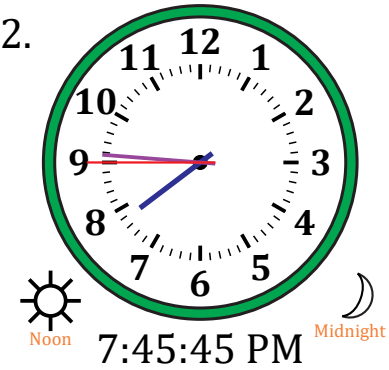

7:45:45 PM

3. 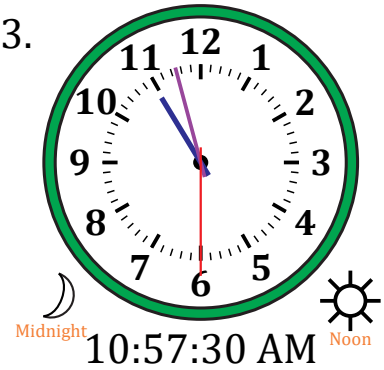

10:57:30 AM

4. 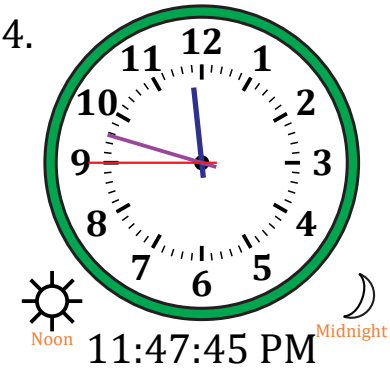

11:47:45 PM

5. 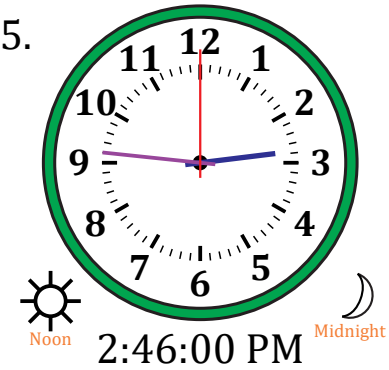

2:46:00 PM

6. 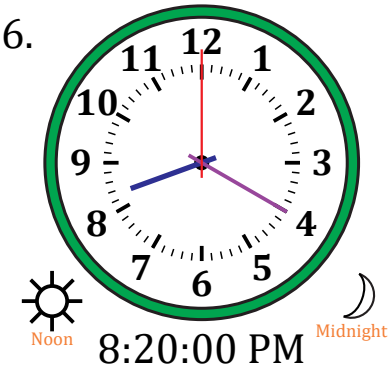

8:20:00 PM

7. 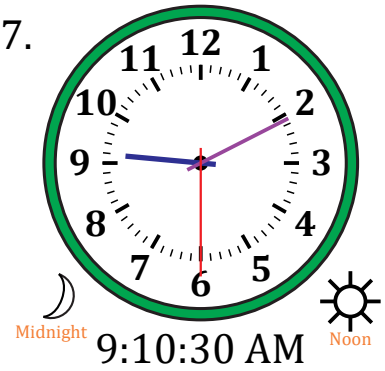

9:10:30 AM

8. 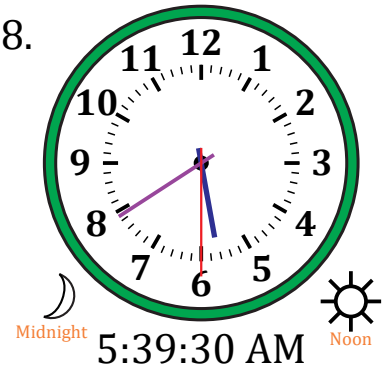

5:39:30 AM

9. 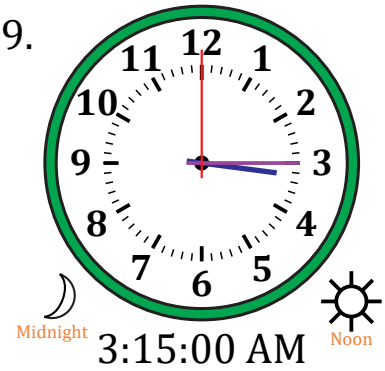

3:15:00 AM

10. 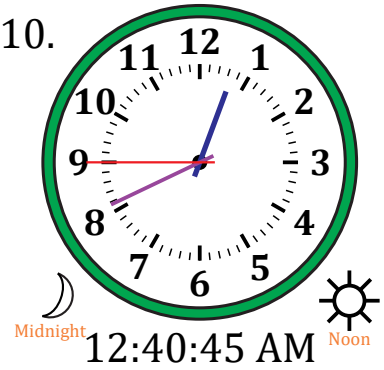

12:40:45 AM

11. 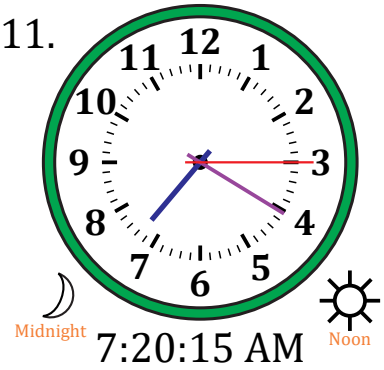

7:20:15 AM

12. 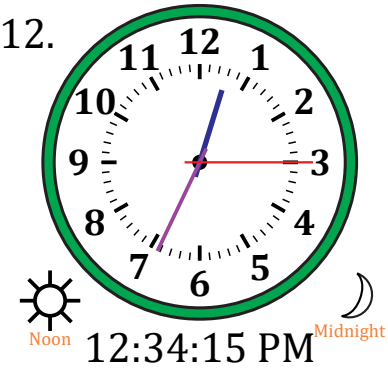

12:34:15 PM