Reading Time on Analog Clocks (B)

Name: _____ Date: _____

Read each time and write it in the space under the clock.

1.
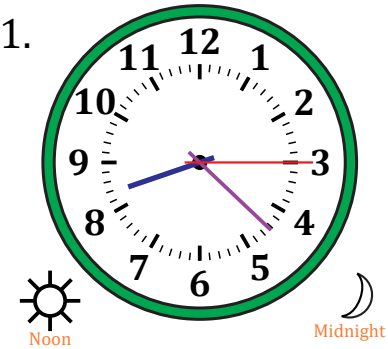

_____

2.
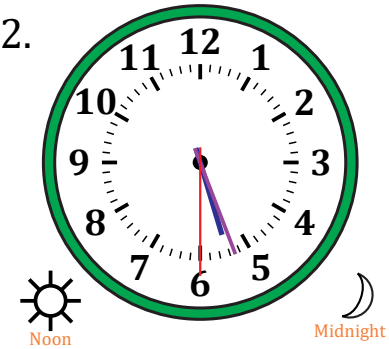

_____

3.
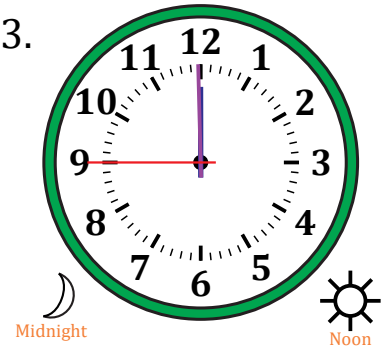

_____

4.
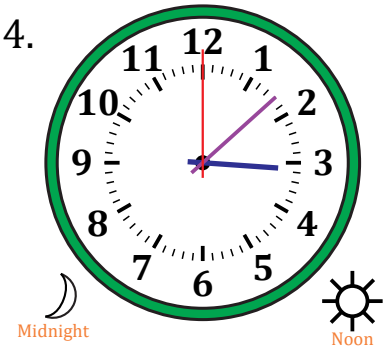

_____

5.
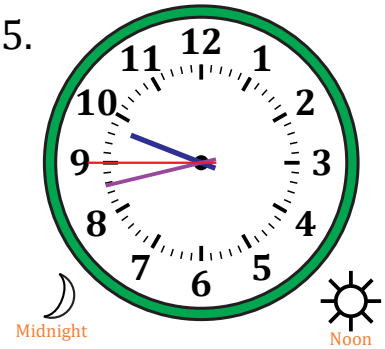

_____

6.
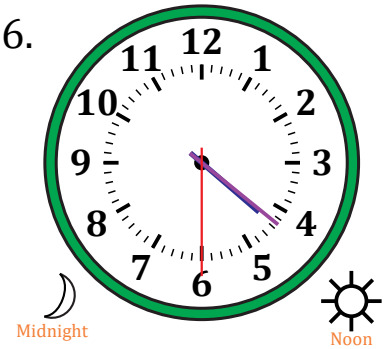

_____

7.
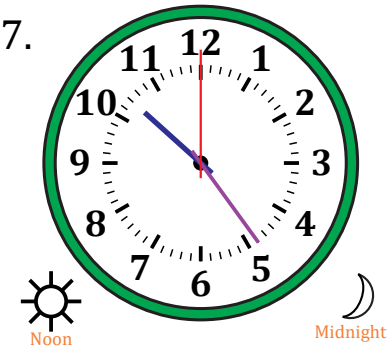

_____

8.
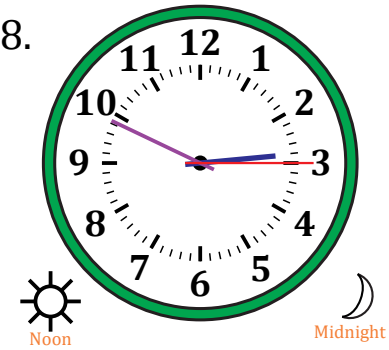

_____

9.
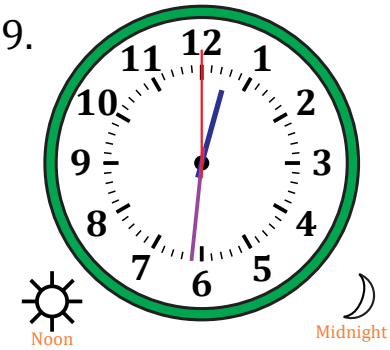

_____

10.
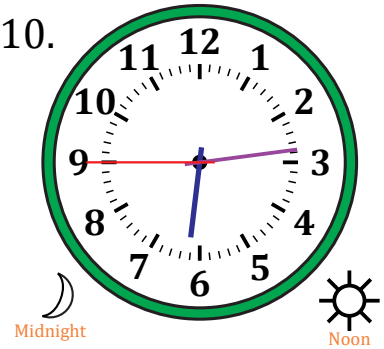

_____

11.
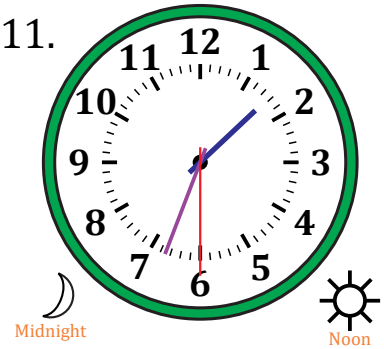

_____

12.
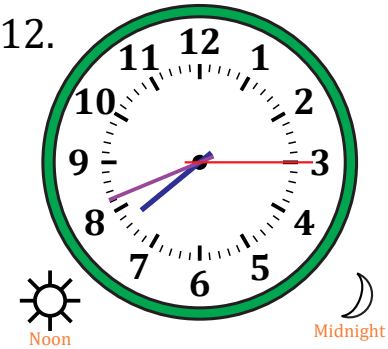

_____

Reading Time on Analog Clocks (B) Answers

Name: _____ Date: _____

Read each time and write it in the space under the clock.

1. 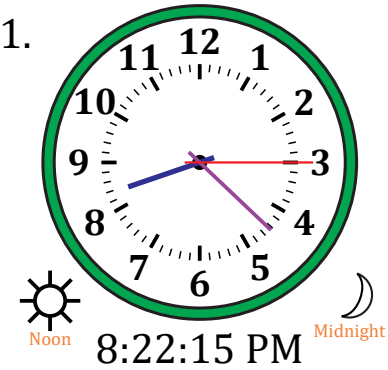

8:22:15 PM

2. 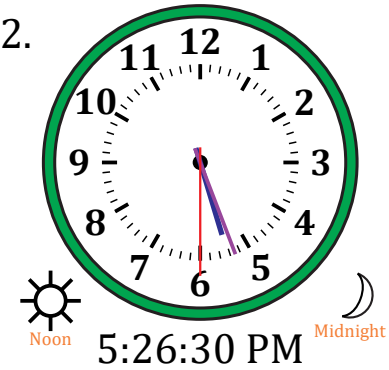

5:26:30 PM

3. 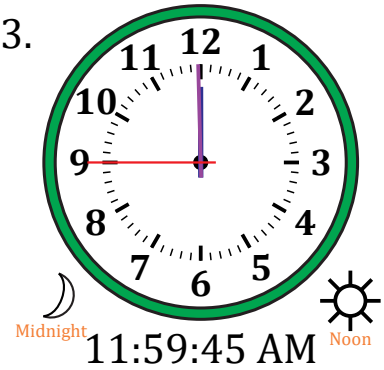

11:59:45 AM

4. 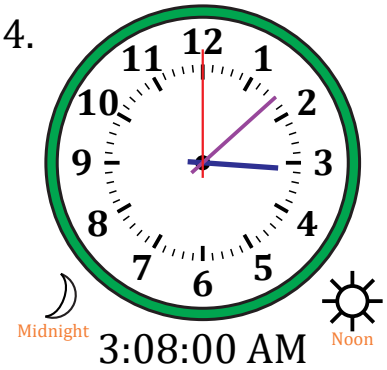

3:08:00 AM

5. 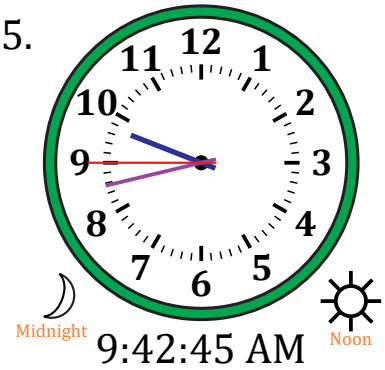

9:42:45 AM

6. 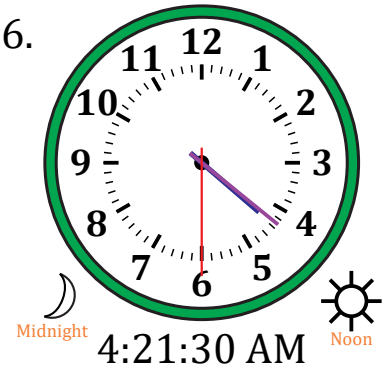

4:21:30 AM

7. 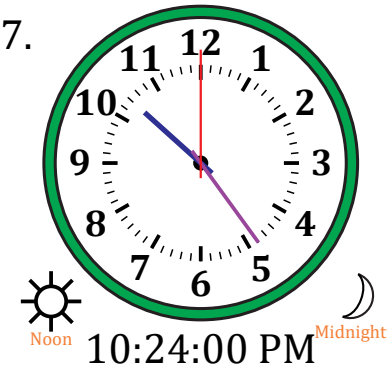

10:24:00 PM

8. 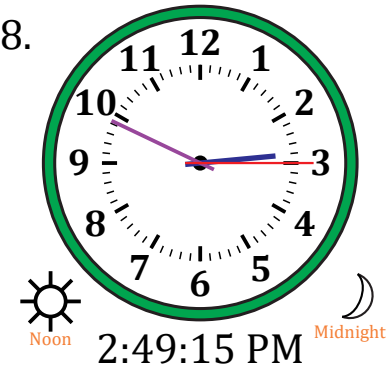

2:49:15 PM

9. 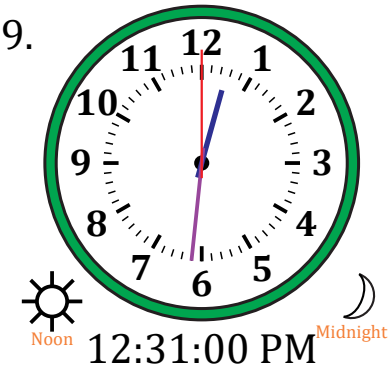

12:31:00 PM

10. 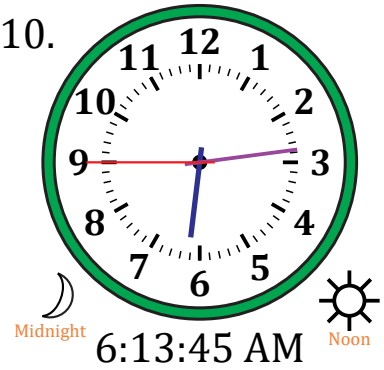

6:13:45 AM

11. 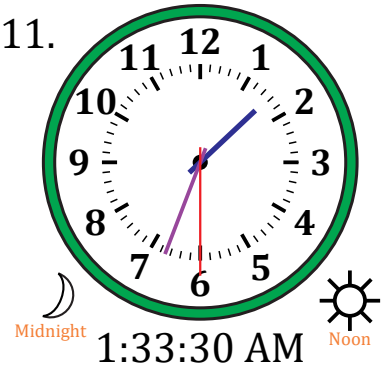

1:33:30 AM

12. 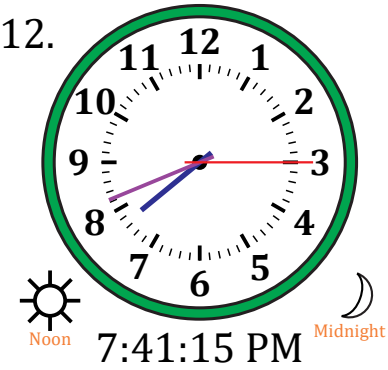

7:41:15 PM