Reading Time on Analog Clocks (J)

Name: _____ Date: _____

Read each time and write it in the space under the clock.

1.
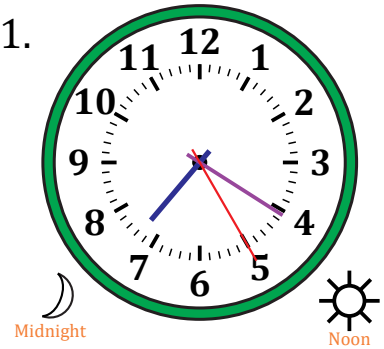

_____

2.
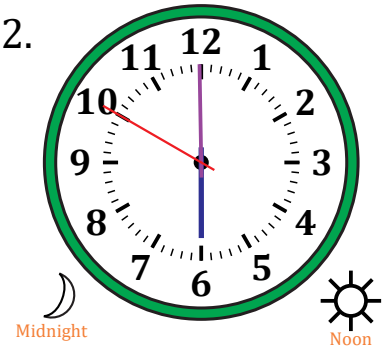

_____

3.
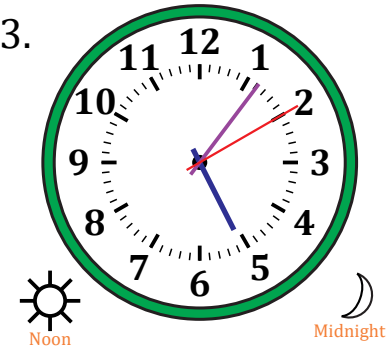

_____

4.
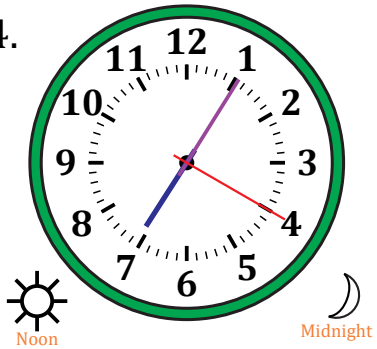

_____

5.
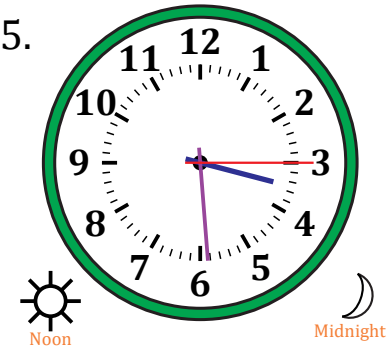

_____

6.
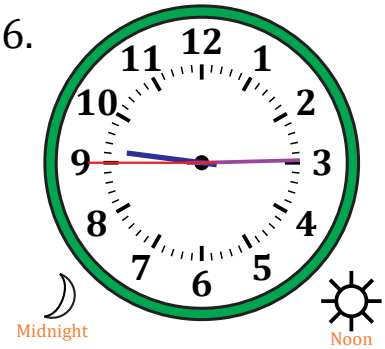

_____

7.
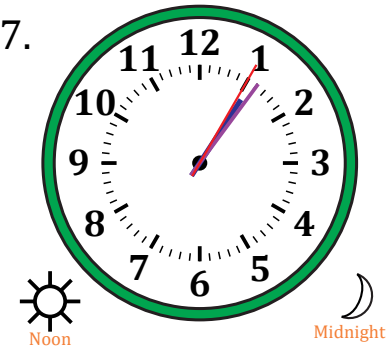

_____

8.
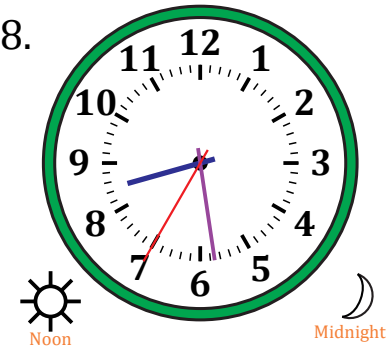

_____

9.
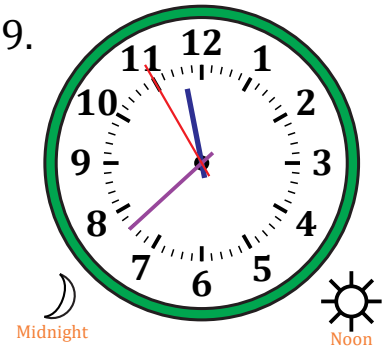

_____

10.
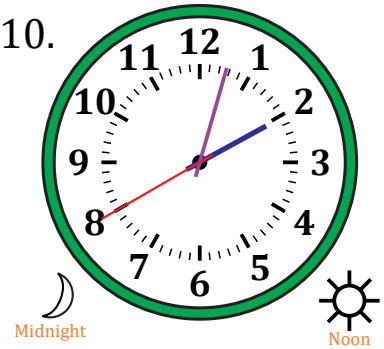

_____

11.
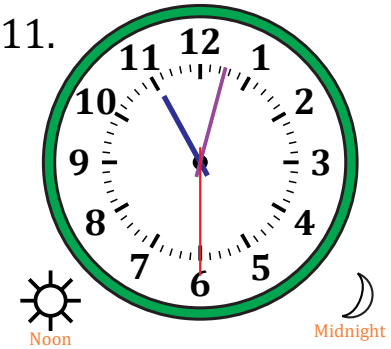

_____

12.
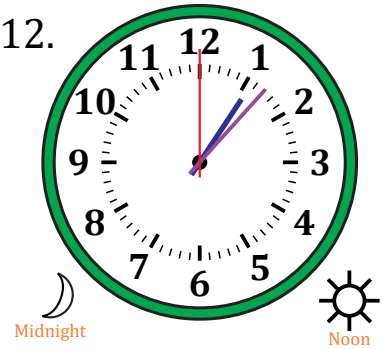

_____

Reading Time on Analog Clocks (J) Answers

Name: _____ Date: _____

Read each time and write it in the space under the clock.

1. 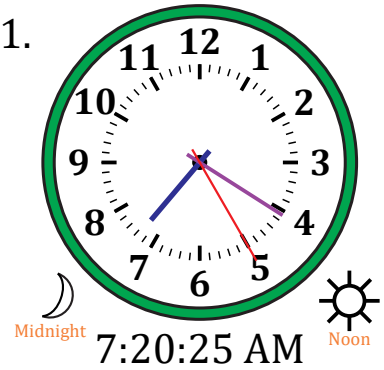

7:20:25 AM

2. 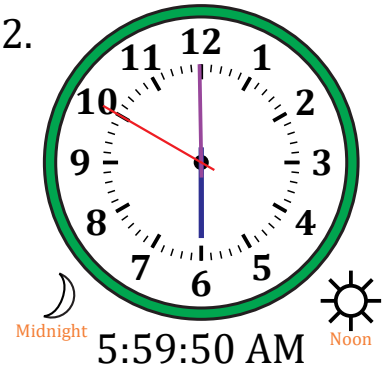

5:59:50 AM

3. 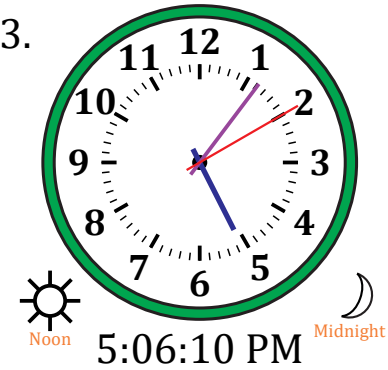

5:06:10 PM

4. 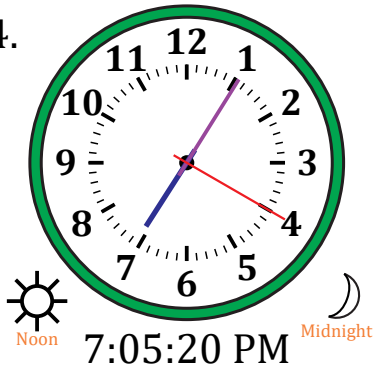

7:05:20 PM

5. 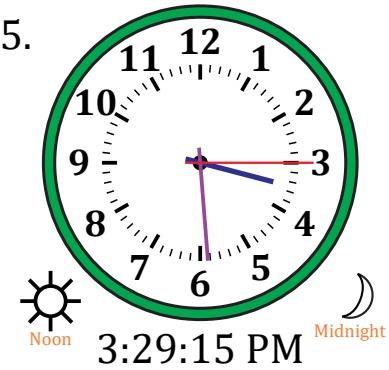

3:29:15 PM

6. 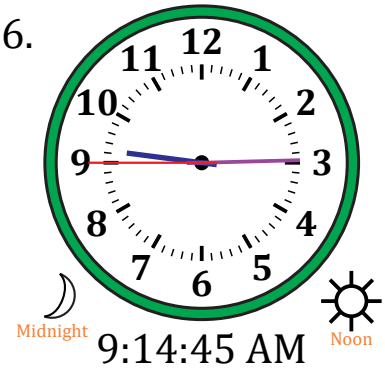

9:14:45 AM

7. 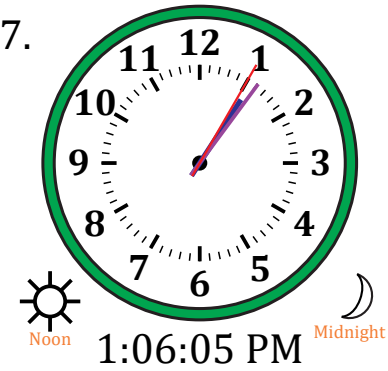

1:06:05 PM

8. 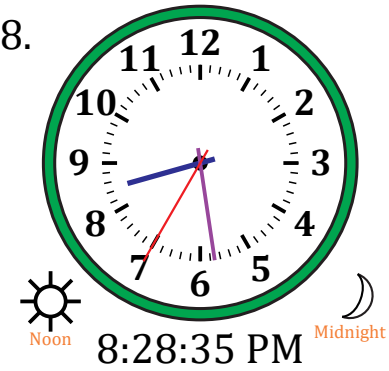

8:28:35 PM

9. 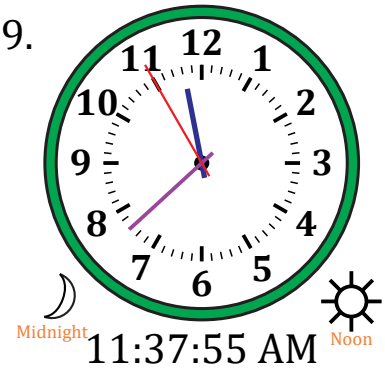

11:37:55 AM

10. 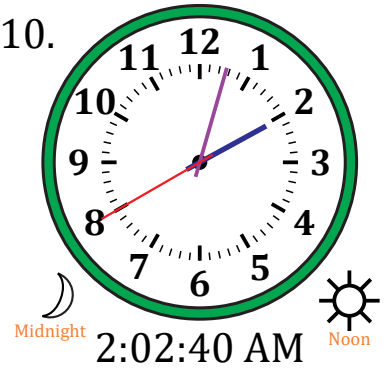

2:02:40 AM

11. 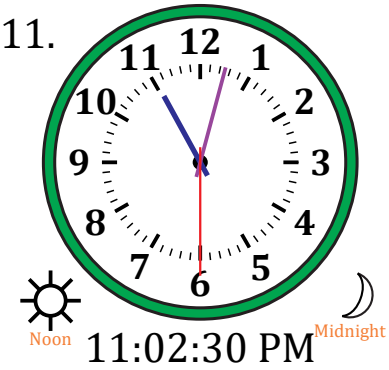

11:02:30 PM

12. 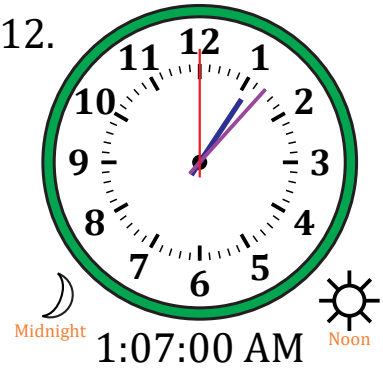

1:07:00 AM