Reading Time on Analog Clocks (F)

Name: _____ Date: _____

Read each time and write it in the space under the clock.

1.
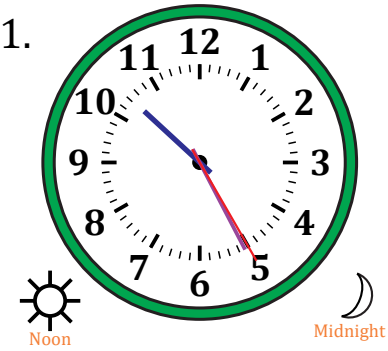

_____

2.
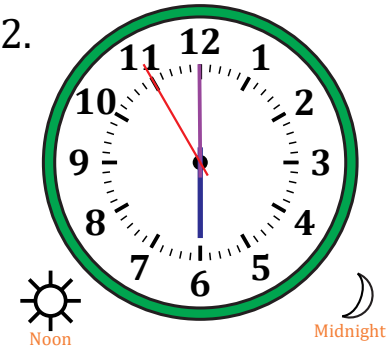

_____

3.
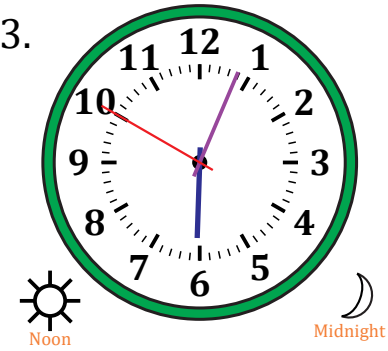

_____

4.
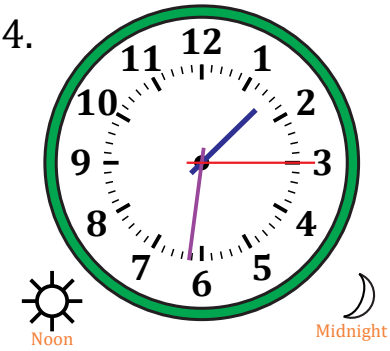

_____

5.
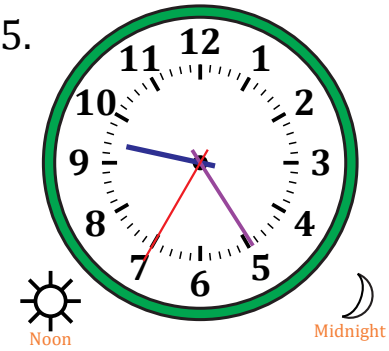

_____

6.
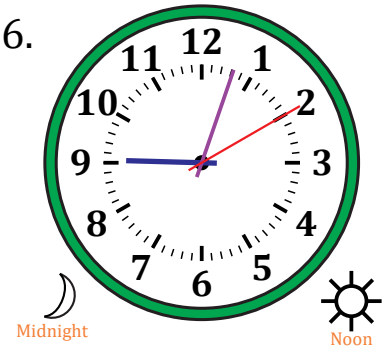

_____

7.
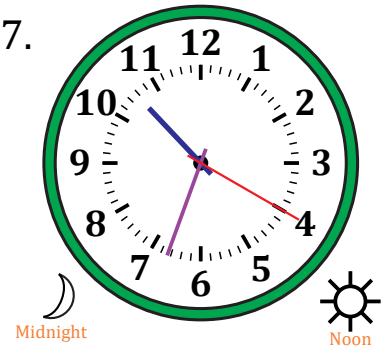

_____

8.
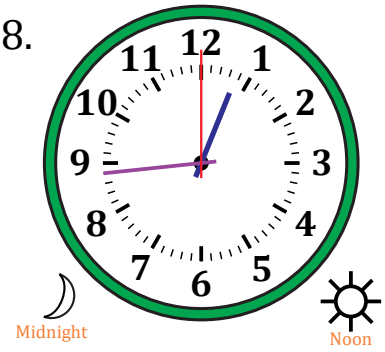

_____

9.
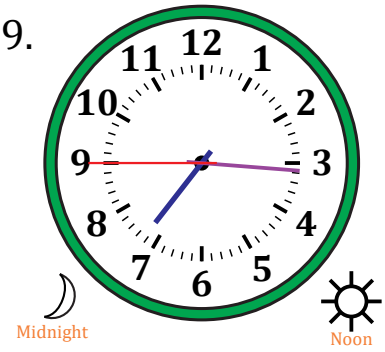

_____

10.
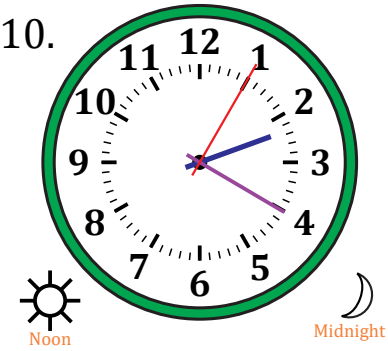

_____

11.
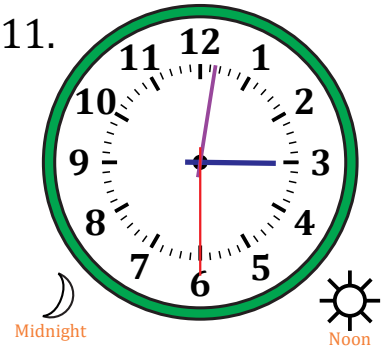

_____

12.
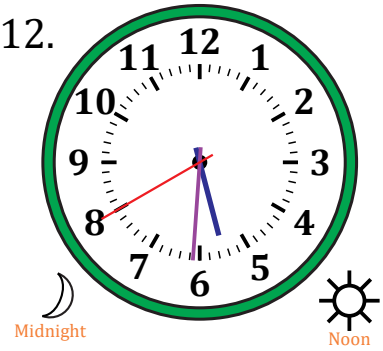

_____

Reading Time on Analog Clocks (F) Answers

Name: _____ Date: _____

Read each time and write it in the space under the clock.

1. 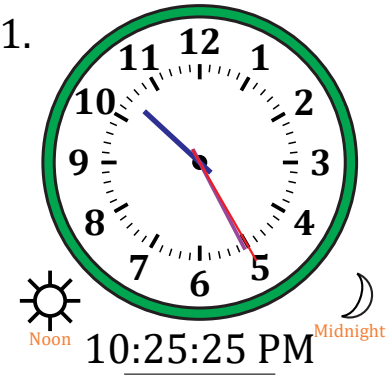

10:25:25 PM

2. 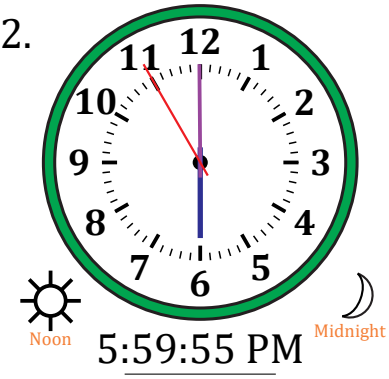

5:59:55 PM

3. 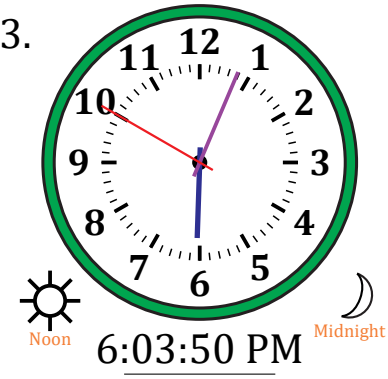

6:03:50 PM

4. 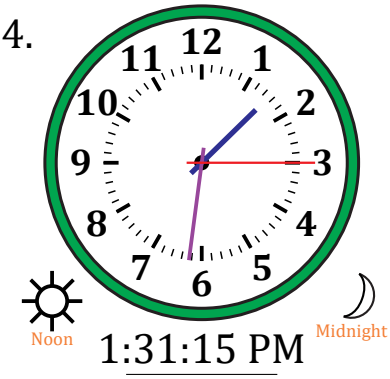

1:31:15 PM

5. 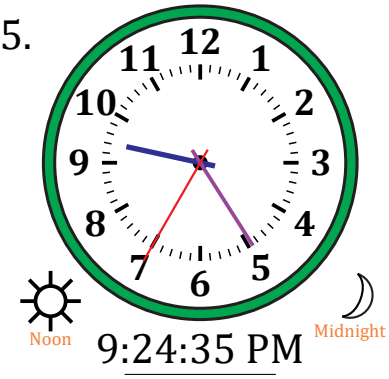

9:24:35 PM

6. 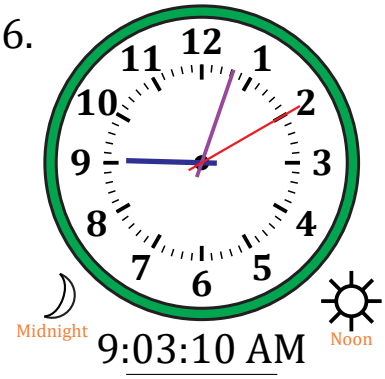

9:03:10 AM

7. 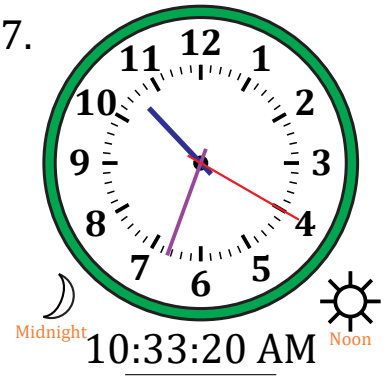

10:33:20 AM

8. 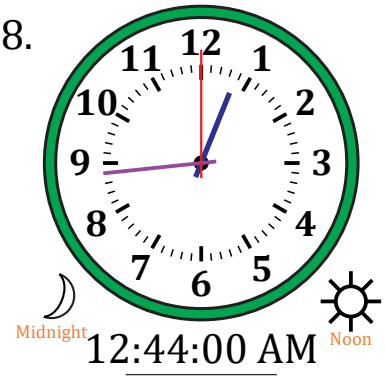

12:44:00 AM

9. 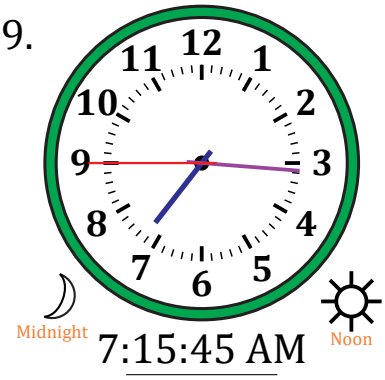

7:15:45 AM

10. 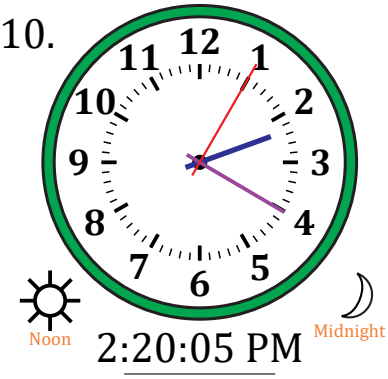

2:20:05 PM

11. 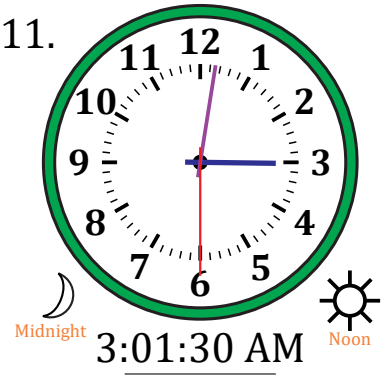

3:01:30 AM

12. 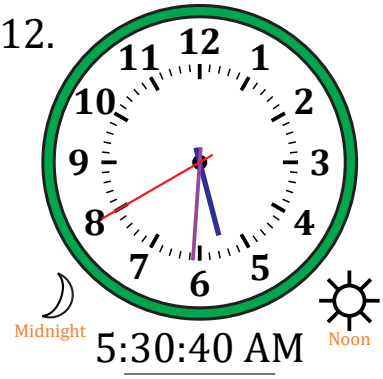

5:30:40 AM