# Reading Time on Analog Clocks (A)

Name: _____ Date: _____

Read each time and write it in the space under the clock.

1. 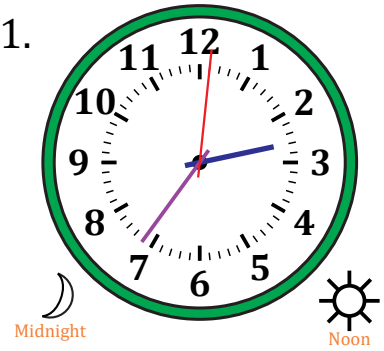

_____

2. 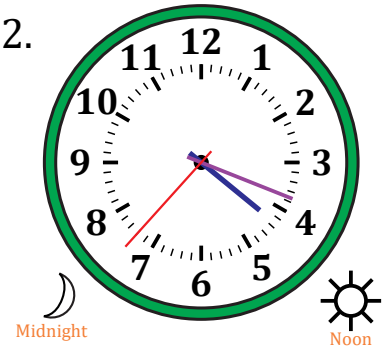

_____

3. 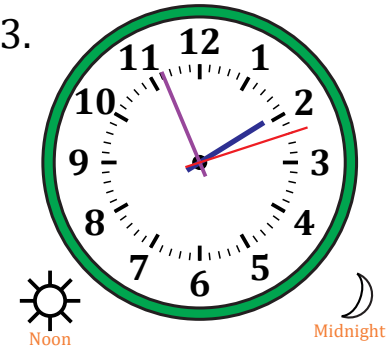

_____

4. 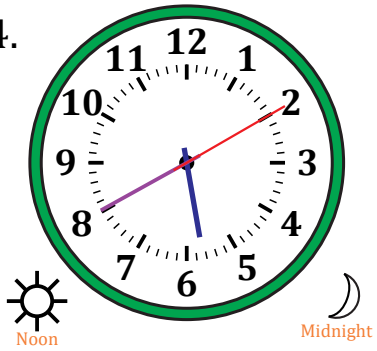

_____

5. 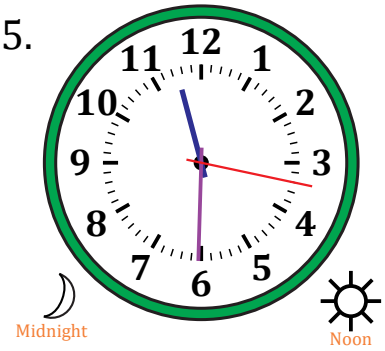

_____

6. 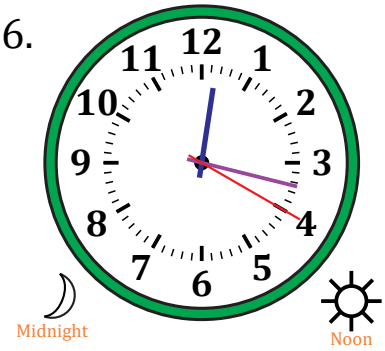

_____

7. 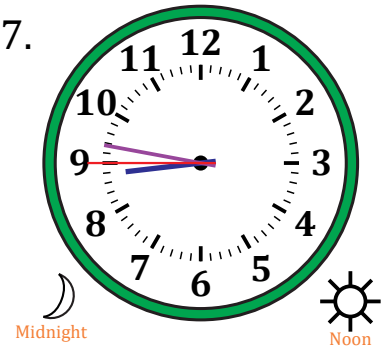

_____

8. 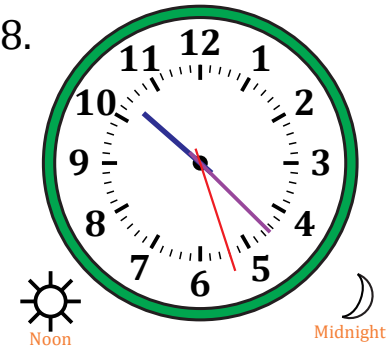

_____

9. 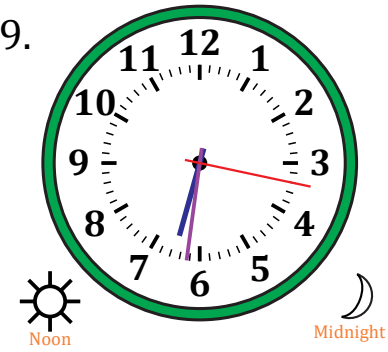

_____

10. 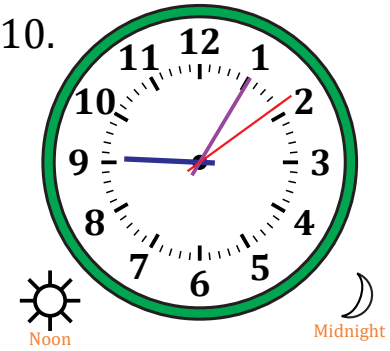

_____

11. 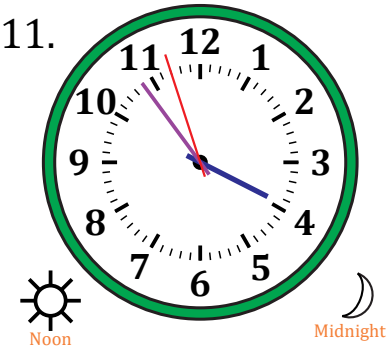

_____

12. 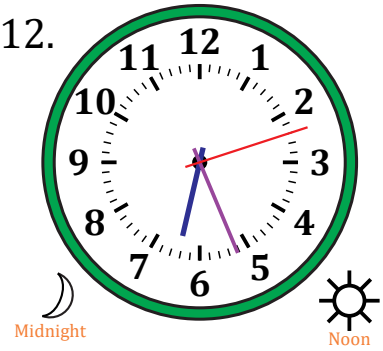

_____

# Reading Time on Analog Clocks (A) Answers

Name: _____ Date: _____

Read each time and write it in the space under the clock.

1. 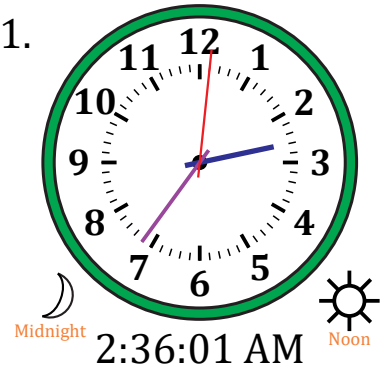

2:36:01 AM

2. 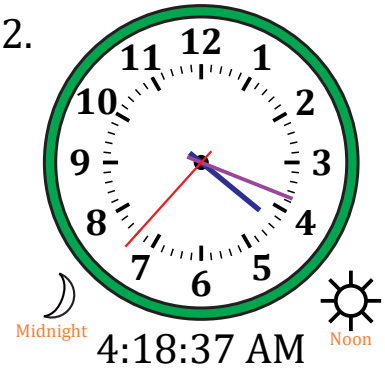

4:18:37 AM

3. 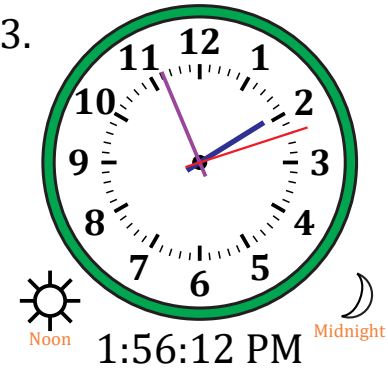

1:56:12 PM

4. 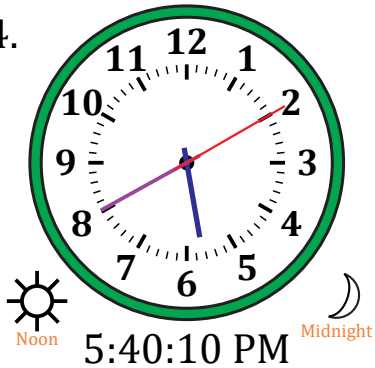

5:40:10 PM

5. 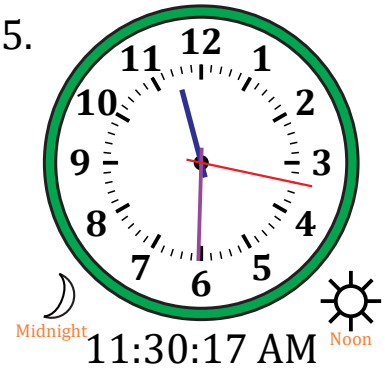

11:30:17 AM

6. 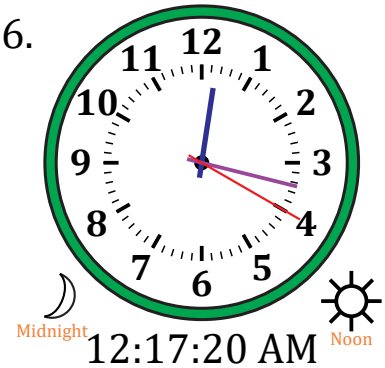

12:17:20 AM

7. 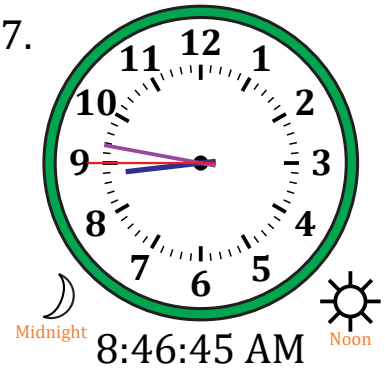

8:46:45 AM

8. 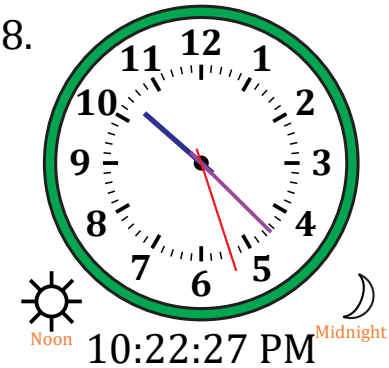

10:22:27 PM

9. 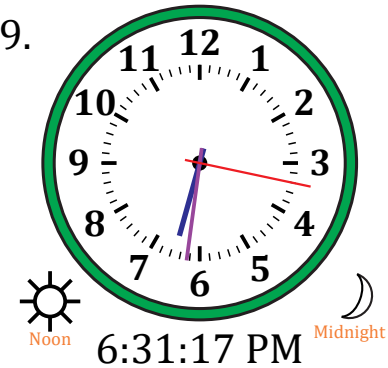

6:31:17 PM

10. 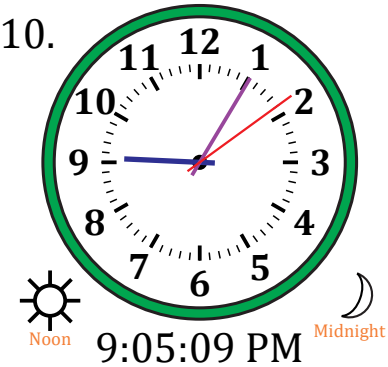

9:05:09 PM

11. 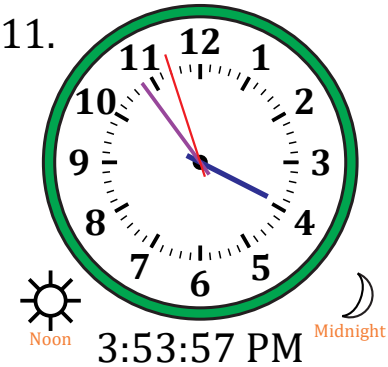

3:53:57 PM

12. 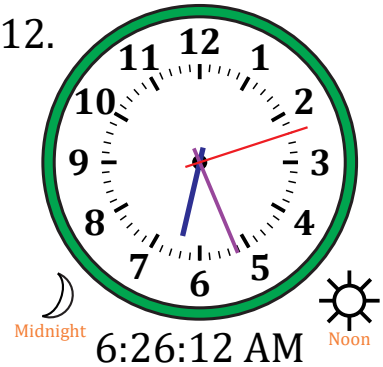

6:26:12 AM