Reading Time on Analog Clocks (A)

Name: _____ Date: _____

Read each time and write it in the space under the clock.

1.

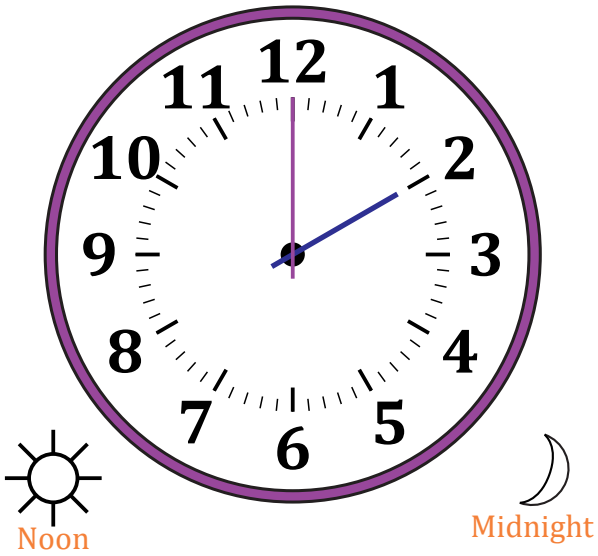

_____

2.

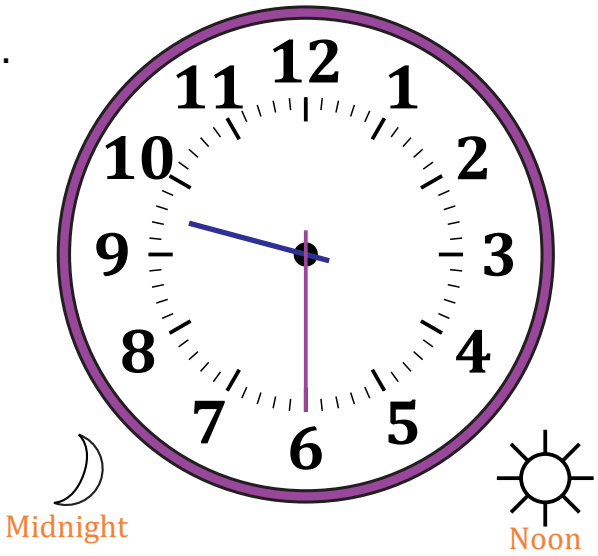

_____

3.

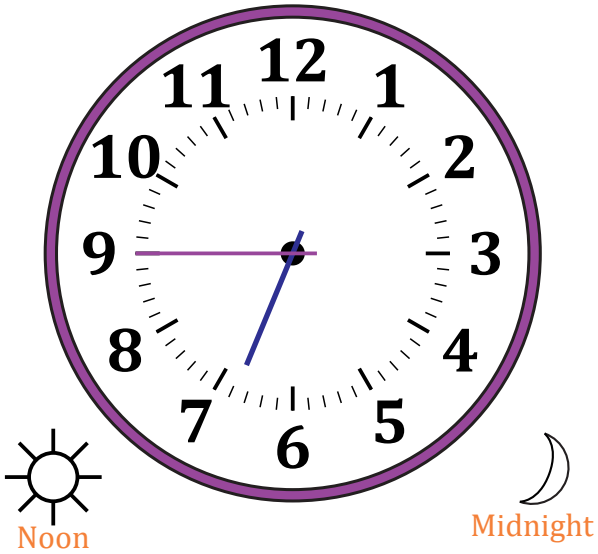

_____

4.

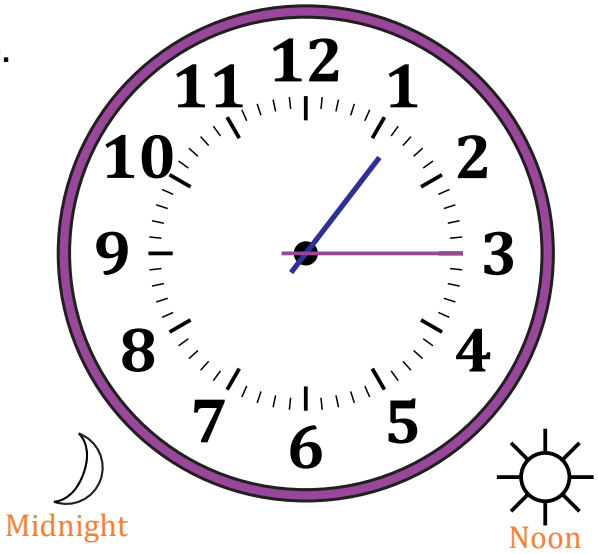

_____

Reading Time on Analog Clocks (A) Answers

Name: _____ Date: _____

Read each time and write it in the space under the clock.

1.

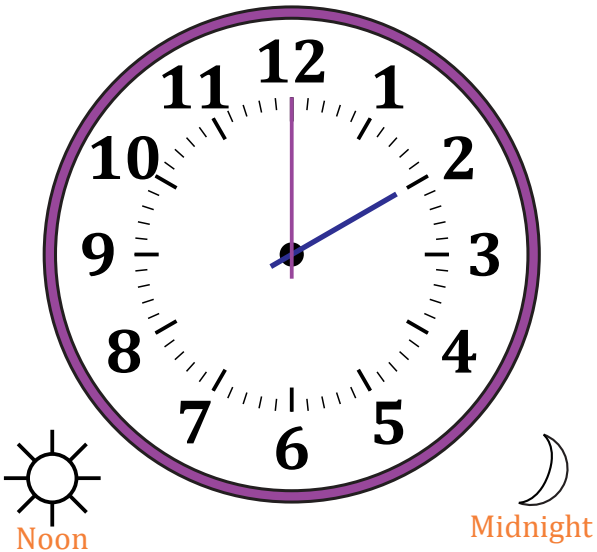

2:00 PM

2.

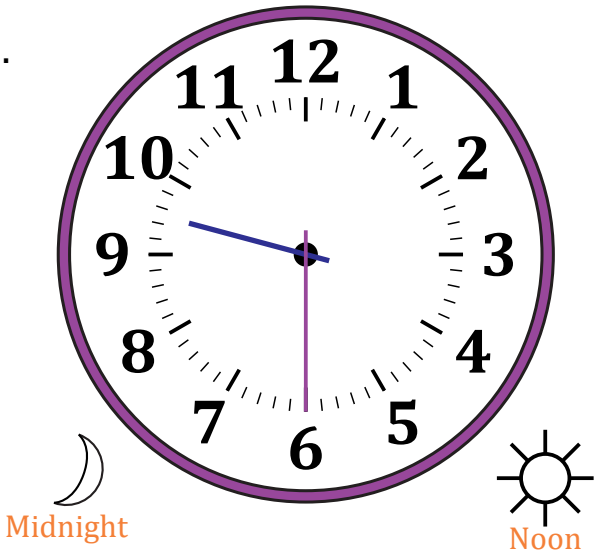

9:30 AM

3.

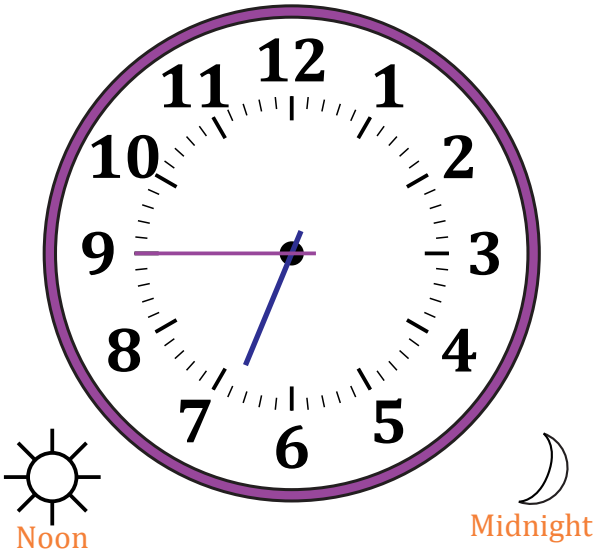

6:45 PM

4.

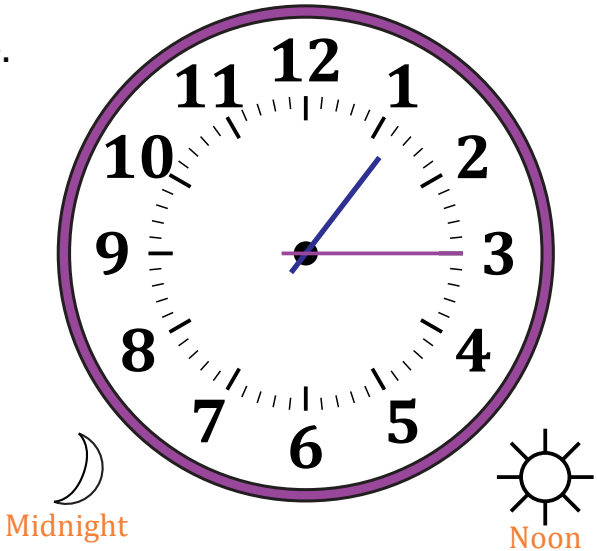

1:15 AM

Reading Time on Analog Clocks (B)

Name: _____ Date: _____

Read each time and write it in the space under the clock.

1.

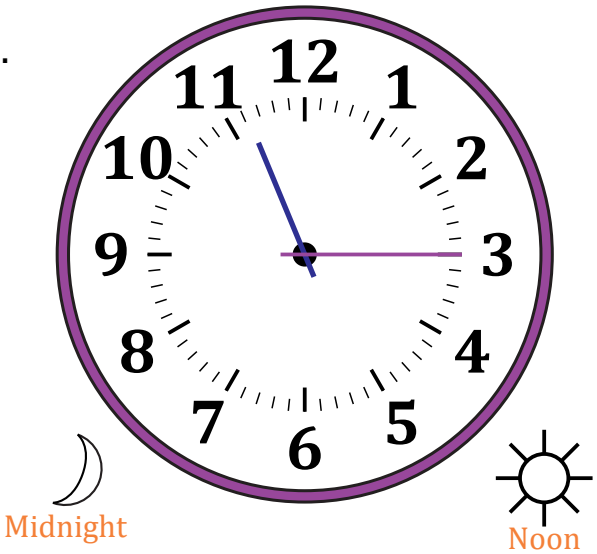

_____

2.

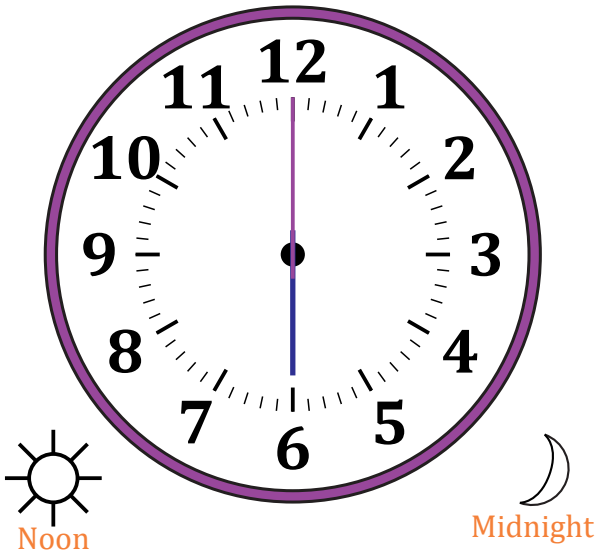

_____

3.

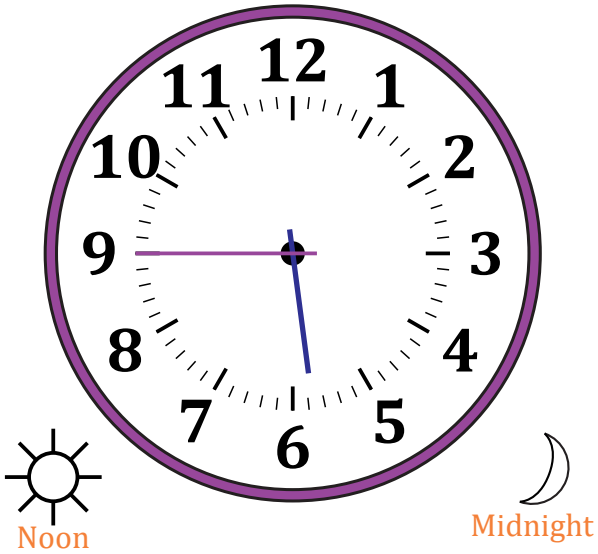

_____

4.

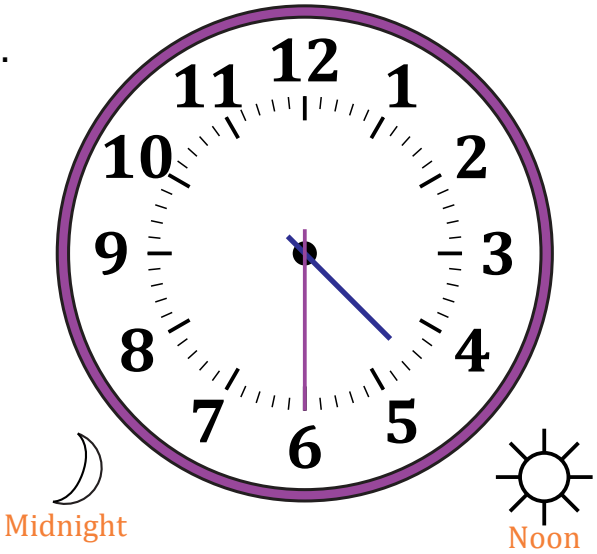

_____

Reading Time on Analog Clocks (B) Answers

Name: _____ Date: _____

Read each time and write it in the space under the clock.

1.

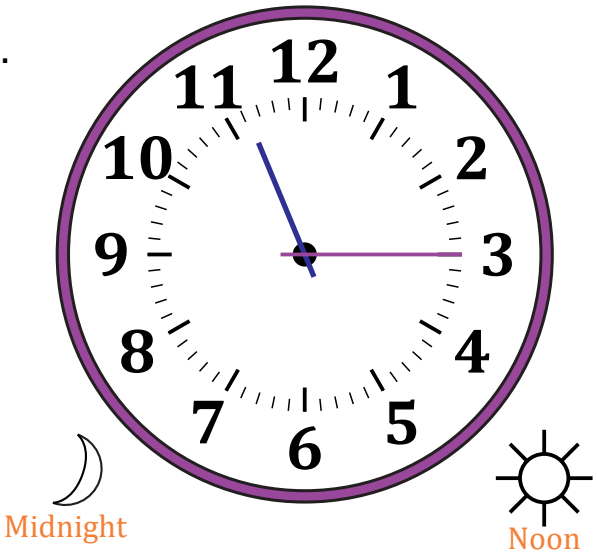

11:15 AM

2.

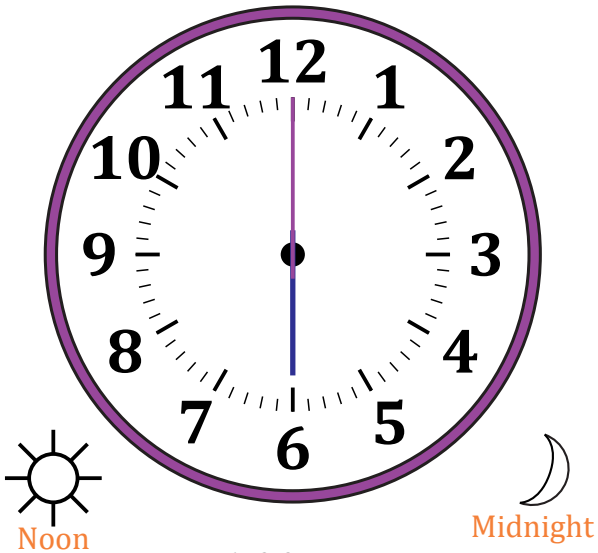

6:00 PM

3.

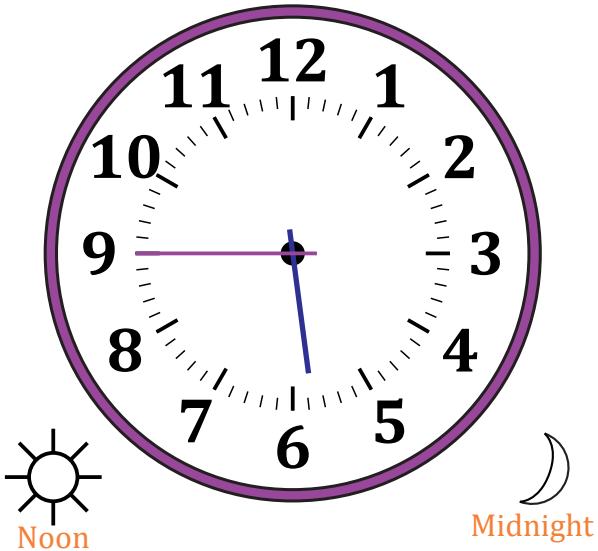

5:45 PM

4.

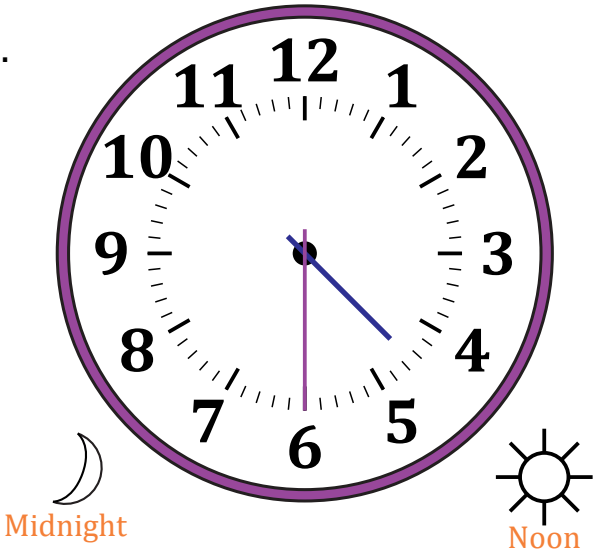

4:30 AM

Reading Time on Analog Clocks (C)

Name: _____ Date: _____

Read each time and write it in the space under the clock.

1.

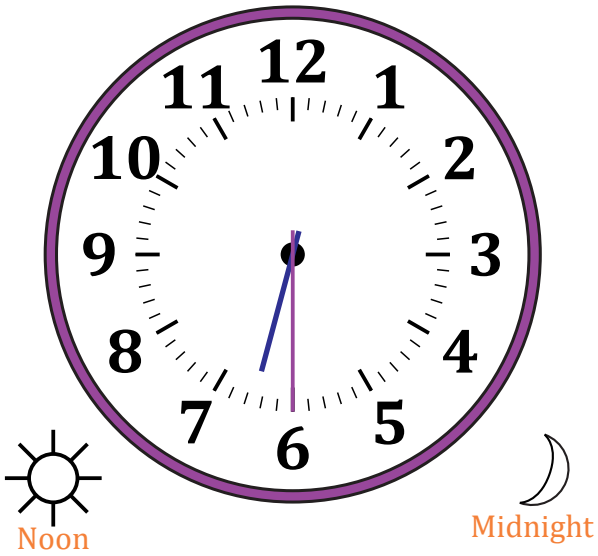

_____

2.

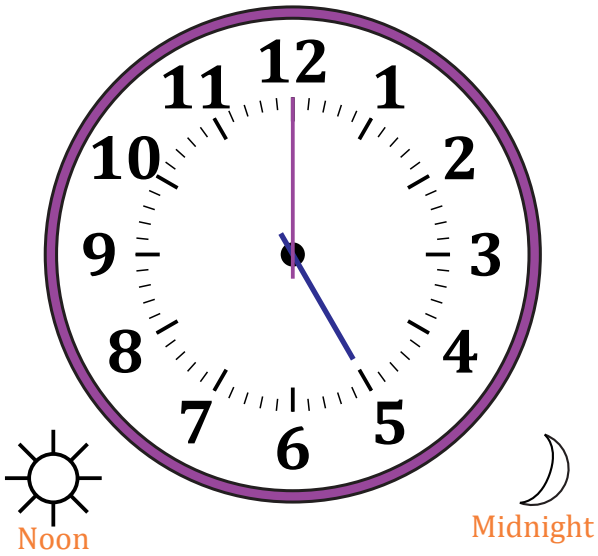

_____

3.

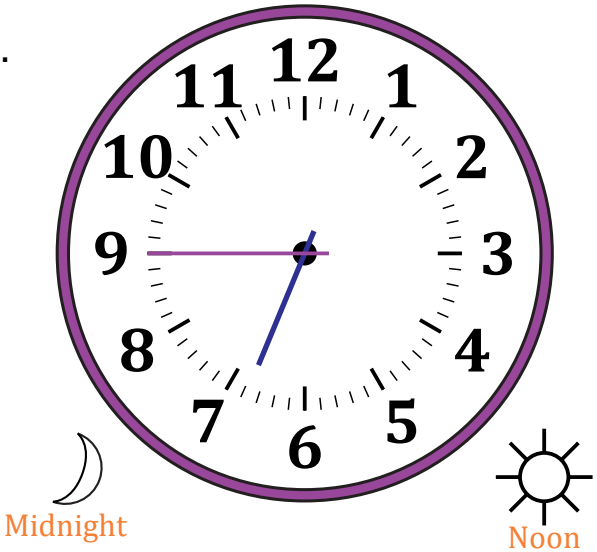

_____

4.

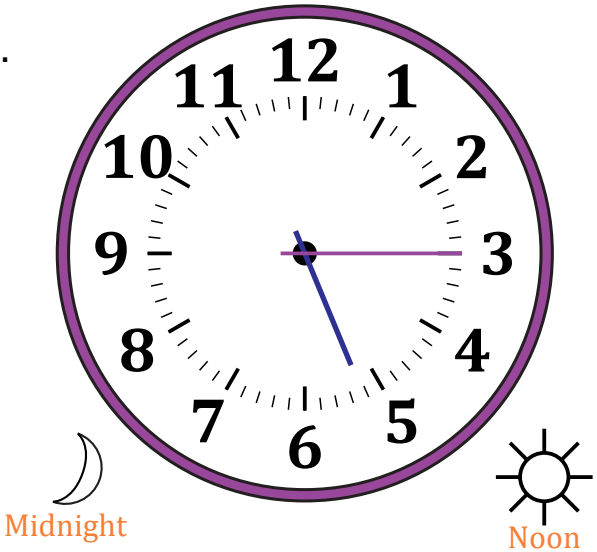

_____

Reading Time on Analog Clocks (C) Answers

Name: _____ Date: _____

Read each time and write it in the space under the clock.

1.

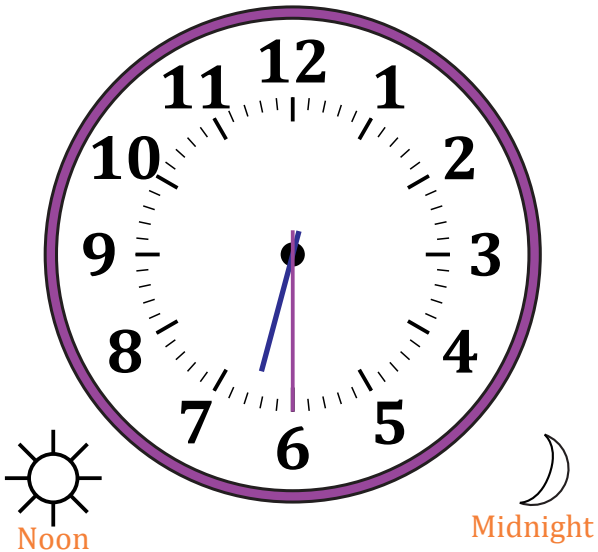

6:30 PM

2.

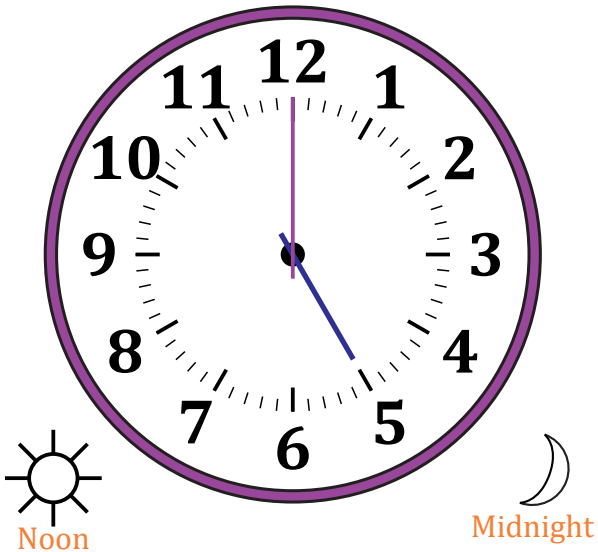

5:00 PM

3.

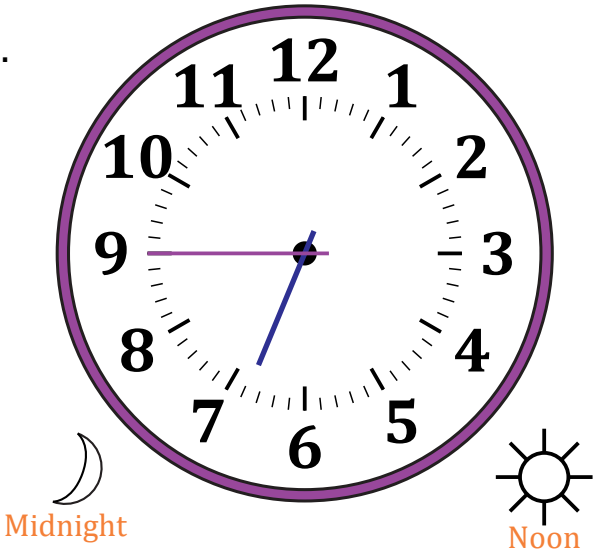

6:45 AM

4.

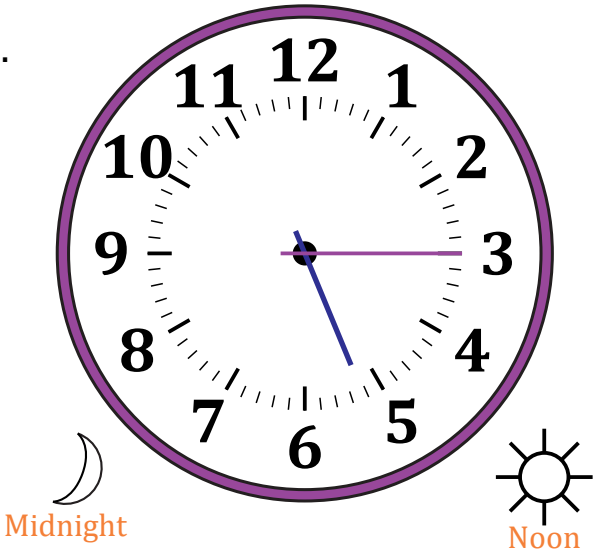

5:15 AM

Reading Time on Analog Clocks (D)

Name: _____ Date: _____

Read each time and write it in the space under the clock.

1.

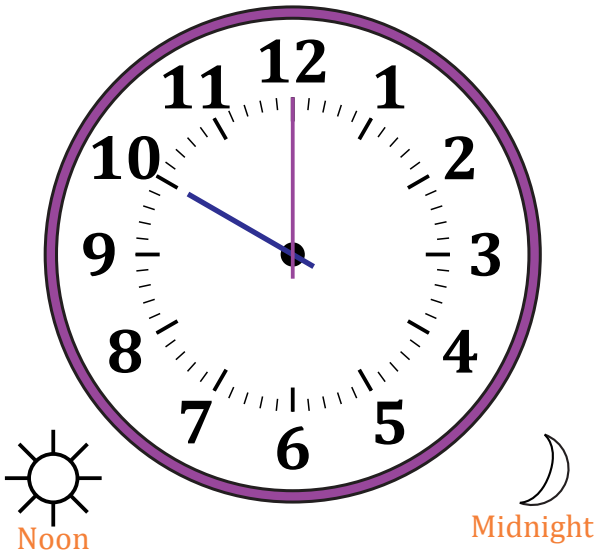

_____

2.

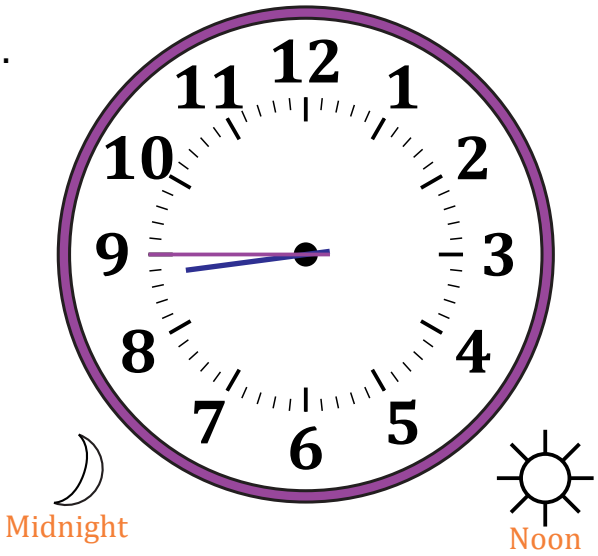

_____

3.

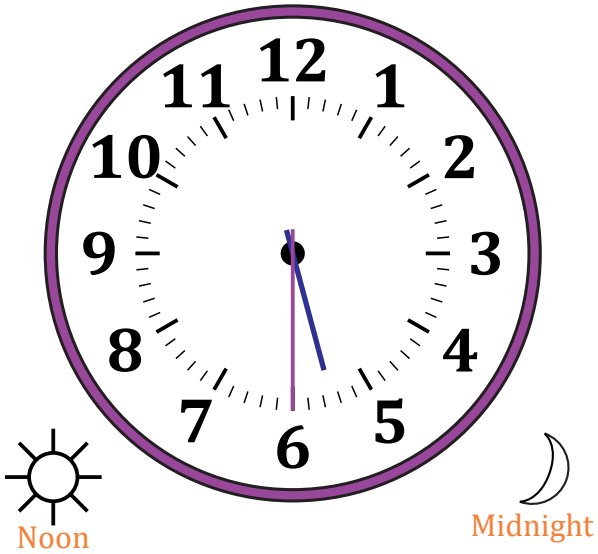

_____

4.

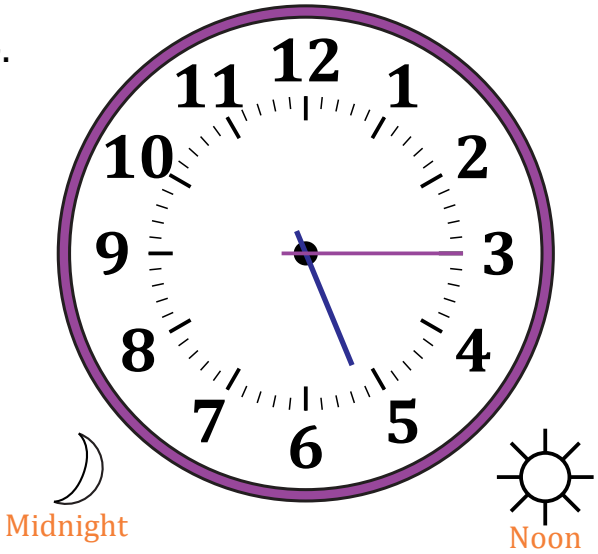

_____

Reading Time on Analog Clocks (D) Answers

Name: _____ Date: _____

Read each time and write it in the space under the clock.

1.

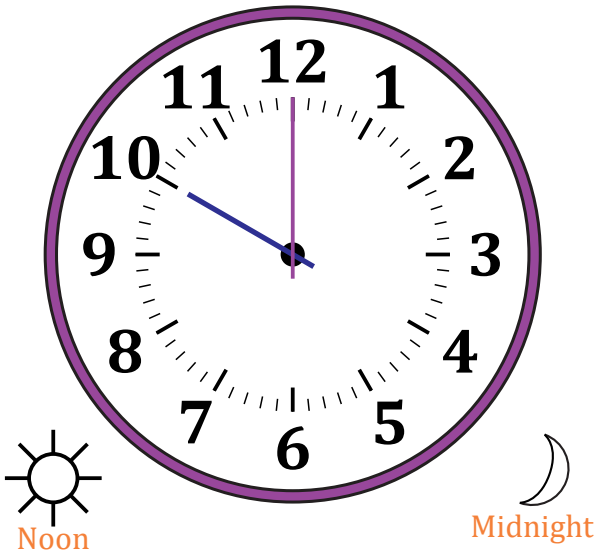

10:00 PM

2.

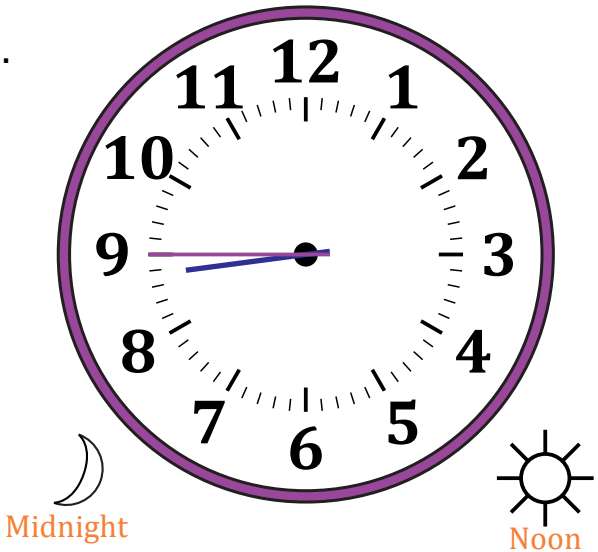

8:45 AM

3.

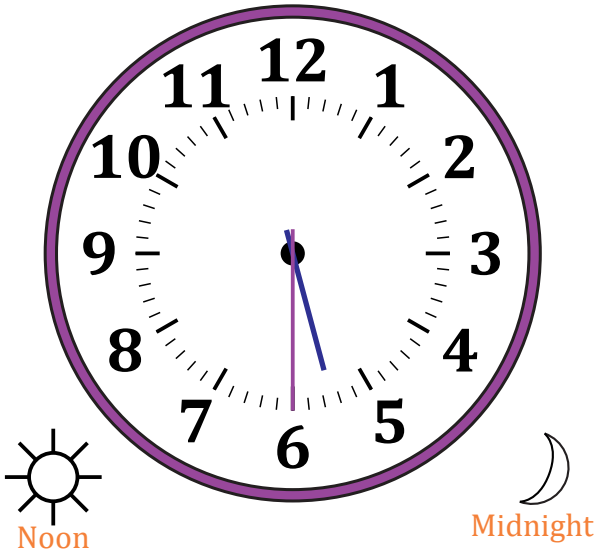

5:30 PM

4.

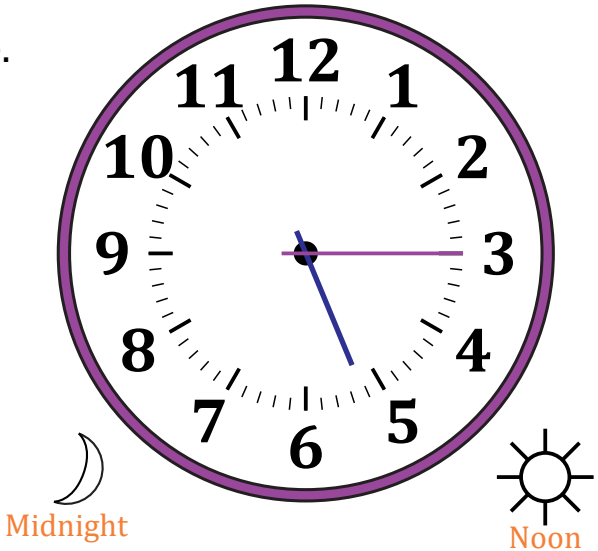

5:15 AM

Reading Time on Analog Clocks (E)

Name: _____ Date: _____

Read each time and write it in the space under the clock.

1.

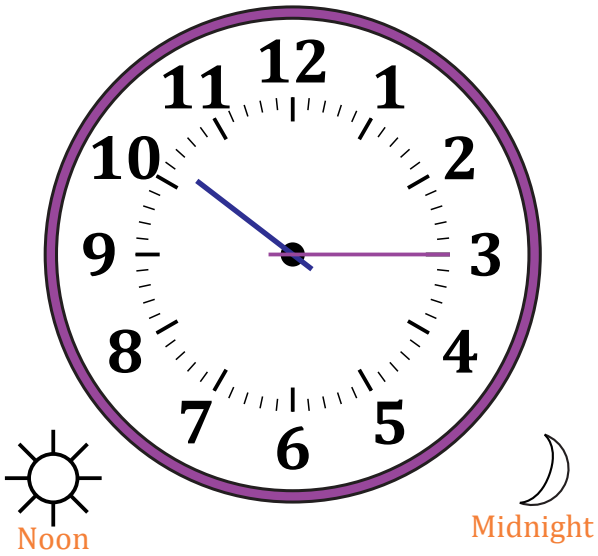

_____

2.

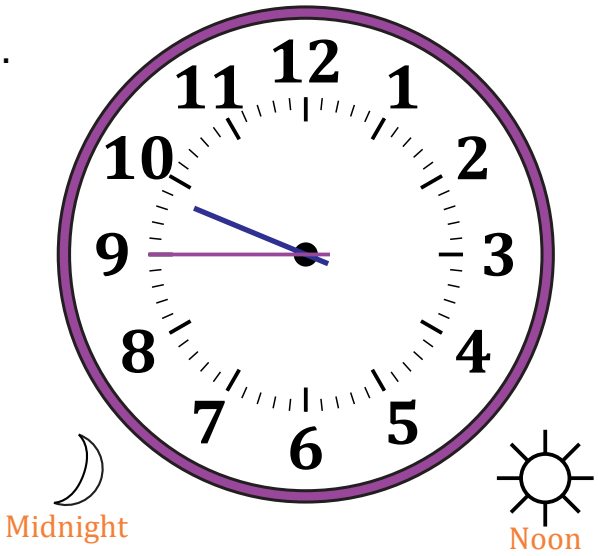

_____

3.

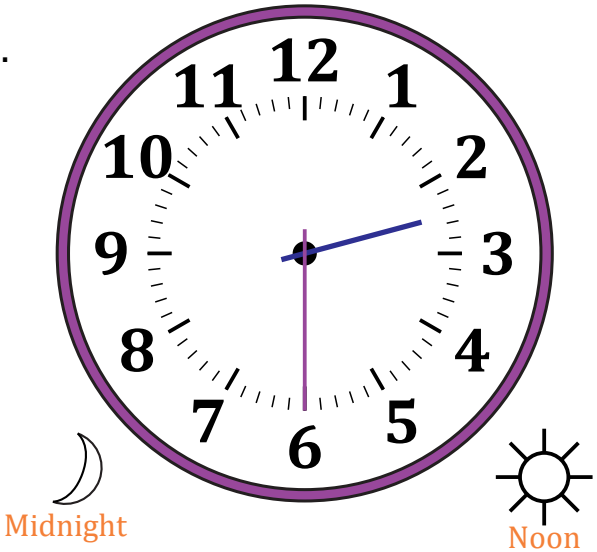

_____

4.

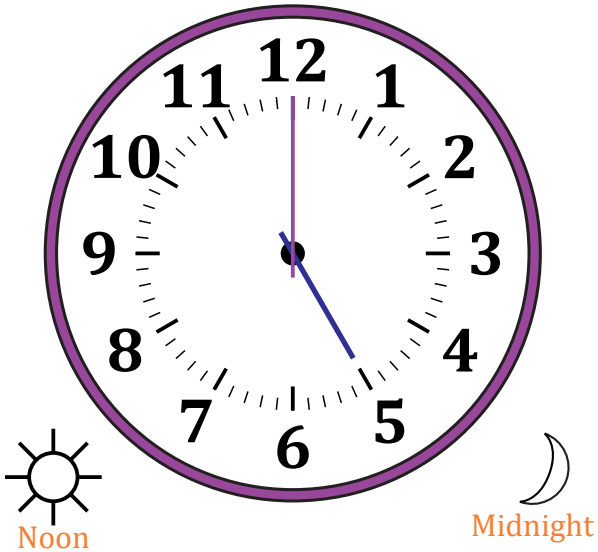

_____

Reading Time on Analog Clocks (E) Answers

Name: _____ Date: _____

Read each time and write it in the space under the clock.

1.

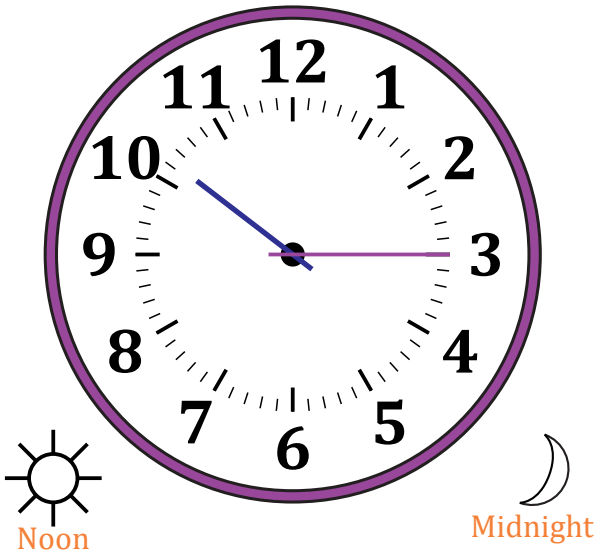

10:15 PM

2.

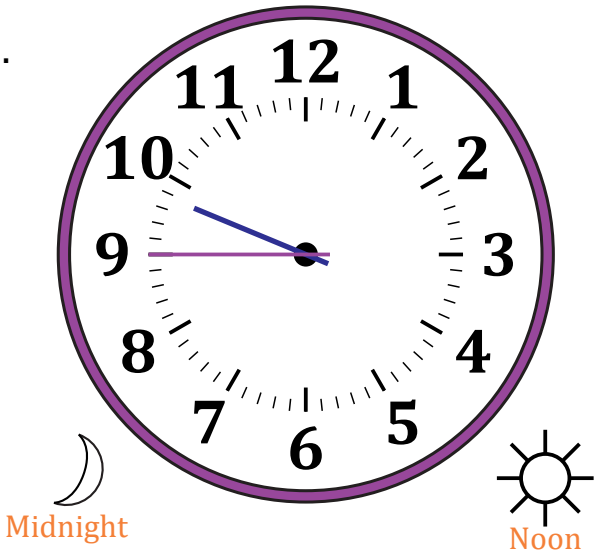

9:45 AM

3.

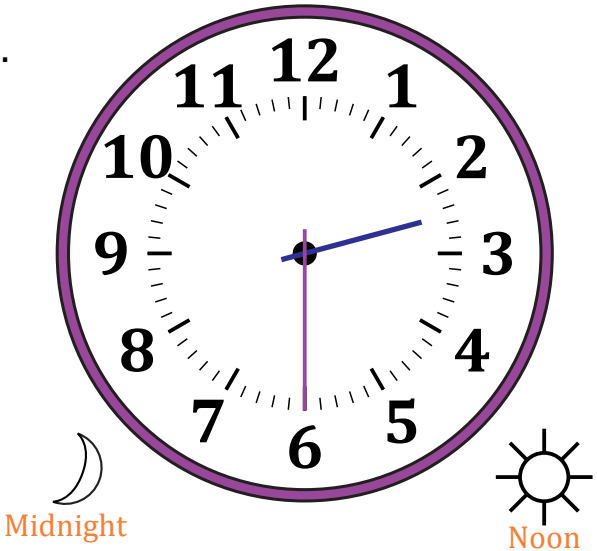

2:30 AM

4.

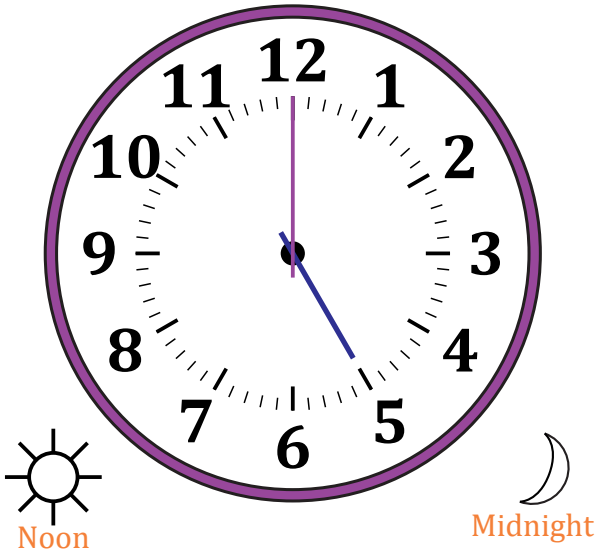

5:00 PM

Reading Time on Analog Clocks (F)

Name: _____ Date: _____

Read each time and write it in the space under the clock.

1.

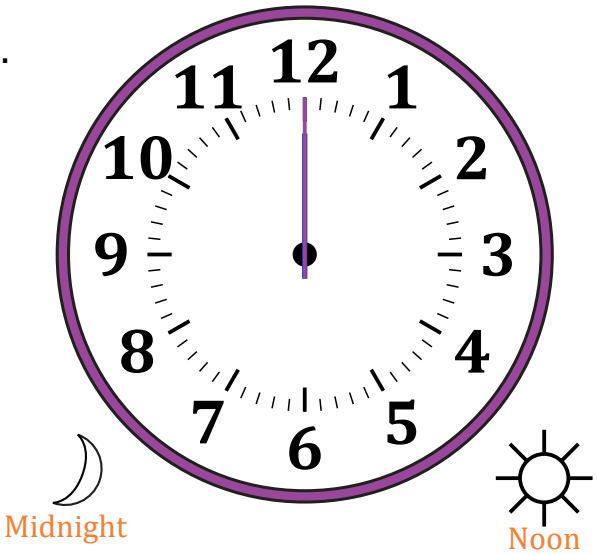

_____

2.

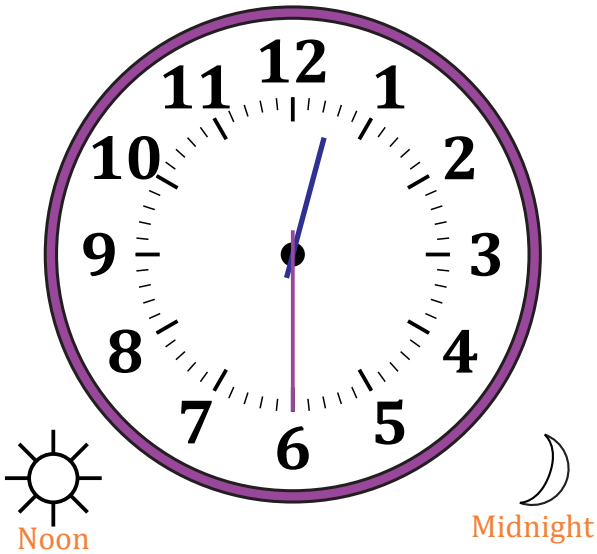

_____

3.

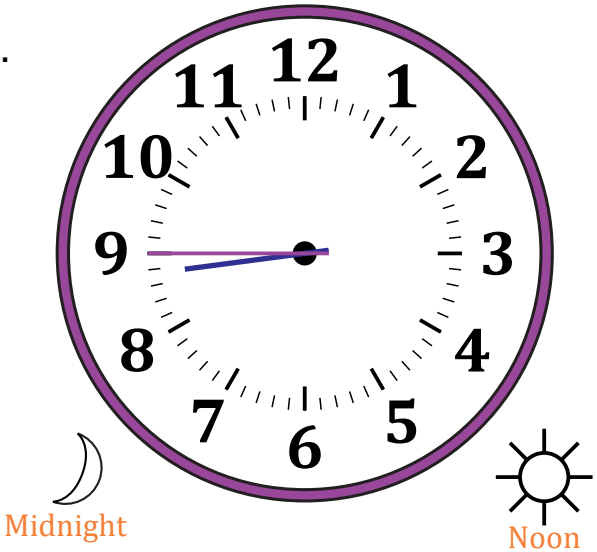

_____

4.

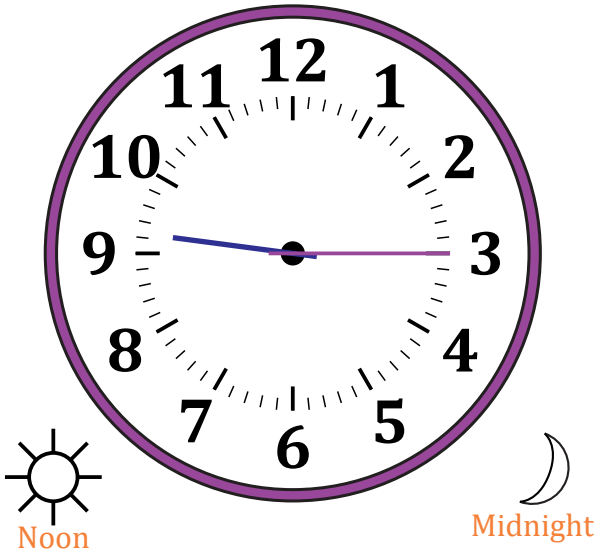

_____

Reading Time on Analog Clocks (F) Answers

Name: _____ Date: _____

Read each time and write it in the space under the clock.

1.

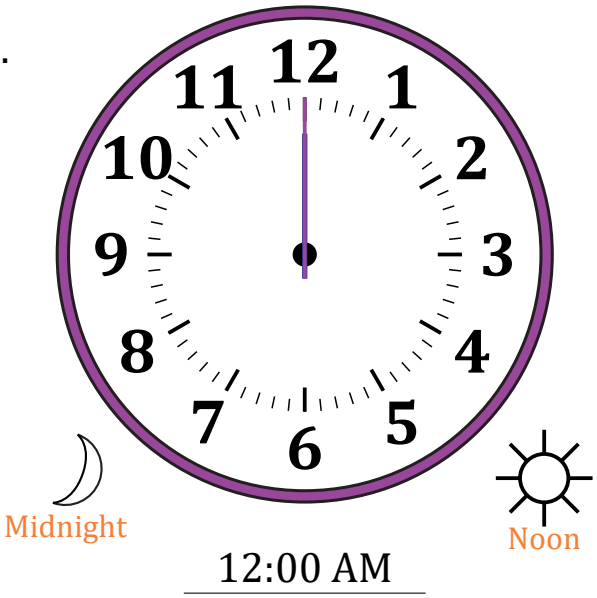

12:00 AM

2.

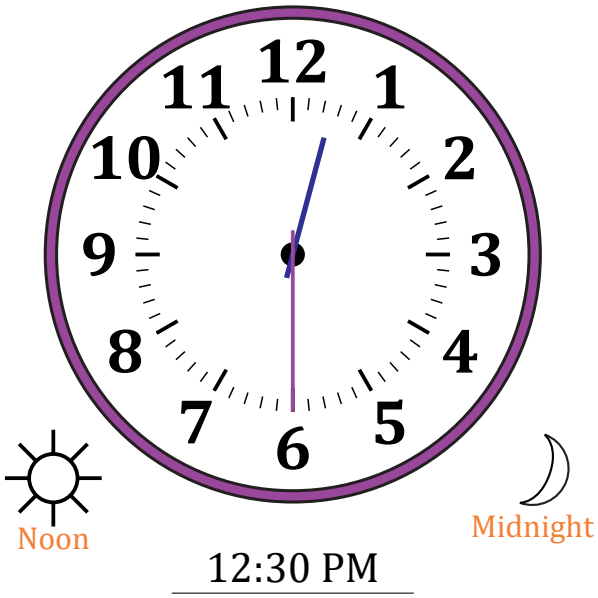

12:30 PM

3.

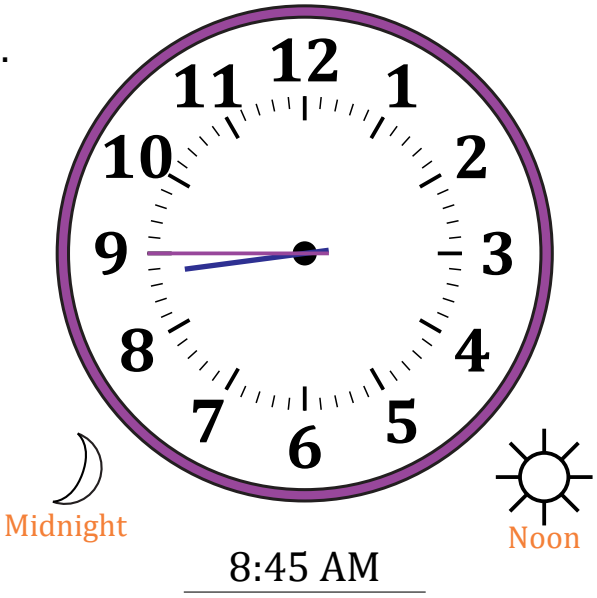

8:45 AM

4.

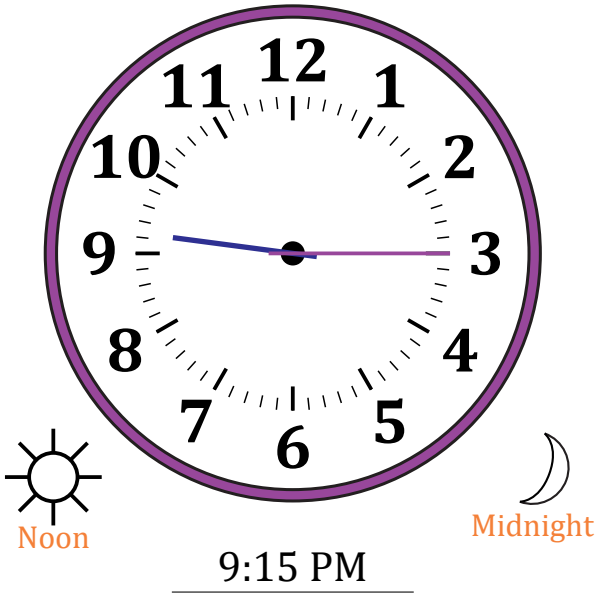

9:15 PM

Reading Time on Analog Clocks (G)

Name: _____ Date: _____

Read each time and write it in the space under the clock.

1.

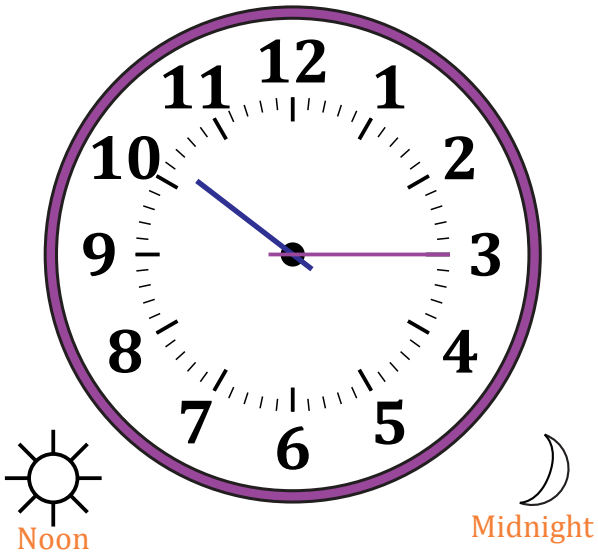

_____

2.

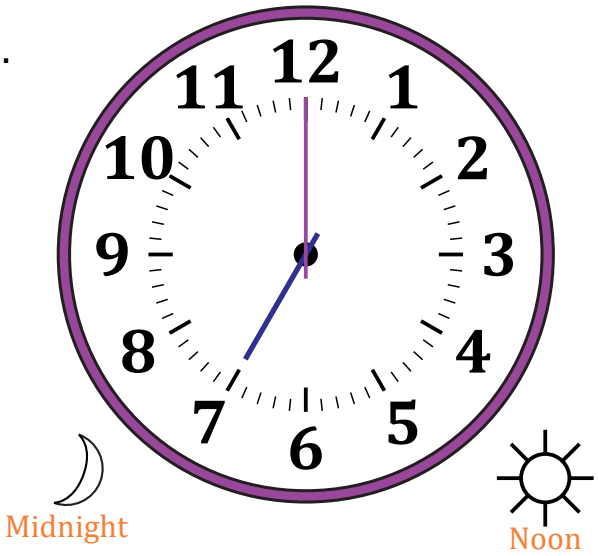

_____

3.

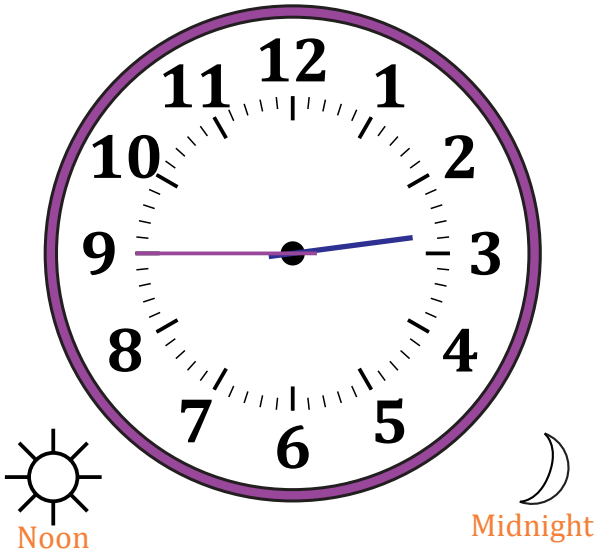

_____

4.

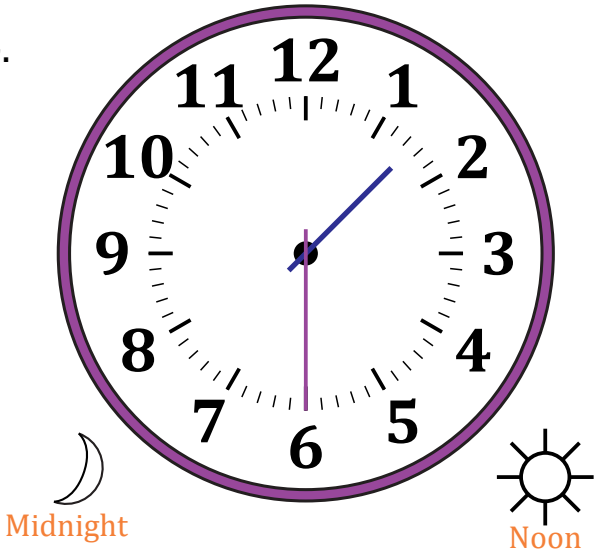

_____

Reading Time on Analog Clocks (G) Answers

Name: _____ Date: _____

Read each time and write it in the space under the clock.

1.

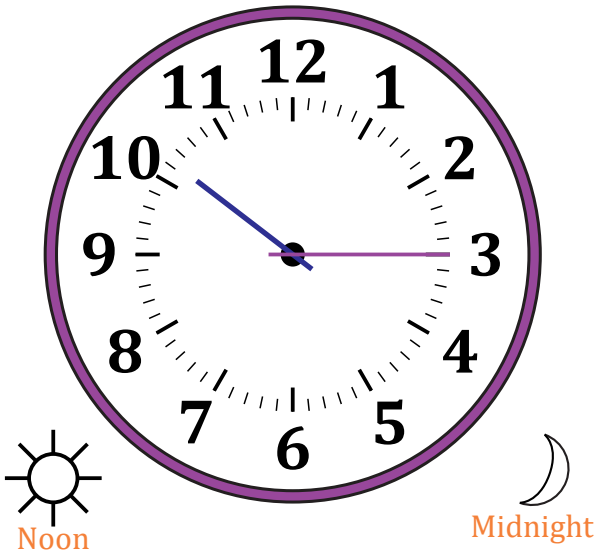

10:15 PM

2.

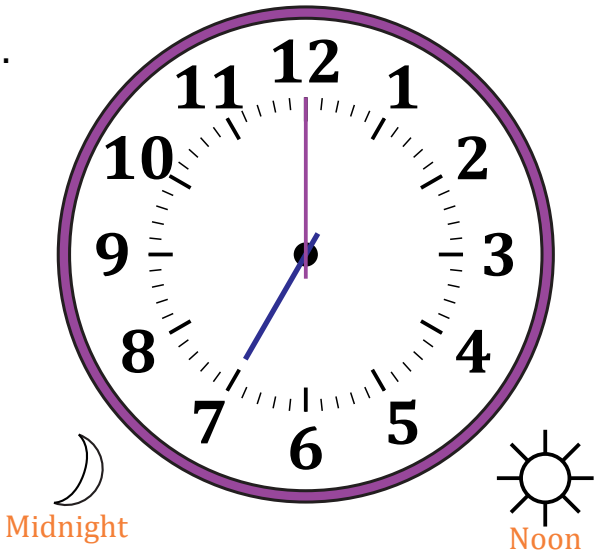

7:00 AM

3.

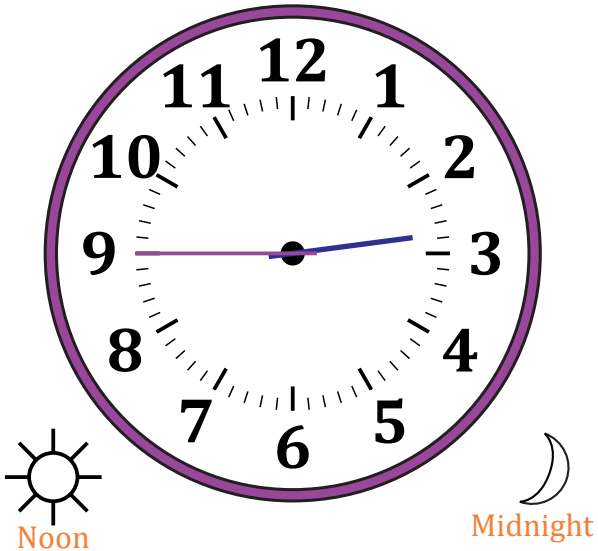

2:45 PM

4.

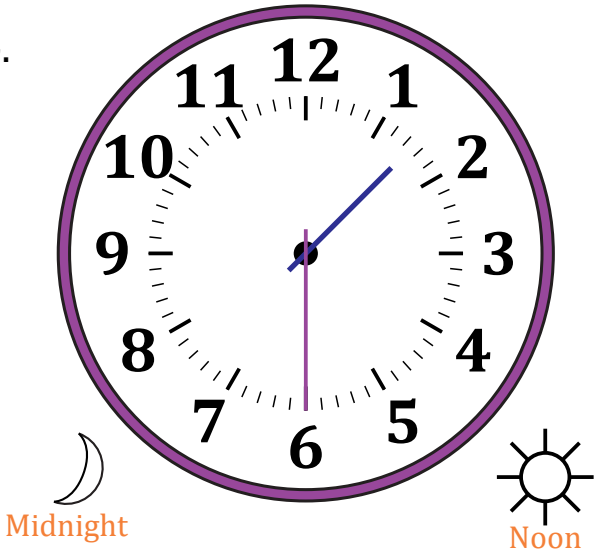

1:30 AM

Reading Time on Analog Clocks (H)

Name: _____ Date: _____

Read each time and write it in the space under the clock.

1.

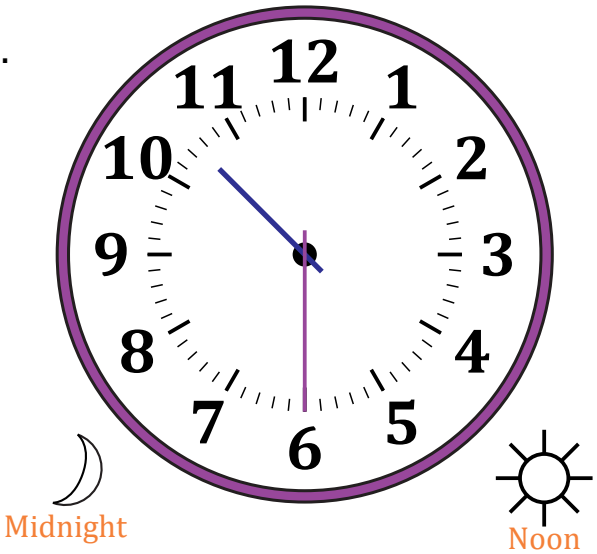

_____

2.

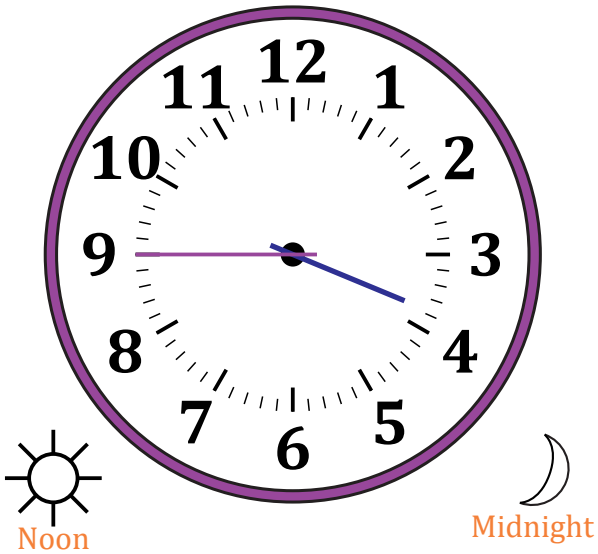

_____

3.

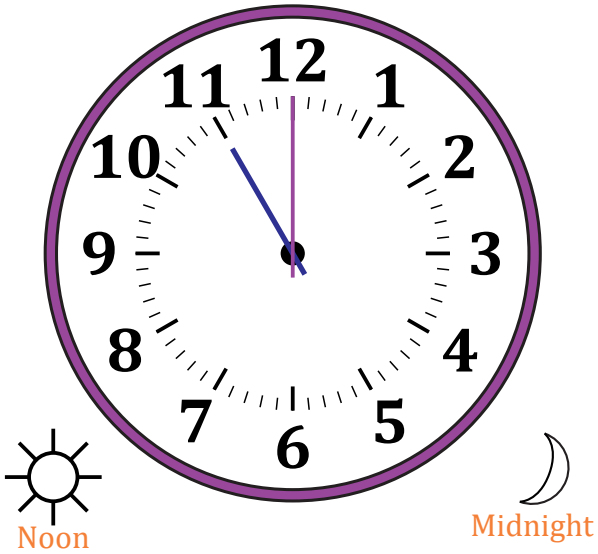

_____

4.

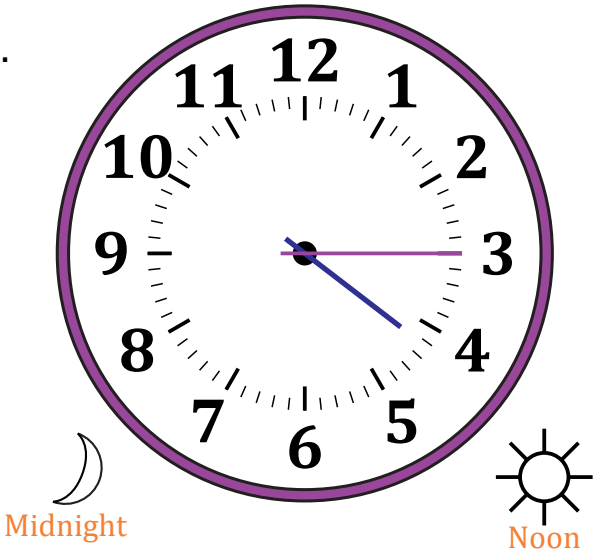

_____

Reading Time on Analog Clocks (H) Answers

Name: _____ Date: _____

Read each time and write it in the space under the clock.

1.

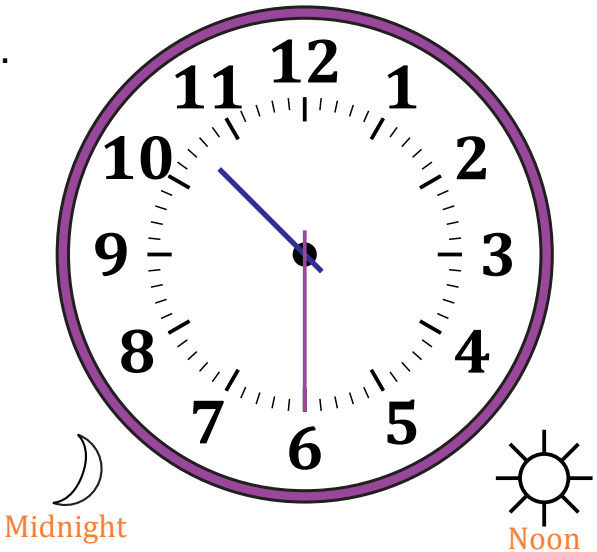

10:30 AM

2.

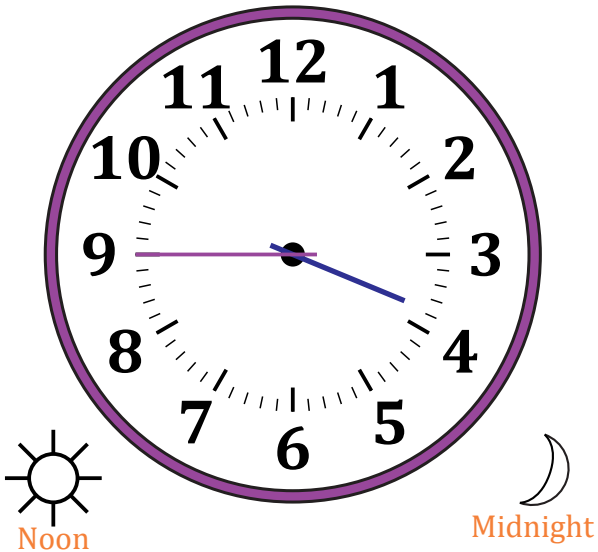

3:45 PM

3.

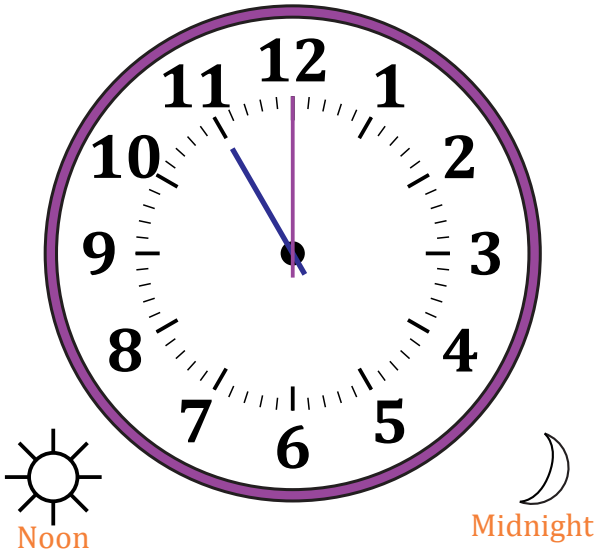

11:00 PM

4.

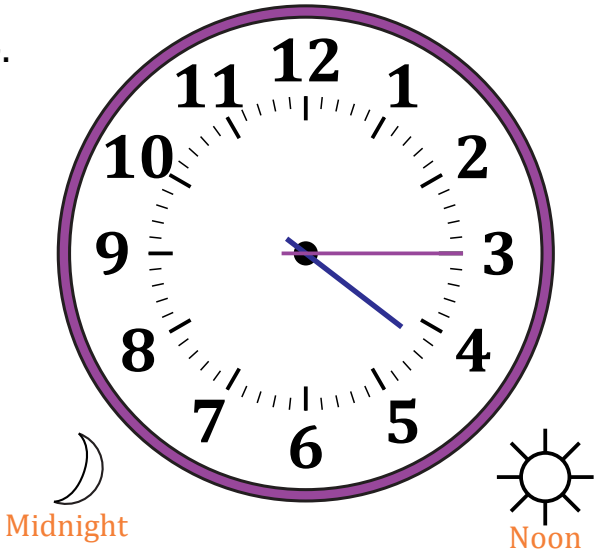

4:15 AM

Reading Time on Analog Clocks (I)

Name: _____ Date: _____

Read each time and write it in the space under the clock.

1.

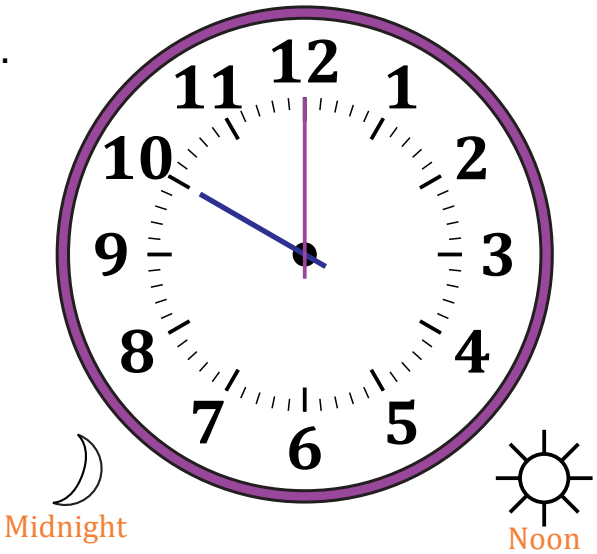

_____

2.

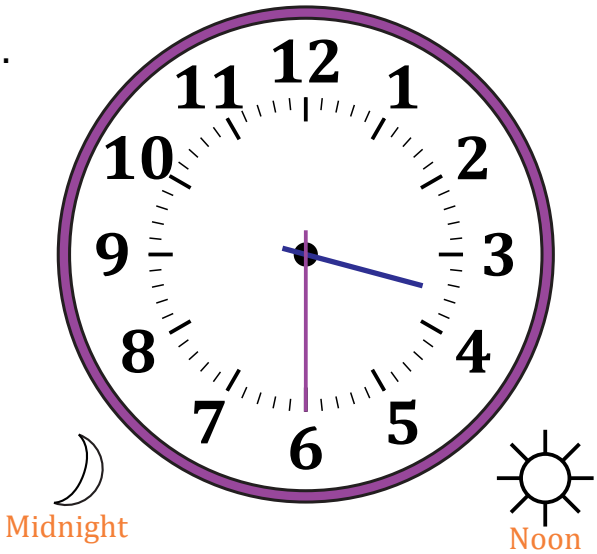

_____

3.

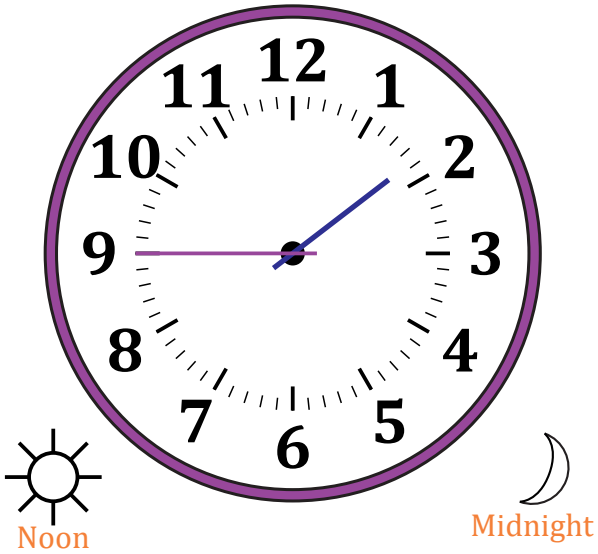

_____

4.

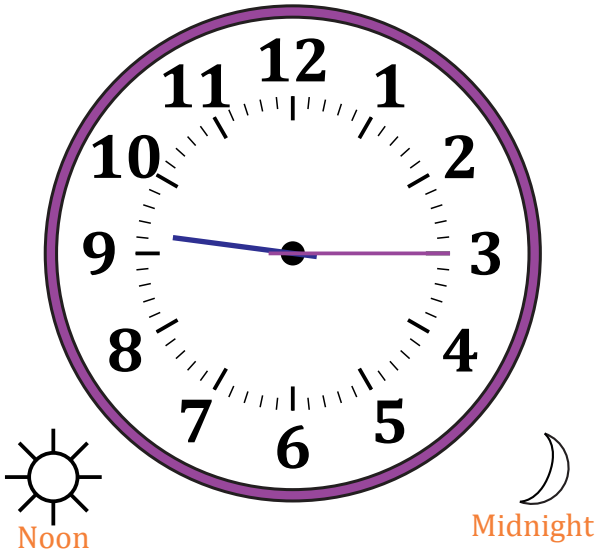

_____

Reading Time on Analog Clocks (I) Answers

Name: _____ Date: _____

Read each time and write it in the space under the clock.

1.

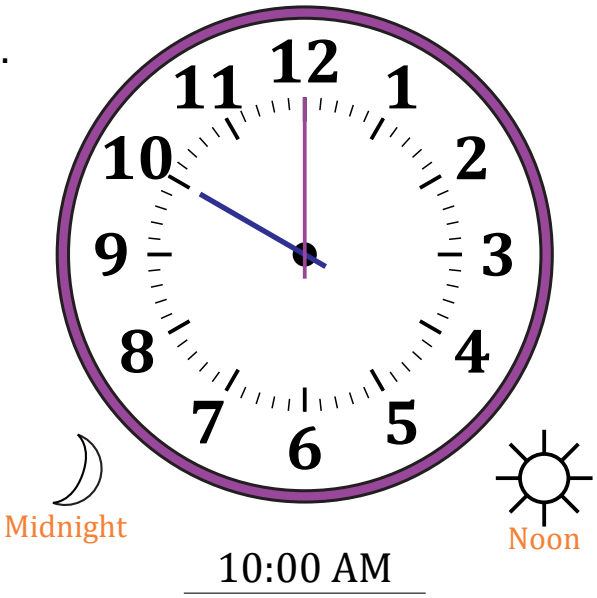

10:00 AM

2.

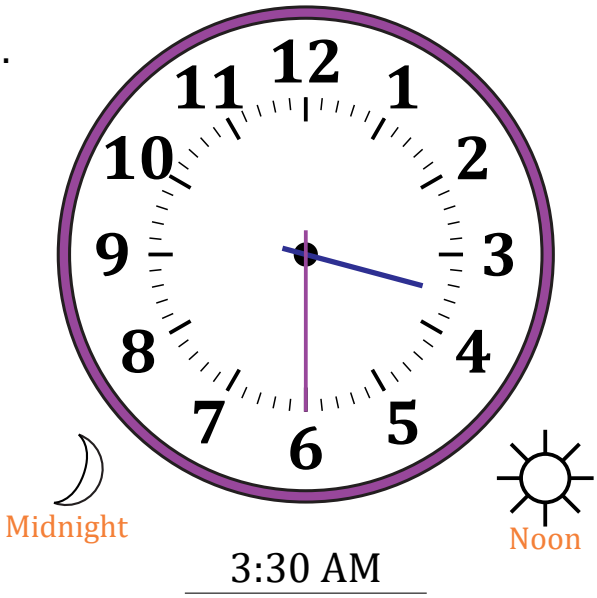

3:30 AM

3.

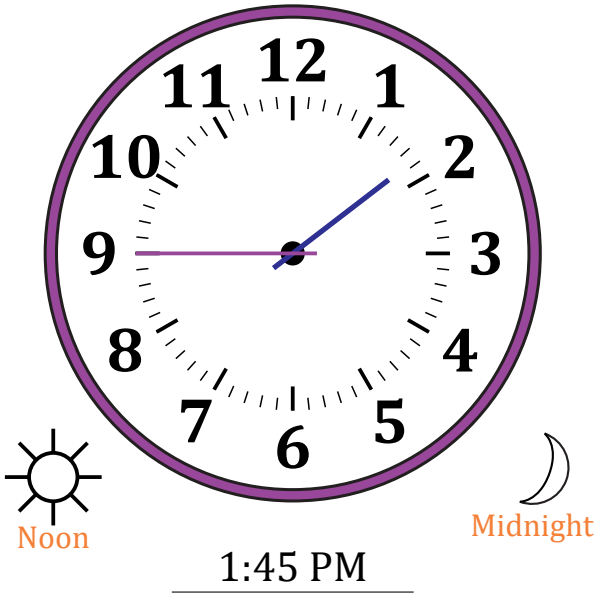

1:45 PM

4.

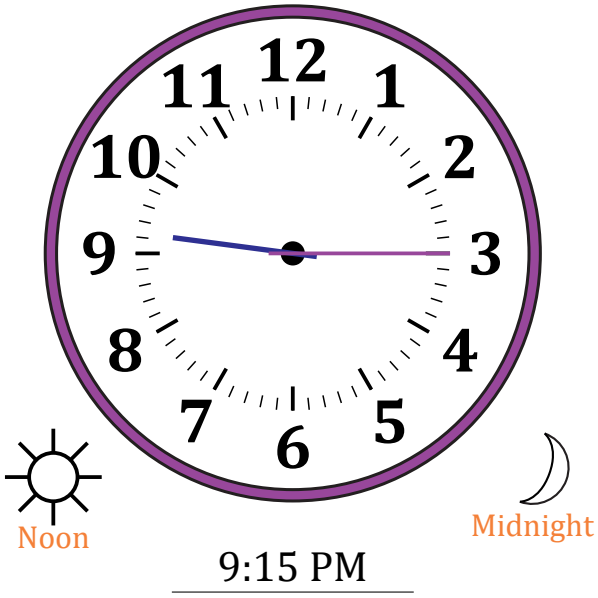

9:15 PM

Reading Time on Analog Clocks (J)

Name: _____ Date: _____

Read each time and write it in the space under the clock.

1.

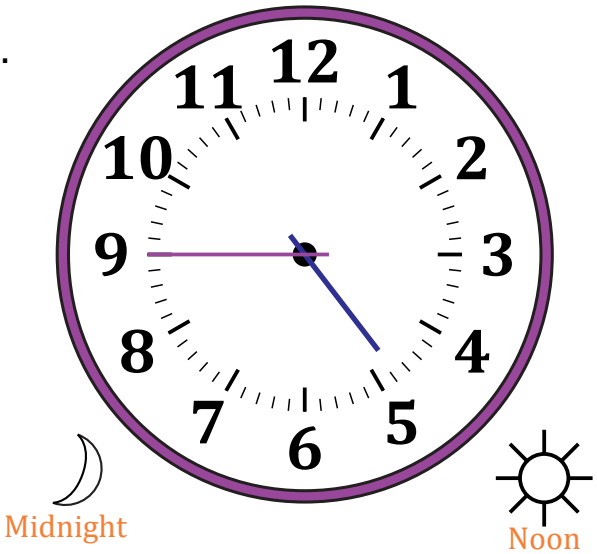

_____

2.

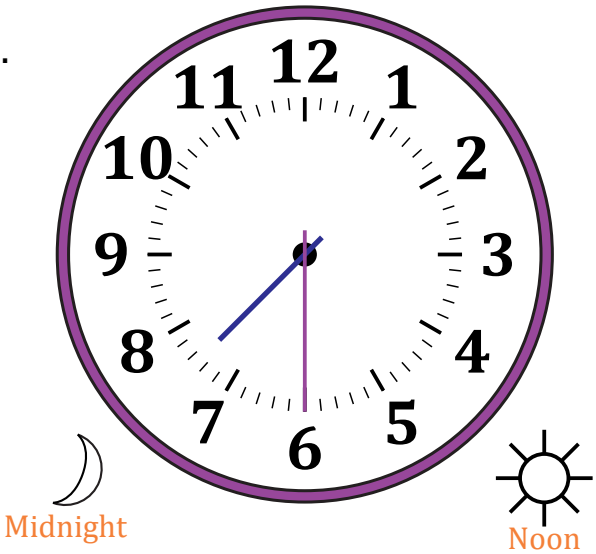

_____

3.

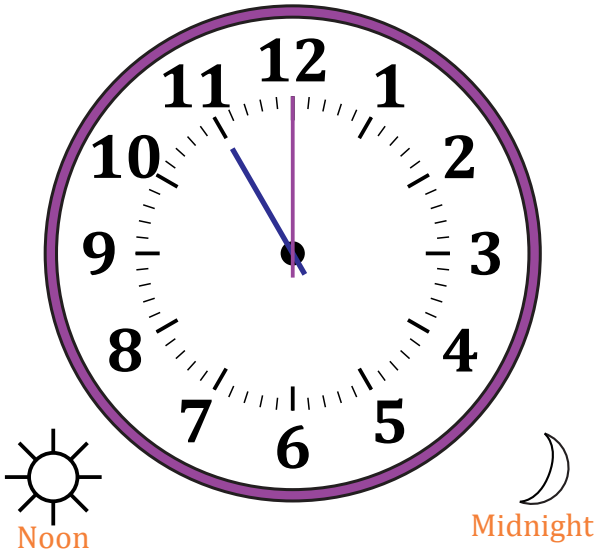

_____

4.

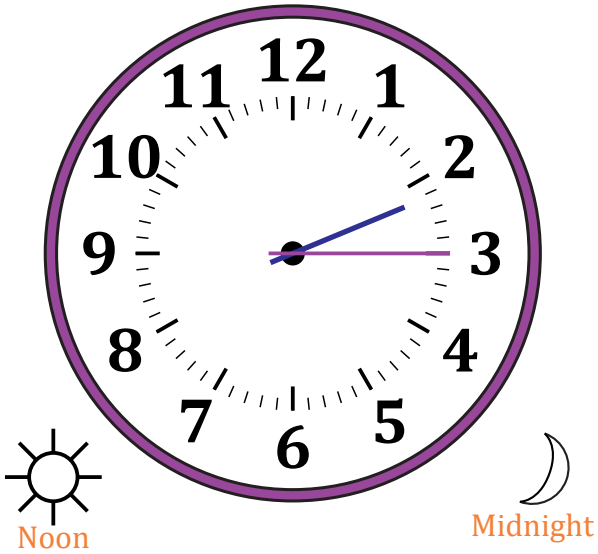

_____

Reading Time on Analog Clocks (J) Answers

Name: _____ Date: _____

Read each time and write it in the space under the clock.

1.

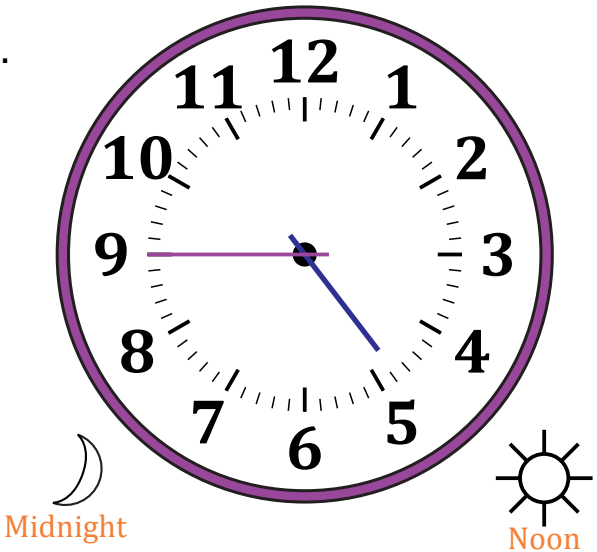

4:45 AM

2.

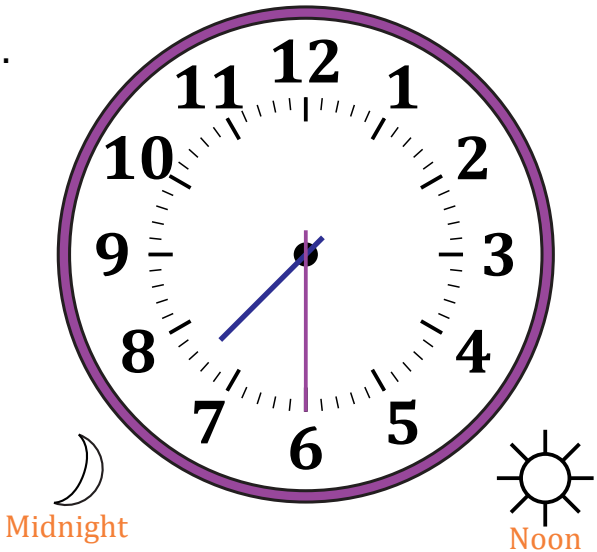

7:30 AM

3.

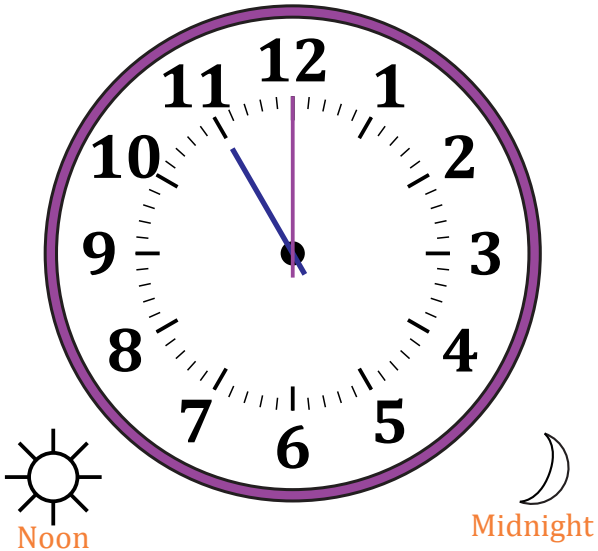

11:00 PM

4.

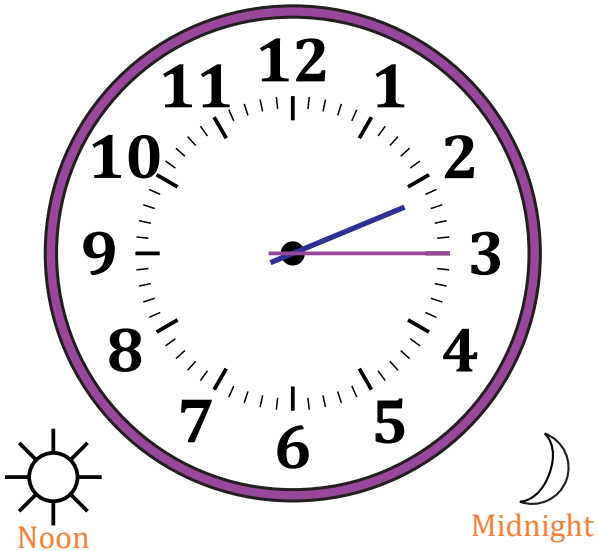

2:15 PM