Reading Time on Analog Clocks (J)

Name: _____ Date: _____

Read each time and write it in the space under the clock.

1.

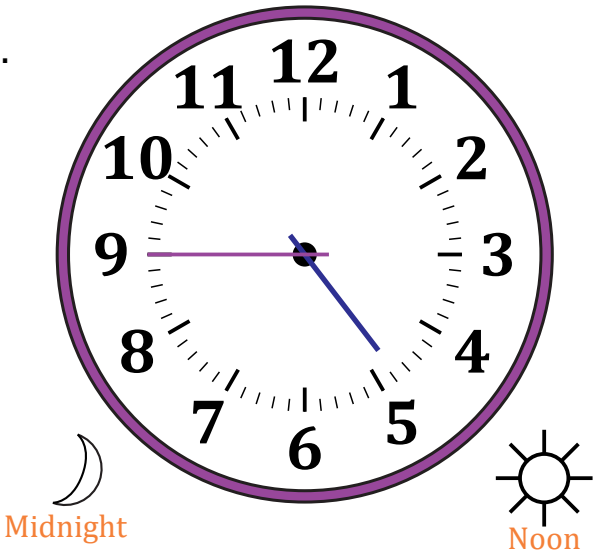

_____

2.

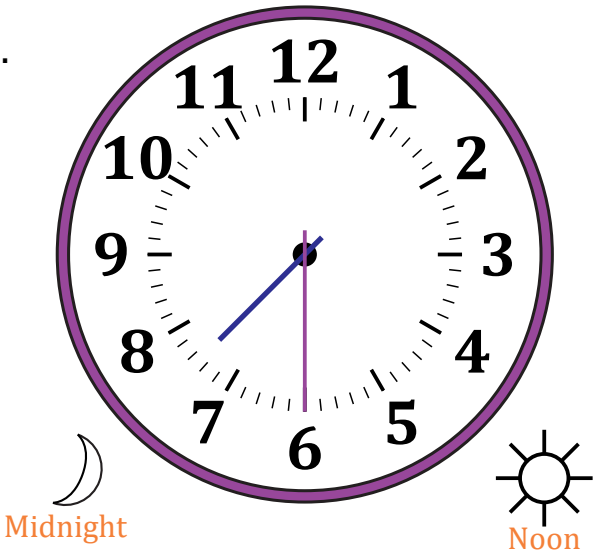

_____

3.

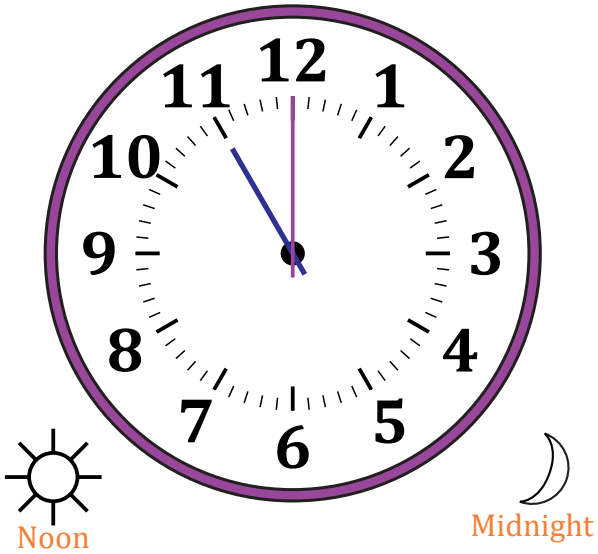

_____

4.

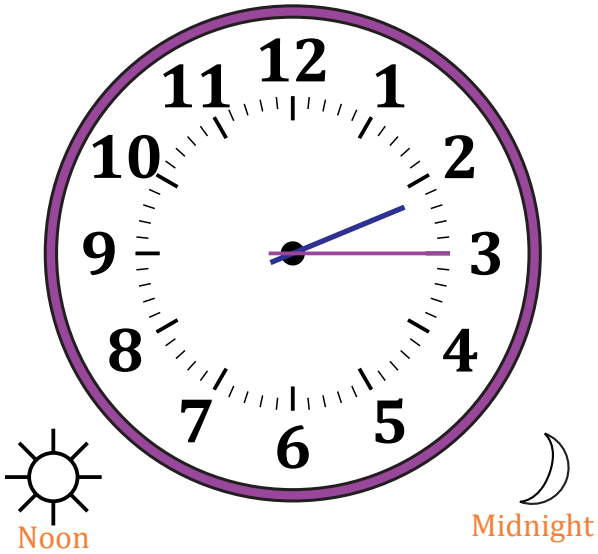

_____

Reading Time on Analog Clocks (J) Answers

Name: _____ Date: _____

Read each time and write it in the space under the clock.

1.

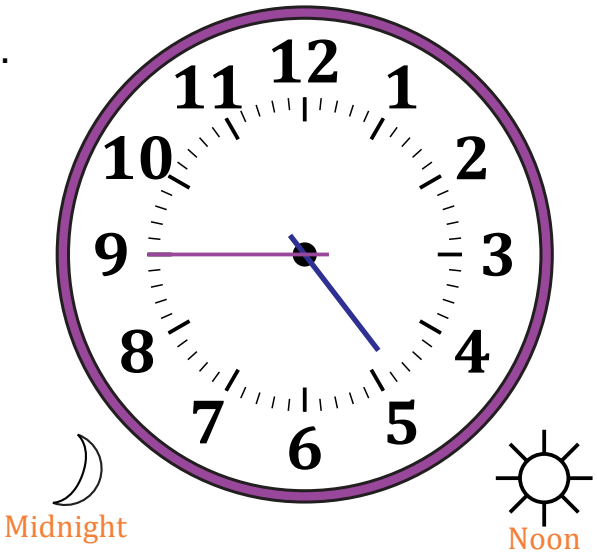

4:45 AM

2.

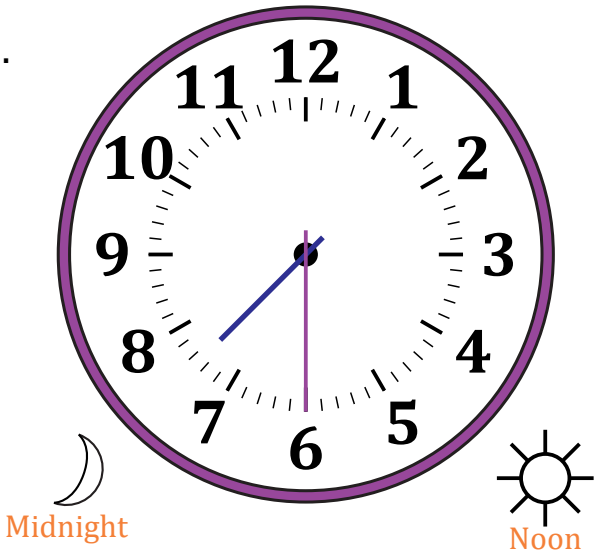

7:30 AM

3.

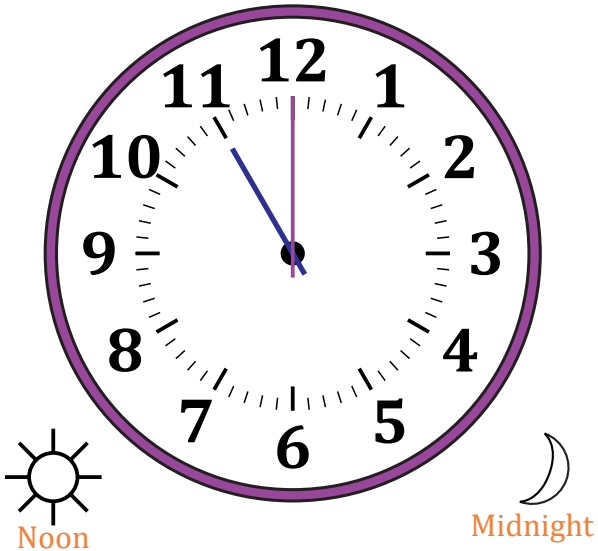

11:00 PM

4.

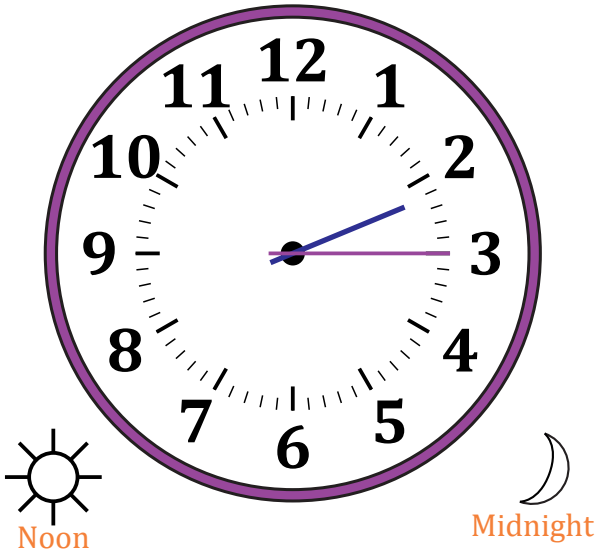

2:15 PM