# Reading Time on Analog Clocks (B)

Name: _____ Date: _____

Read each time and write it in the space under the clock.

1.

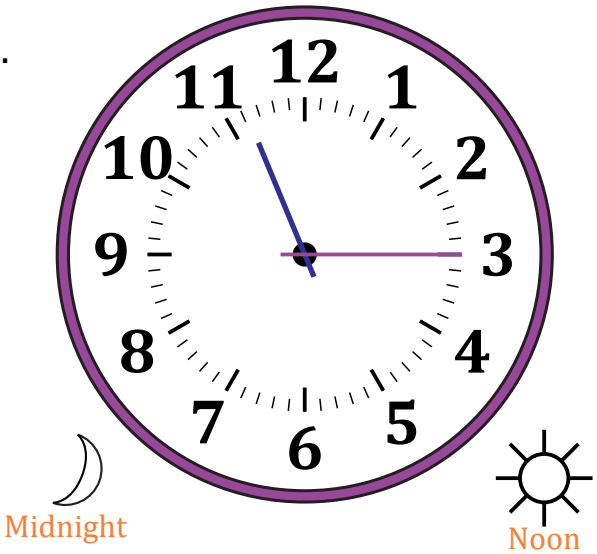


_____

2.

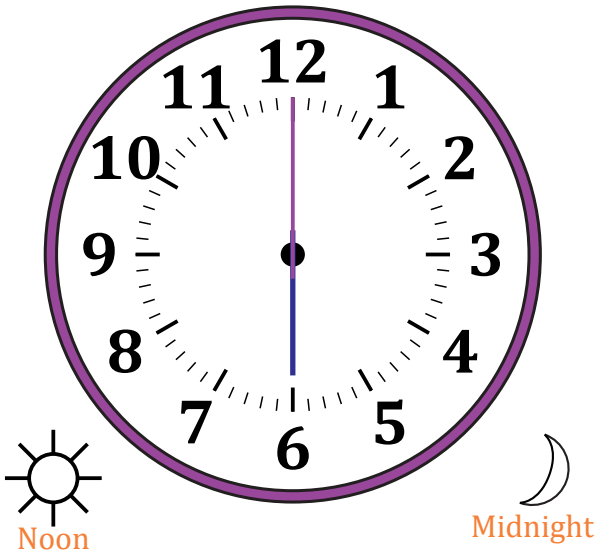


_____

3.

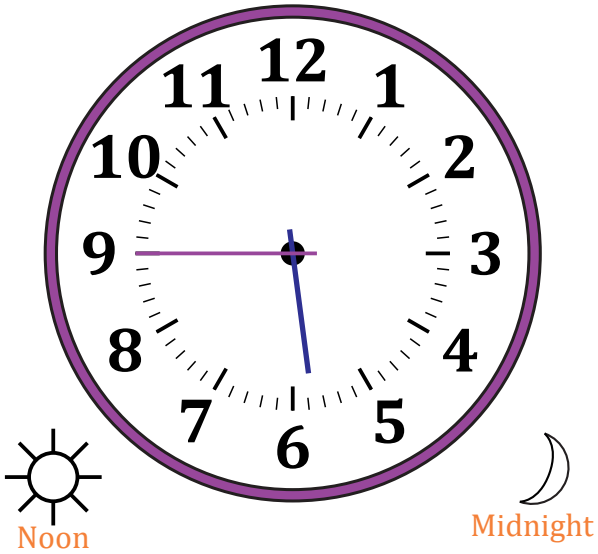


_____

4.

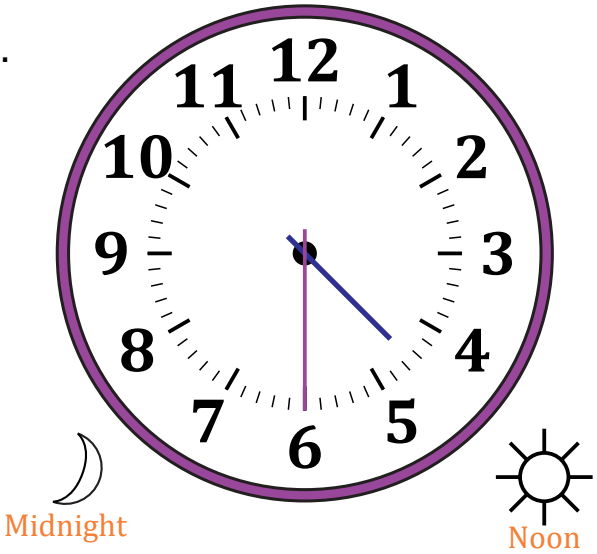


_____

# Reading Time on Analog Clocks (B) Answers

Name: _____ Date: _____

Read each time and write it in the space under the clock.

1.

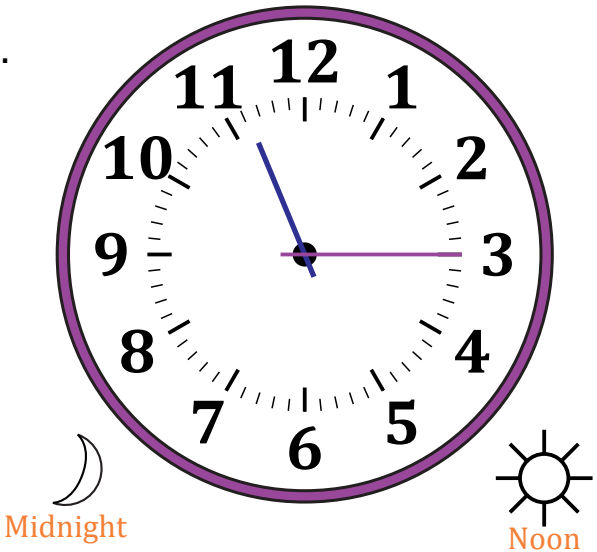


11:15 AM

2.

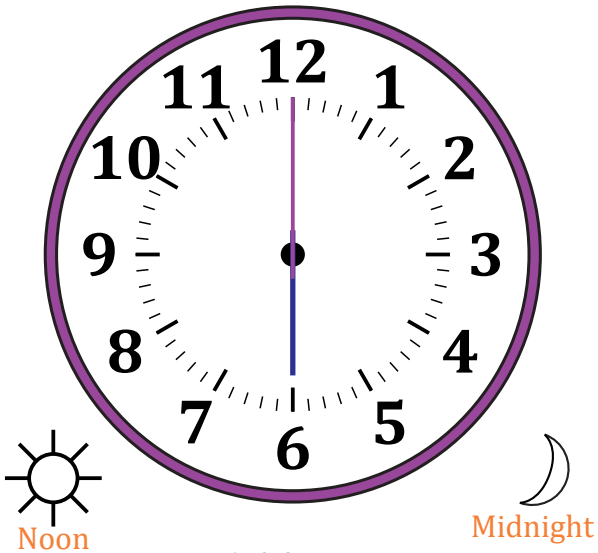


6:00 PM

3.

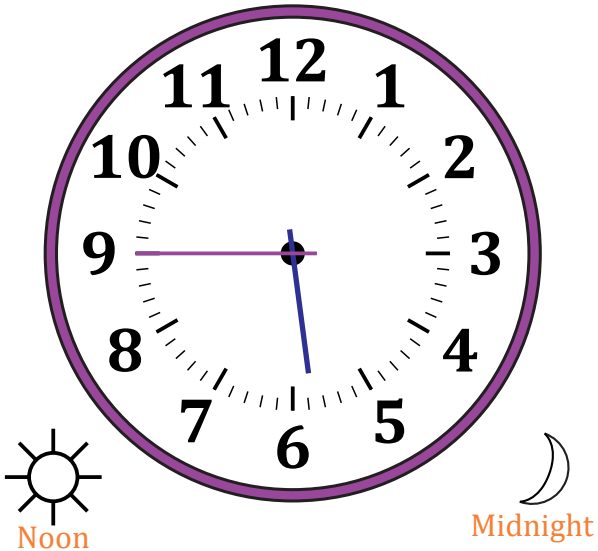


5:45 PM

4.

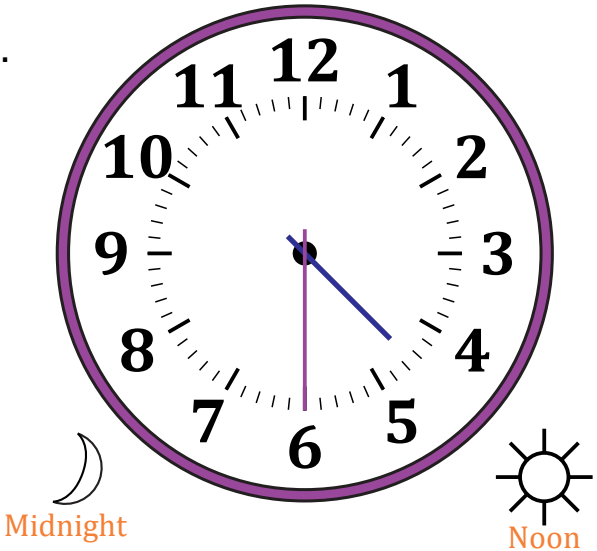


4:30 AM