Reading Time on Analog Clocks (H)

Name: _____ Date: _____

Read each time and write it in the space under the clock.

1.
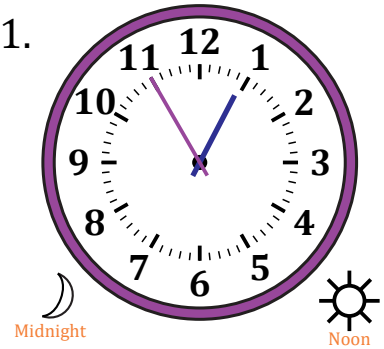

_____

2.
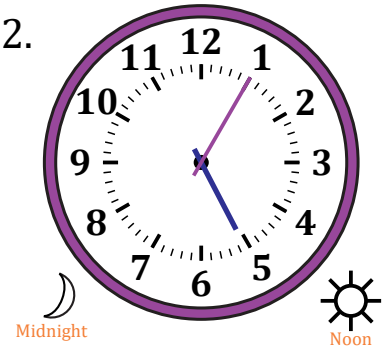

_____

3.
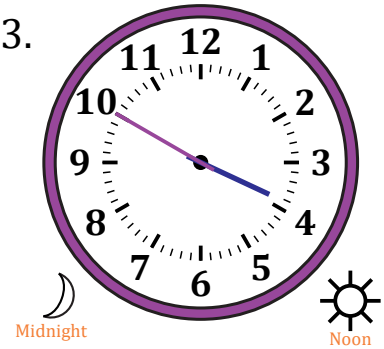

_____

4.
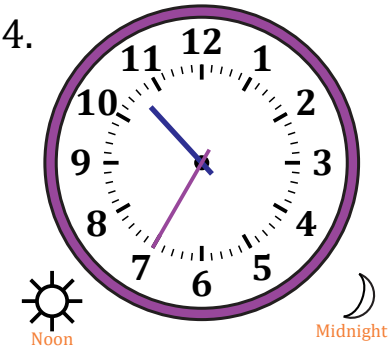

_____

5.
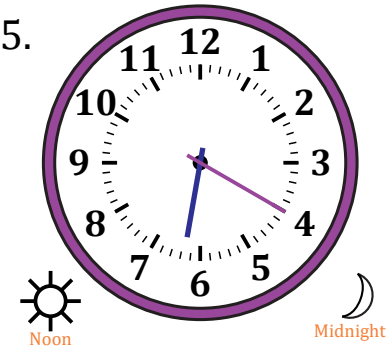

_____

6.
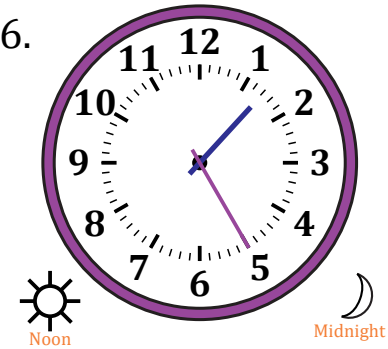

_____

7.
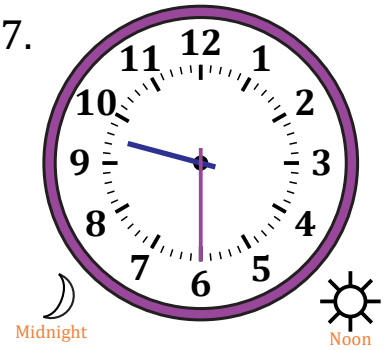

_____

8.
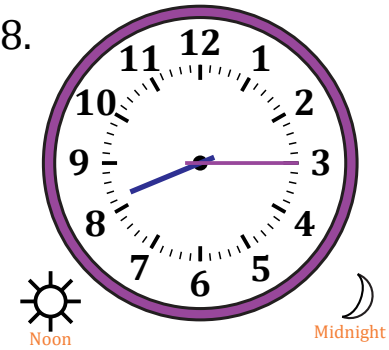

_____

9.
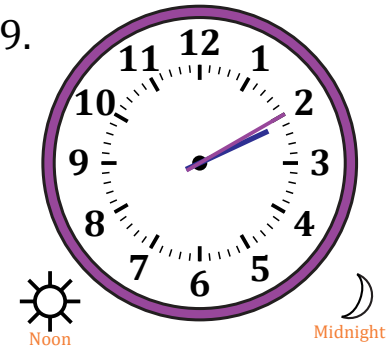

_____

10.
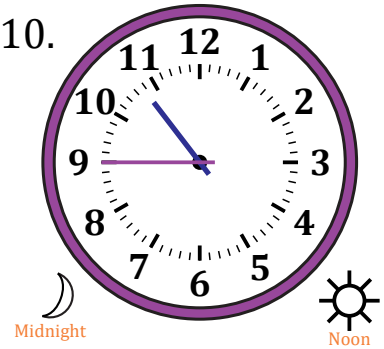

_____

11.
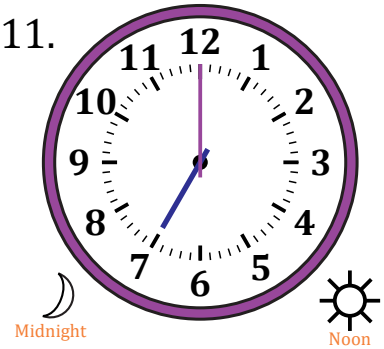

_____

12.
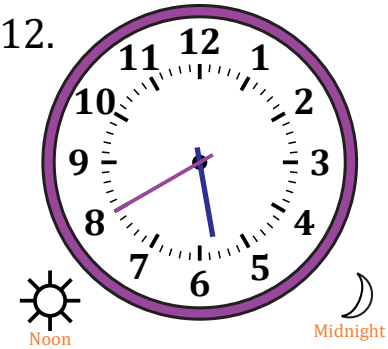

_____

Reading Time on Analog Clocks (H) Answers

Name: _____ Date: _____

Read each time and write it in the space under the clock.

1. 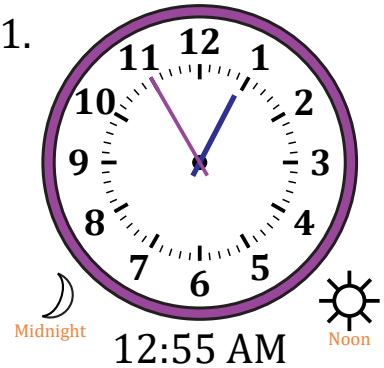

12:55 AM

2. 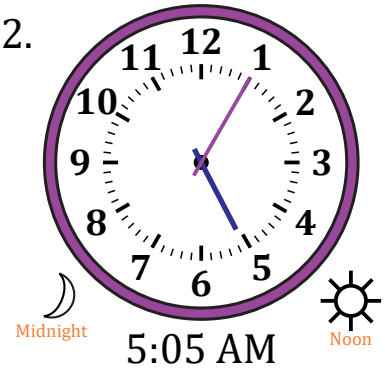

5:05 AM

3. 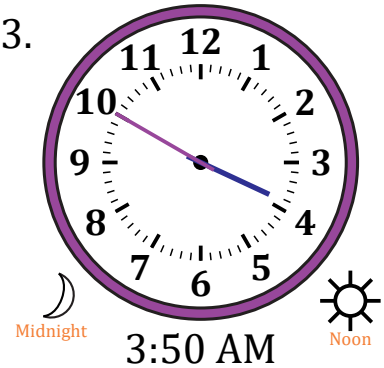

3:50 AM

4. 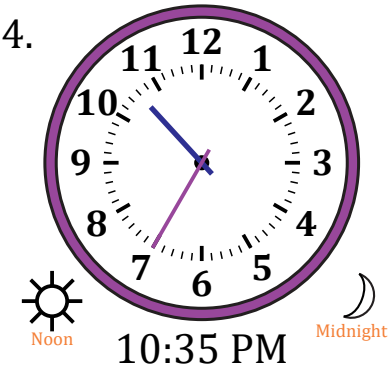

10:35 PM

5. 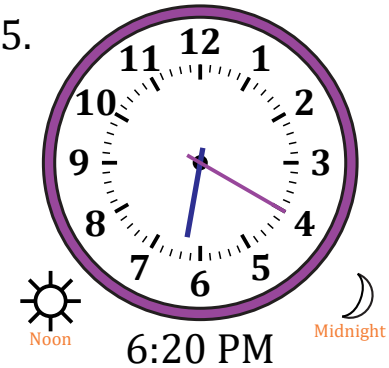

6:20 PM

6. 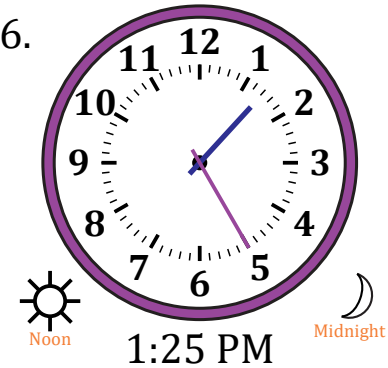

1:25 PM

7. 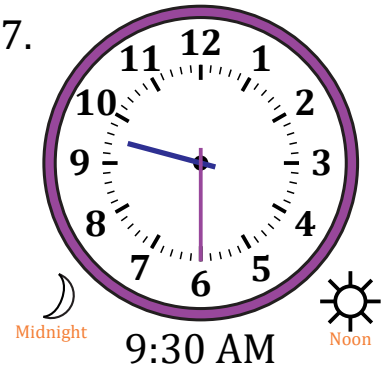

9:30 AM

8. 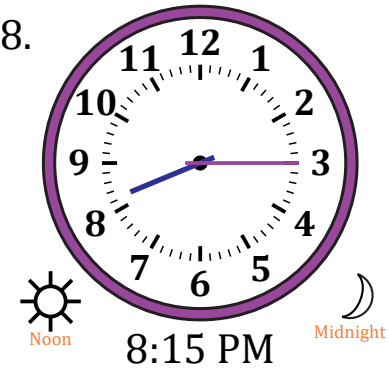

8:15 PM

9. 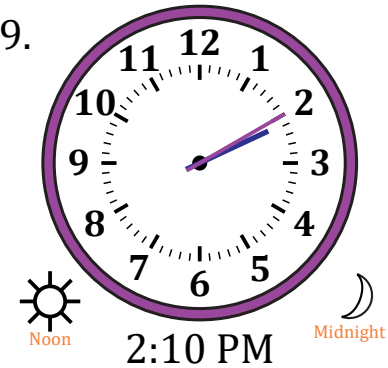

2:10 PM

10. 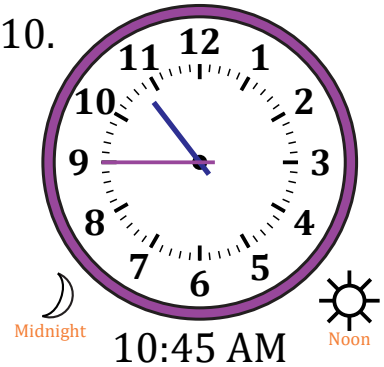

10:45 AM

11. 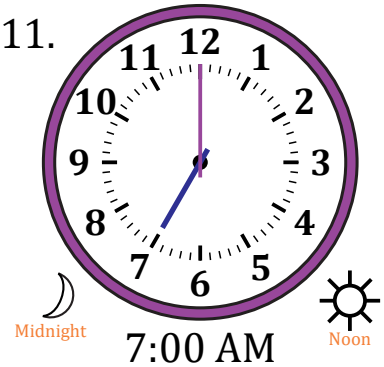

7:00 AM

12. 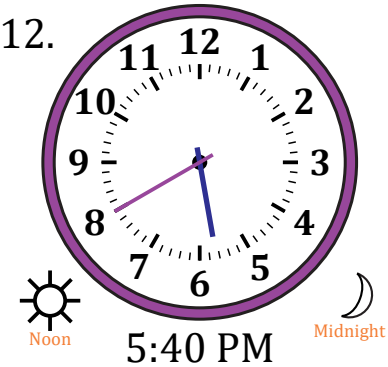

5:40 PM