Reading Time on Analog Clocks (I)

Name: _____ Date: _____

Read each time and write it in the space under the clock.

1.
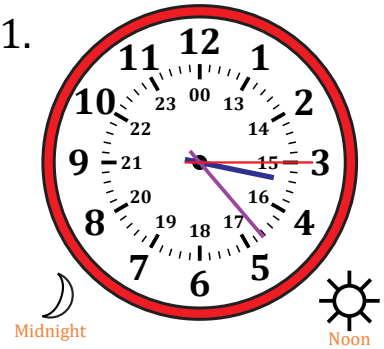

_____

2.
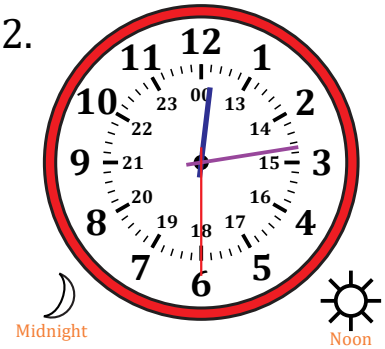

_____

3.
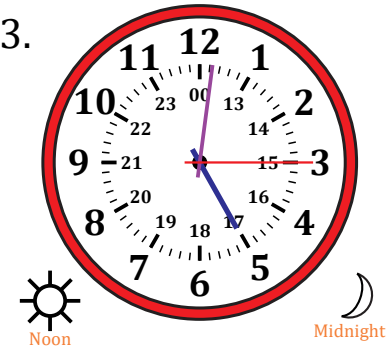

_____

4.
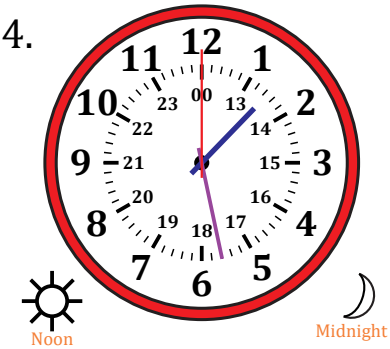

_____

5.
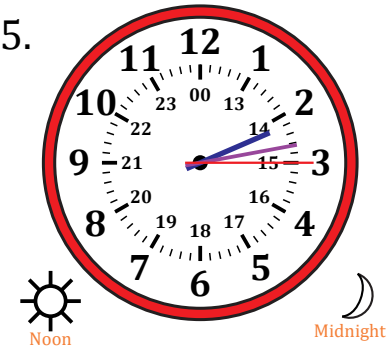

_____

6.
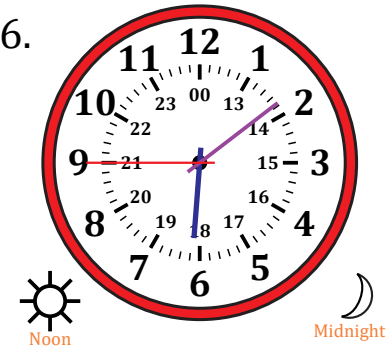

_____

7.
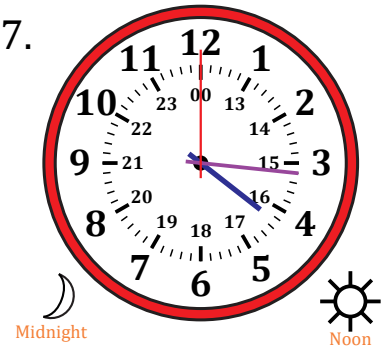

_____

8.
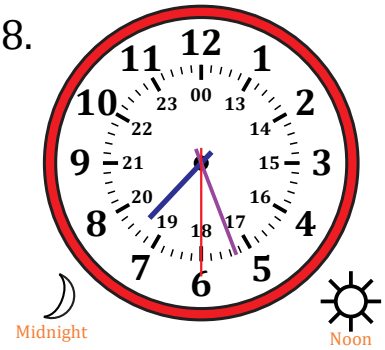

_____

9.
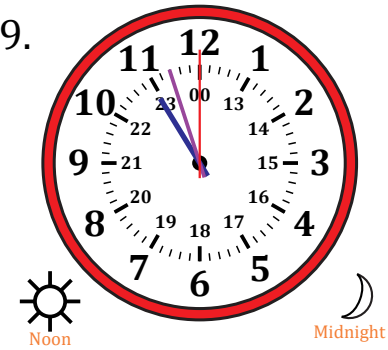

_____

10.
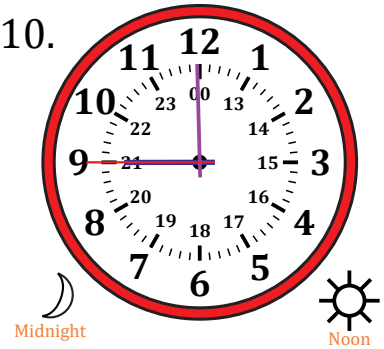

_____

11.
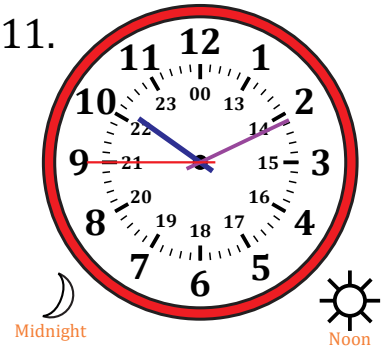

_____

12.
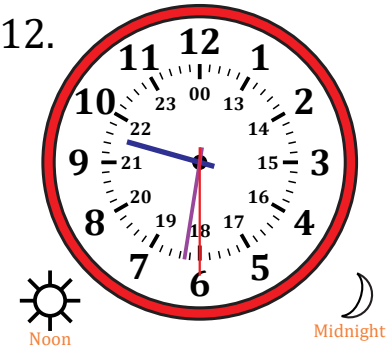

_____

Reading Time on Analog Clocks (I) Answers

Name: _____ Date: _____

Read each time and write it in the space under the clock.

1. 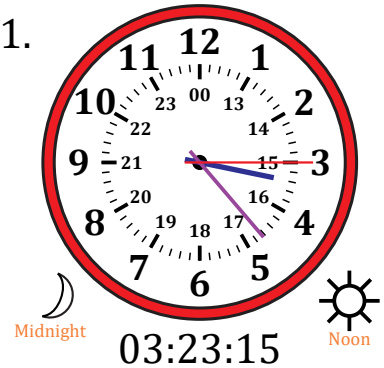

03:23:15

2. 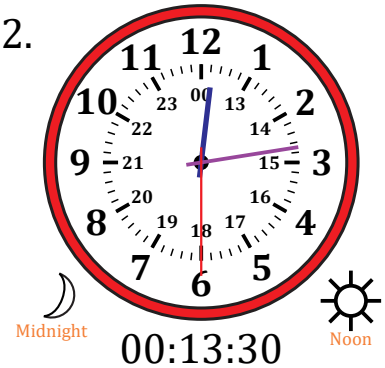

00:13:30

3. 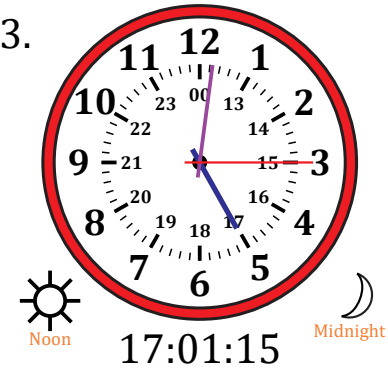

17:01:15

4. 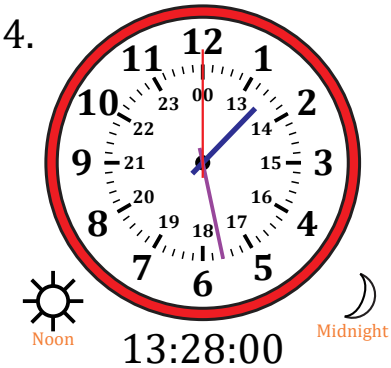

13:28:00

5. 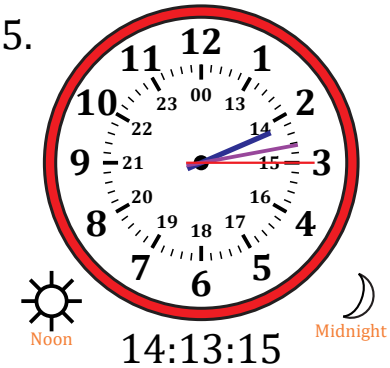

14:13:15

6. 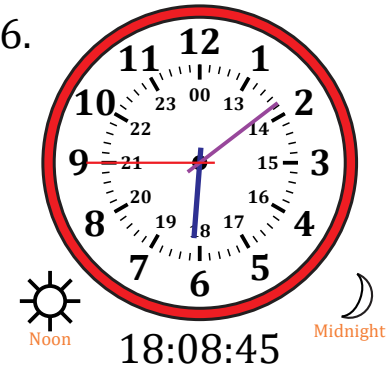

18:08:45

7. 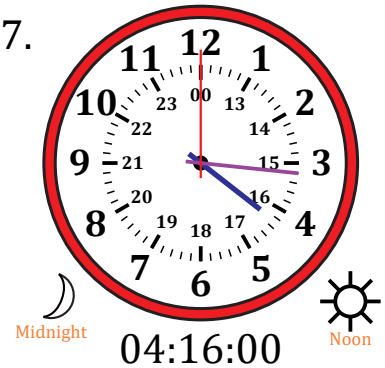

04:16:00

8. 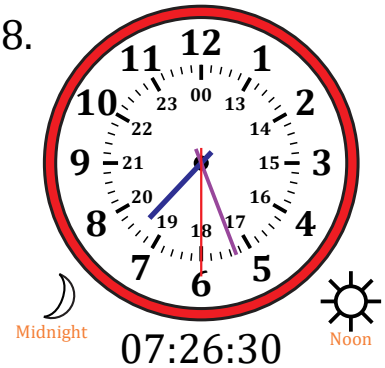

07:26:30

9. 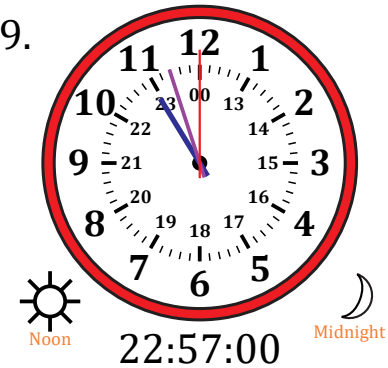

22:57:00

10. 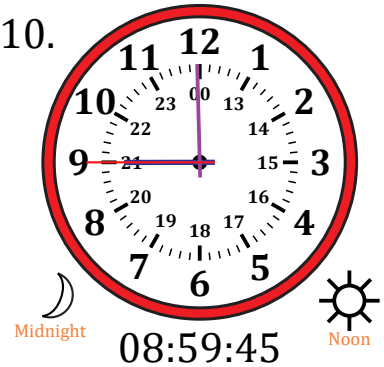

08:59:45

11. 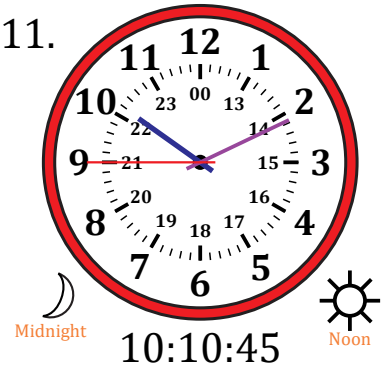

10:10:45

12. 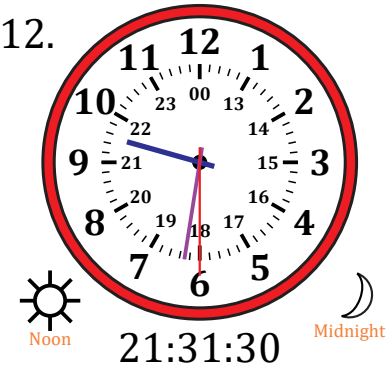

21:31:30