Reading Time on Analog Clocks (F)

Name: _____ Date: _____

Read each time and write it in the space under the clock.

1.
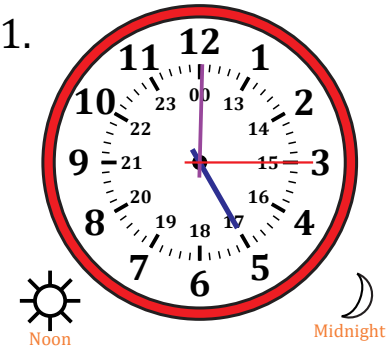

_____

2.
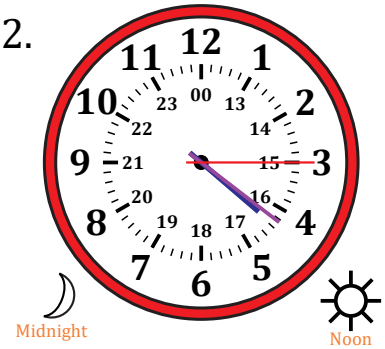

_____

3.
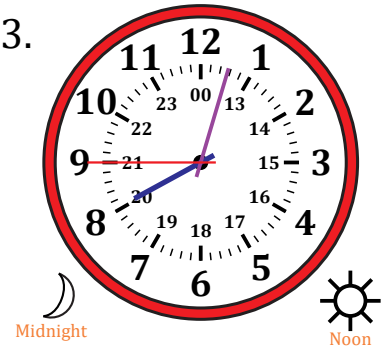

_____

4.
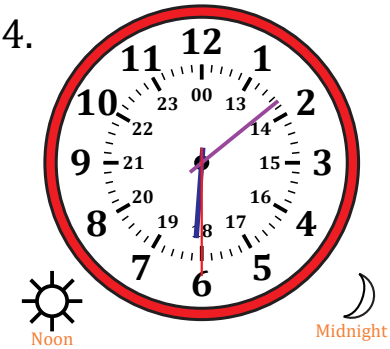

_____

5.
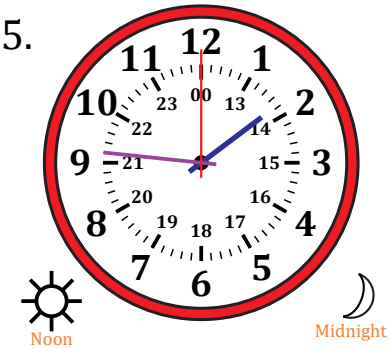

_____

6.
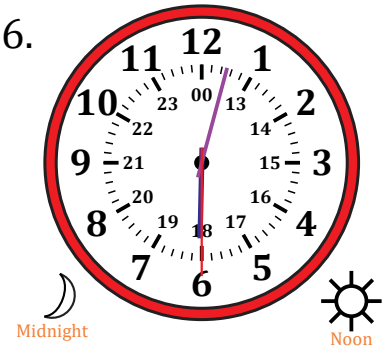

_____

7.
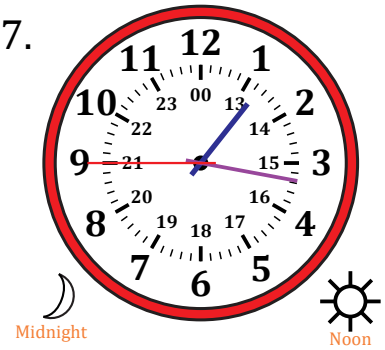

_____

8.
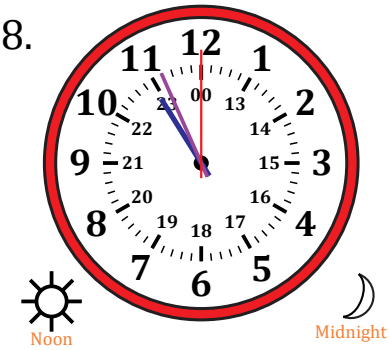

_____

9.
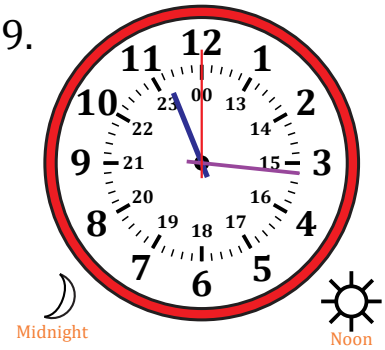

_____

10.
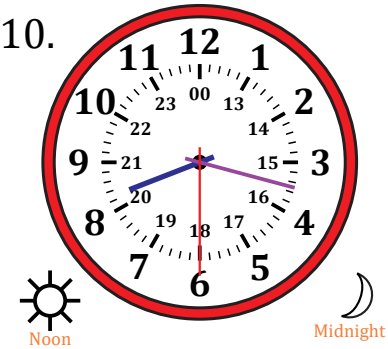

_____

11.
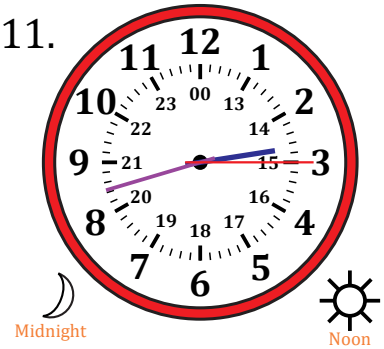

_____

12.
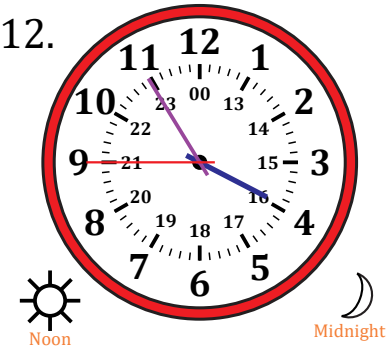

_____

Reading Time on Analog Clocks (F) Answers

Name: _____ Date: _____

Read each time and write it in the space under the clock.

1. 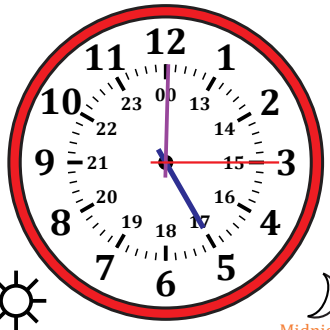

17:00:15

2. 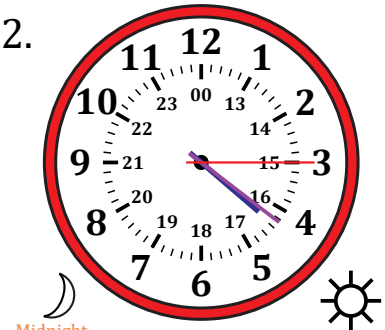

04:21:15

3. 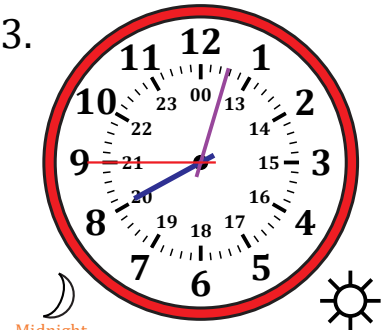

08:02:45

4. 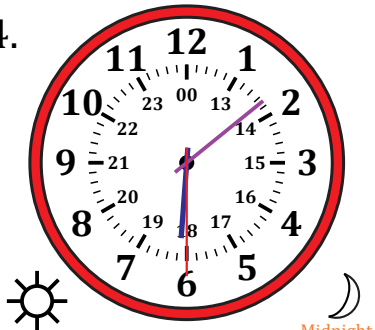

18:08:30

5. 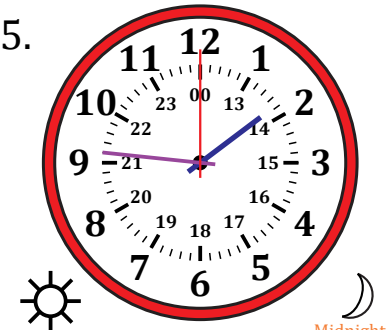

13:46:00

6. 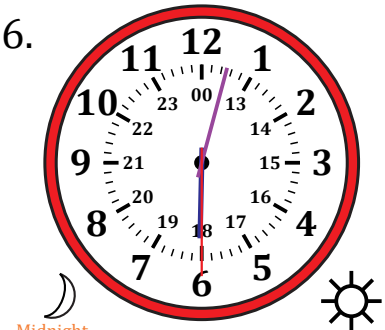

06:02:30

7. 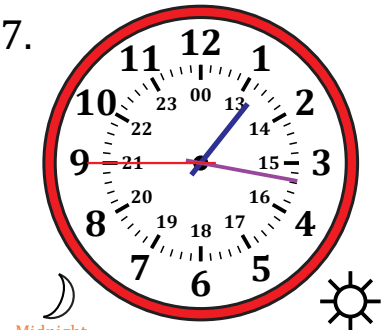

01:16:45

8. 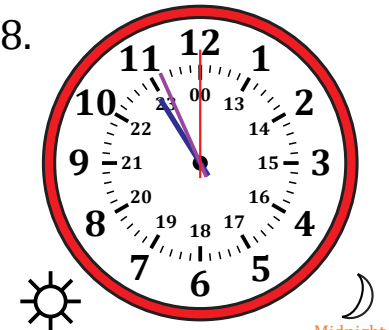

22:56:00

9. 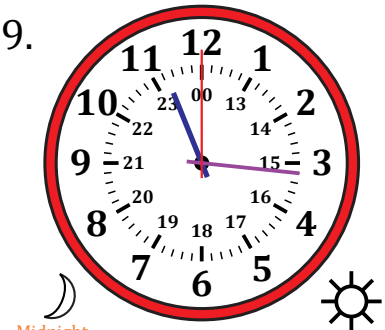

11:16:00

10. 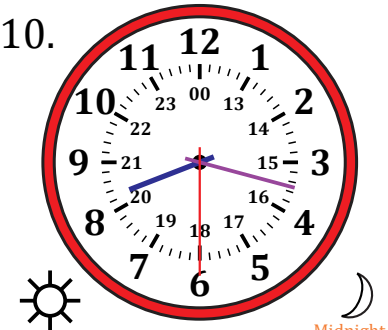

20:17:30

11. 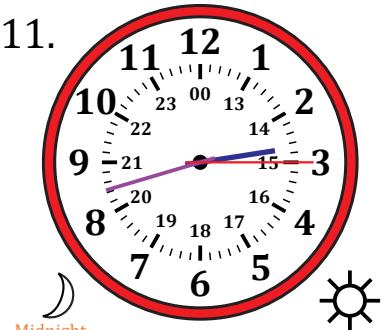

02:42:15

12. 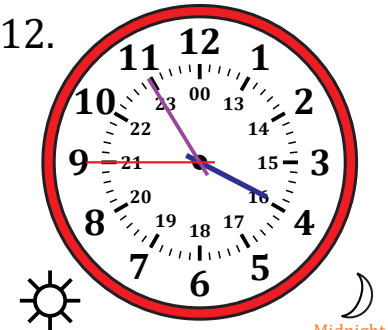

15:54:45