Reading Time on Analog Clocks (E)

Name: _____ Date: _____

Read each time and write it in the space under the clock.

1.
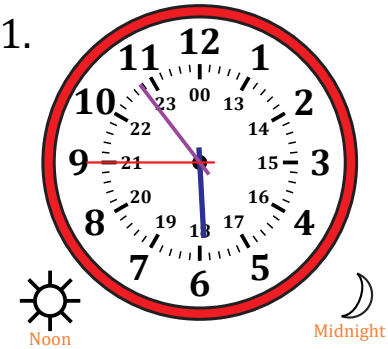

_____

2.
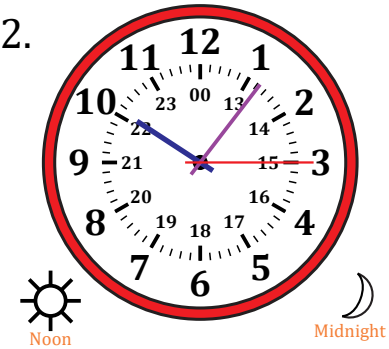

_____

3.
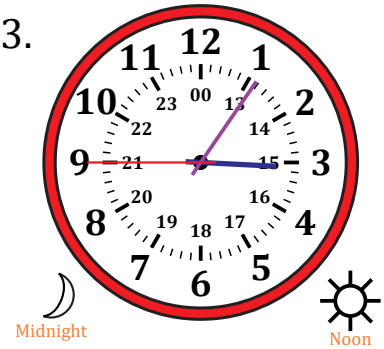

_____

4.
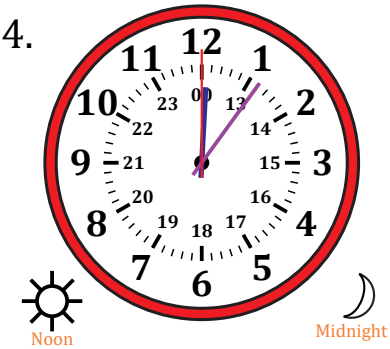

_____

5.
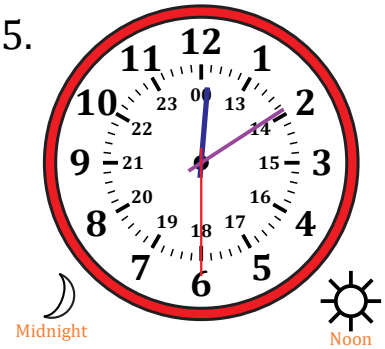

_____

6.
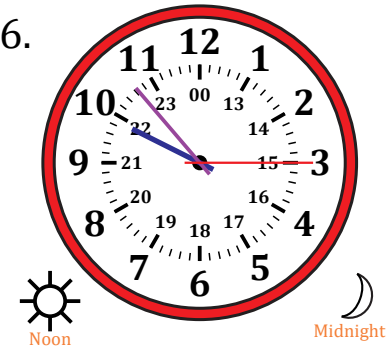

_____

7.
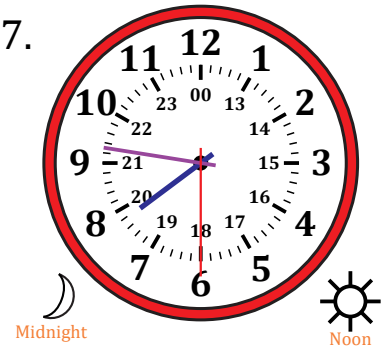

_____

8.
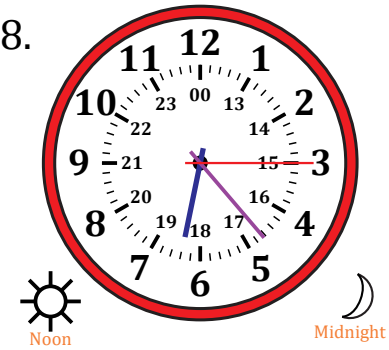

_____

9.
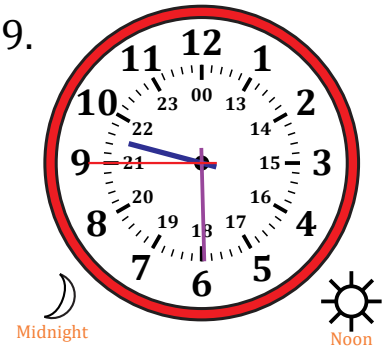

_____

10.
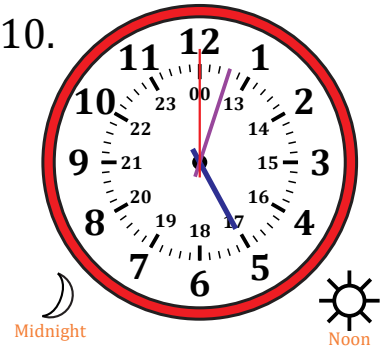

_____

11.
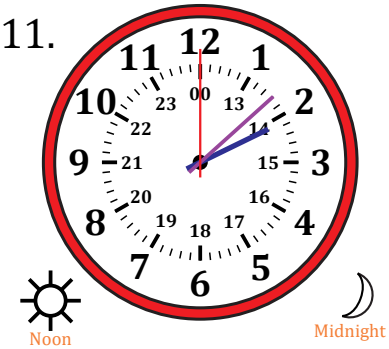

_____

12.
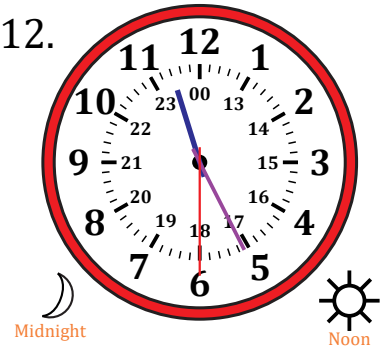

_____

Reading Time on Analog Clocks (E) Answers

Name: _____ Date: _____

Read each time and write it in the space under the clock.

1. 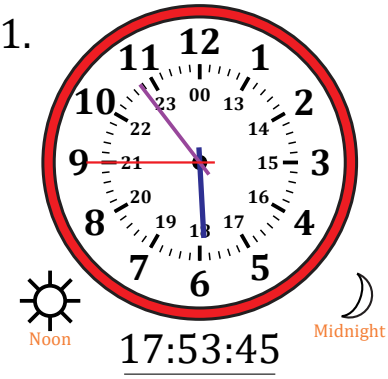

17:53:45

2. 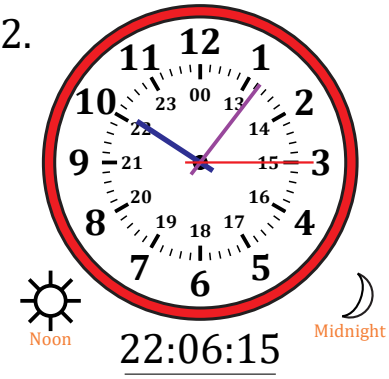

22:06:15

3. 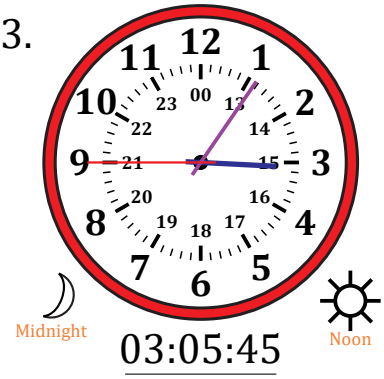

03:05:45

4. 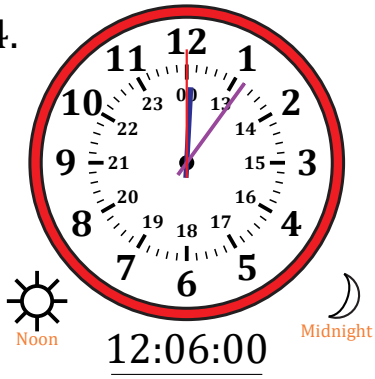

12:06:00

5. 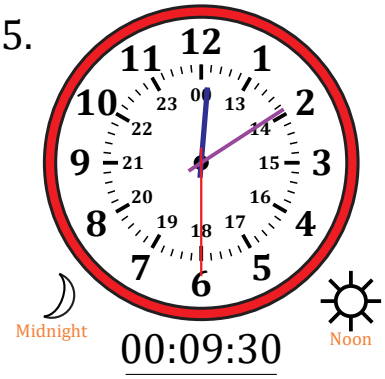

00:09:30

6. 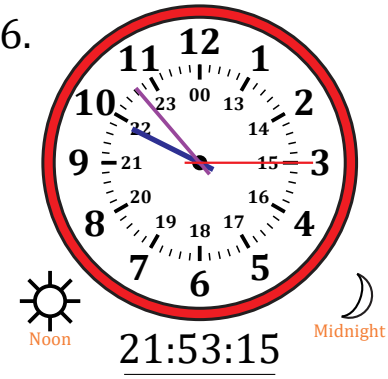

21:53:15

7. 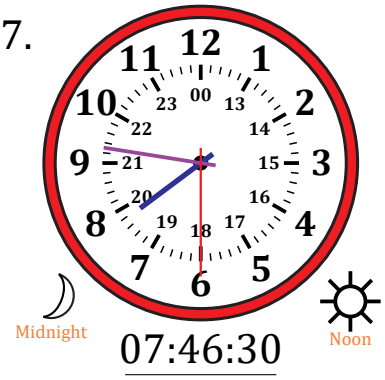

07:46:30

8. 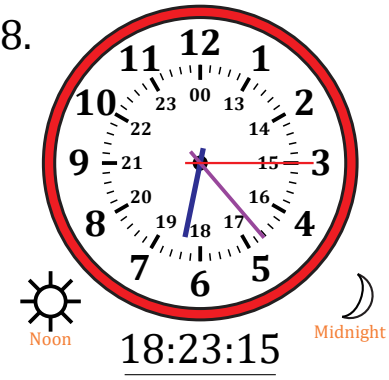

18:23:15

9. 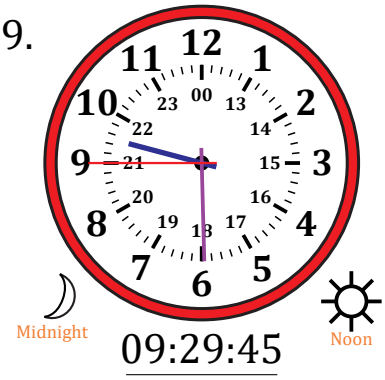

09:29:45

10. 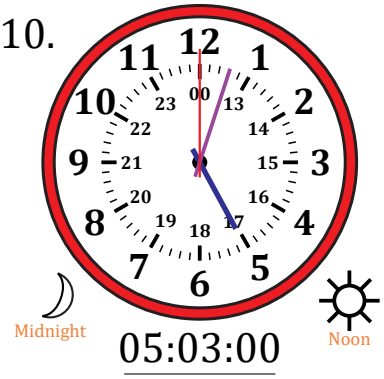

05:03:00

11. 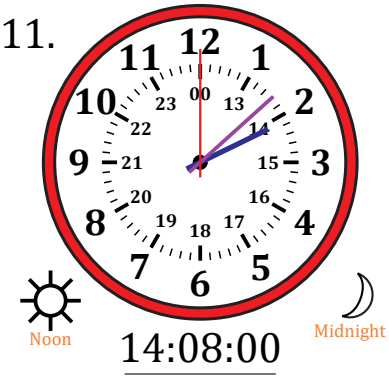

14:08:00

12. 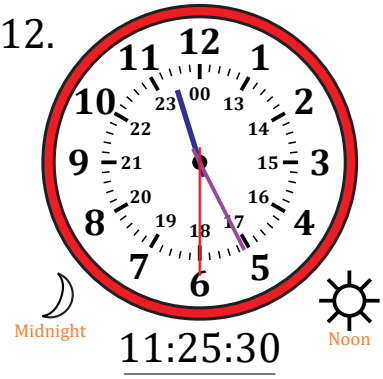

11:25:30