Reading Time on Analog Clocks (C)

Name: _____ Date: _____

Read each time and write it in the space under the clock.

1.
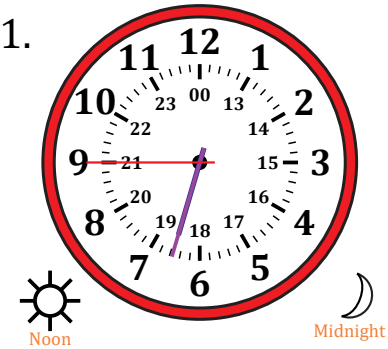

_____

2.
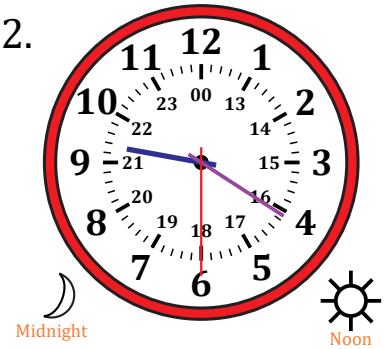

_____

3.
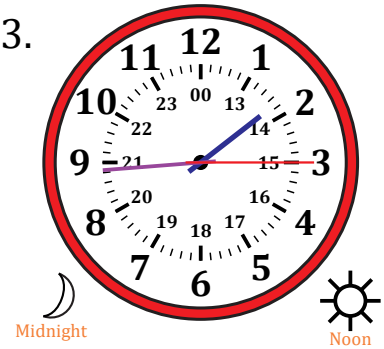

_____

4.
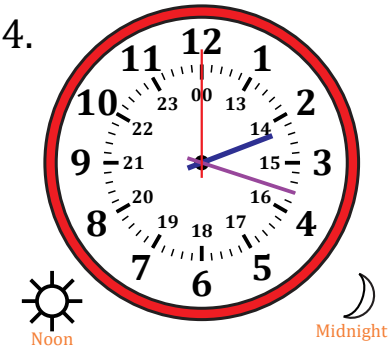

_____

5.
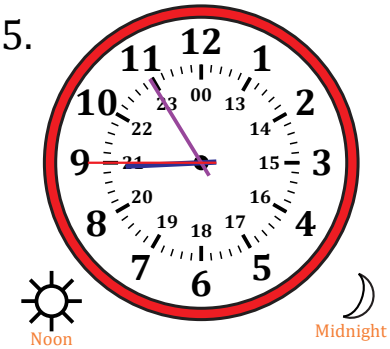

_____

6.
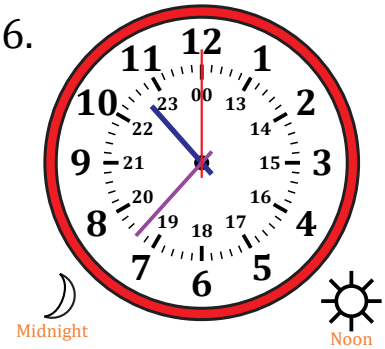

_____

7.
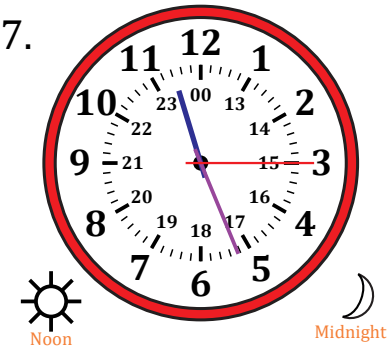

_____

8.
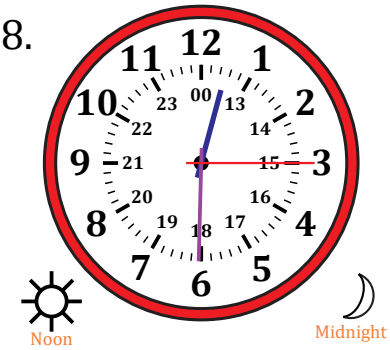

_____

9.
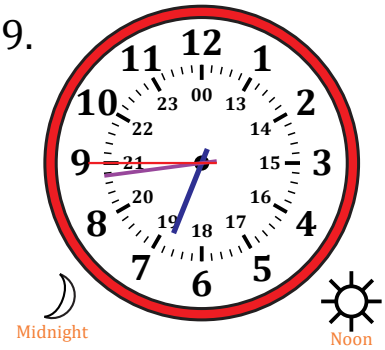

_____

10.
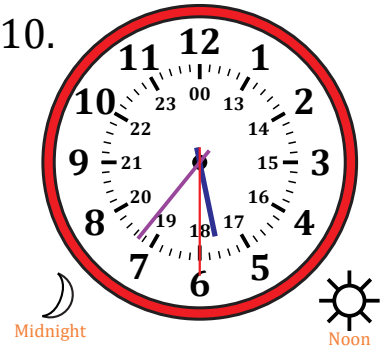

_____

11.
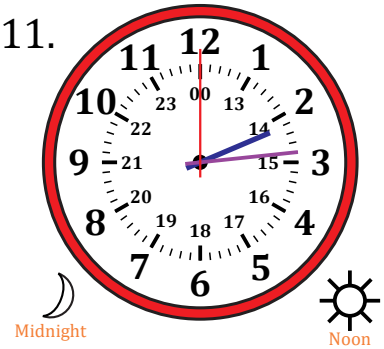

_____

12.
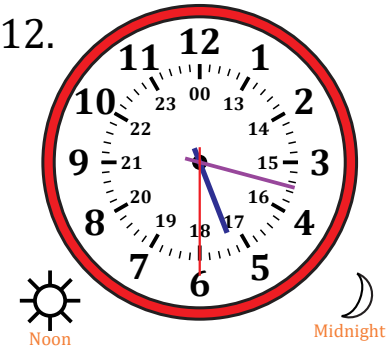

_____

Reading Time on Analog Clocks (C) Answers

Name: _____ Date: _____

Read each time and write it in the space under the clock.

1. 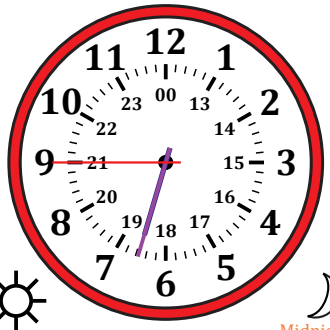

18:32:45

2. 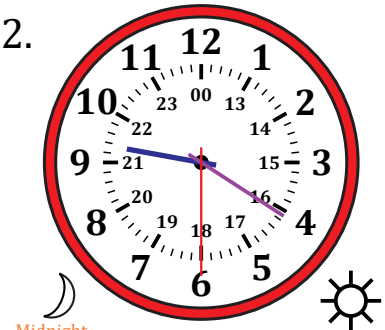

09:20:30

3. 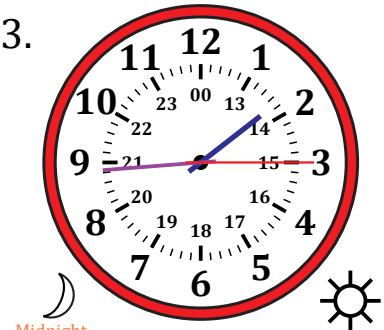

01:44:15

4. 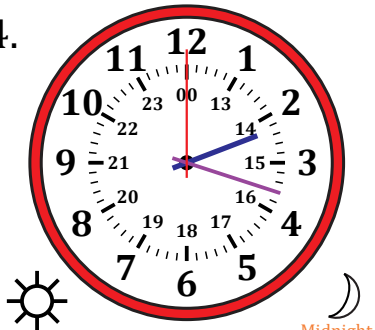

14:18:00

5. 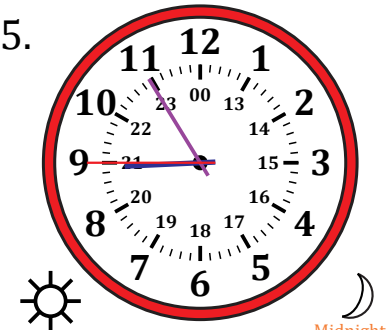

20:54:45

6. 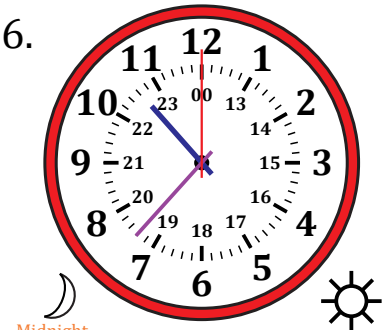

10:37:00

7. 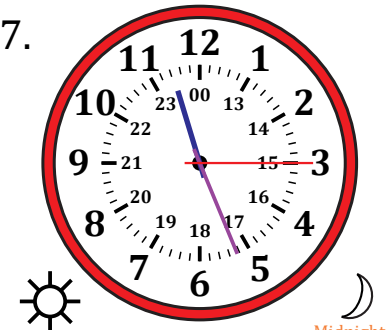

23:26:15

8. 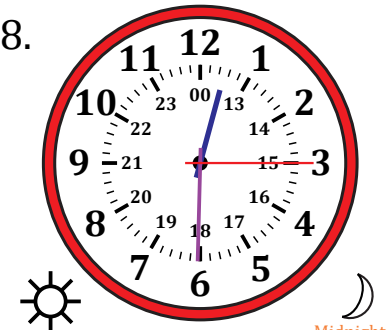

12:30:15

9. 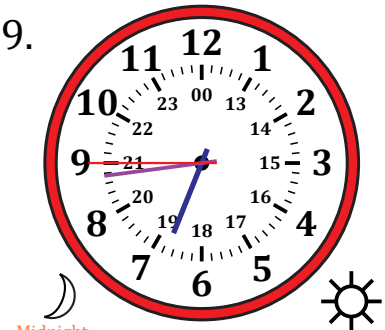

06:43:45

10. 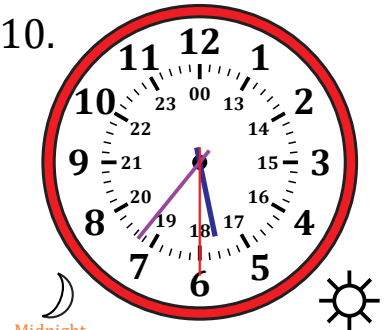

05:36:30

11. 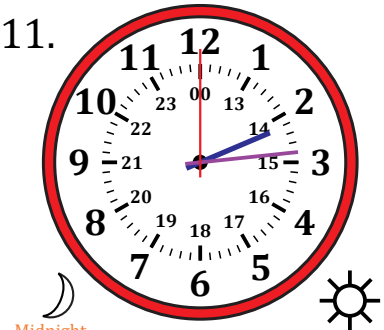

02:14:00

12. 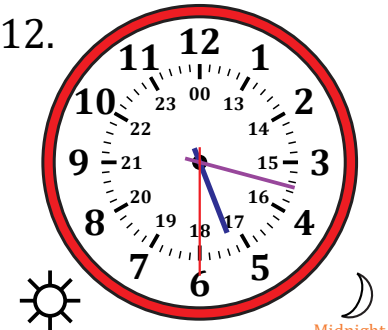

17:17:30