Reading Time on Analog Clocks (B)

Name: _____ Date: _____

Read each time and write it in the space under the clock.

1.
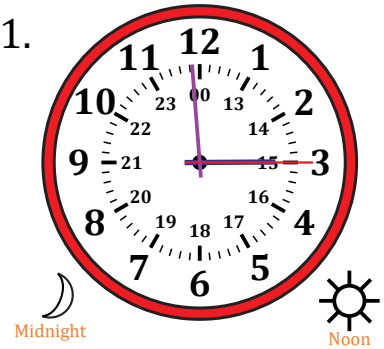

_____

2.
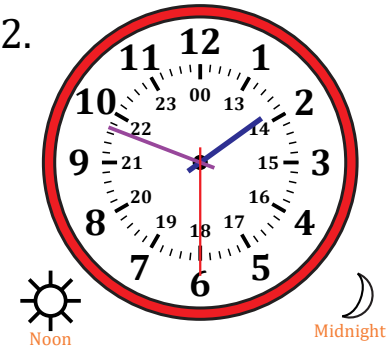

_____

3.
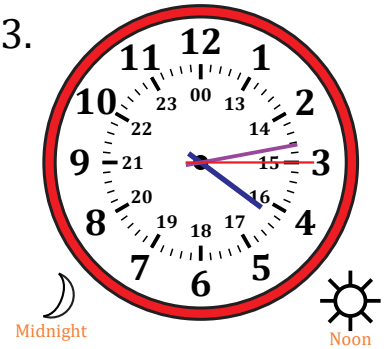

_____

4.
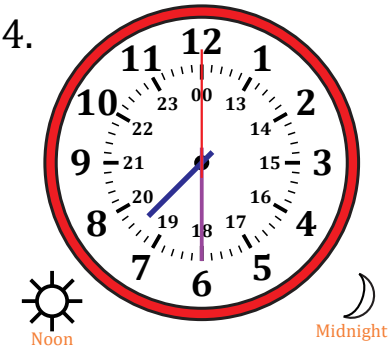

_____

5.
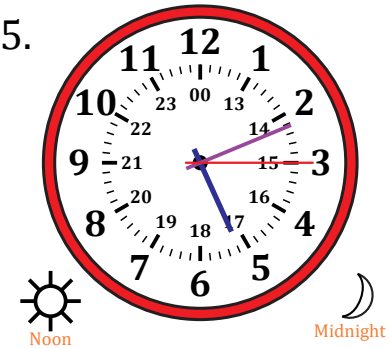

_____

6.
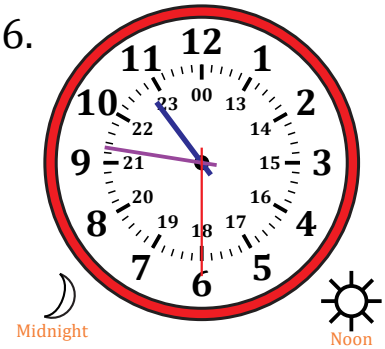

_____

7.
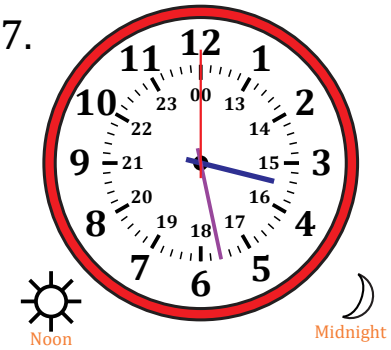

_____

8.
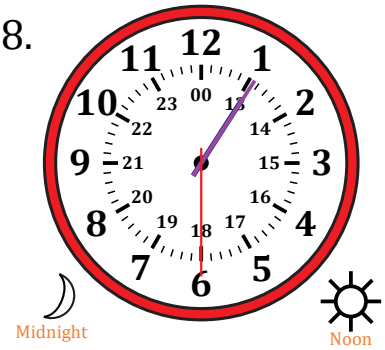

_____

9.
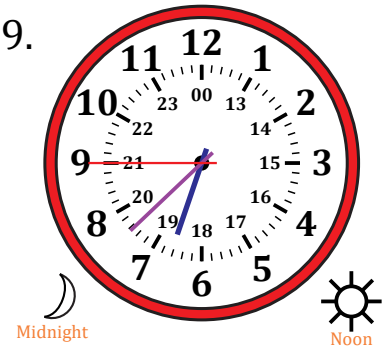

_____

10.
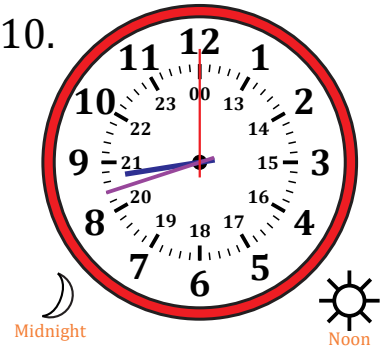

_____

11.
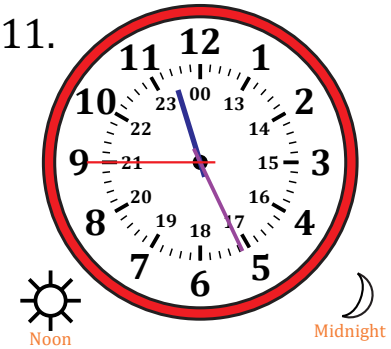

_____

12.
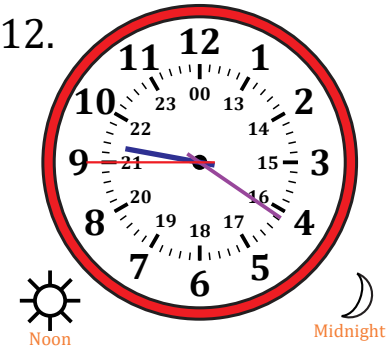

_____

Reading Time on Analog Clocks (B) Answers

Name: _____ Date: _____

Read each time and write it in the space under the clock.

1. 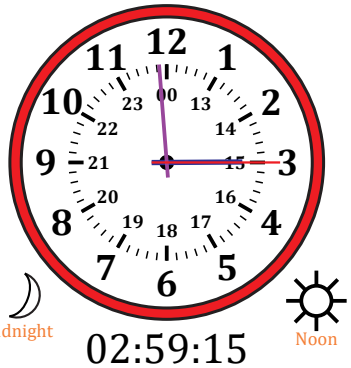

02:59:15

2. 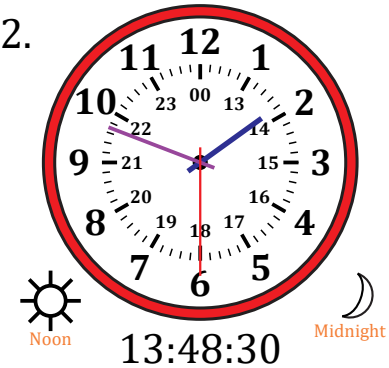

13:48:30

3. 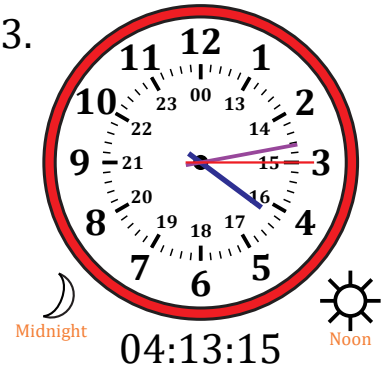

04:13:15

4. 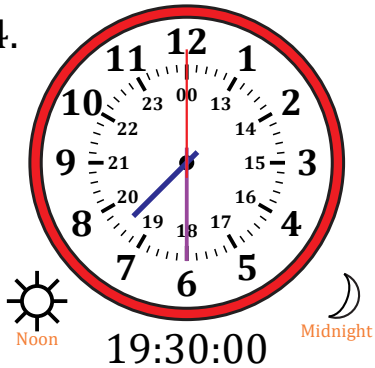

19:30:00

5. 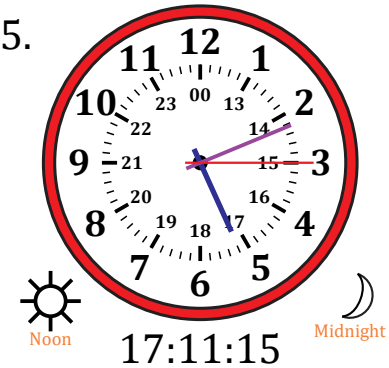

17:11:15

6. 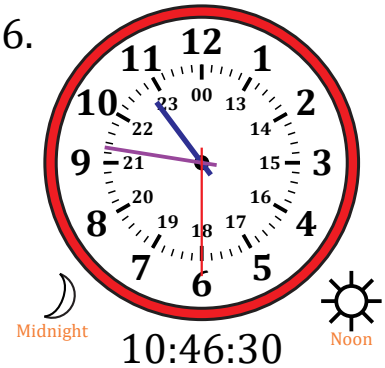

10:46:30

7. 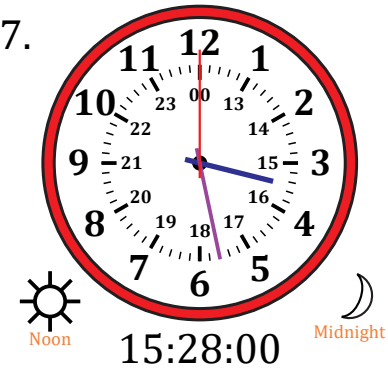

15:28:00

8. 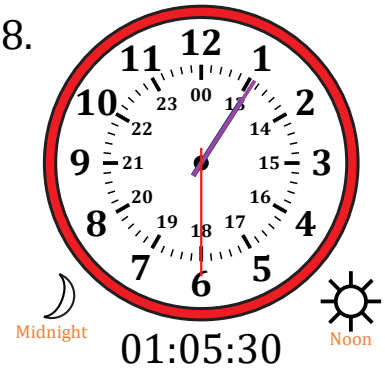

01:05:30

9. 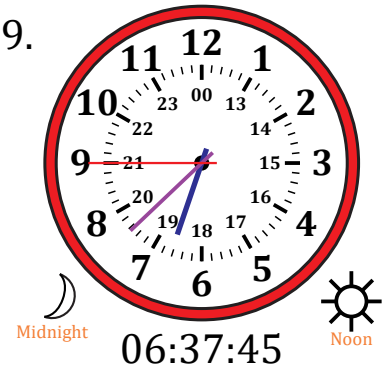

06:37:45

10. 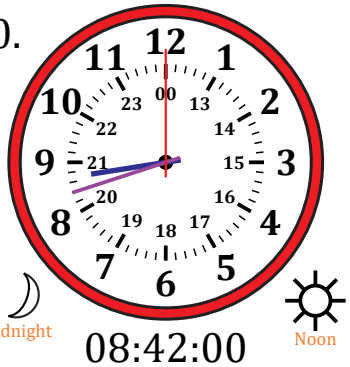

08:42:00

11. 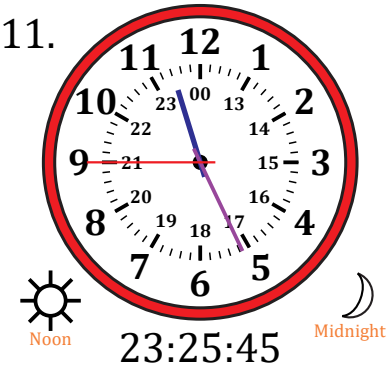

23:25:45

12. 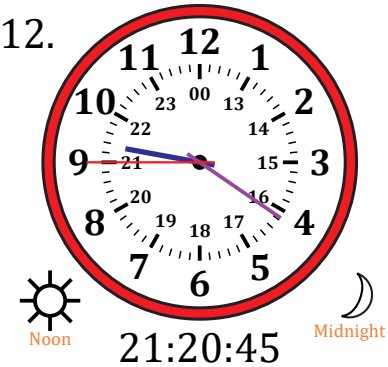

21:20:45